HÖW MANY

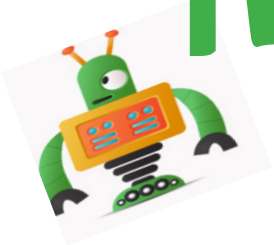

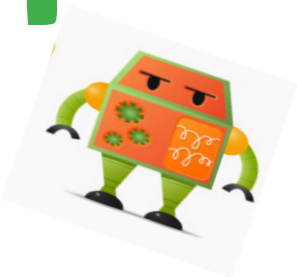

Möre tö

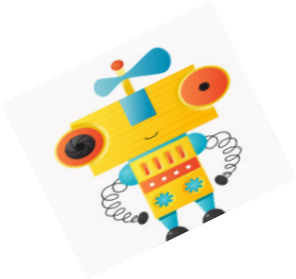

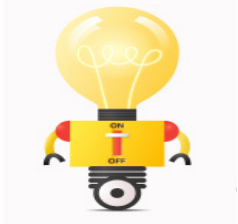

10?

How many more to 10?

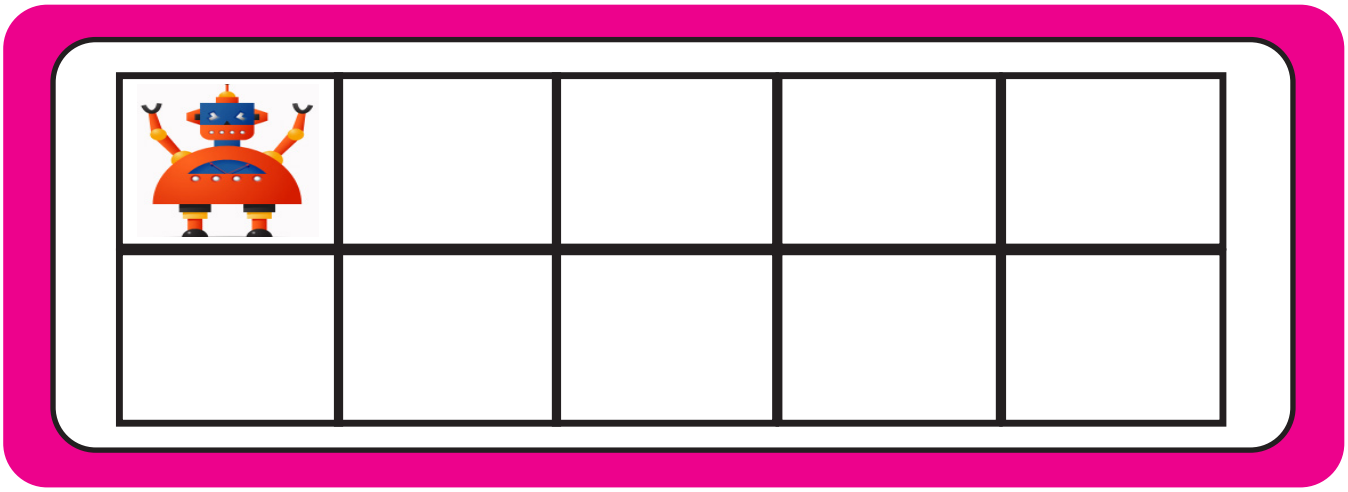

1	9	6

How many more to 10?

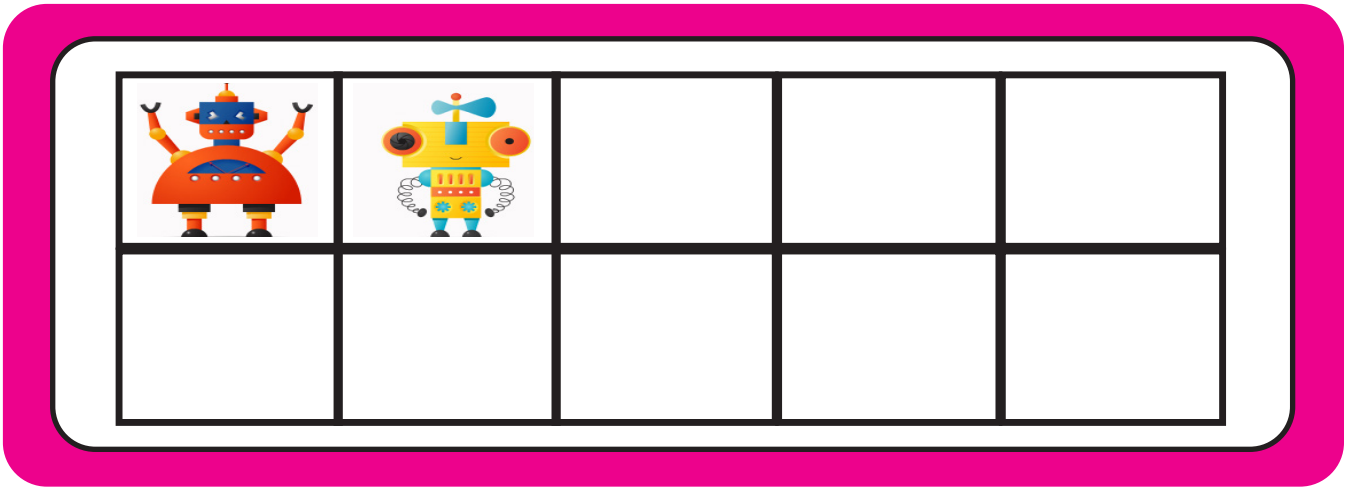

8	2	3

How many more to 10?

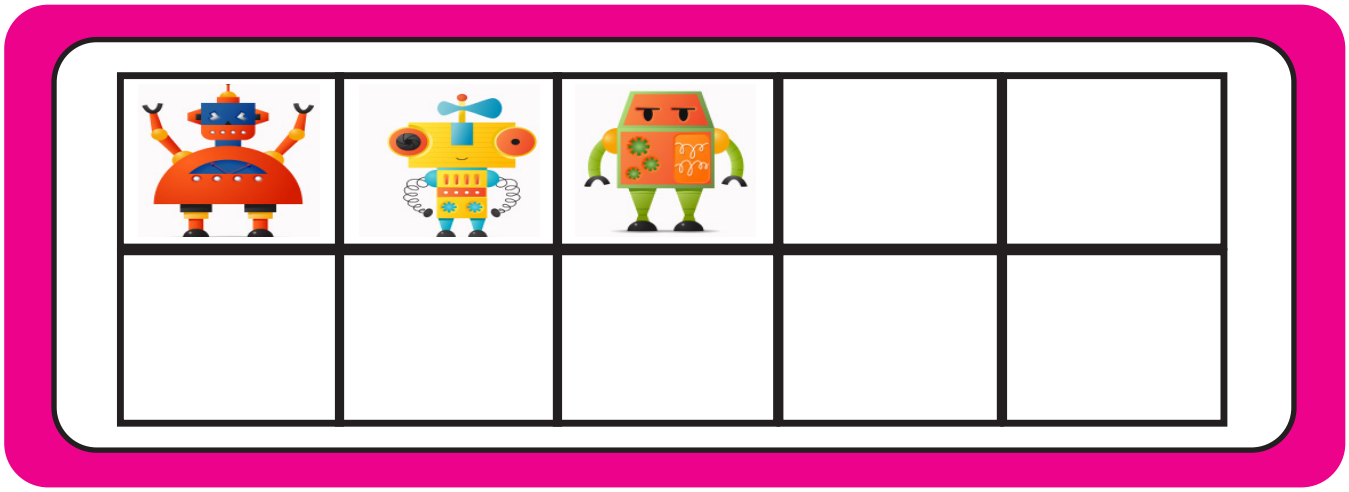

7	3	5

How many more to 10?

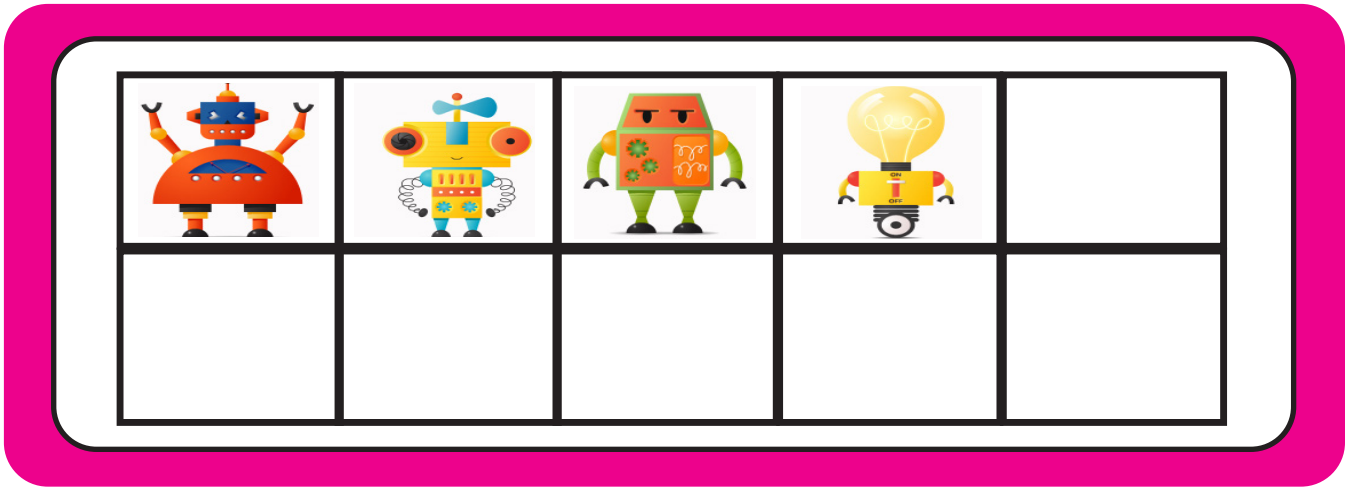

9	4	6

How many more to 10?

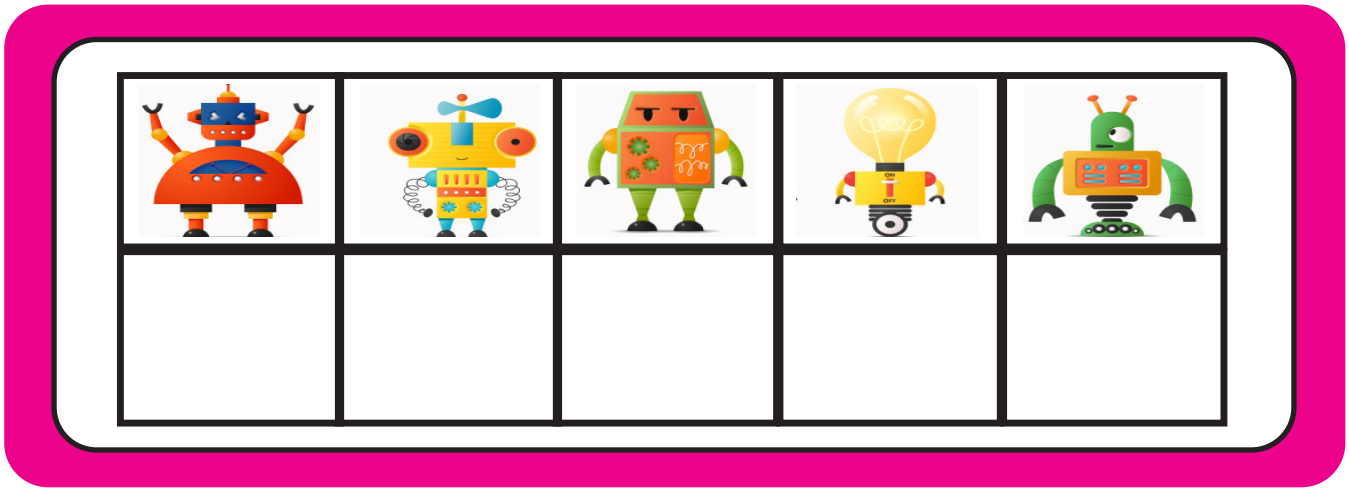

5	6	3

How many more to 10?

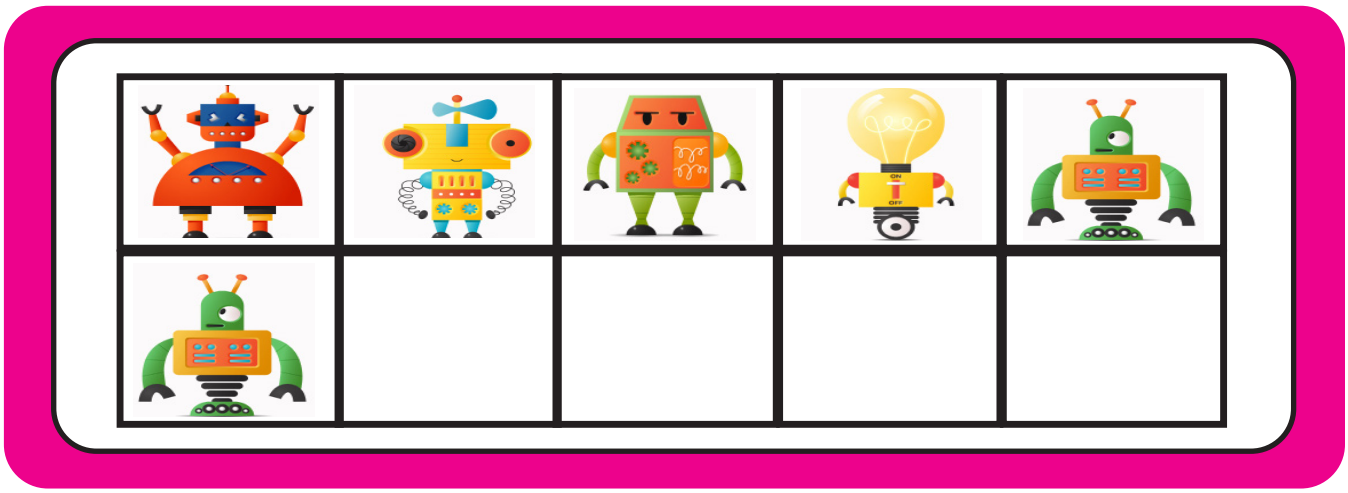

3	6	4

How many more to 10?

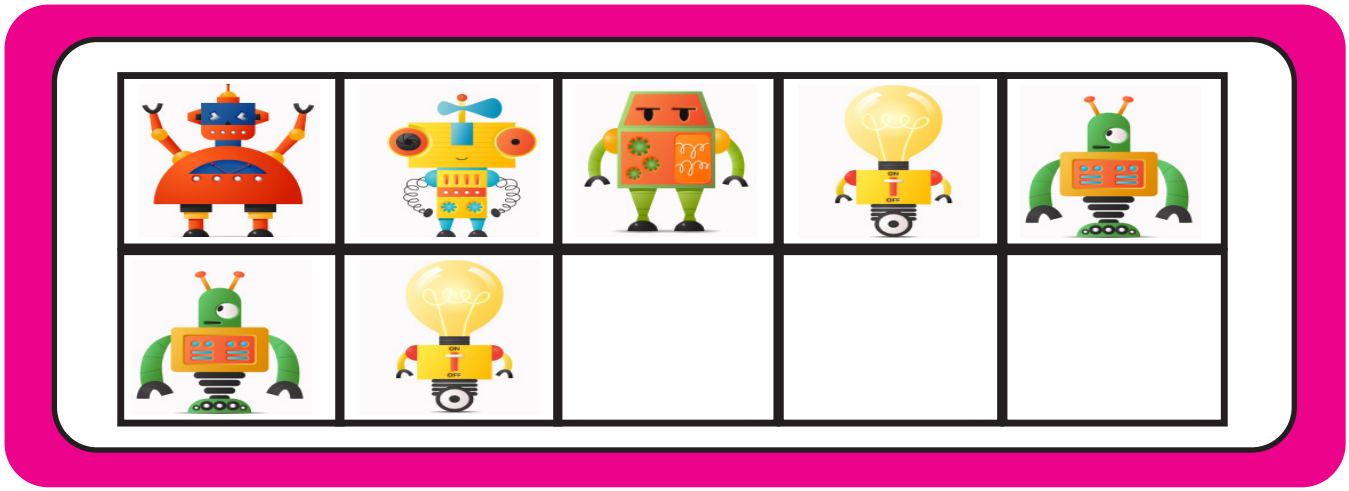

1	3	7

How many more to 10?

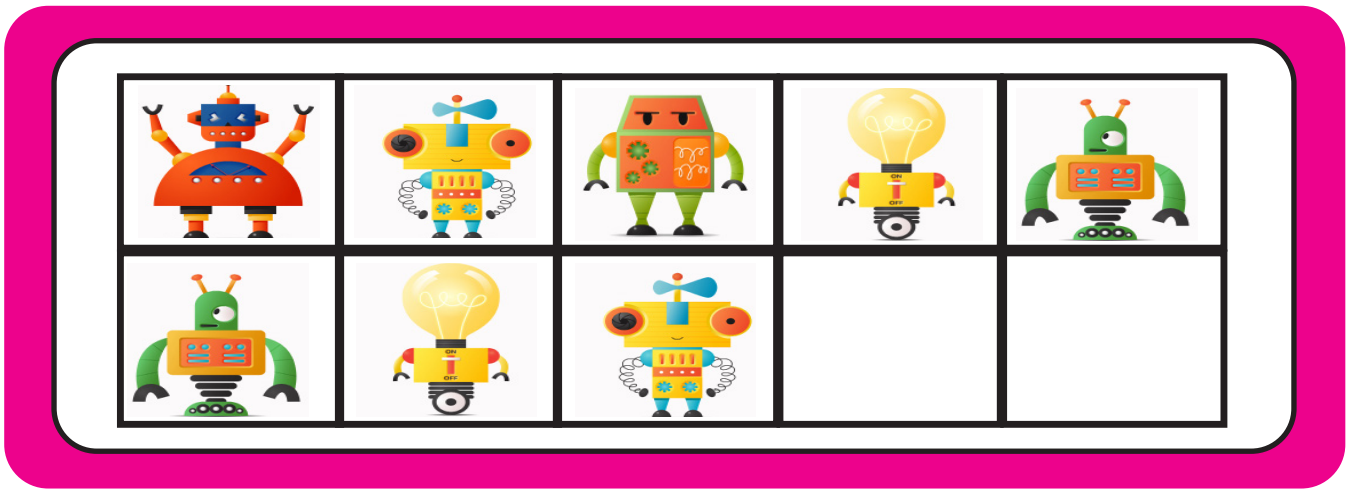

8	0	2

How many more to 10?

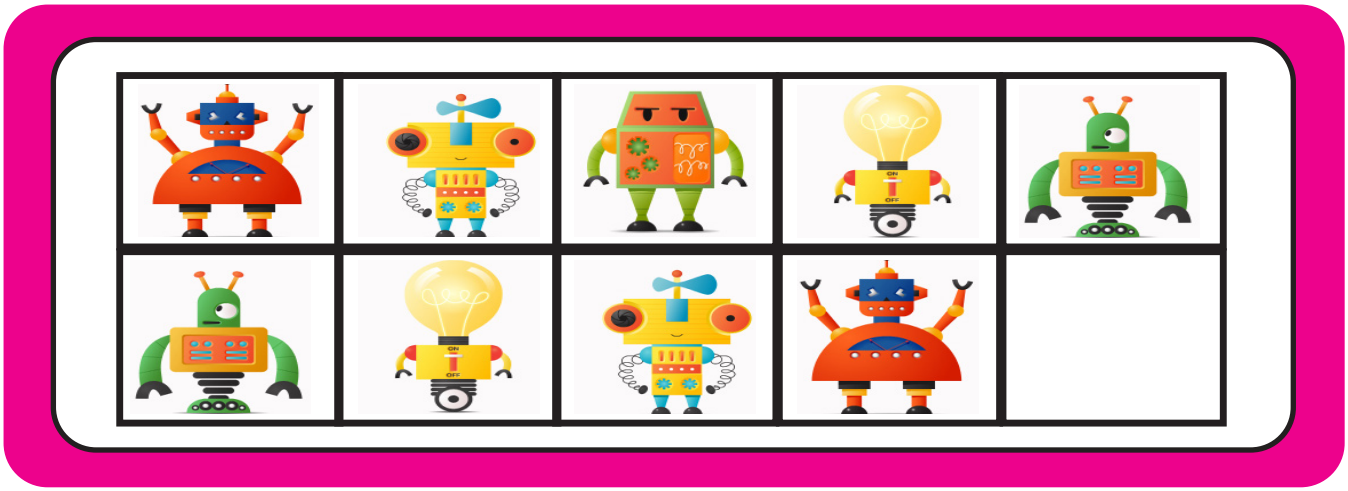

0	1	9

How many more to 10?

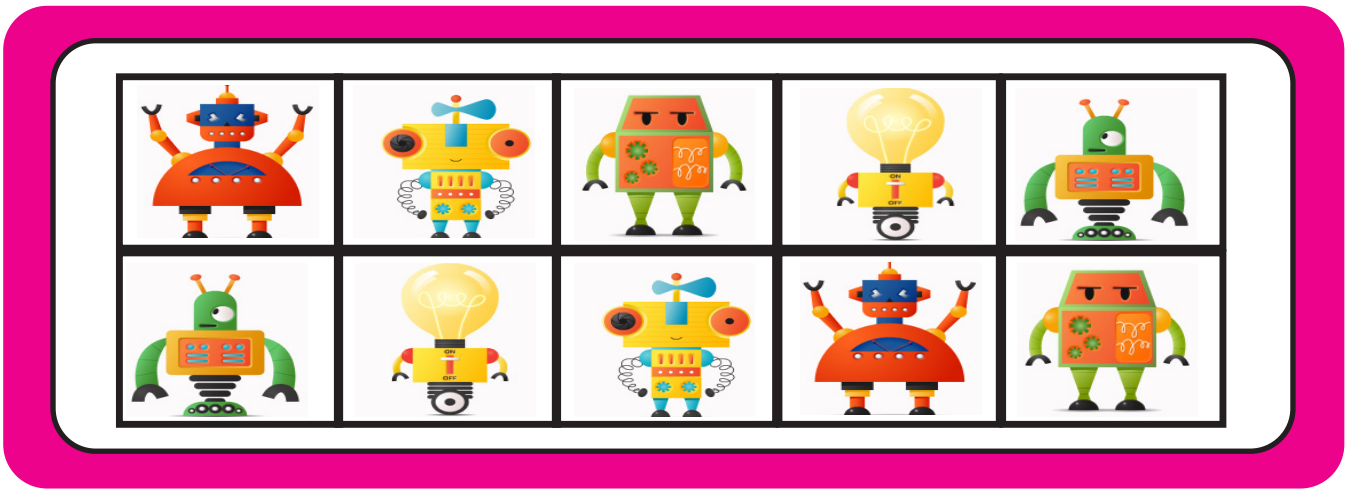

7	10	0

HÖW MANY

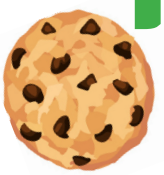

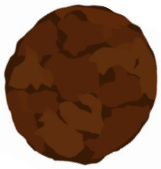

Möre tö

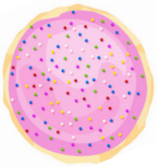

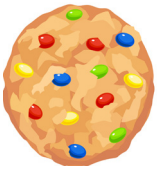

10?

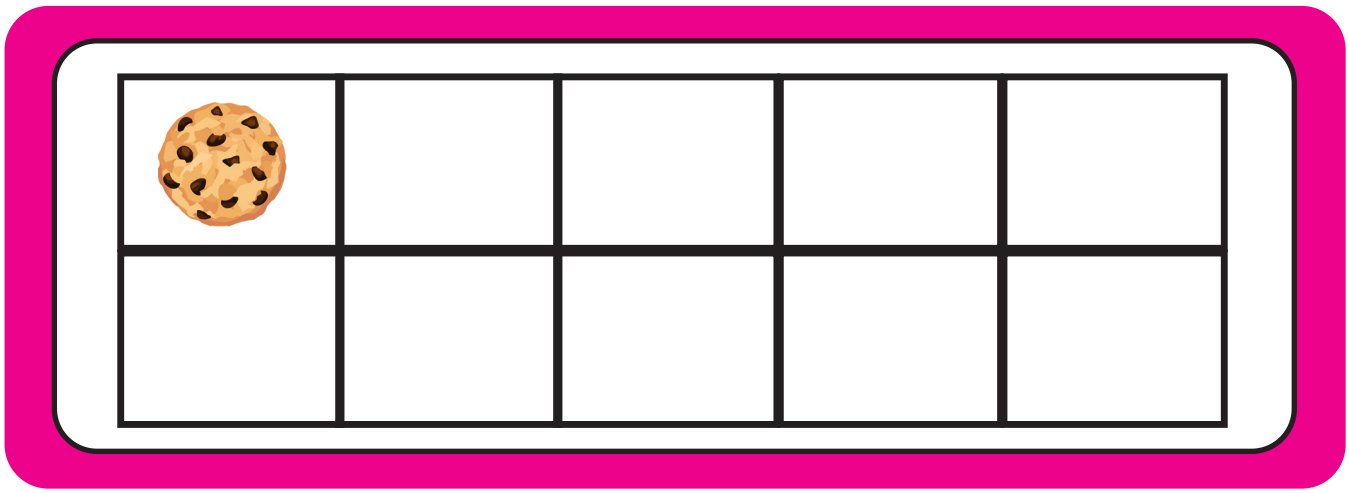

How many more to 10?

0	2	9

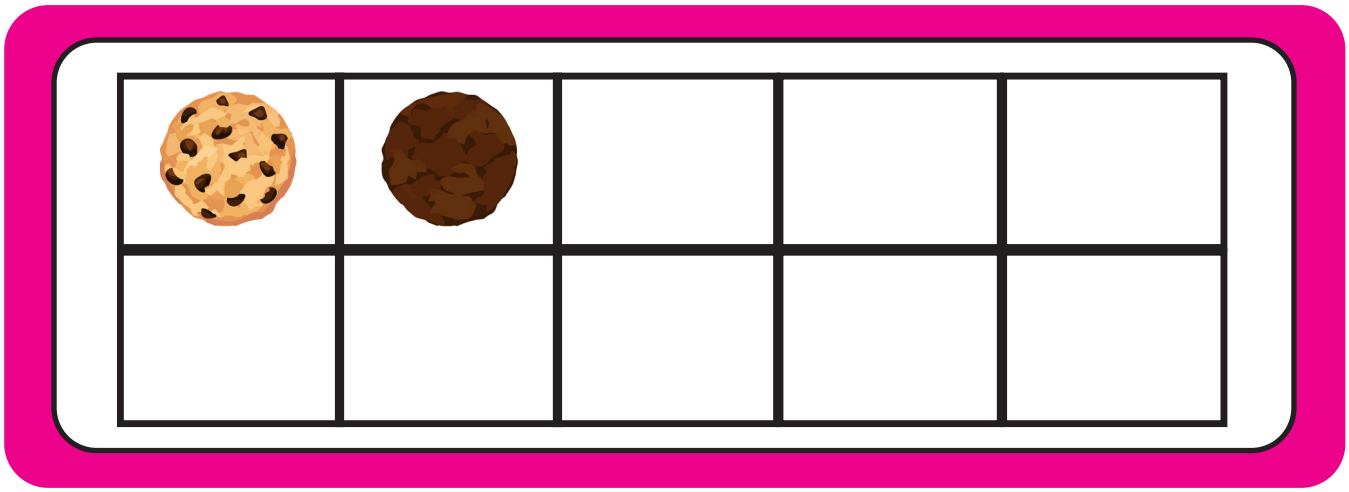

How many more to 10?

1	8	5

How many more to 10?

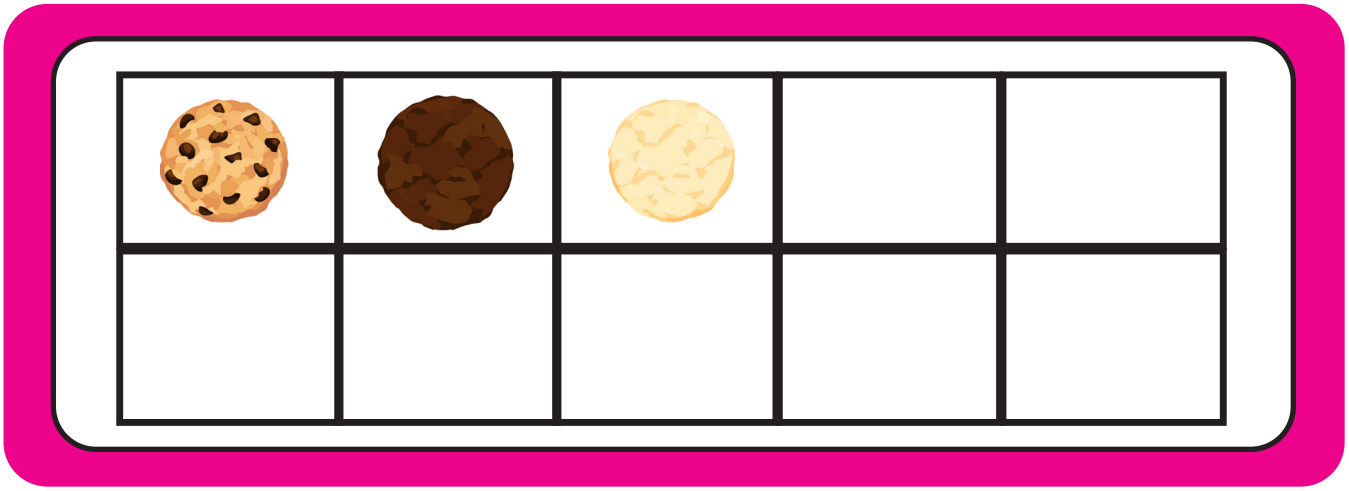

2	7	1

How many more to 10?

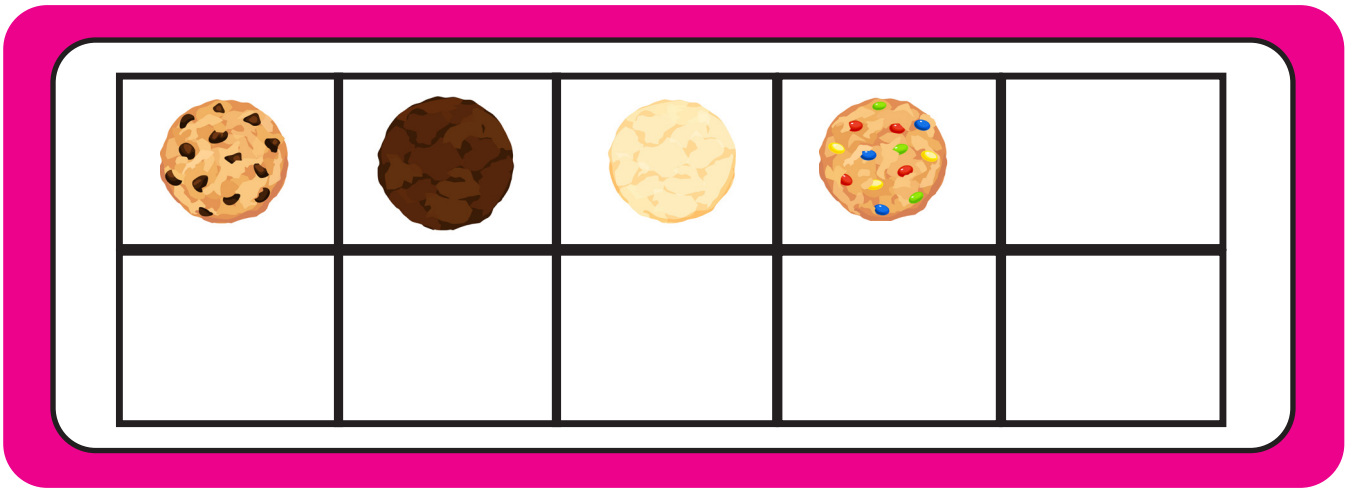

6	2	8

How many more to 10?

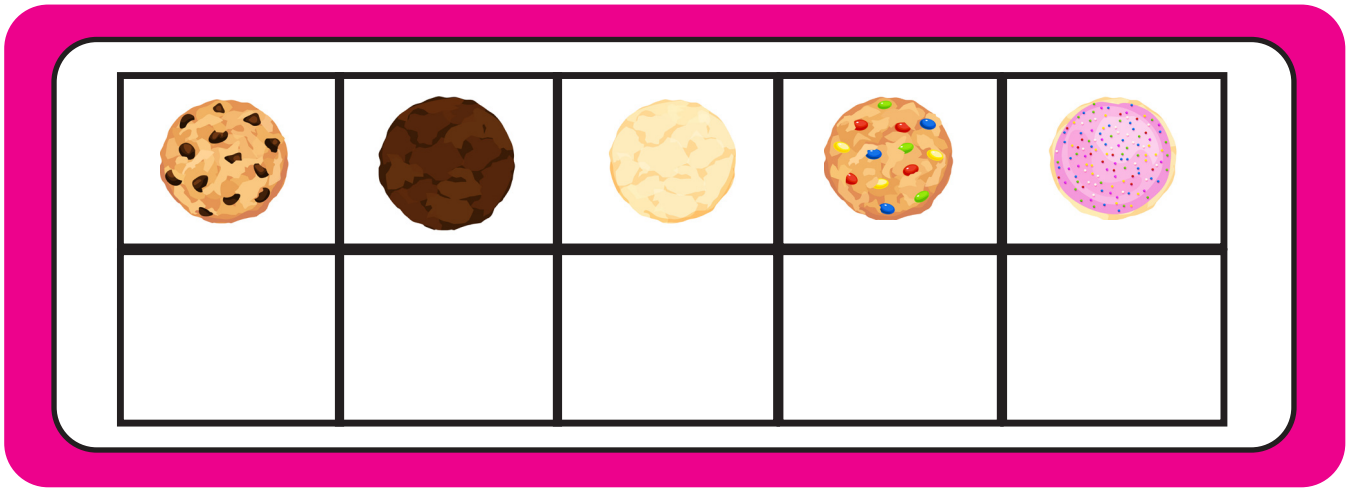

6	5	3

How many more to 10?

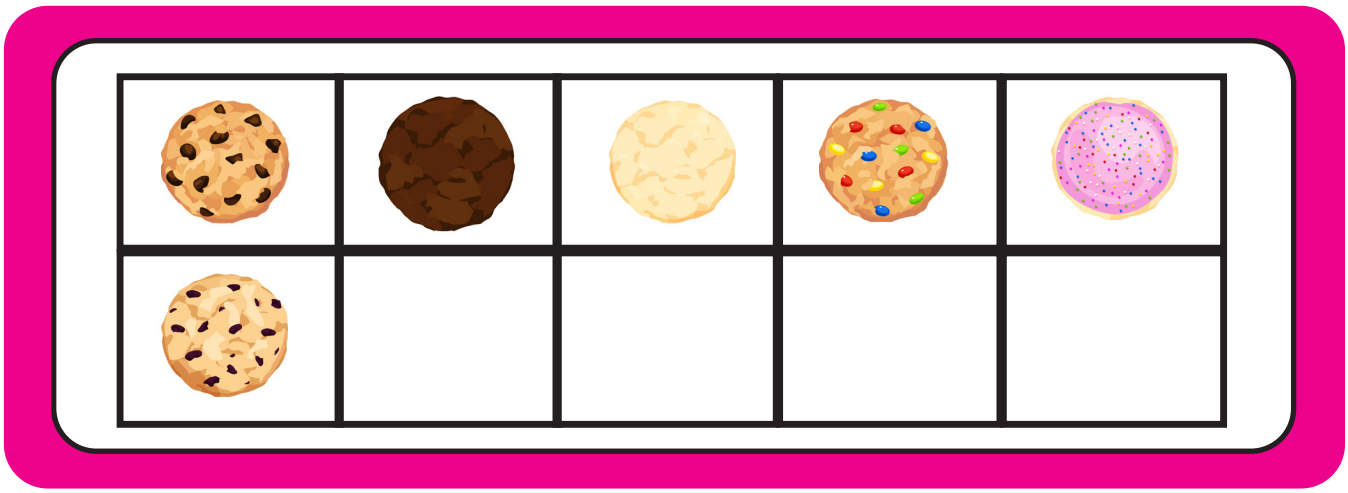

1	3	4

How many more to 10?

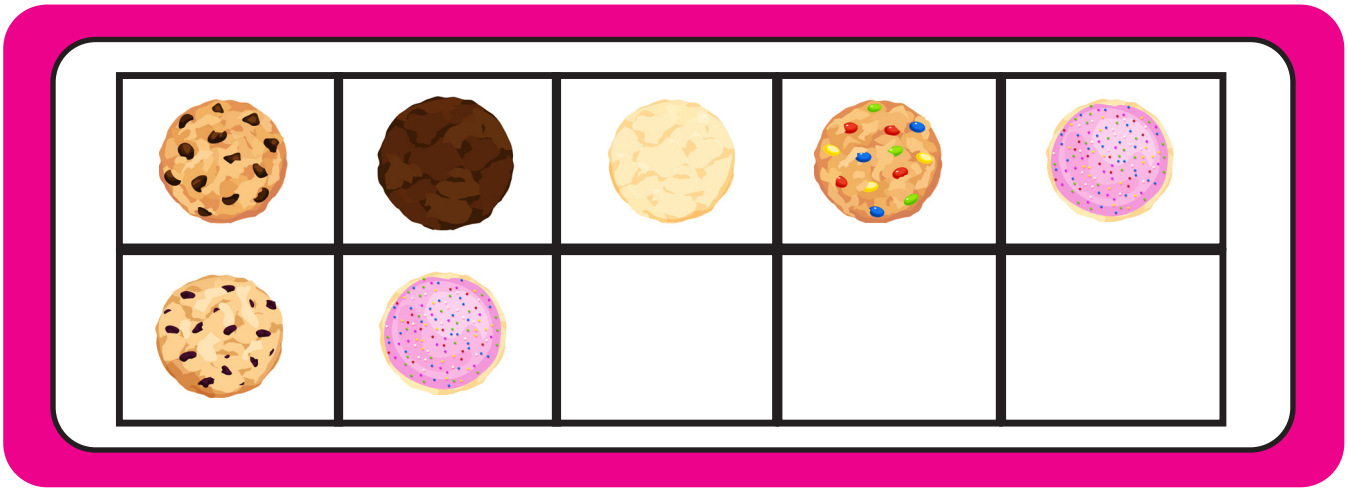

7	3	2

How many more to 10?

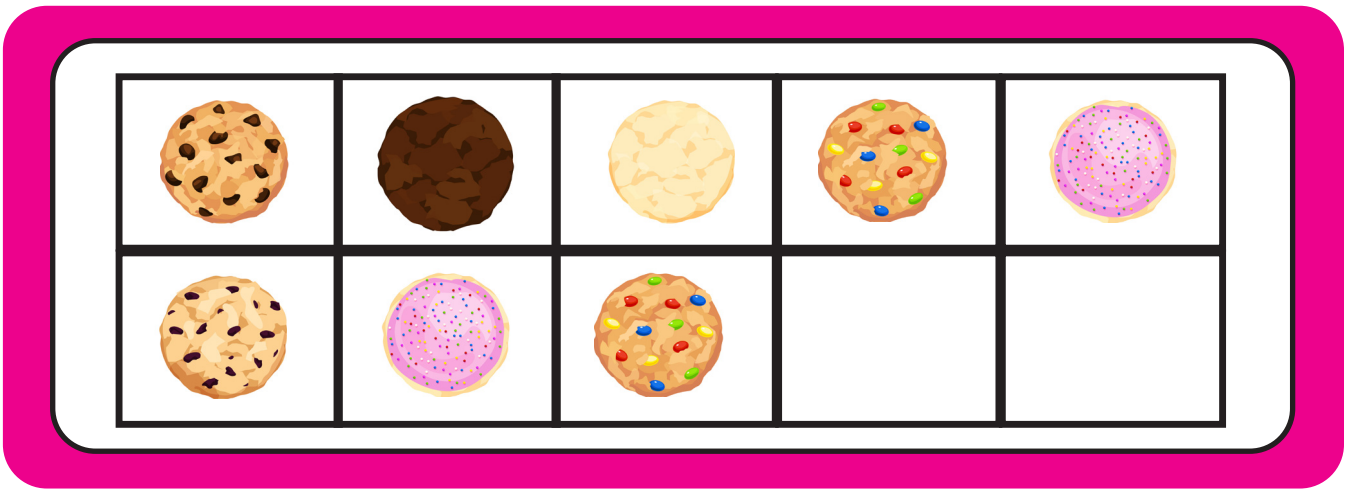

2	1	7

How many more to 10?

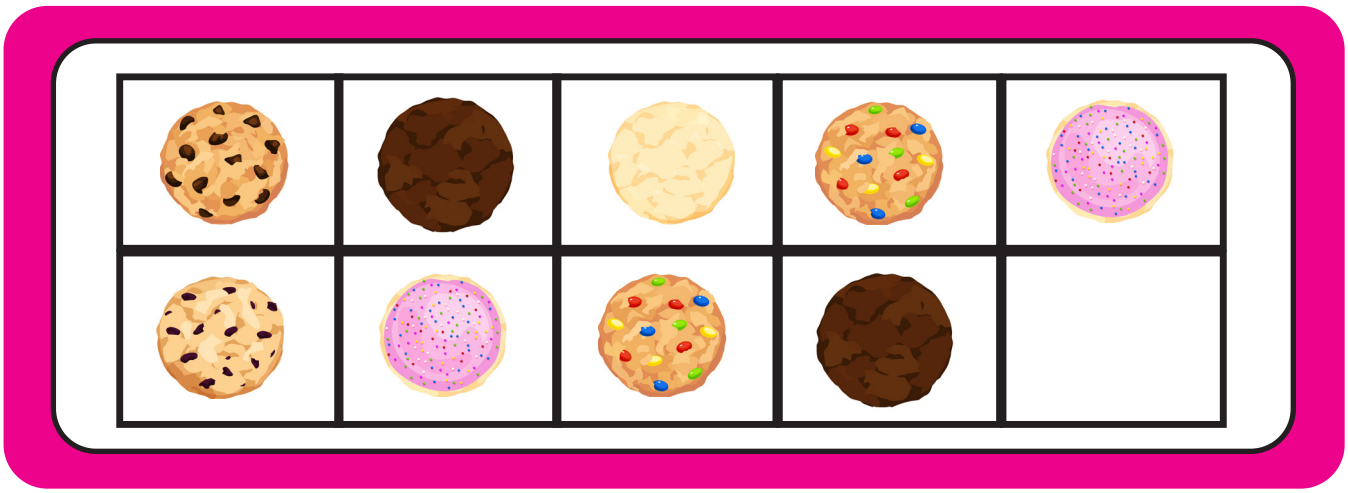

1	9	0

How many more to 10?

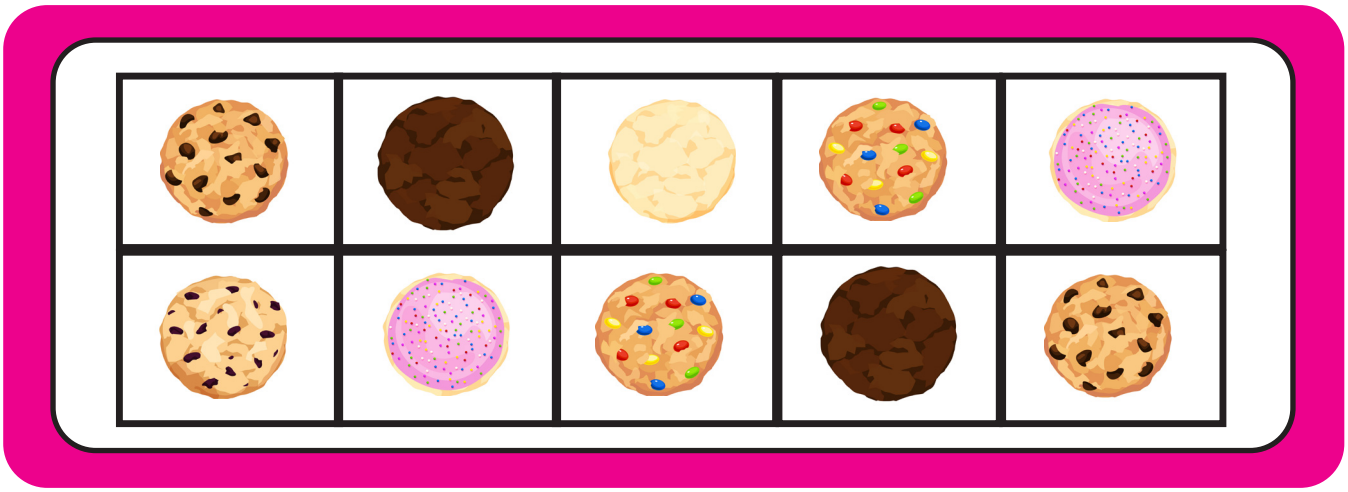

10	0	1

HÖW MANY

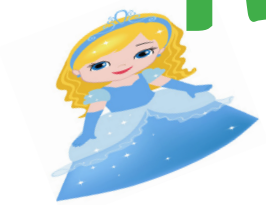

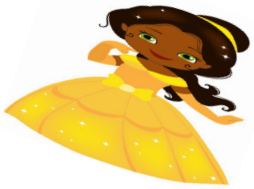

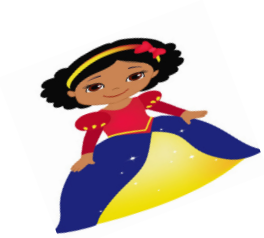

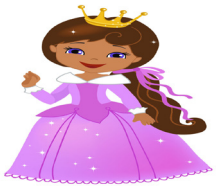

Möre tö

10?

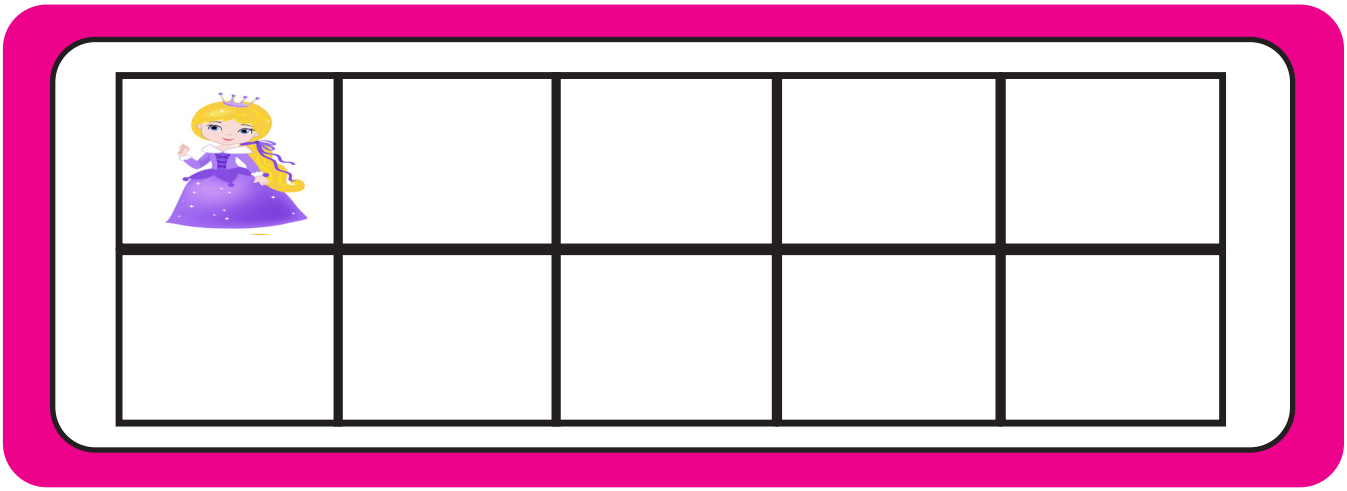

How many more to 10?

9	1	5

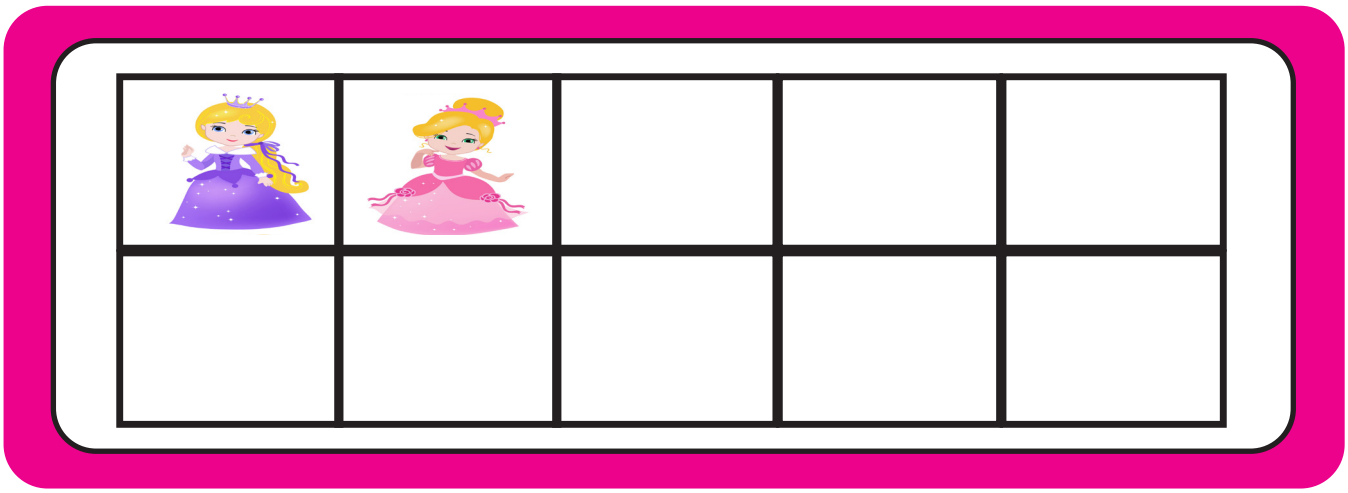

How many more to 10?

2	7	8

How many more to 10?

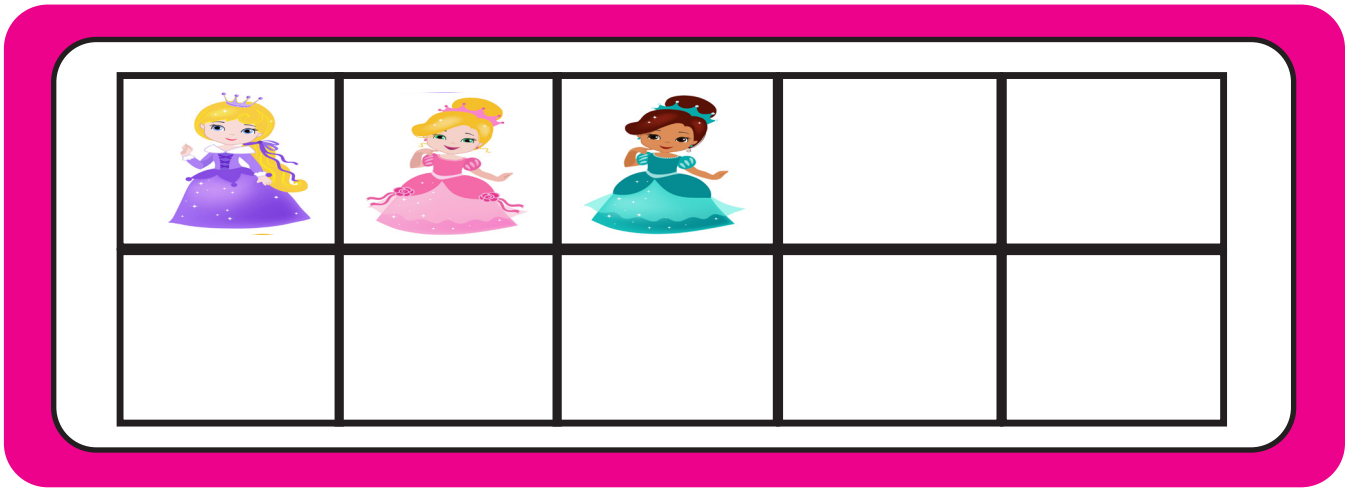

3	7	6

How many more to 10?

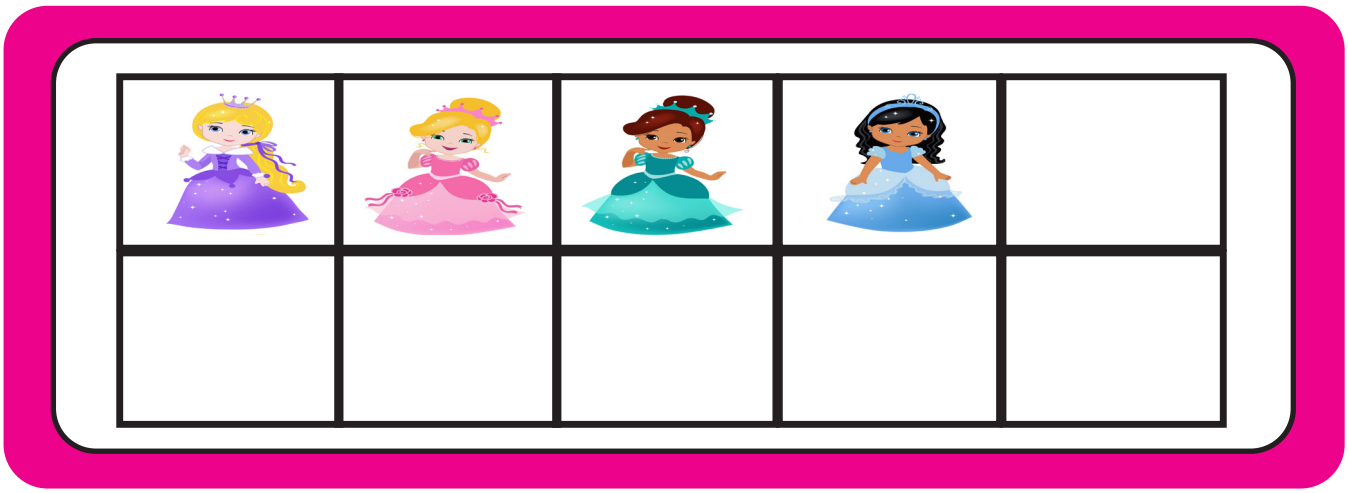

4	6	5

How many more to 10?

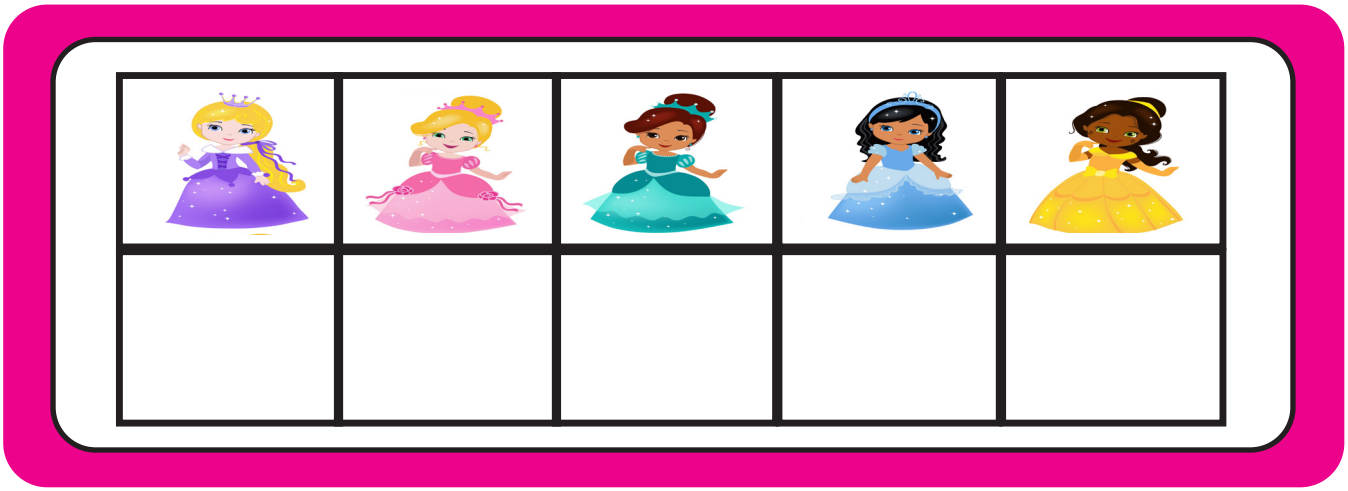

4	5	7

How many more to 10?

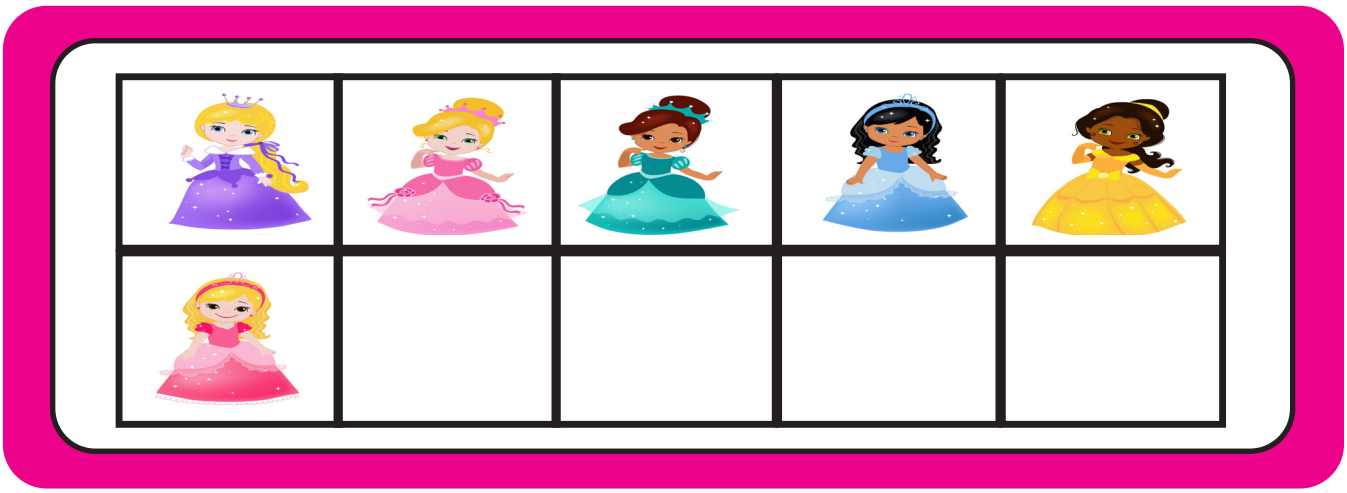

0	9	4

How many more to 10?

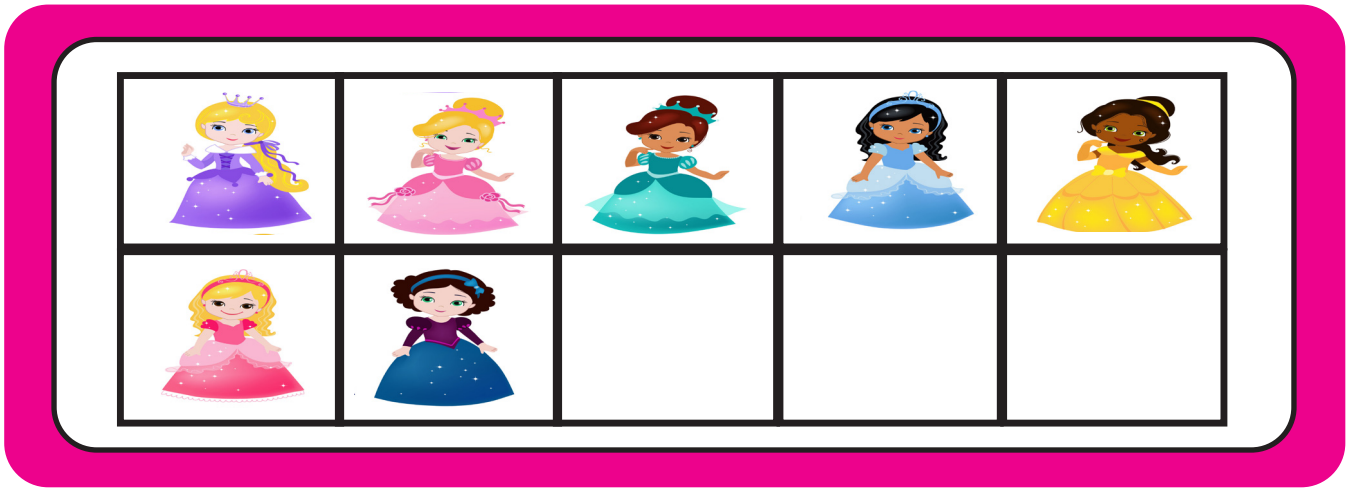

8	3	6

How many more to 10?

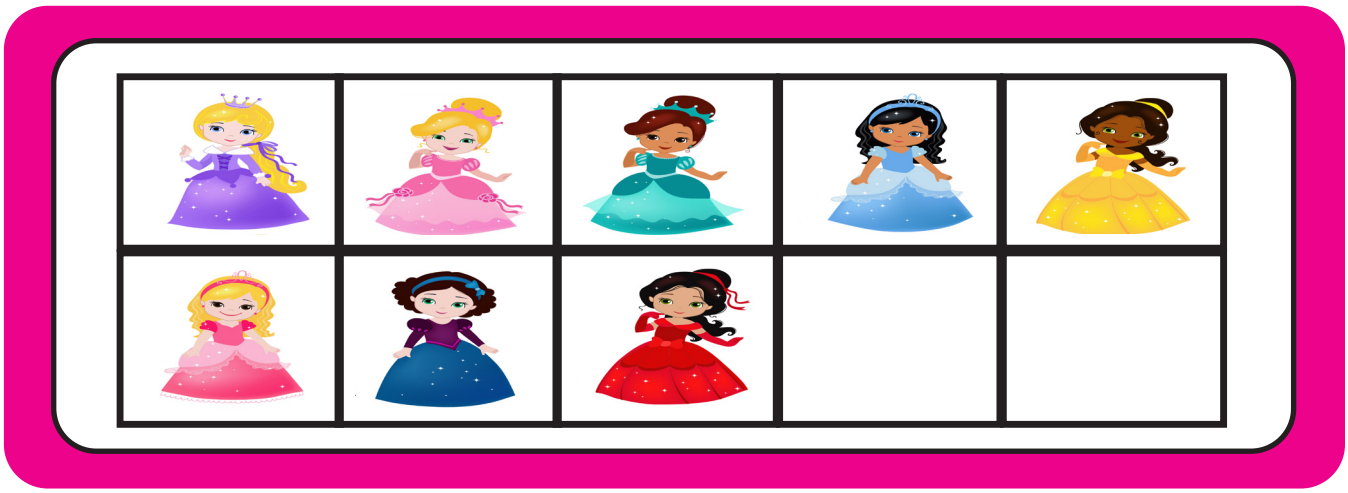

5	7	2

How many more to 10?

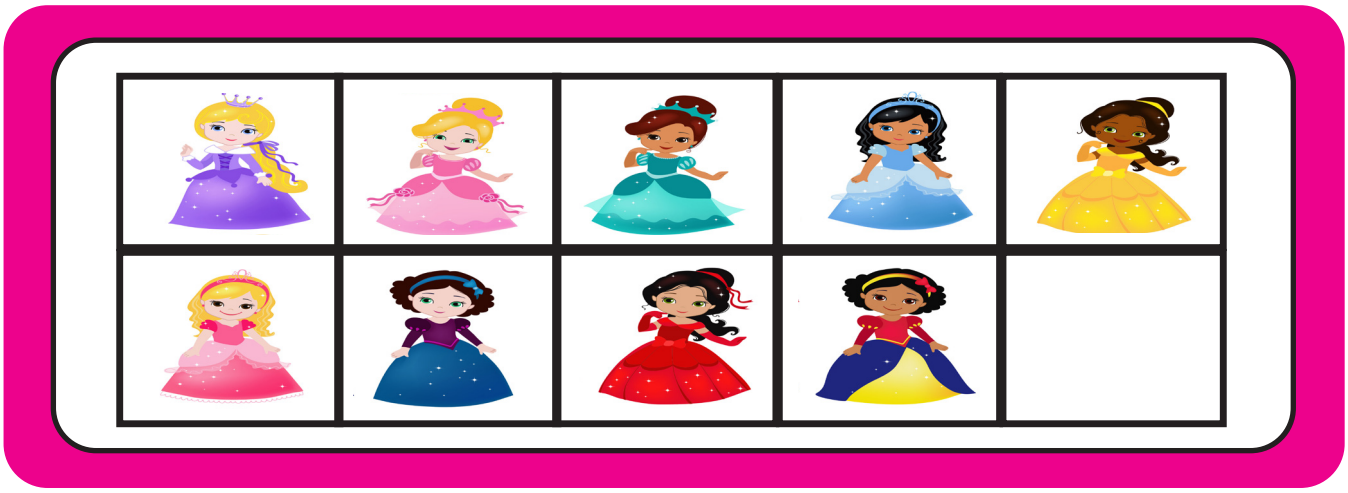

5	1	9

How many more to 10?

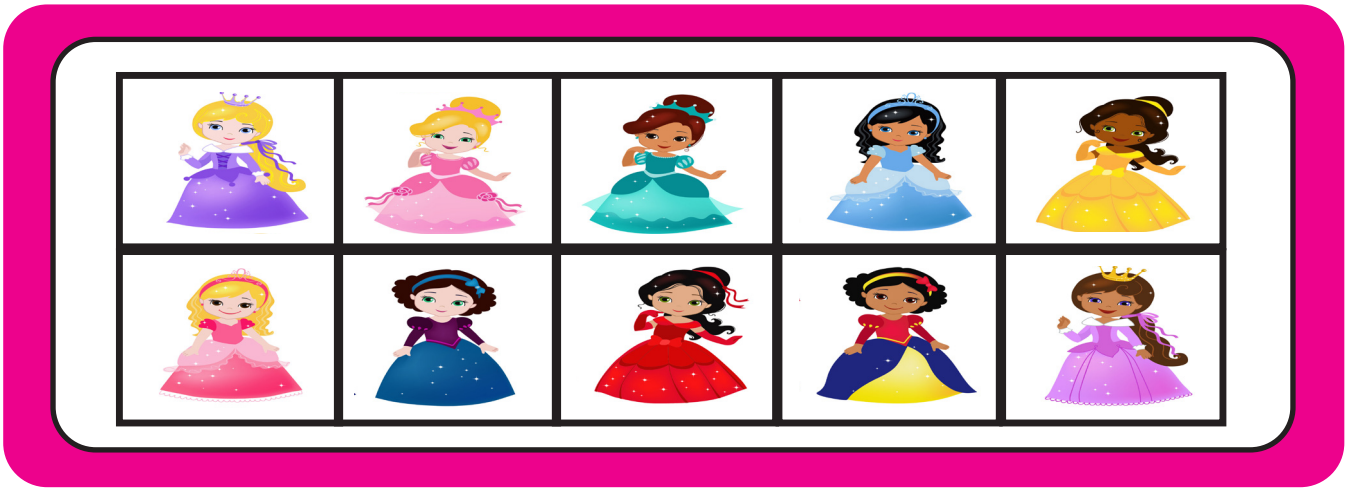

2	0	10

How many more to 10?

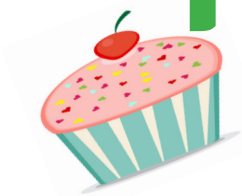

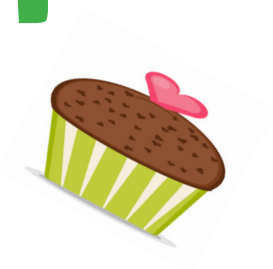

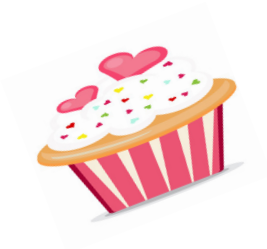

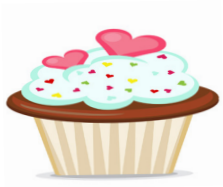

How many more to 10?

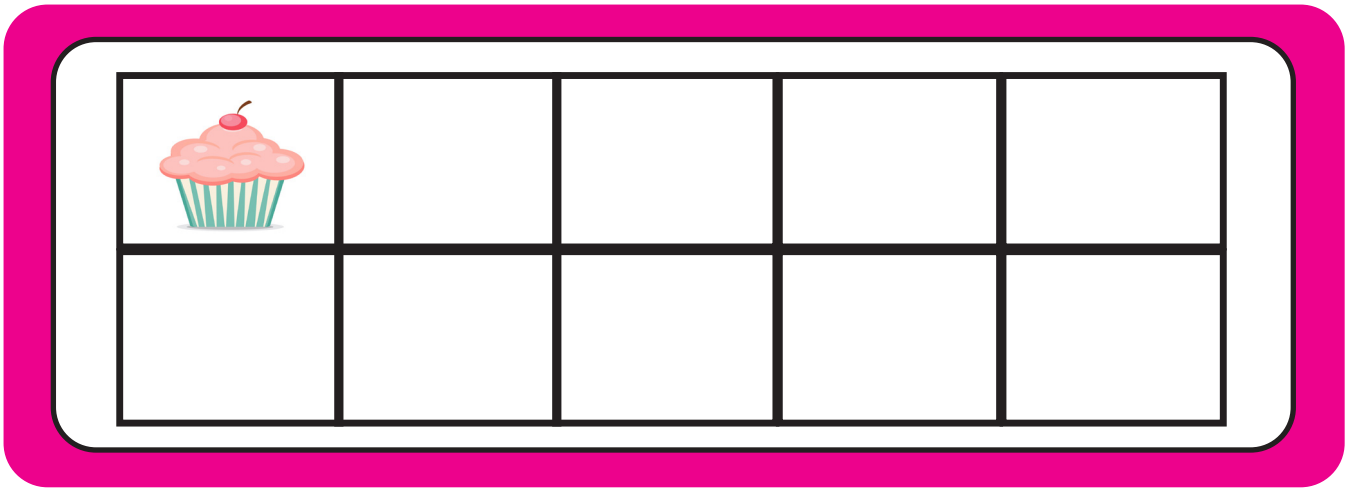

0	9	1

How many more to 10?

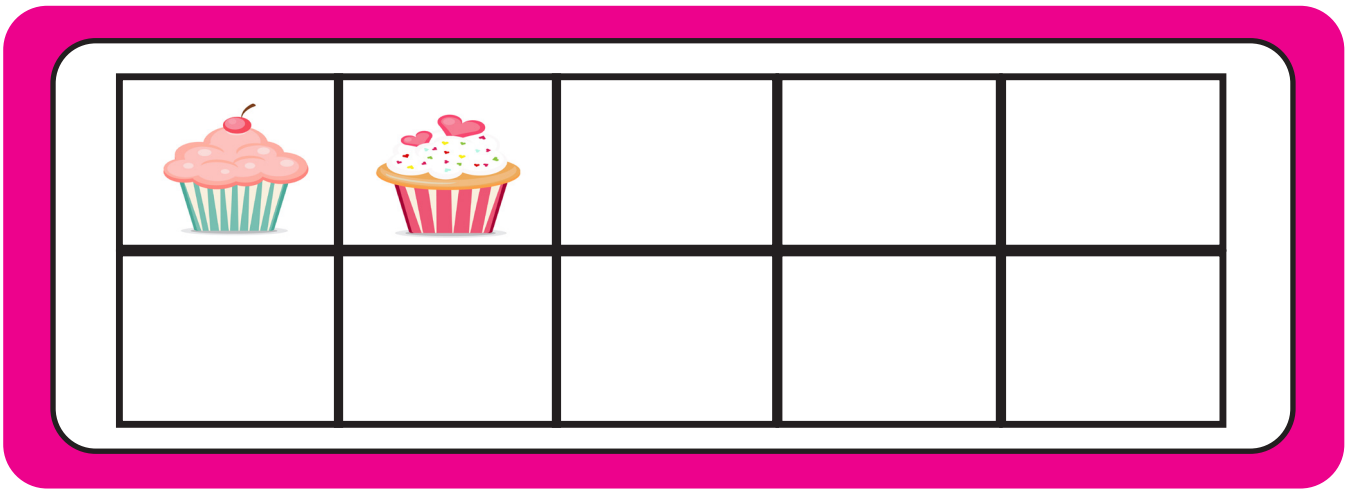

4	8	2

How many more to 10?

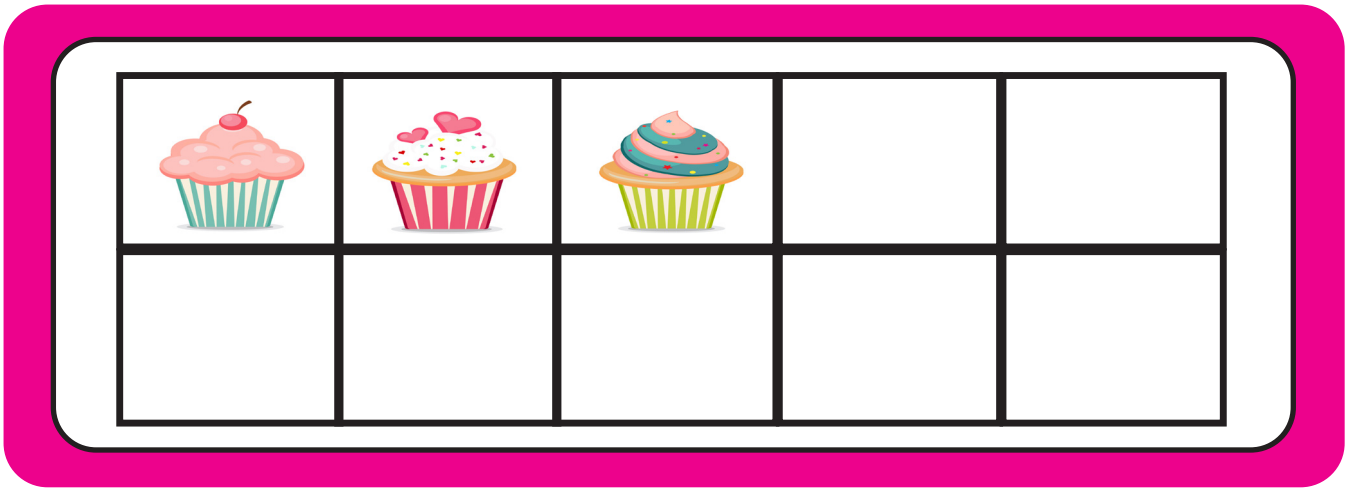

7	3	1

How many more to 10?

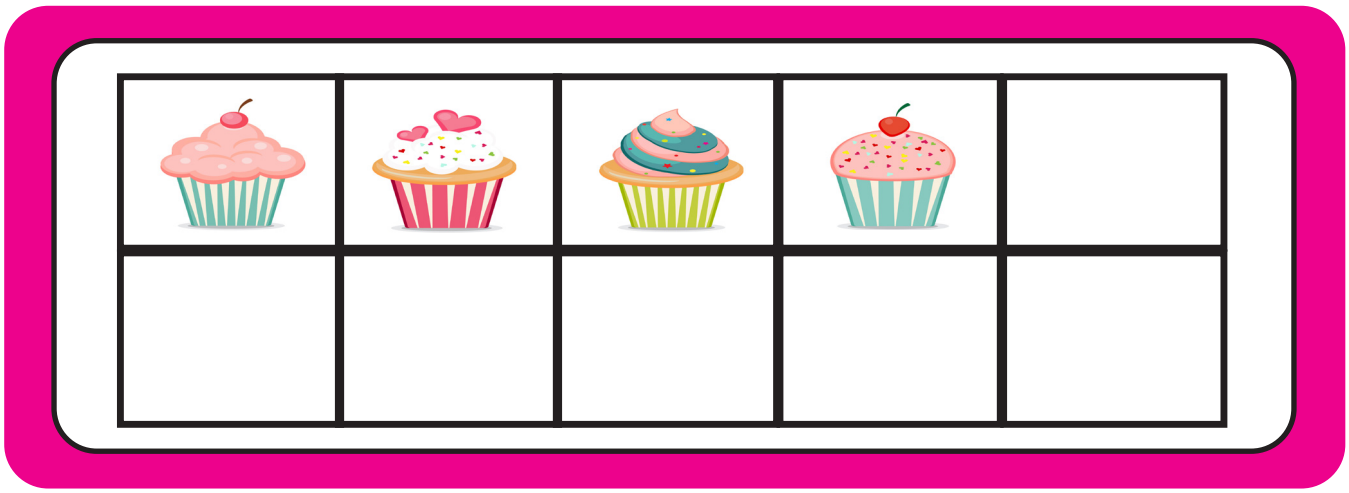

5	6	4

How many more to 10?

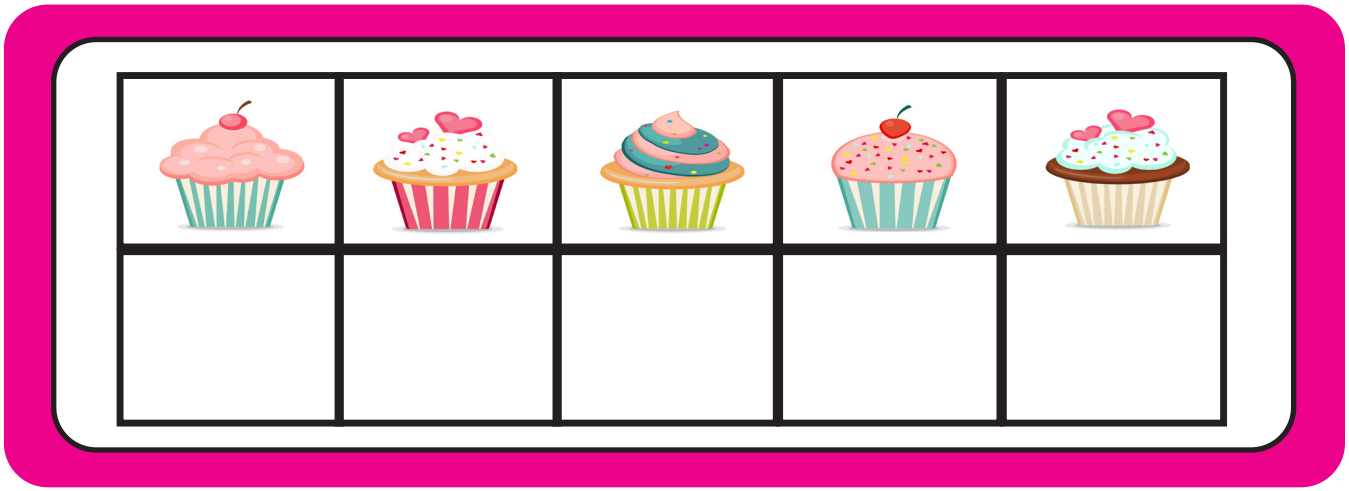

4	8	5

How many more to 10?

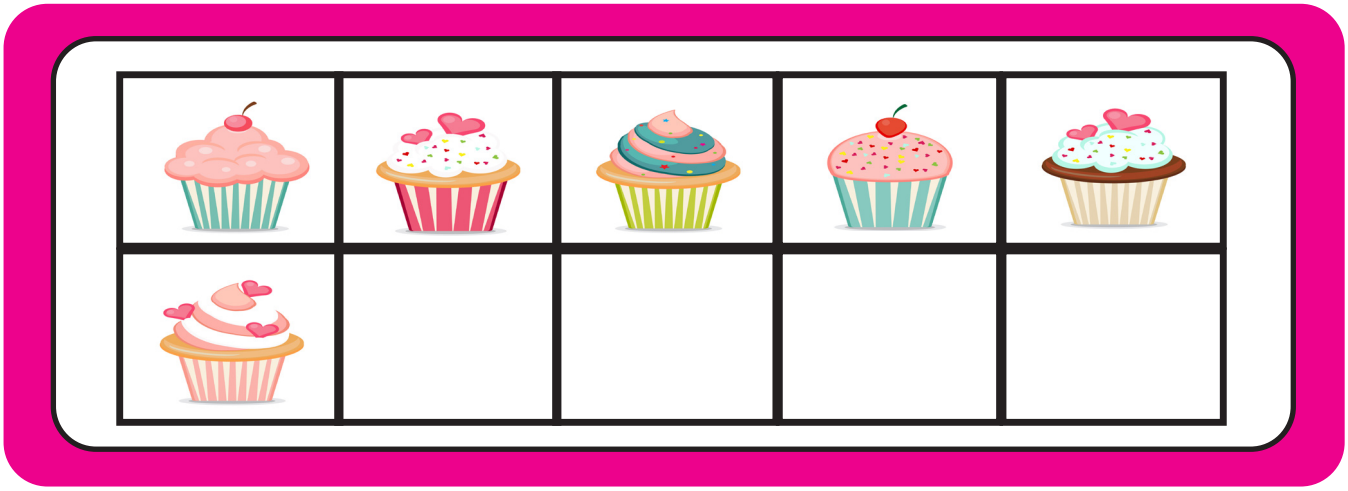

5	4	7

How many more to 10?

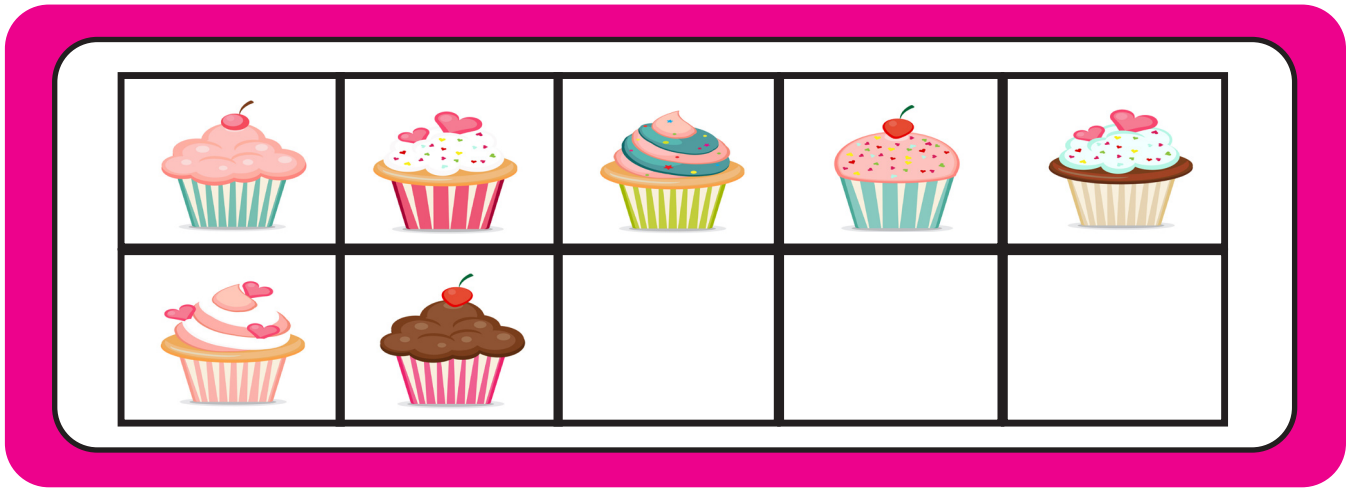

8	3	7

How many more to 10?

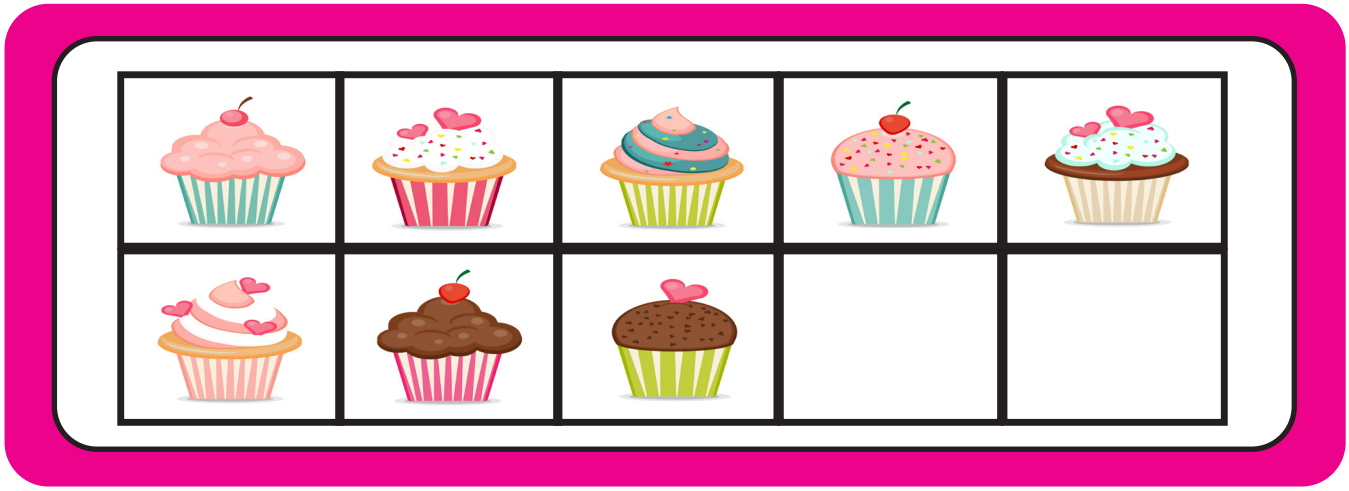

4	2	0

How many more to 10?

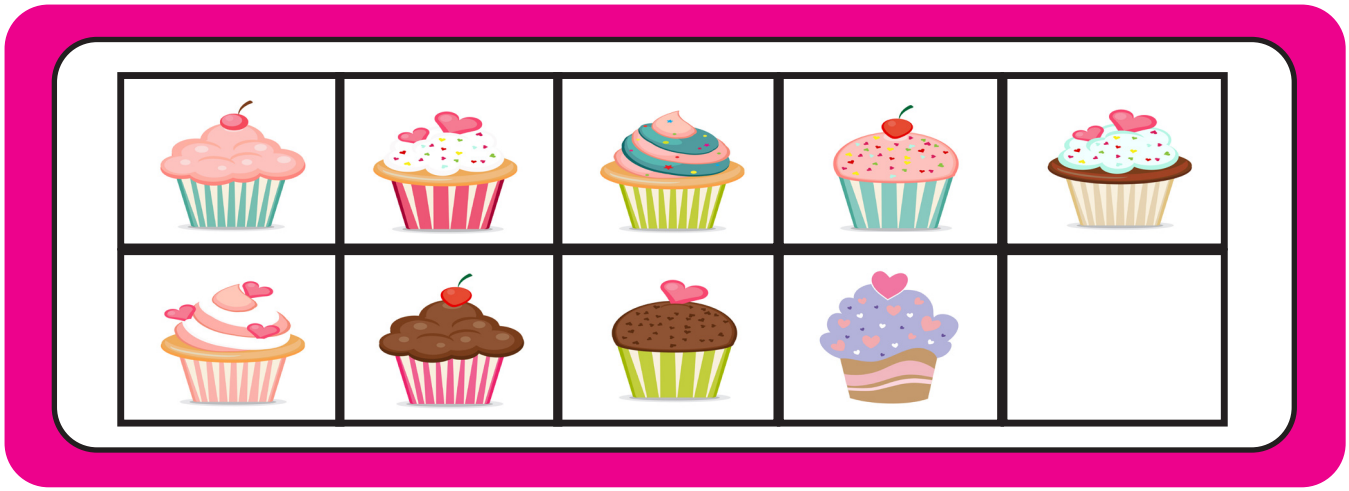

1	4	9

How many more to 10?

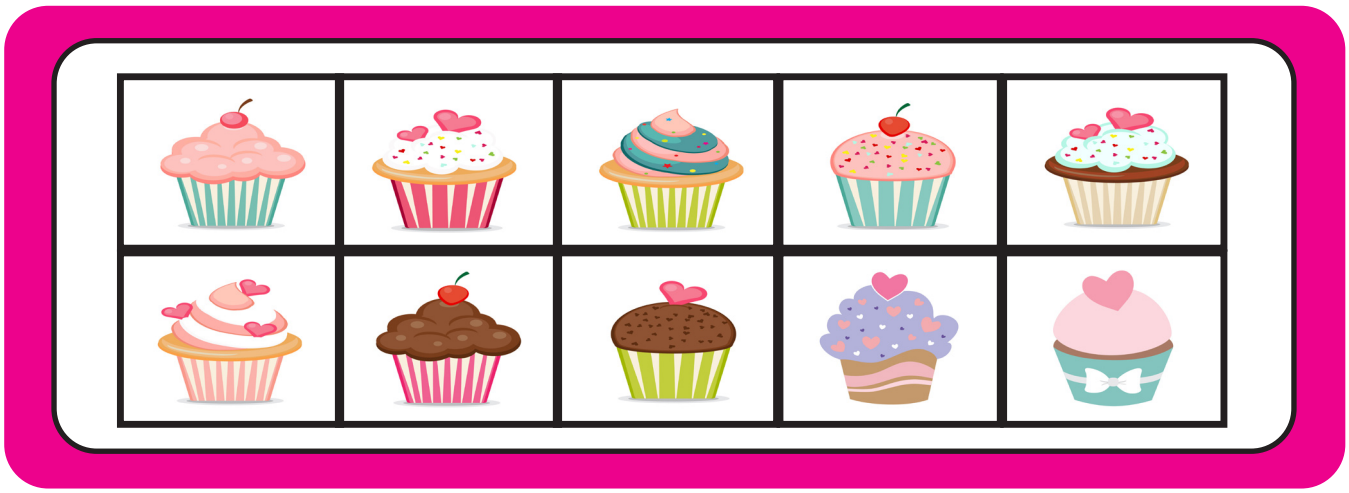

7	10	0

HÖW MANY

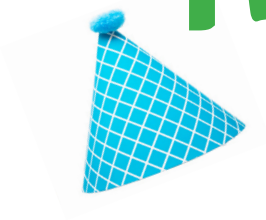

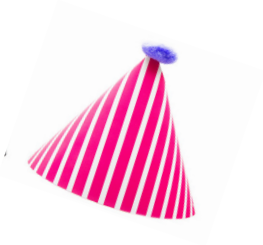

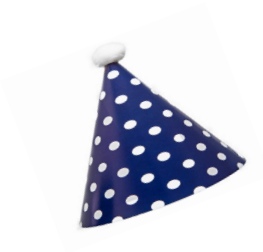

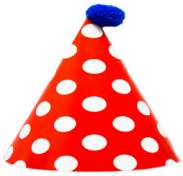

Möre tö

10?

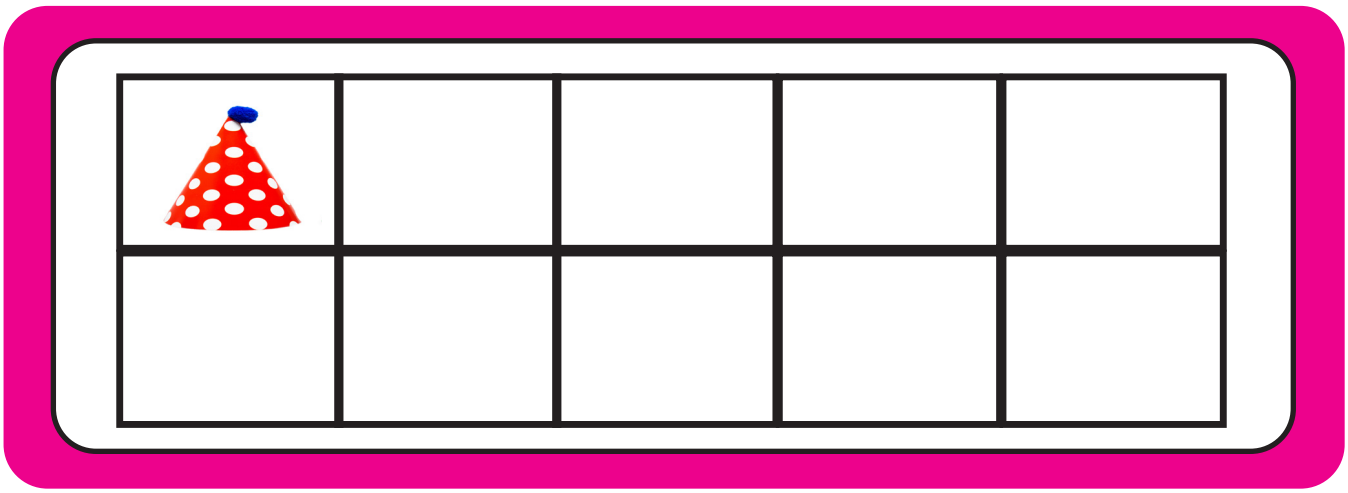

How many more to 10?

2	9	0

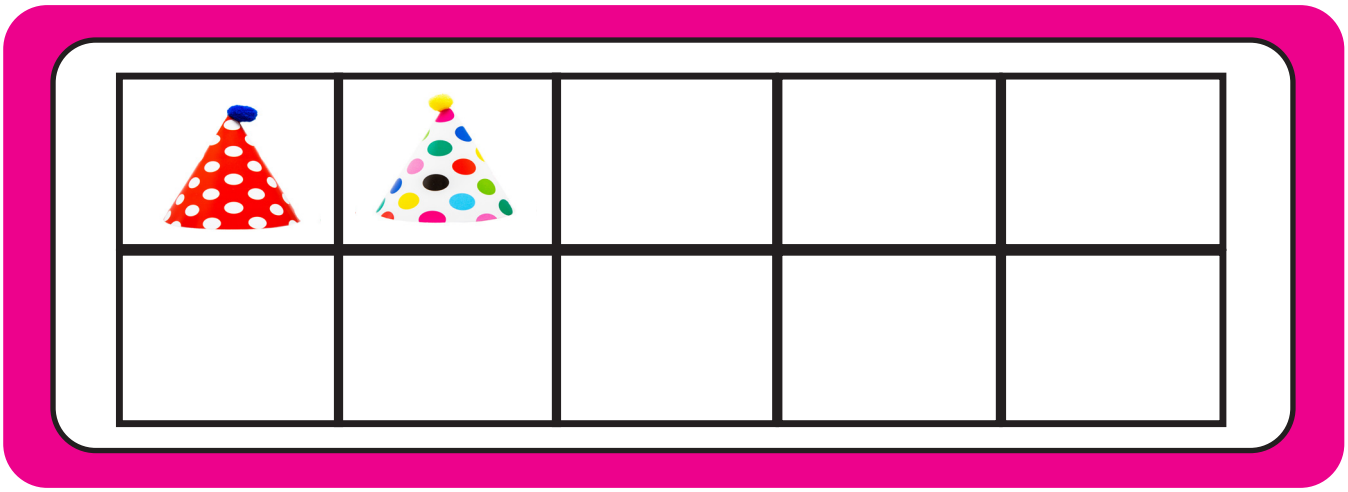

How many more to 10?

4	5	8

How many more to 10?

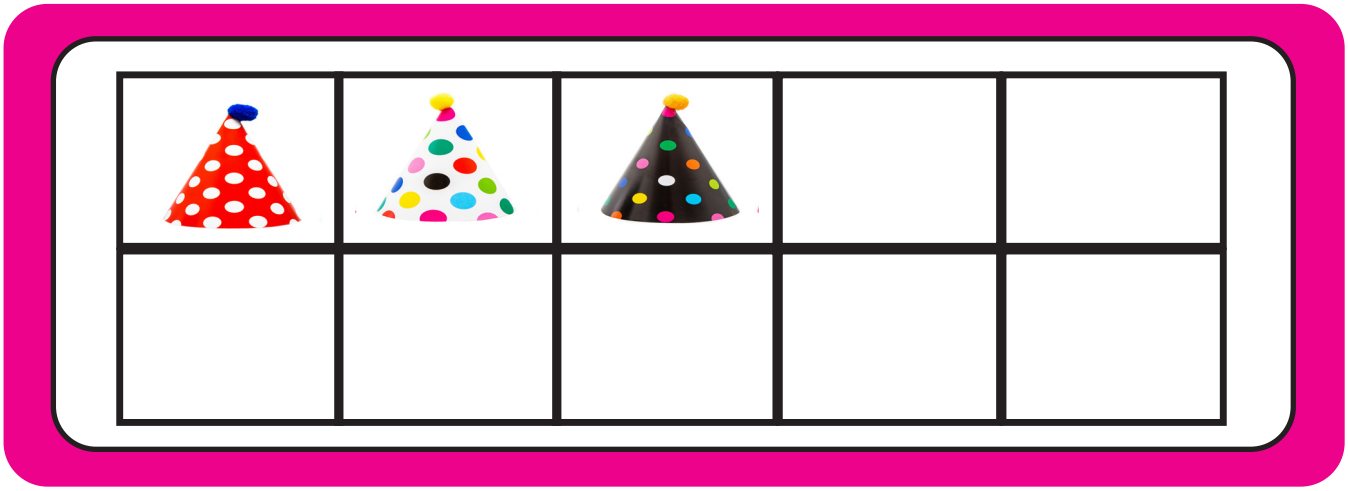

2	1	7

How many more to 10?

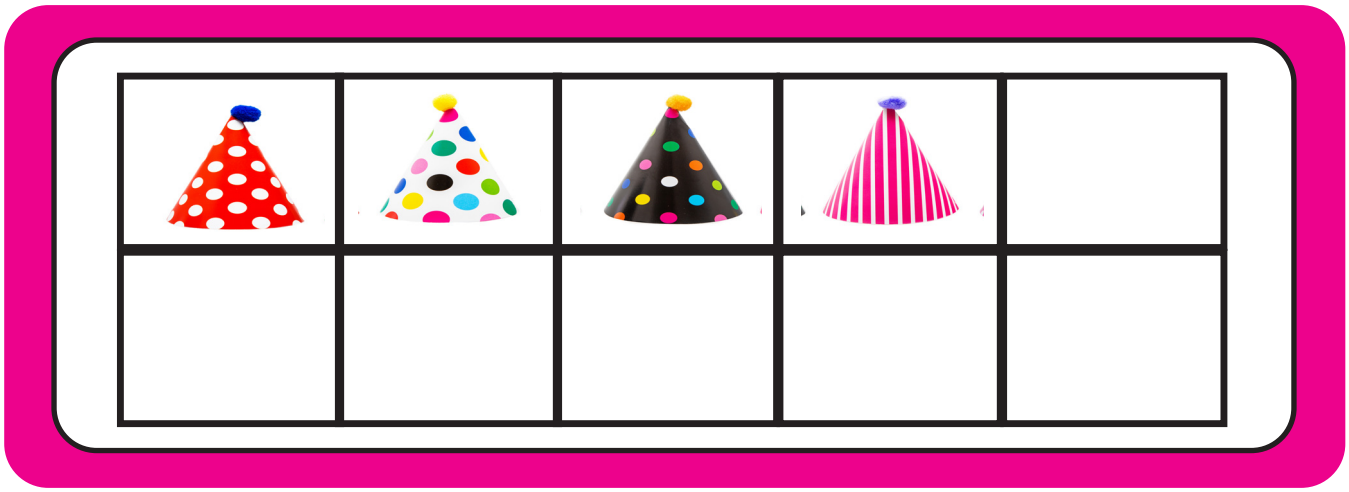

7	6	2

How many more to 10?

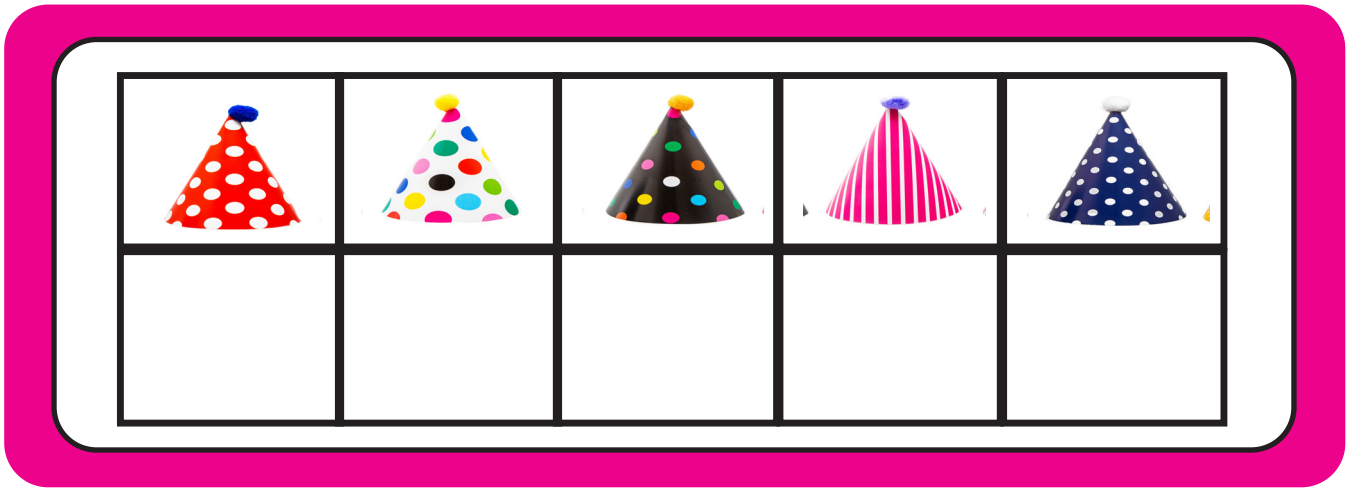

5	7	2

How many more to 10?

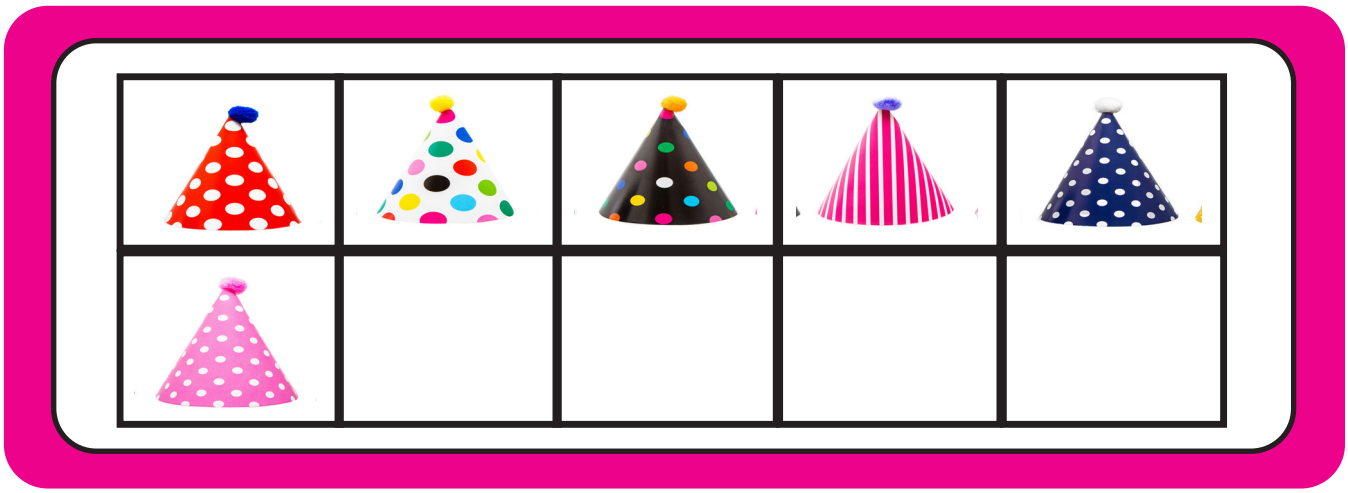

6	4	8

How many more to 10?

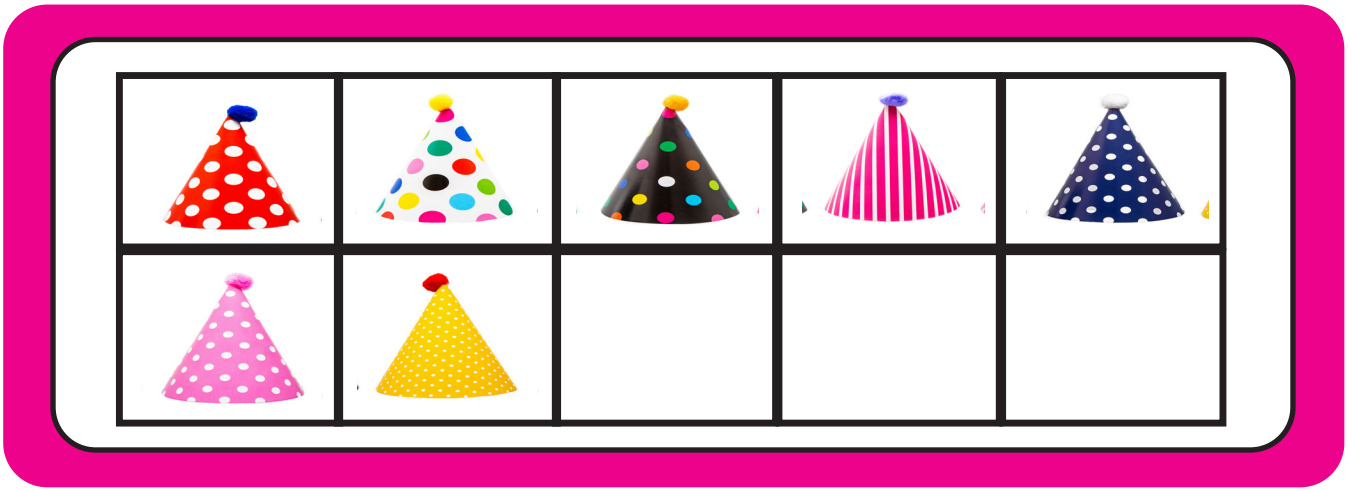

2	0	3

How many more to 10?

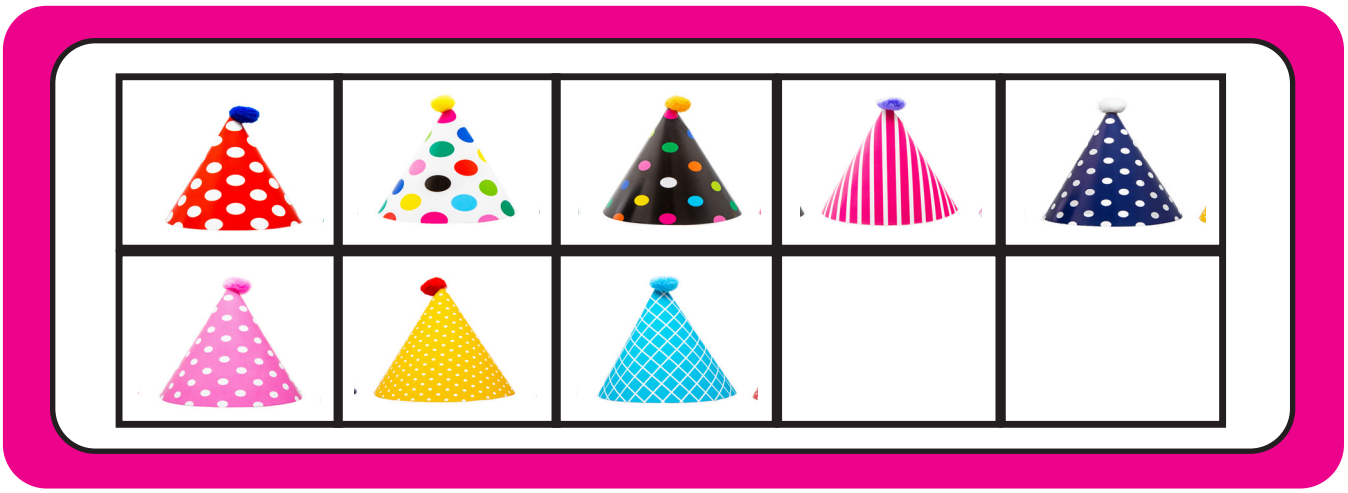

0	2	5

How many more to 10?

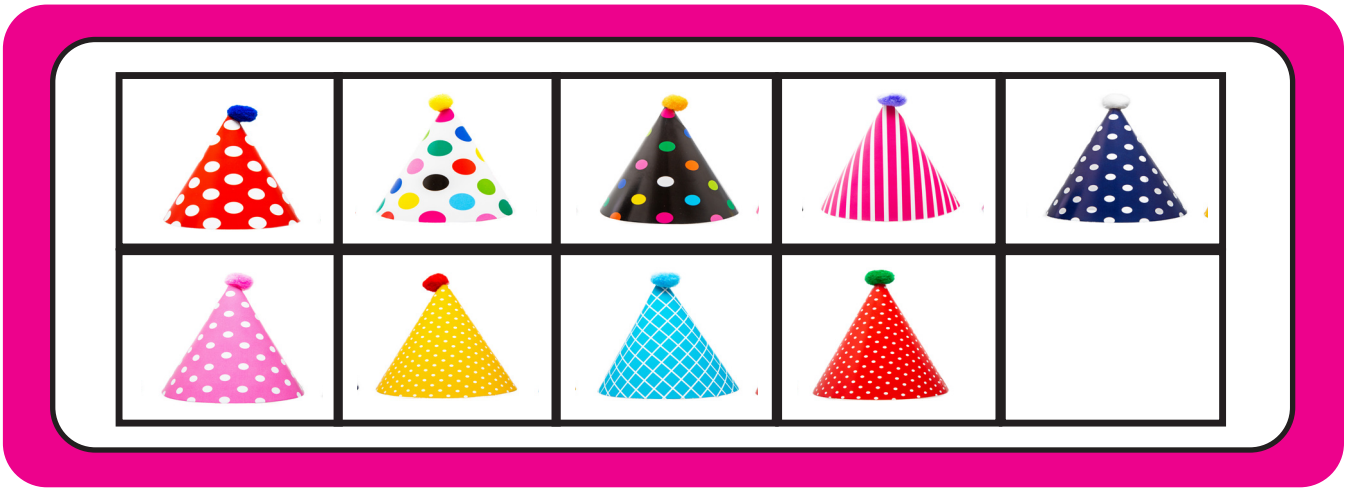

1	0	9

How many more to 10?

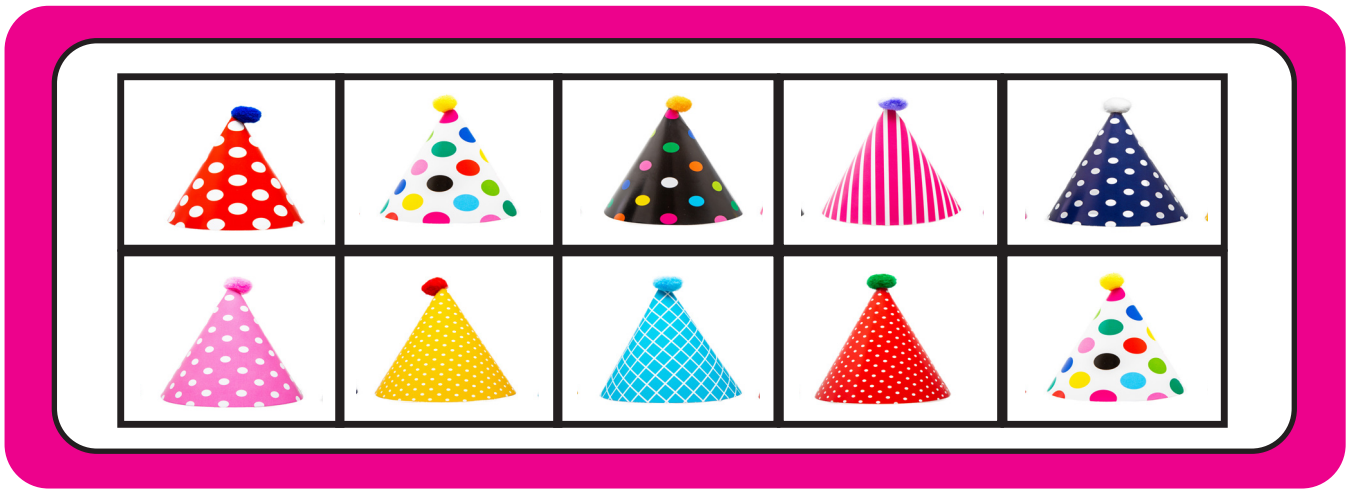

0	10	3

HOW MANY More to 10?

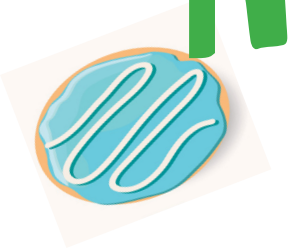

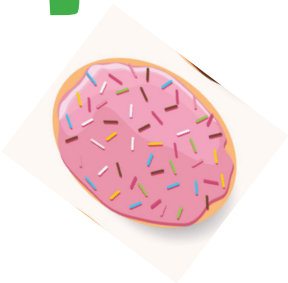

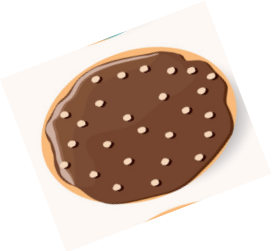

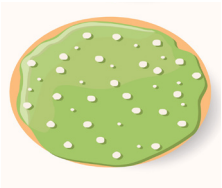

How many more to 10?

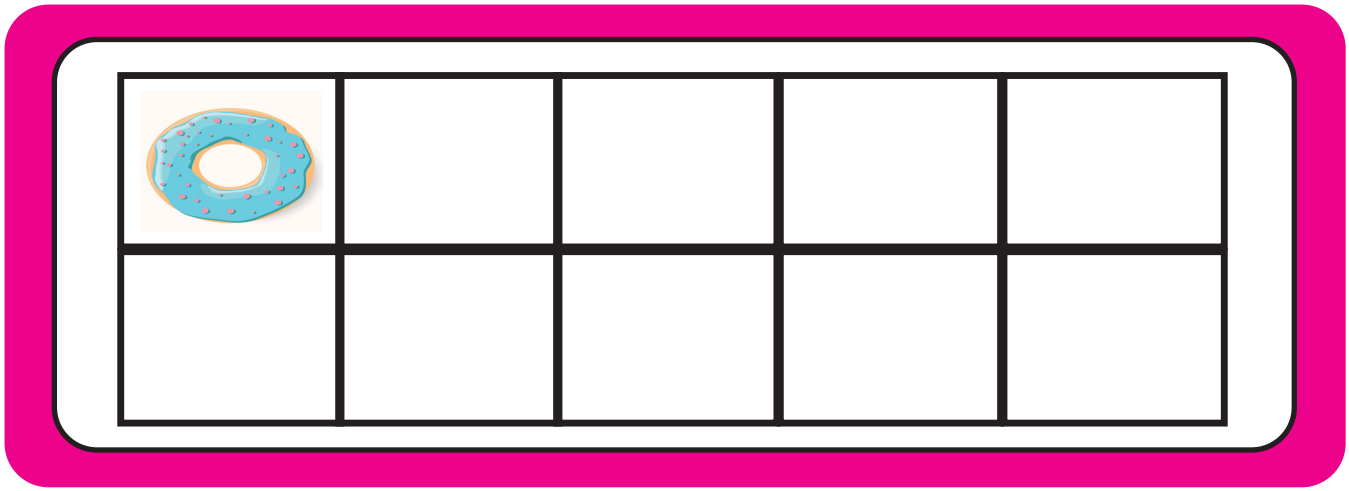

9	1	0

How many more to 10?

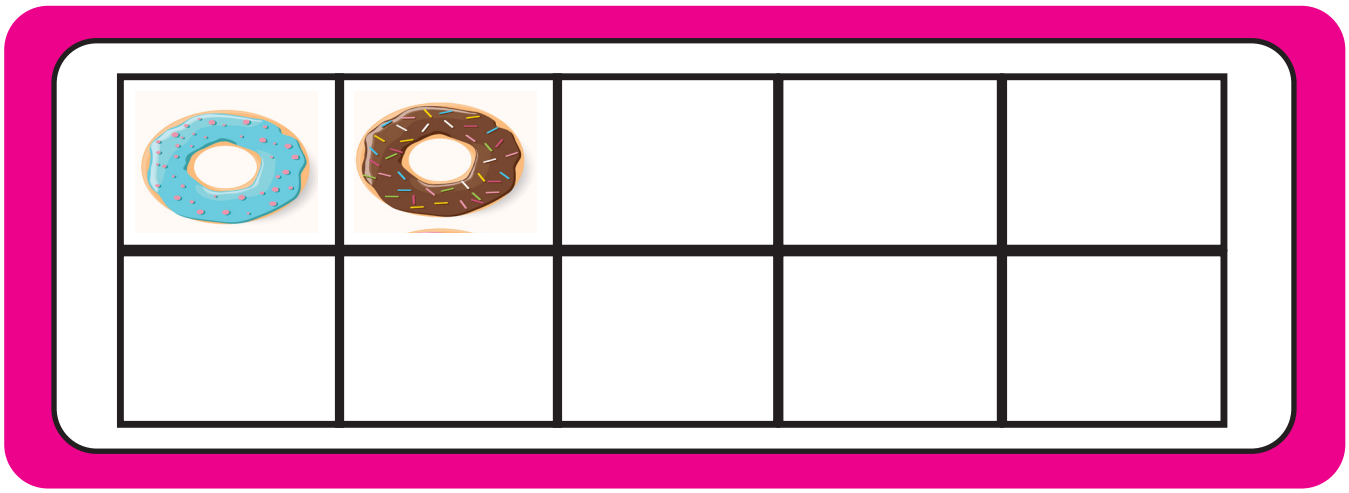

5	8	2

How many more to 10?

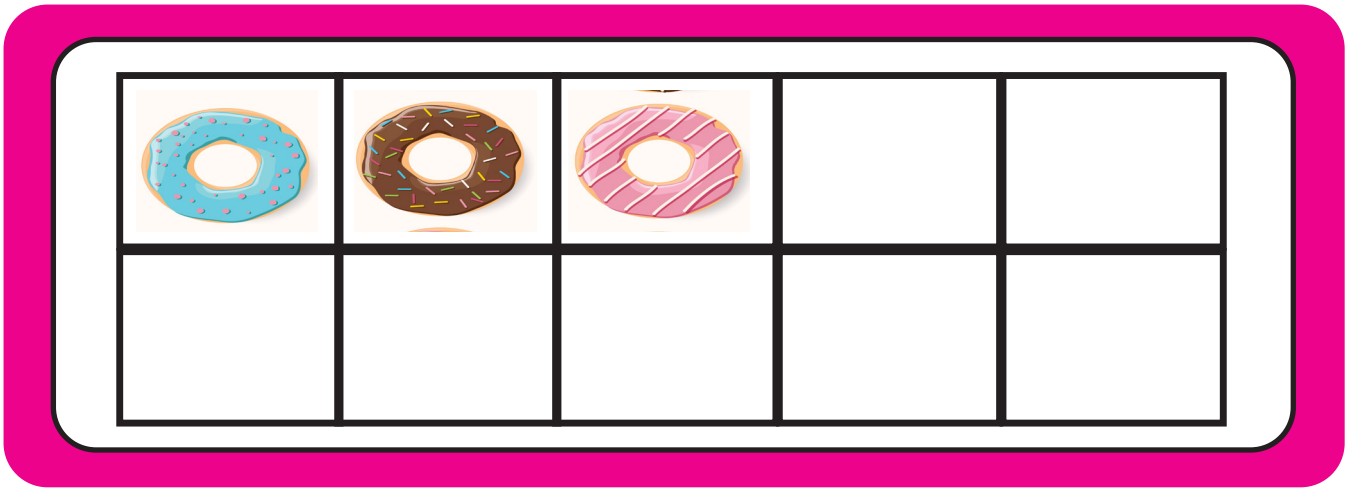

3	7	0

How many more to 10?

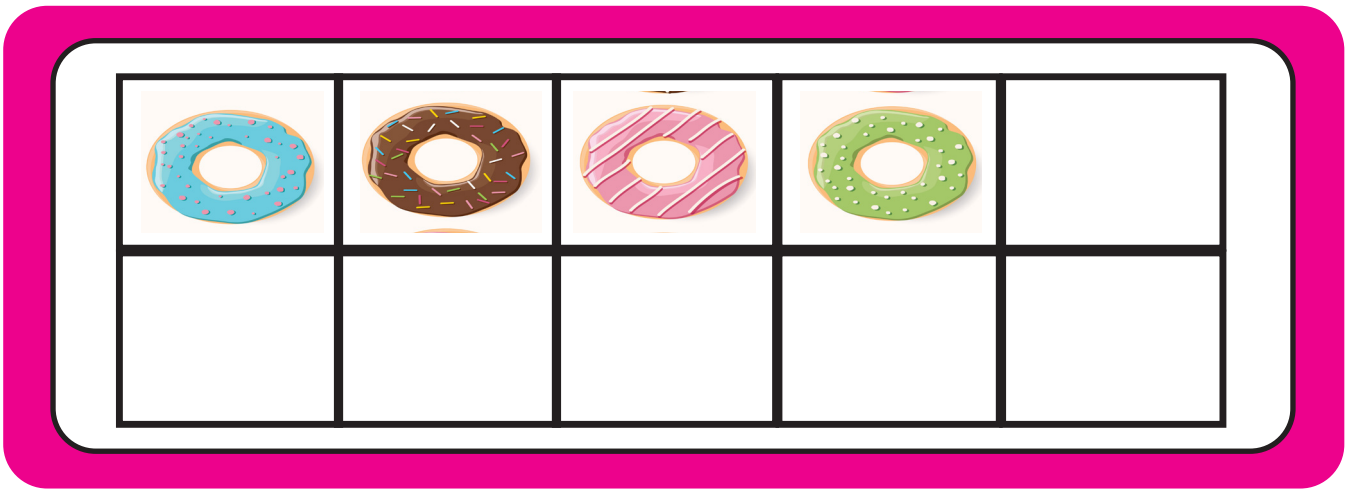

1	6	5

How many more to 10?

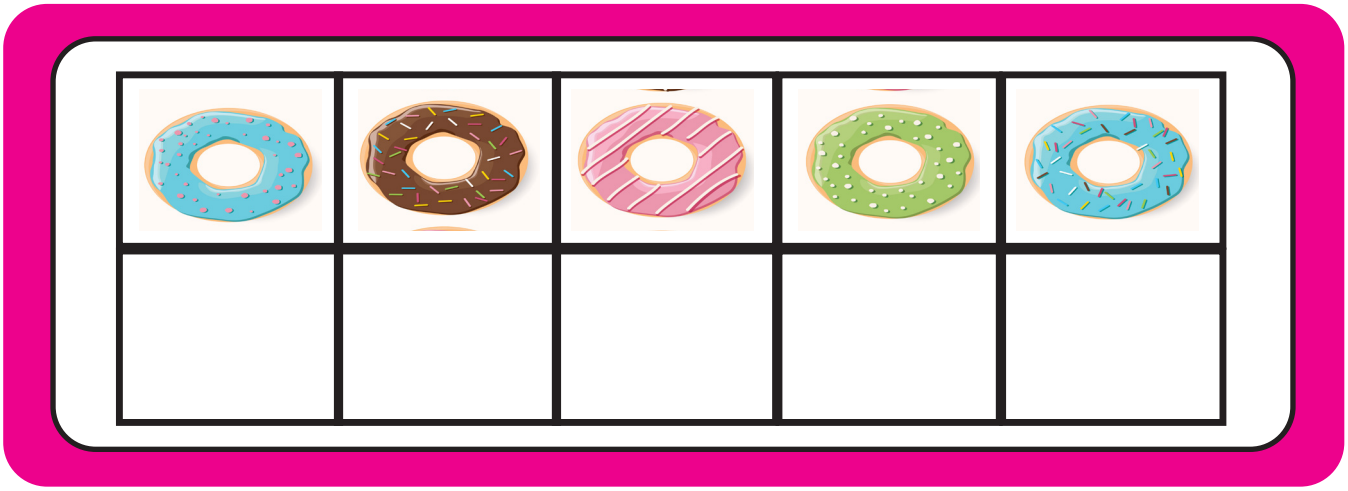

4	7	5

How many more to 10?

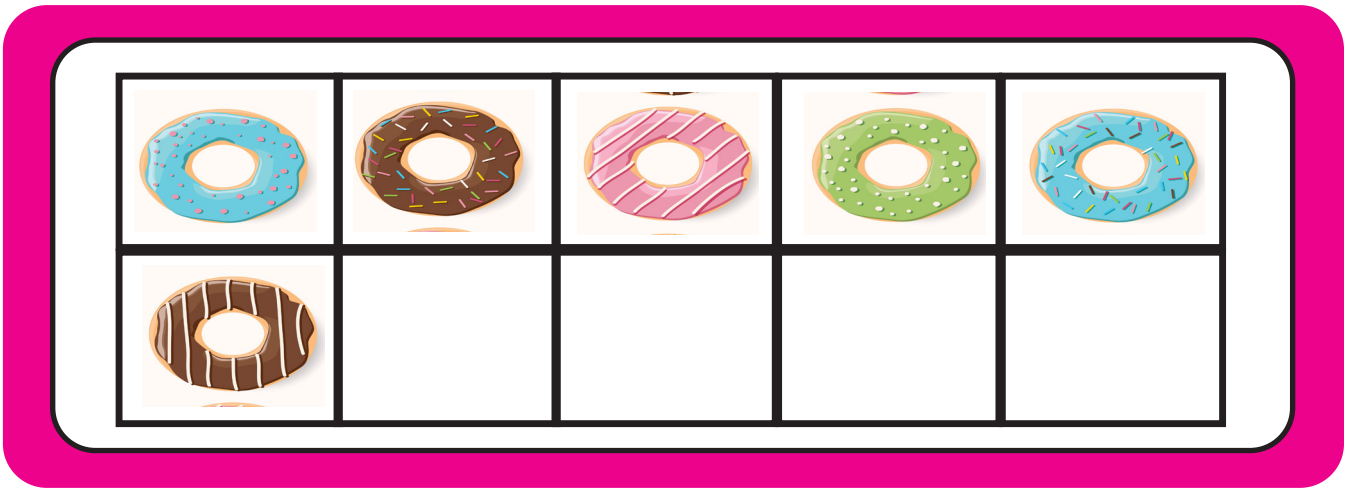

5	4	1

How many more to 10?

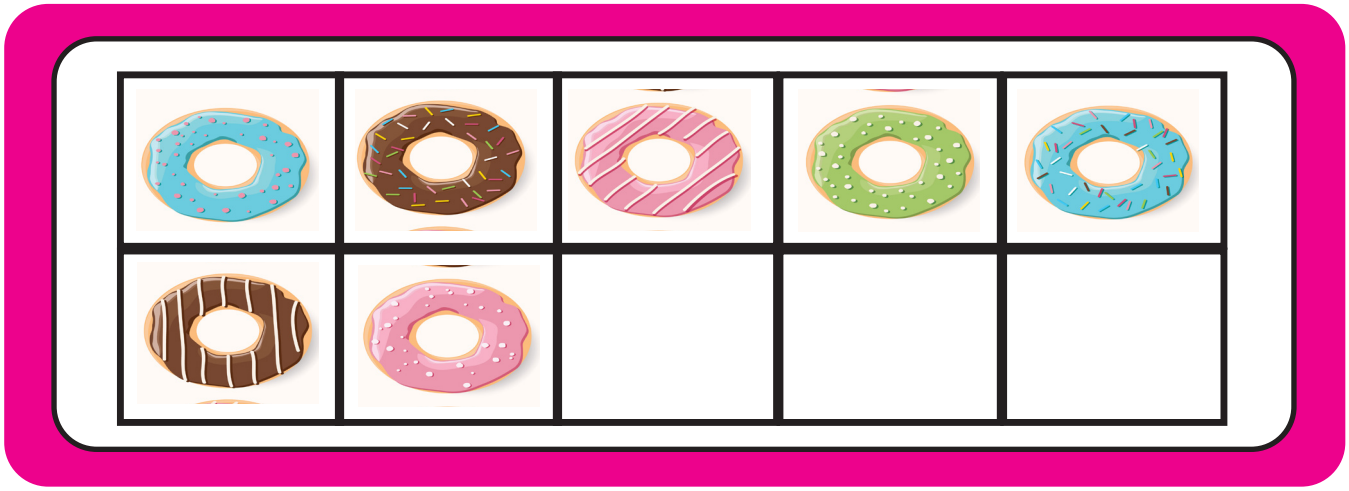

3	2	8

How many more to 10?

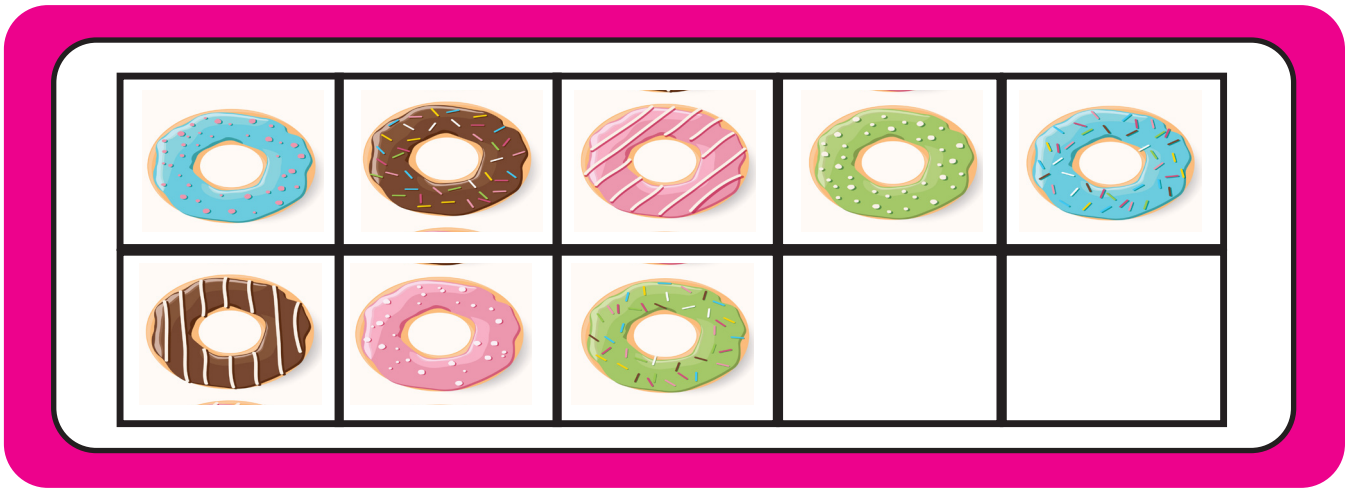

2	1	4

How many more to 10?

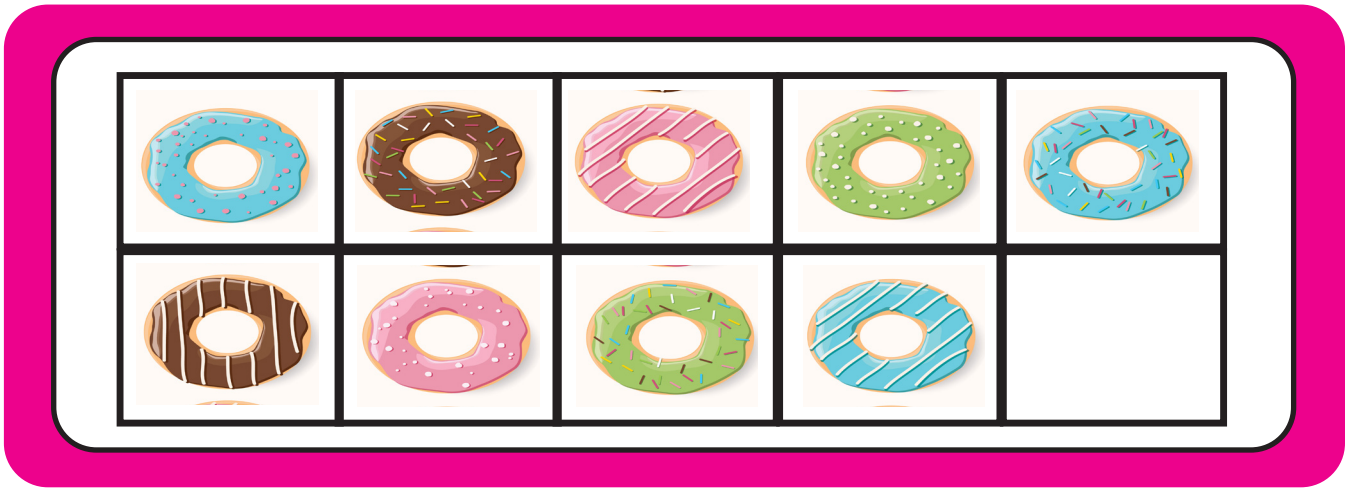

1	2	0

How many more to 10?

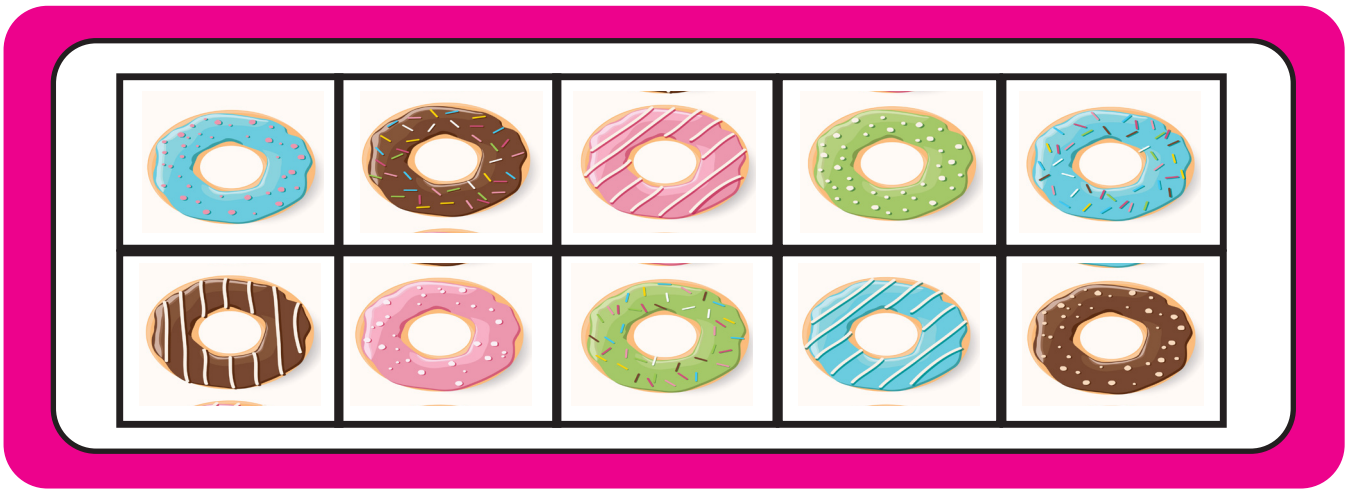

0	1	9

HÖW MANY

Möre tö

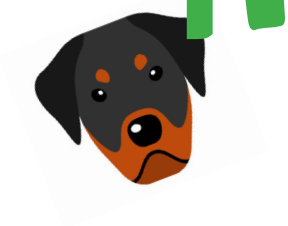

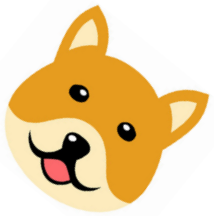

10?

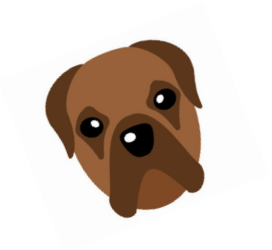

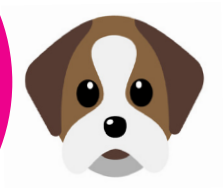

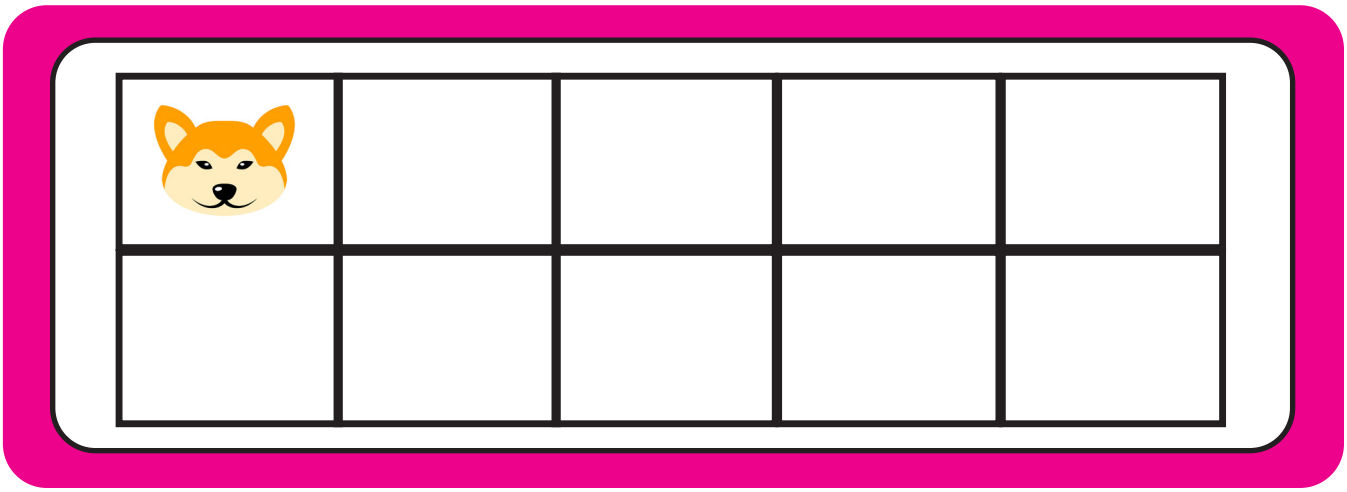

How many more to 10?

1	9	2

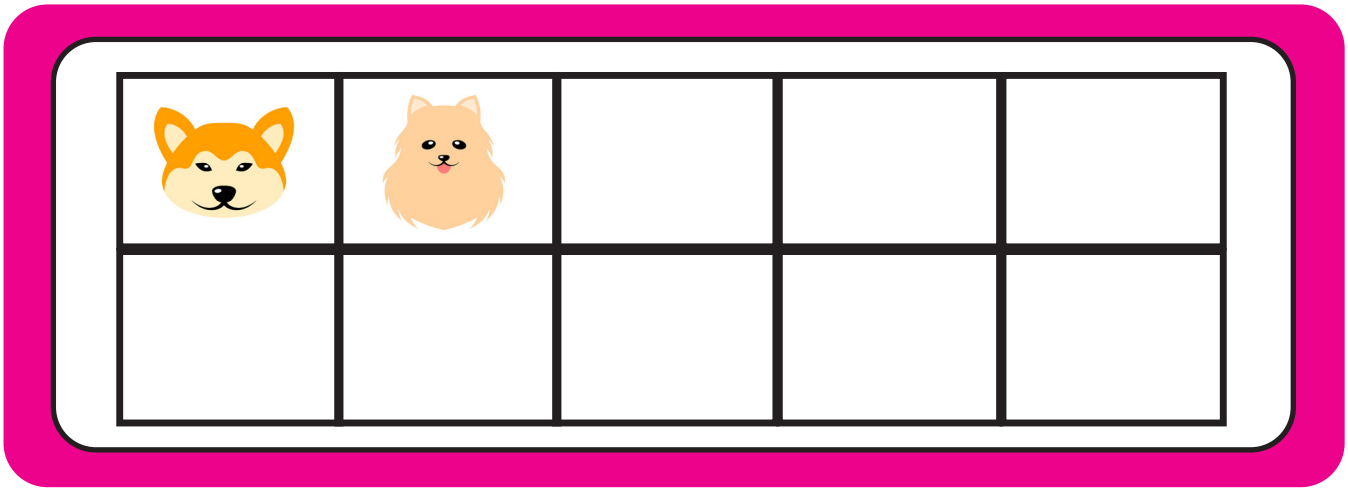

How many more to 10?

8	0	2

How many more to 10?

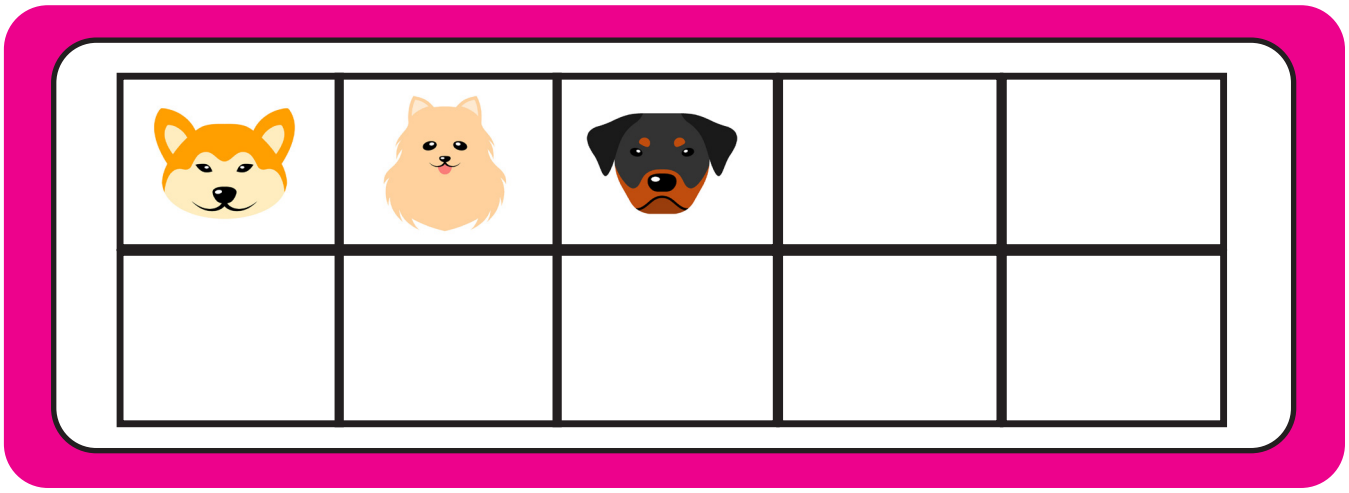

3	5	7

How many more to 10?

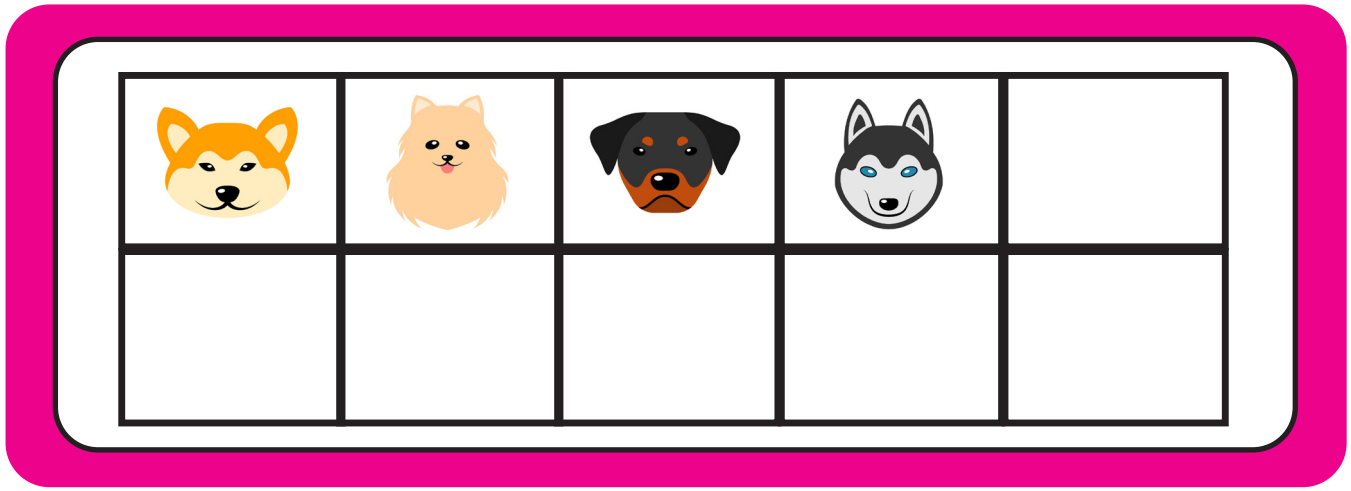

8	6	5

How many more to 10?

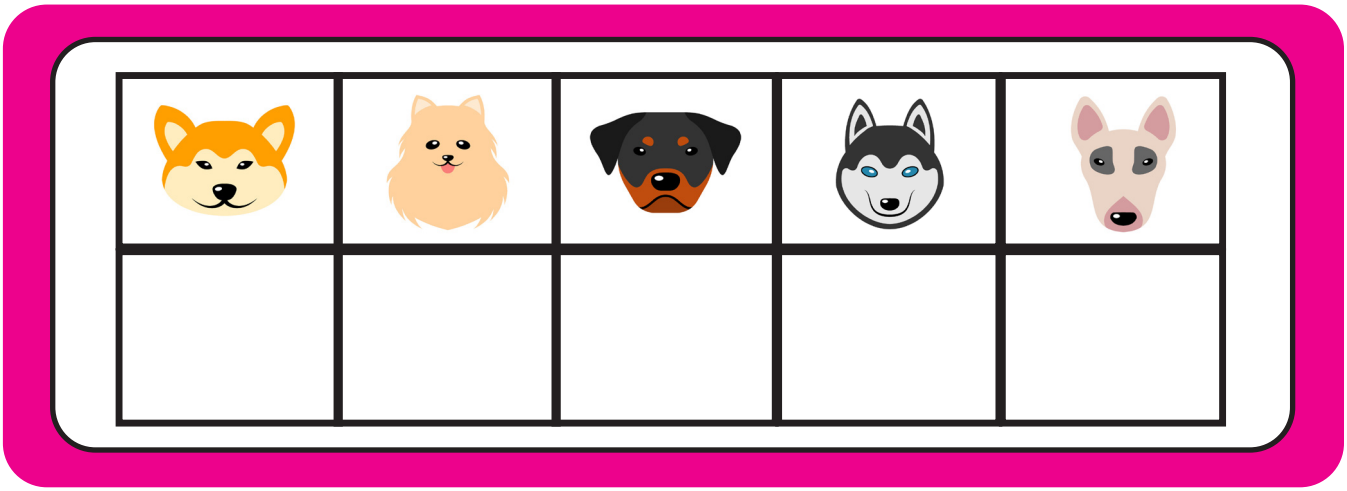

3	5	2

How many more to 10?

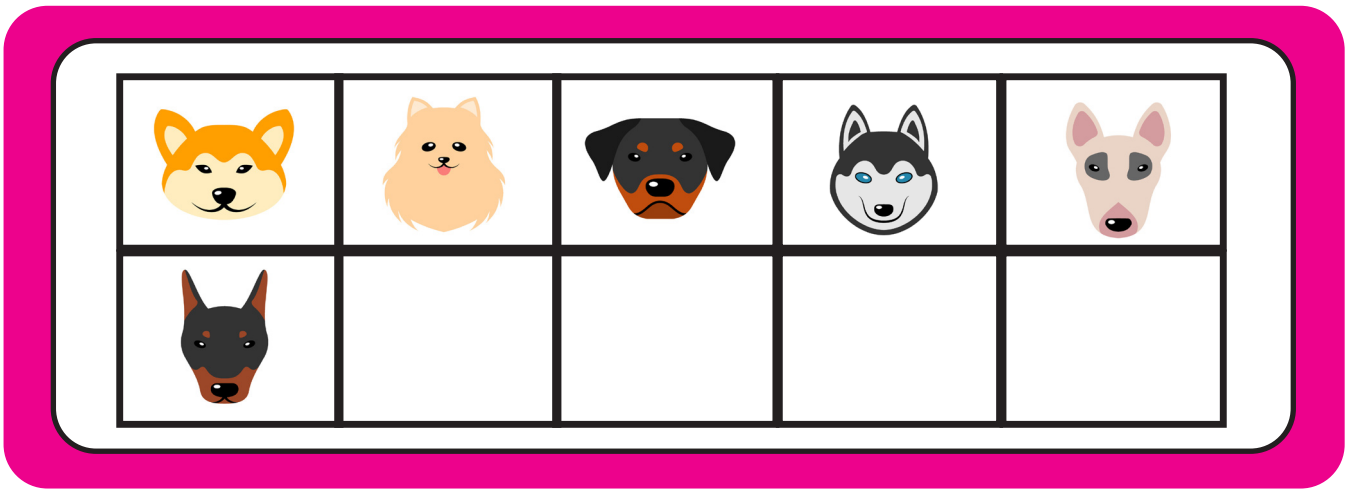

7	4	2

How many more to 10?

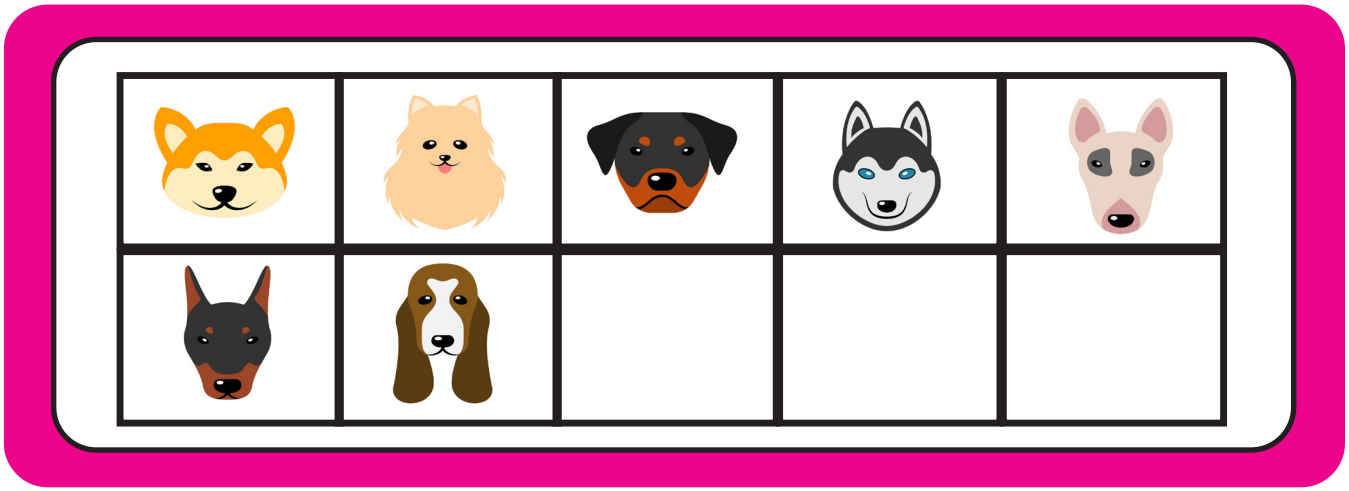

3	9	0

How many more to 10?

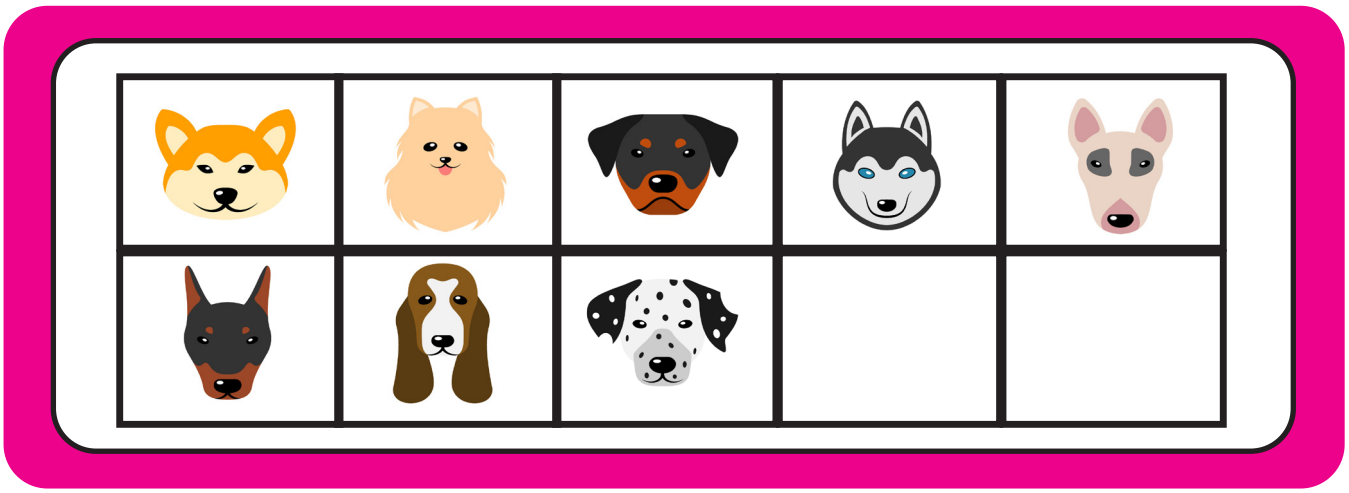

8	2	7

How many more to 10?

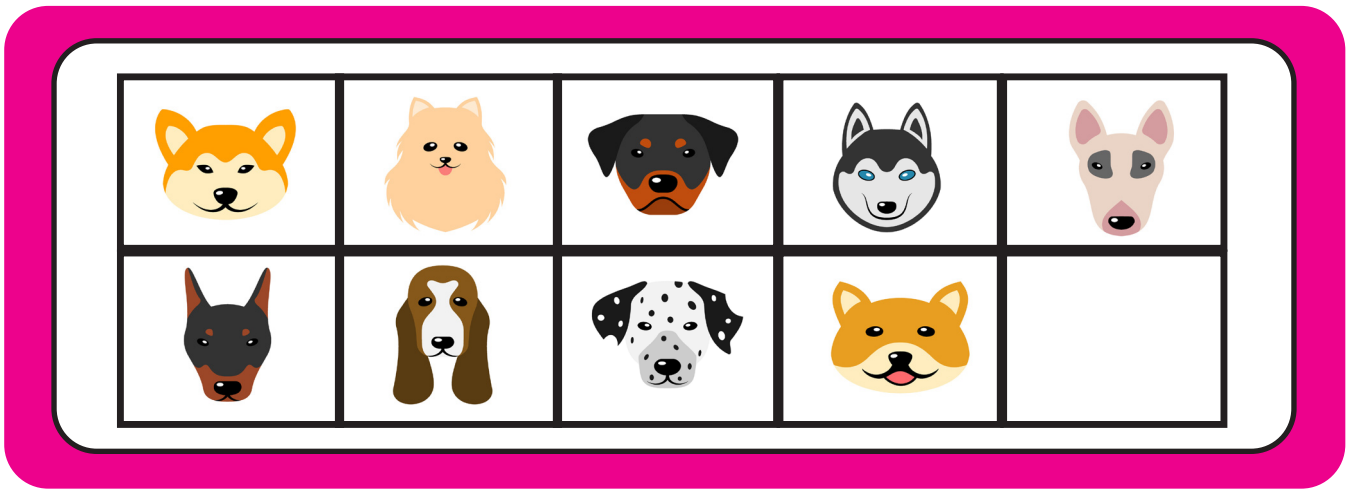

1	9	0

How many more to 10?

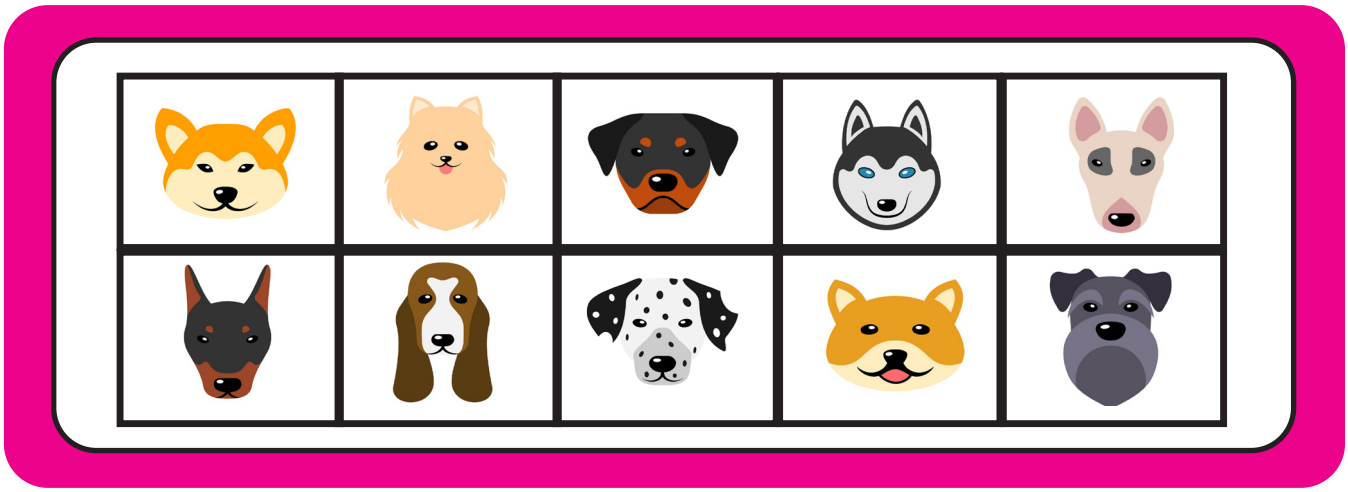

0	1	9

HÖW MANY

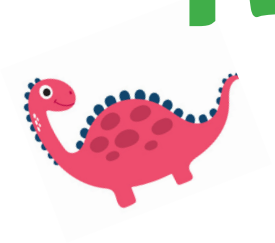

Möre tö

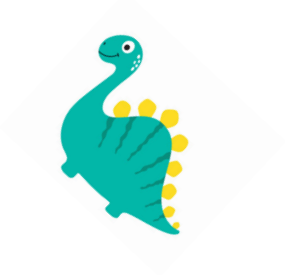

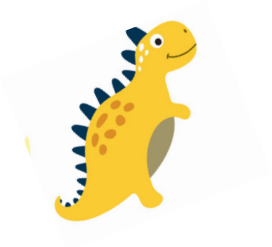

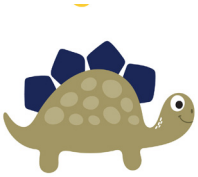

10?

How many more to 10?

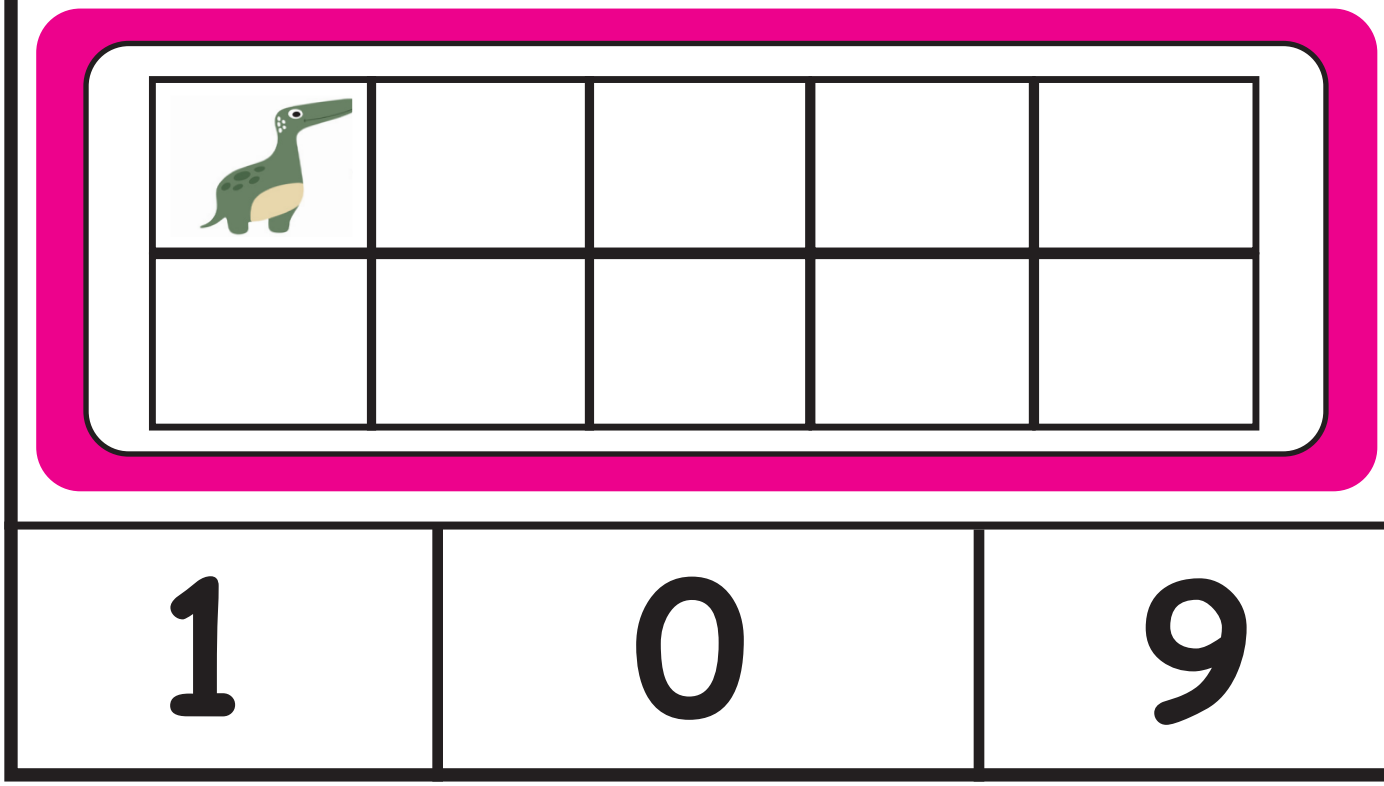

1	0	9

How many more to 10?

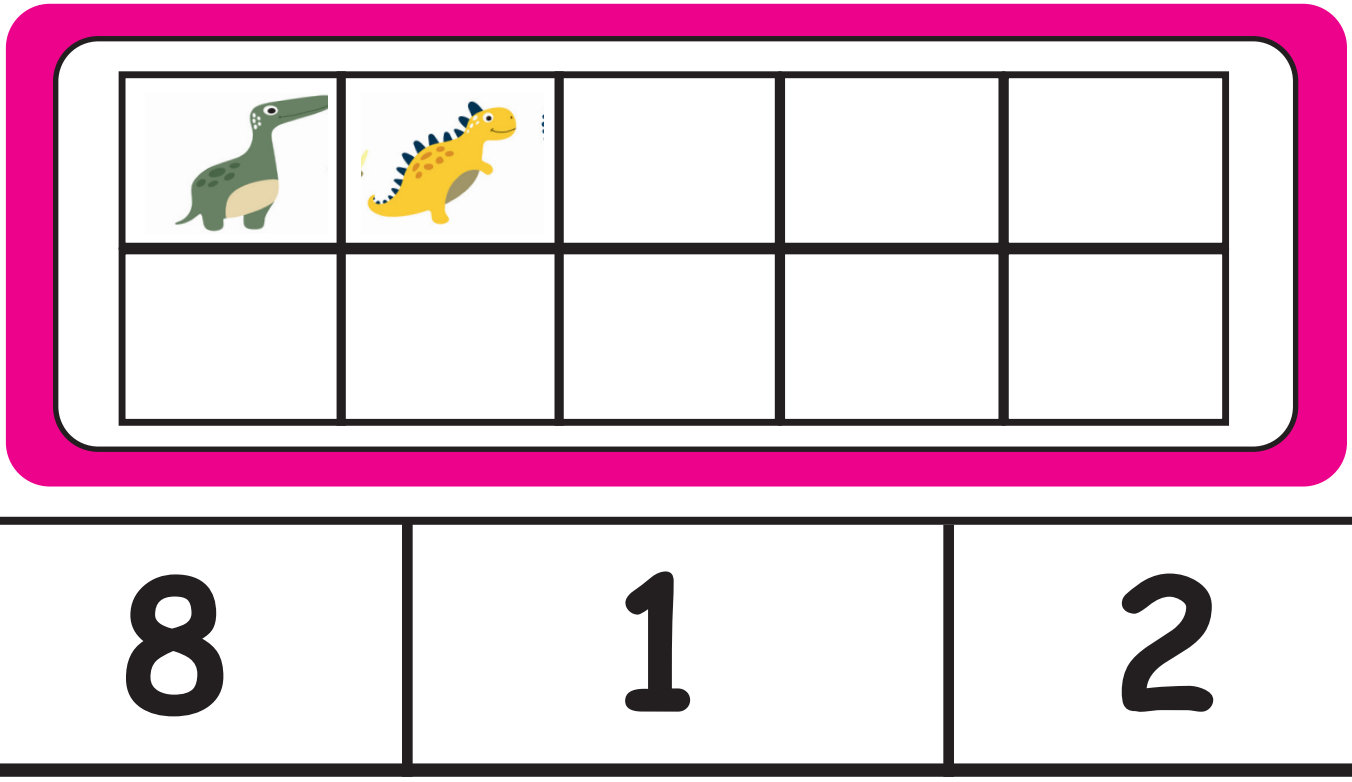

8	1	2

How many more to 10?

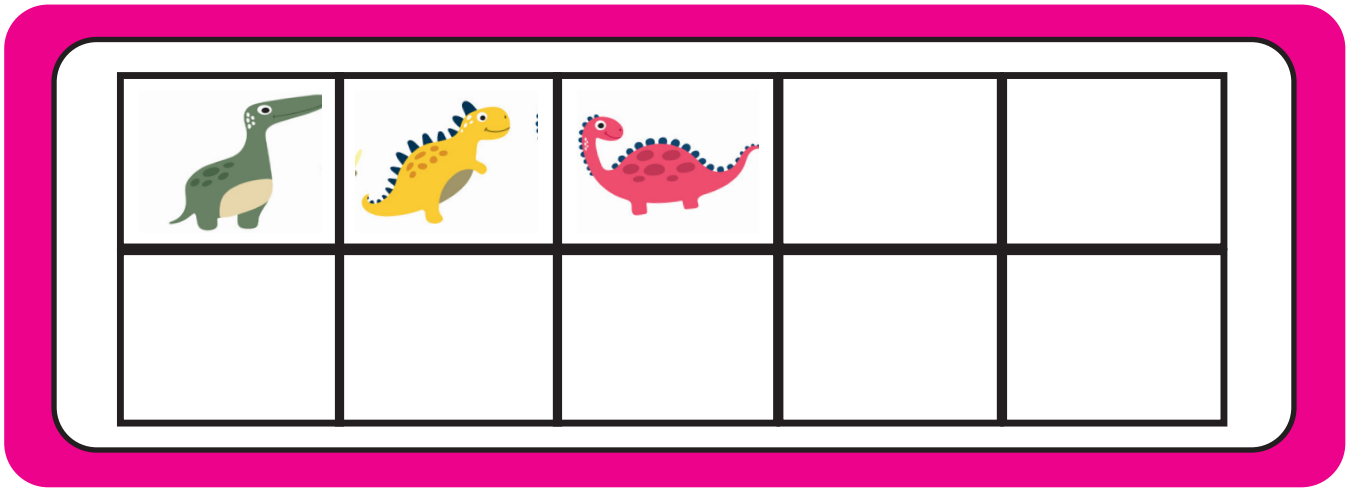

6	7	3

How many more to 10?

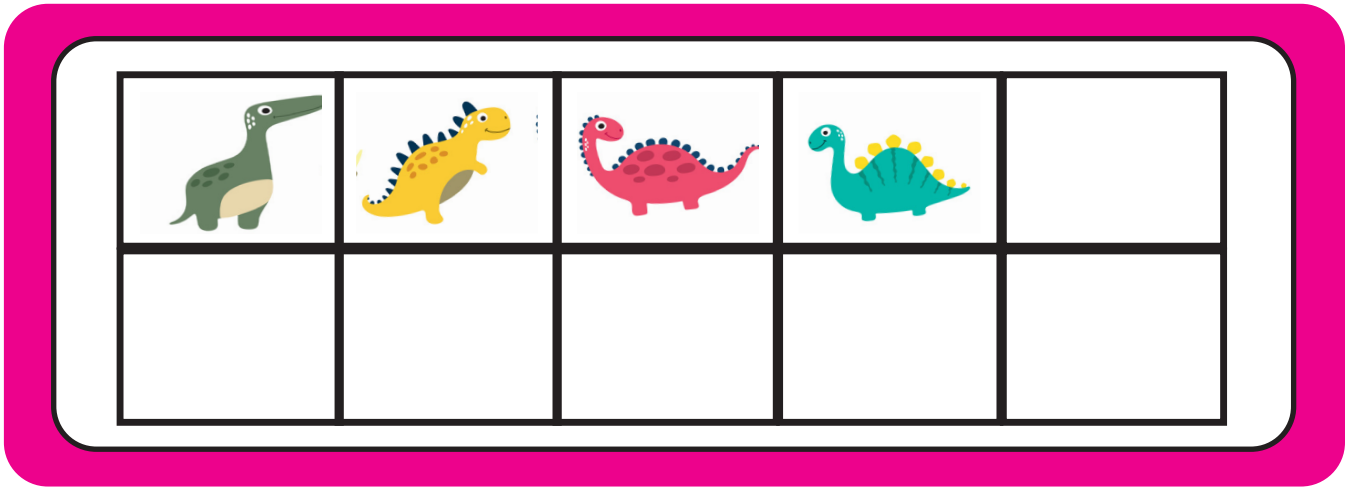

4	6	5

How many more to 10?

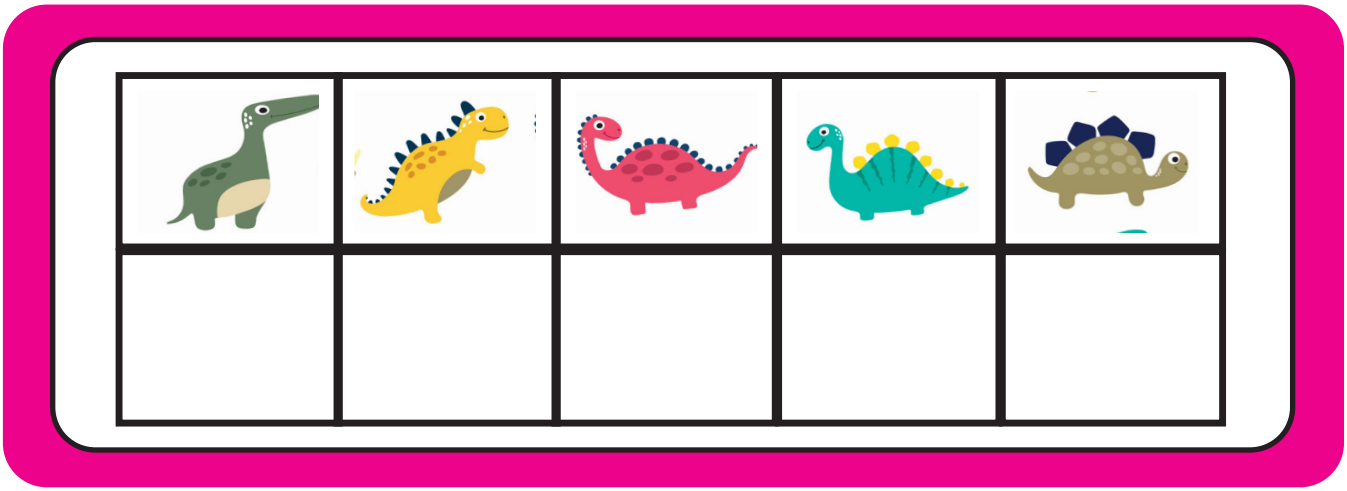

1	5	9

How many more to 10?

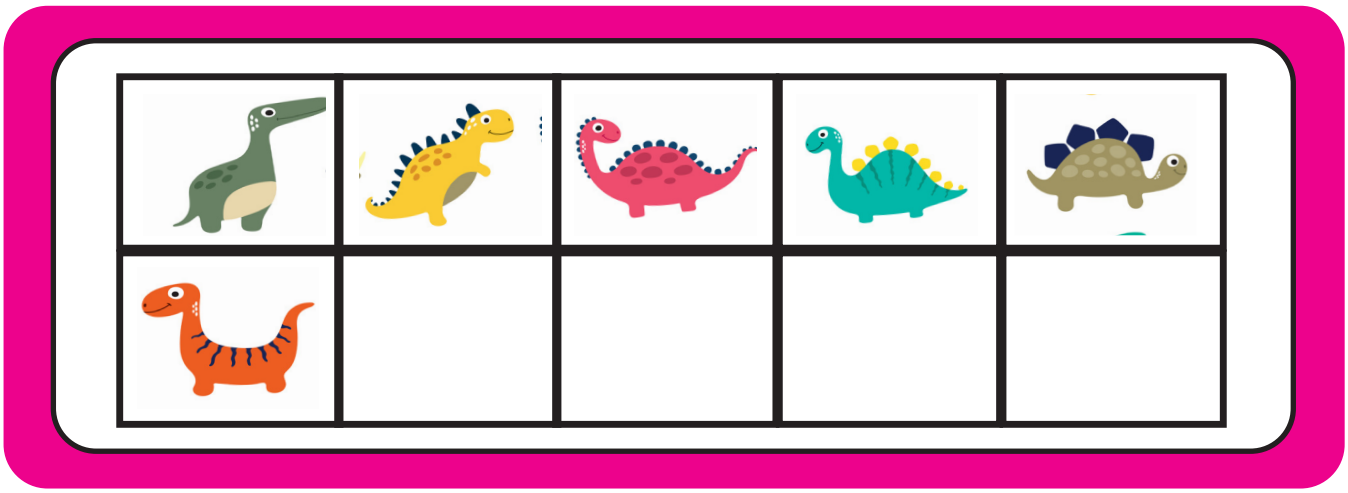

4	1	2

How many more to 10?

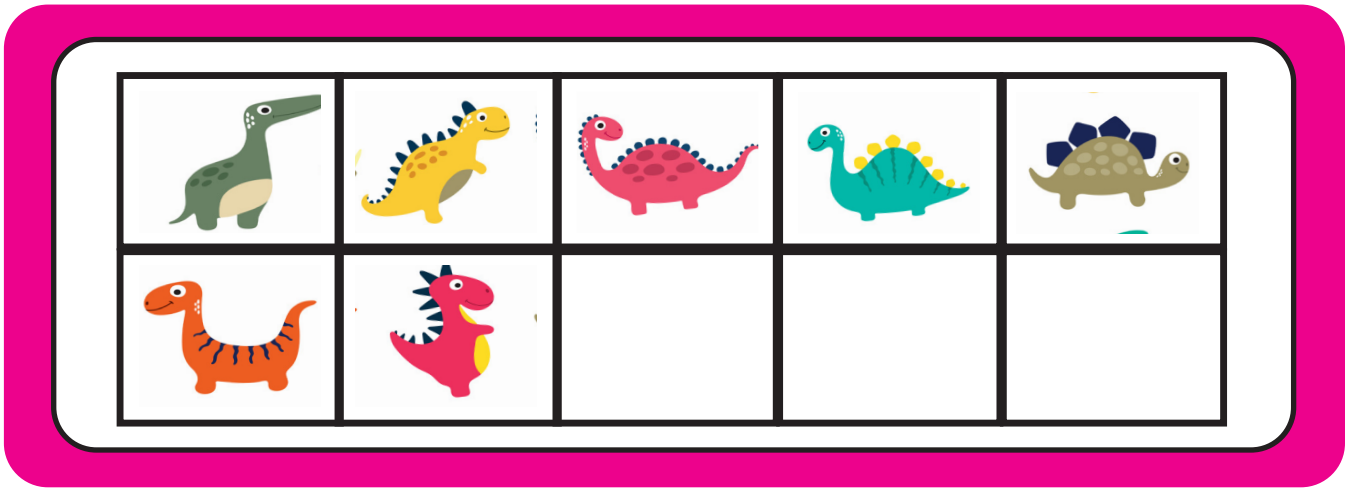

6	5	3

How many more to 10?

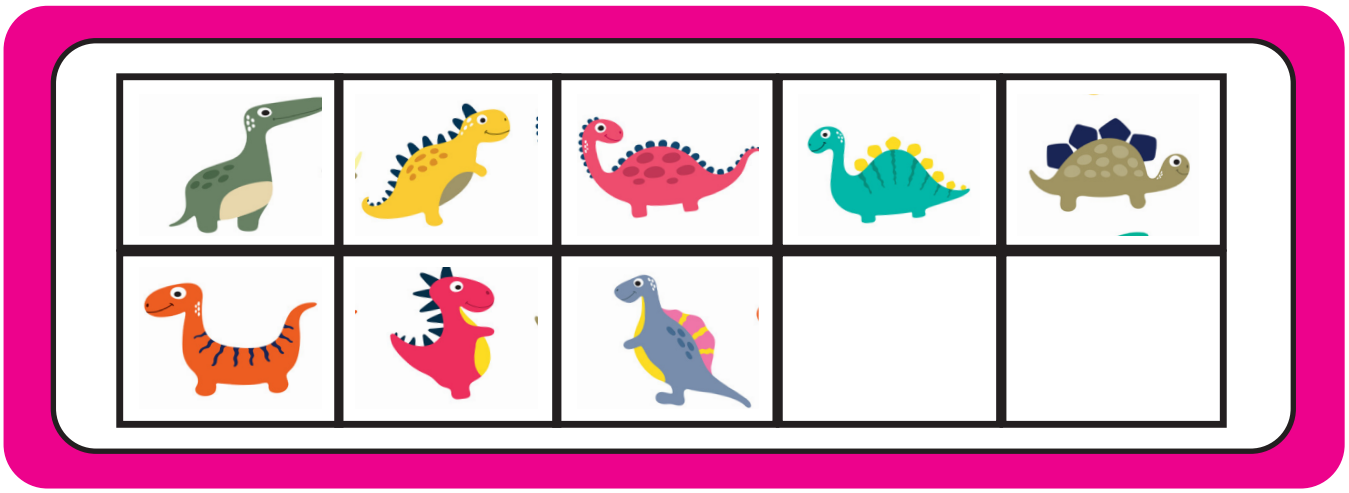

4	2	0

How many more to 10?

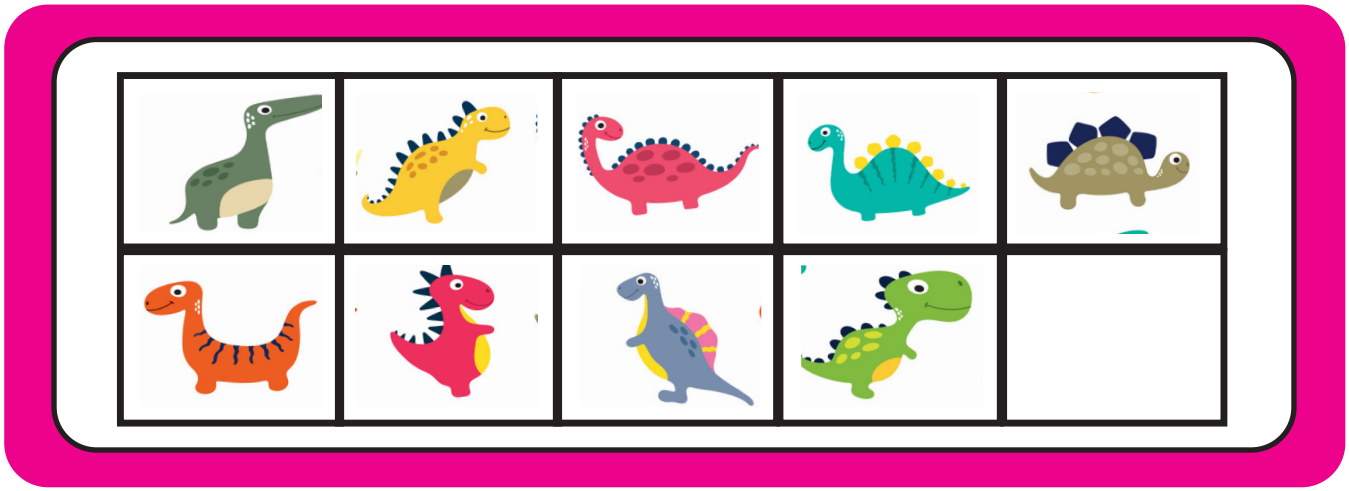

1	5	9

How many more to 10?

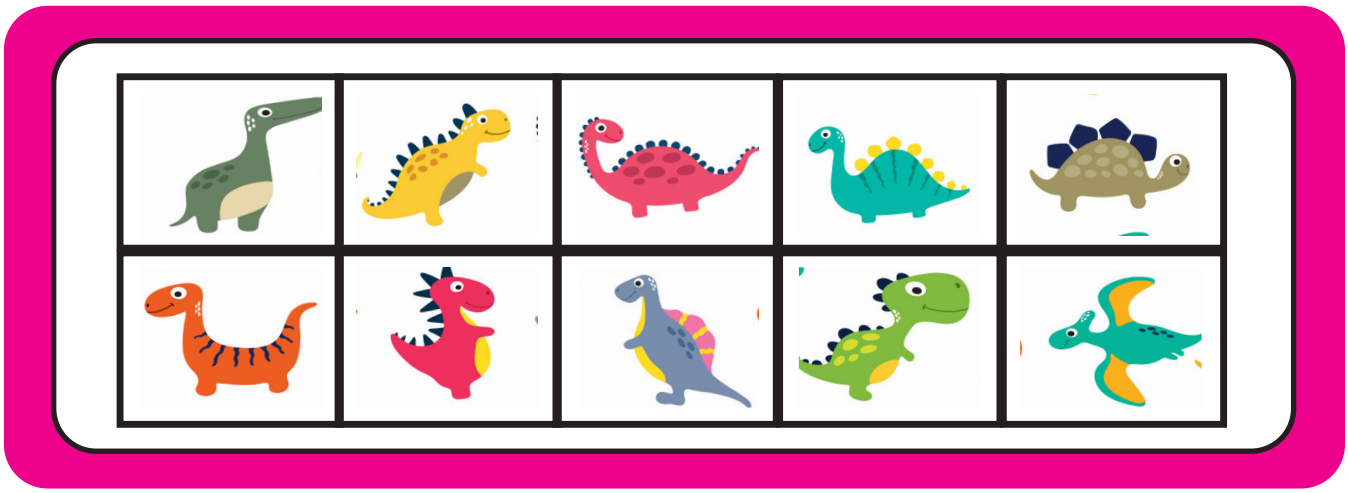

4	1	0

HÖW MANY

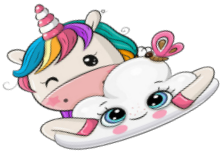

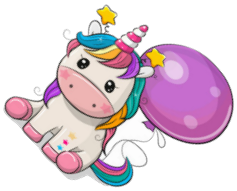

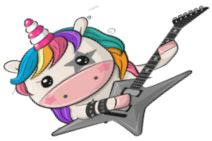

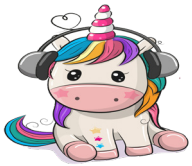

Möre tö

10?

How many more to 10?

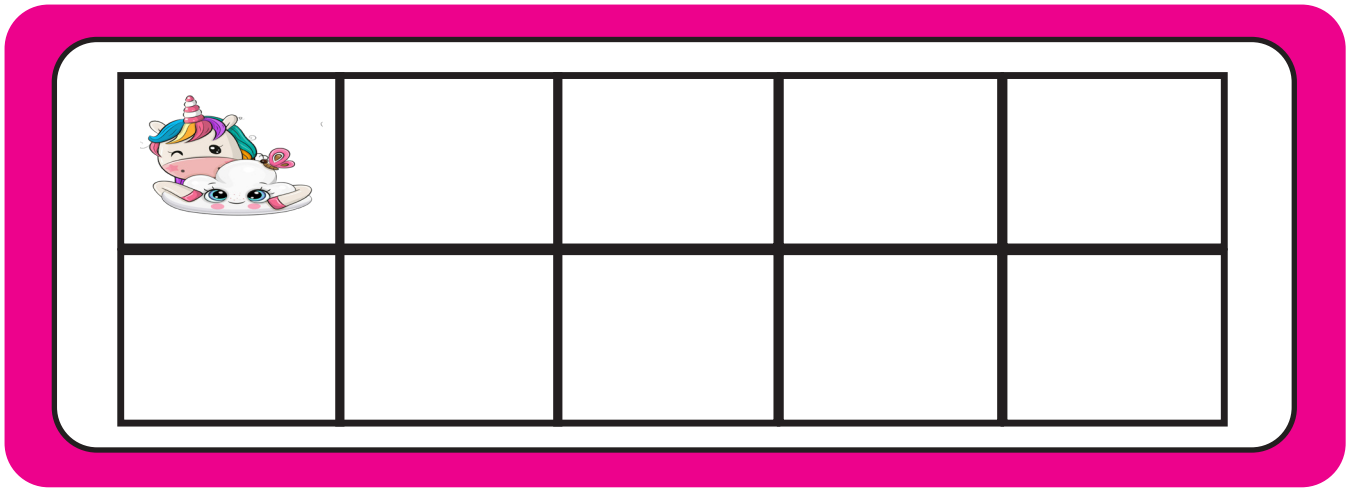

1	8	9

How many more to 10?

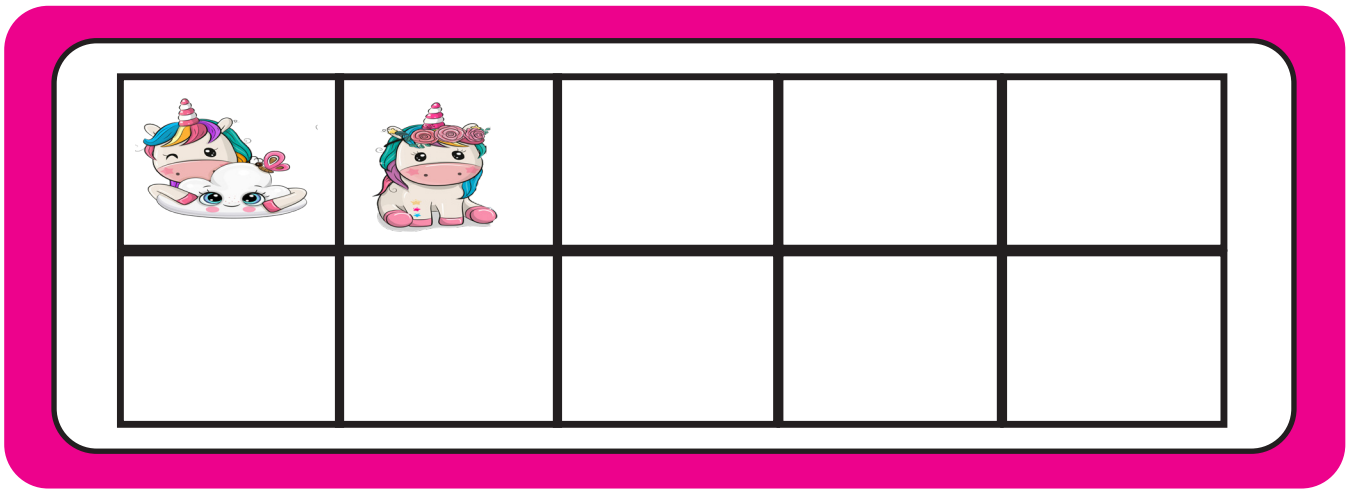

8	3	2

How many more to 10?

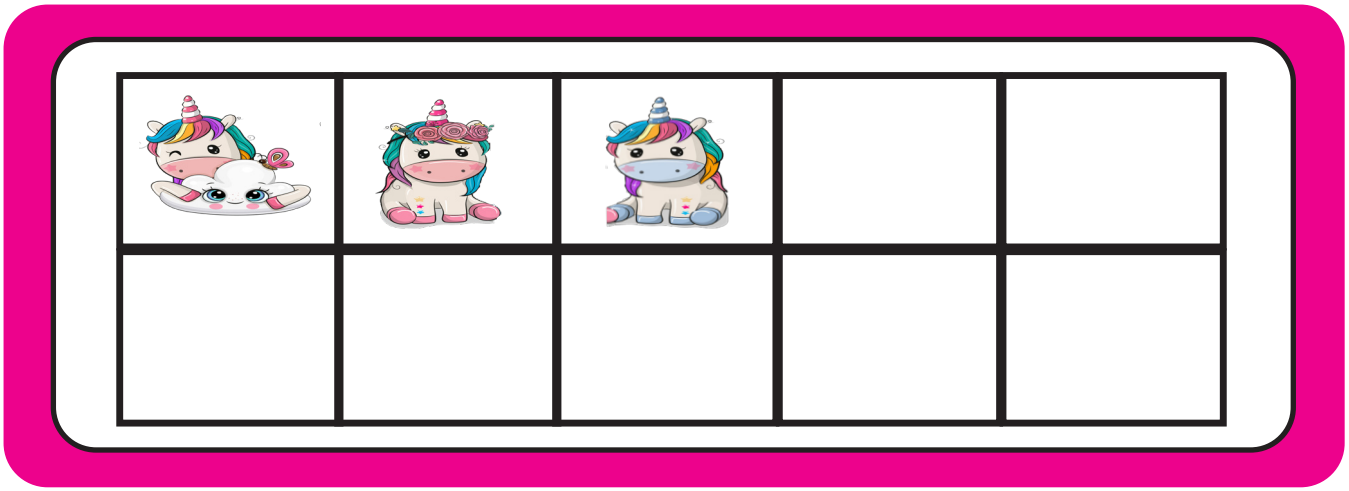

7	5	3

How many more to 10?

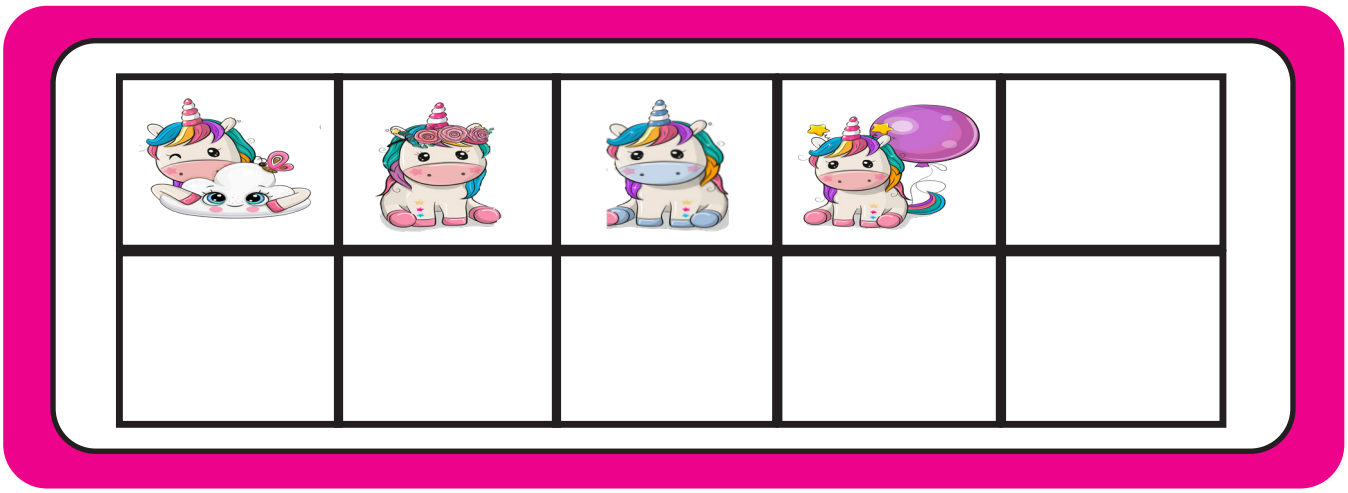

4	6	5

How many more to 10?

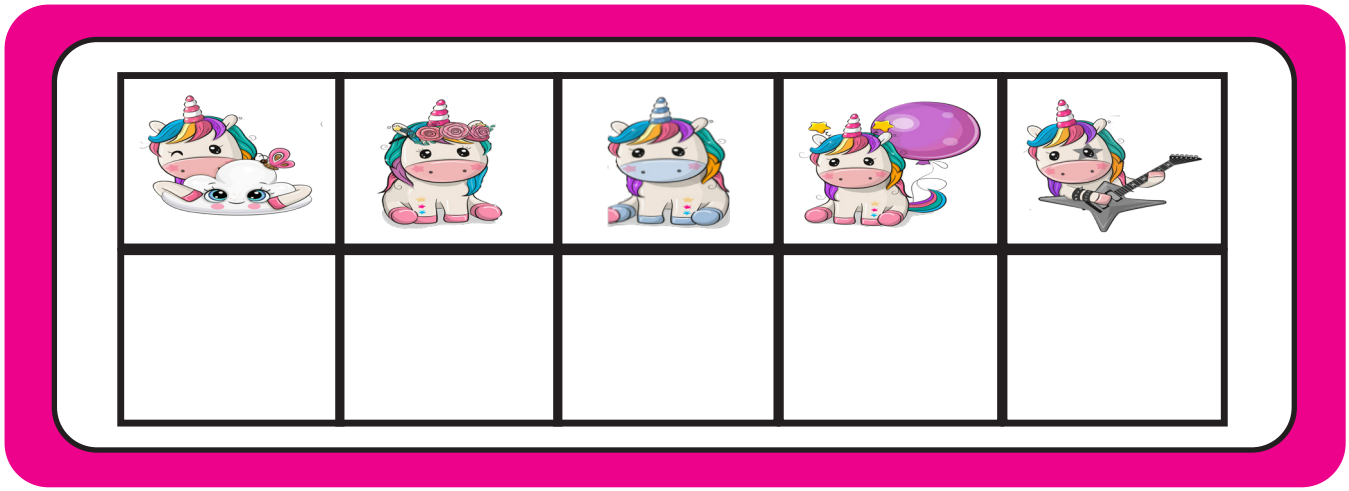

0	8	5

How many more to 10?

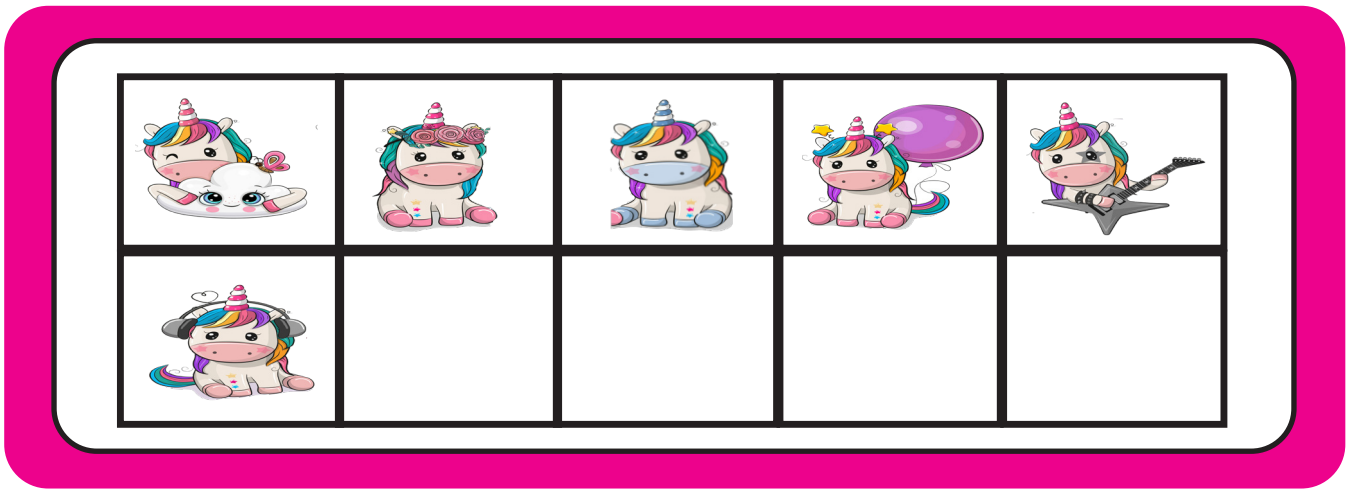

4	3	2

How many more to 10?

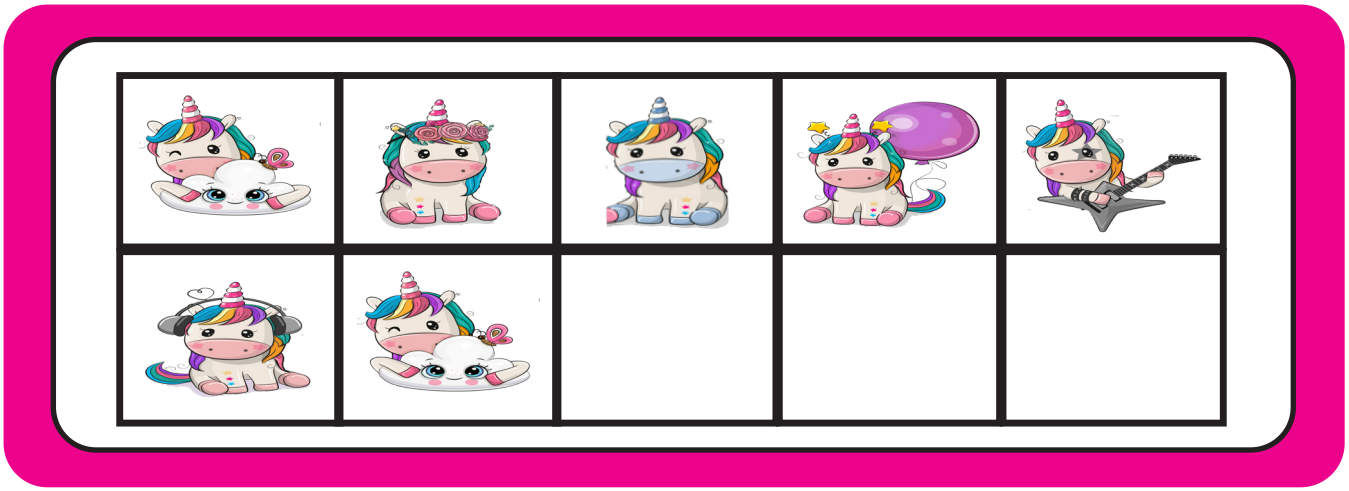

6	7	3

How many more to 10?

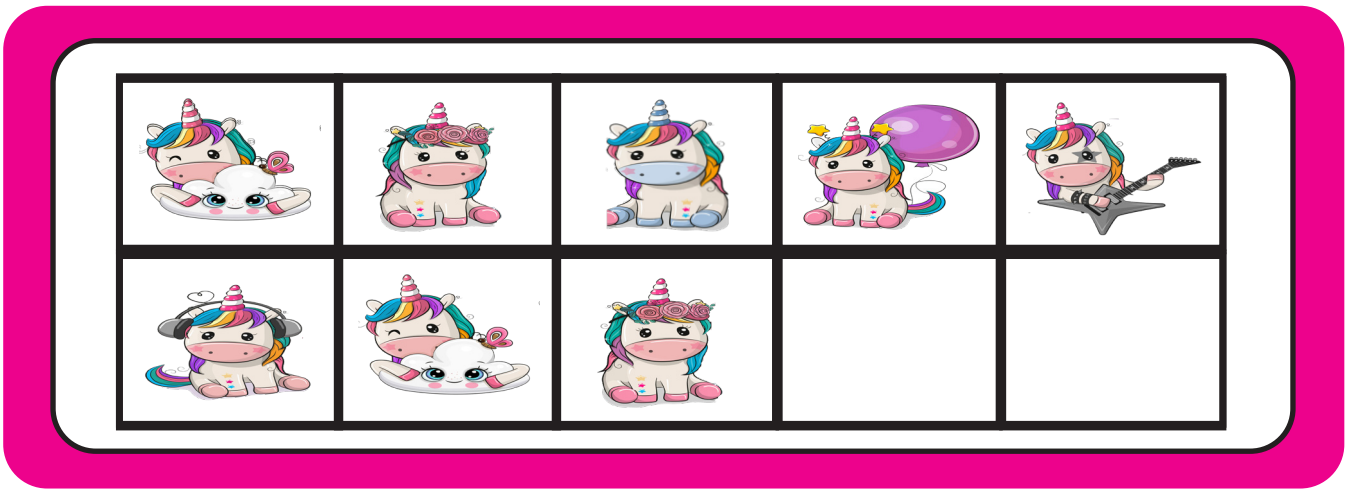

4	0	2

How many more to 10?

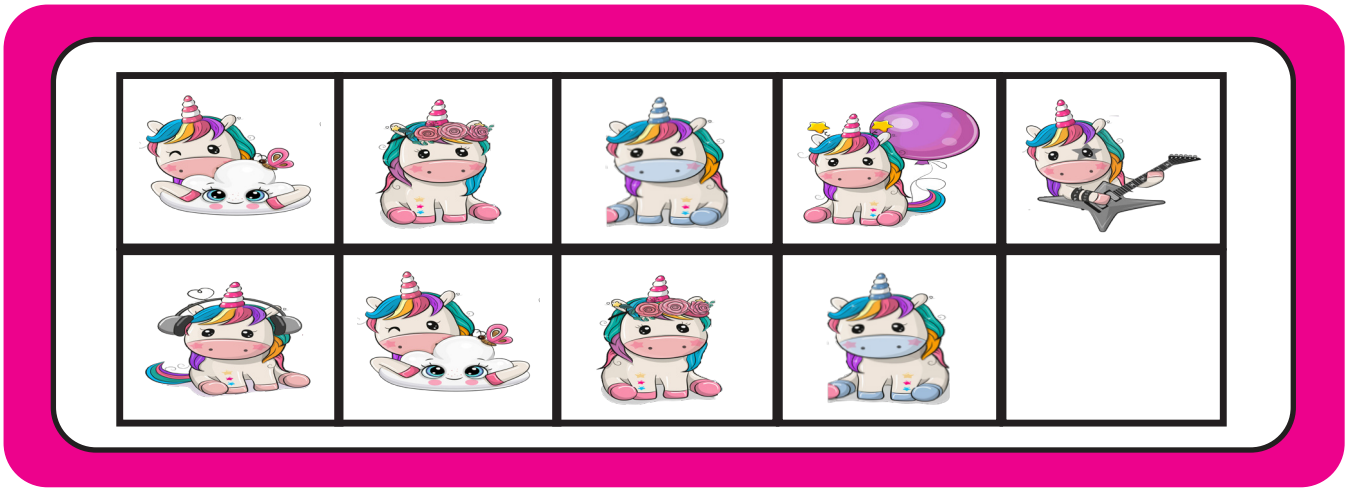

1	9	3

How many more to 10?

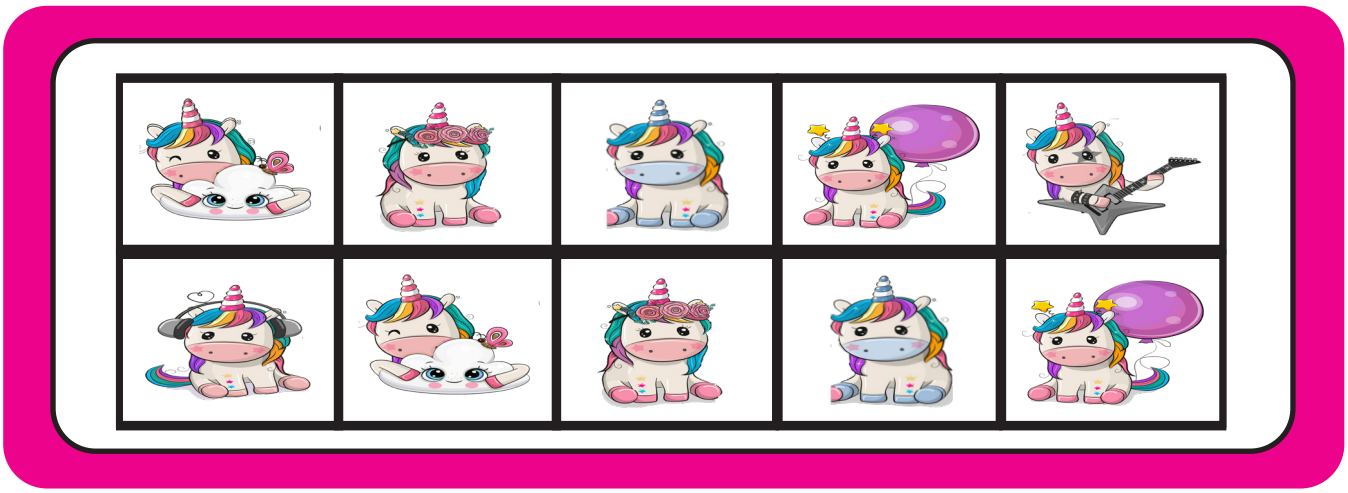

9	0	2

HÖW MANY

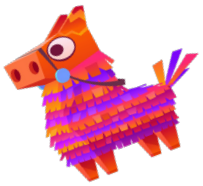

Möre tö

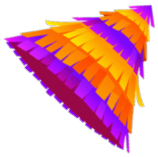

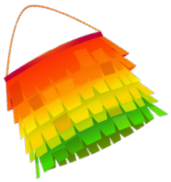

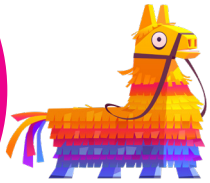

10?

How many more to 10?

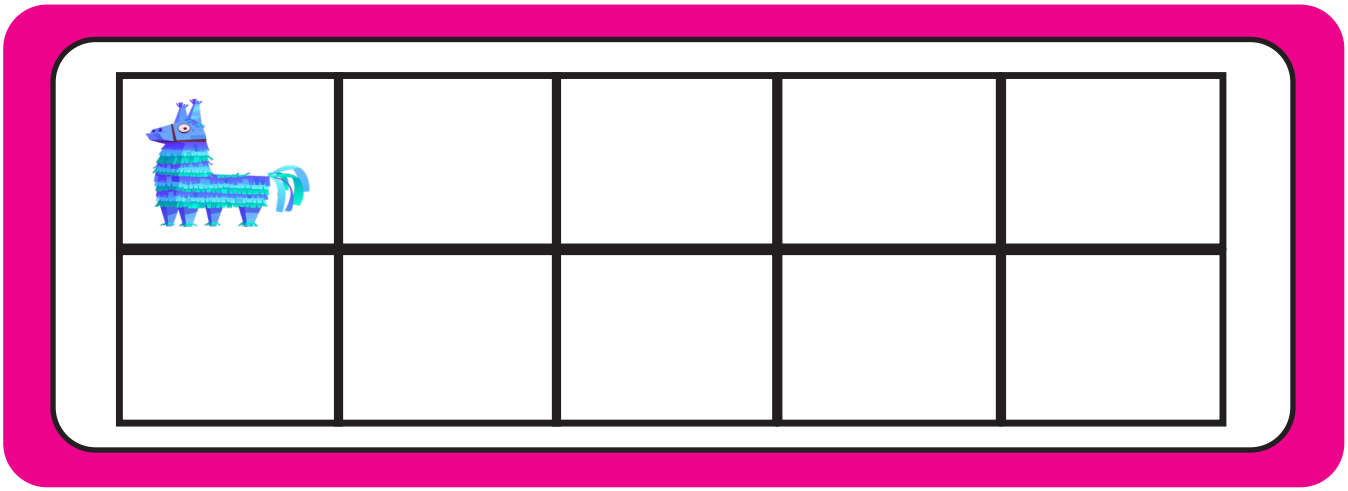

1	0	9

How many more to 10?

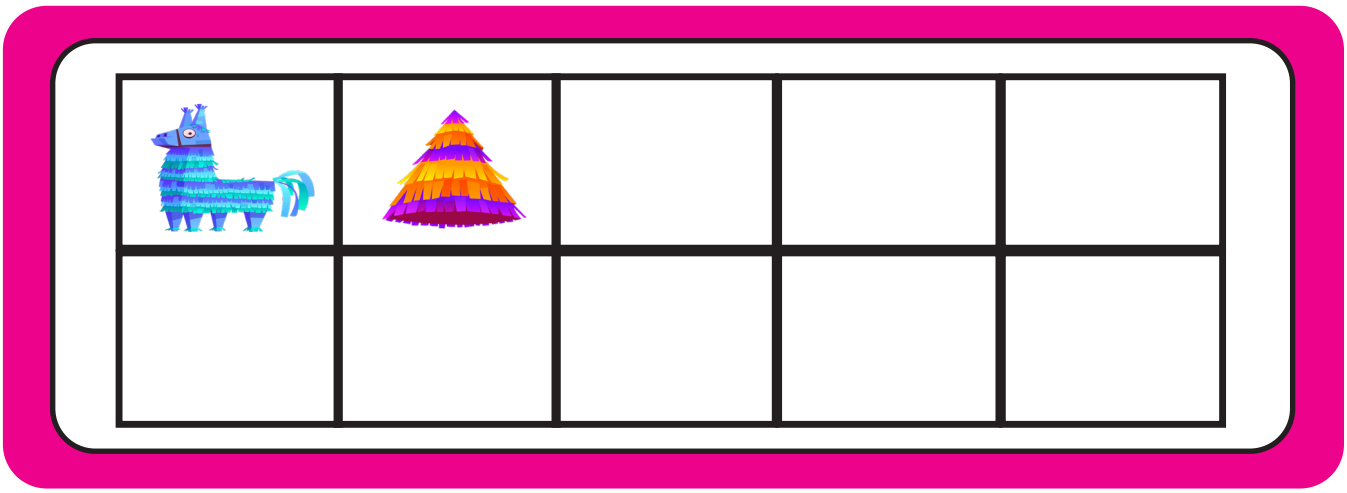

8	1	2

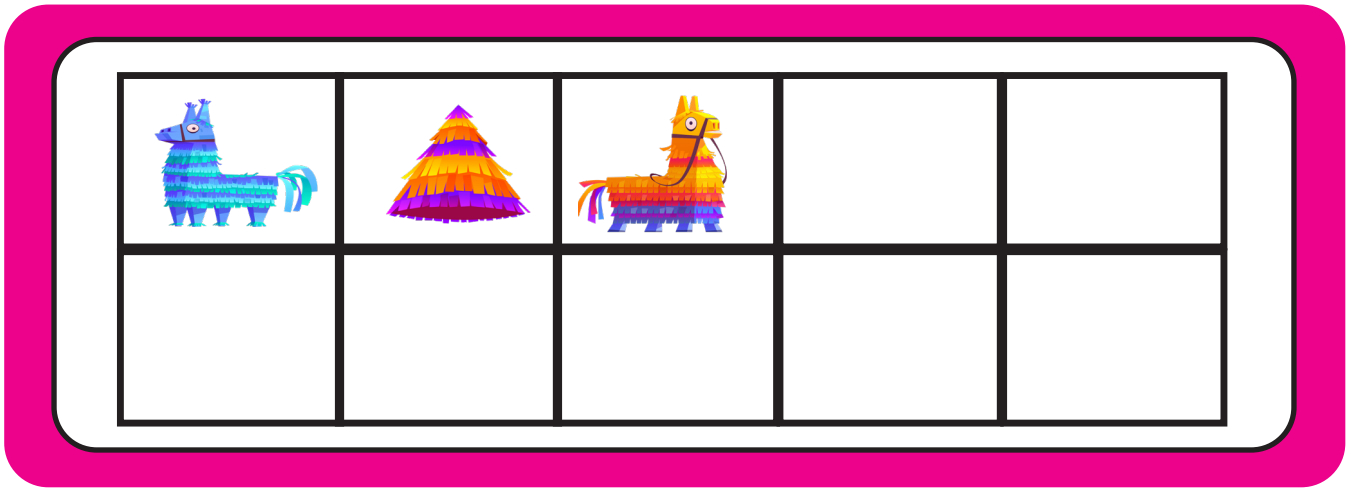

How many more to 10?

6	7	3

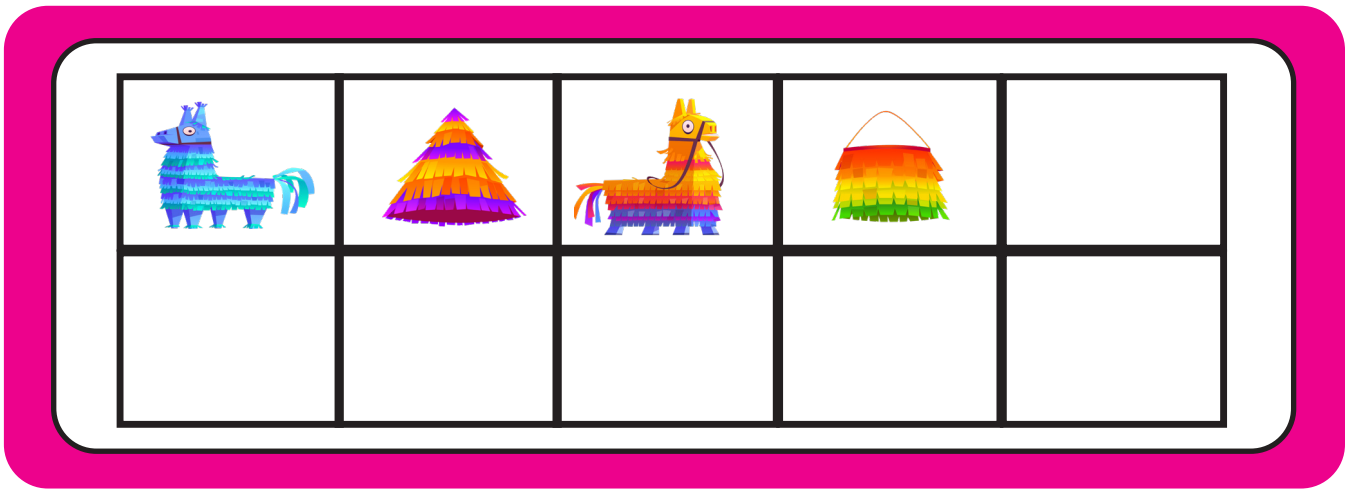

How many more to 10?

4	6	5

How many more to 10?

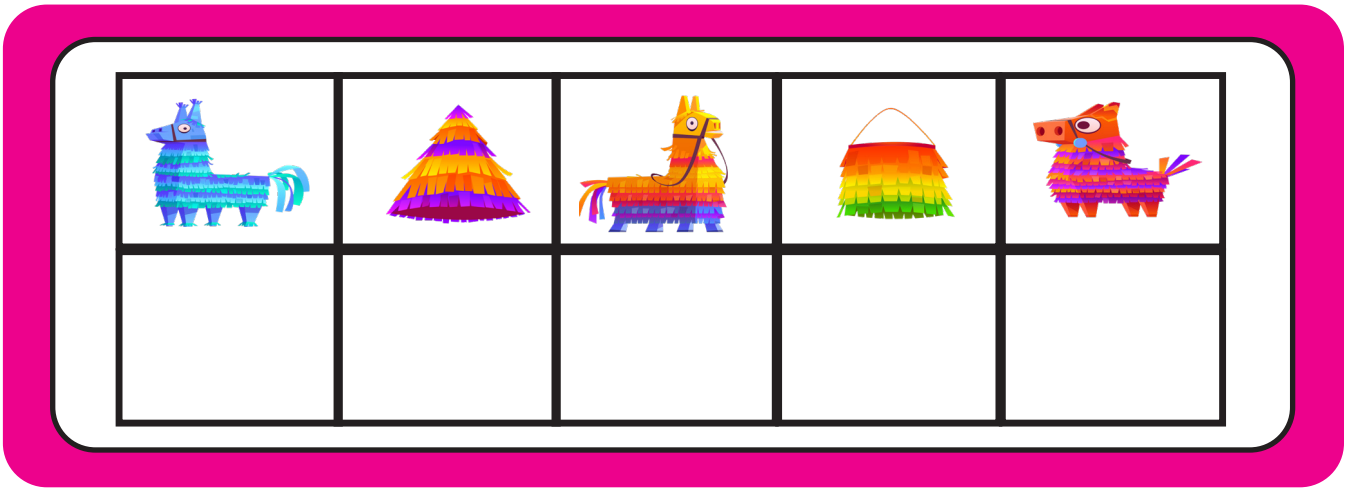

5	0	4

How many more to 10?

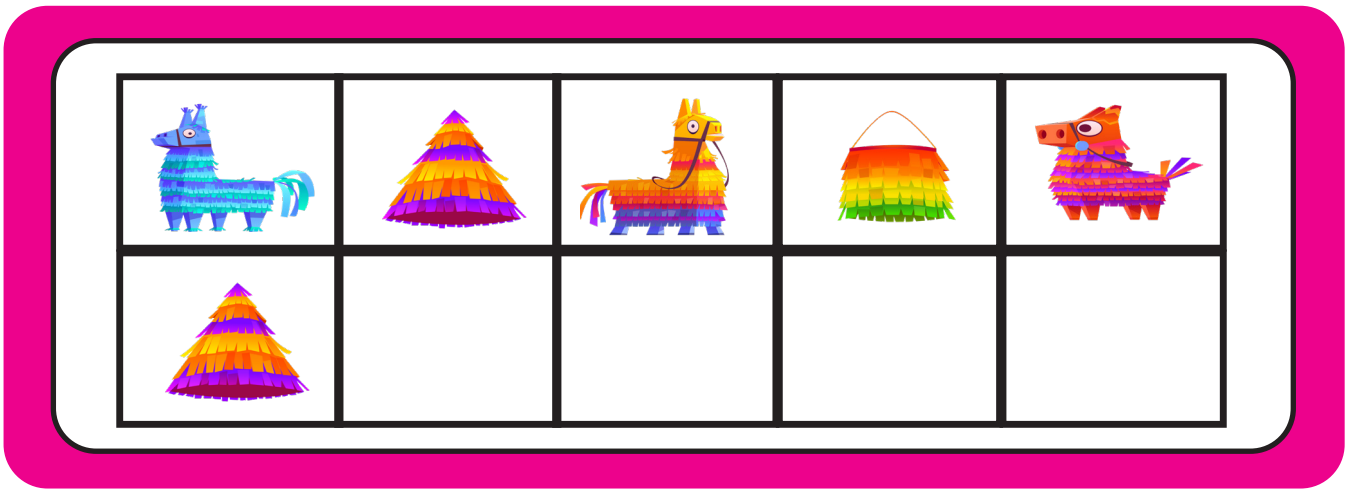

4	1	6

How many more to 10?

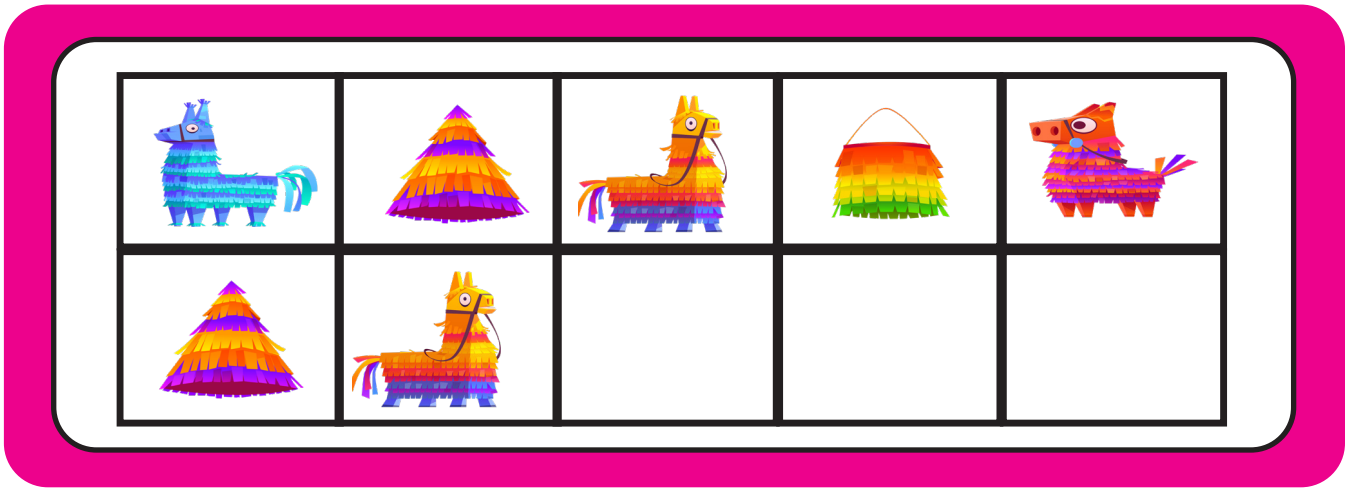

6	1	3

How many more to 10?

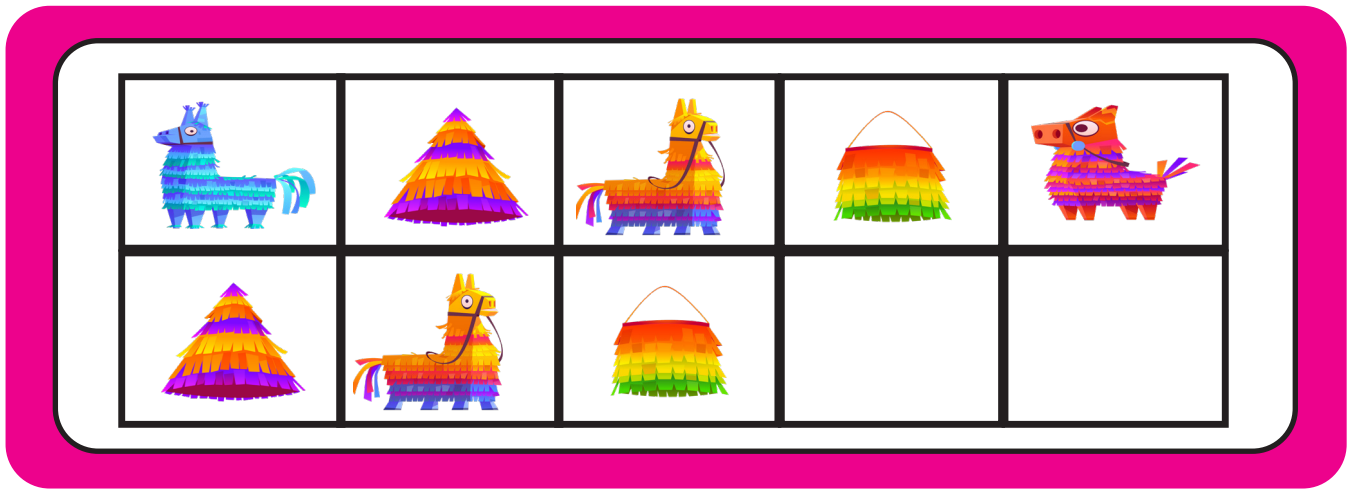

4	2	0

How many more to 10?

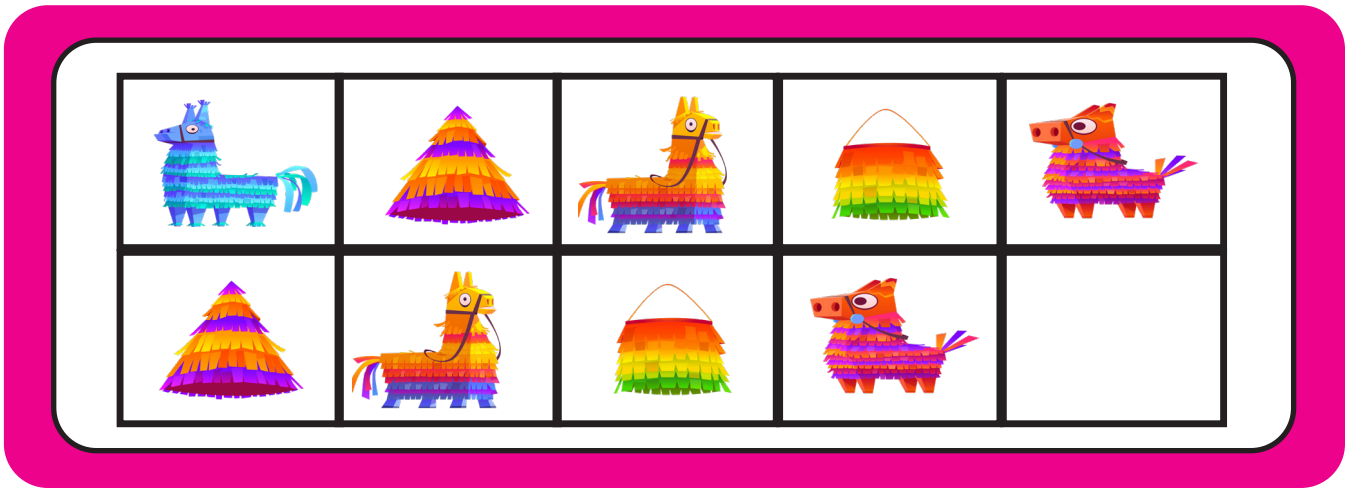

9	1	0

How many more to 10?

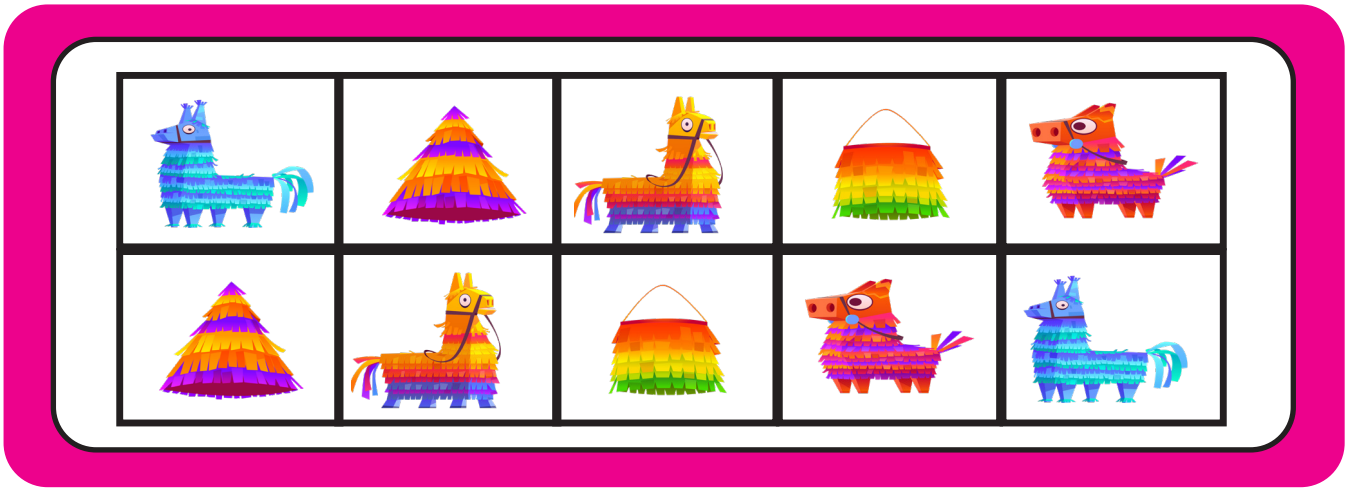

0	1	5