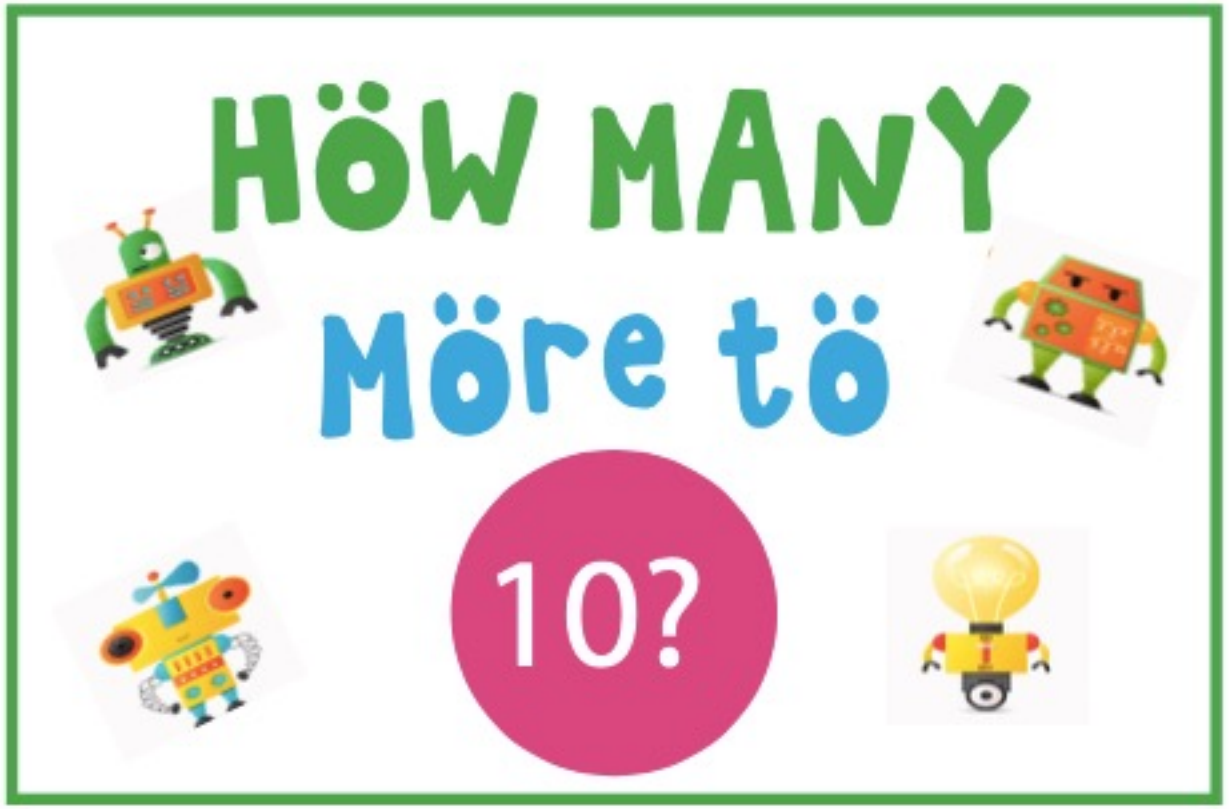
HÖW MANY
Möre tö
10?

How many more to 10?

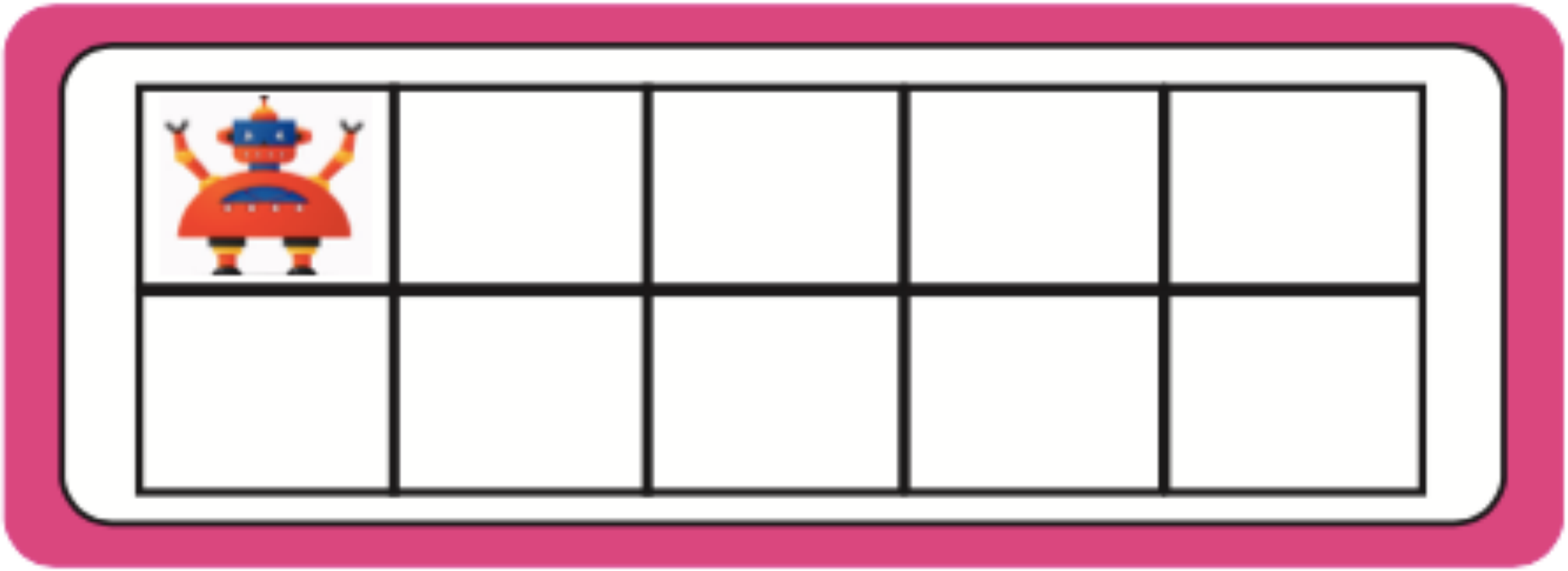

9

How many more to 10?

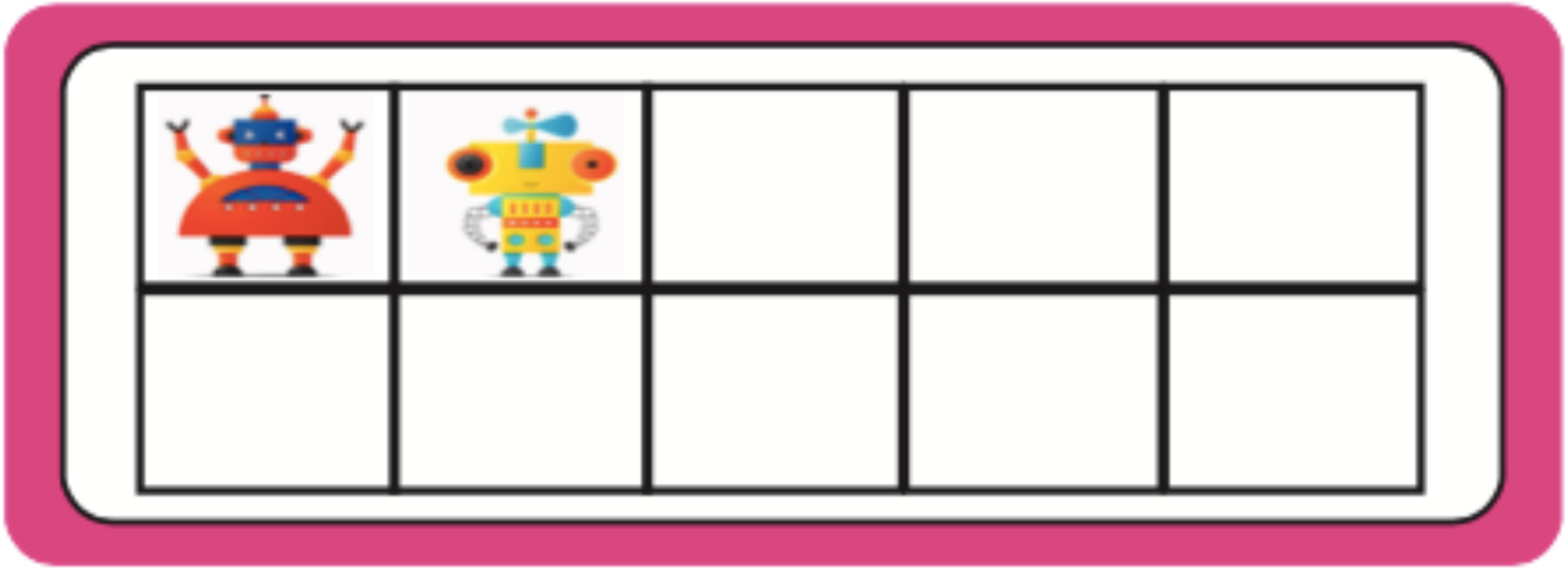

8

How many more to 10?

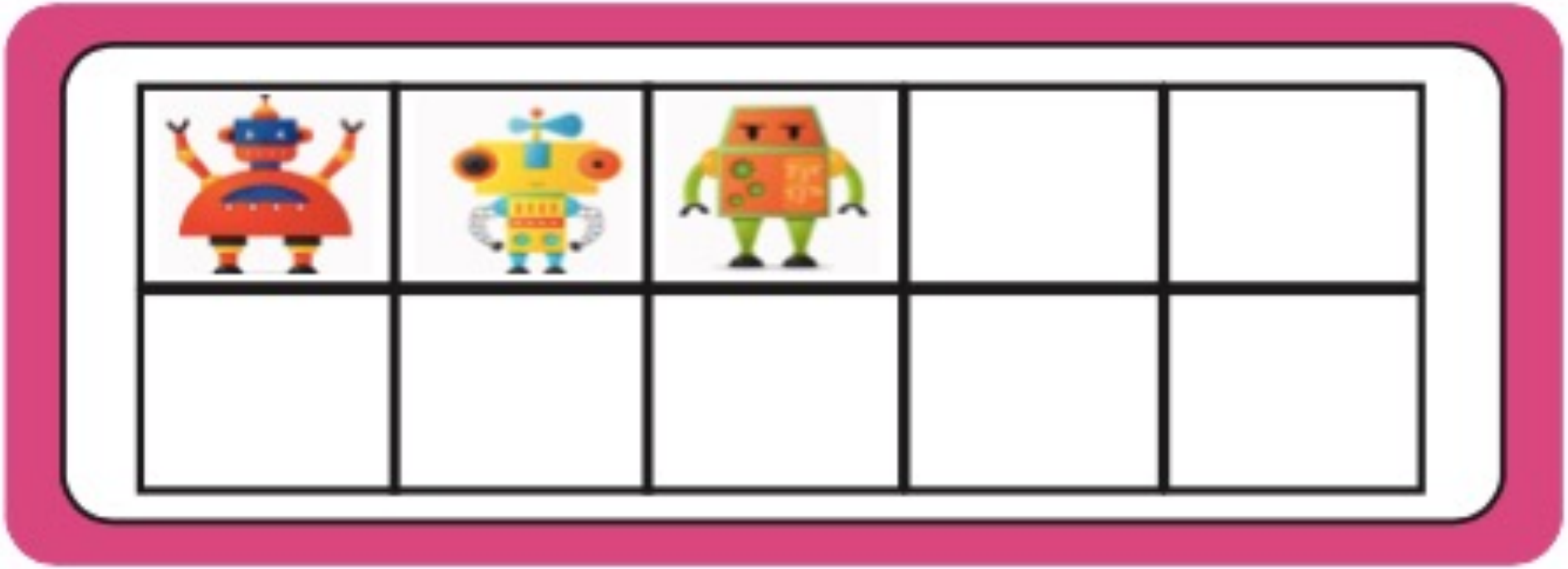

7

How many more to 10?

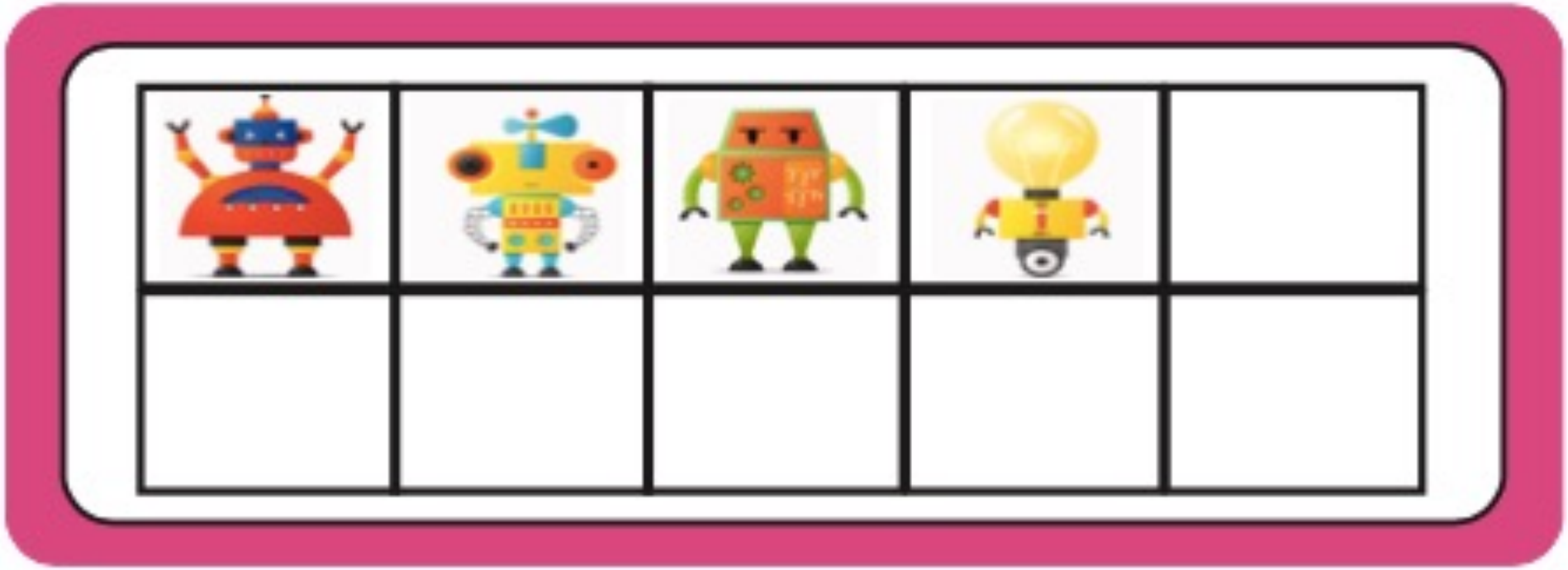

6

How many more to 10?

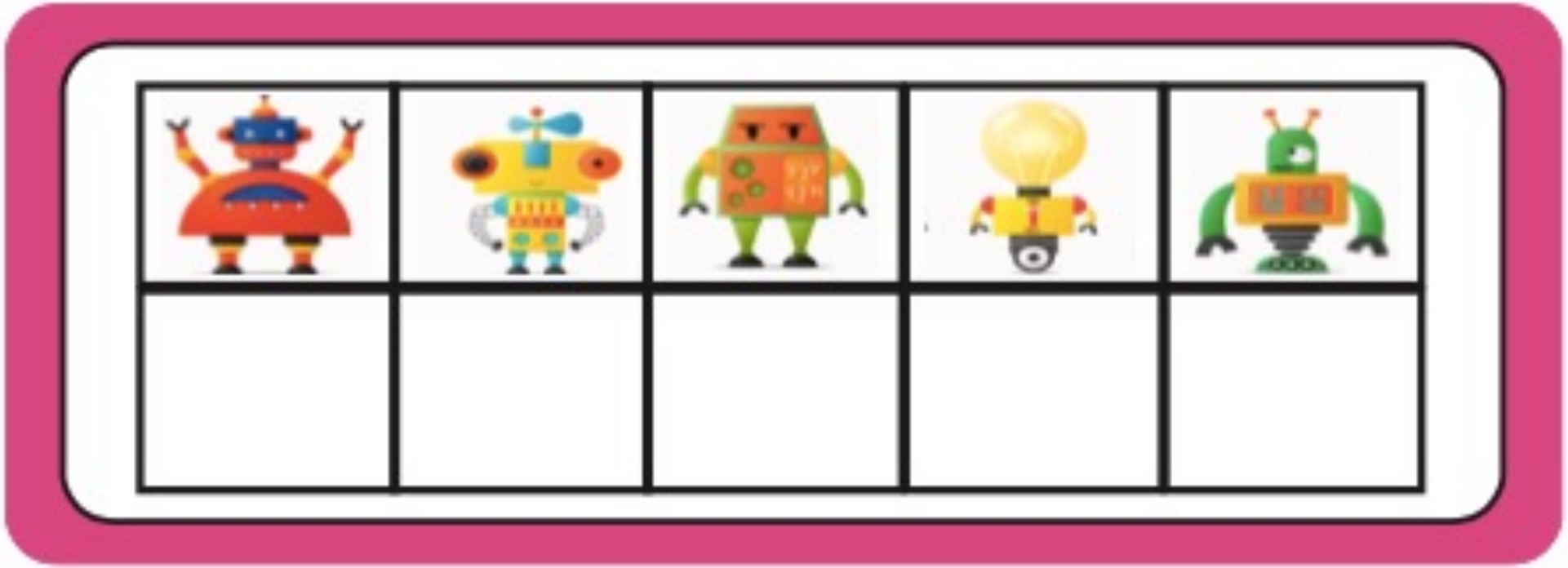

5

How many more to 10?

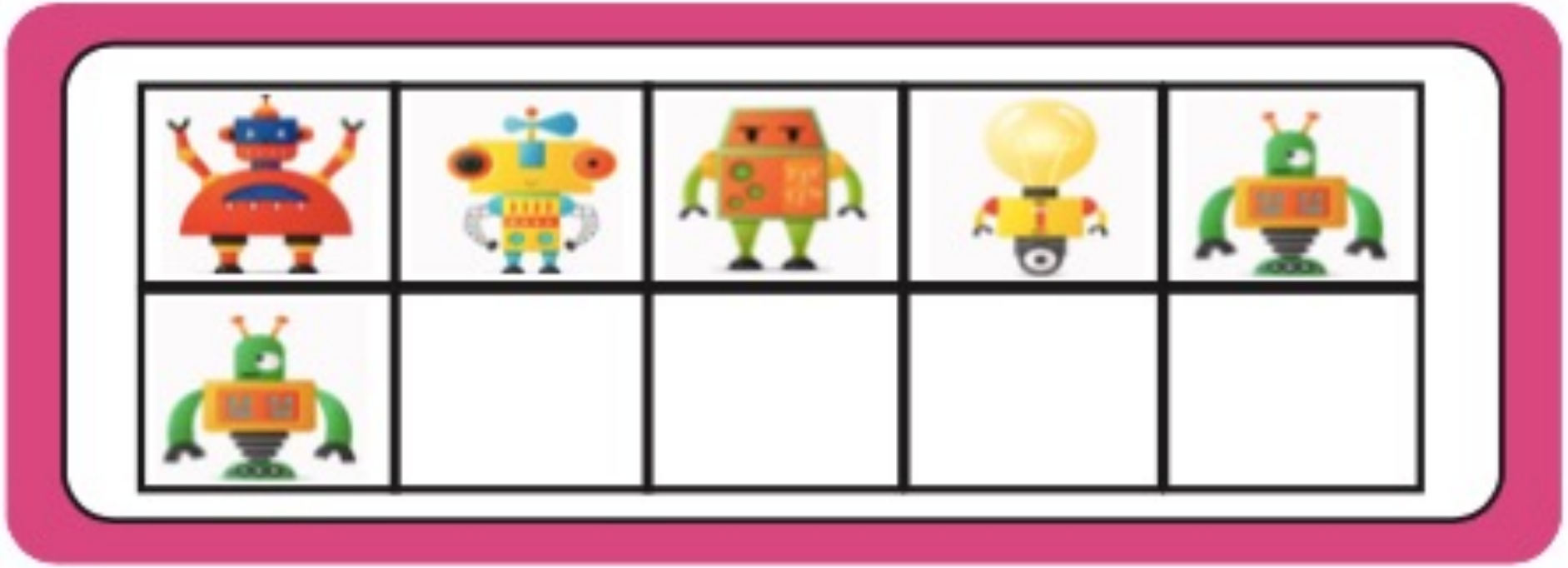

4

How many more to 10?

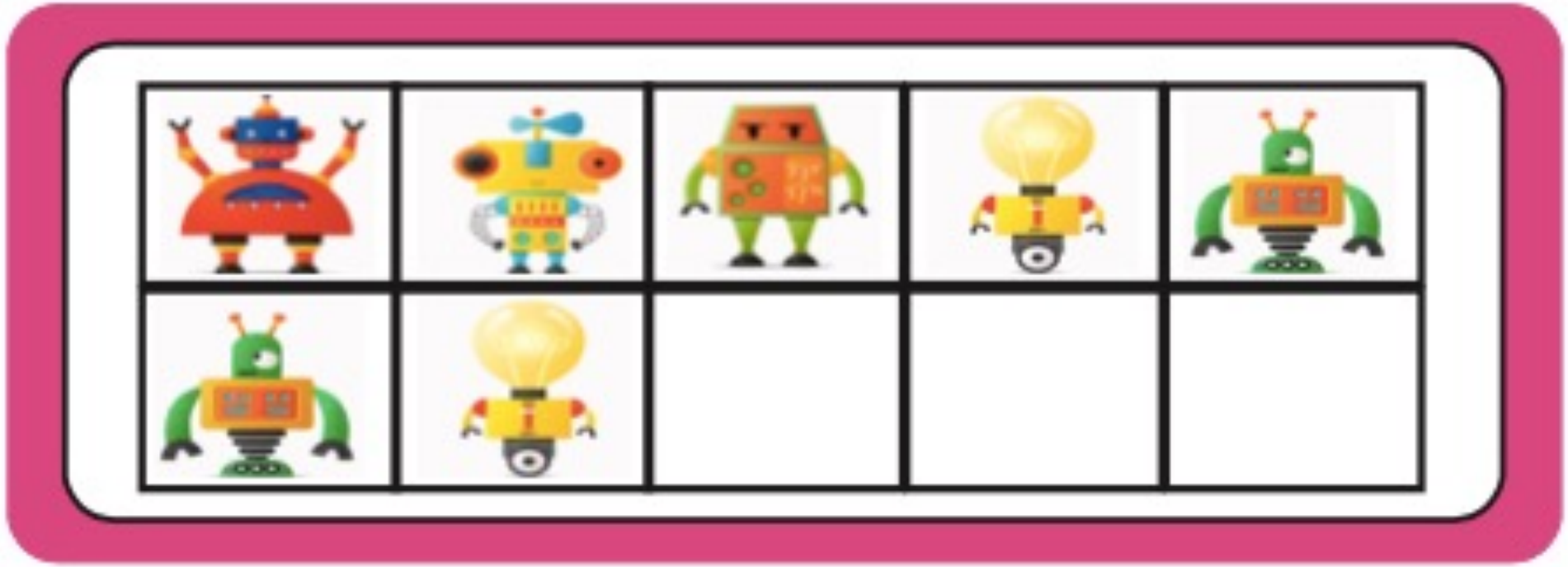

3

How many more to 10?

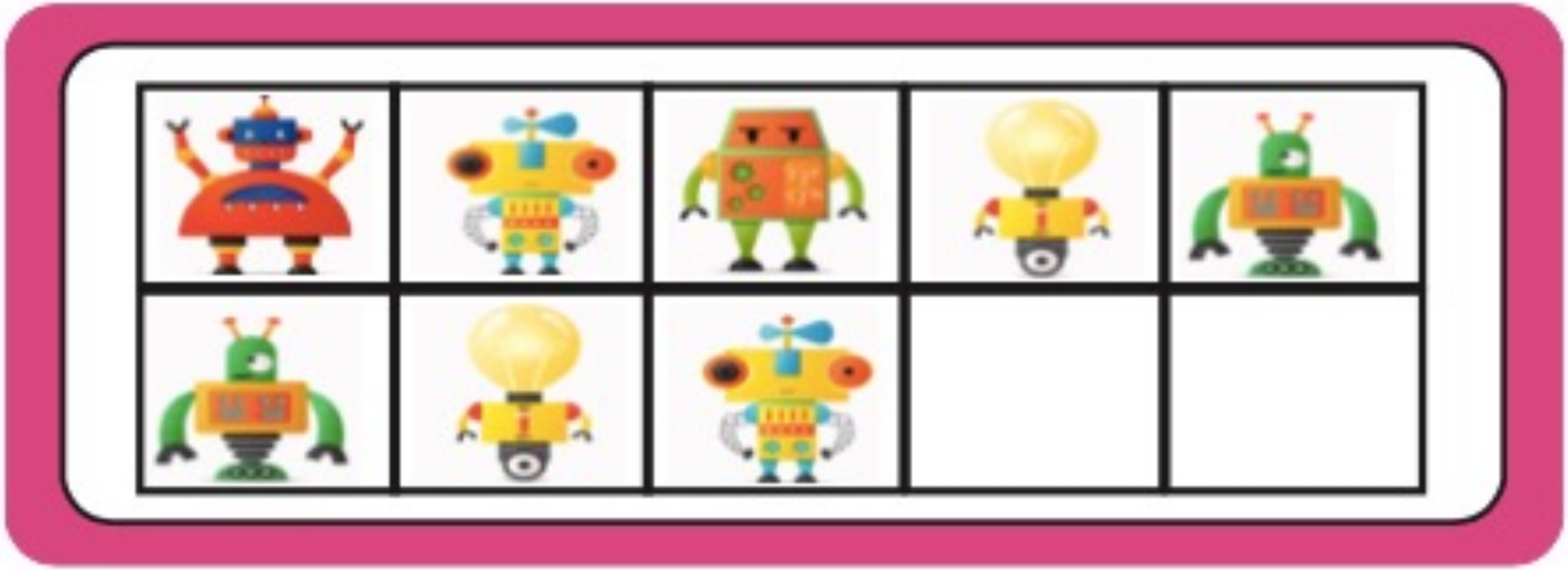

2

How many more to 10?

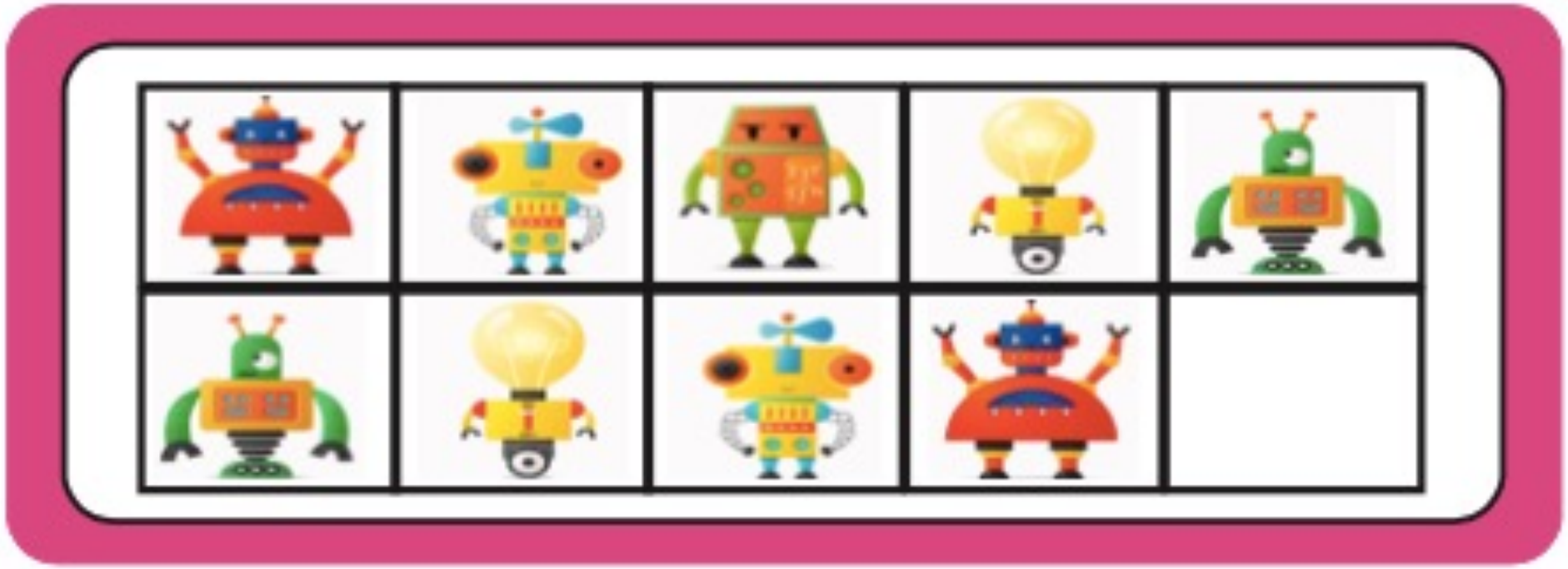

1

How many more to 10?

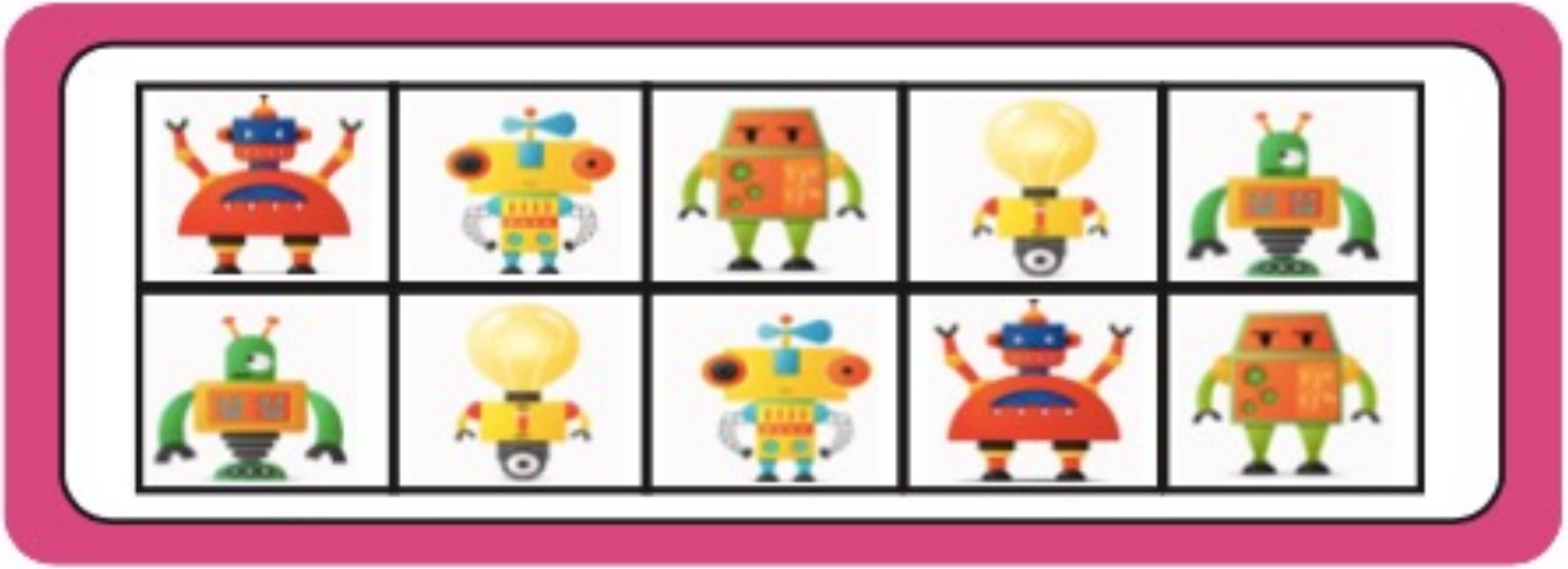

0

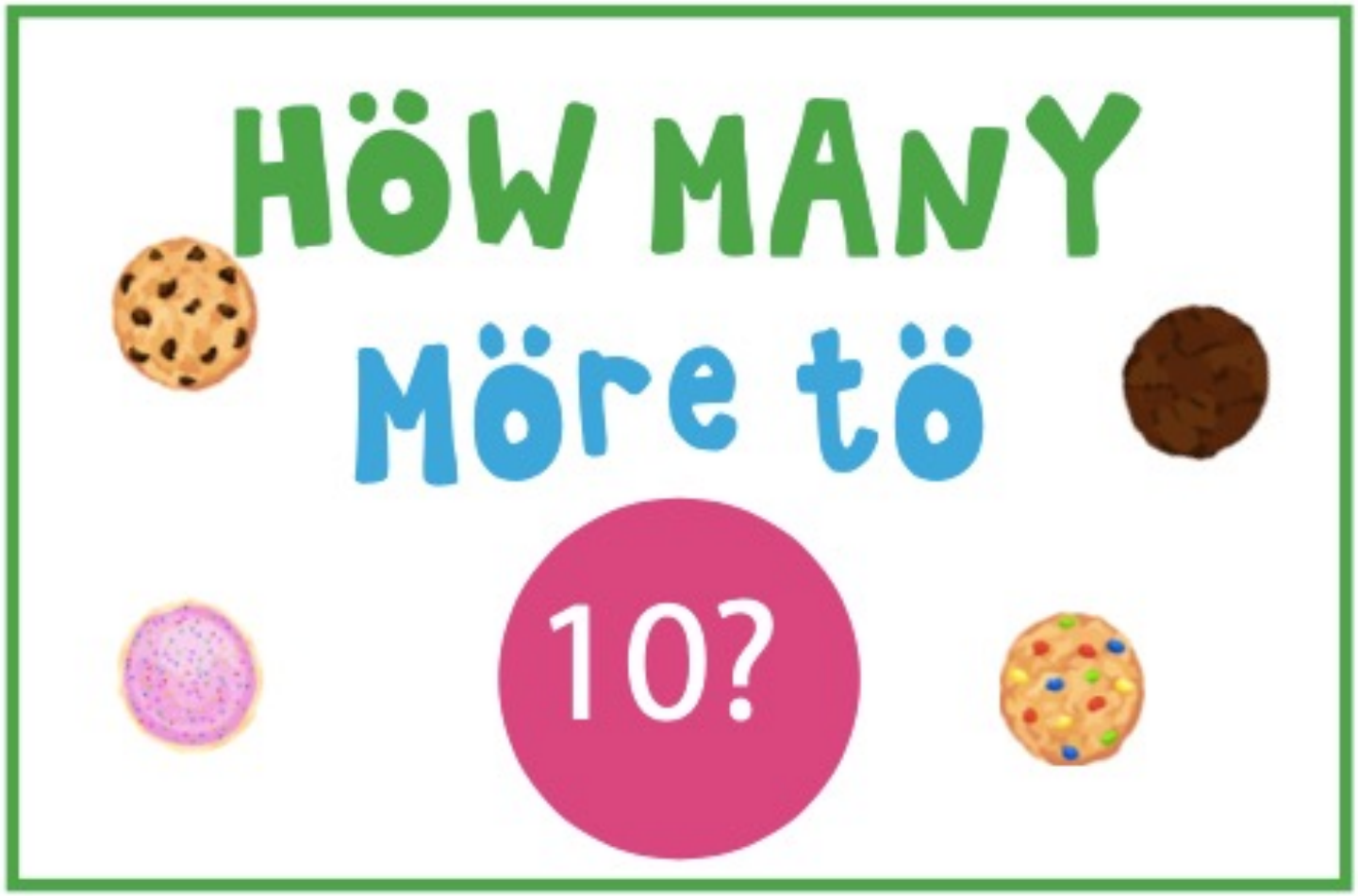
HÖW MANY
Möre tö
10?

How many more to 10?

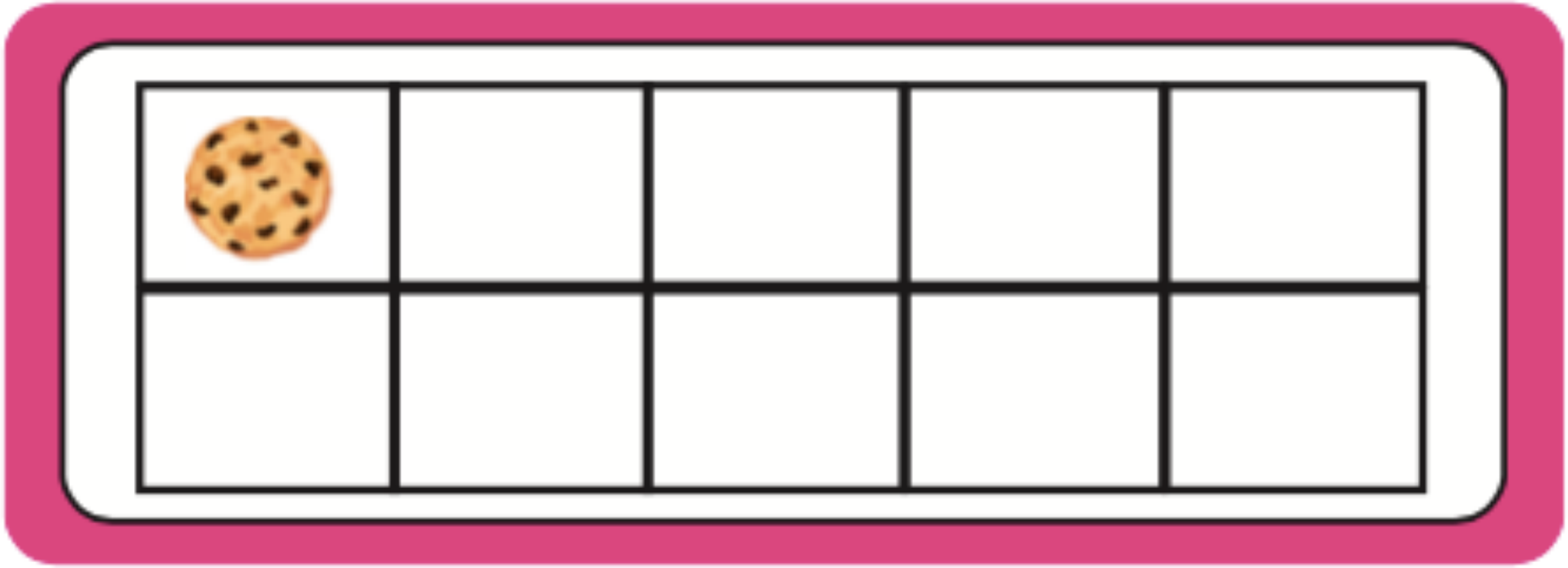

9

How many more to 10?

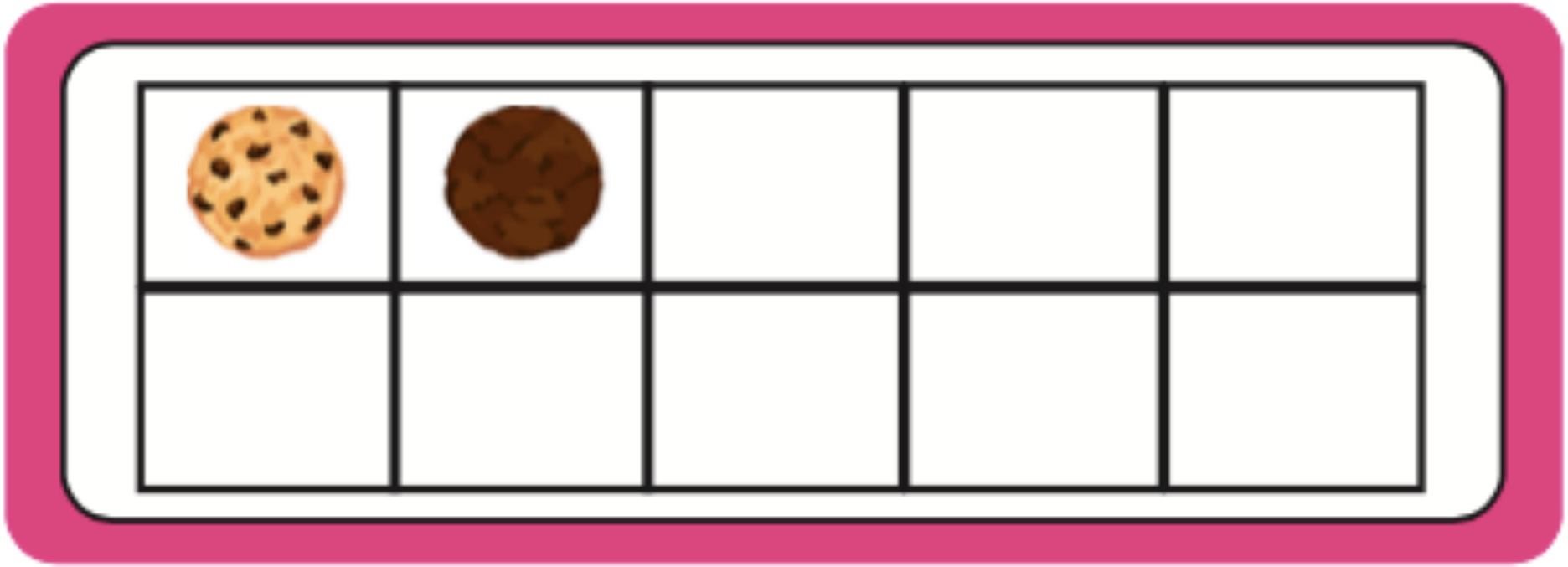

8

How many more to 10?

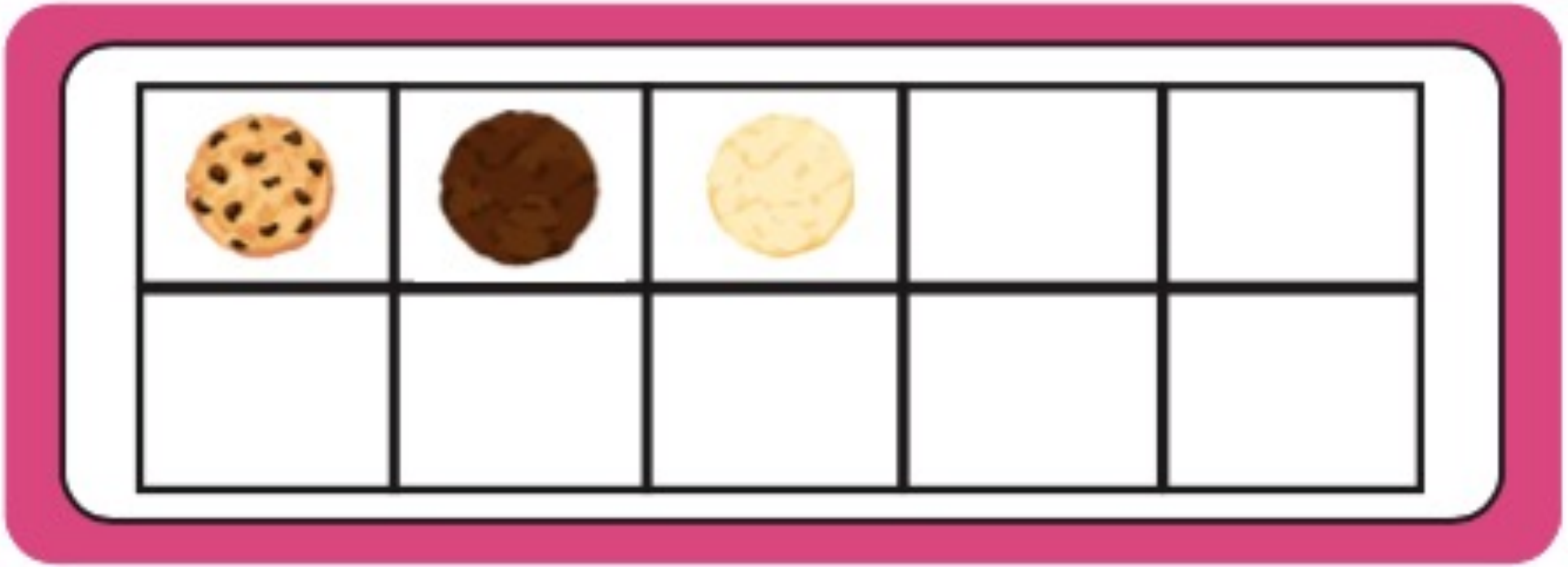

7

How many more to 10?

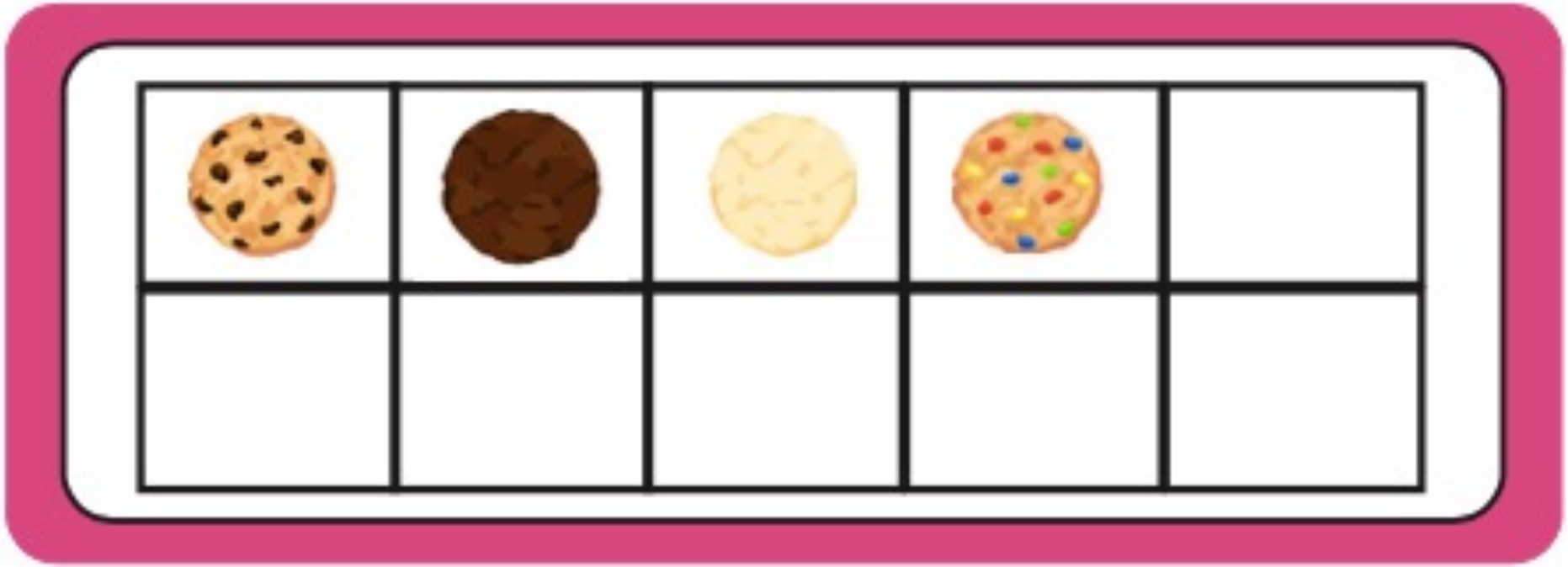

6

How many more to 10?

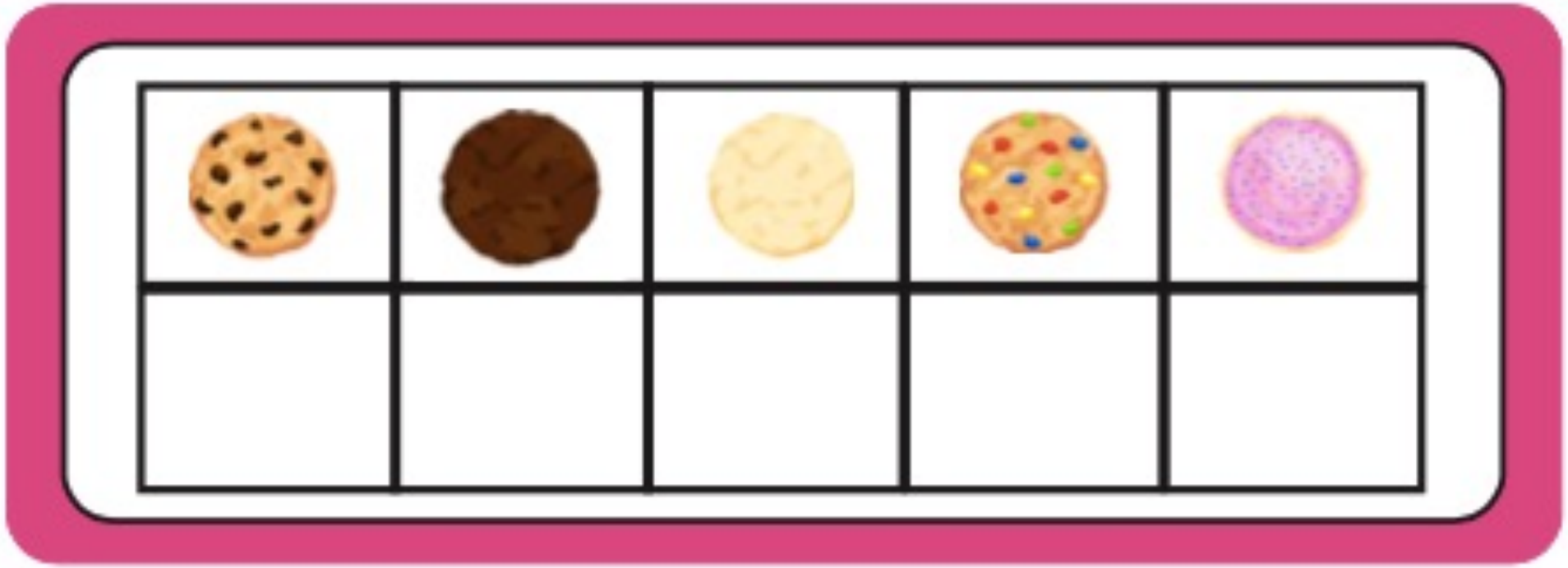

5

How many more to 10?

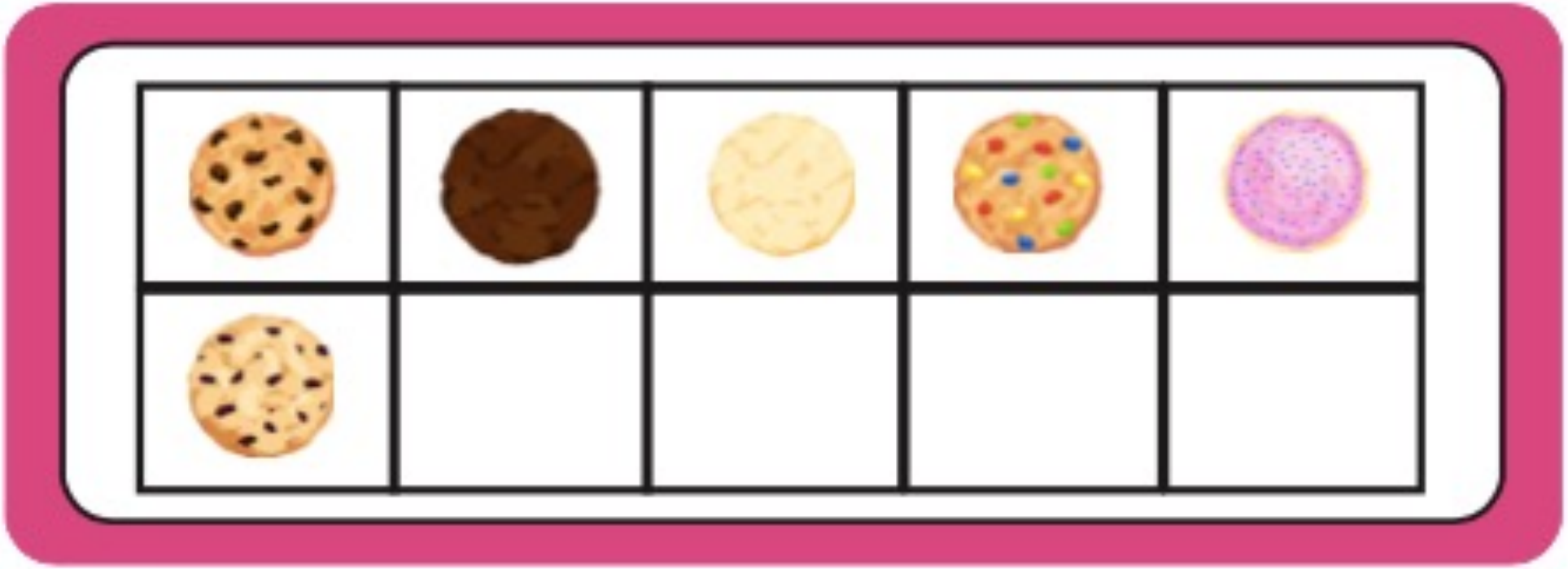

4

How many more to 10?

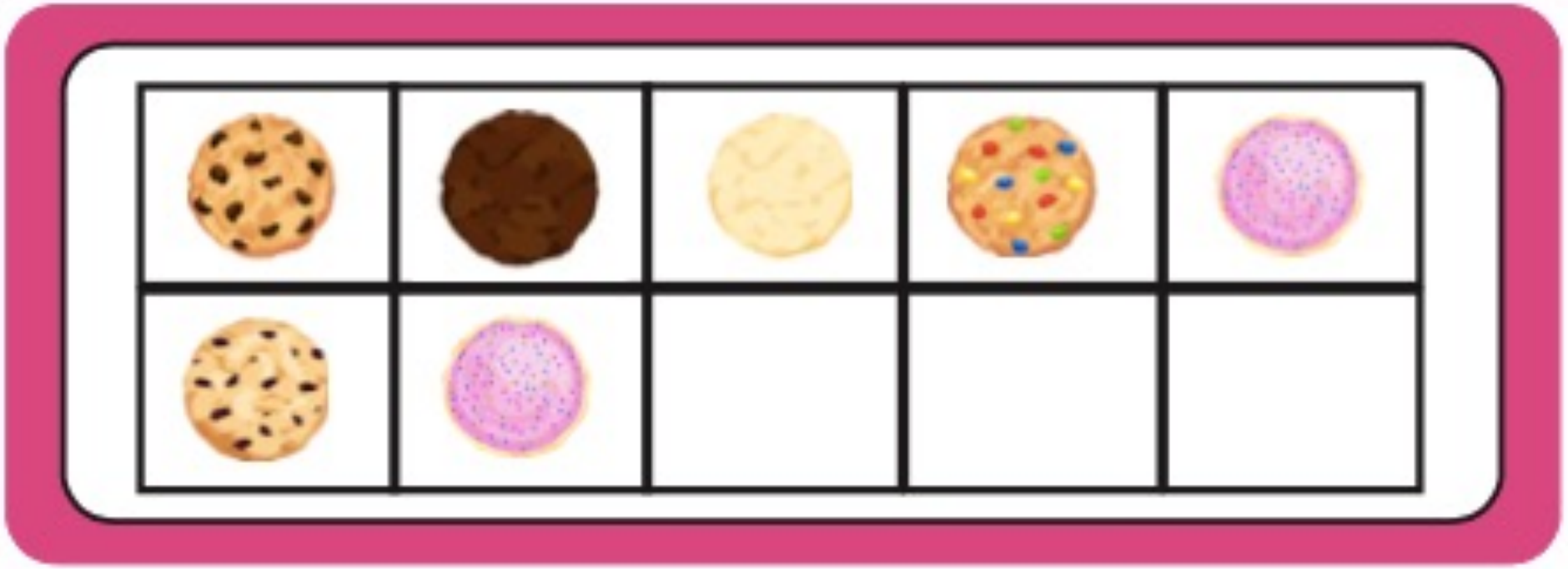

3

How many more to 10?

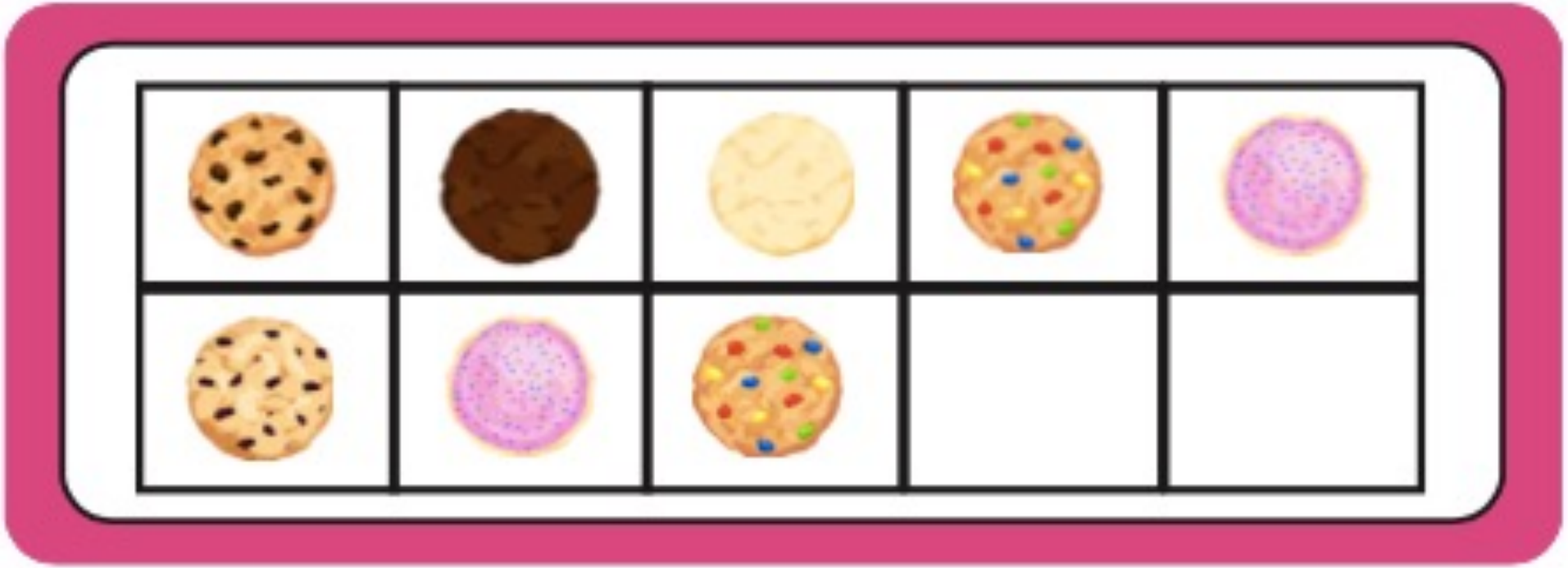

2

How many more to 10?

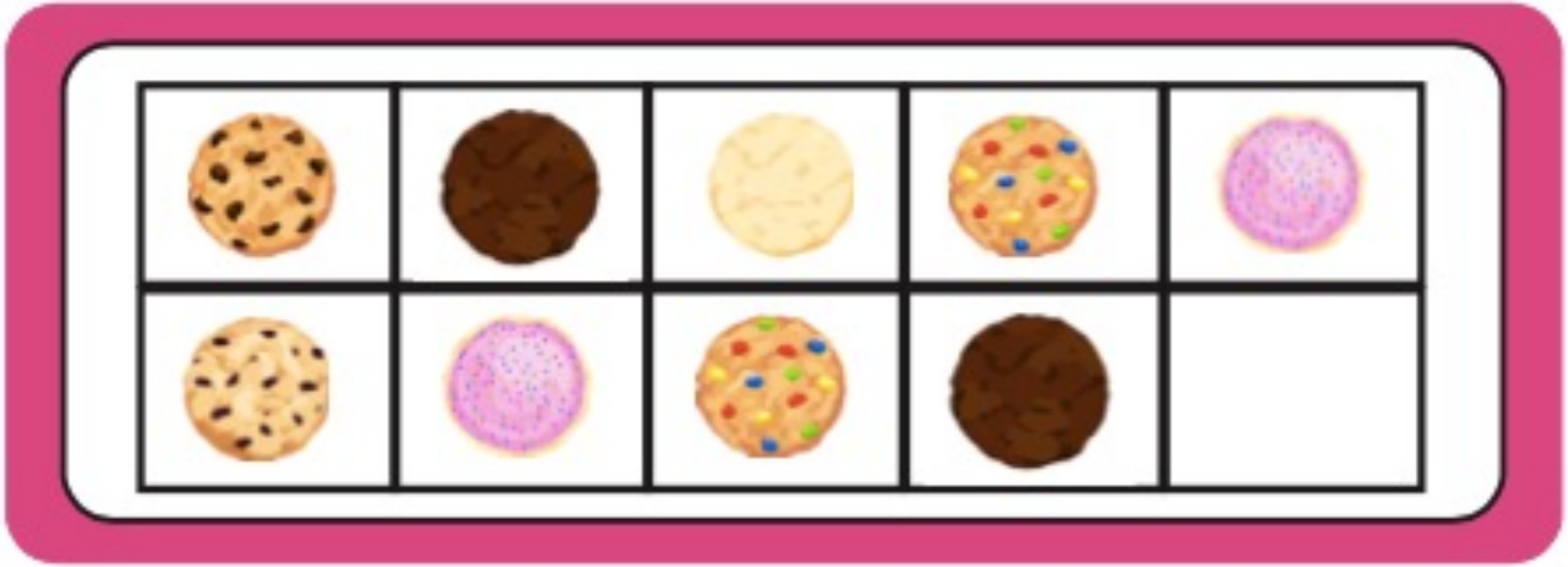

1

How many more to 10?

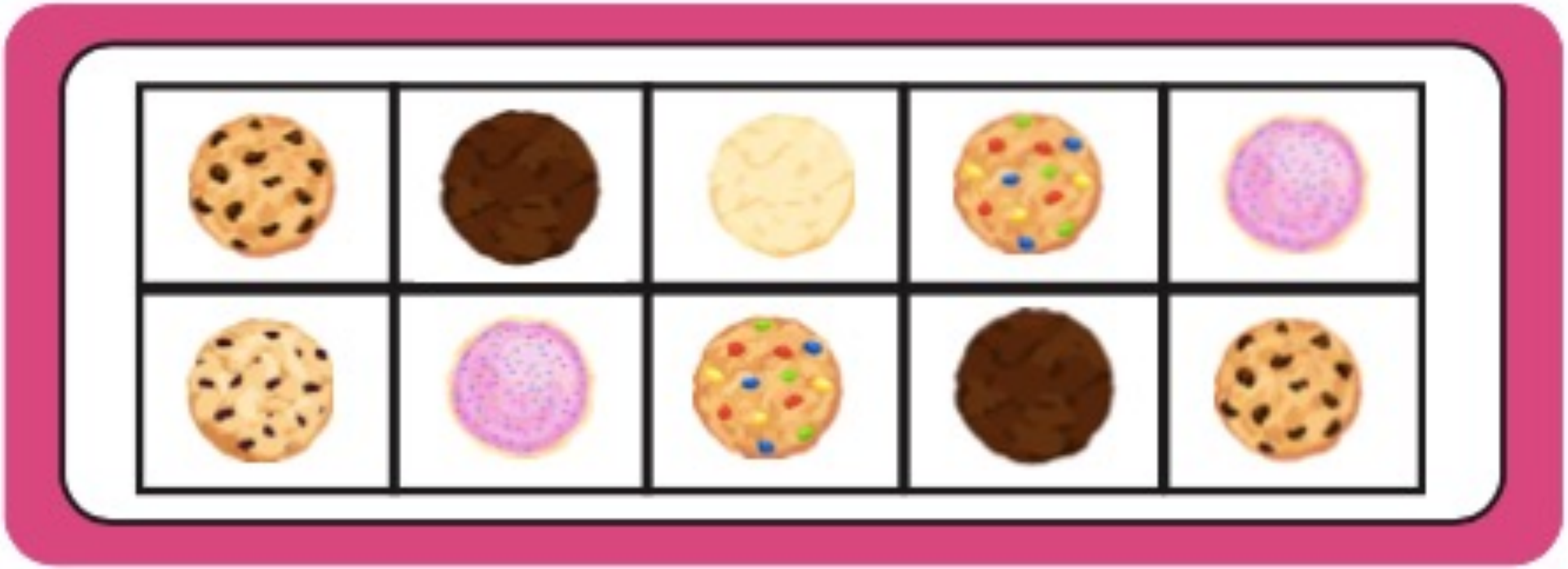

0

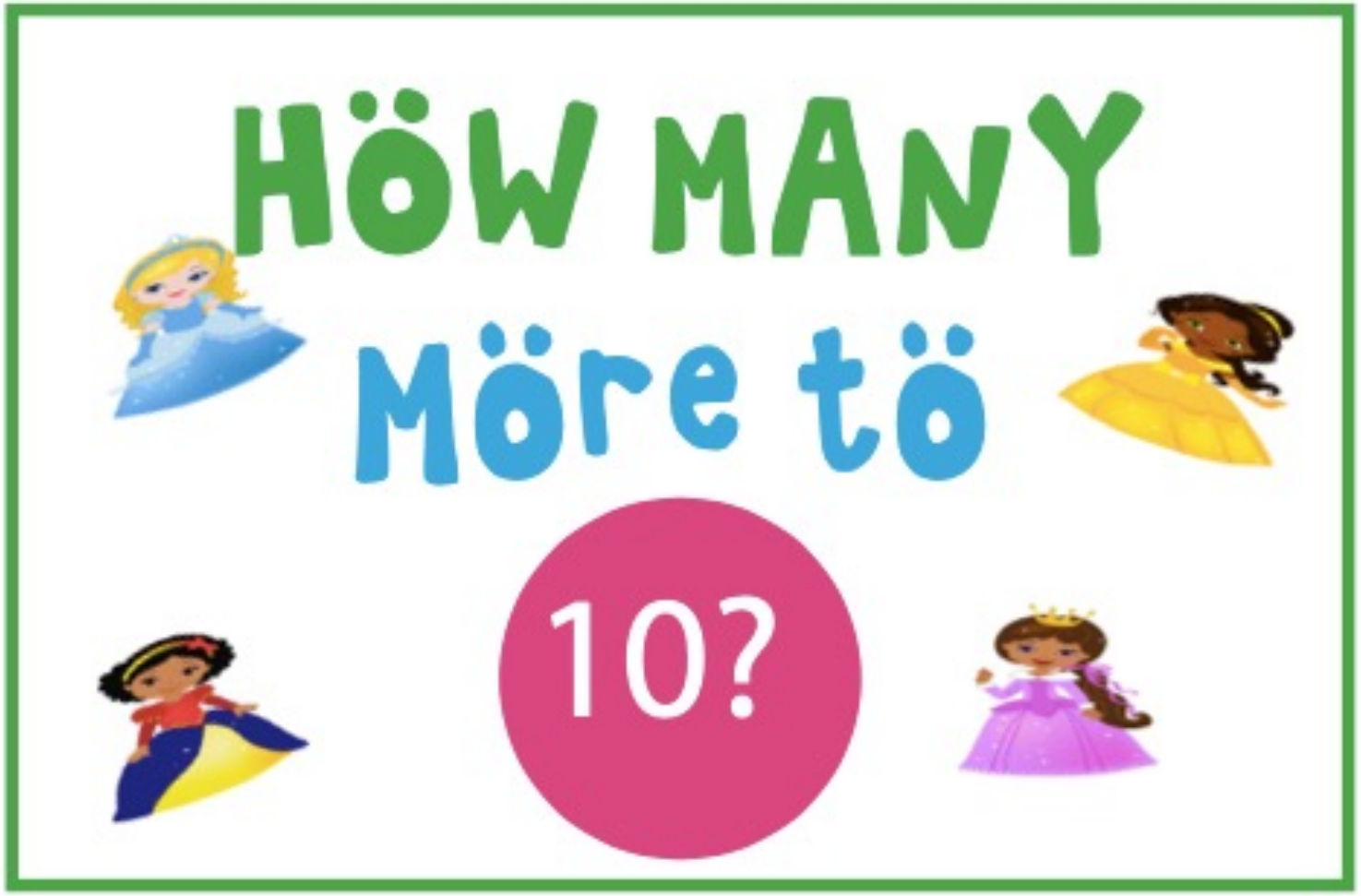
HÖW MANY
Möre tö
10?

How many more to 10?

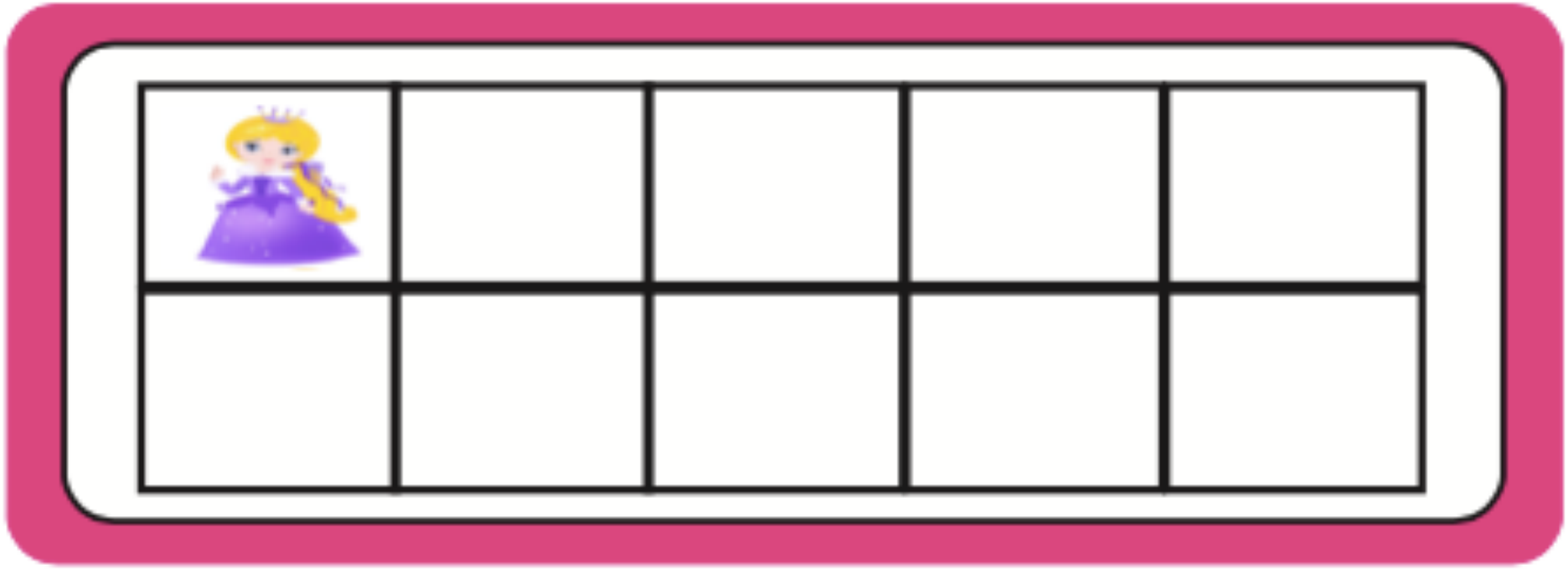

9

How many more to 10?

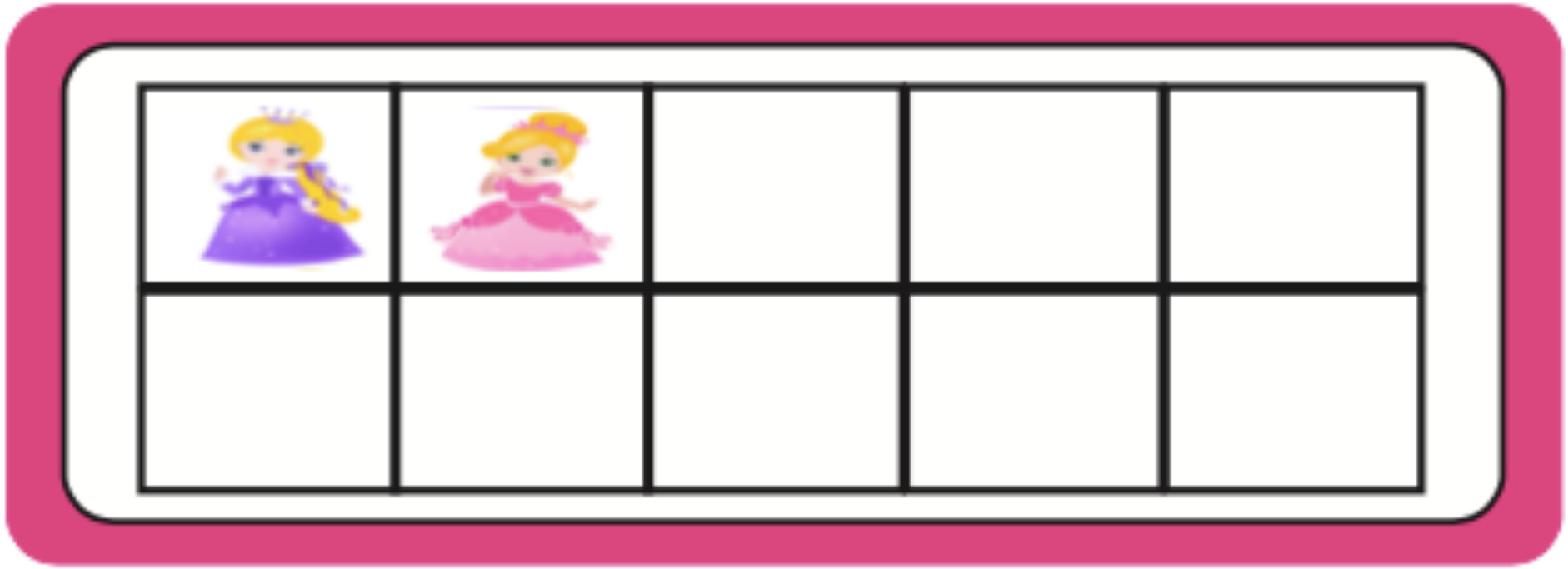

8

How many more to 10?

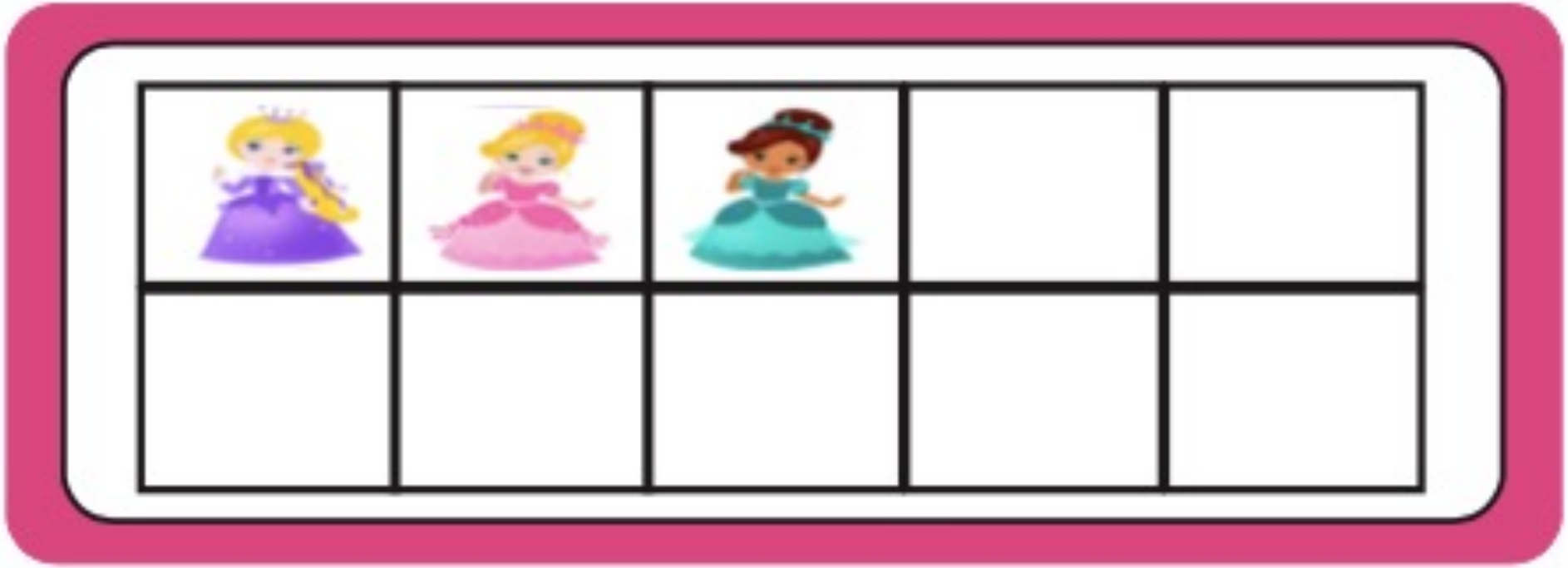

7

How many more to 10?

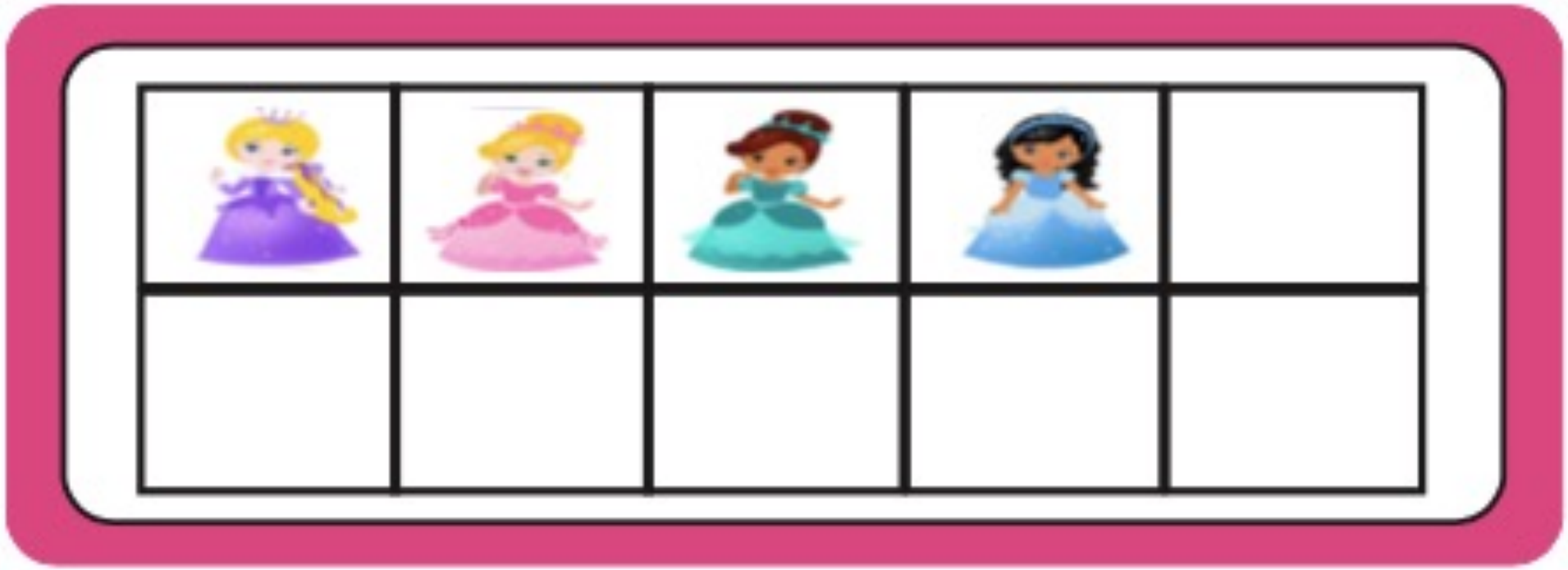

6

How many more to 10?

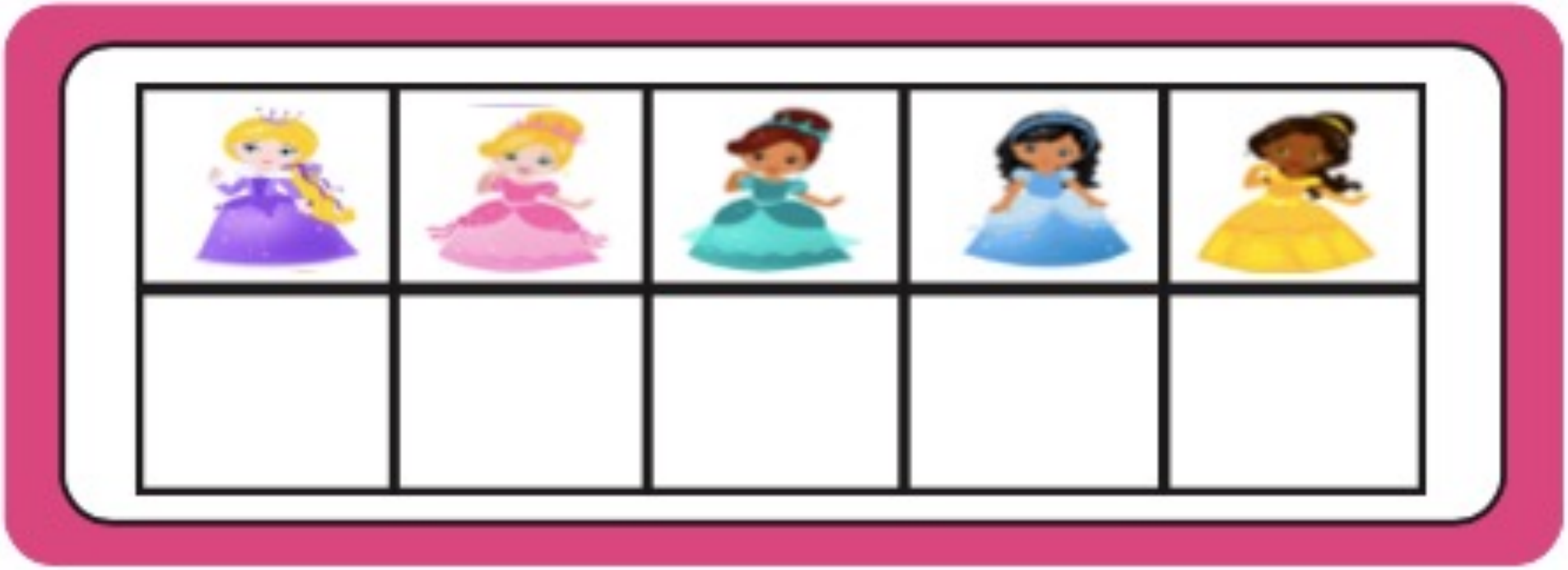

5

How many more to 10?

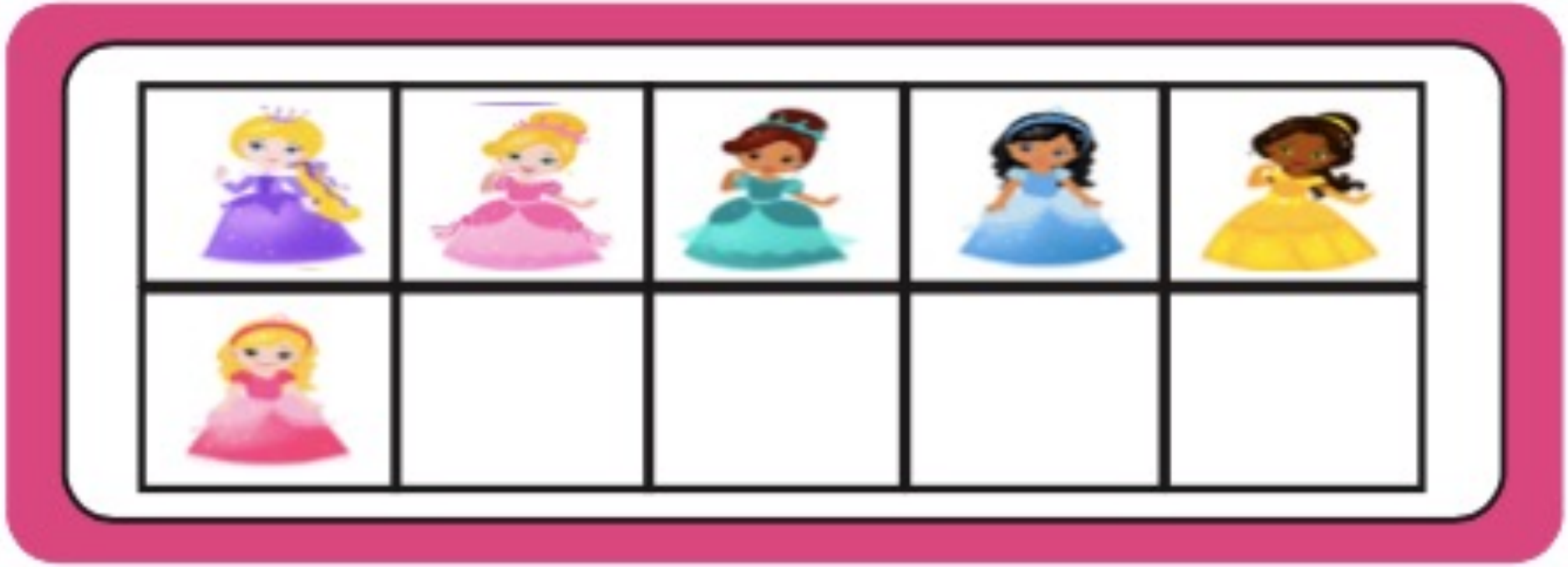

4

How many more to 10?

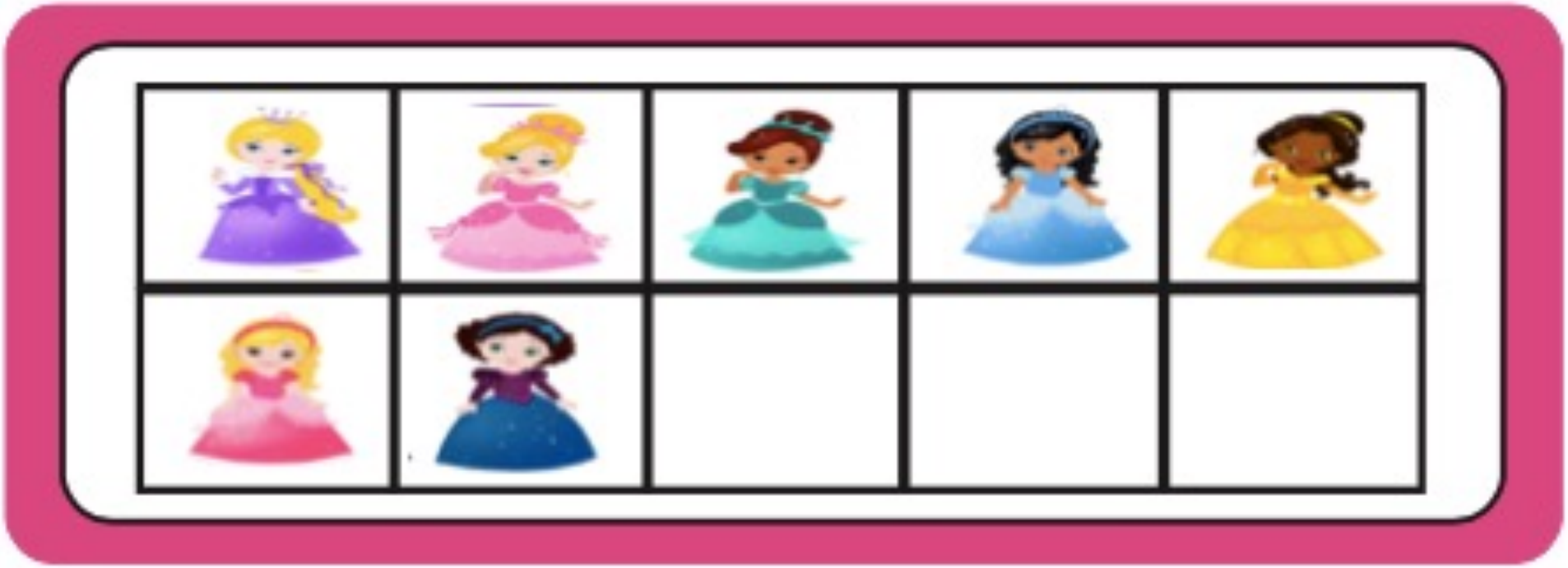

3

How many more to 10?

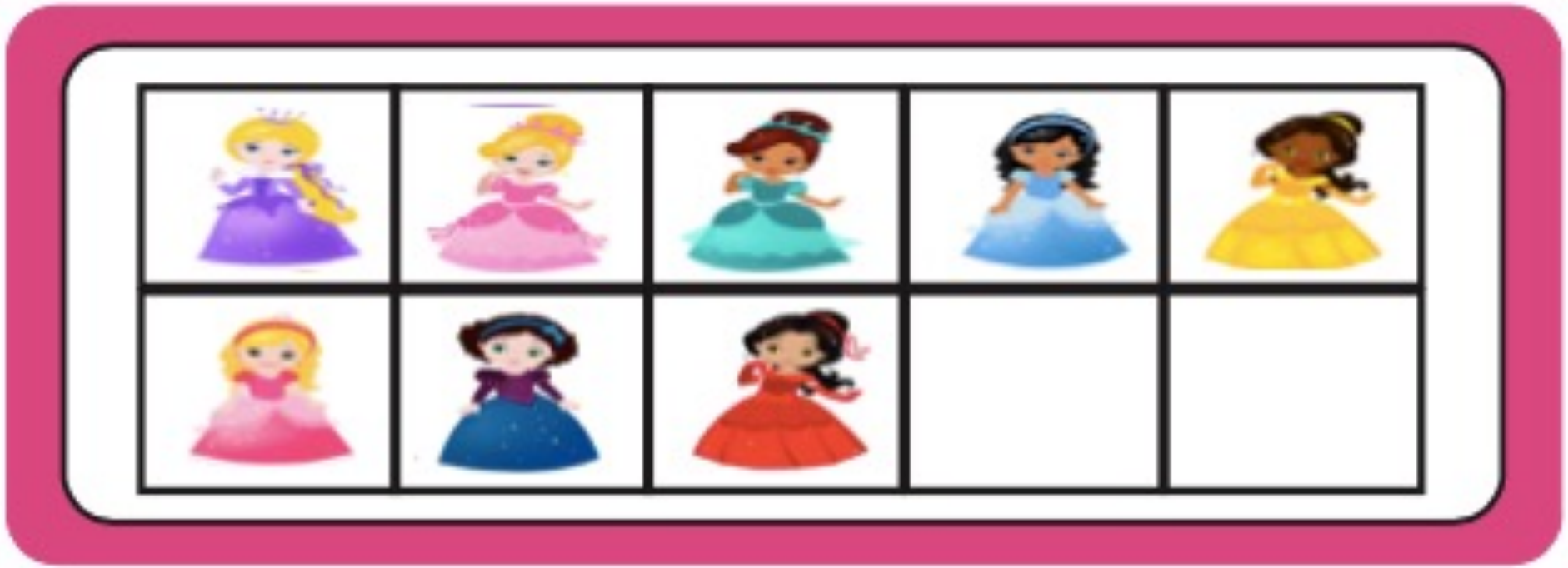

2

How many more to 10?

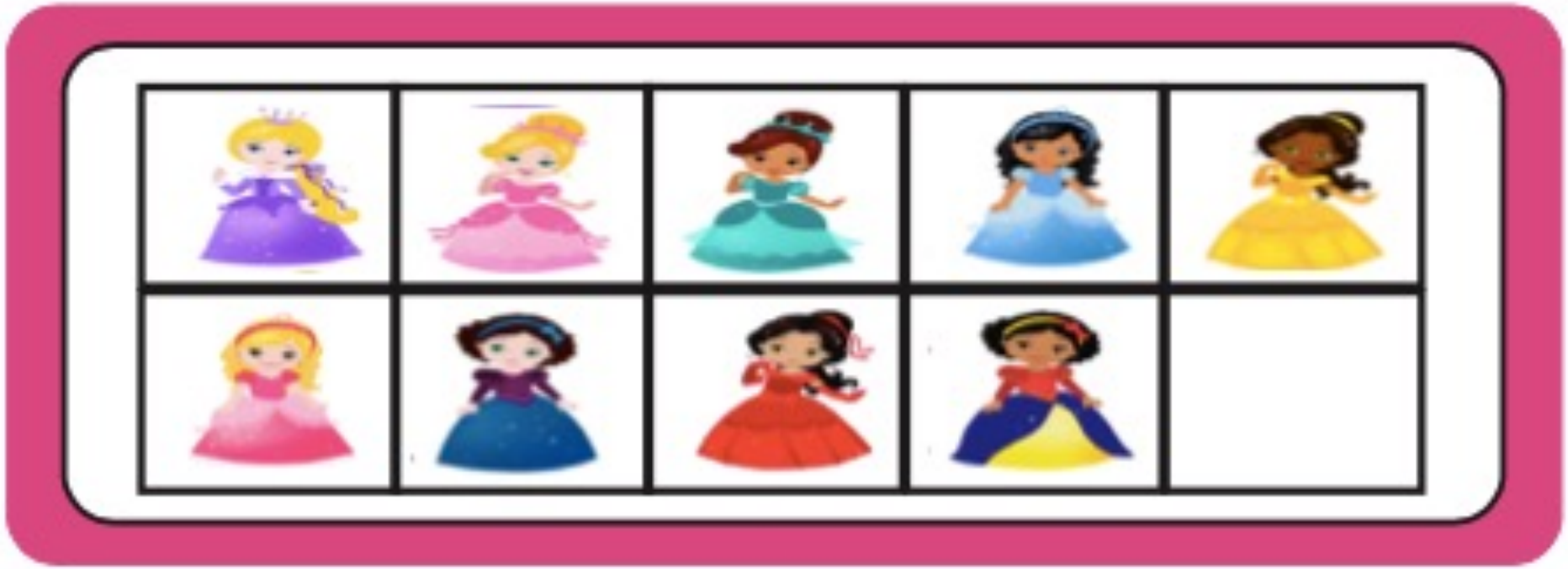

1

How many more to 10?

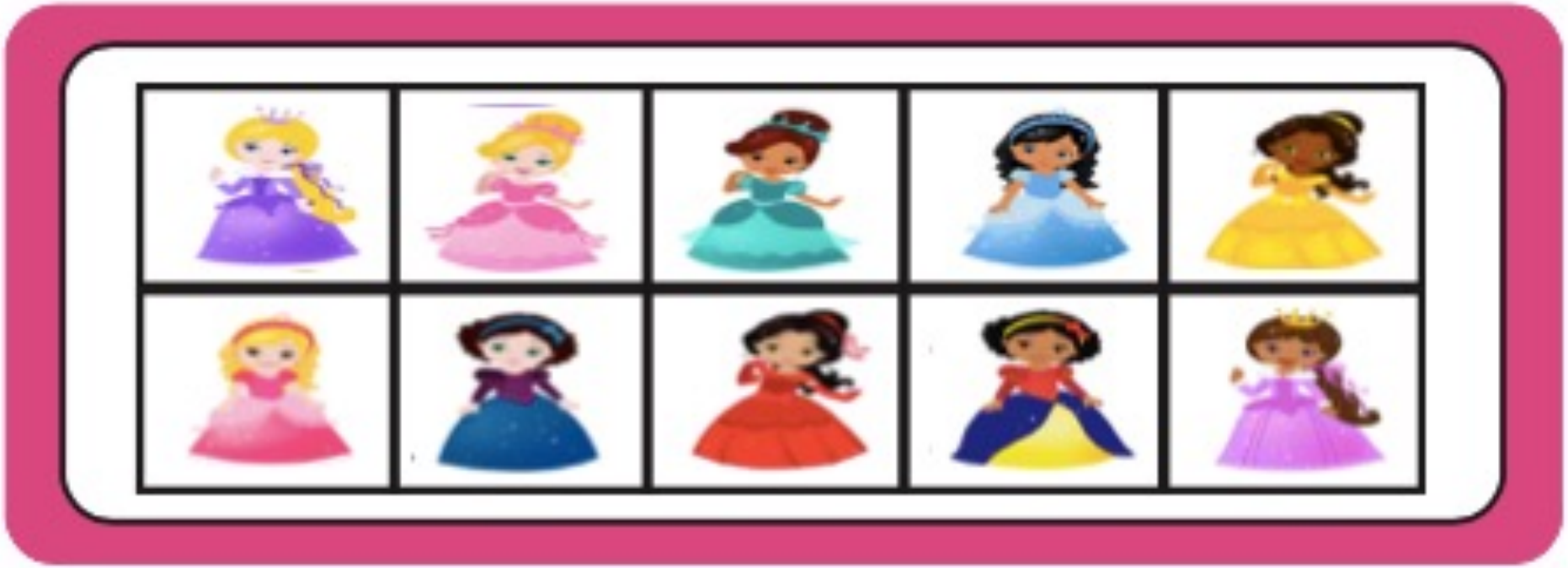

0

HÖW MANY

Möre tö

10?

How many more to 10?

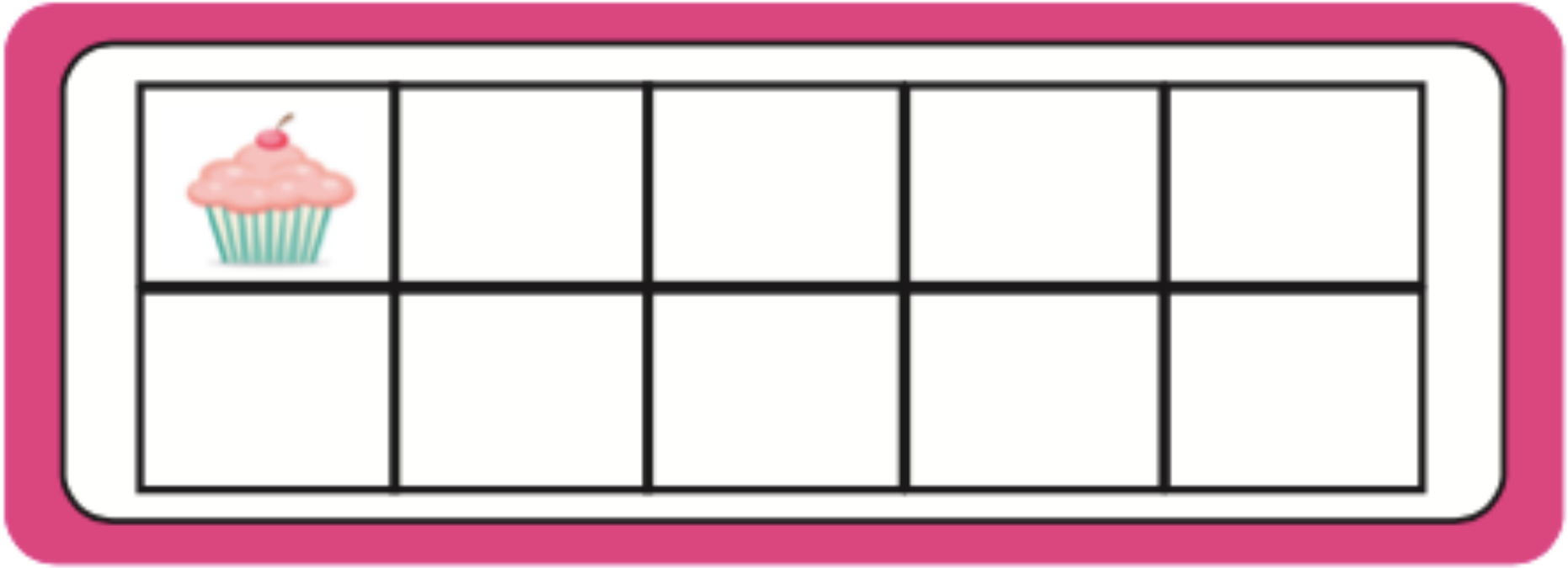

9

How many more to 10?

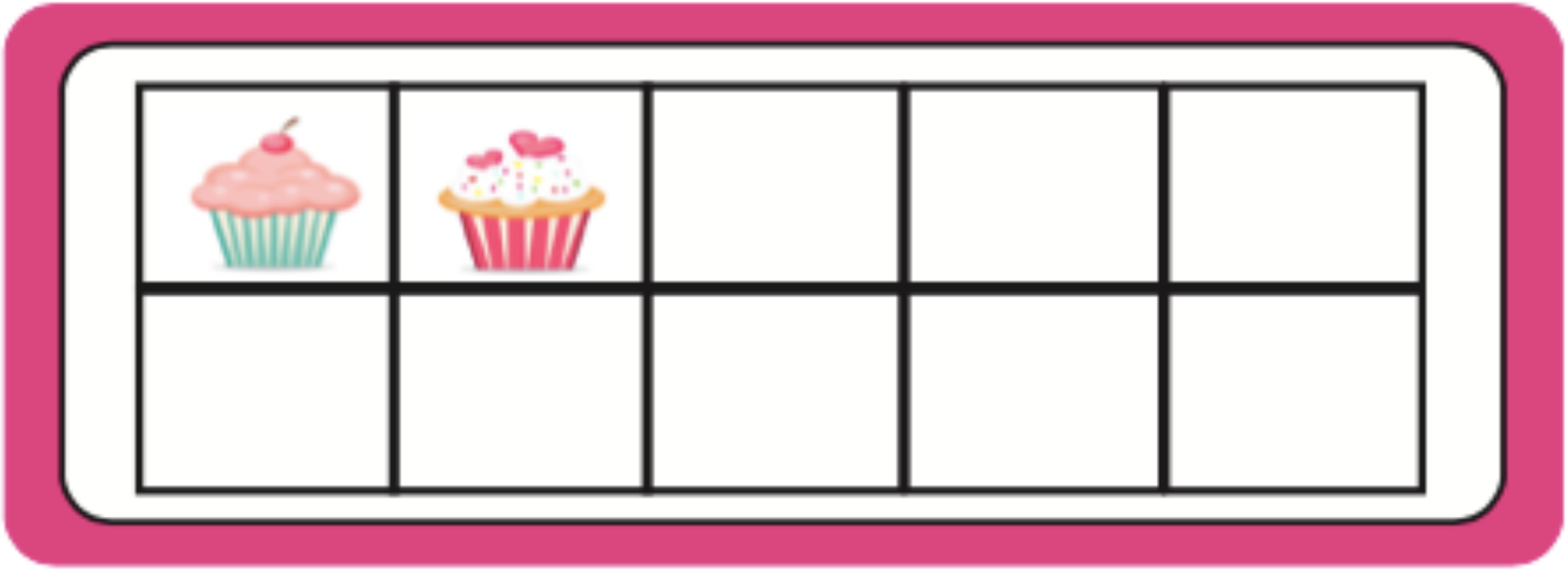

8

How many more to 10?

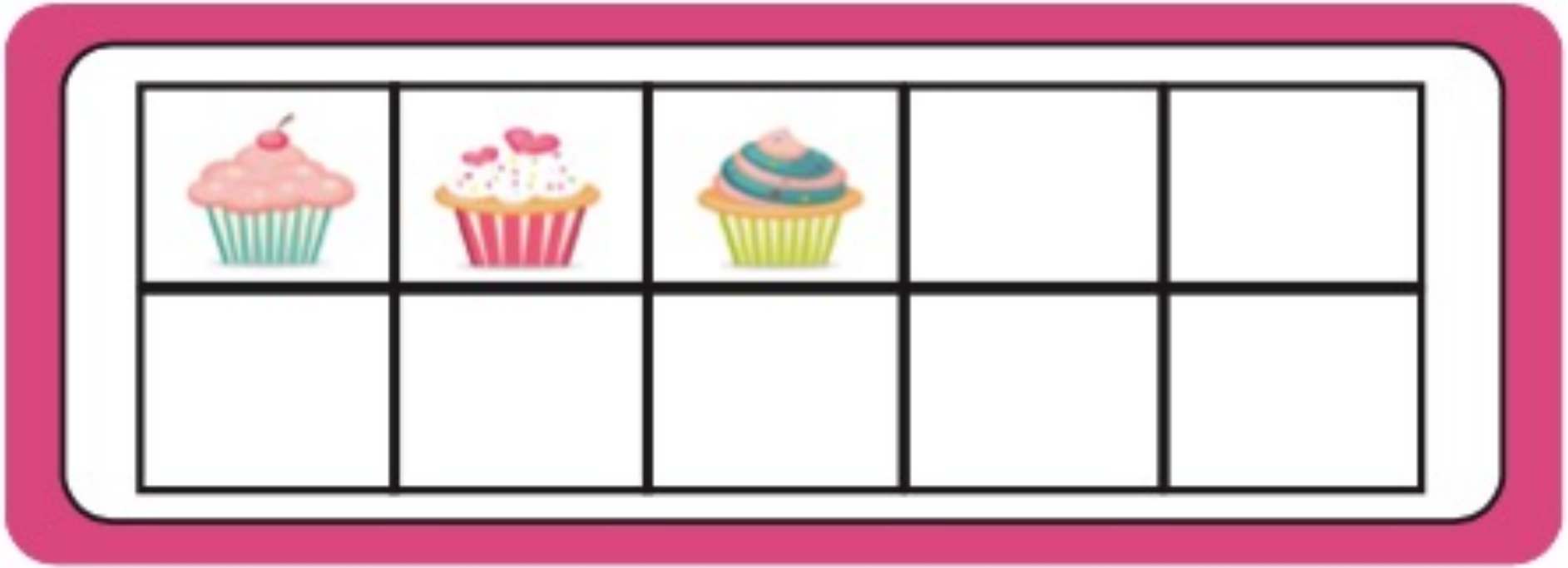

7

How many more to 10?

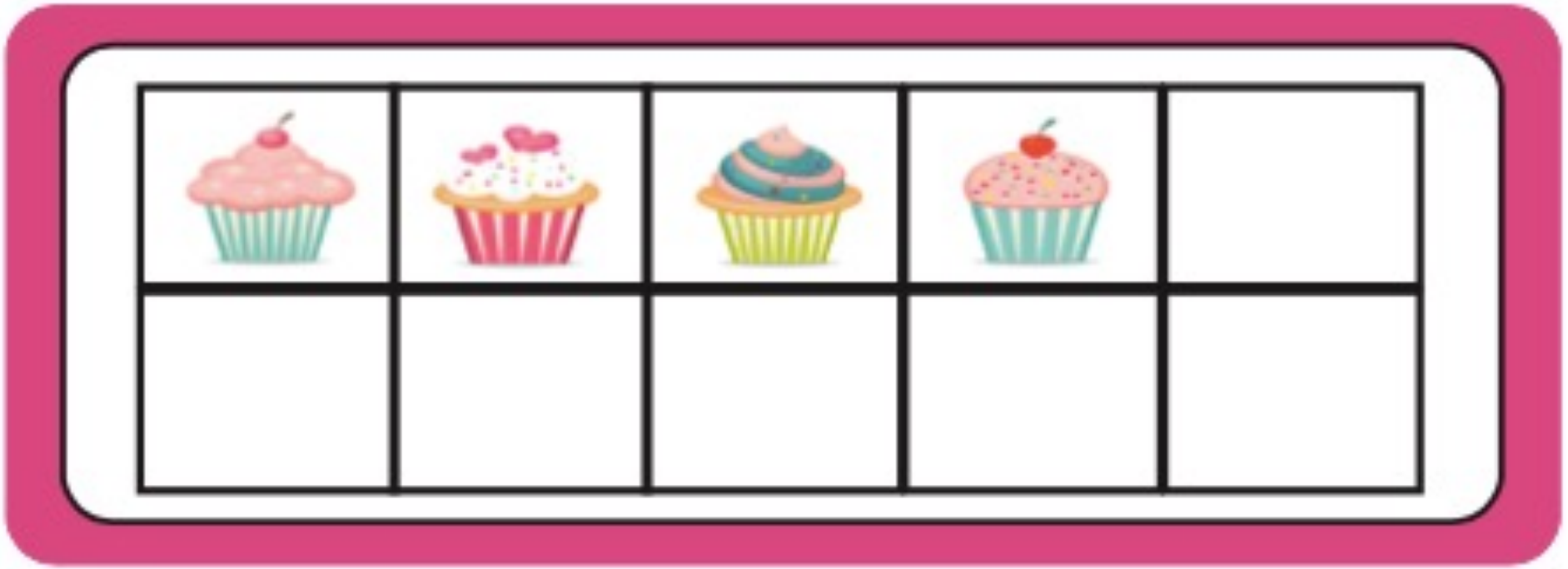

6

How many more to 10?

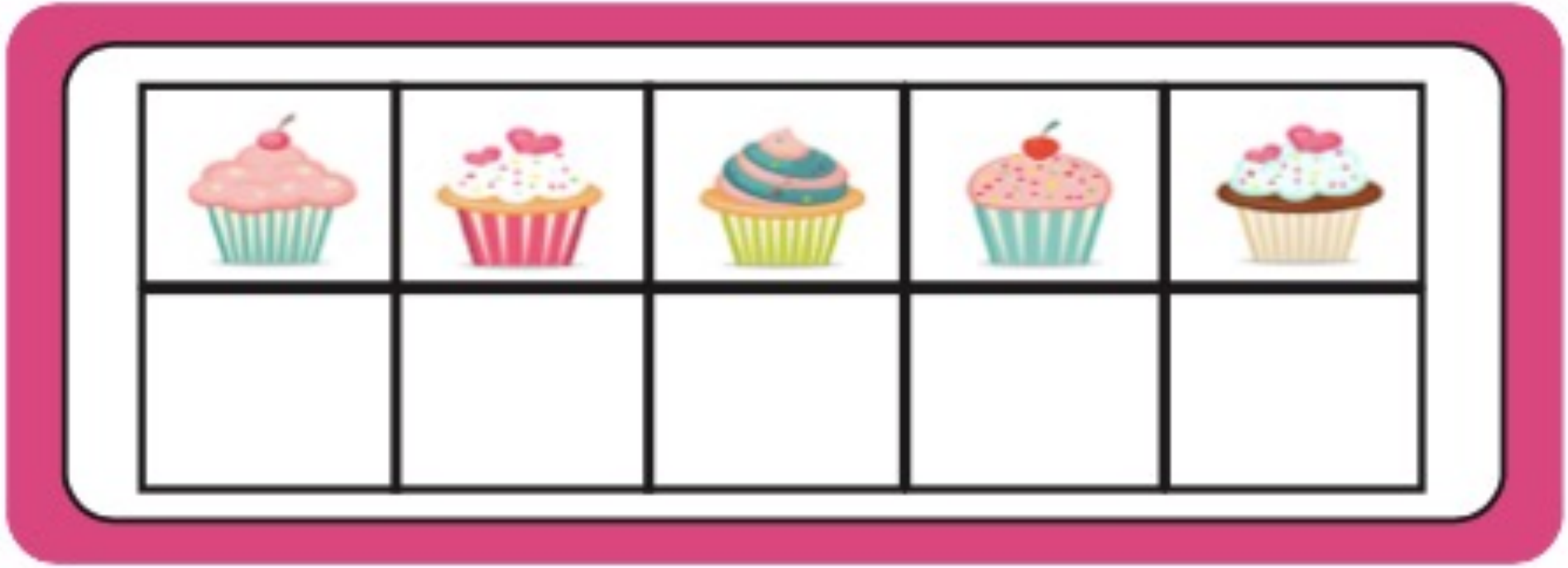

5

How many more to 10?

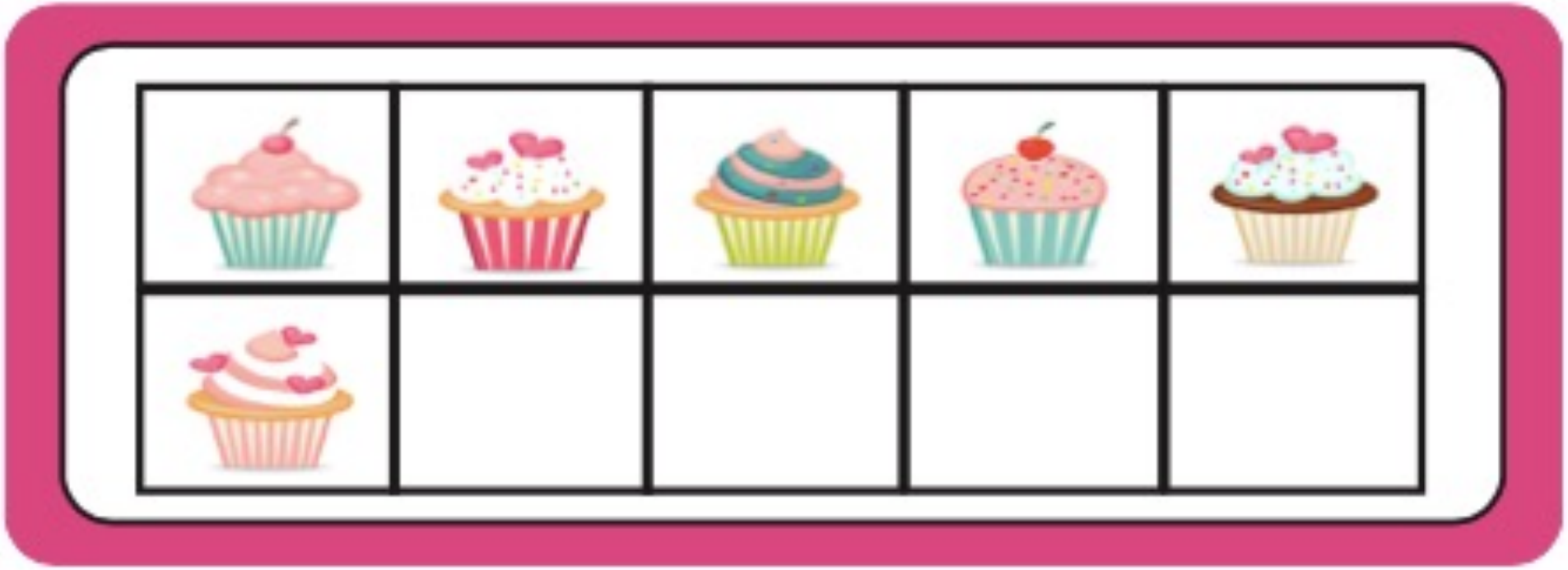

4

How many more to 10?

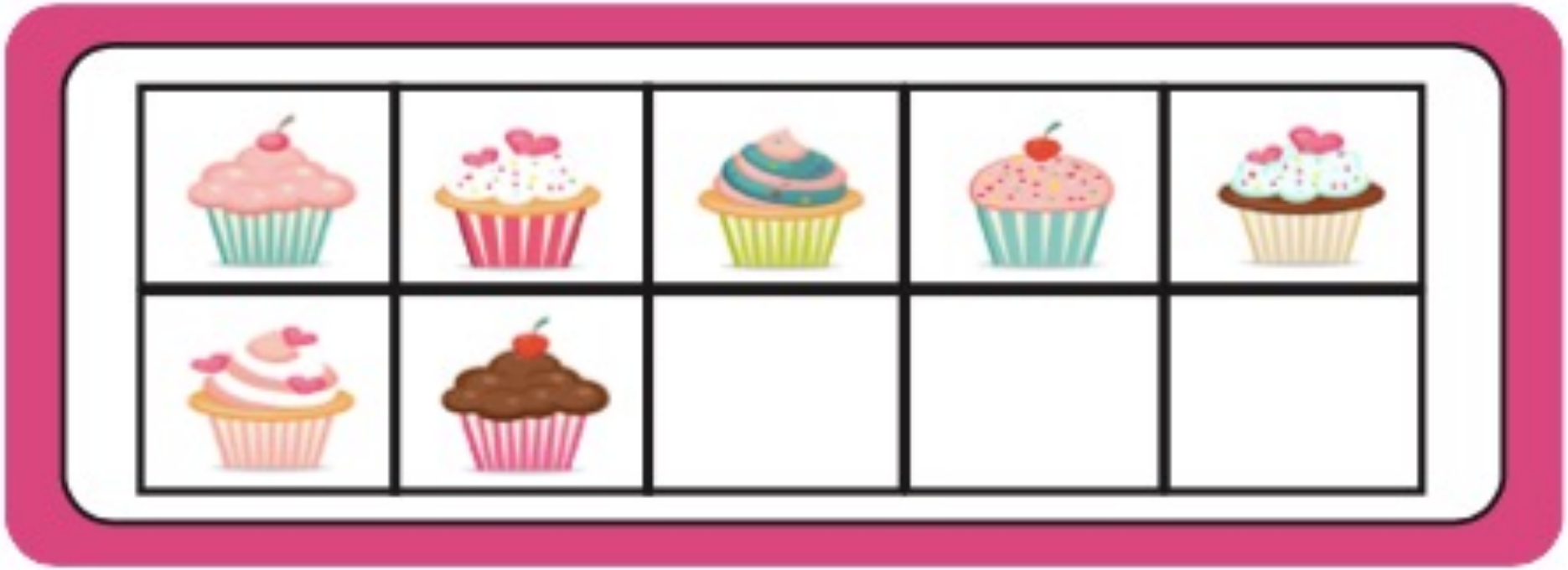

3

How many more to 10?

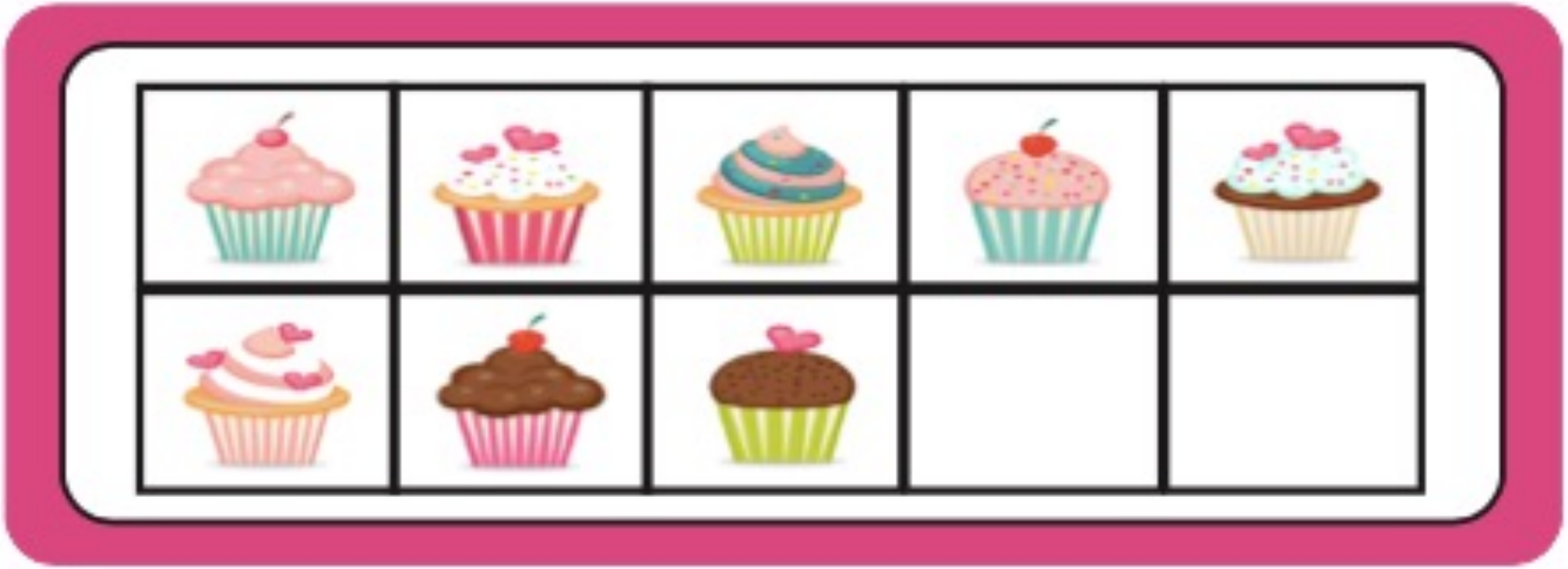

2

How many more to 10?

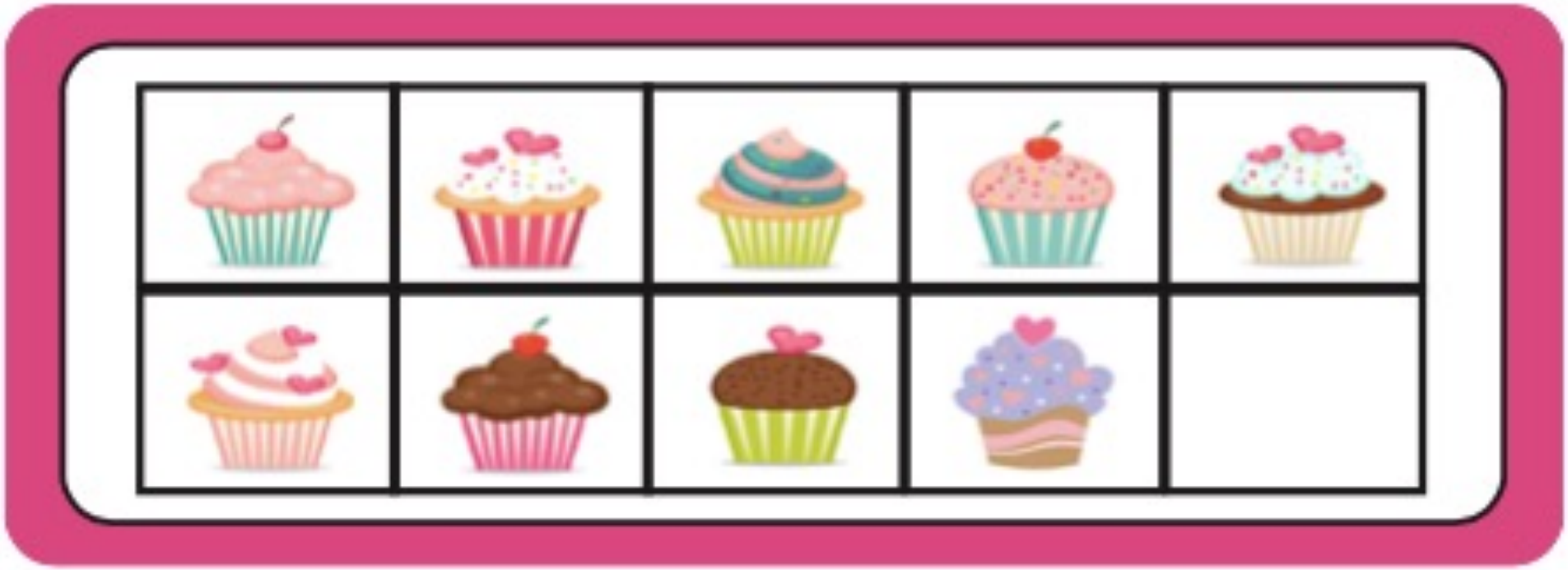

1

How many more to 10?

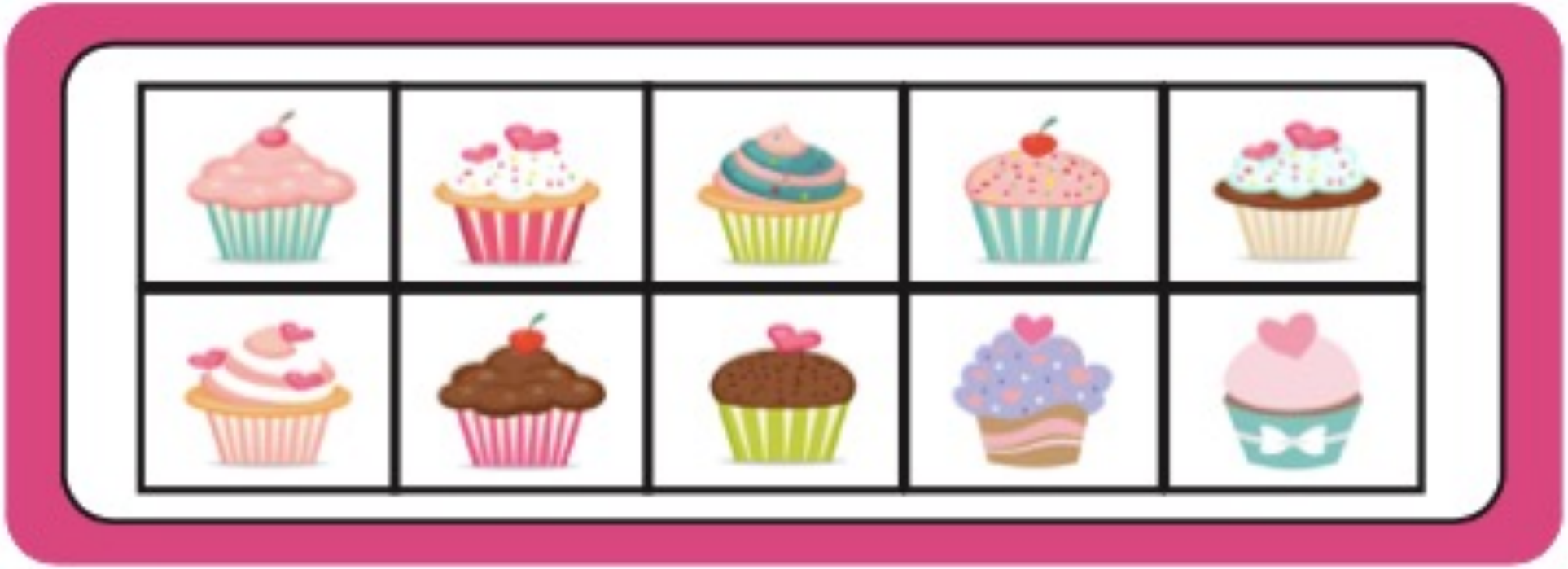

0

HÖW MANY

Möre tö

10?

How many more to 10?

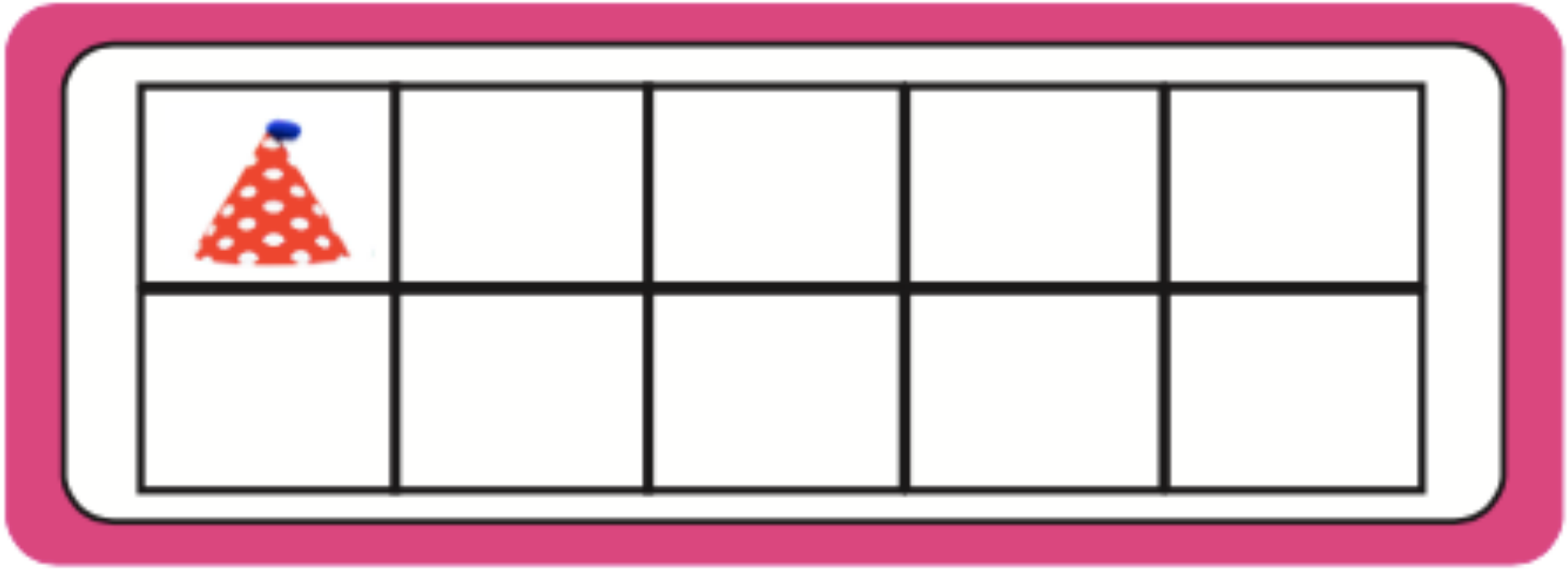

9

How many more to 10?

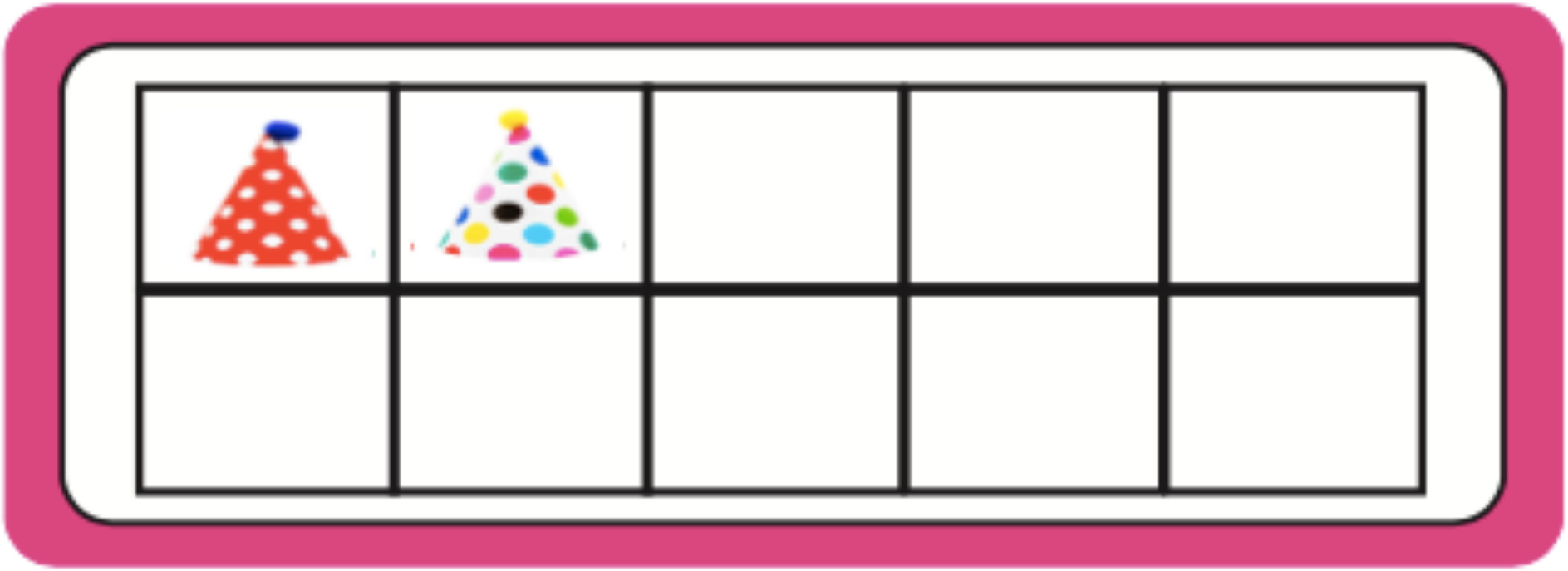

8

How many more to 10?

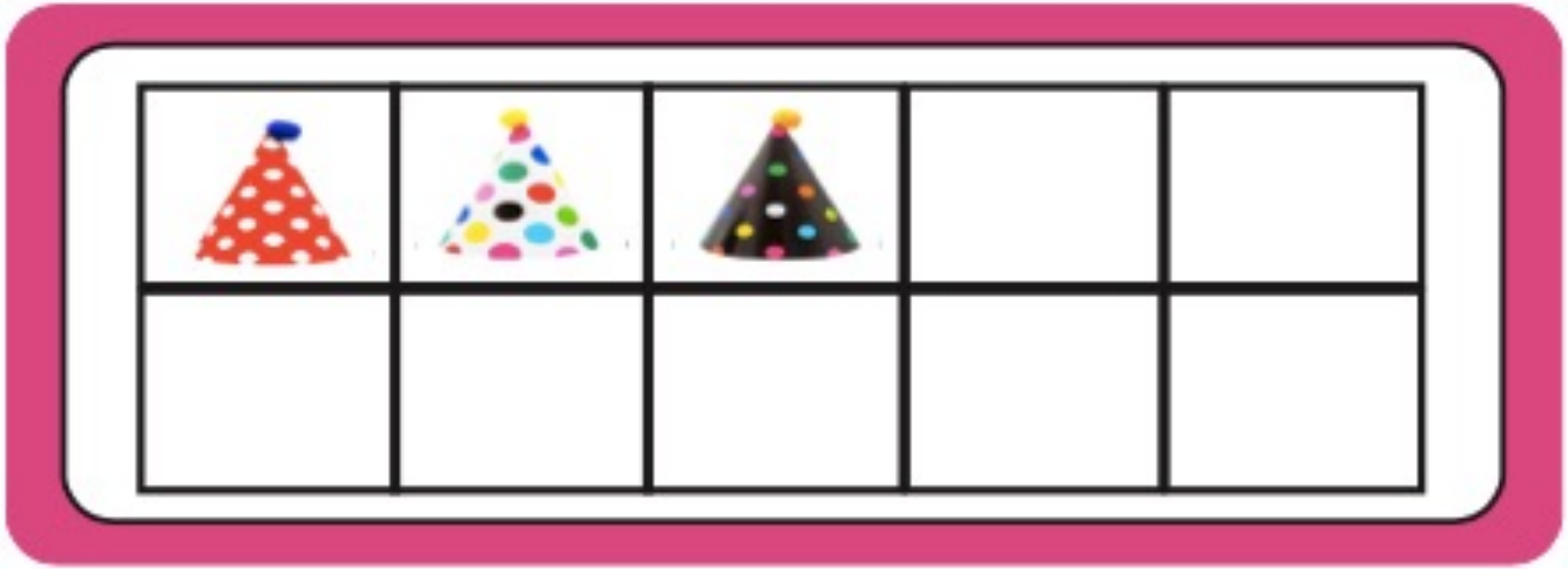

7

How many more to 10?

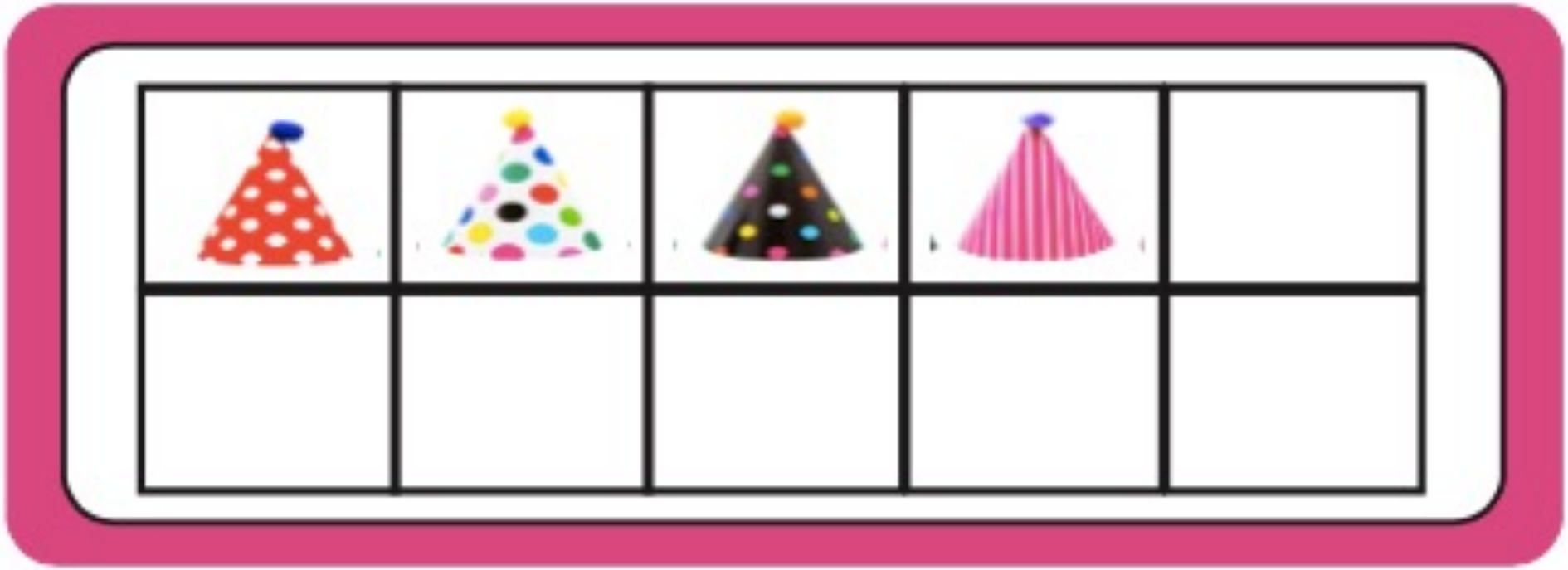

6

How many more to 10?

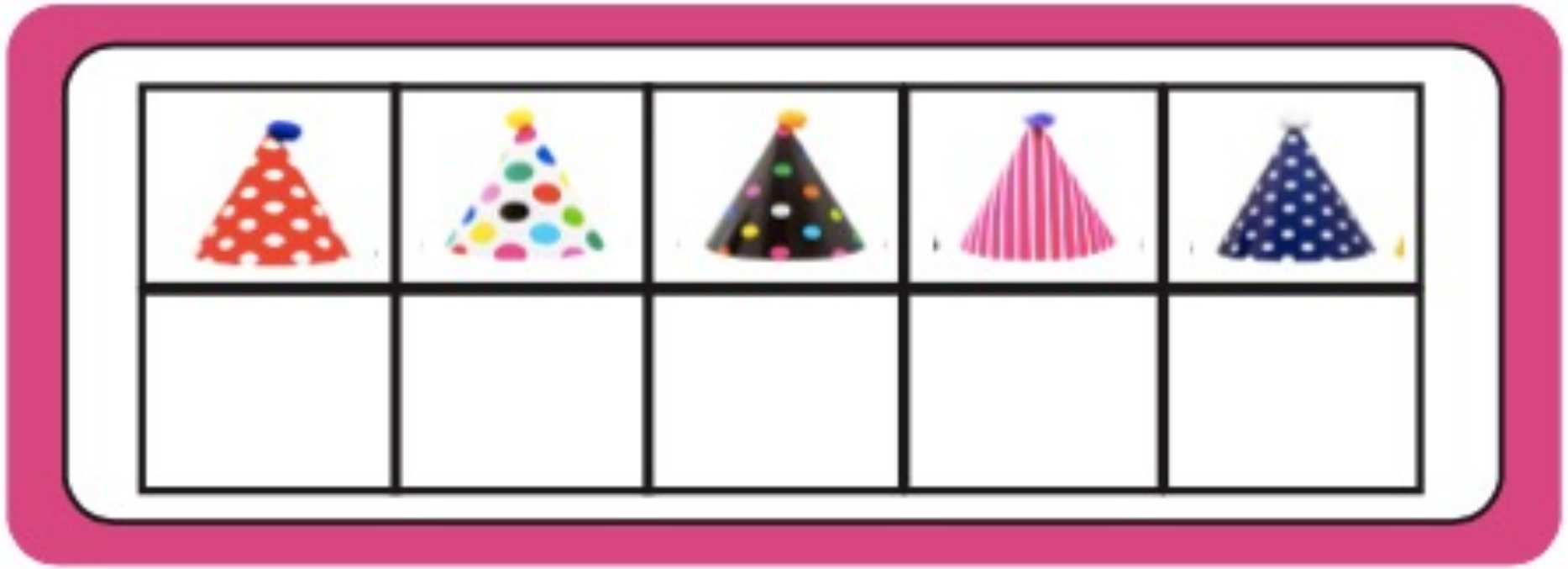

5

How many more to 10?

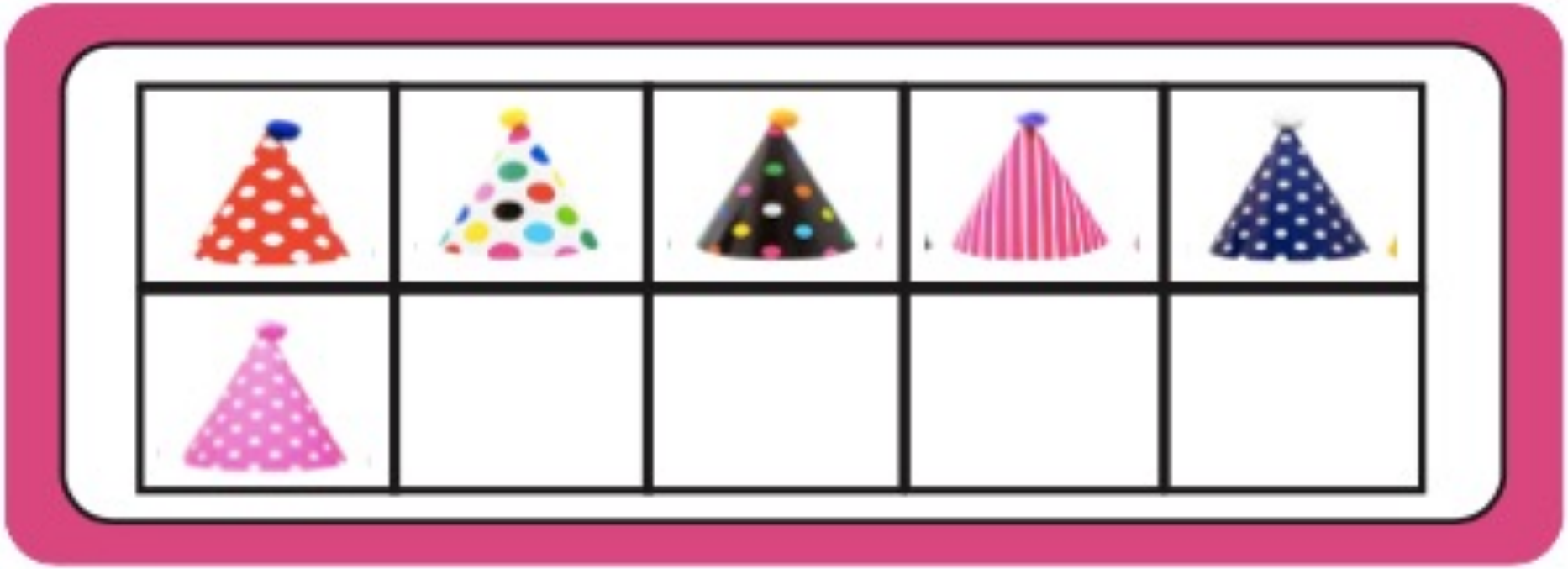

4

How many more to 10?

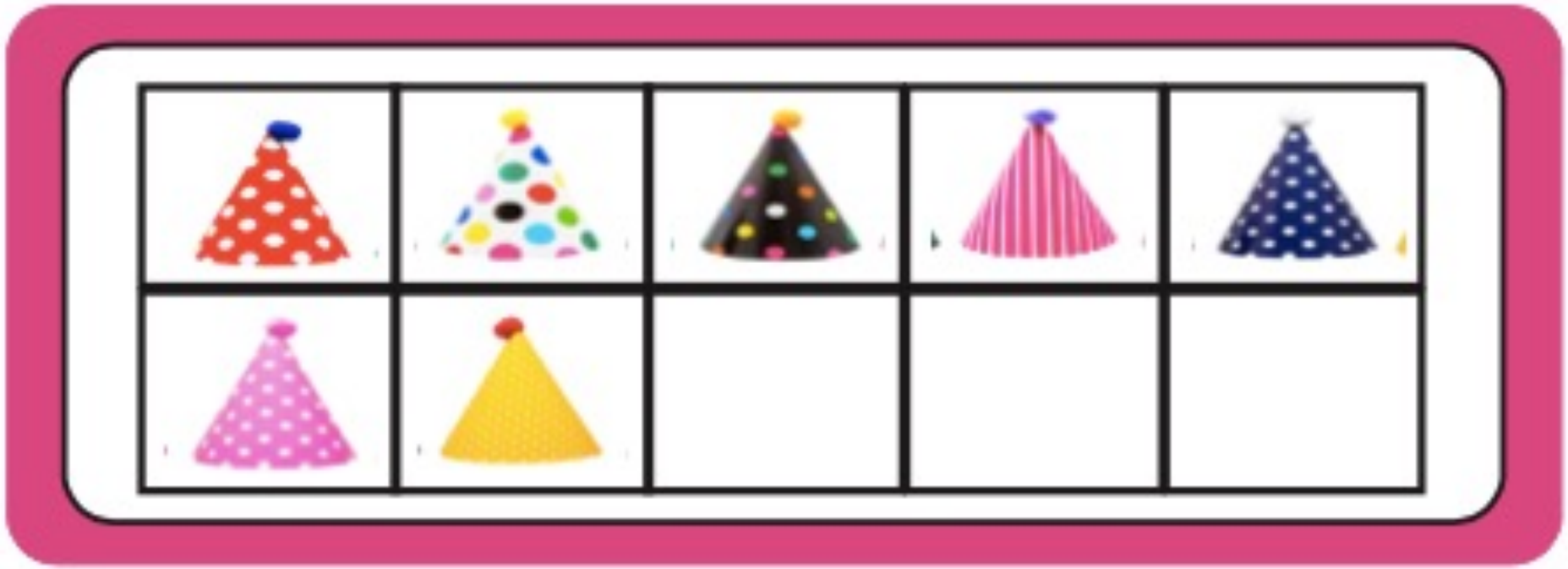

3

How many more to 10?

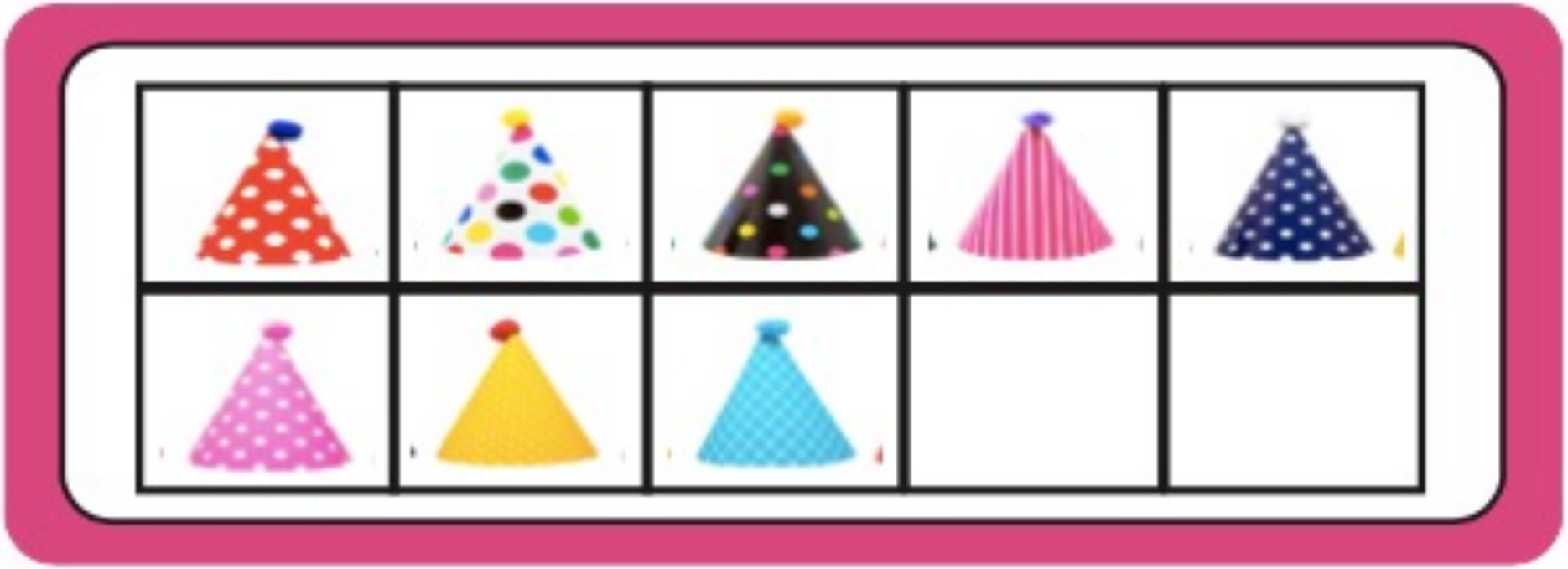

2

How many more to 10?

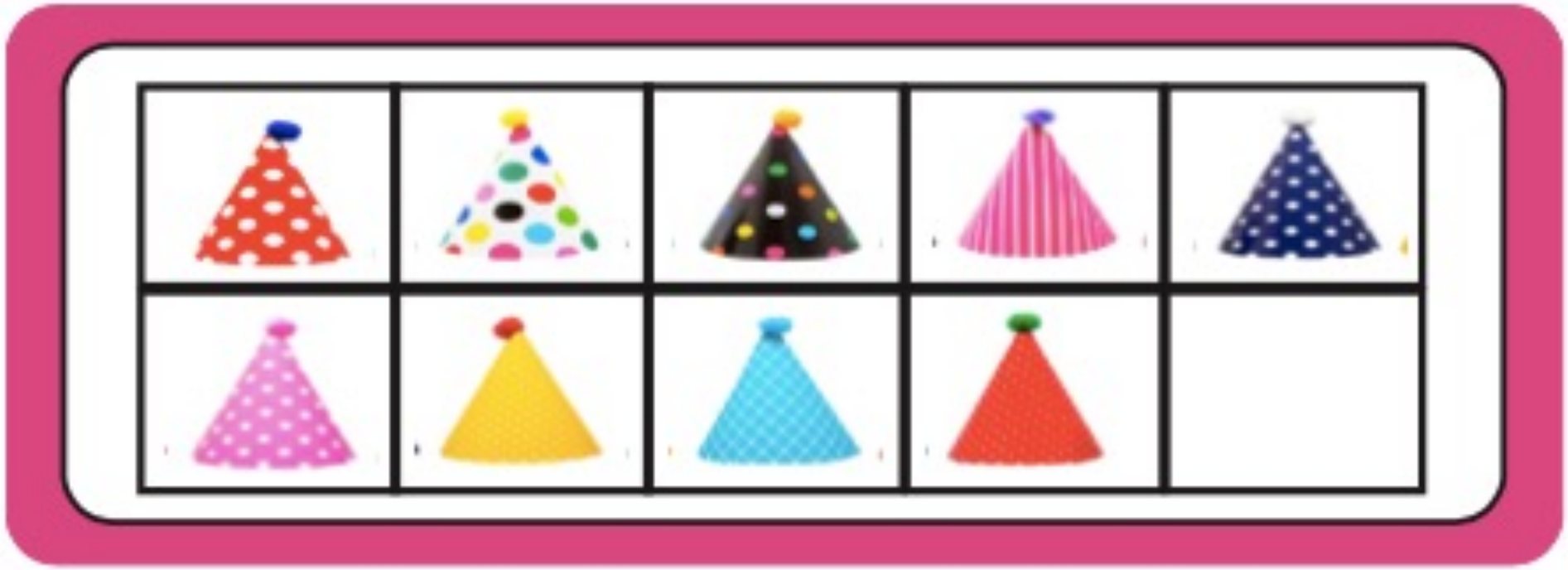

1

How many more to 10?

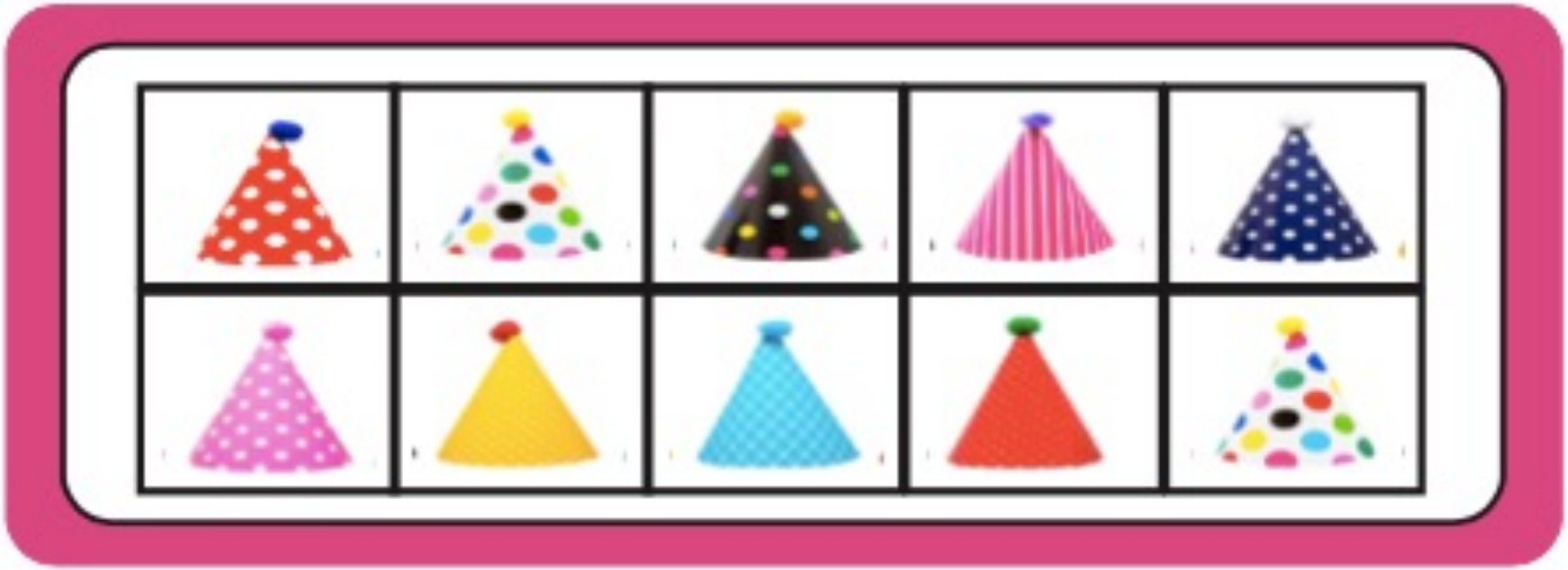

0

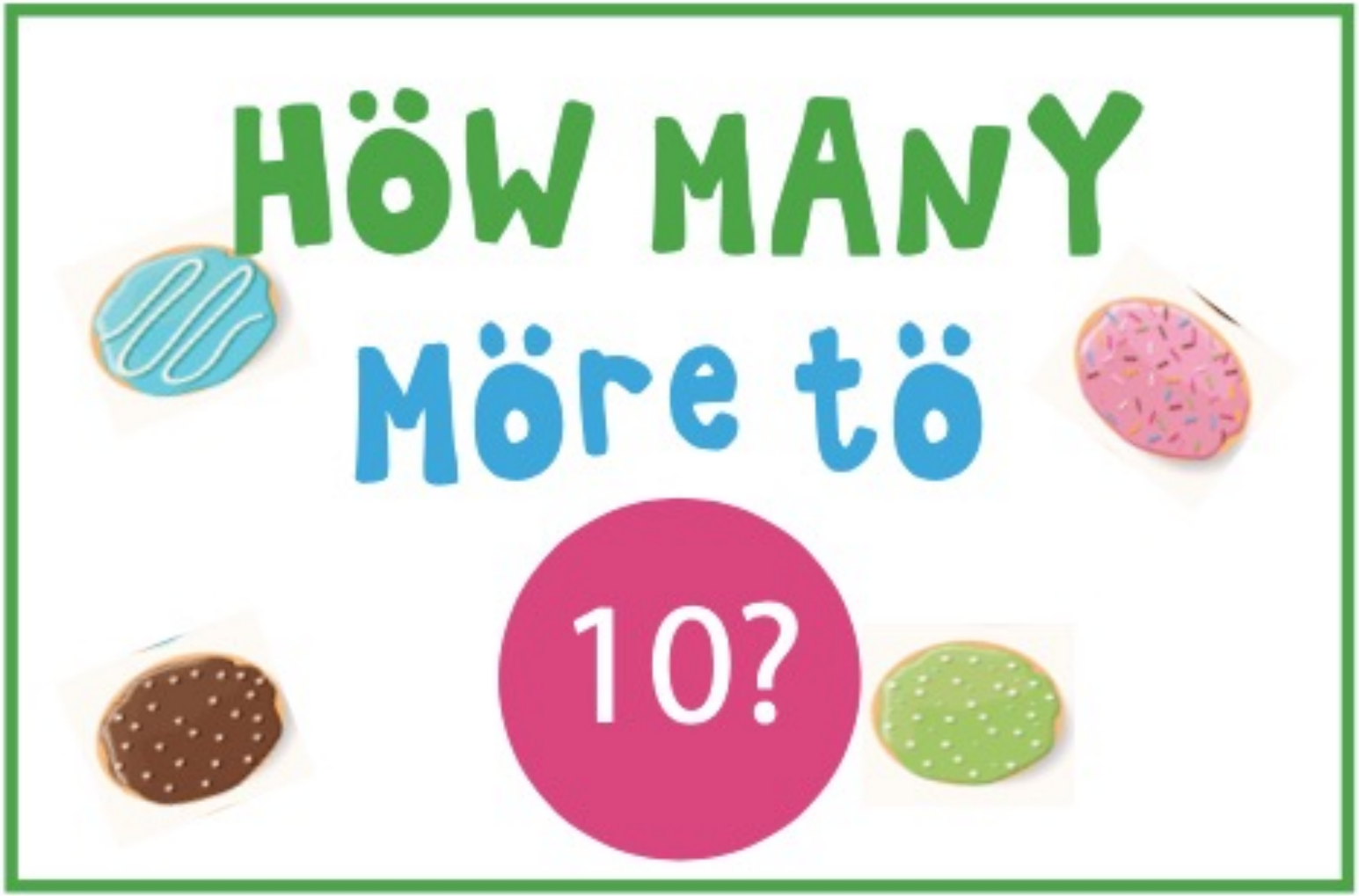
HÖW MANY
Möre tö
10?

How many more to 10?

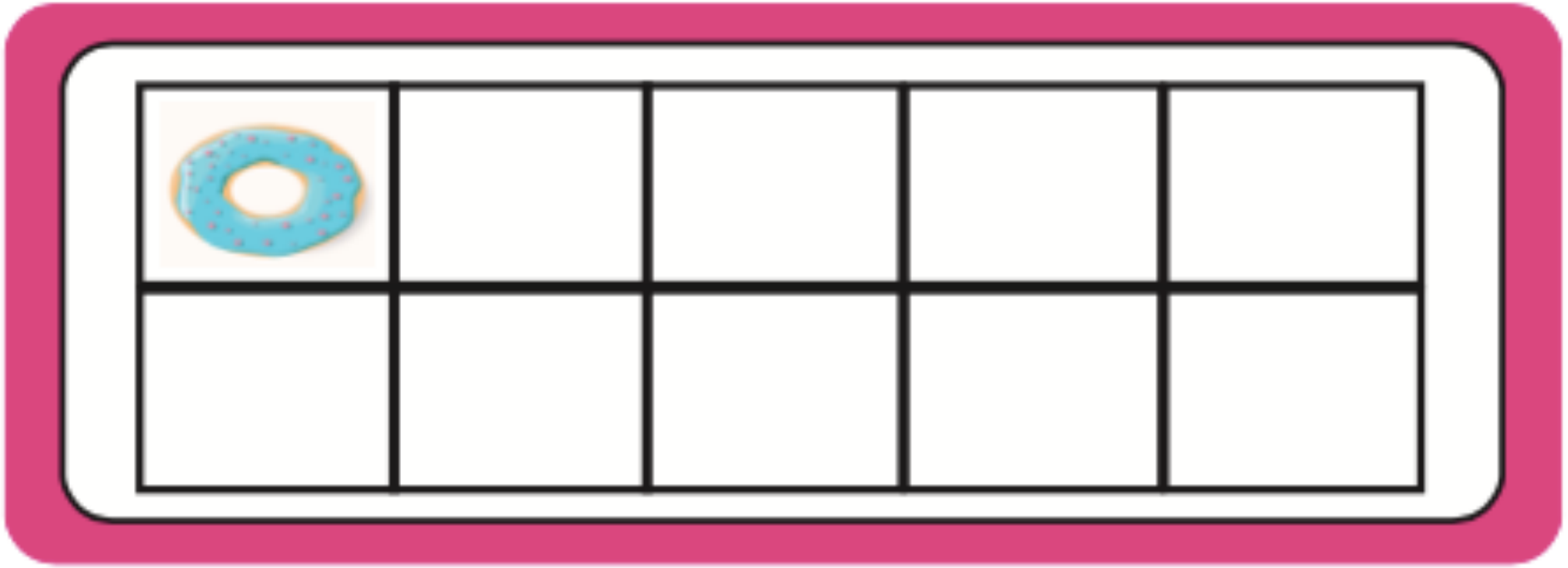

9

How many more to 10?

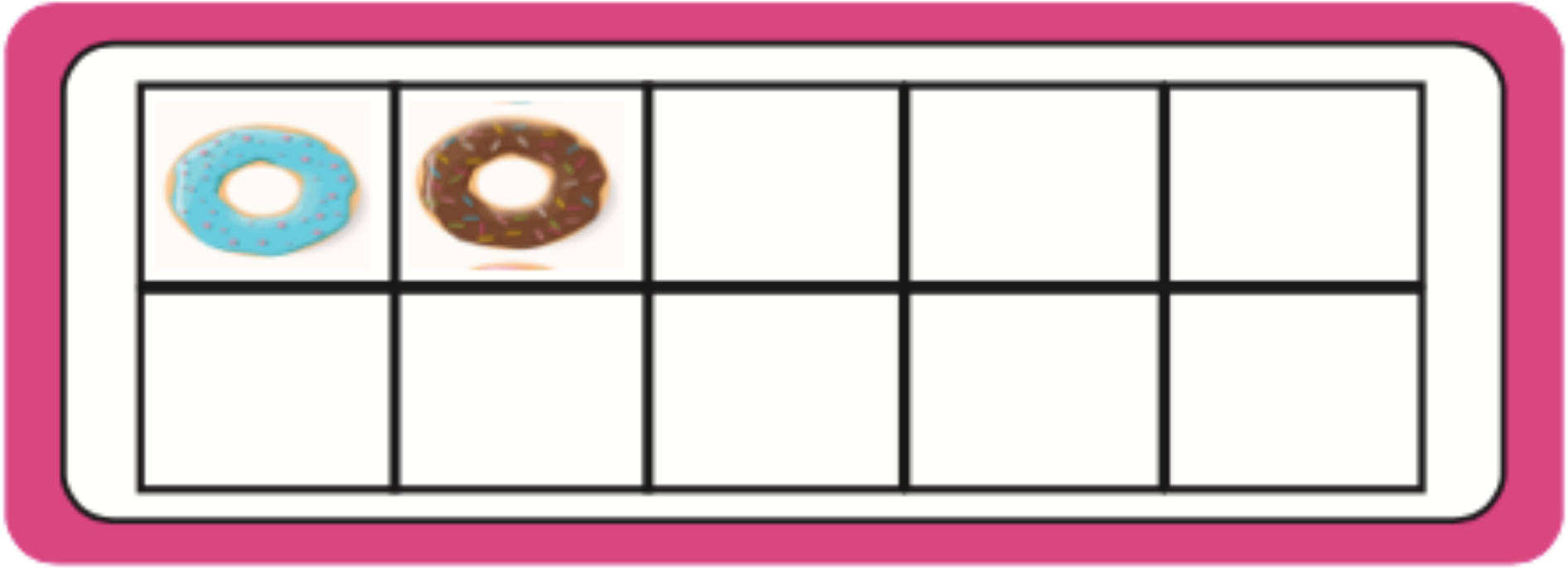

8

How many more to 10?

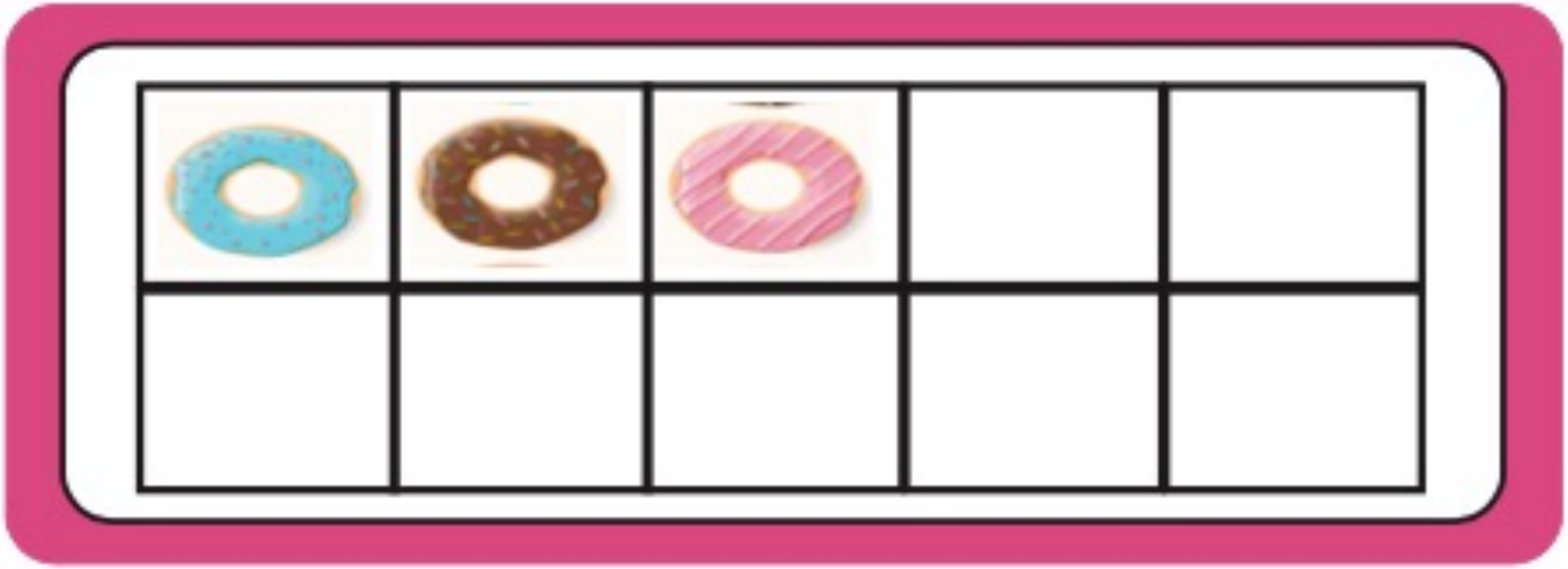

7

How many more to 10?

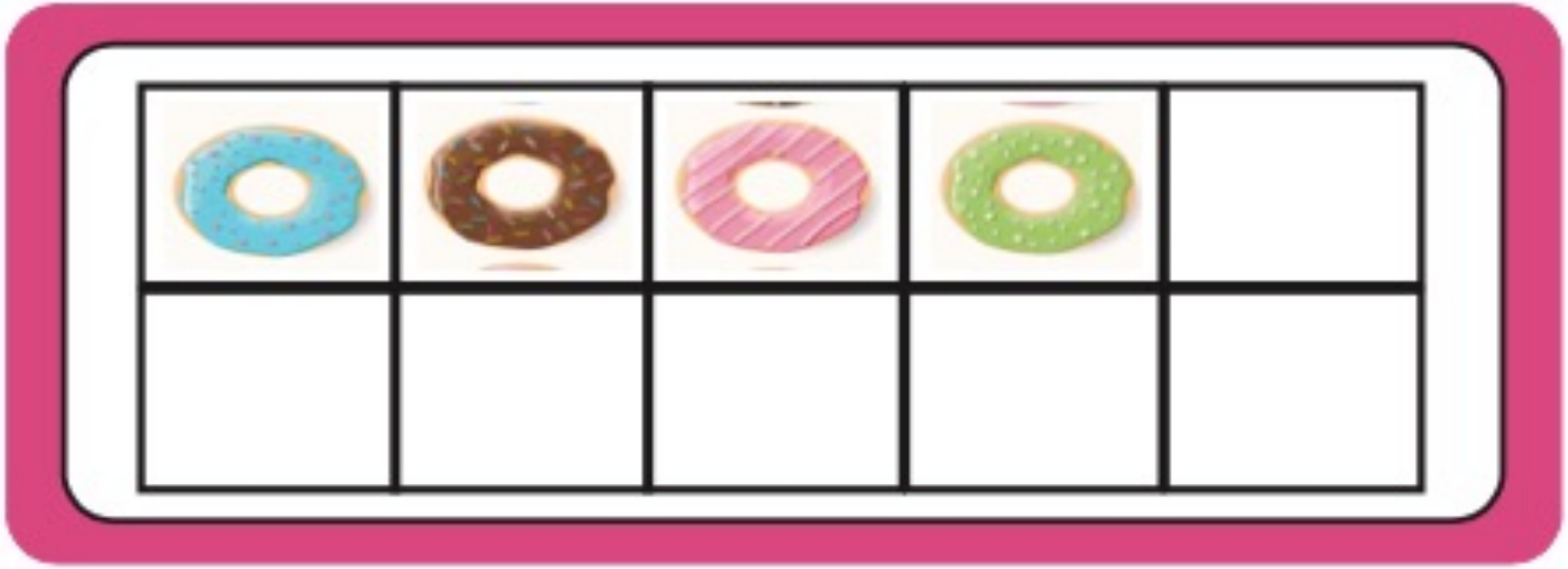

6

How many more to 10?

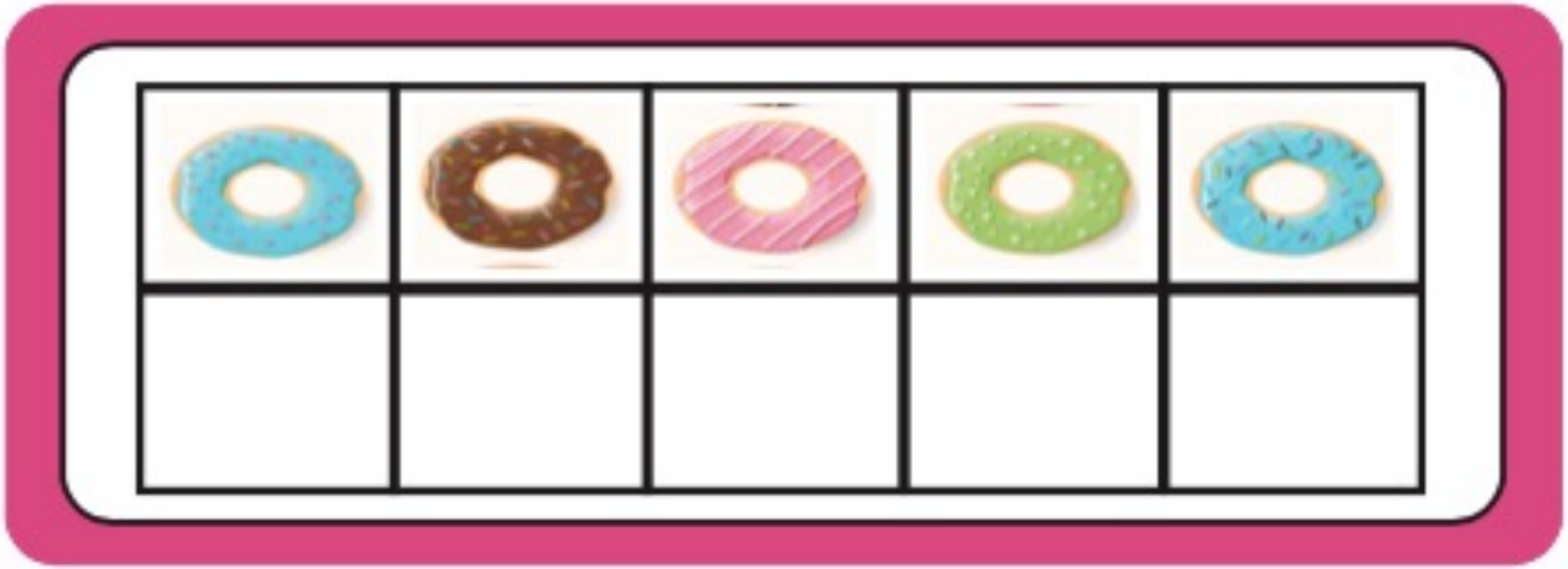

5

How many more to 10?

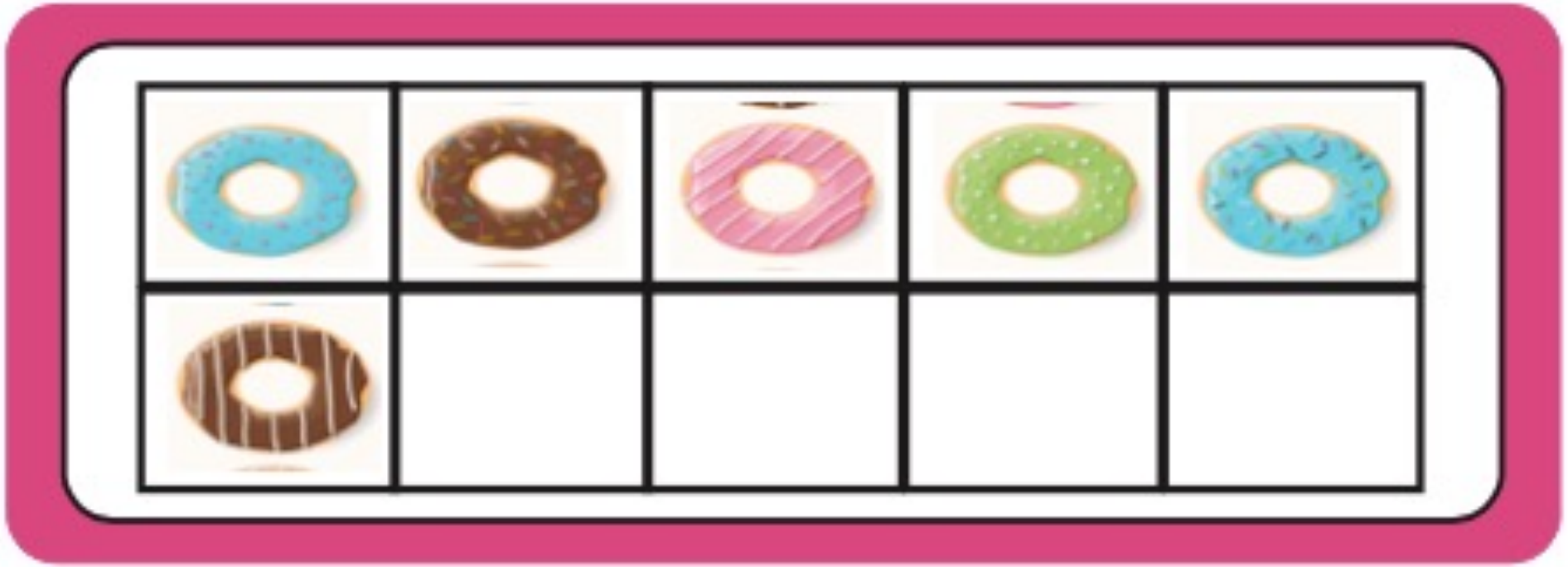

4

How many more to 10?

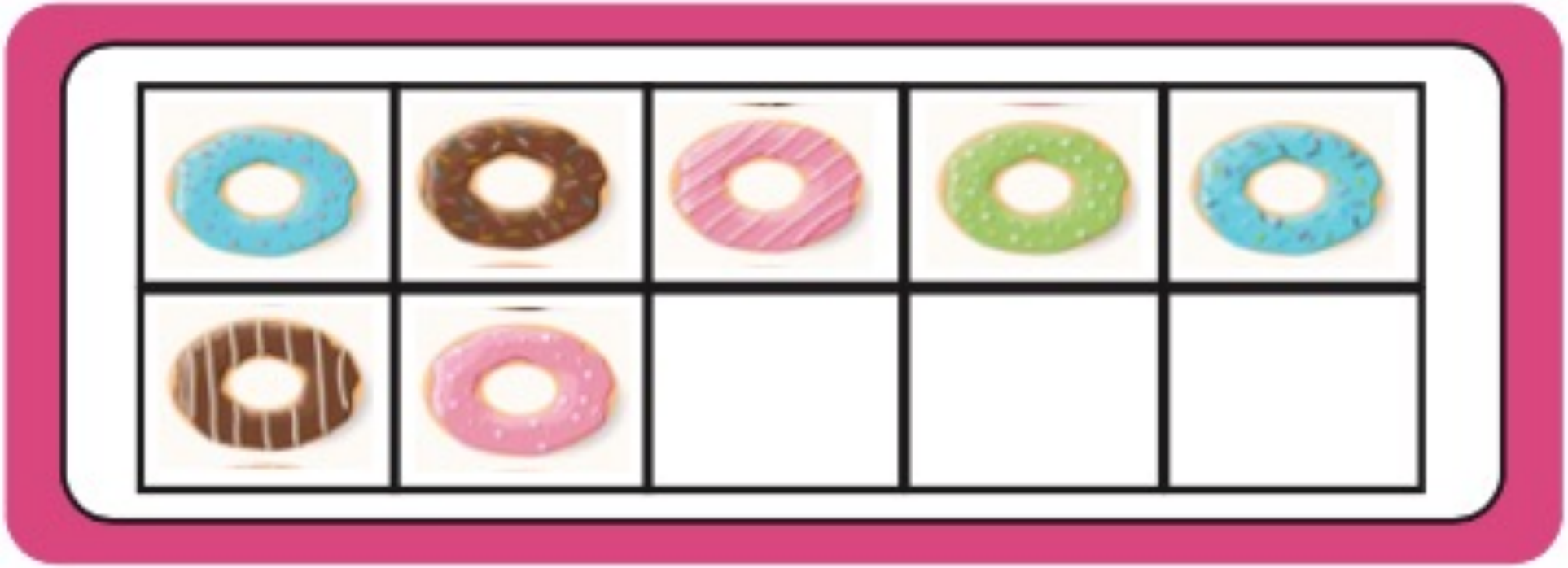

3

How many more to 10?

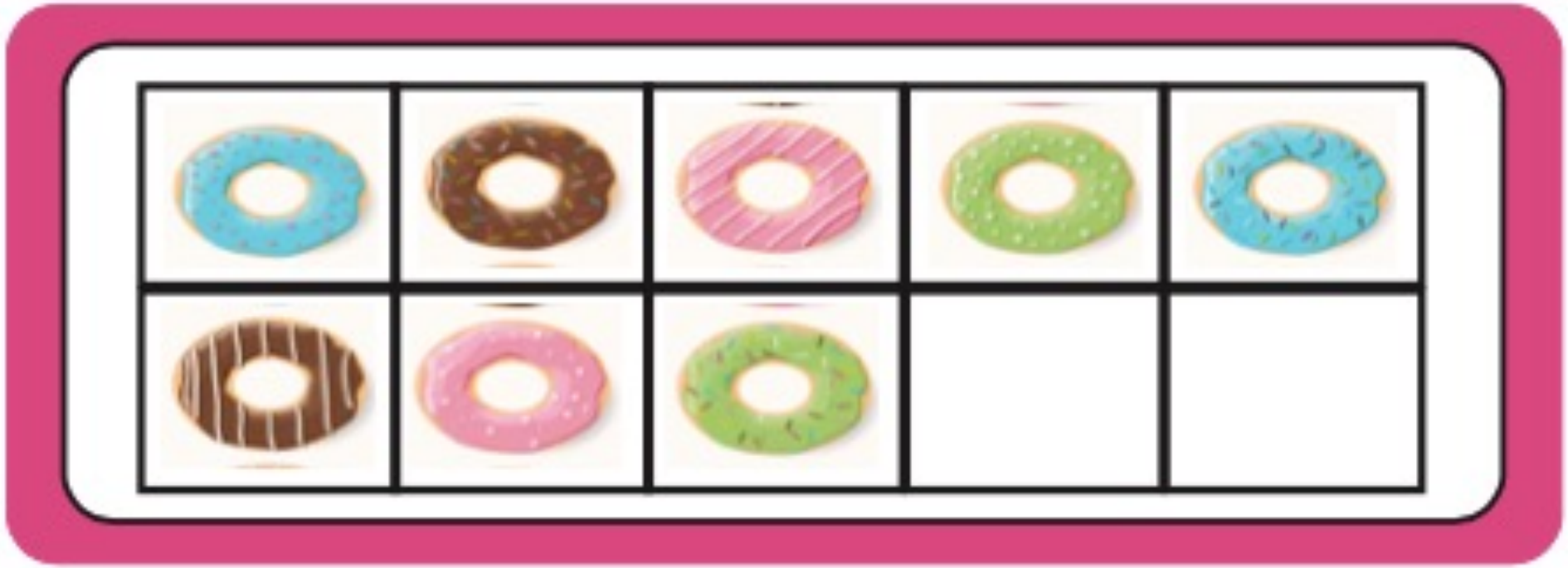

2

How many more to 10?

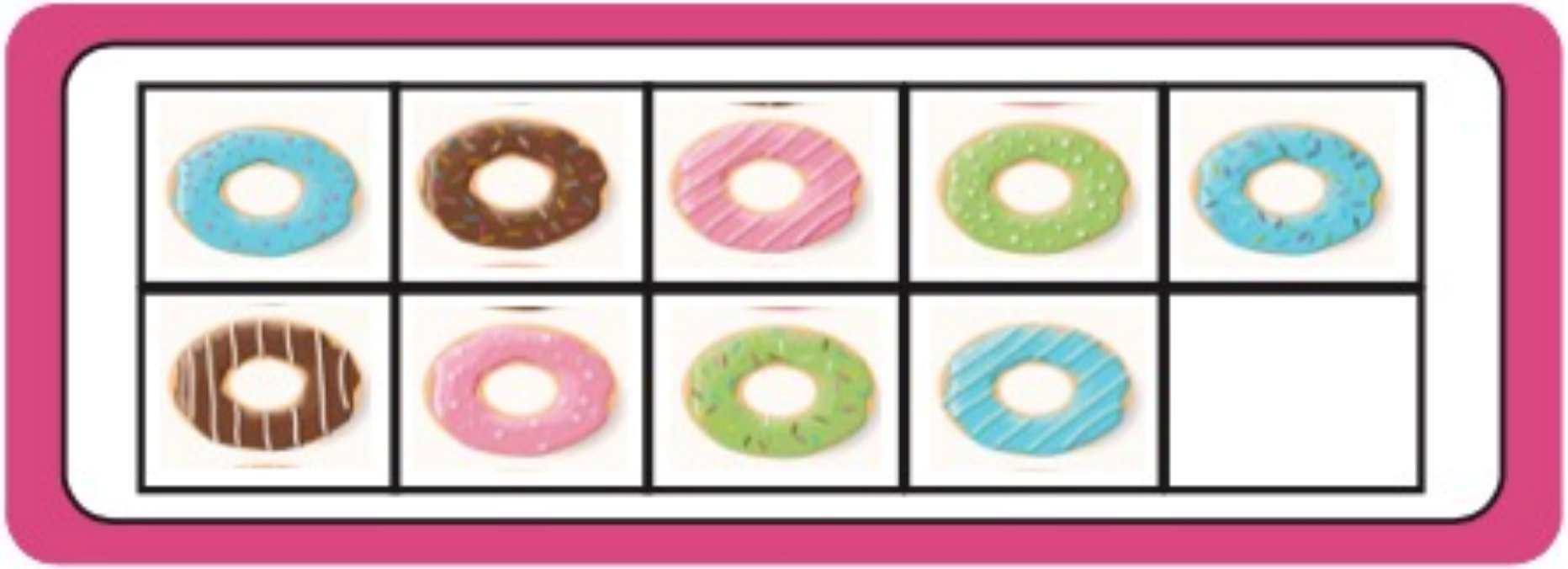

1

How many more to 10?

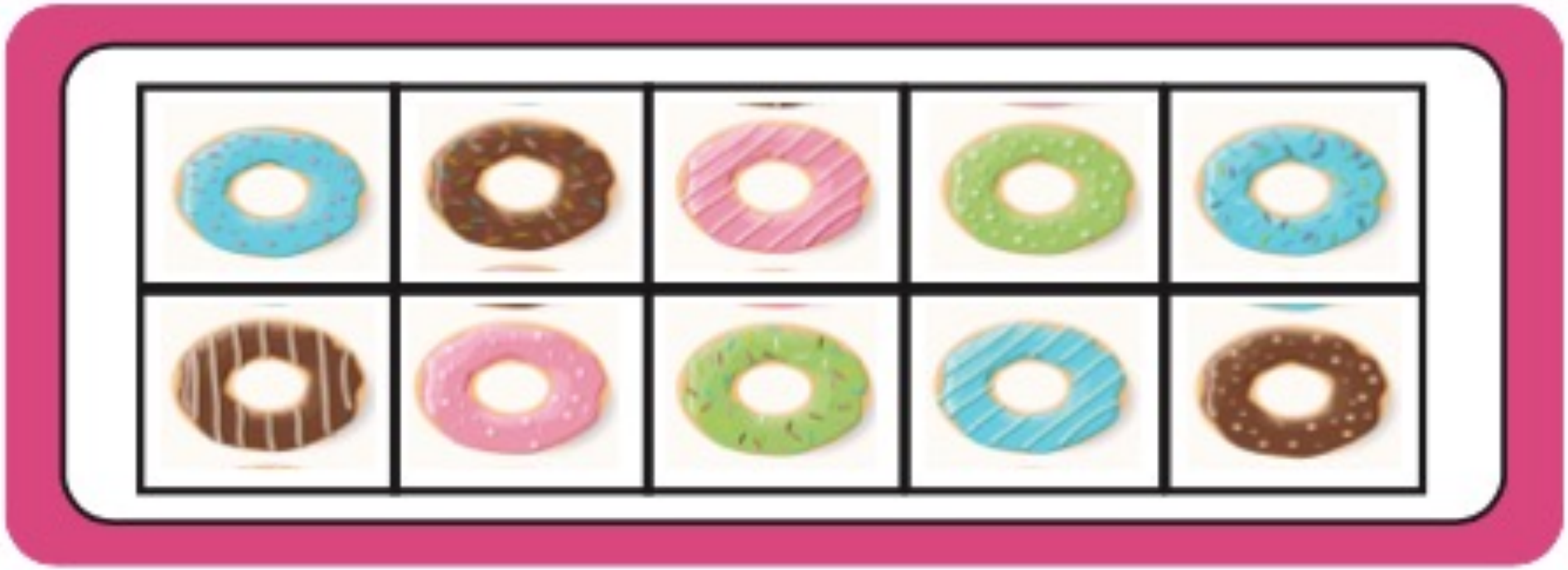

0

HÖW MANY

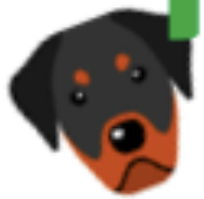

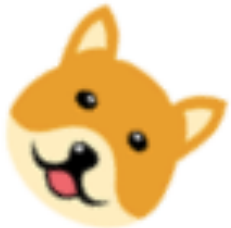

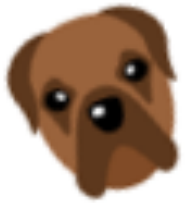

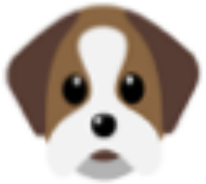

Möre tö

10?

How many more to 10?

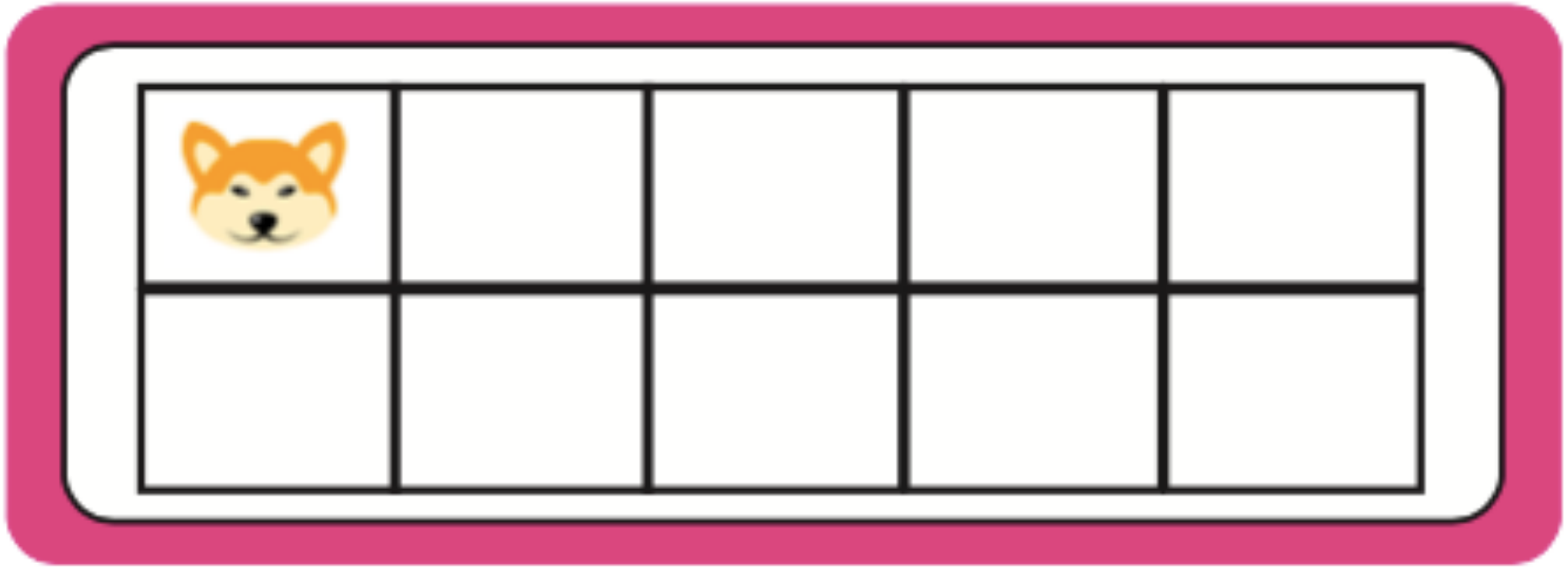

9

How many more to 10?

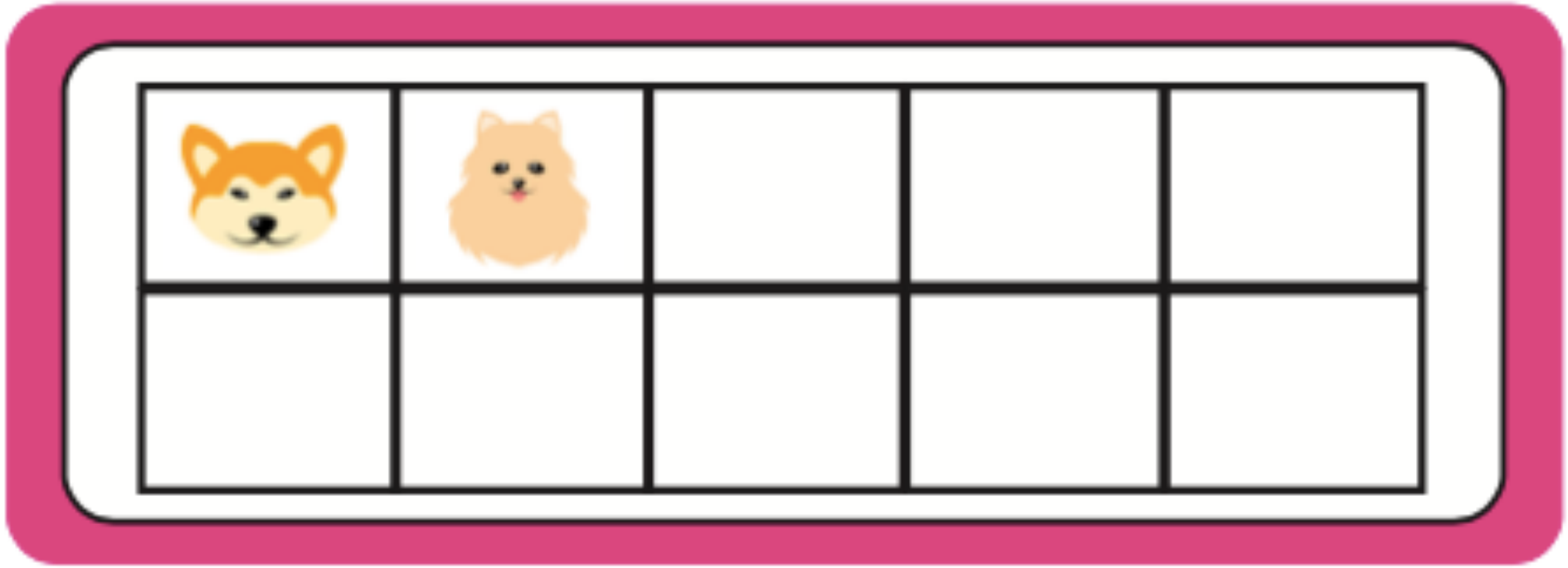

8

How many more to 10?

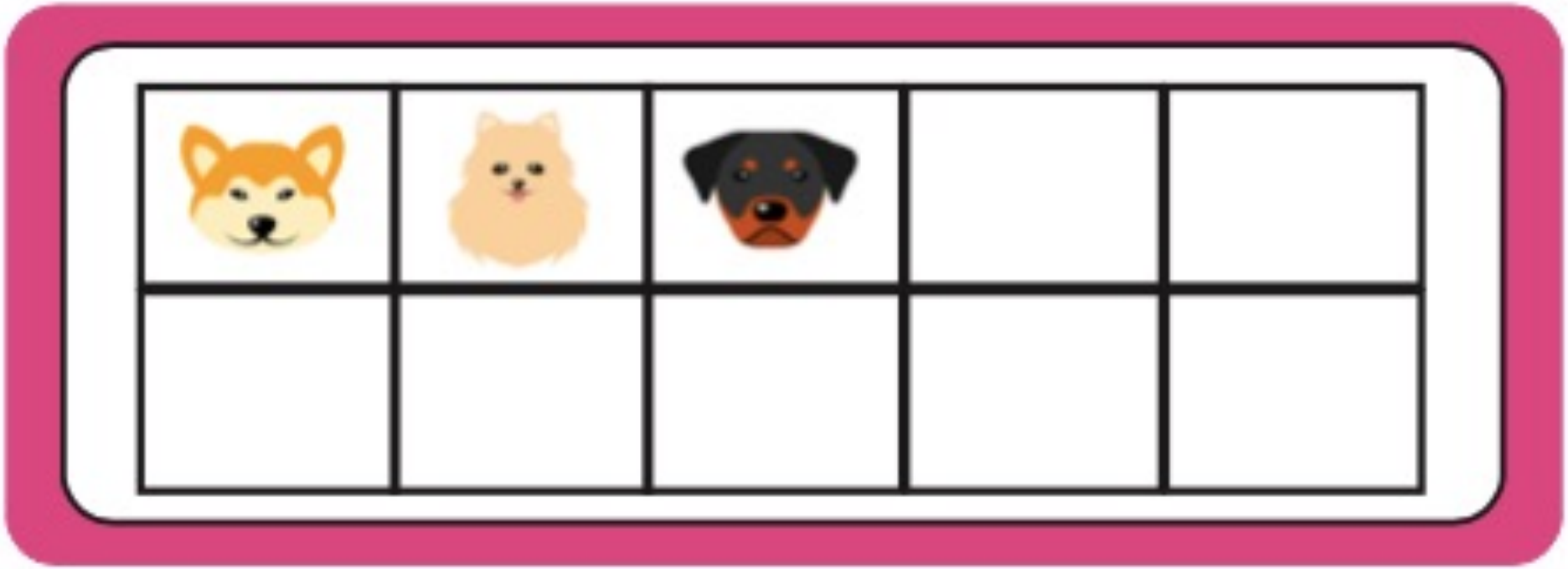

7

How many more to 10?

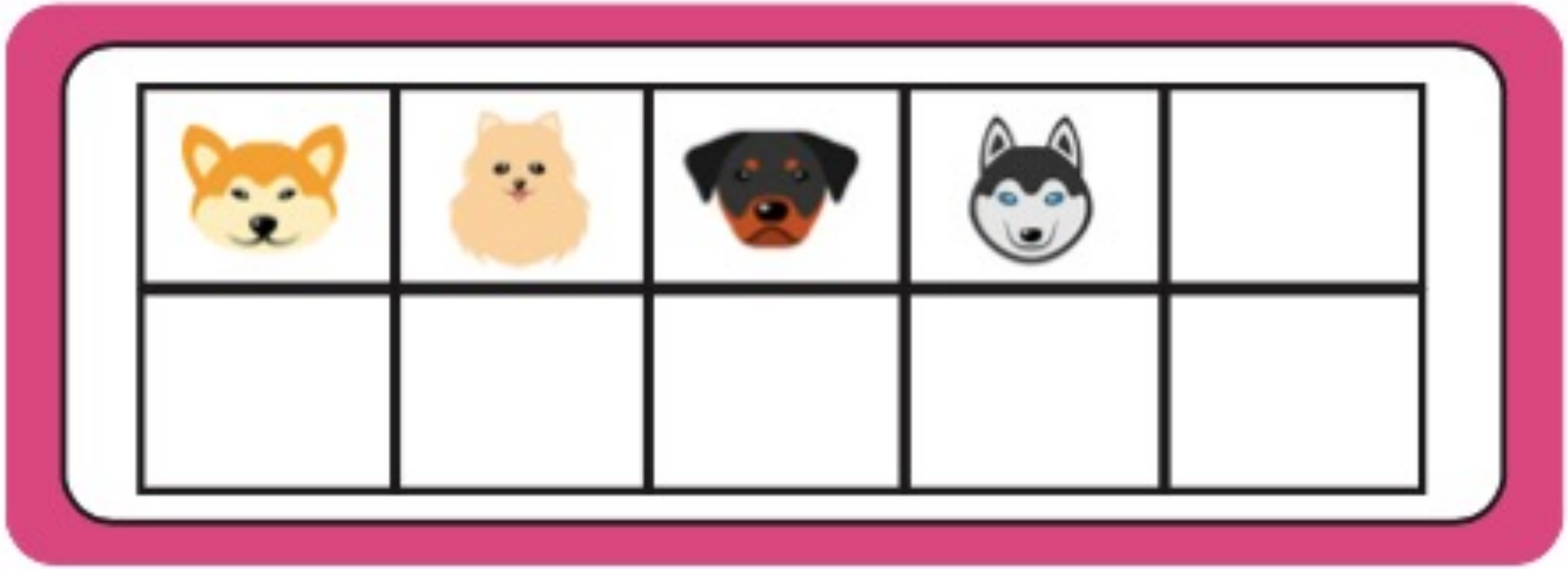

6

How many more to 10?

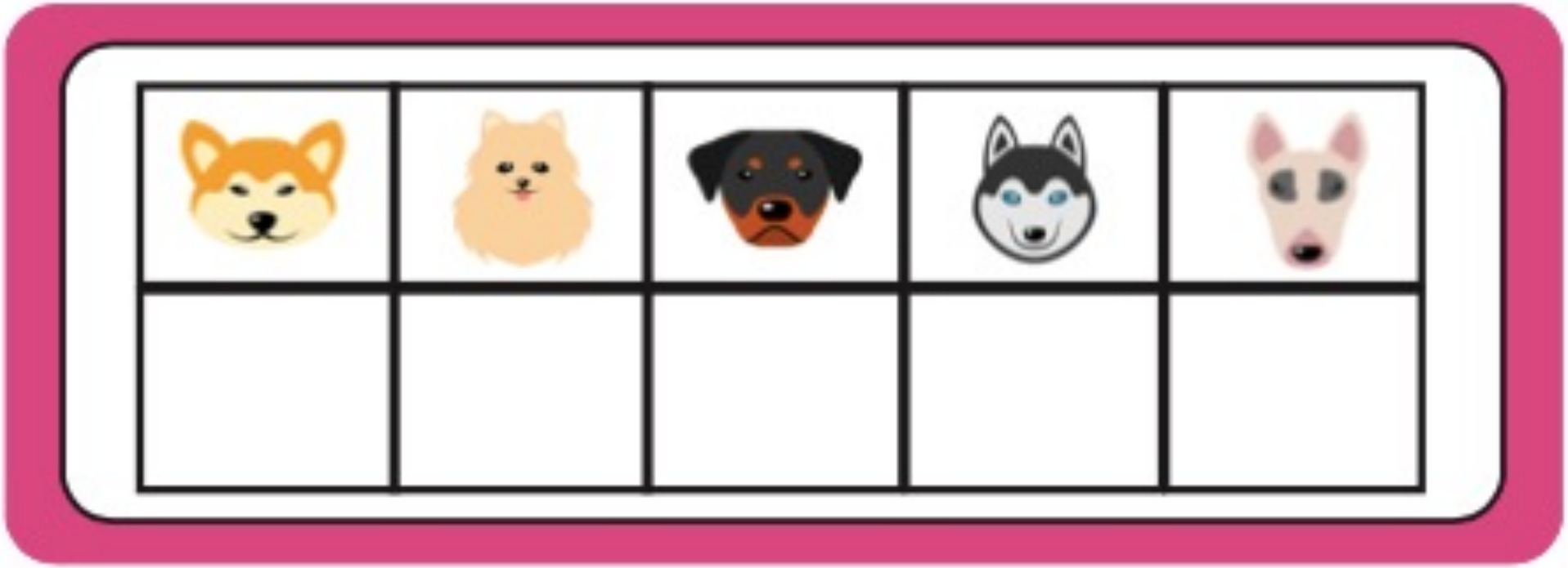

5

How many more to 10?

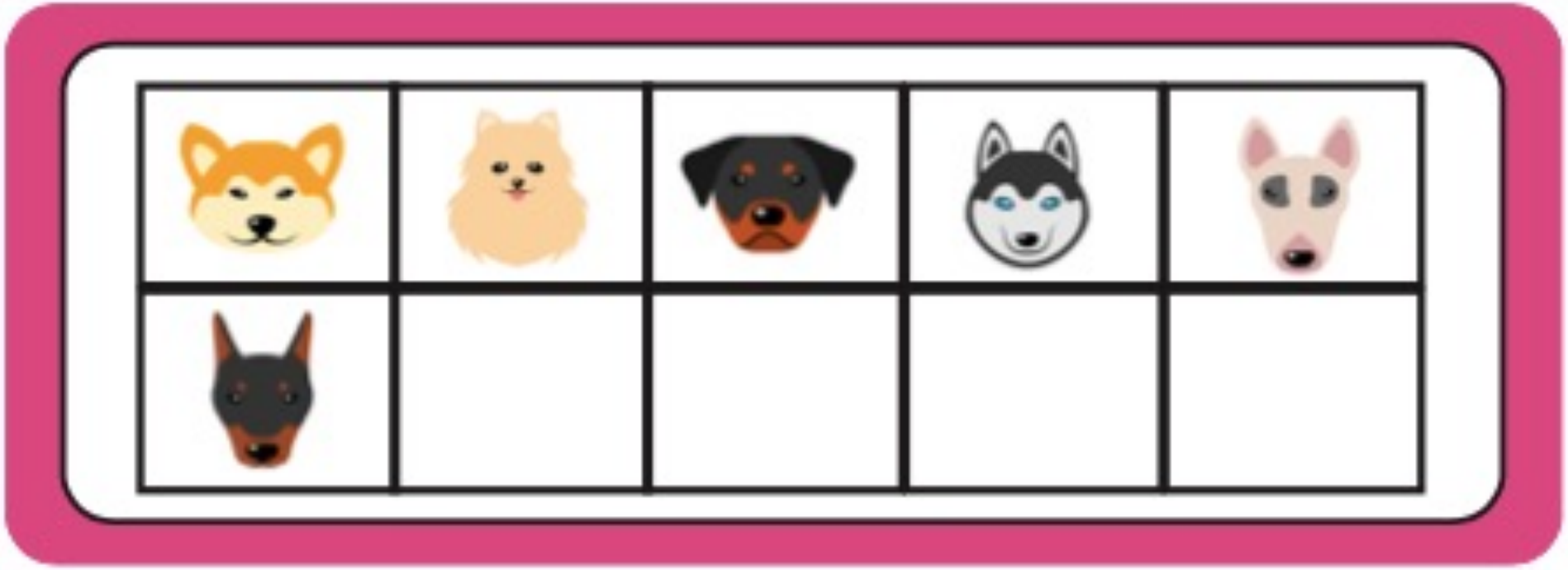

4

How many more to 10?

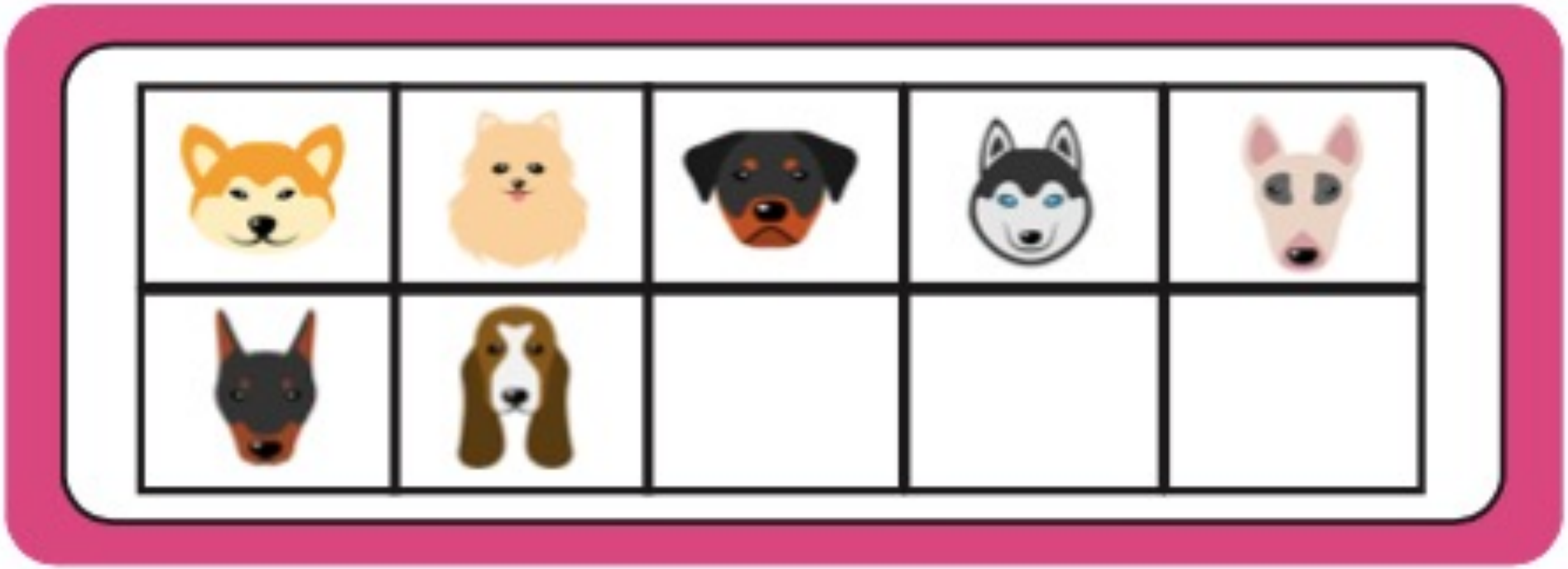

3

How many more to 10?

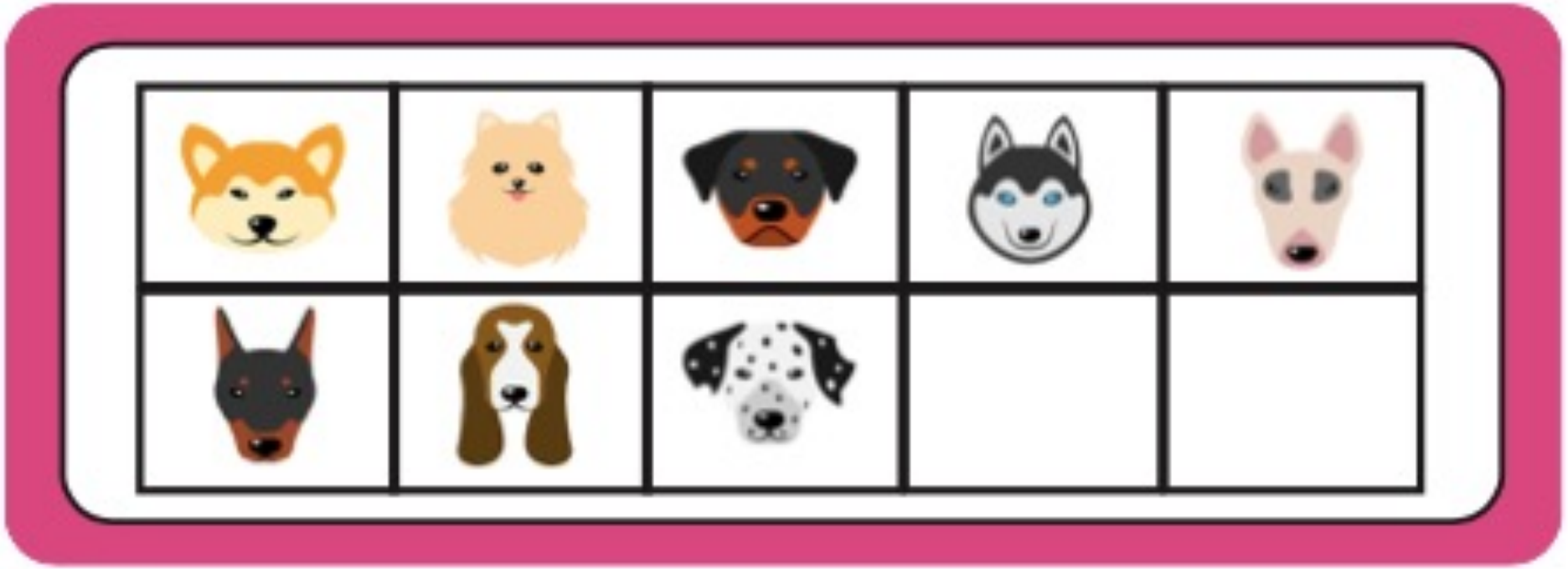

2

How many more to 10?

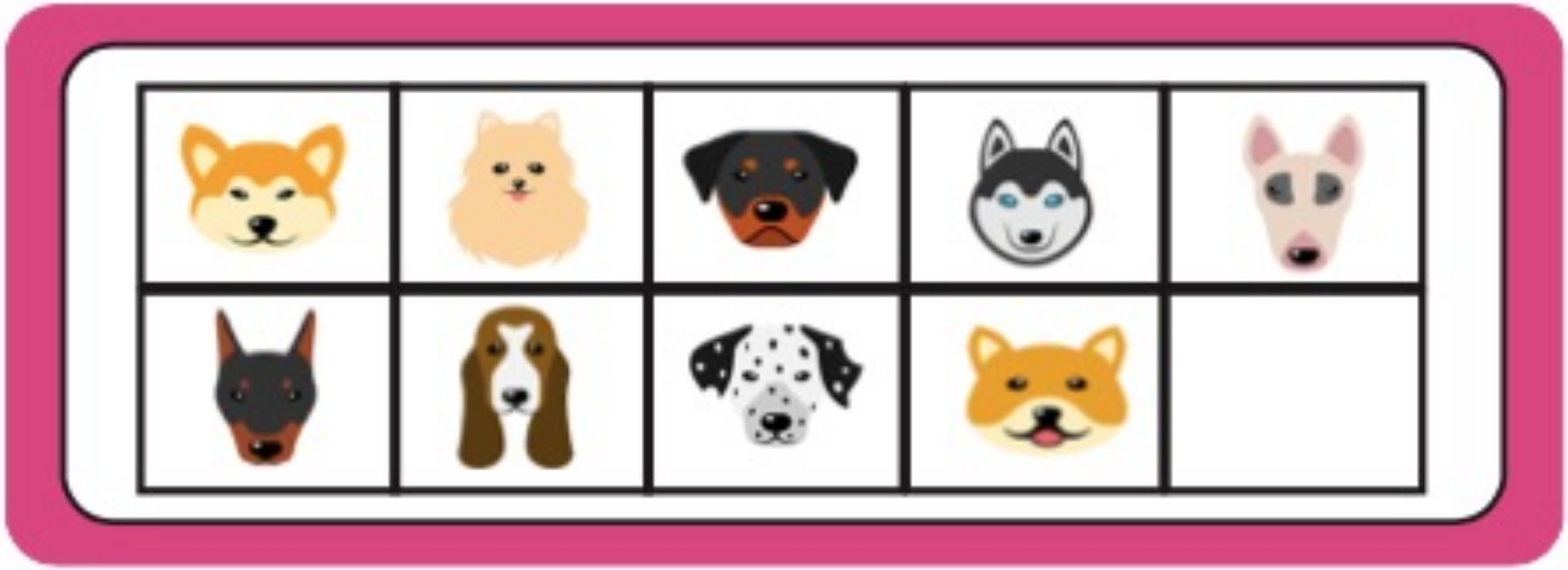

1

How many more to 10?

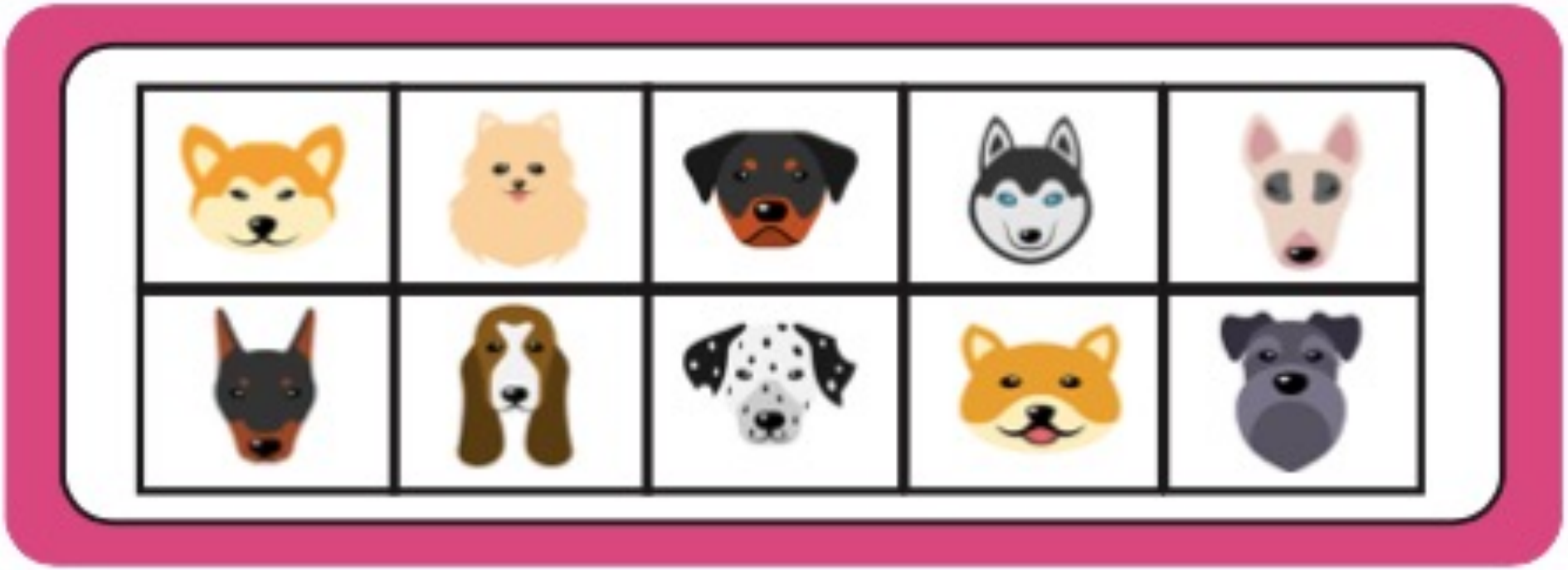

0

HÖW MANY

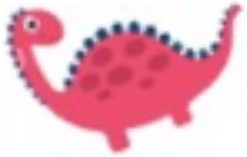

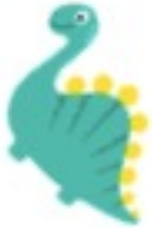

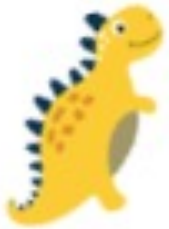

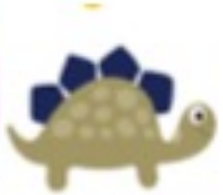

Möre tö

10?

How many more to 10?

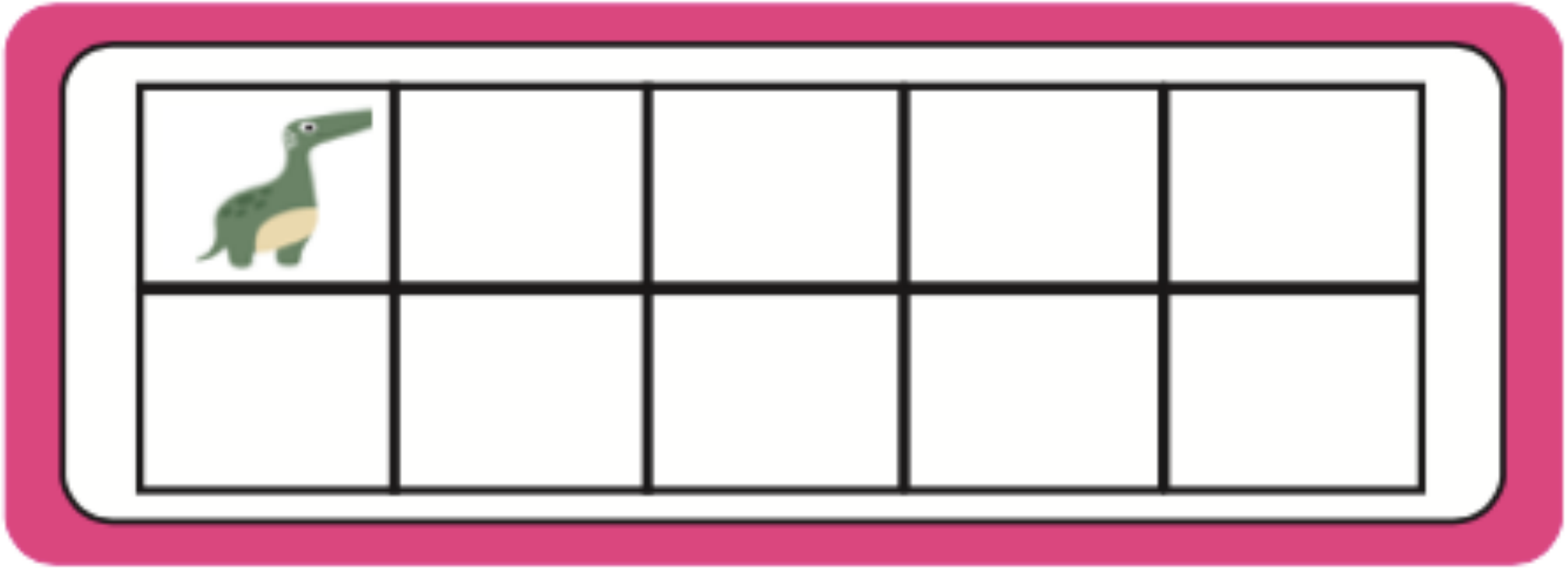

9

How many more to 10?

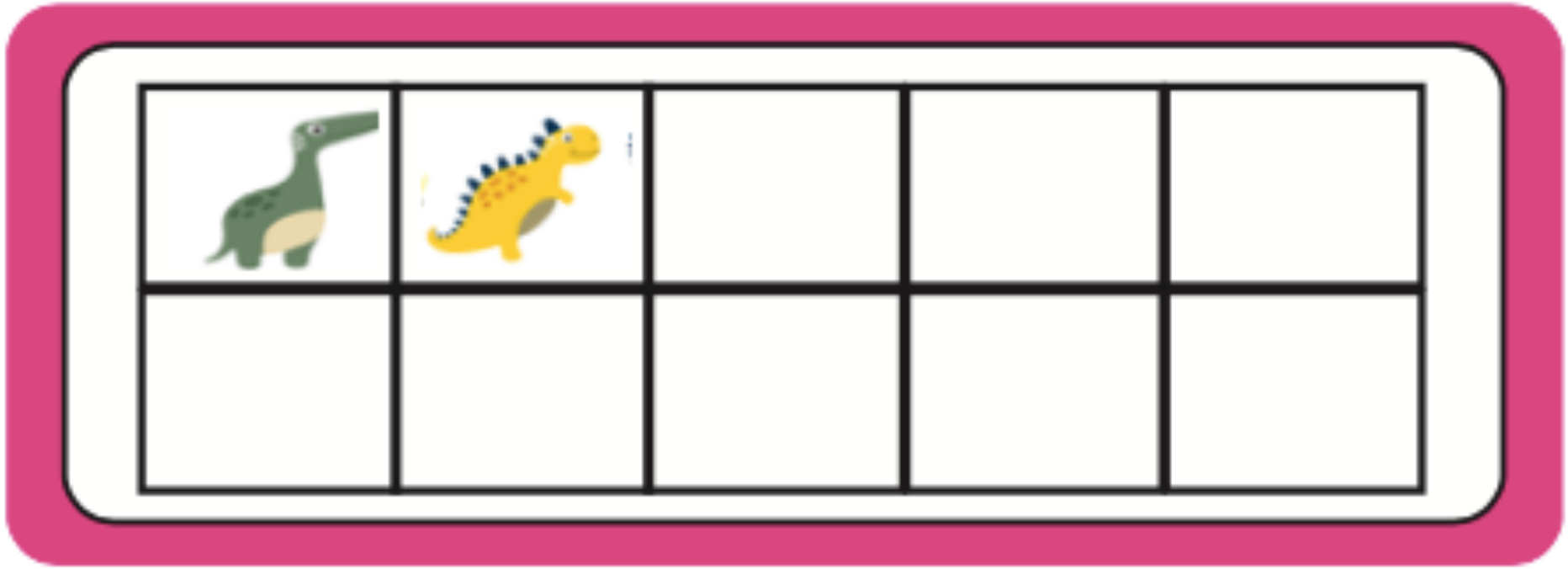

8

How many more to 10?

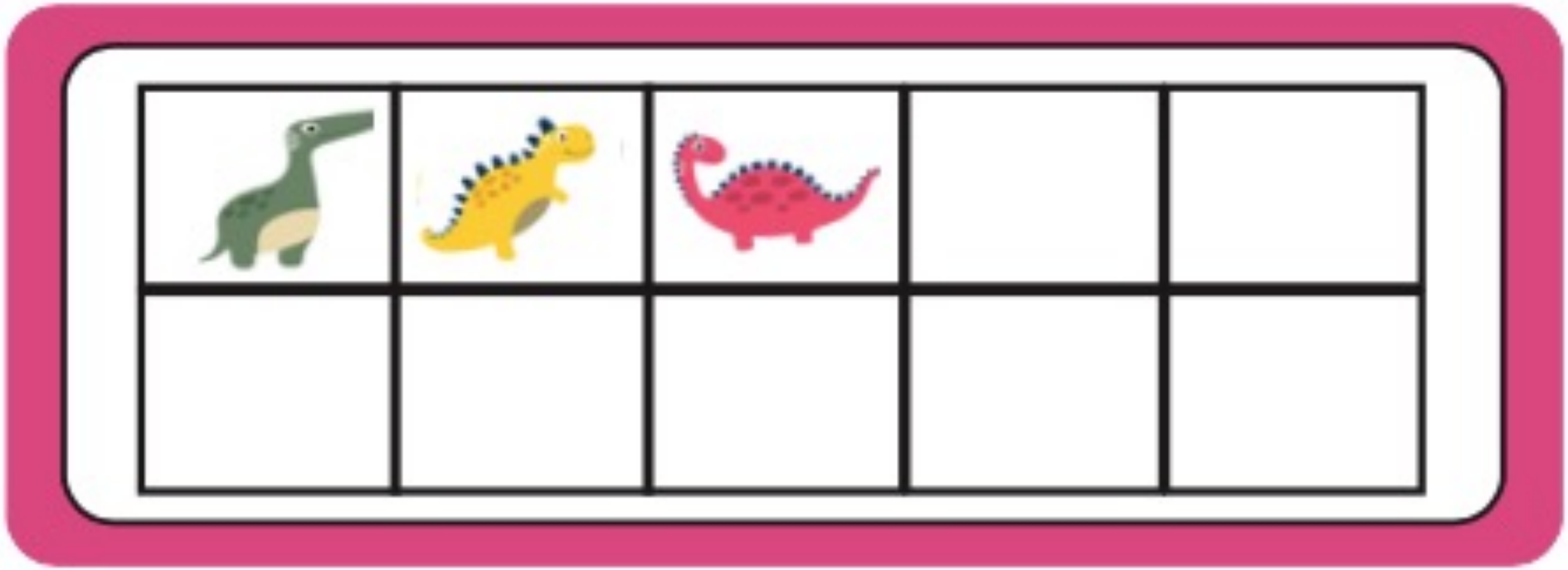

7

How many more to 10?

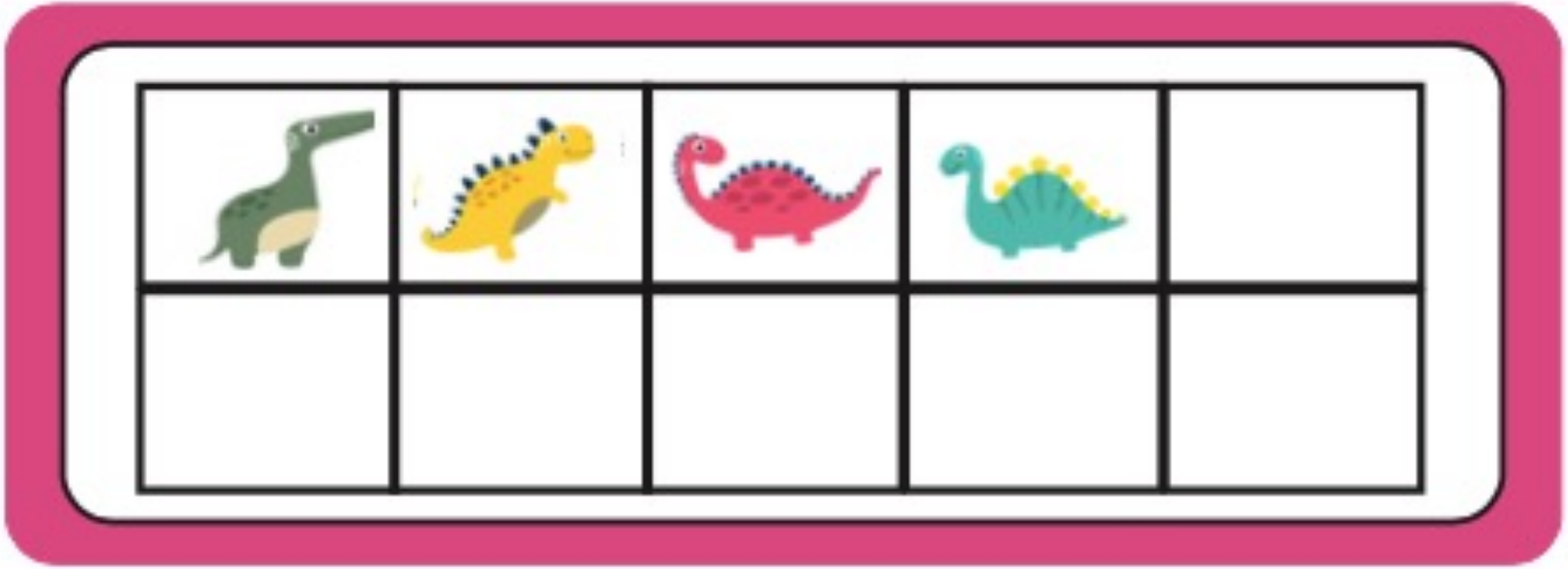

6

How many more to 10?

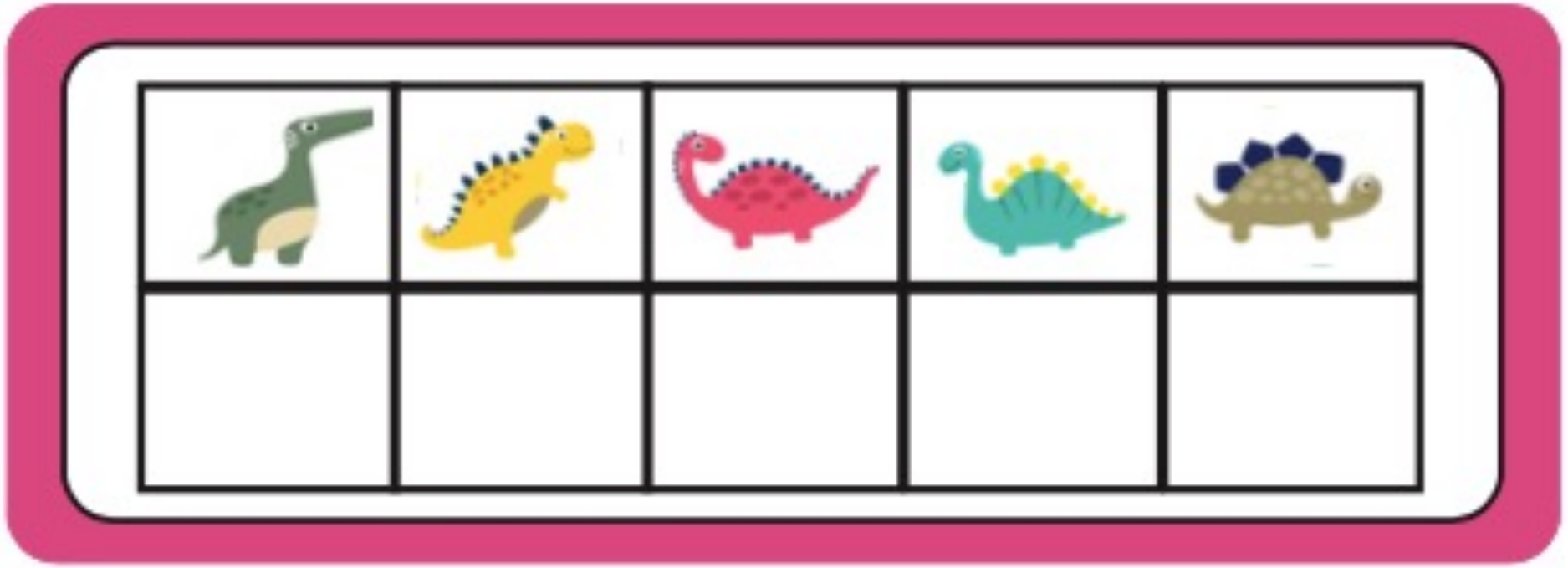

5

How many more to 10?

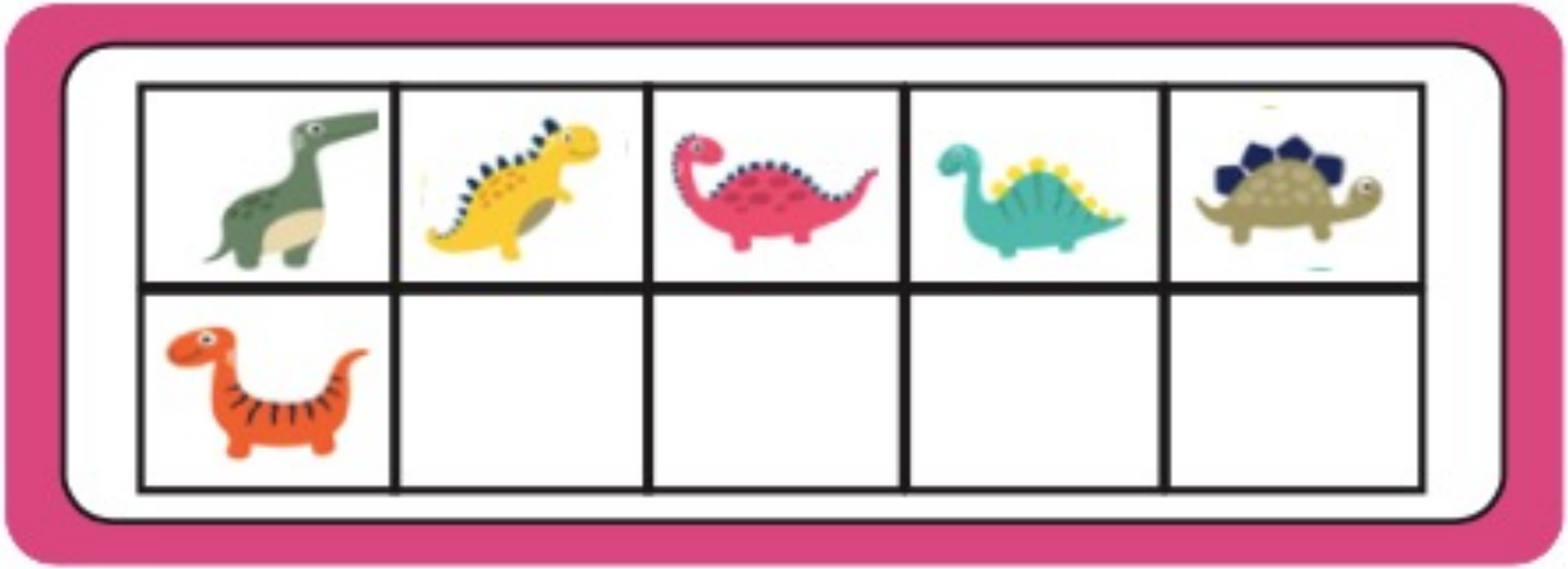

4

How many more to 10?

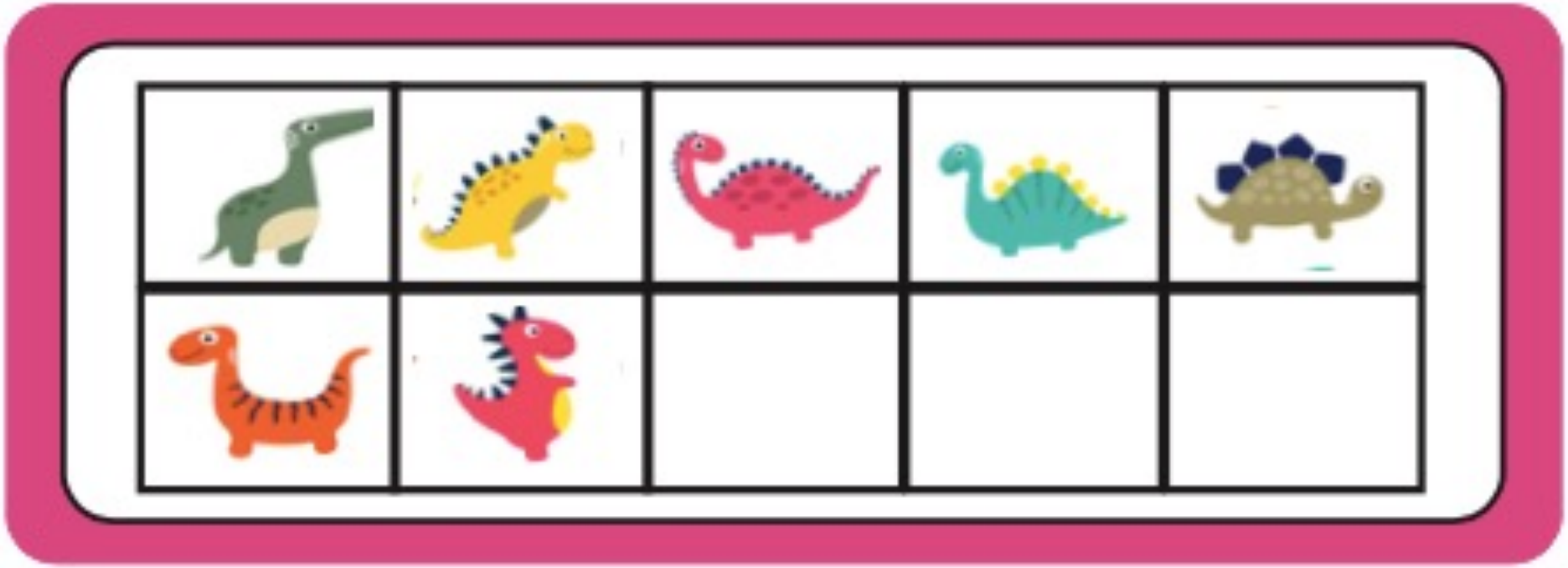

3

How many more to 10?

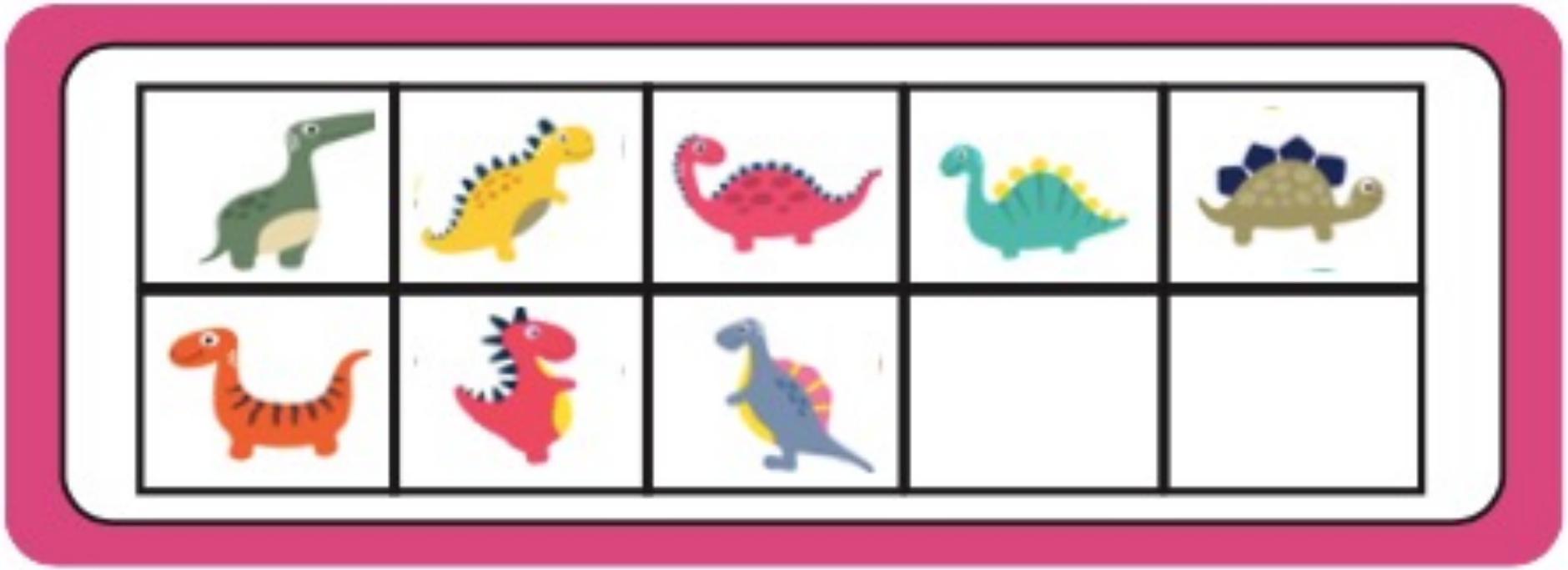

2

How many more to 10?

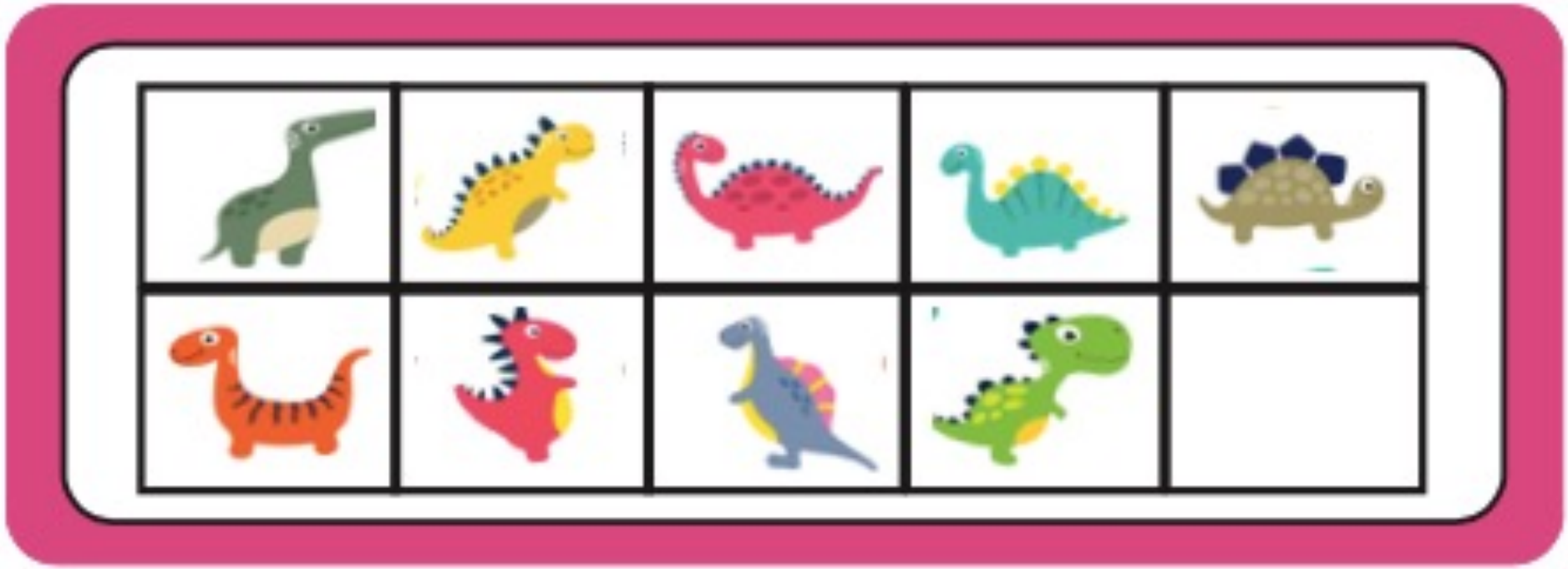

1

How many more to 10?

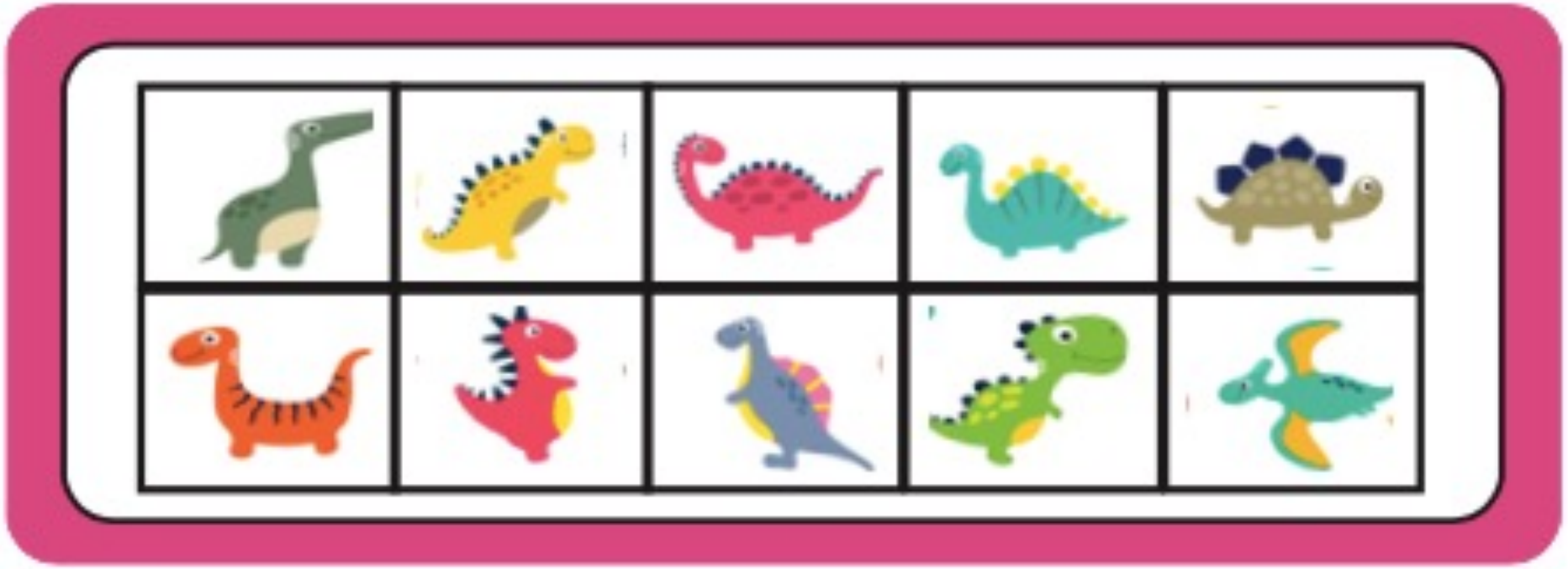

0

HÖW MANY

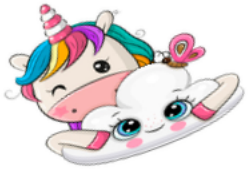

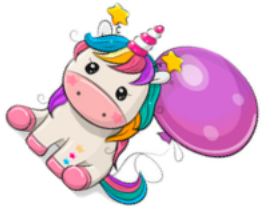

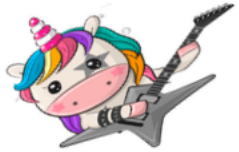

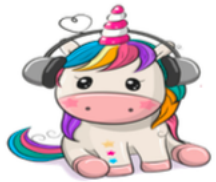

Möre tö

10?

How many more to 10?

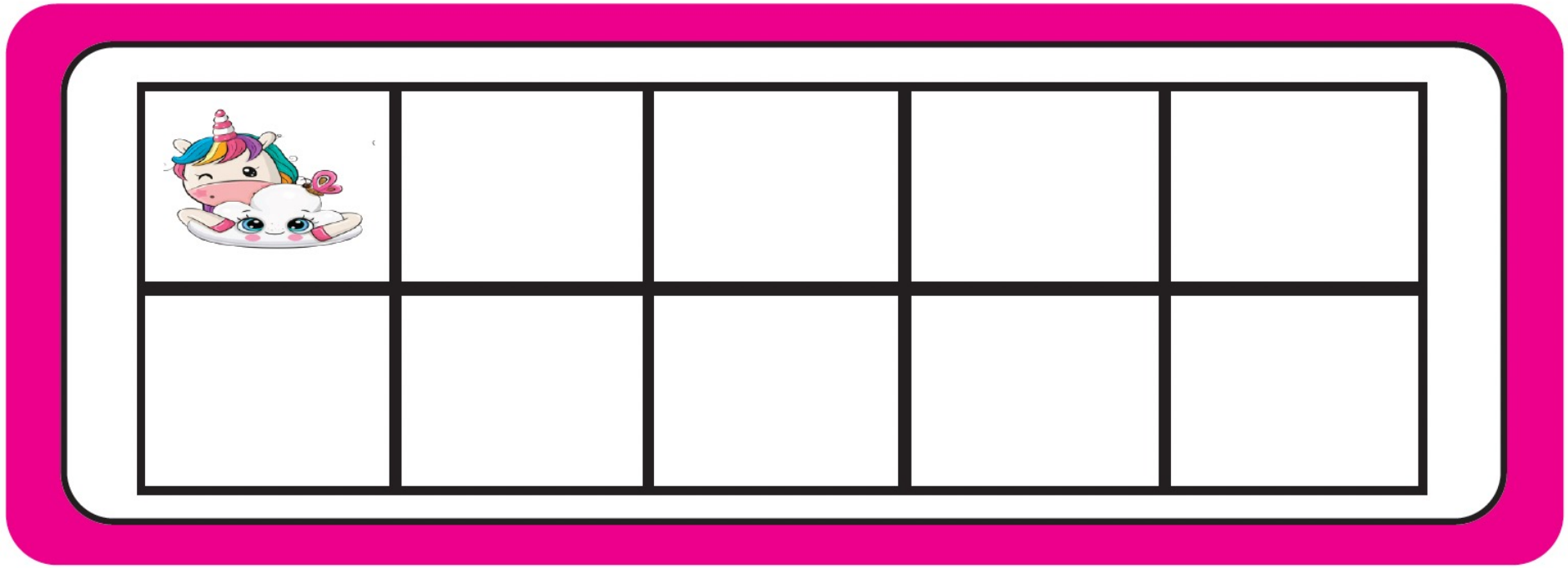

9

How many more to 10?

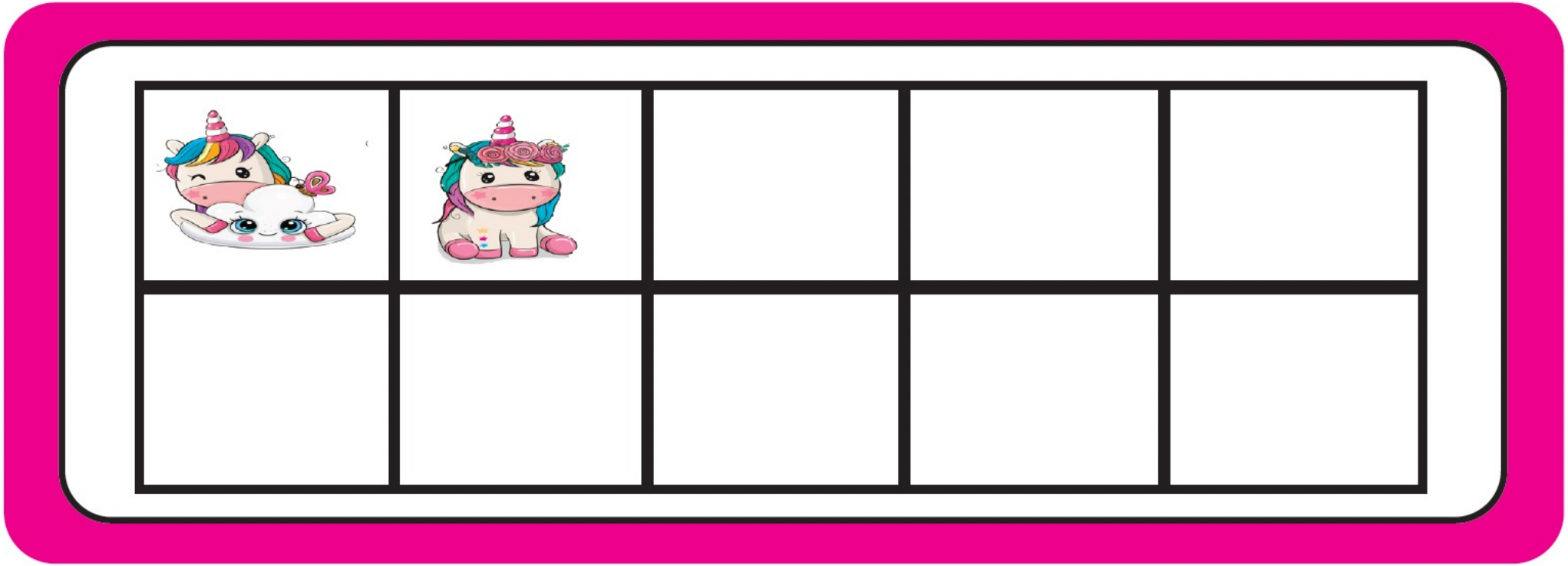

8

How many more to 10?

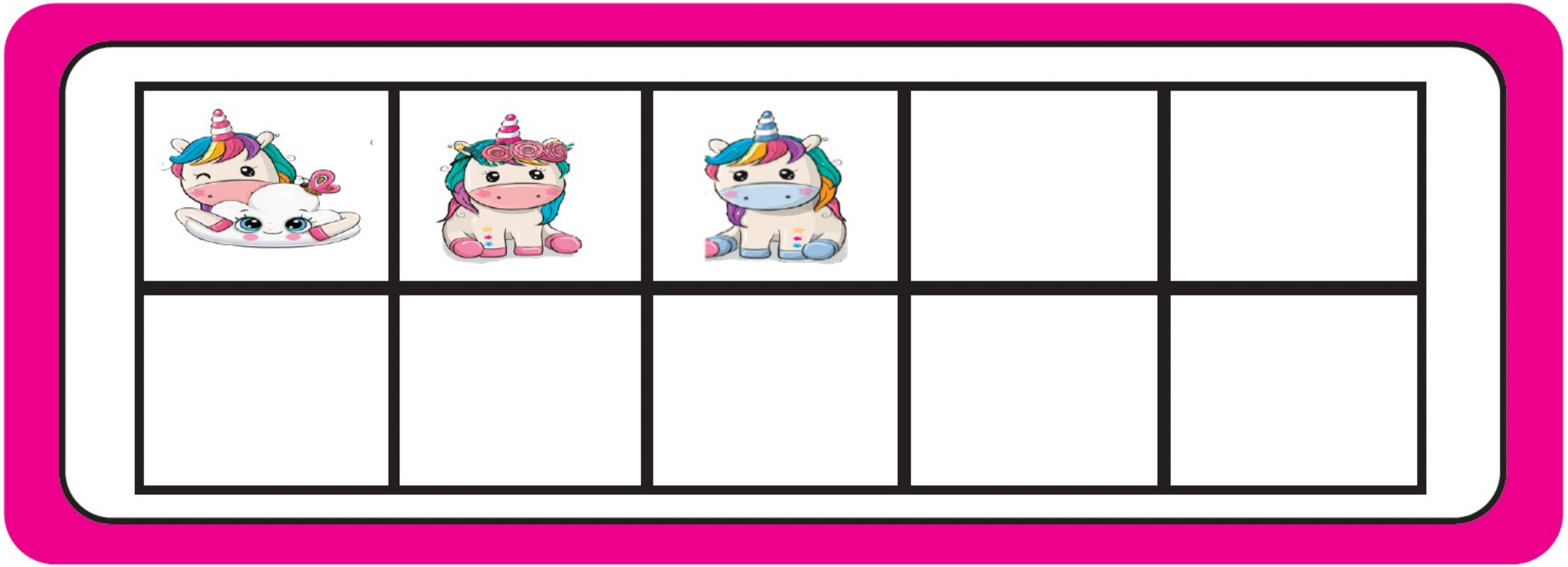

7

How many more to 10?

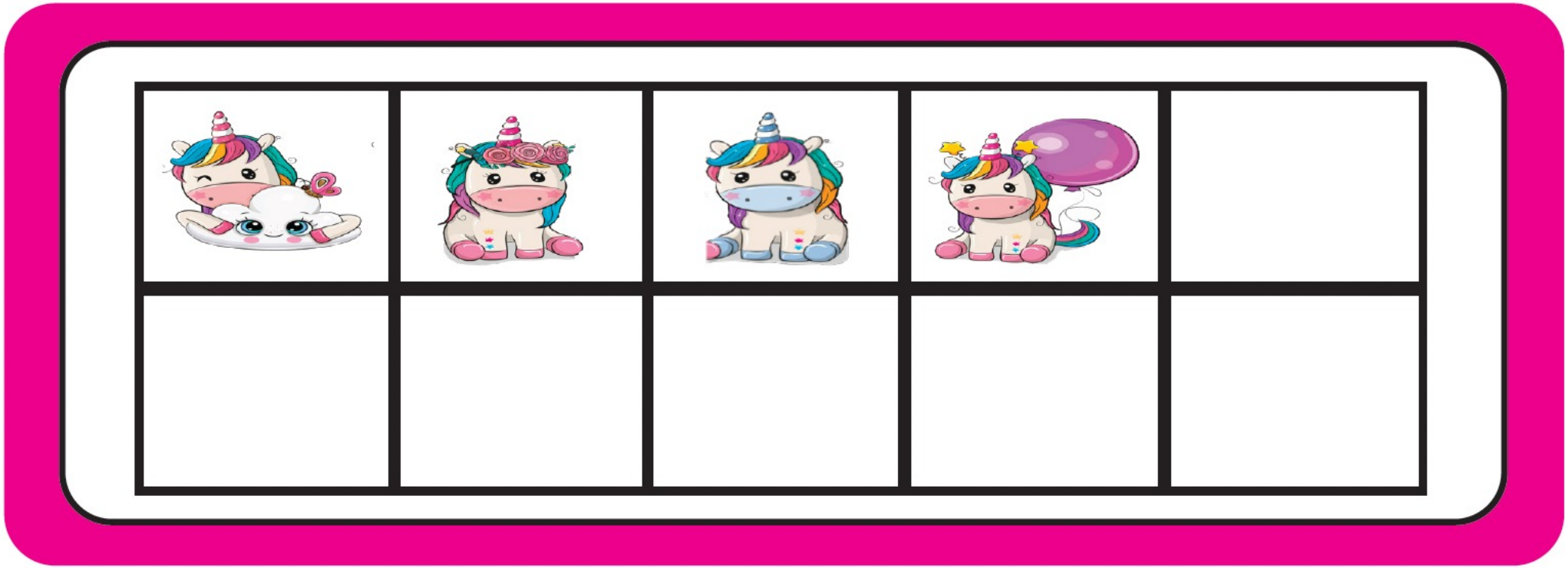

6

How many more to 10?

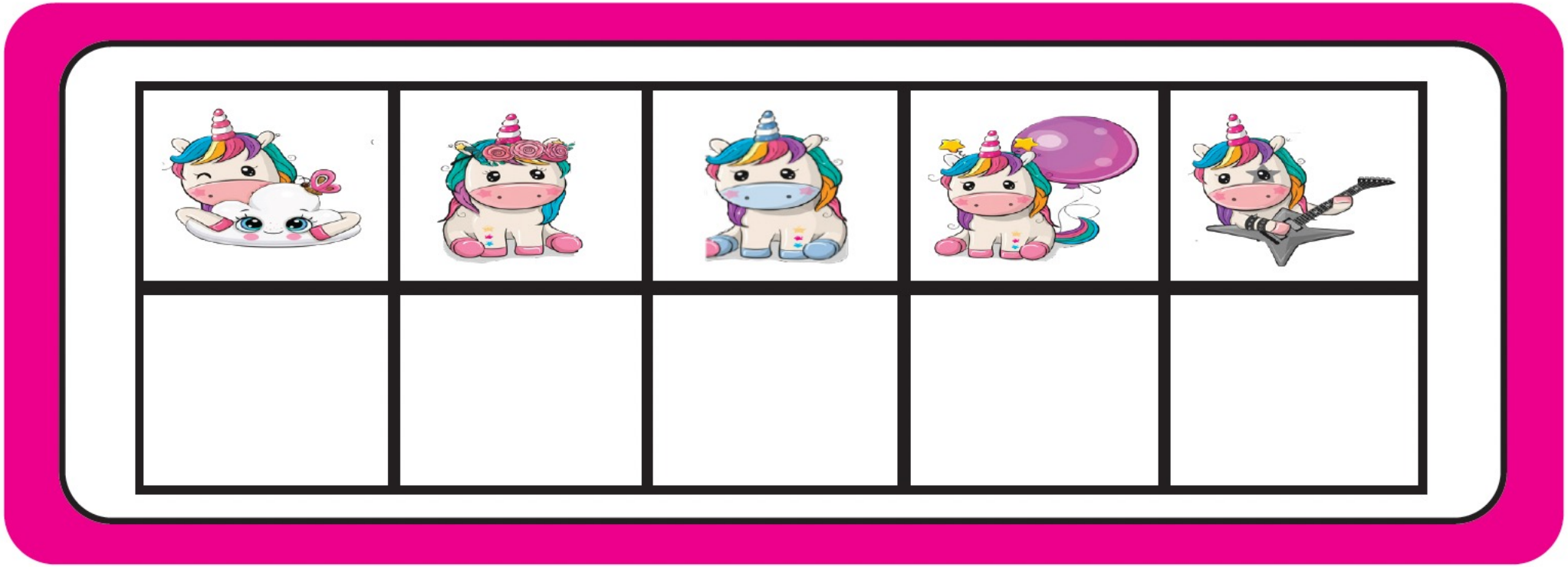

5

How many more to 10?

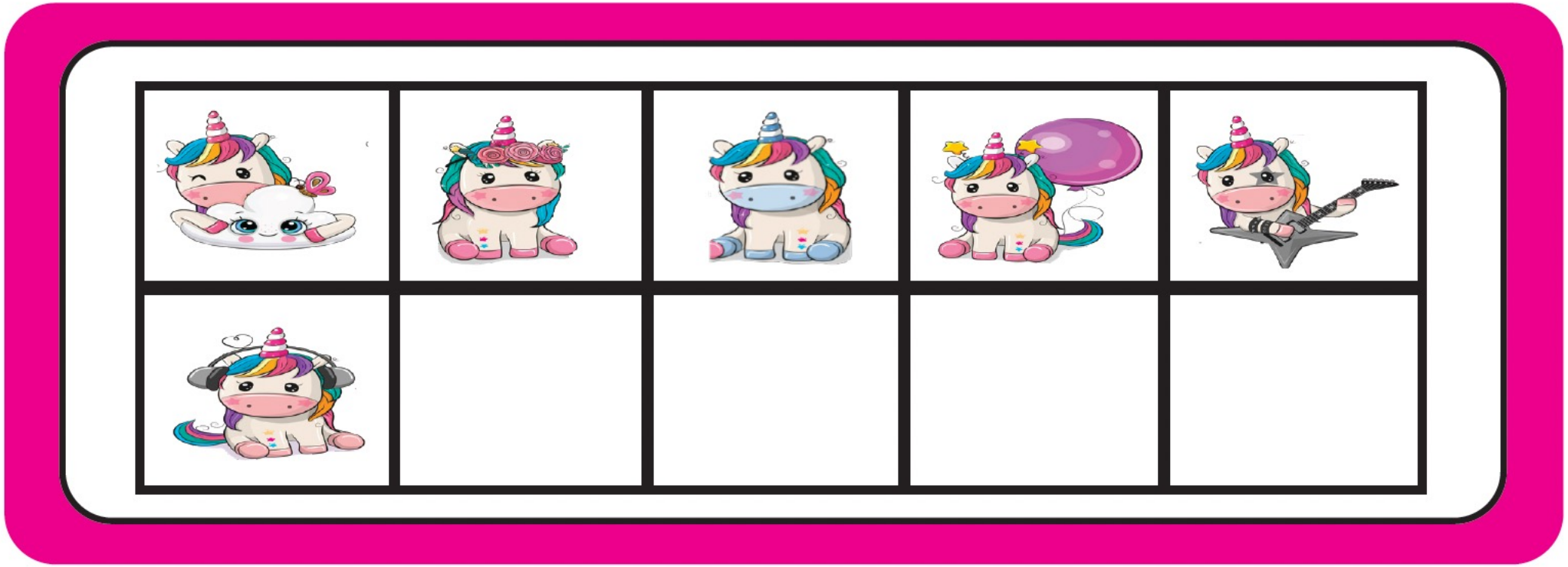

4

How many more to 10?

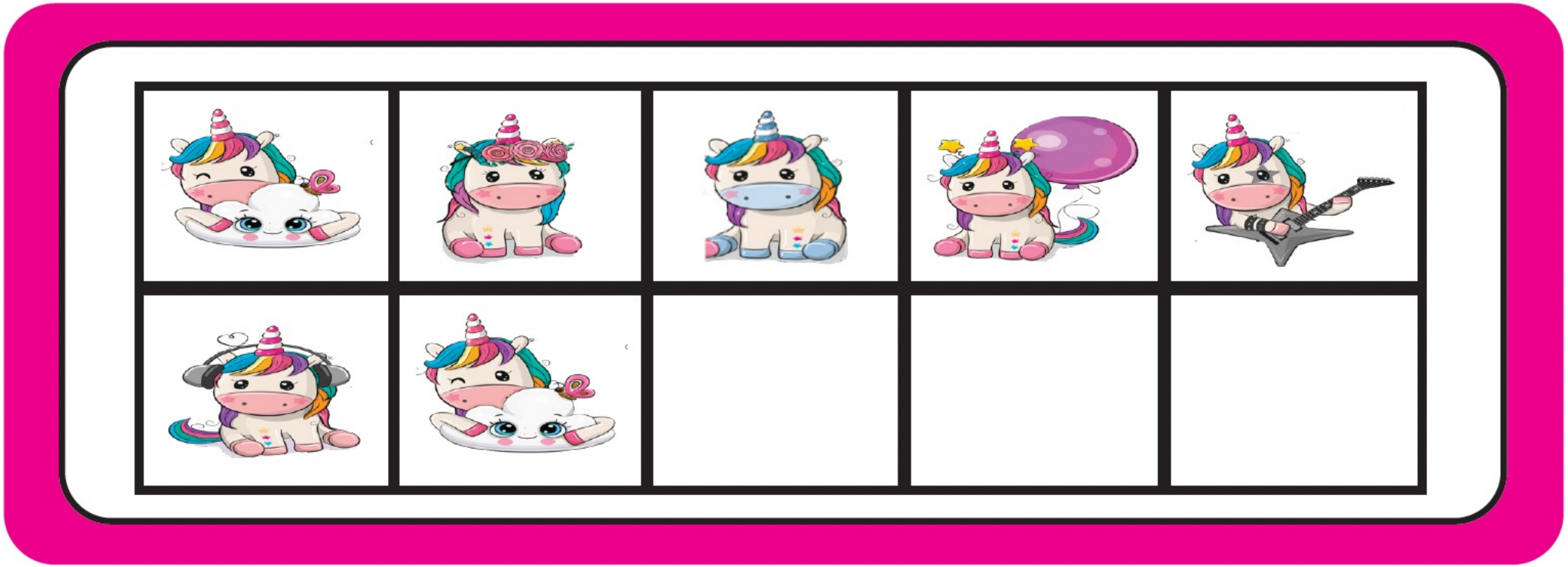

3

How many more to 10?

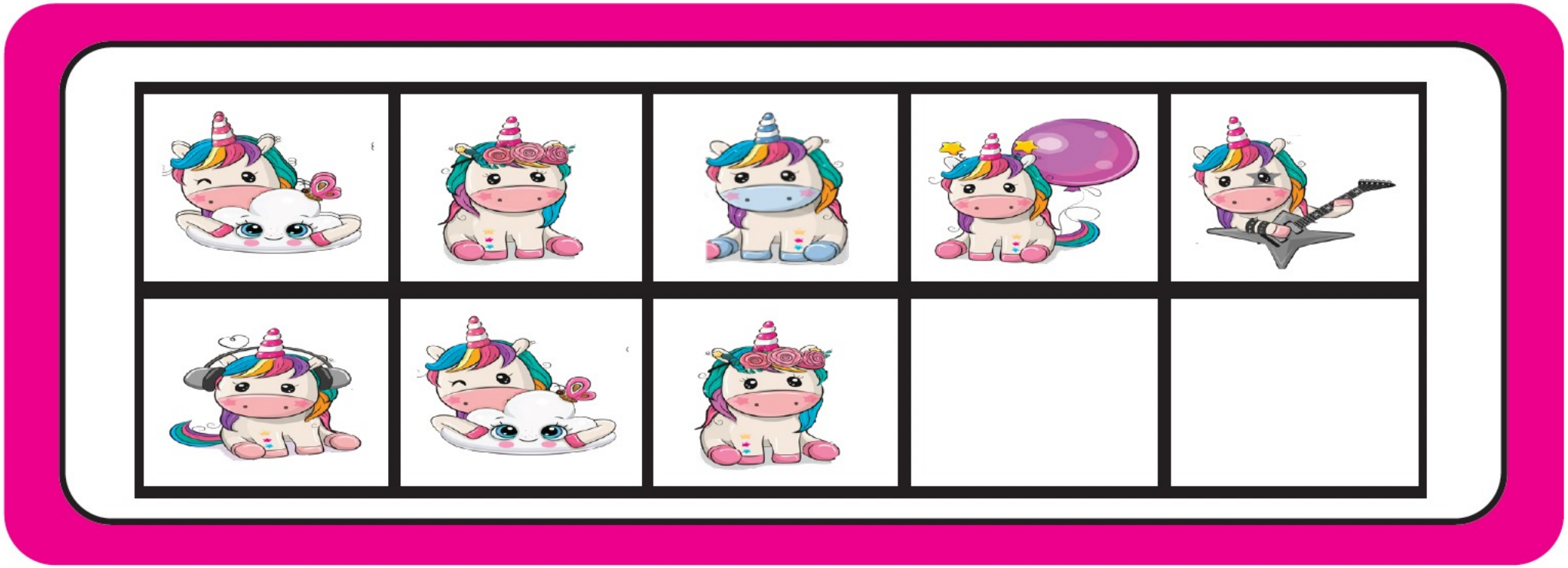

2

How many more to 10?

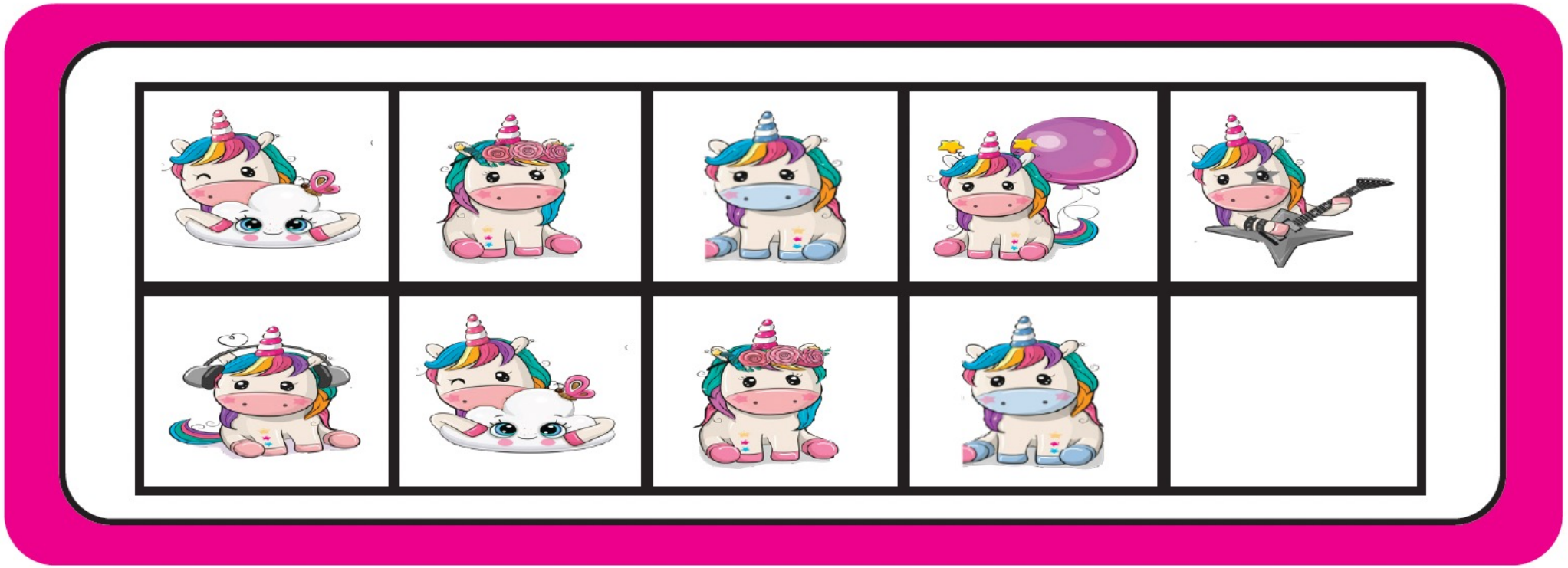

1

How many more to 10?

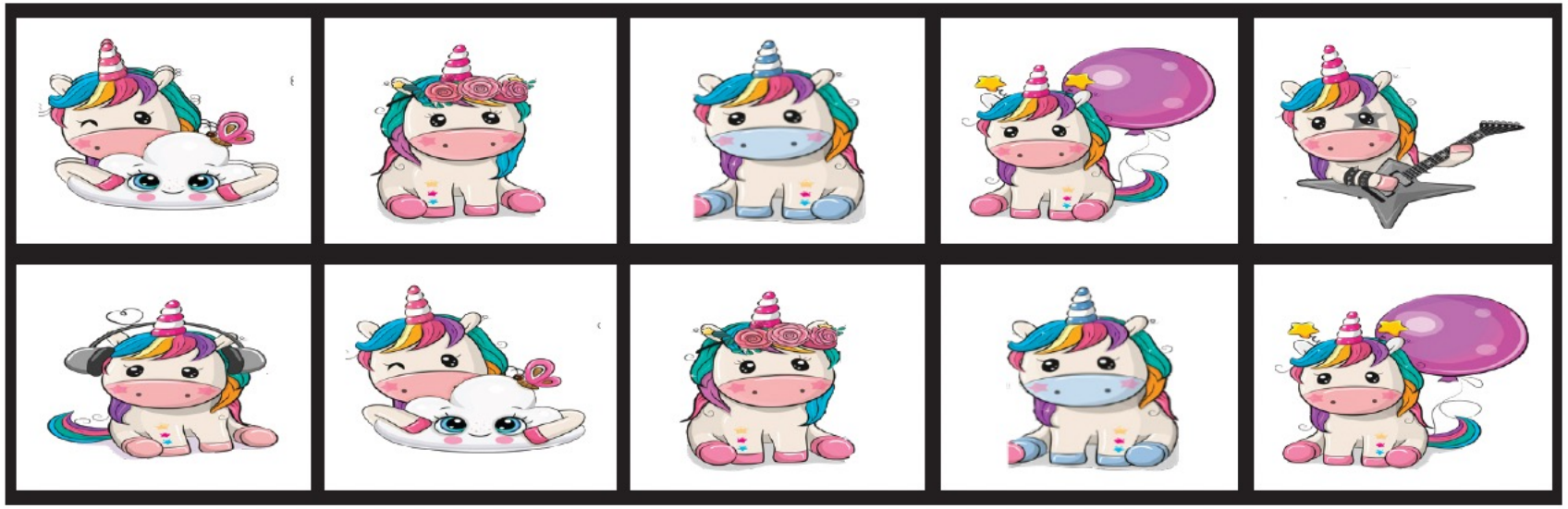

0

HÖW MANY

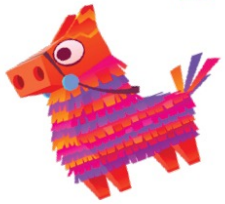

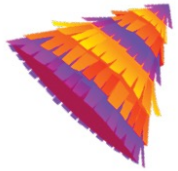

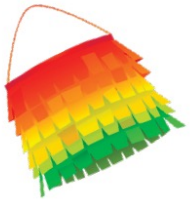

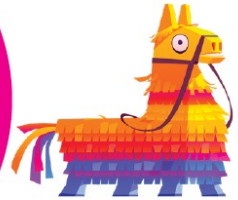

Möre tö

10?

How many more to 10?

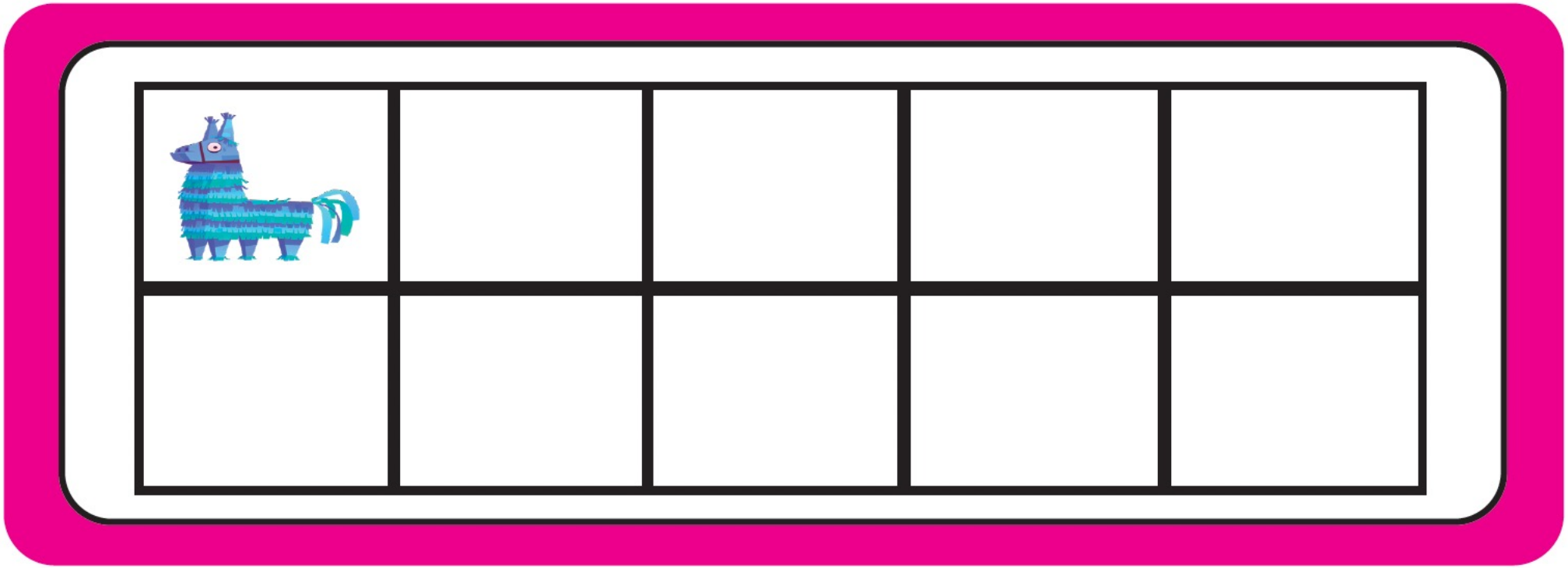

9

How many more to 10?

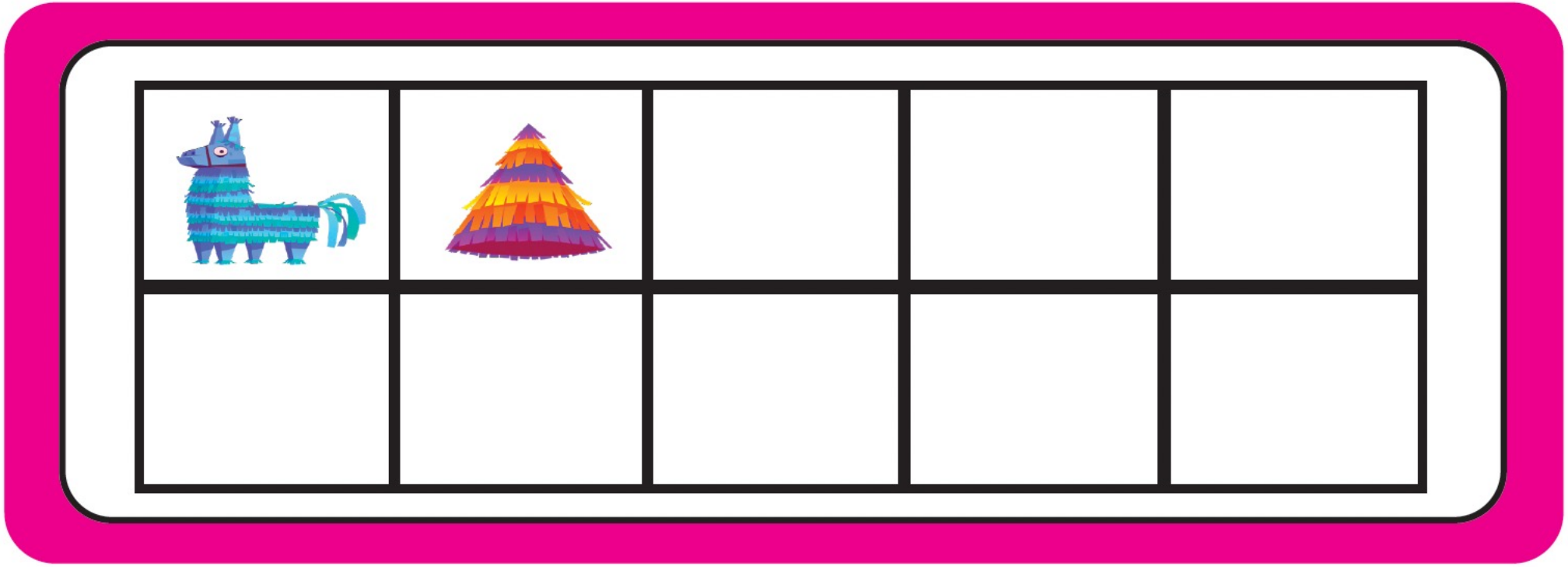

8

How many more to 10?

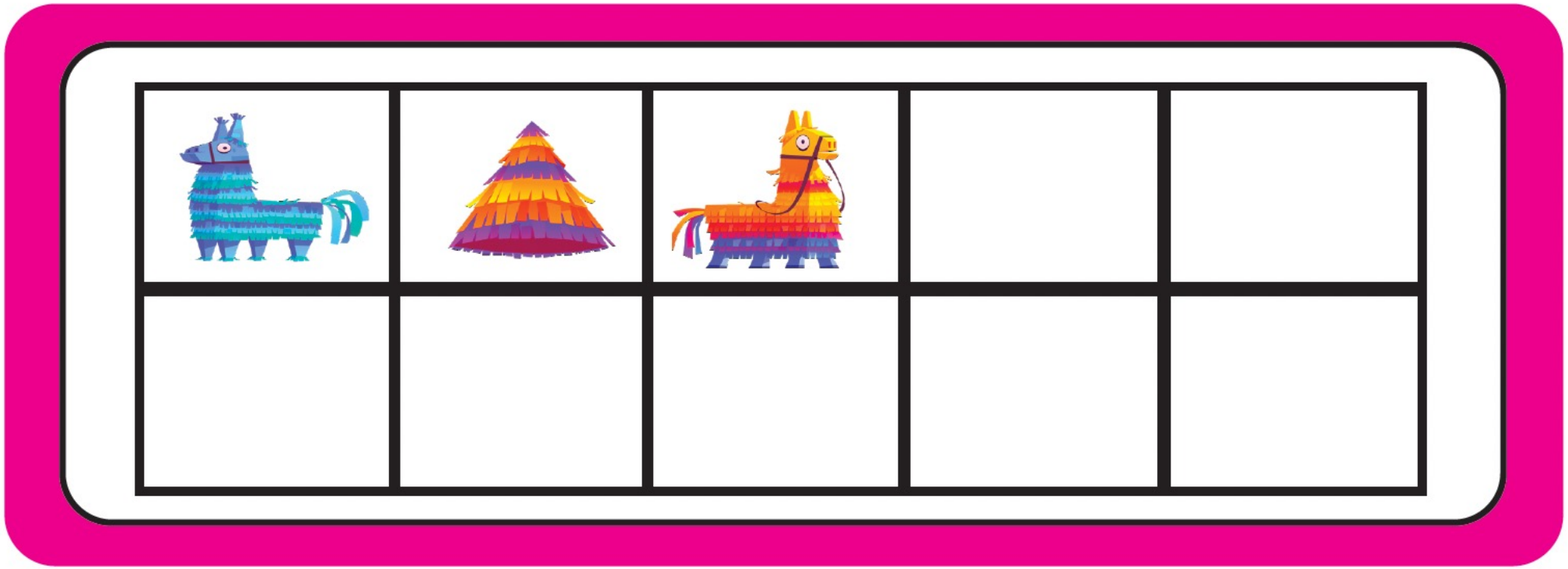

7

How many more to 10?

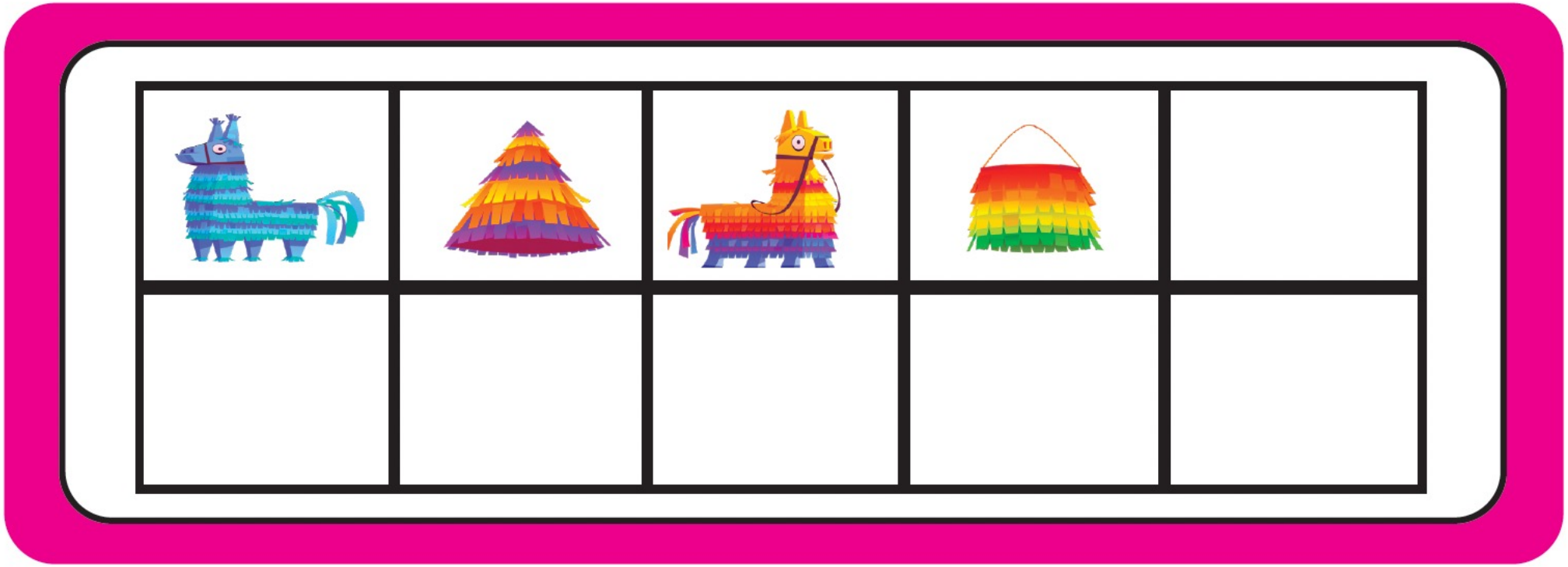

6

How many more to 10?

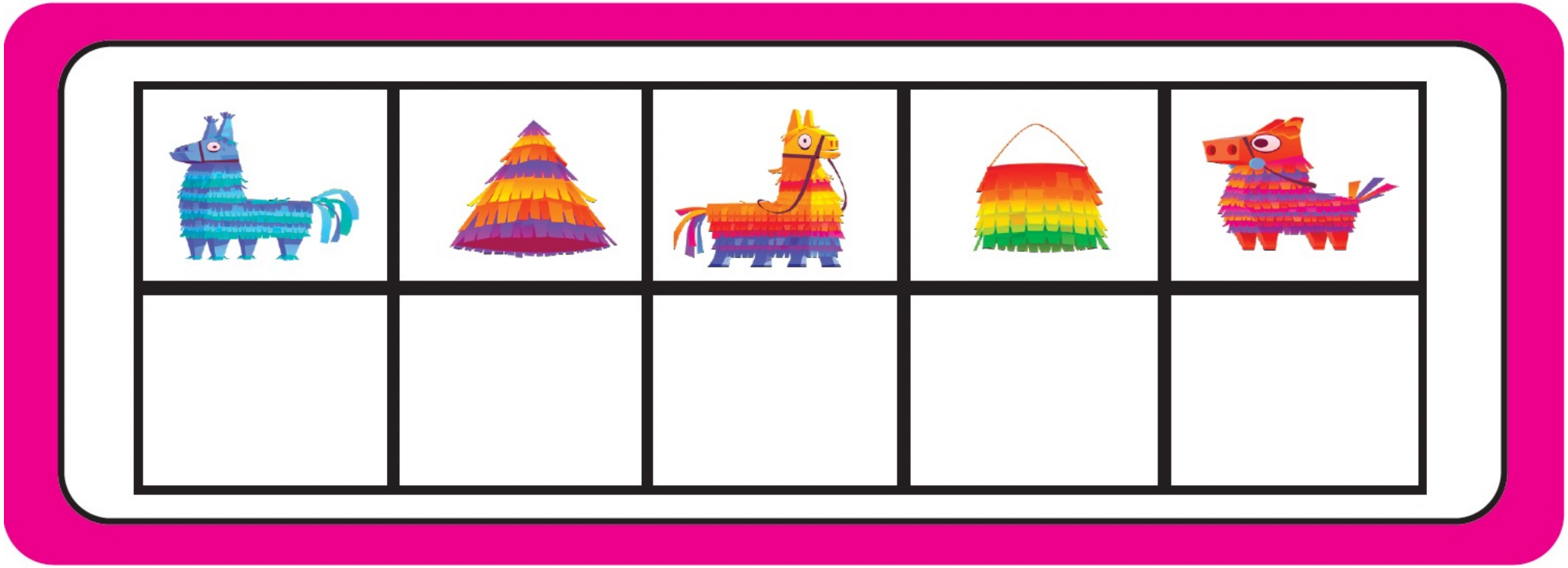

5

How many more to 10?

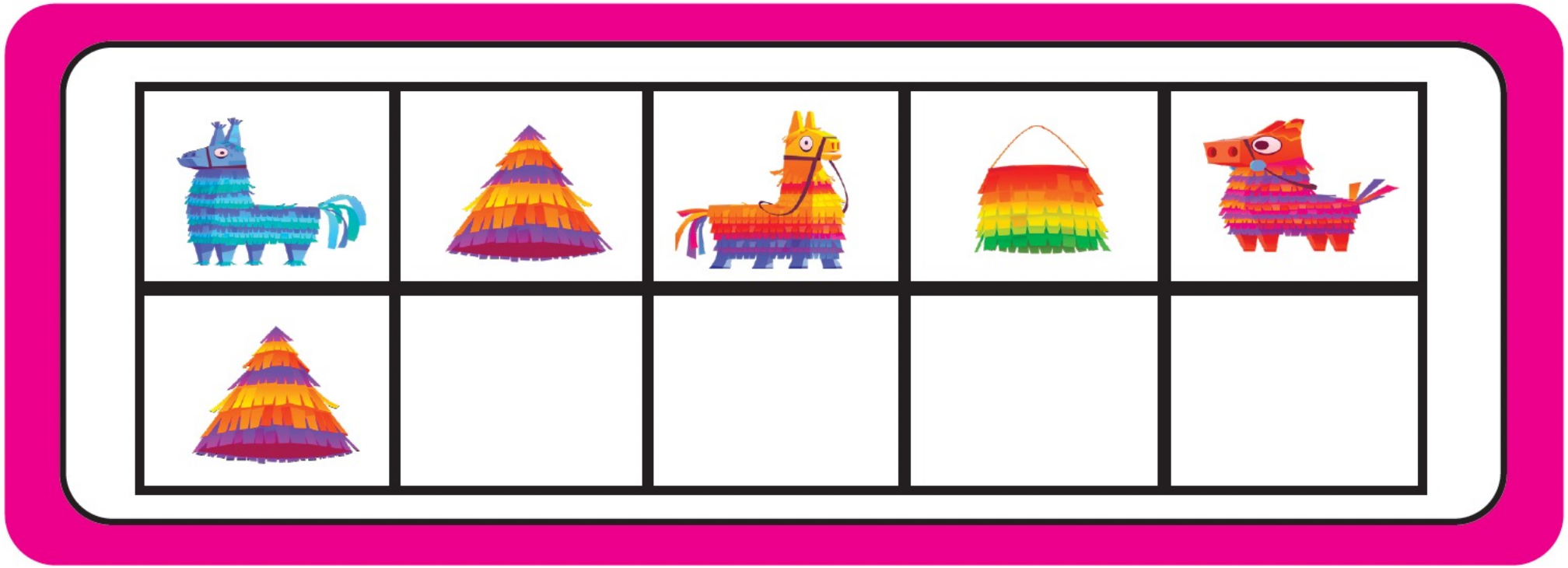

4

How many more to 10?

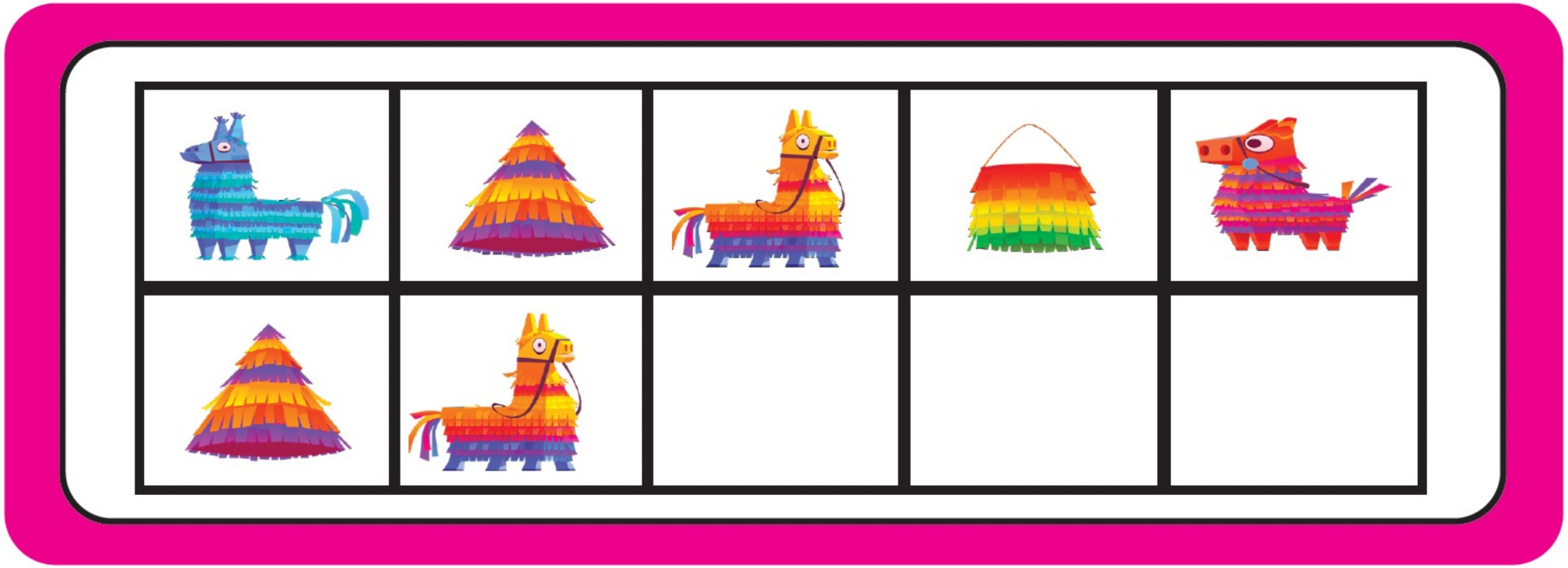

3

How many more to 10?

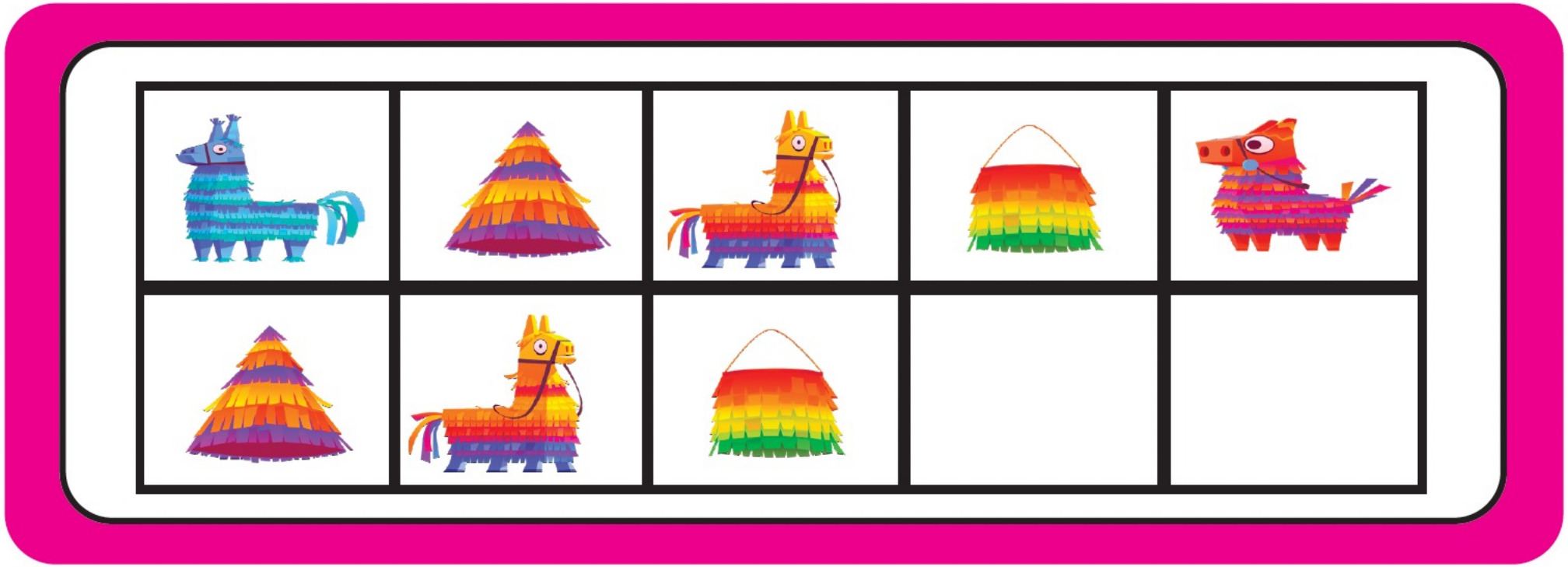

2

How many more to 10?

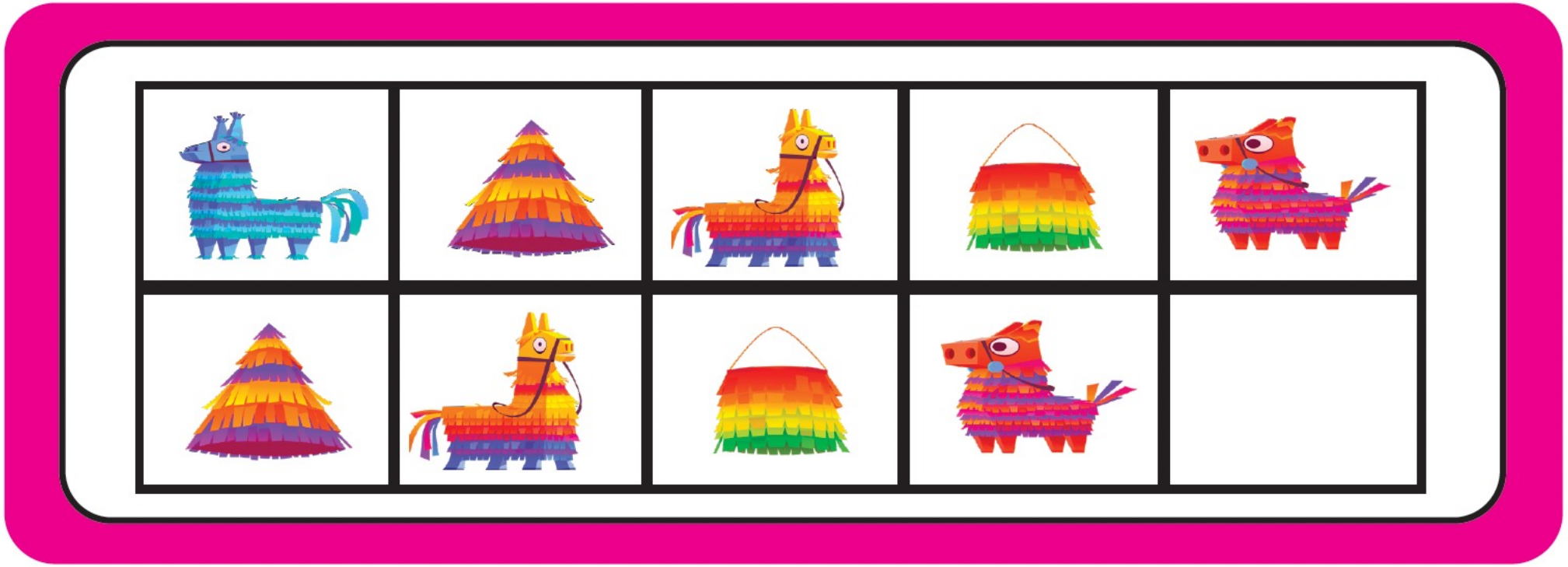

1

How many more to 10?

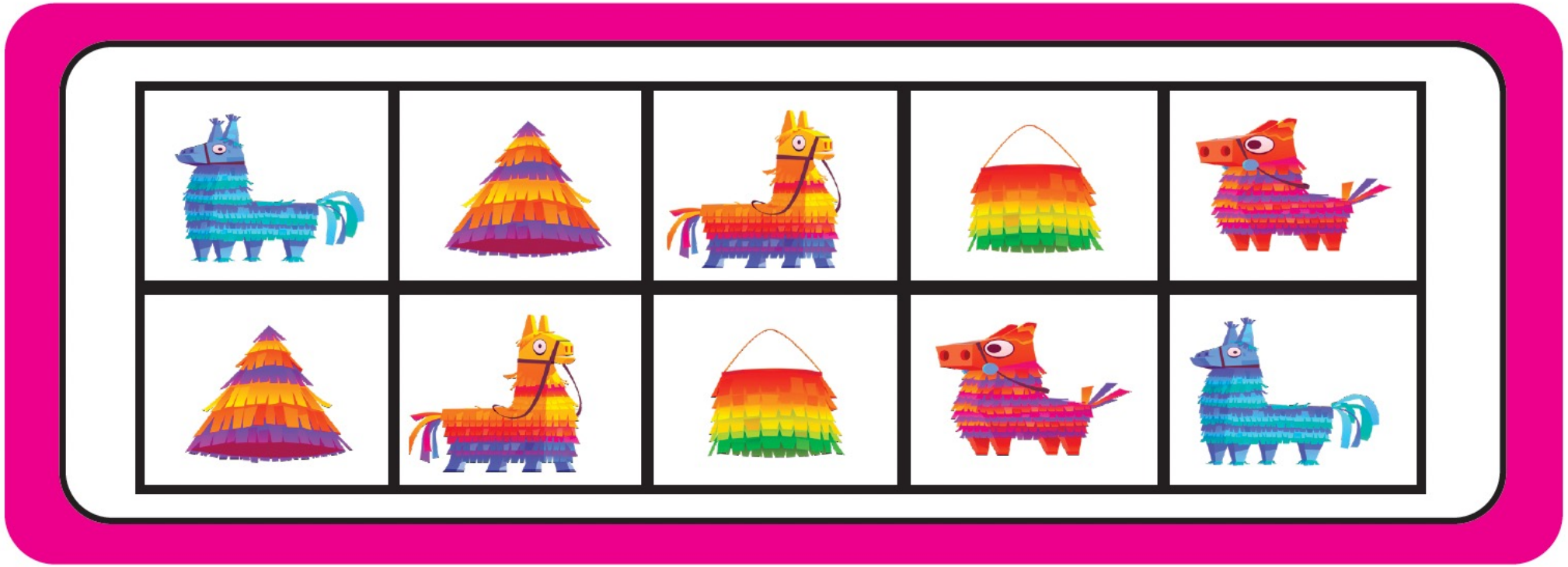

0