HÖW MANY

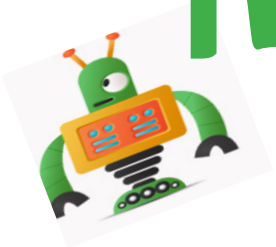

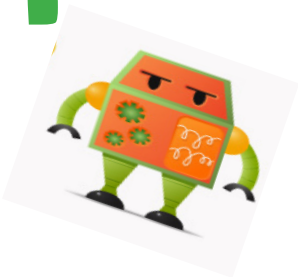

Möre tö

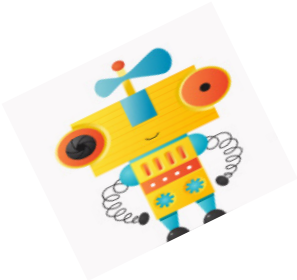

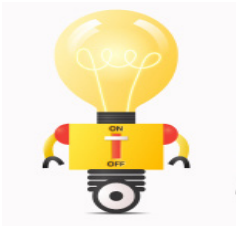

4?

How many more to 4?

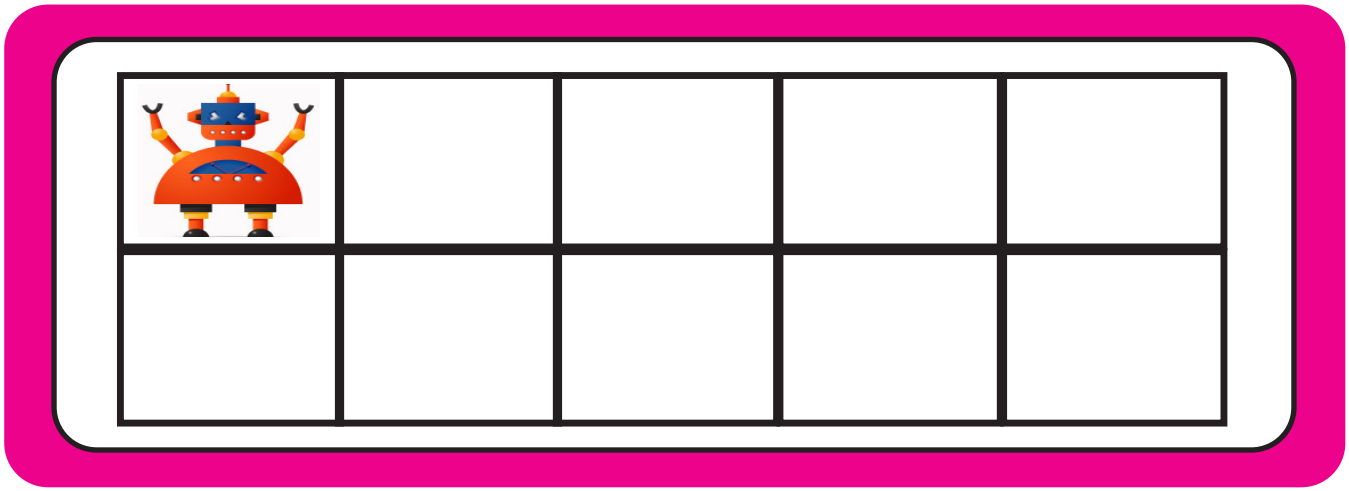

3	2	1

How many more to 4?

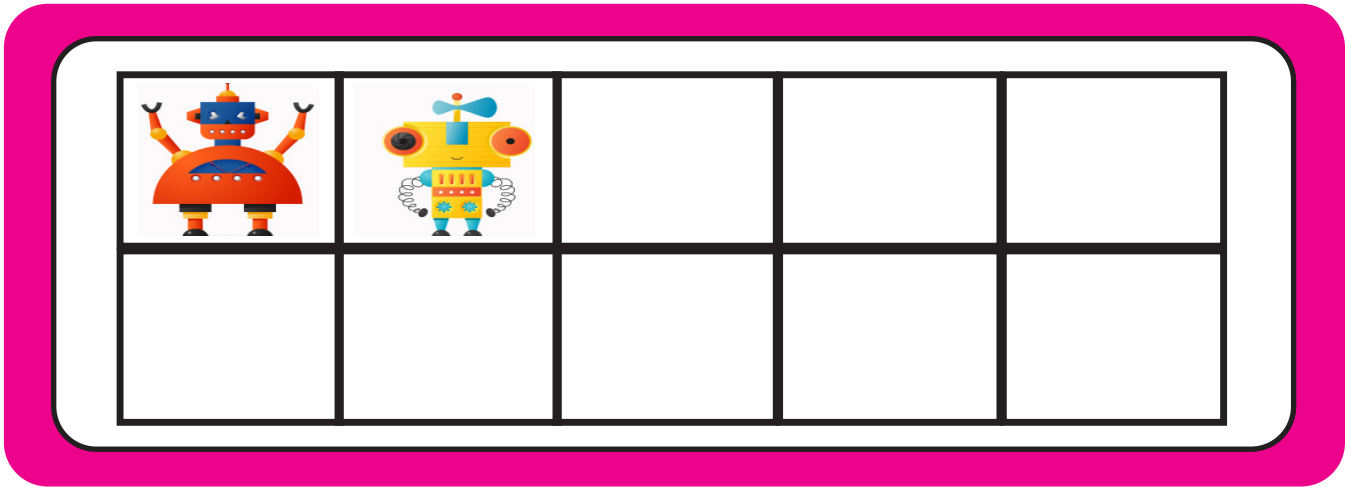

2	0	3

How many more to 4?

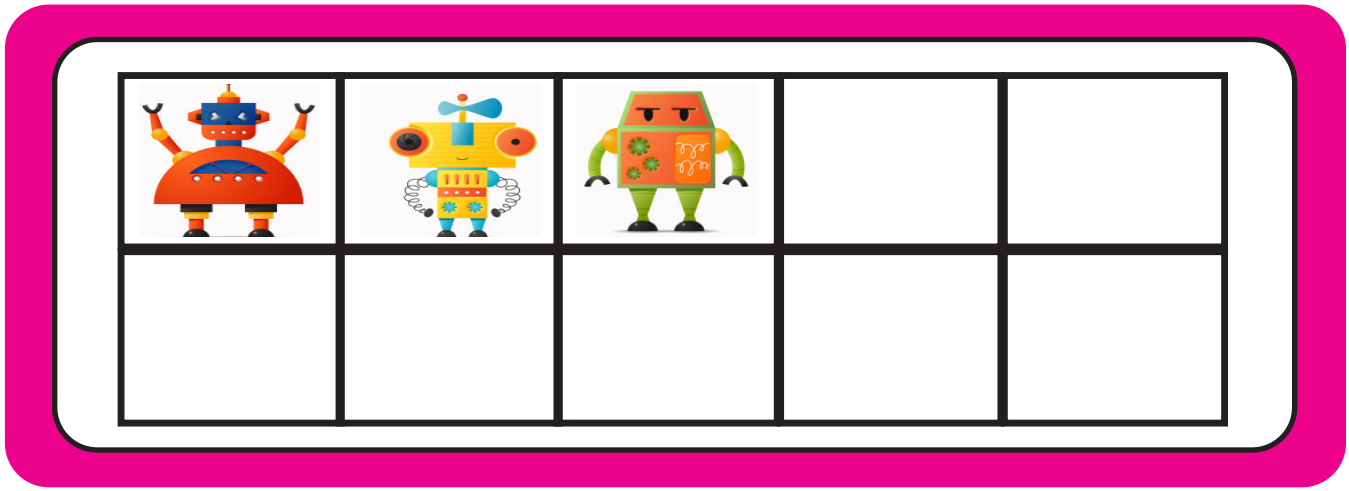

3	1	2

How many more to 4?

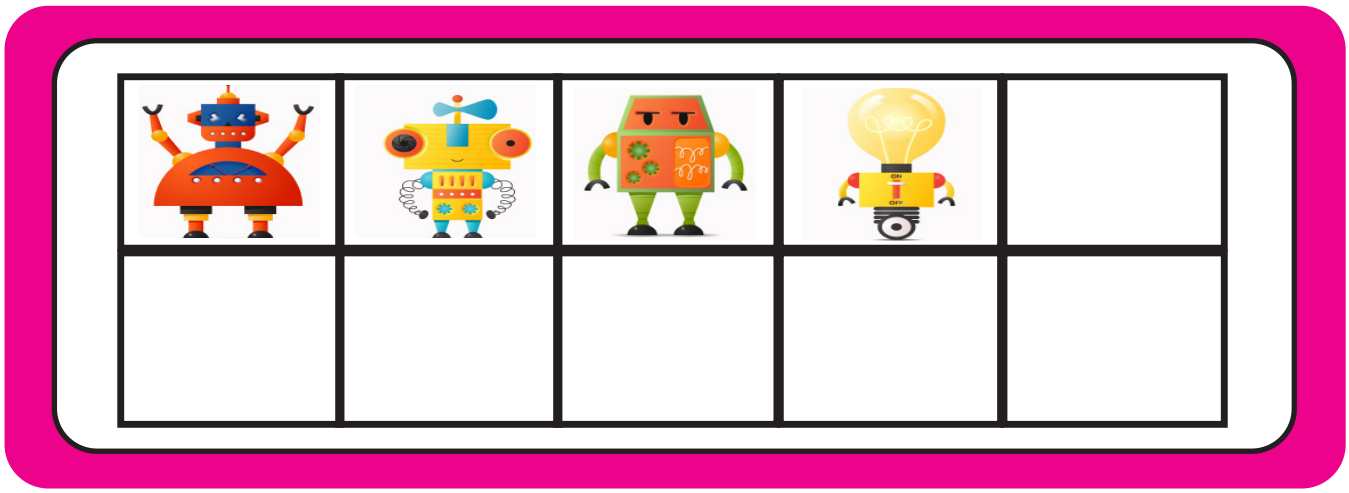

2	1	0

HÖW MANY

Möre tö

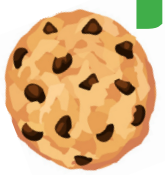

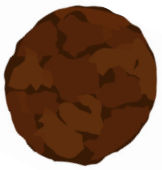

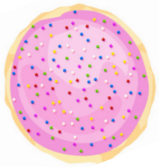

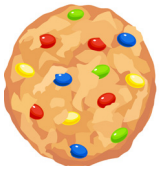

4?

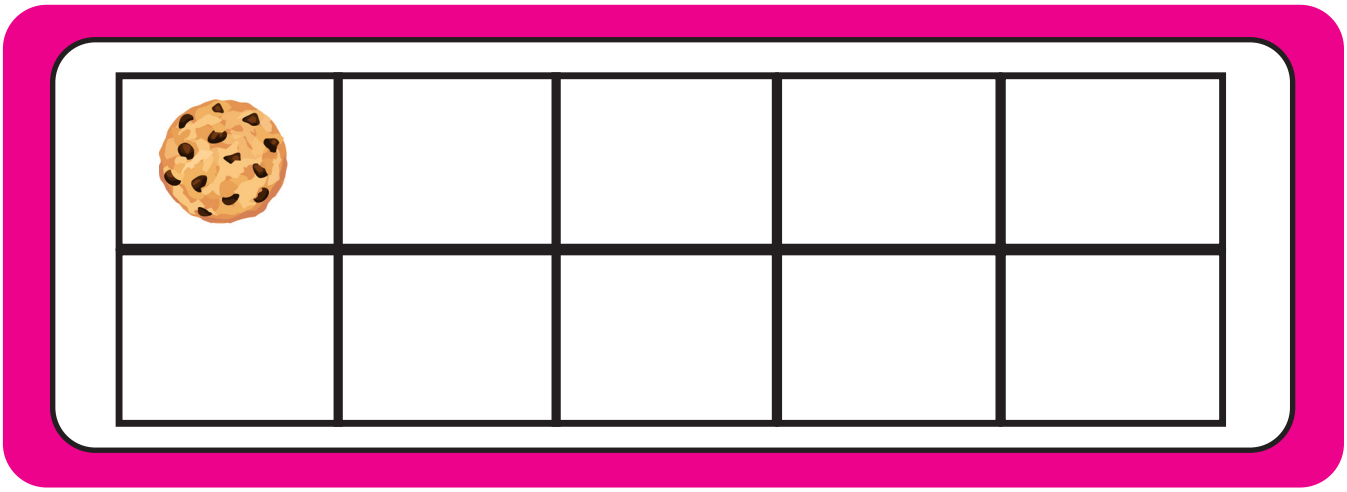

How many more to 4?

3	1	2

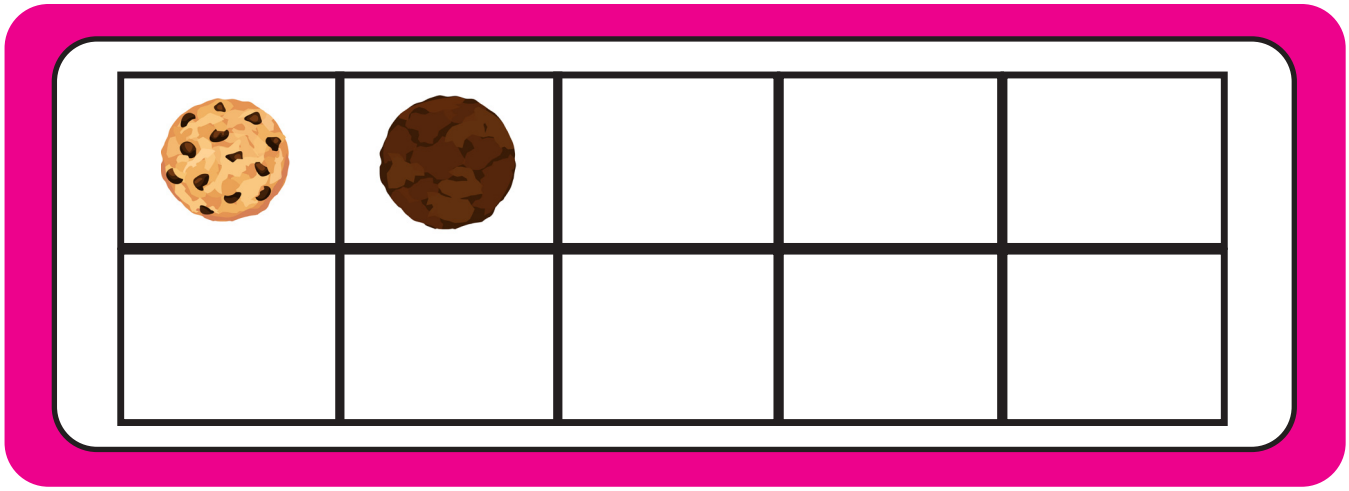

How many more to 4?

4	2	0

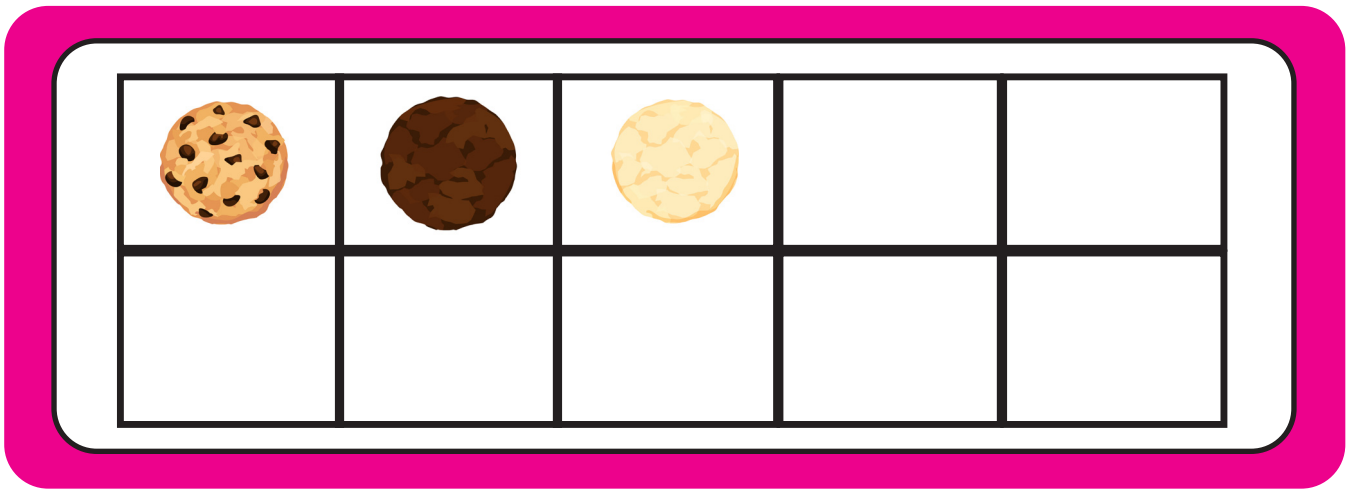

How many more to 4?

1	3	0

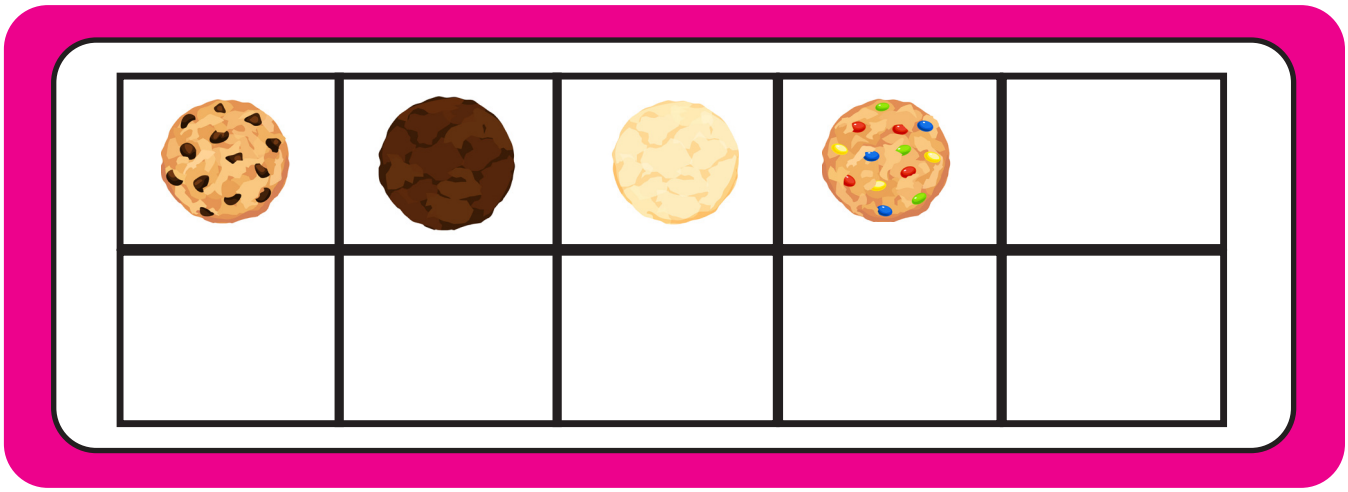

How many more to 4?

4	0	2

HÖW MANY

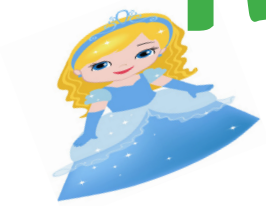

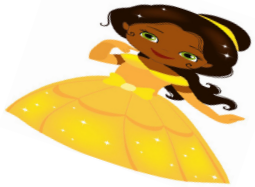

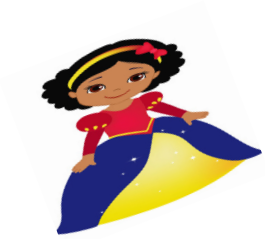

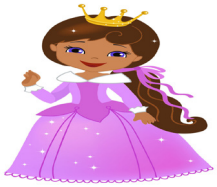

Möre tö

4?

How many more to 4?

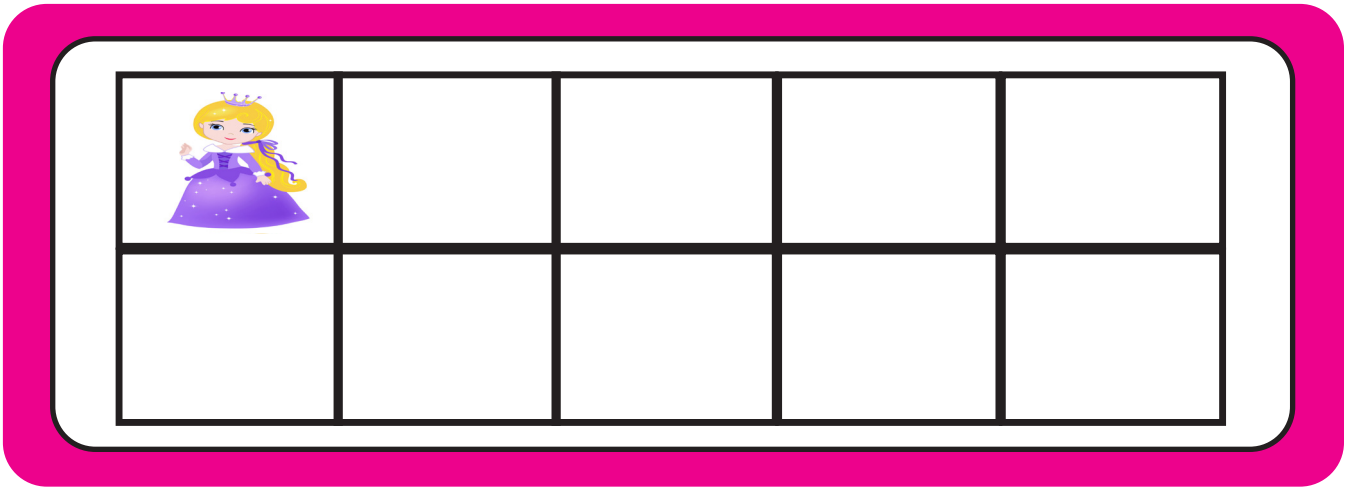

1	3	2

How many more to 4?

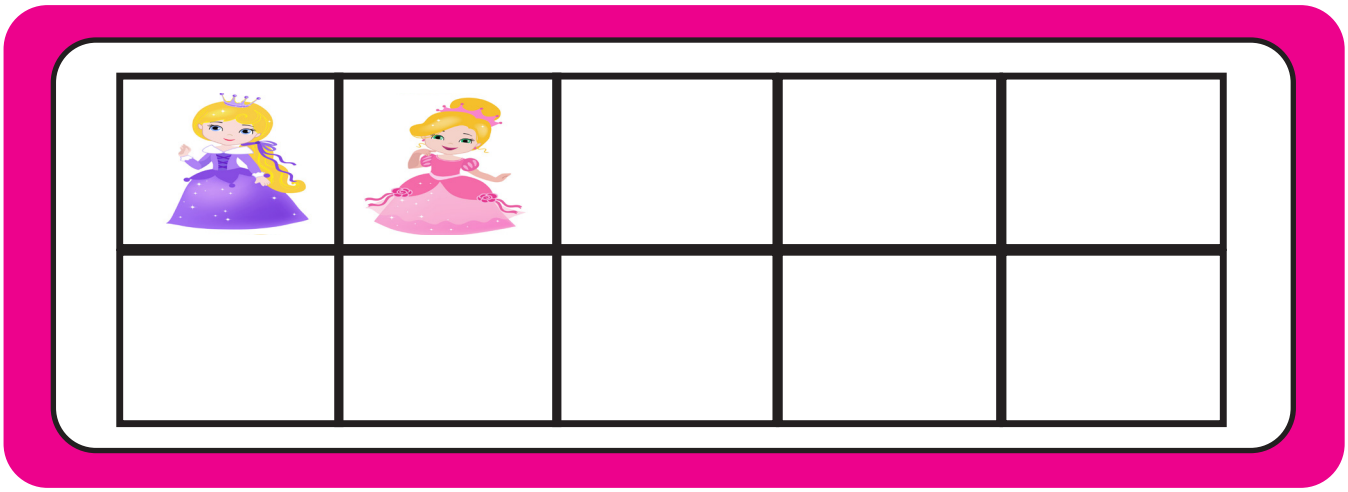

4	2	0

How many more to 4?

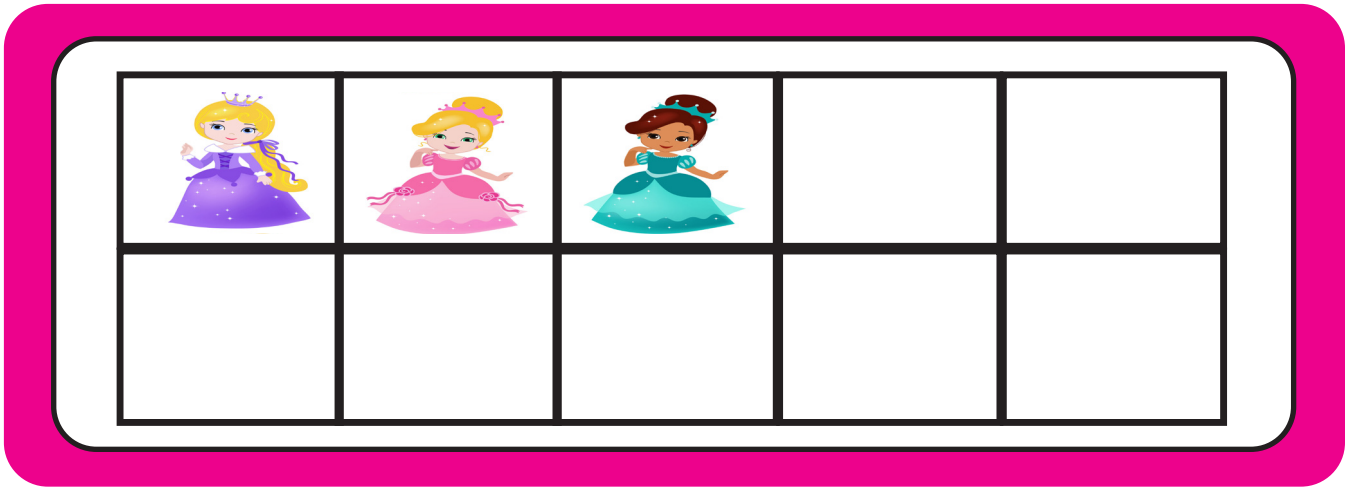

3	1	0

How many more to 4?

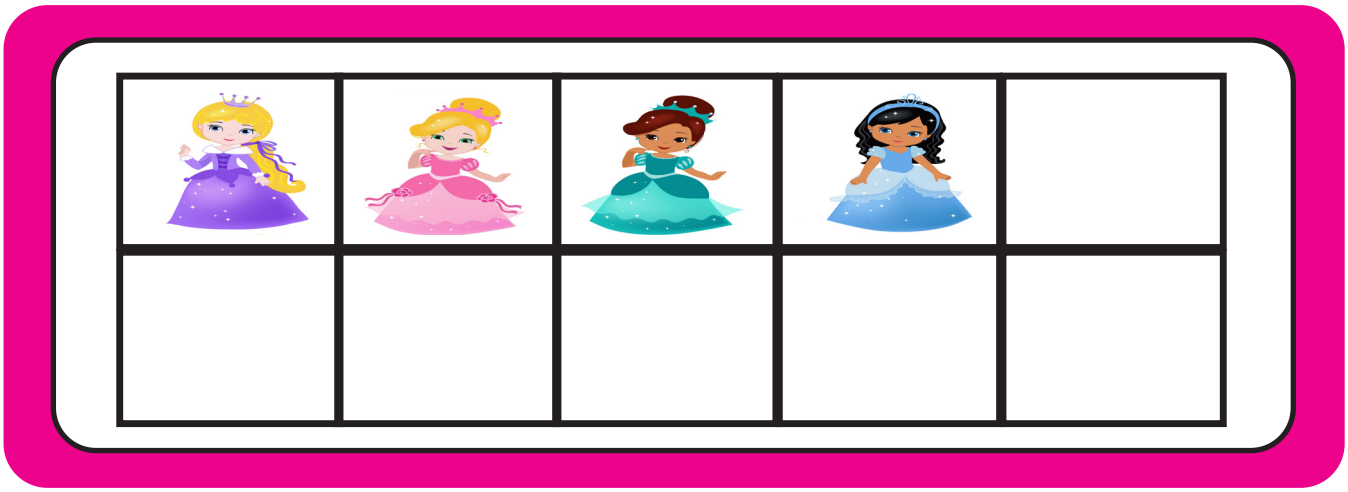

2	0	1

HÖW MANY

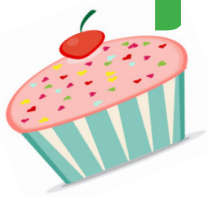

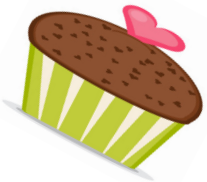

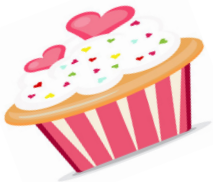

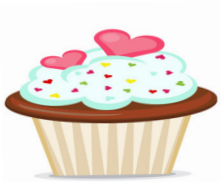

Möre tö

4?

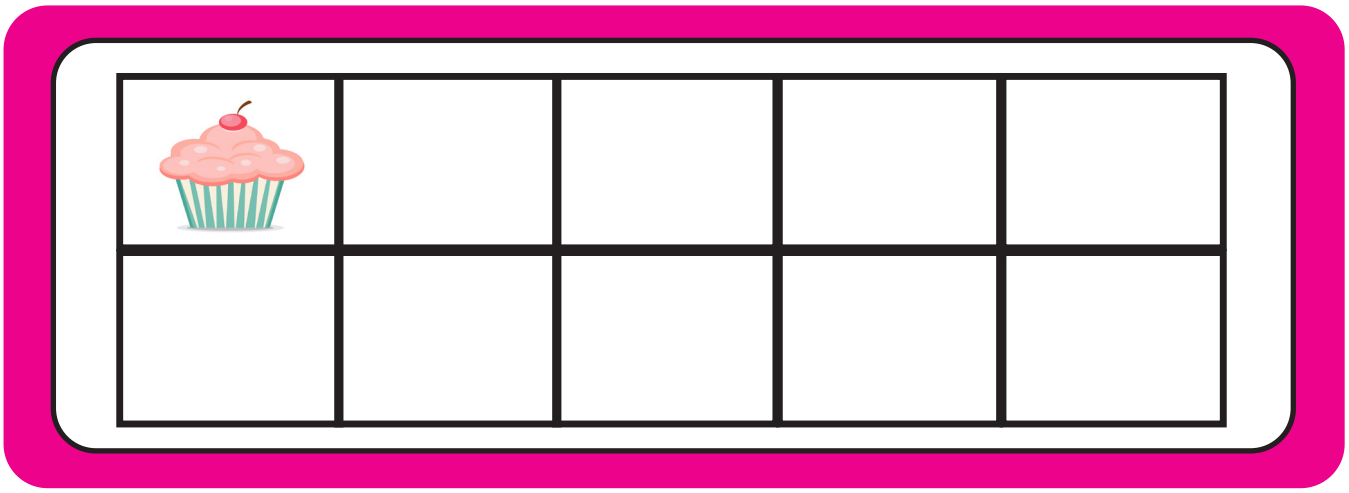

How many more to 4?

3	0	1

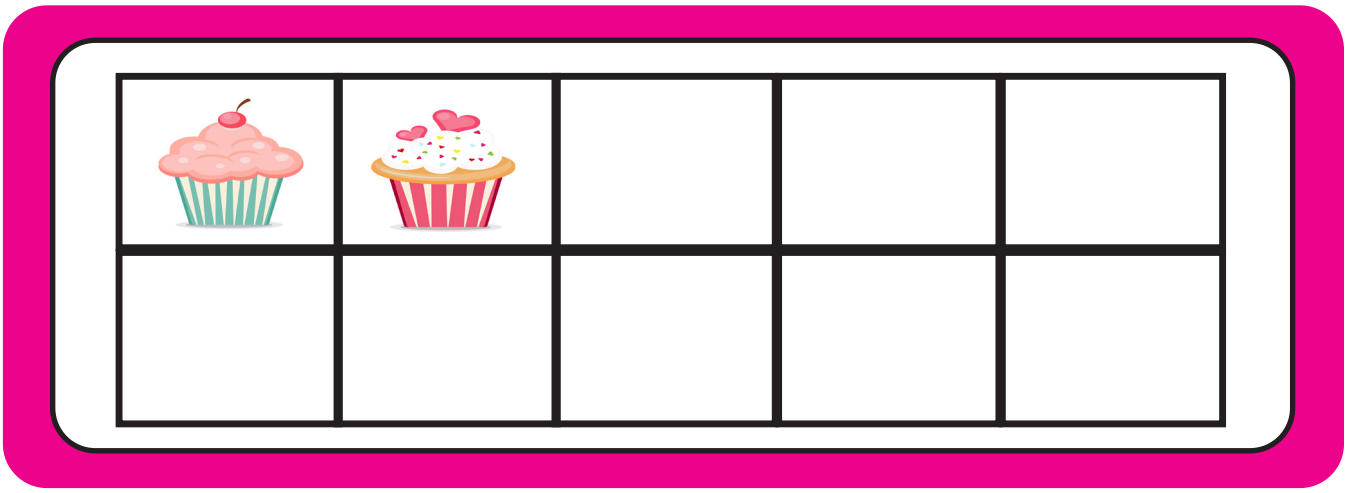

How many more to 4?

3	2	0

How many more to 4?

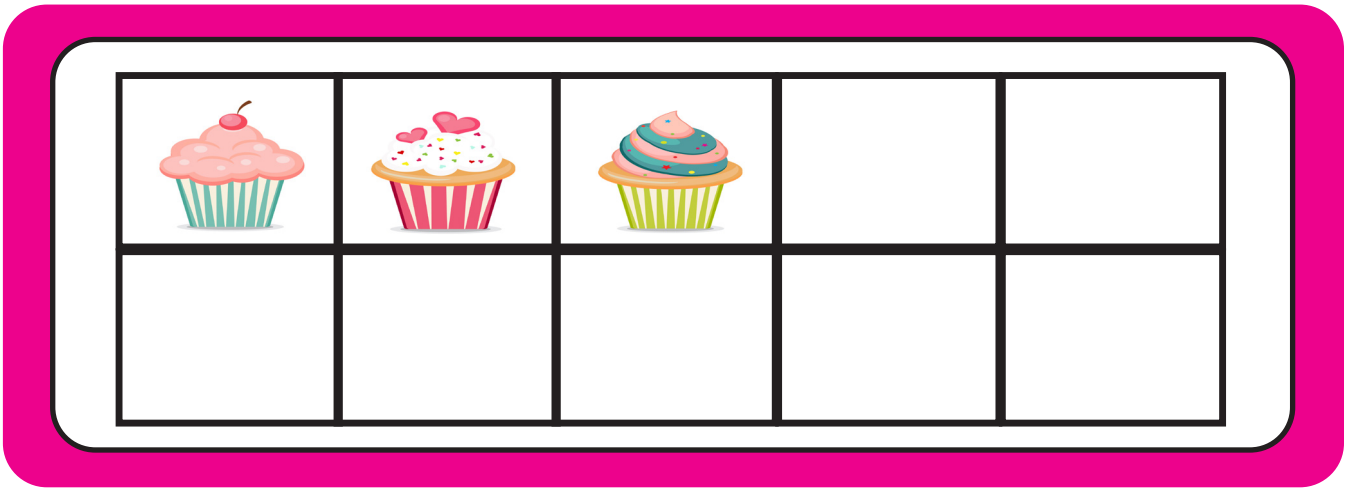

0	1	2

How many more to 4?

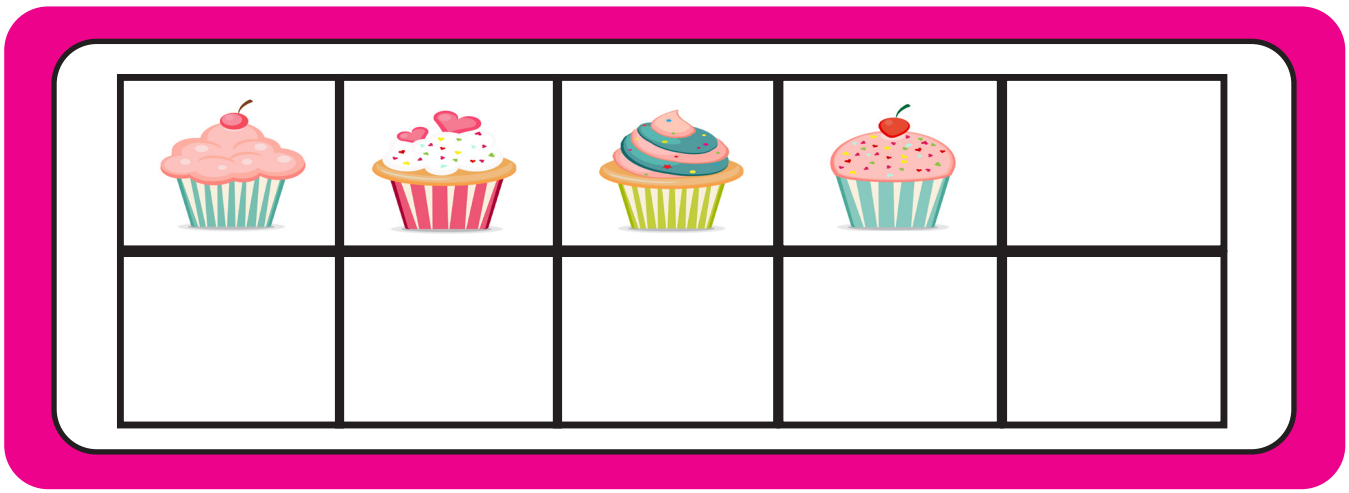

2	4	0

HÖW MANY

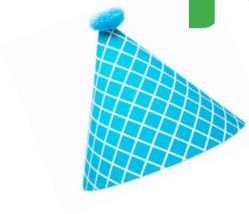

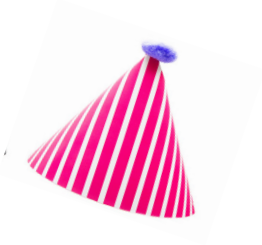

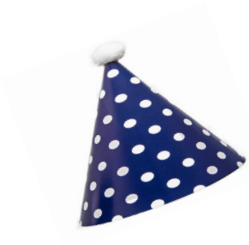

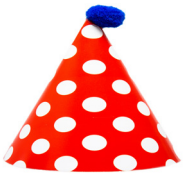

Möre tö

4?

How many more to 4?

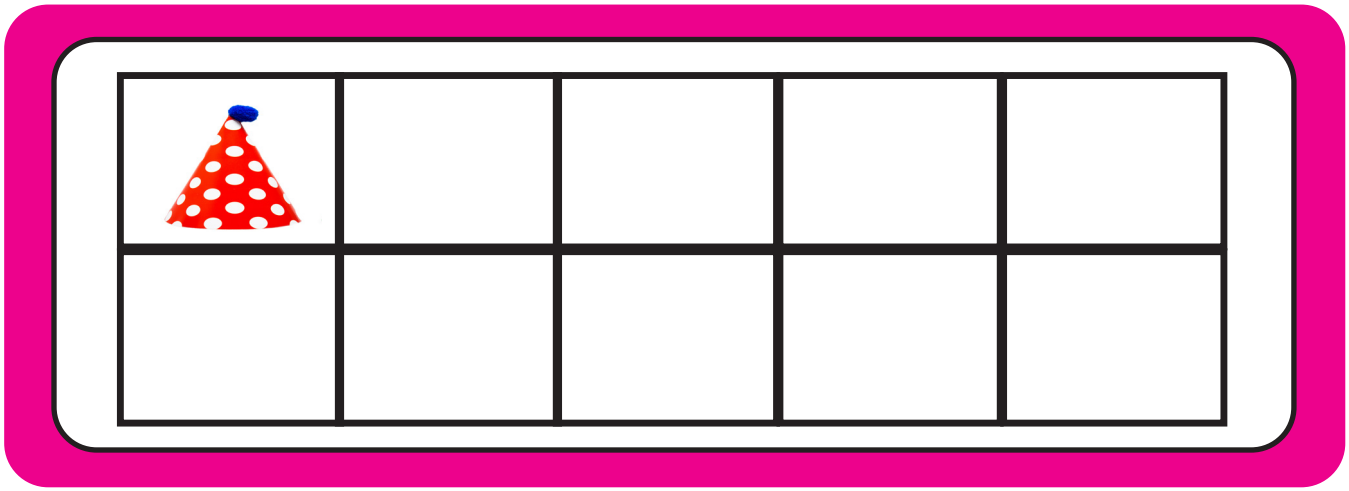

1	3	4

How many more to 4?

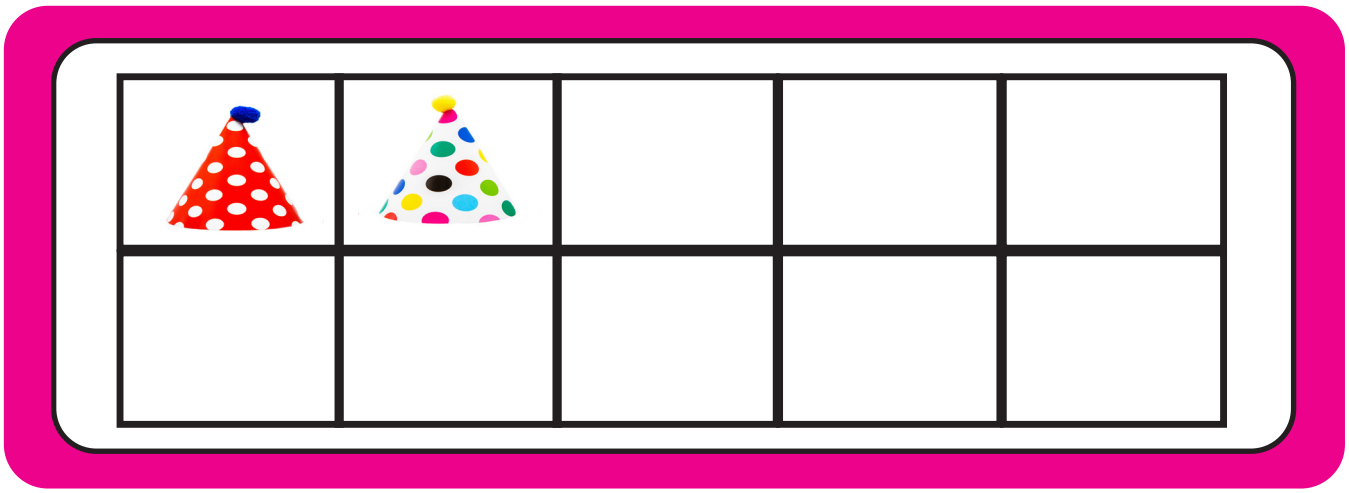

3	1	2

How many more to 4?

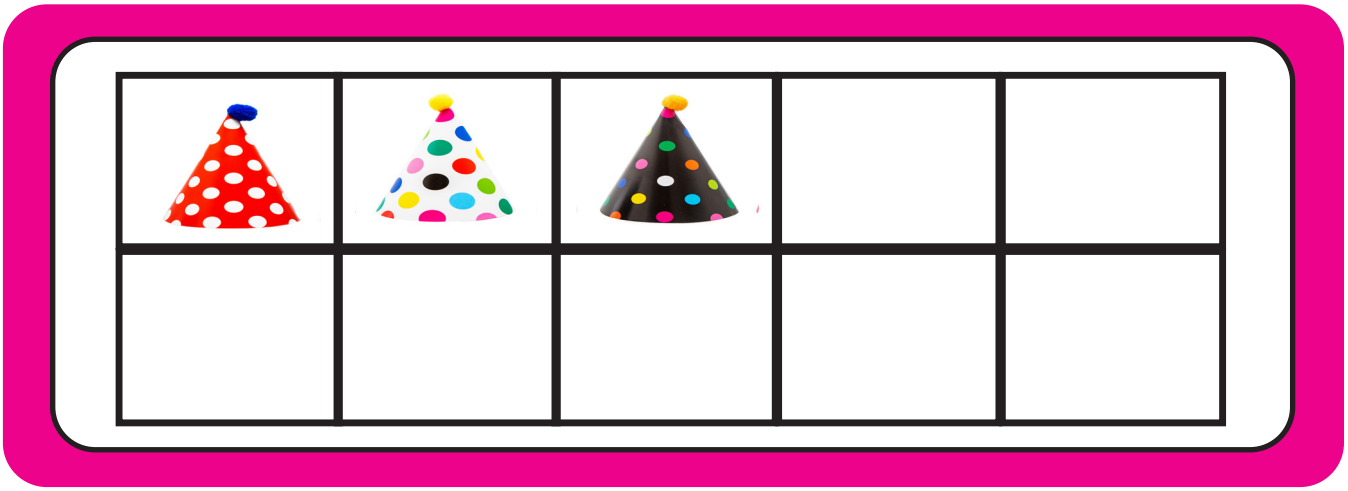

3	1	2

How many more to 4?

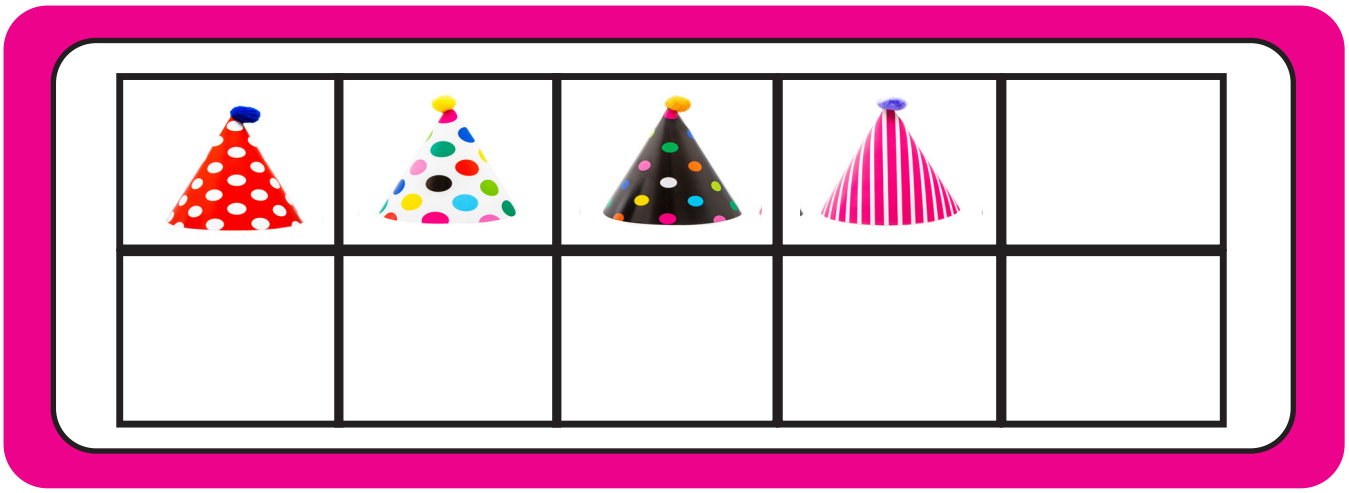

0	2	1

HÖW MANY

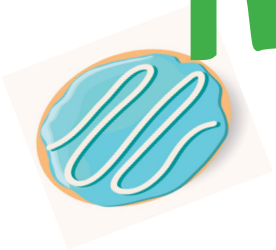

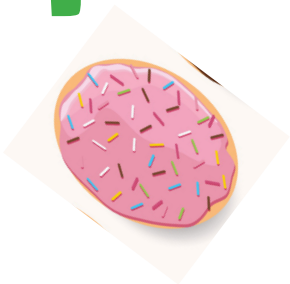

Möre tö

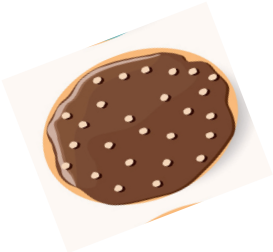

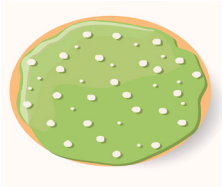

4?

How many more to 4?

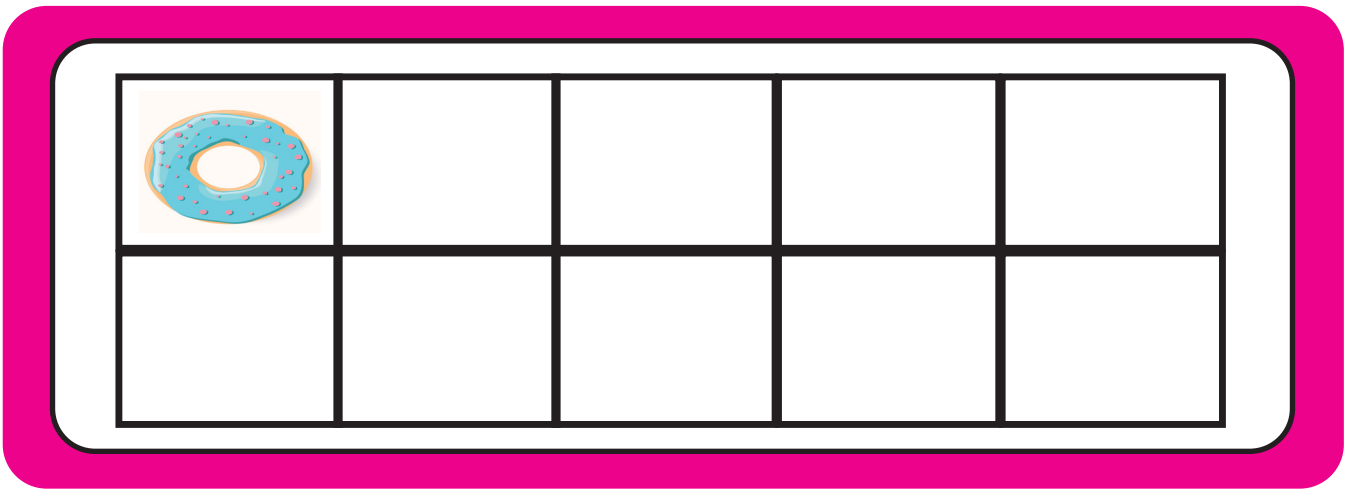

3	4	1

How many more to 4?

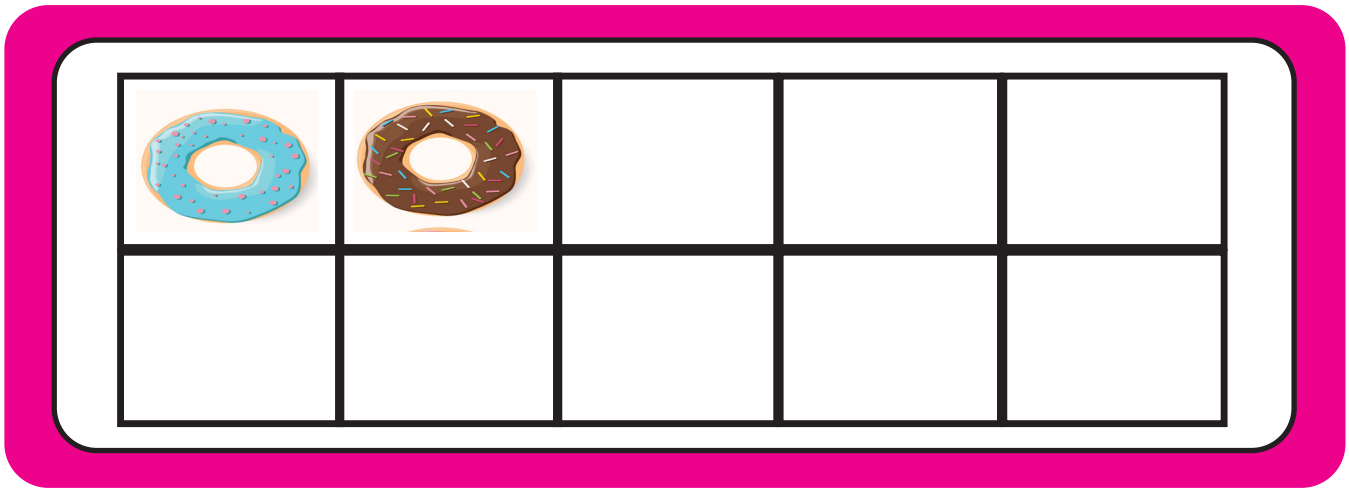

0	1	2

How many more to 4?

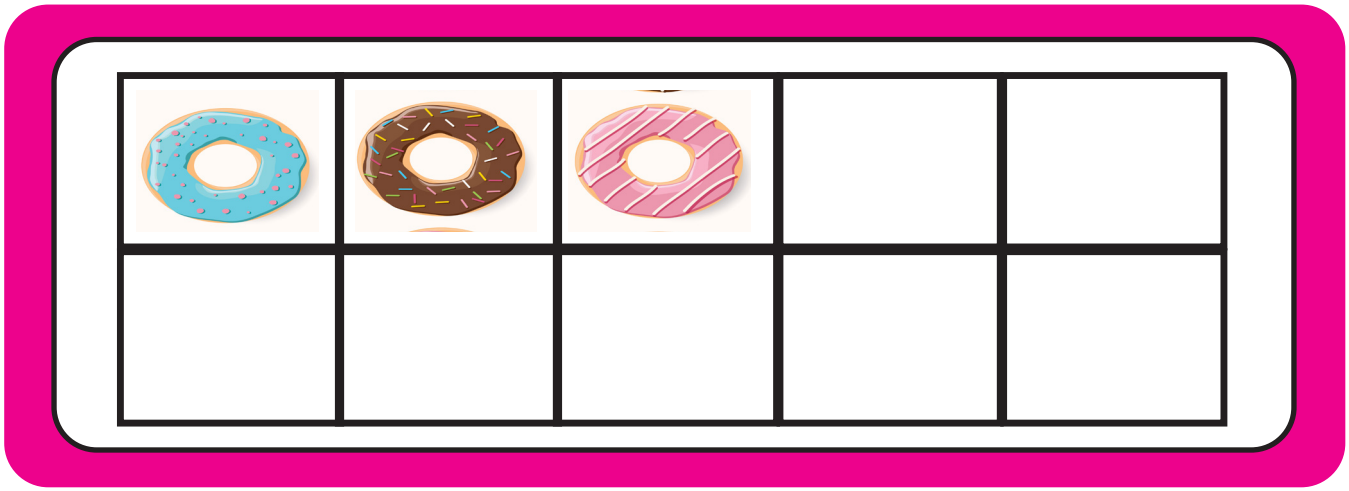

1	0	2

How many more to 4?

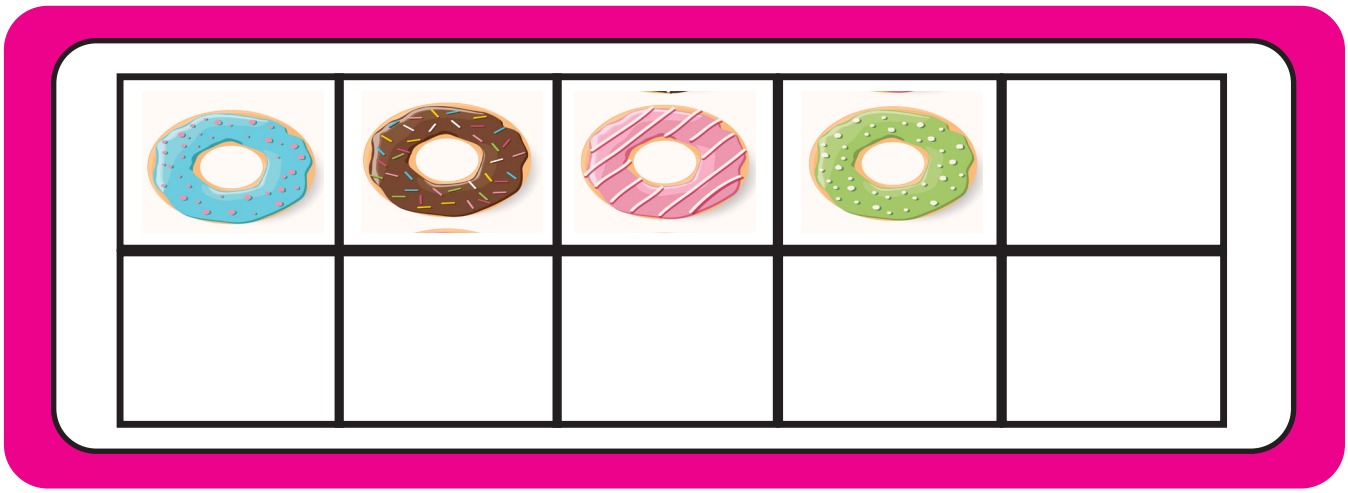

0	4	1

HÖW MANY

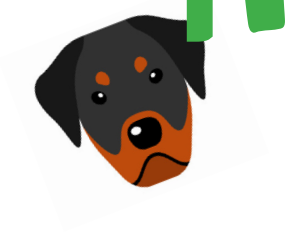

Möre tö

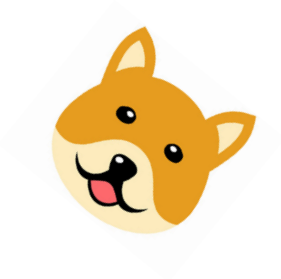

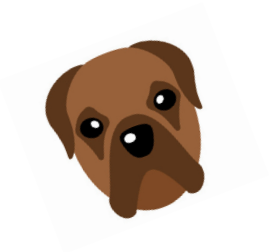

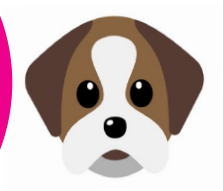

4?

How many more to 4?

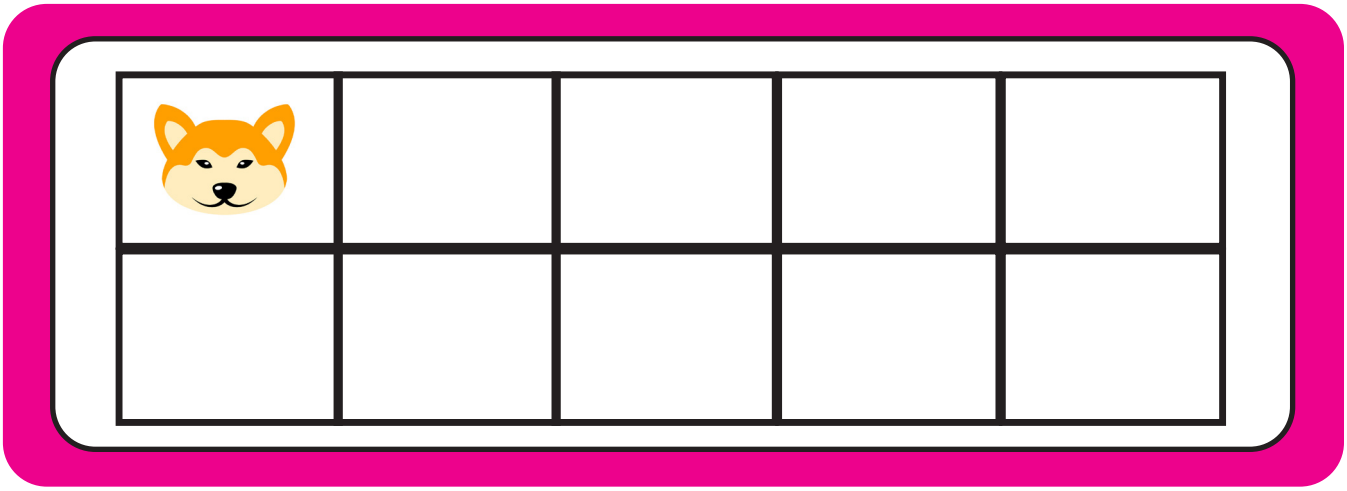

3	4	1

How many more to 4?

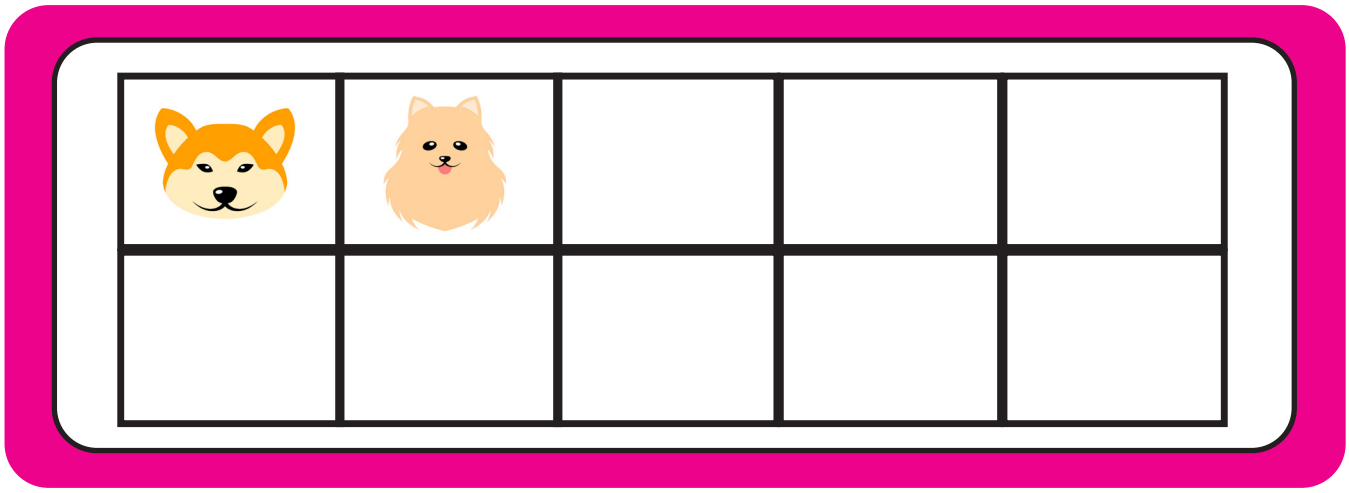

1	0	2

How many more to 4?

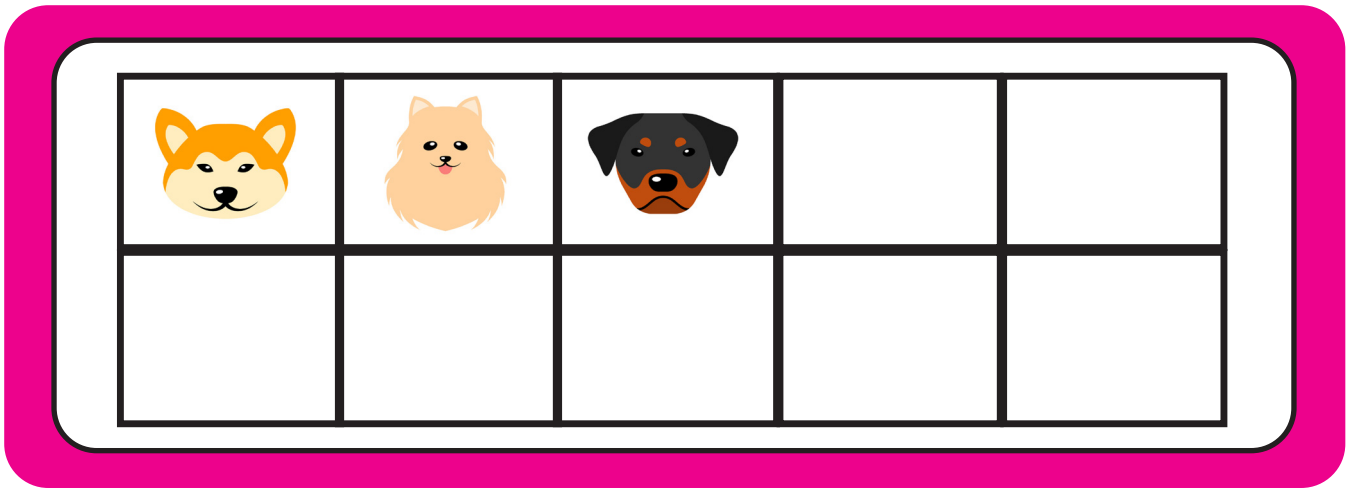

3	0	1

How many more to 4?

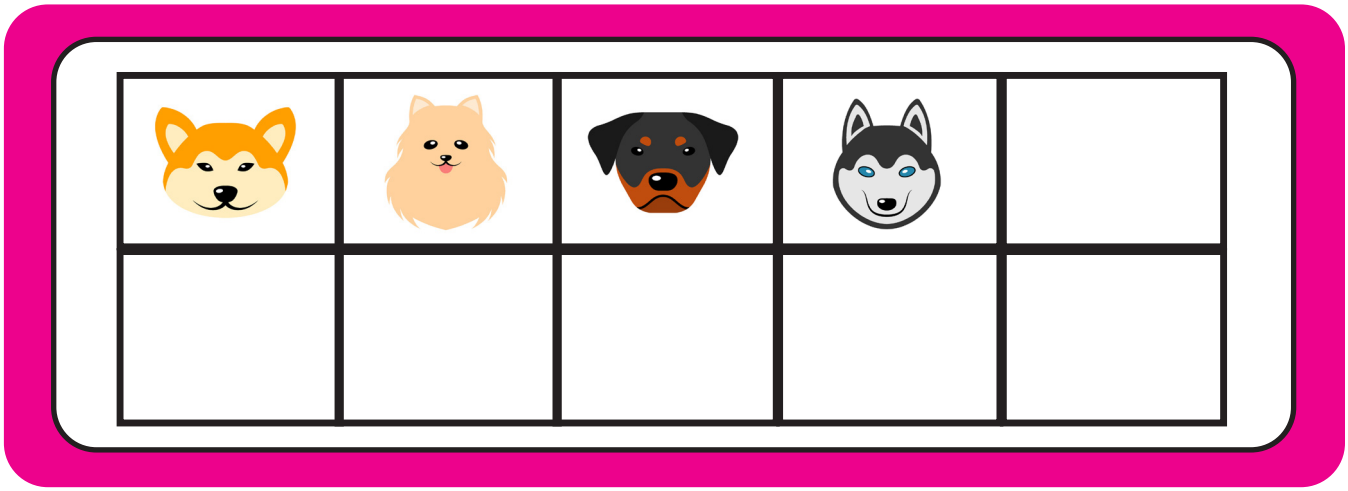

4	3	0

HÖW MANY

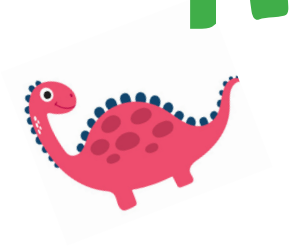

Möre tö

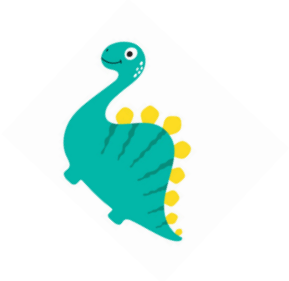

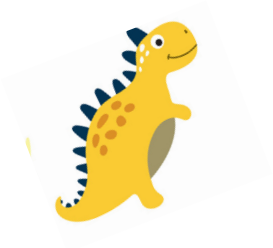

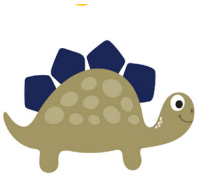

4?

How many more to 4?

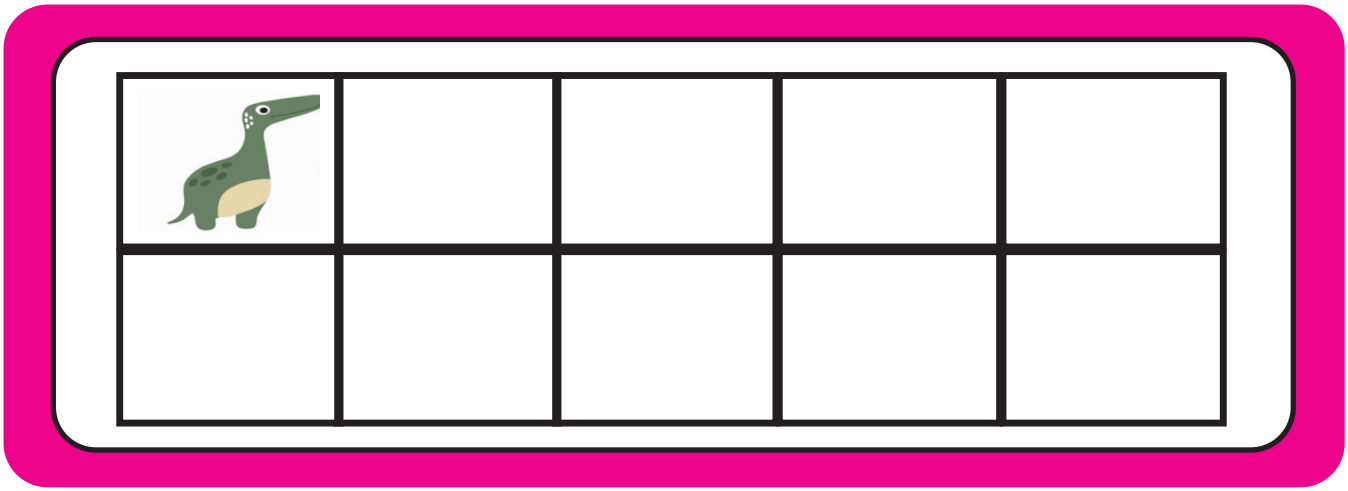

1	0	3

How many more to 4?

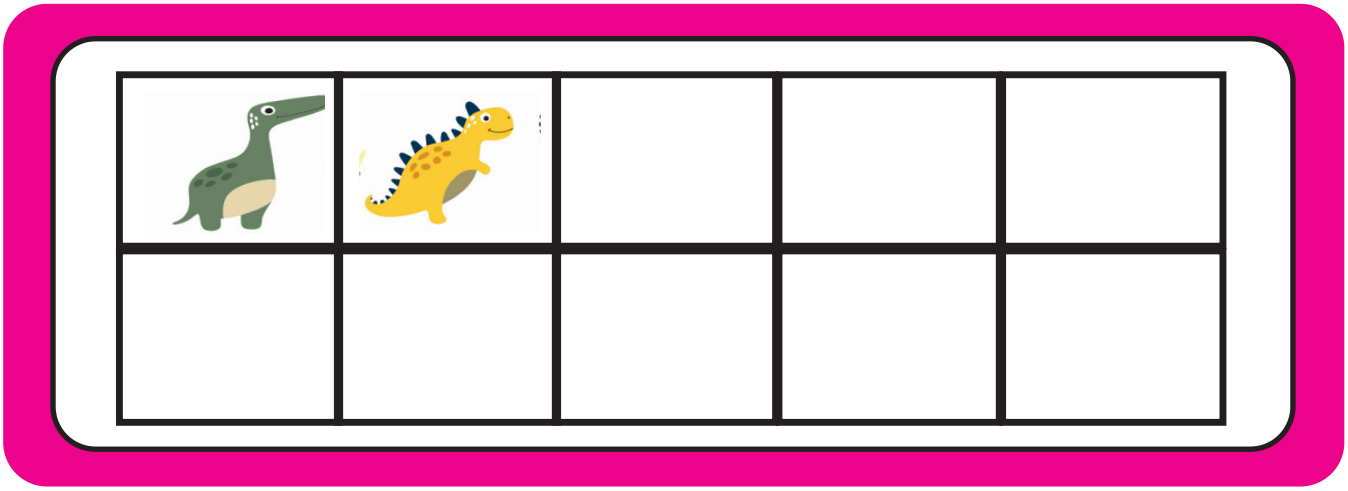

0	1	2

How many more to 4?

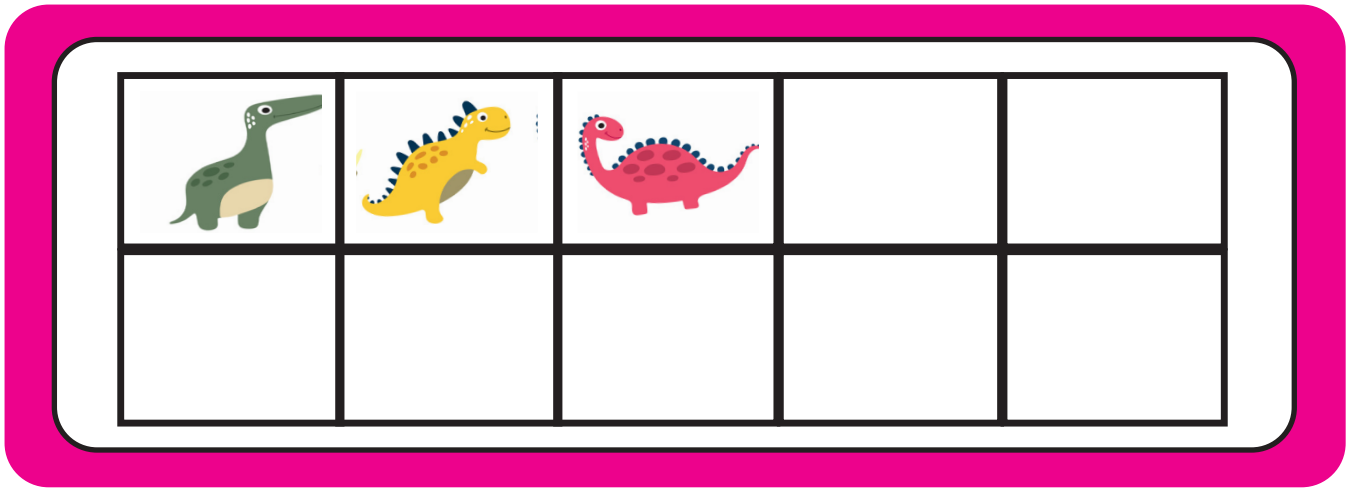

1	4	3

How many more to 4?

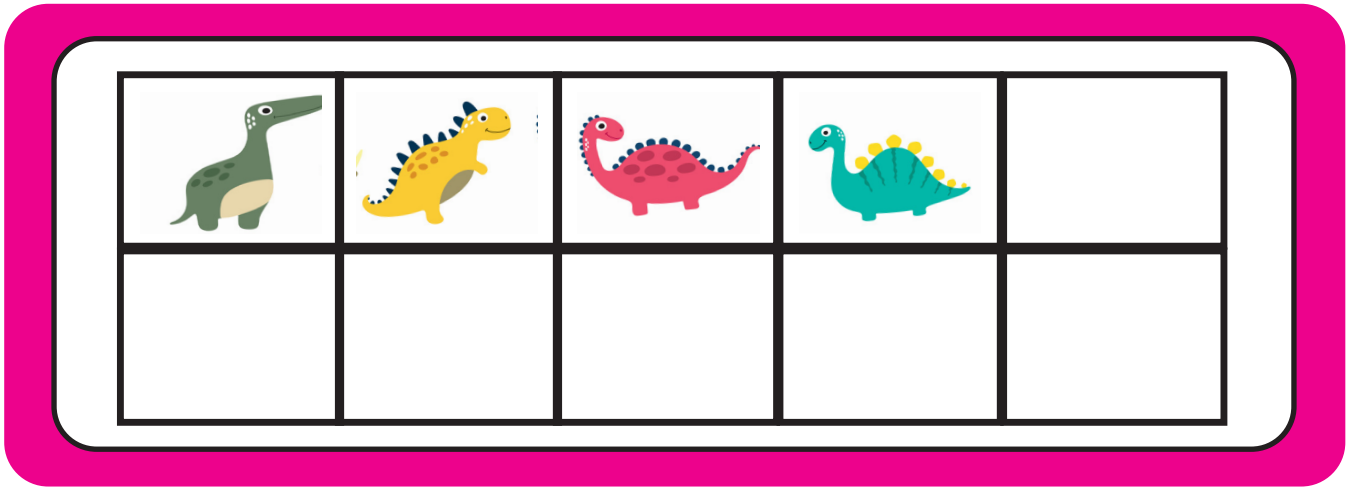

4	0	1

HÖW MANY

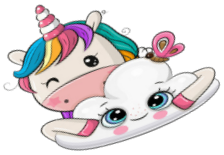

Möre tö

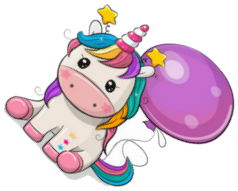

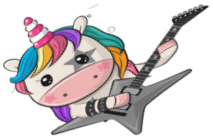

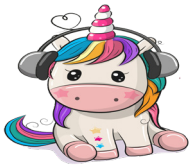

4?

How many more to 4?

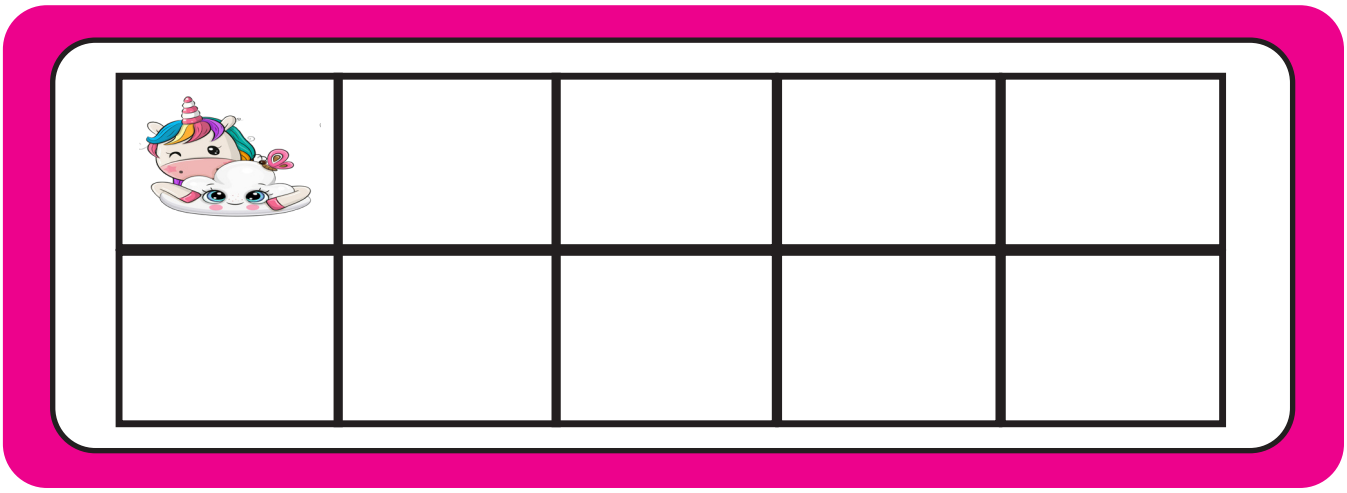

1	4	3

How many more to 4?

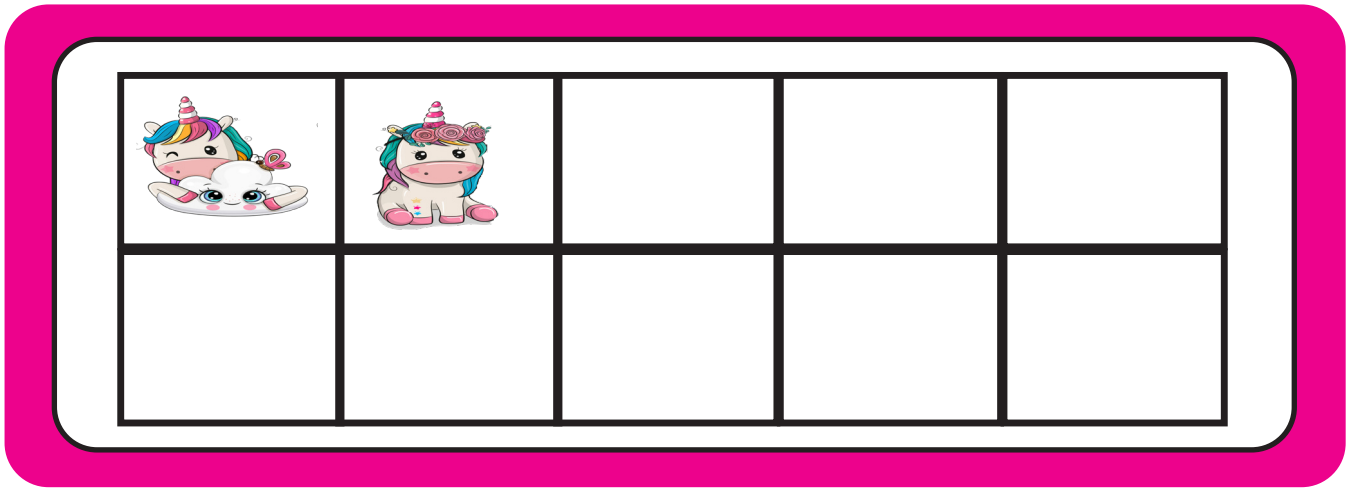

0	3	2

How many more to 4?

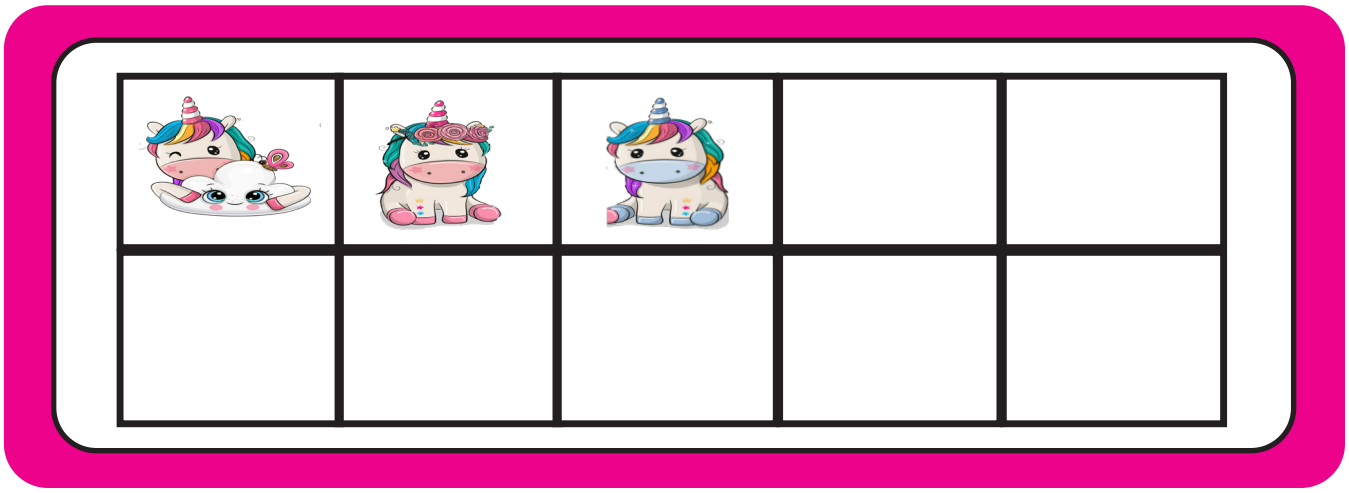

1	0	3

How many more to 4?

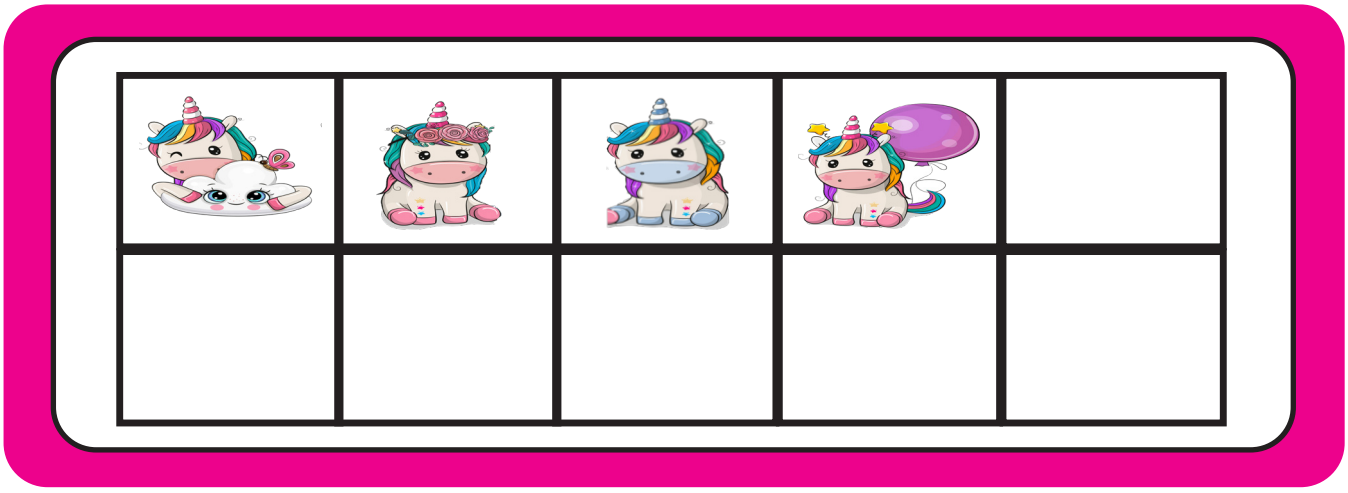

4	0	1

HÖW MANY

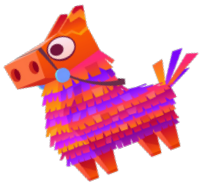

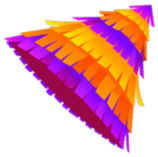

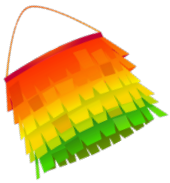

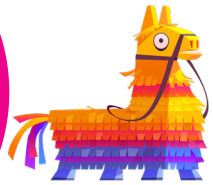

Möre tö

4?

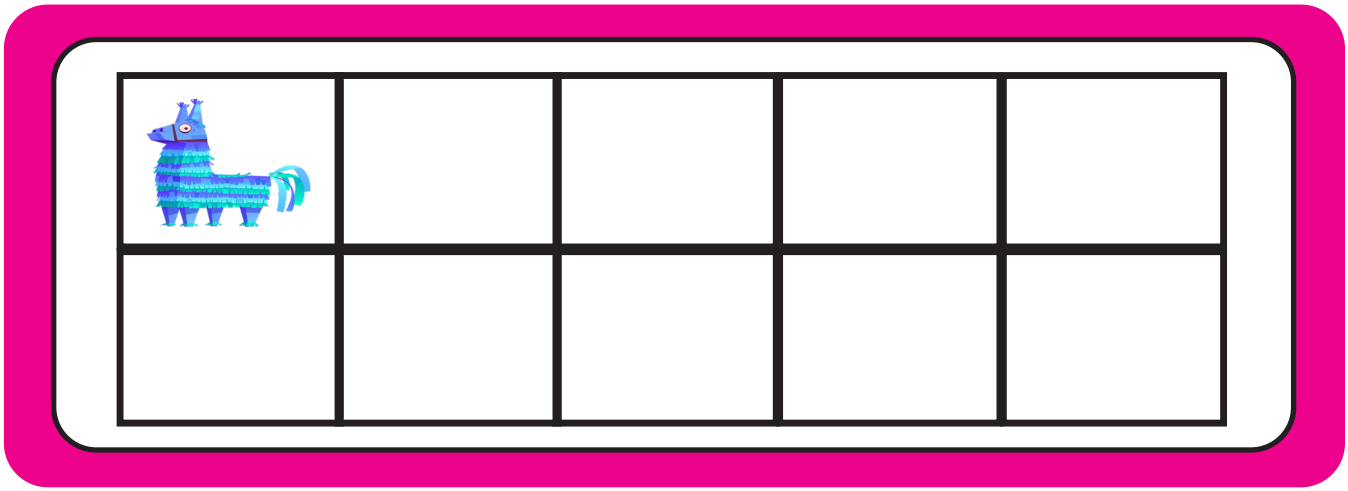

How many more to 4?

1	0	3

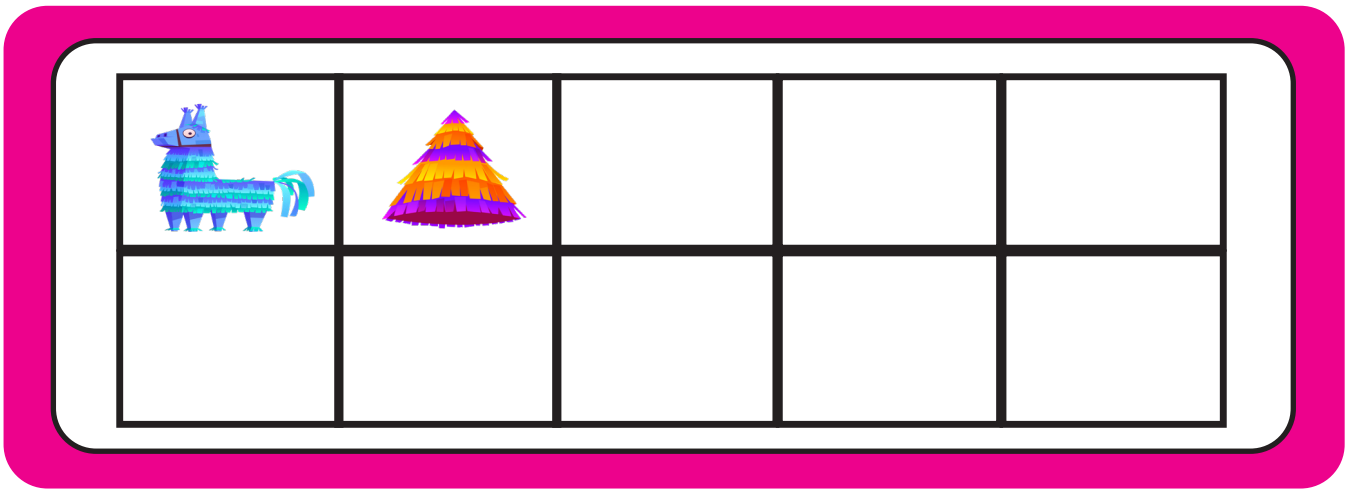

How many more to 4?

0	1	2

How many more to 4?

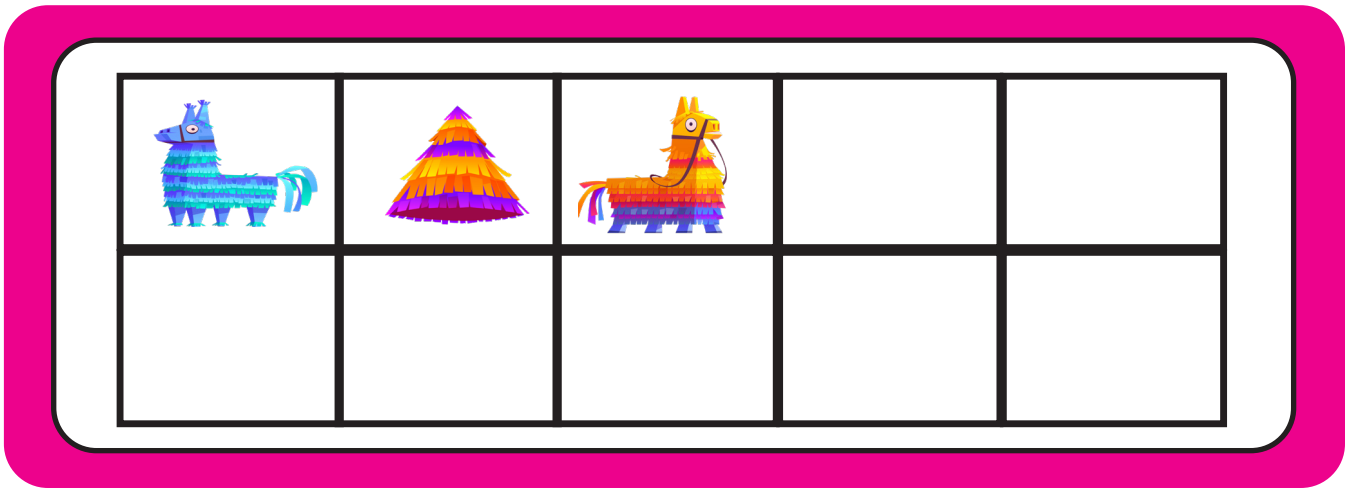

2	1	3

How many more to 4?

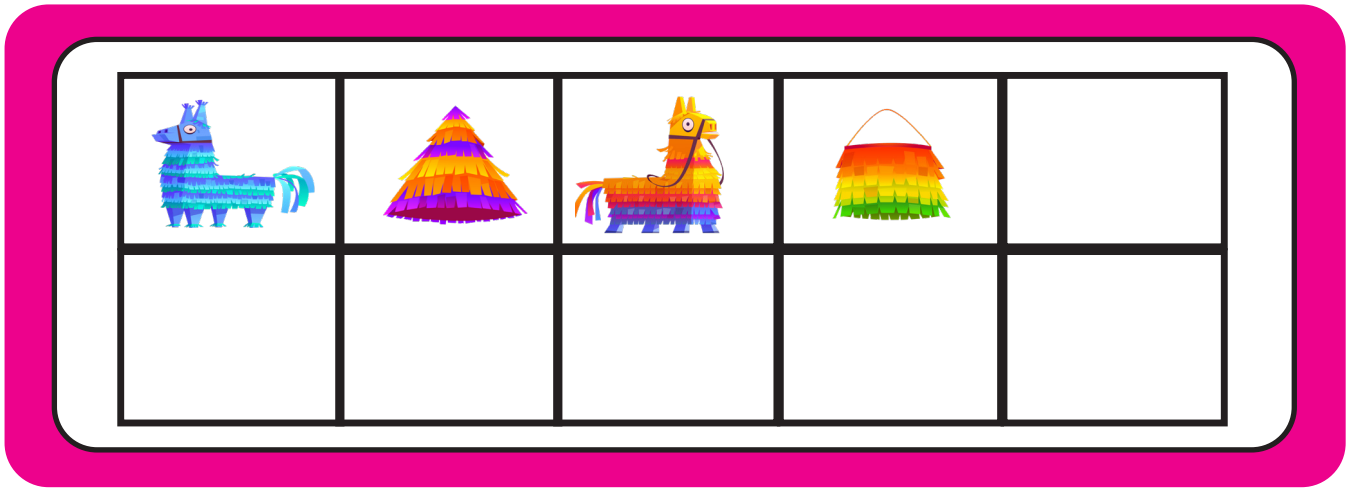

0	1	4