HÖW MANY

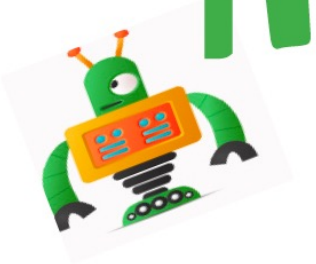

Möre tö

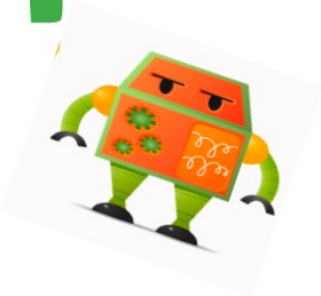

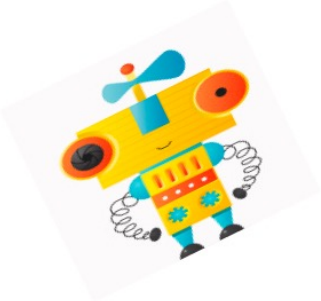

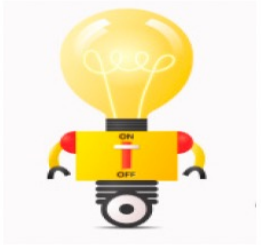

5?

How many more to 5?

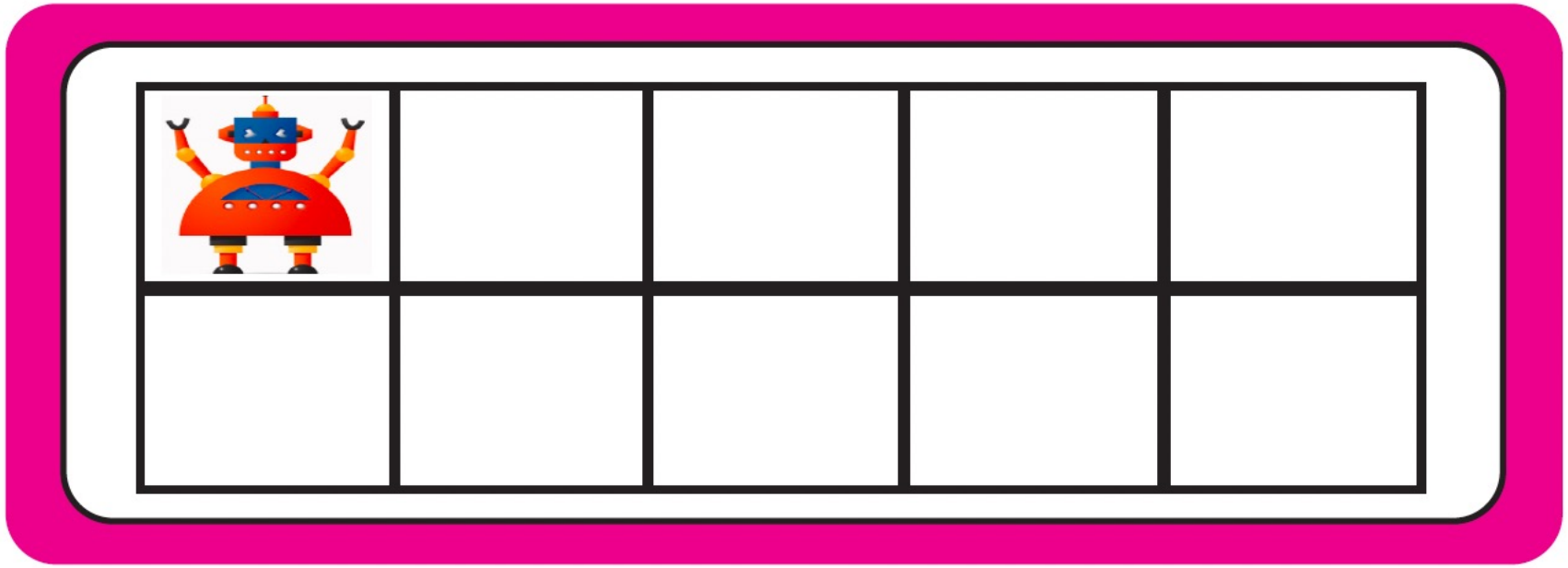

4

How many more to 5?

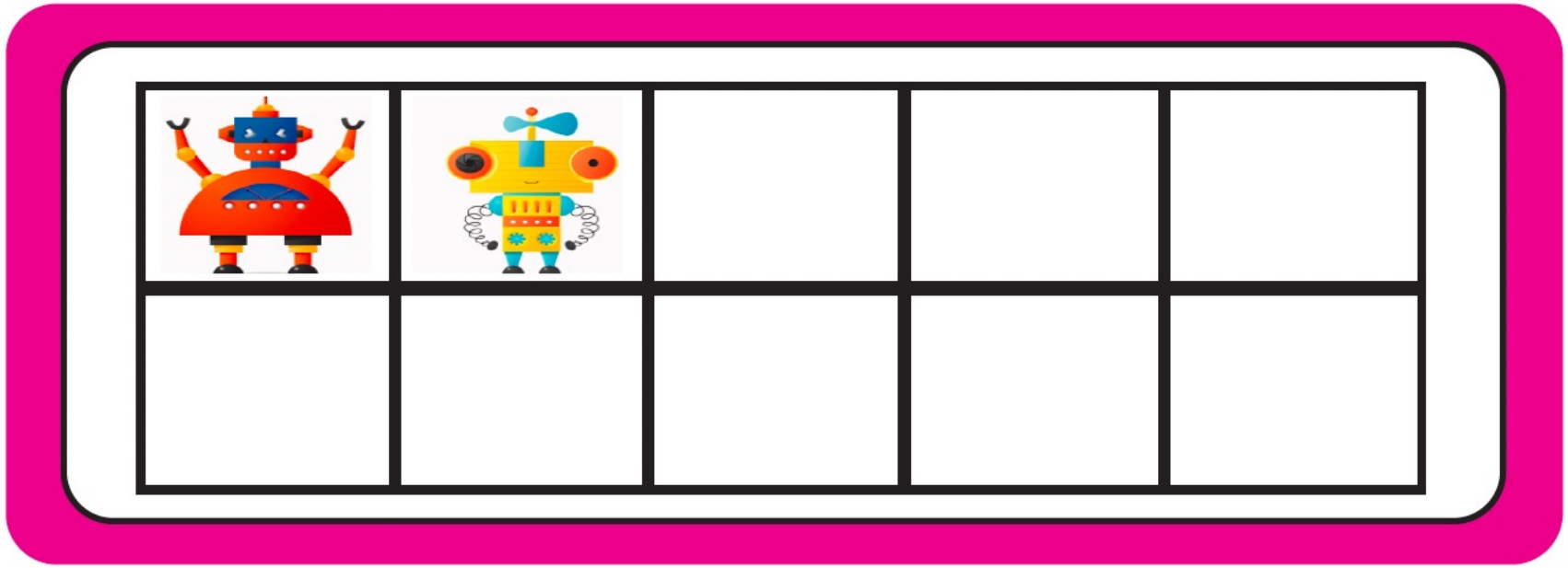

3

How many more to 5?

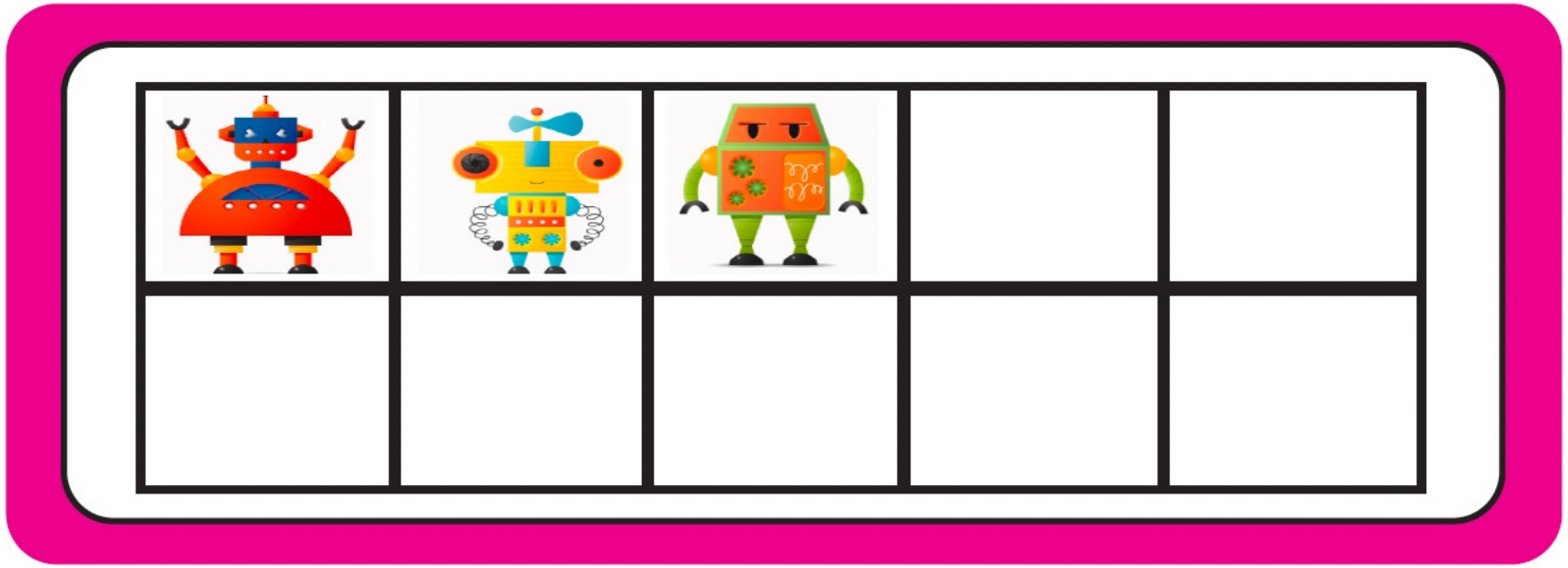

2

How many more to 5?

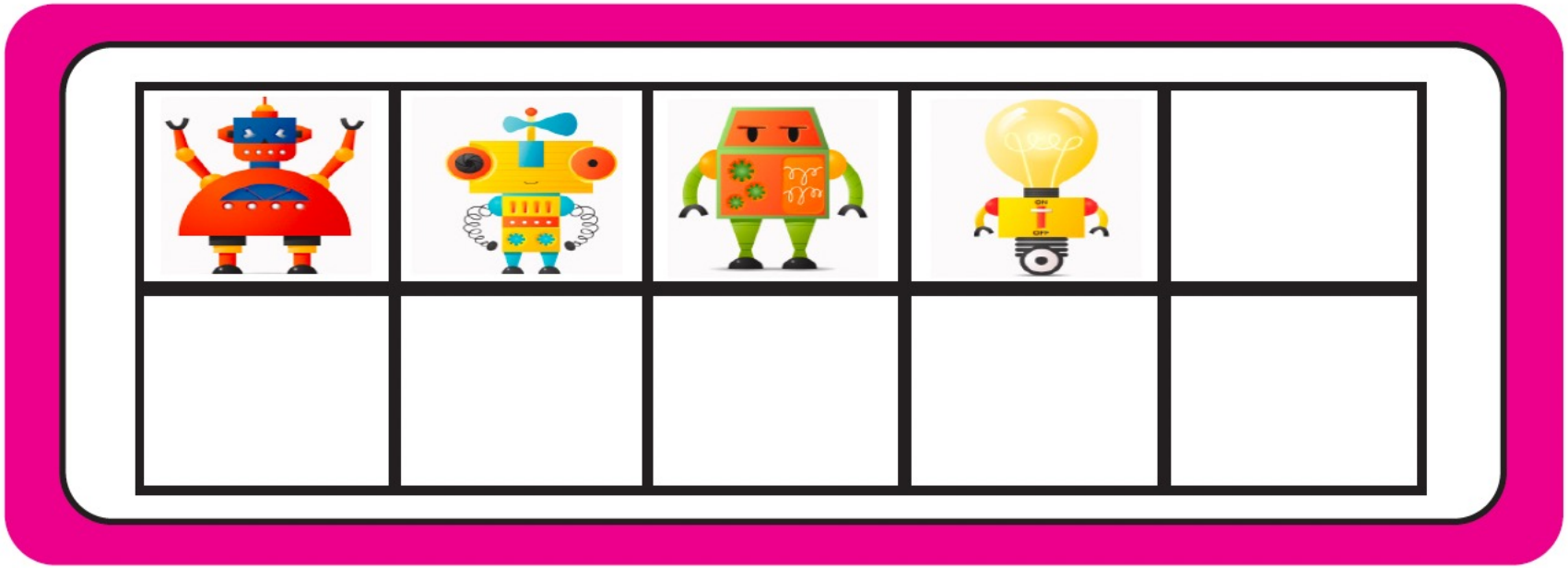

1

How many more to 5?

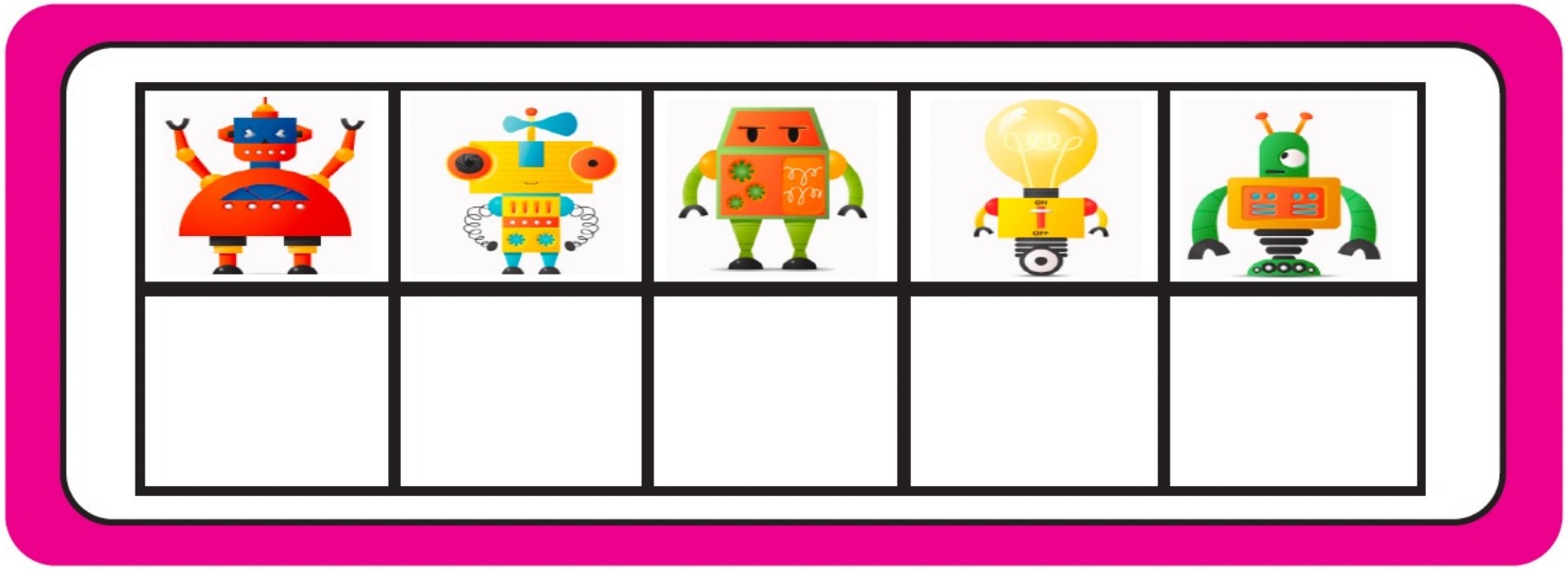

0

HÖW MANY

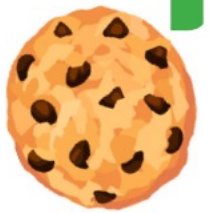

Möre tö

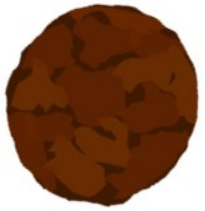

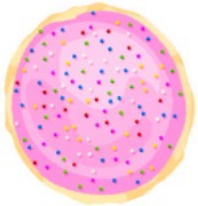

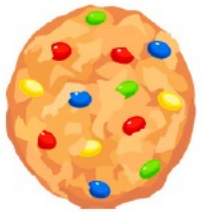

5?

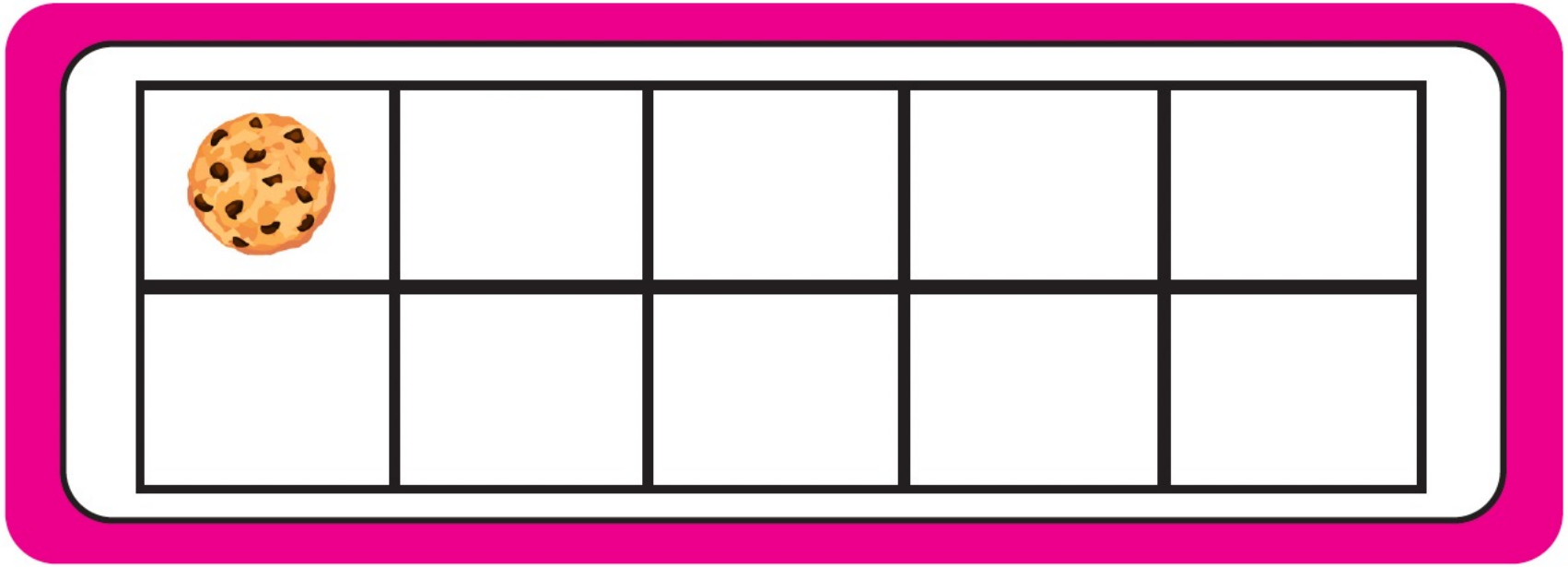

How many more to 5?

4

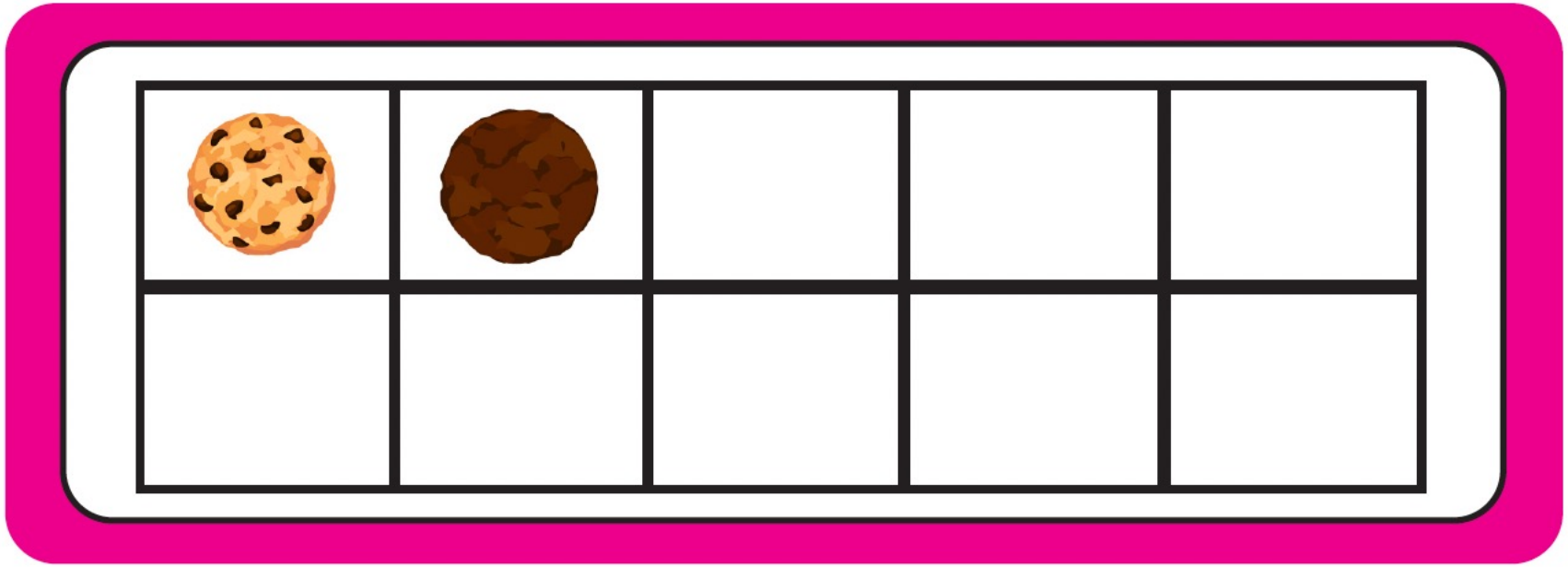

How many more to 5?

3

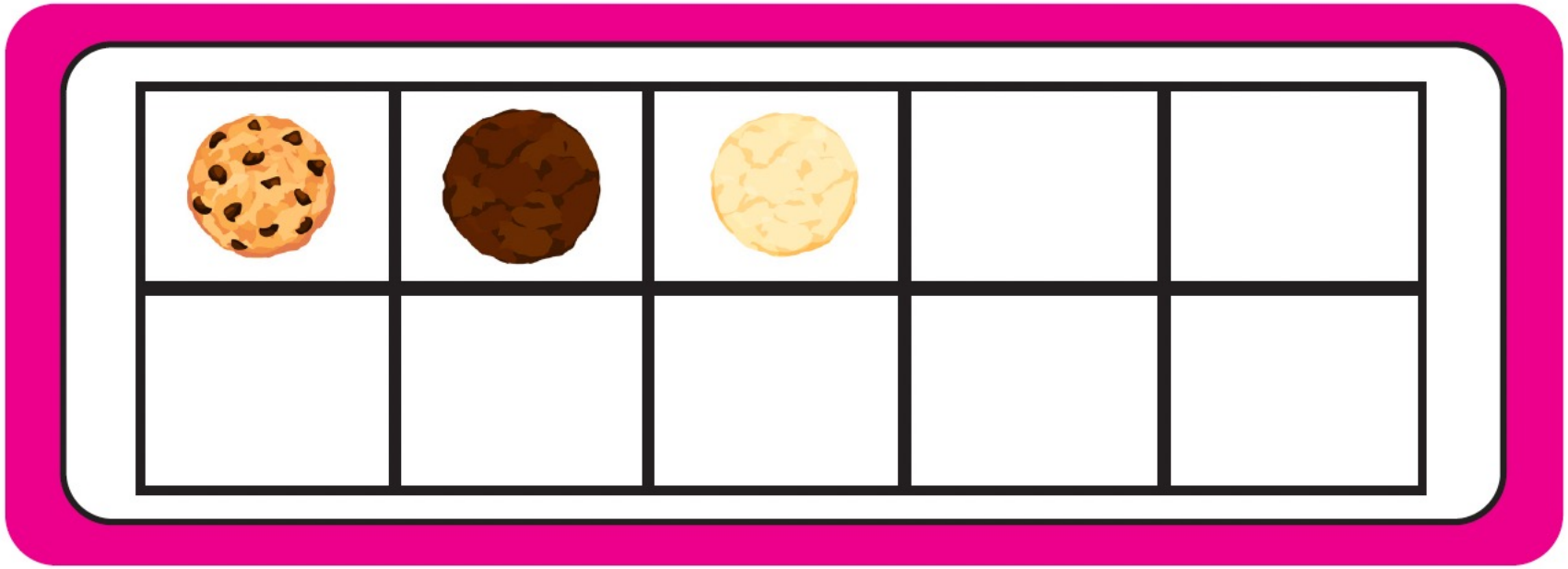

How many more to 5?

2

How many more to 5?

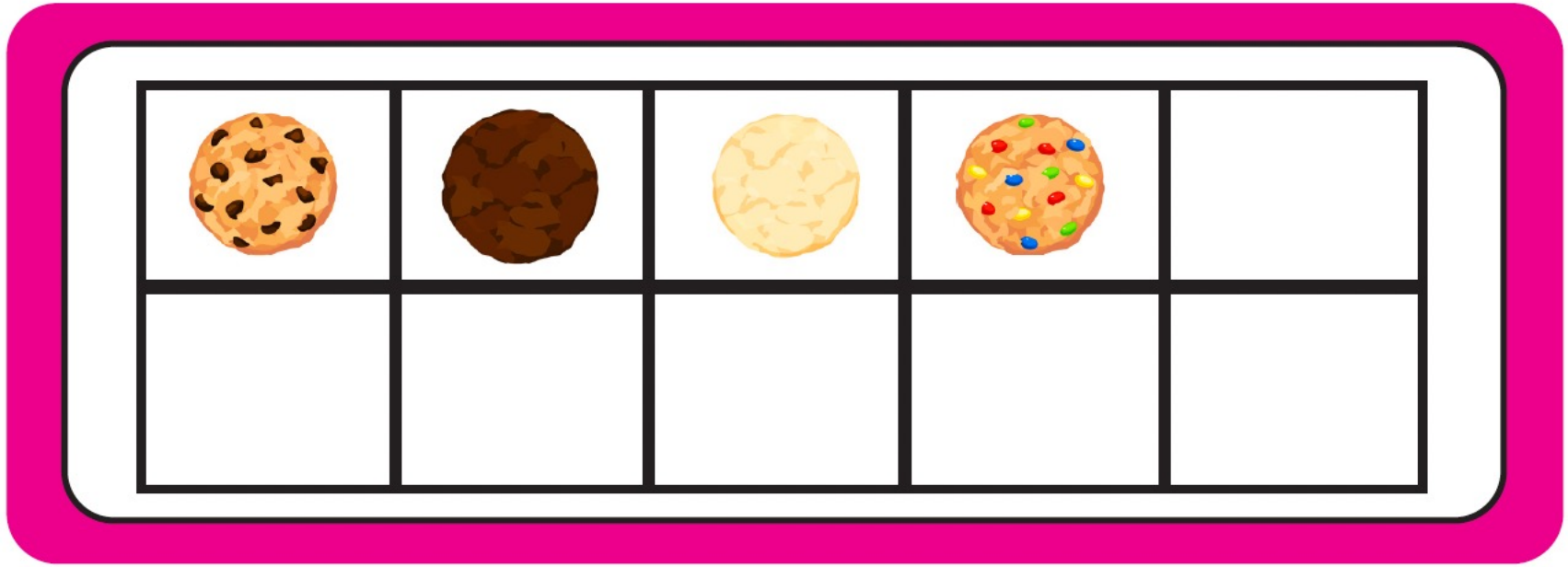

1

How many more to 5?

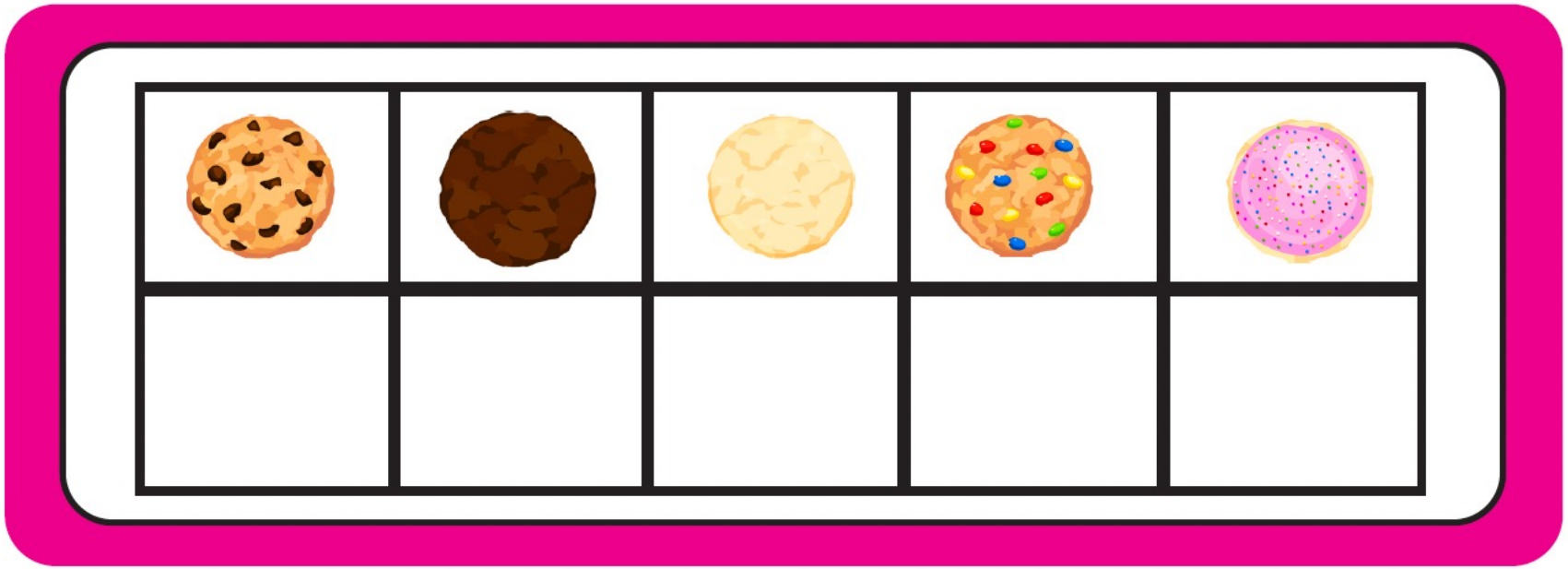

0

HÖW MANY

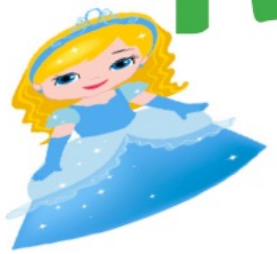

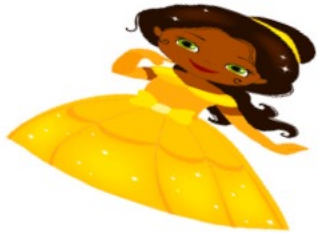

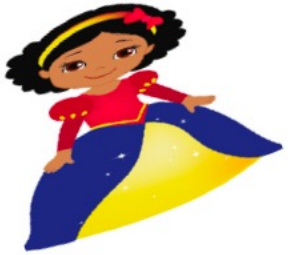

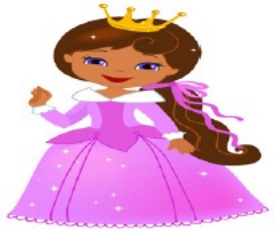

Möre tö

5?

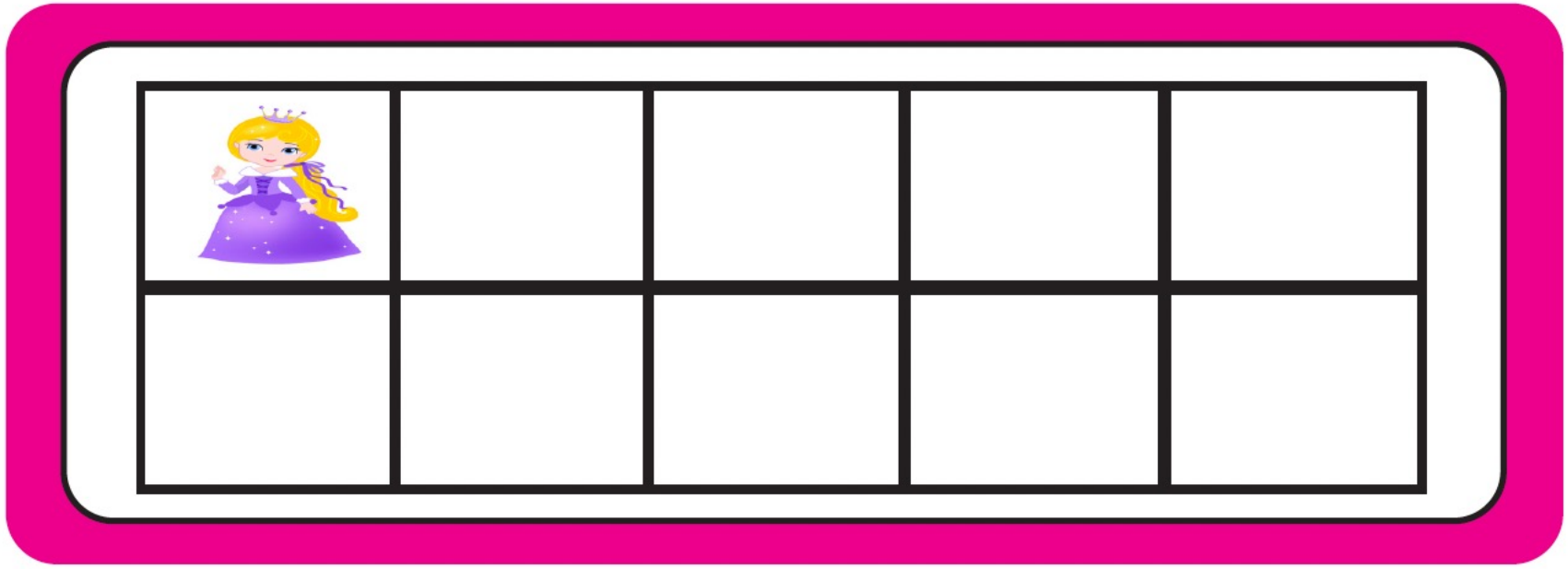

How many more to 5?

4

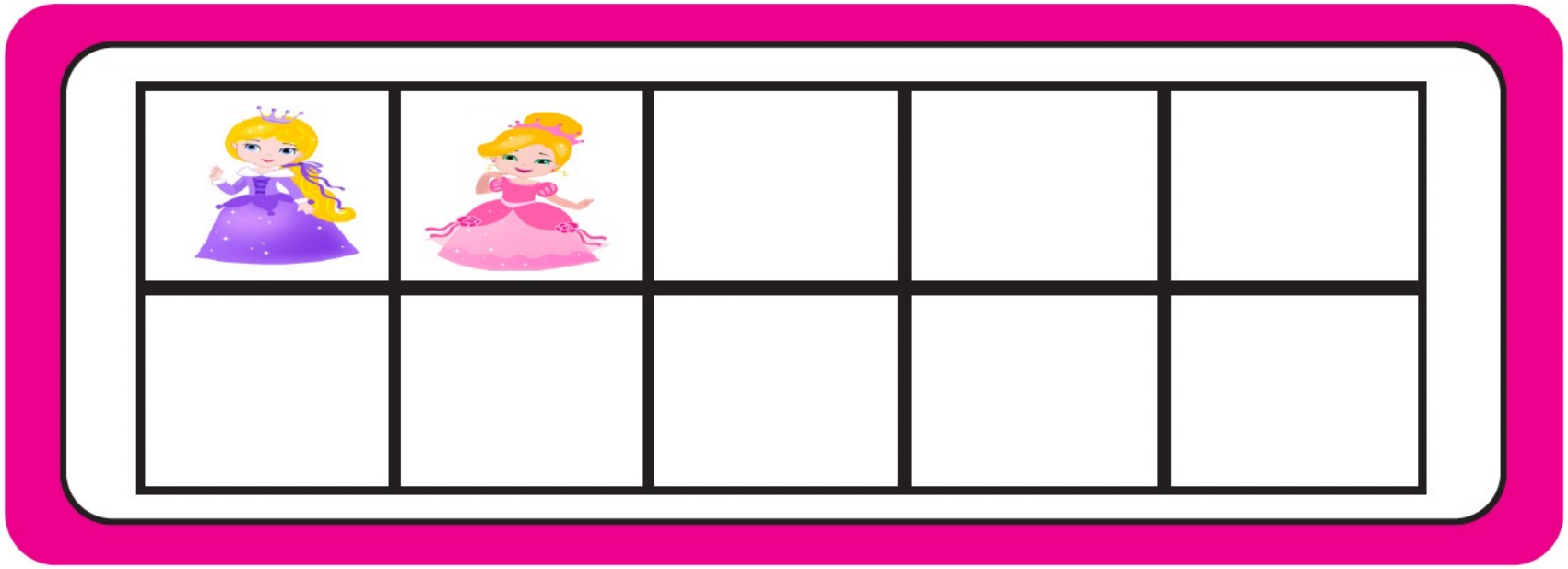

How many more to 5 ?

3

How many more to 5?

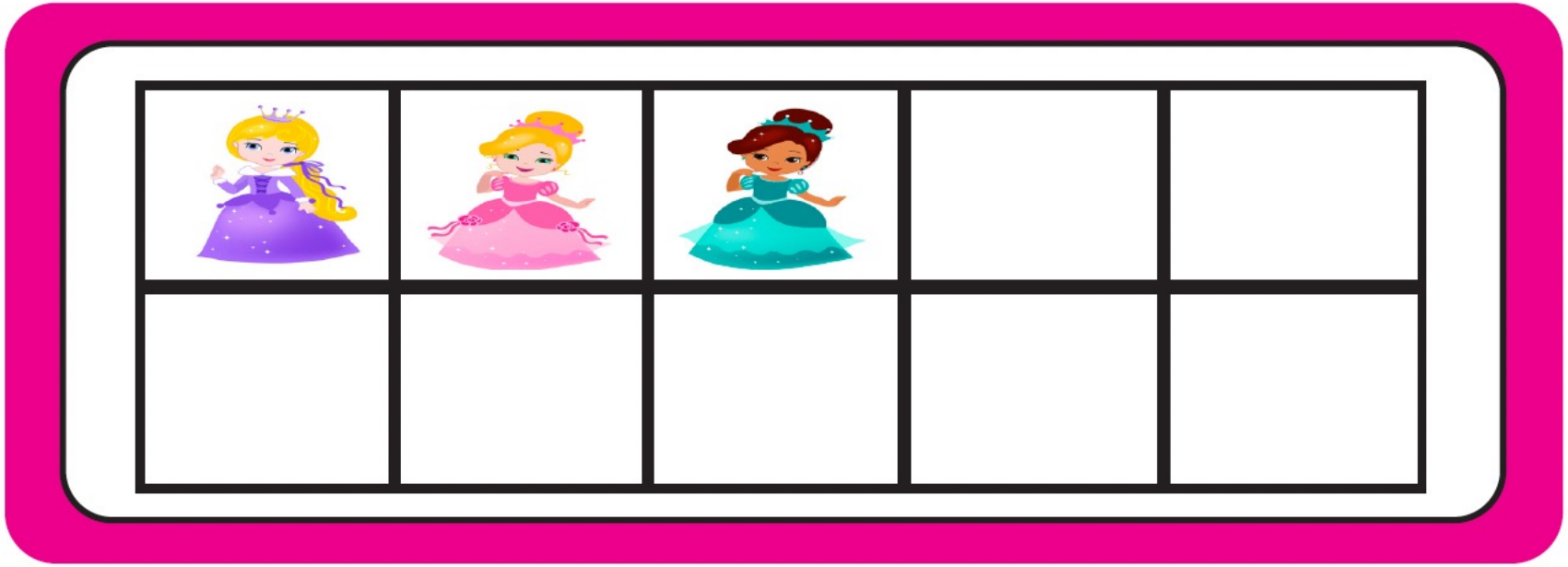

2

How many more to 5?

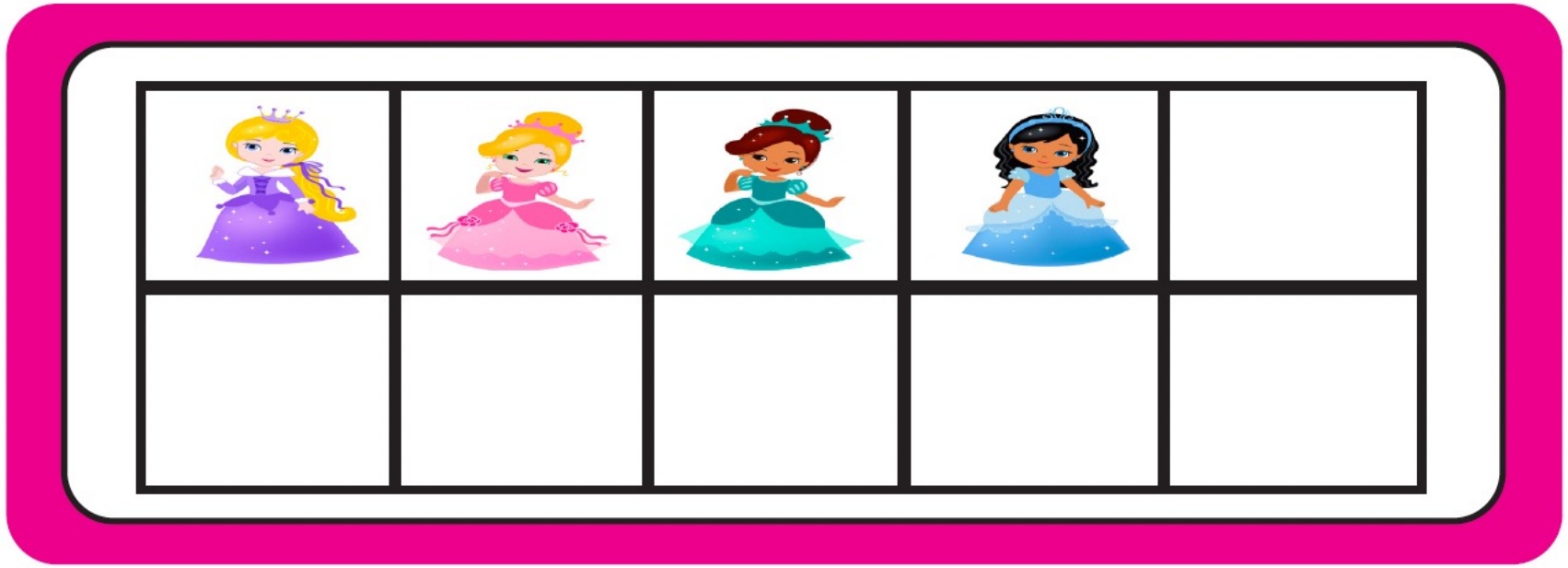

1

How many more to 5?

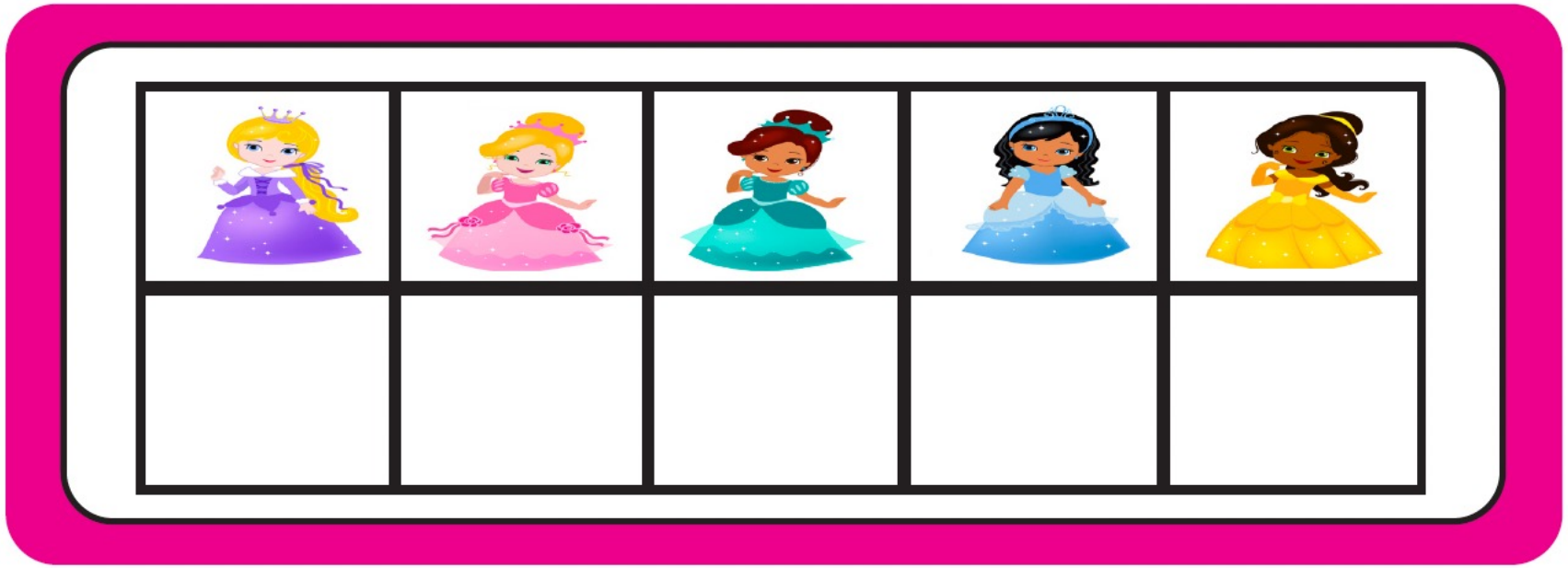

0

HÖW MANY

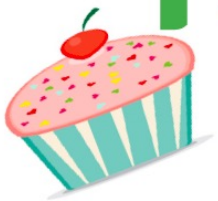

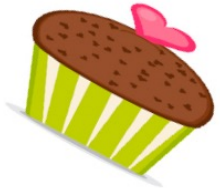

Möre tö

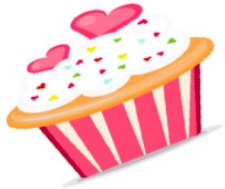

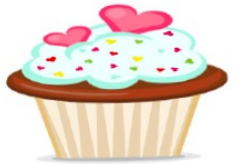

5?

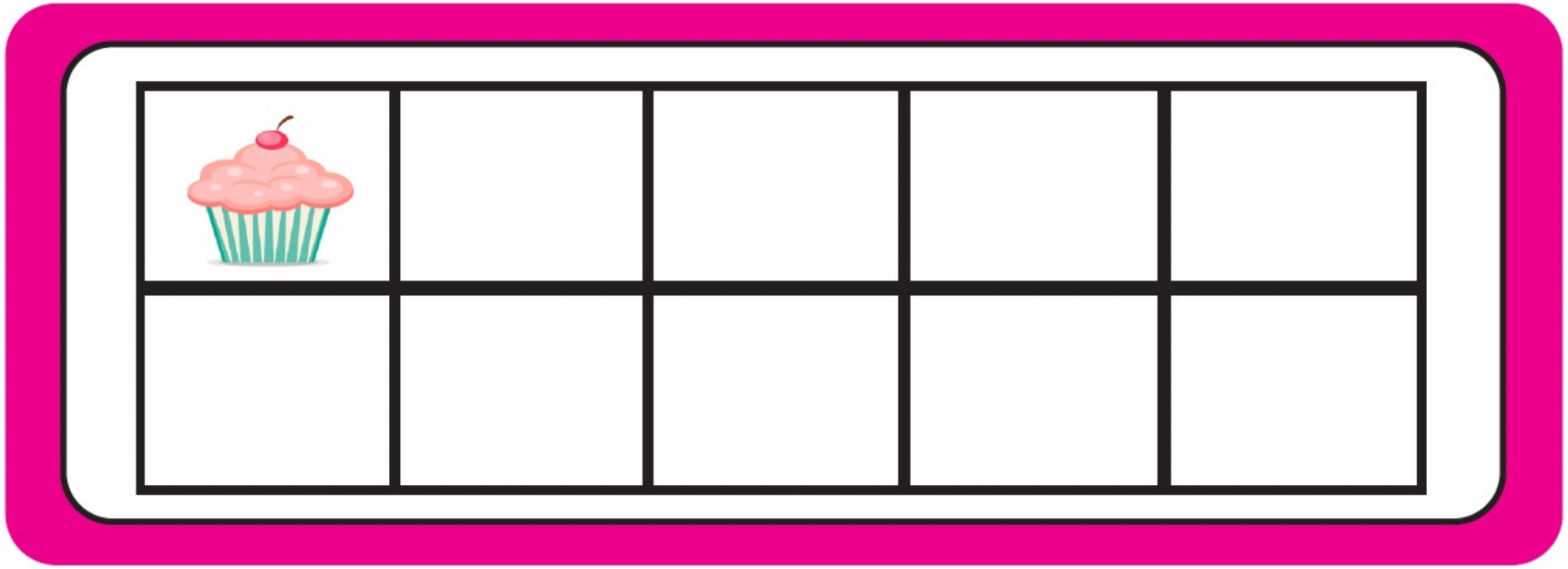

How many more to 5?

4

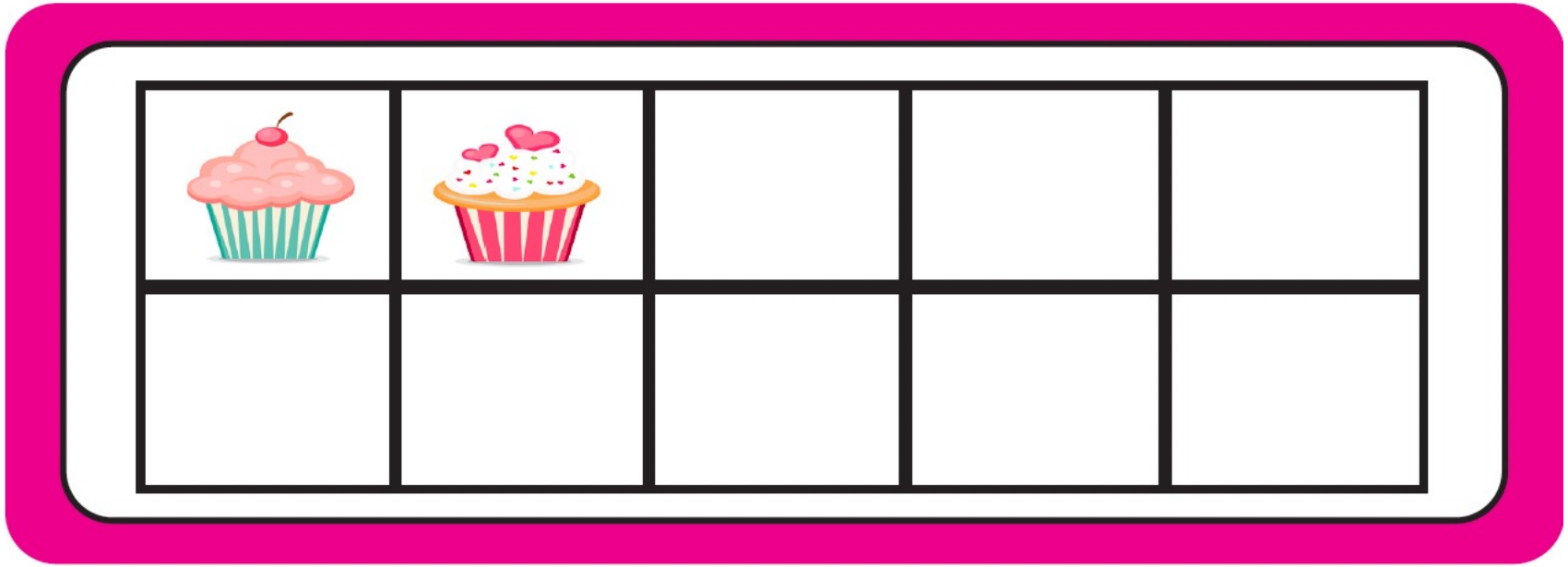

How many more to 5?

3

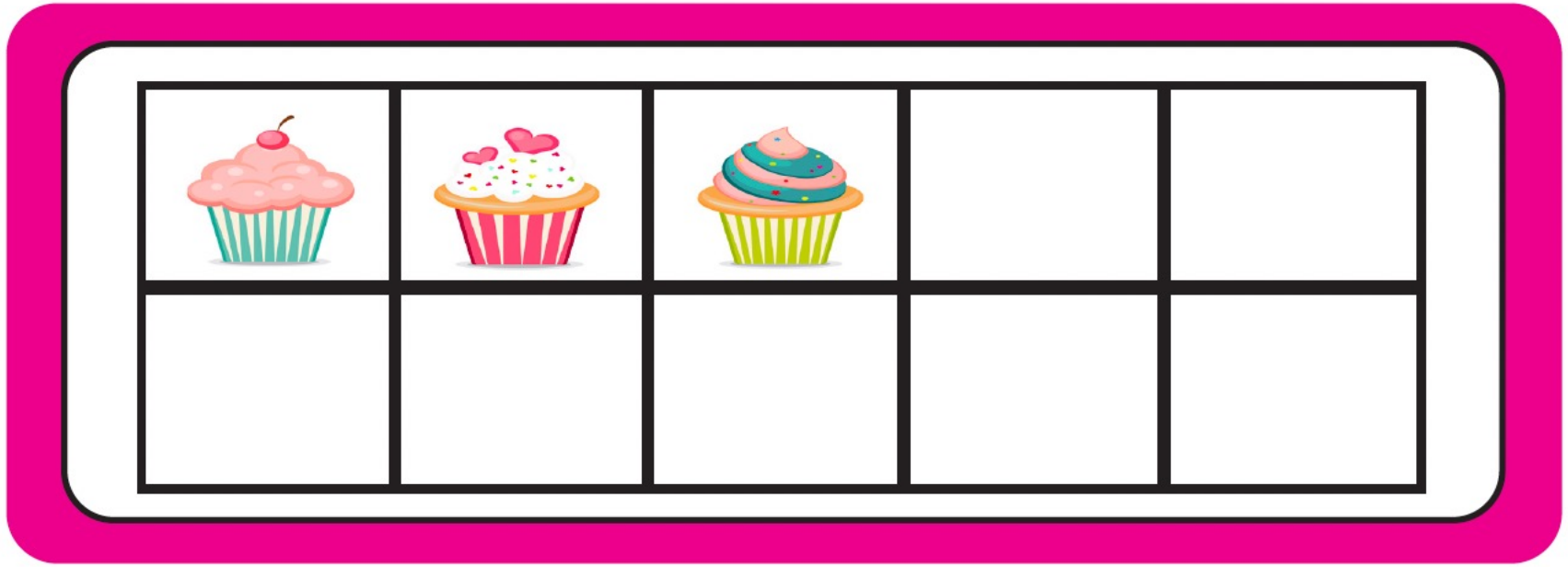

How many more to 5?

2

How many more to 5?

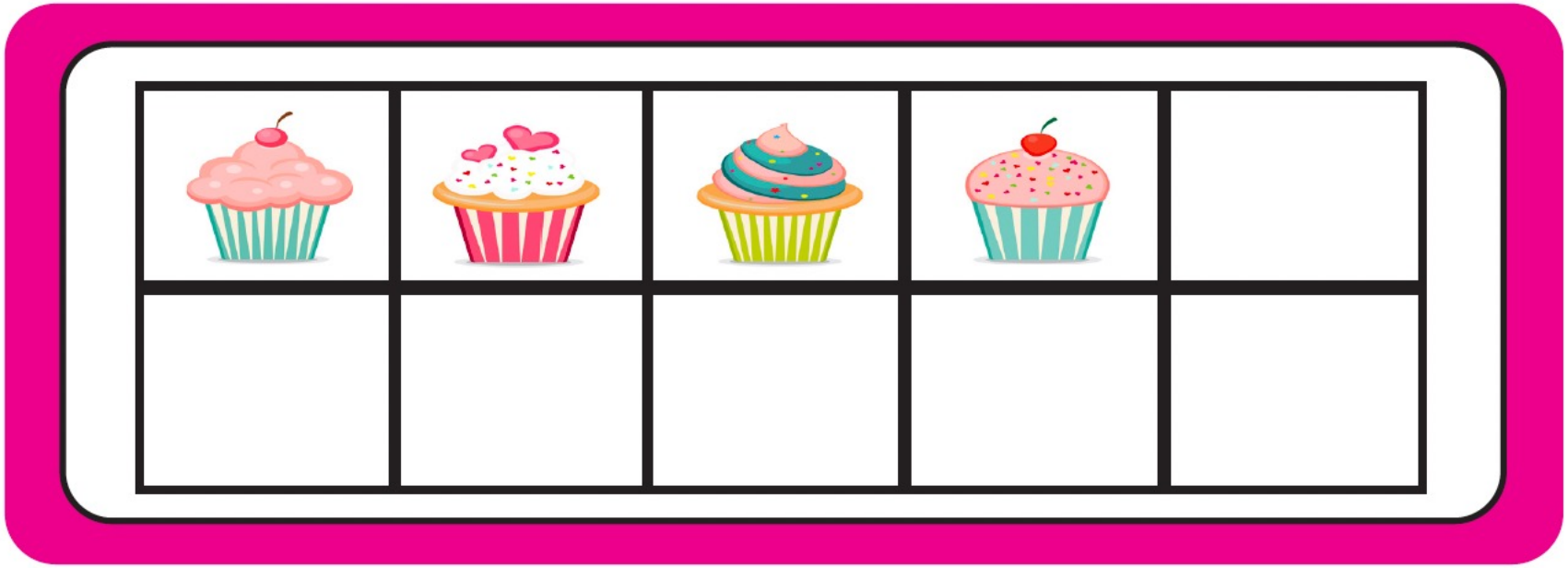

1

How many more to 5?

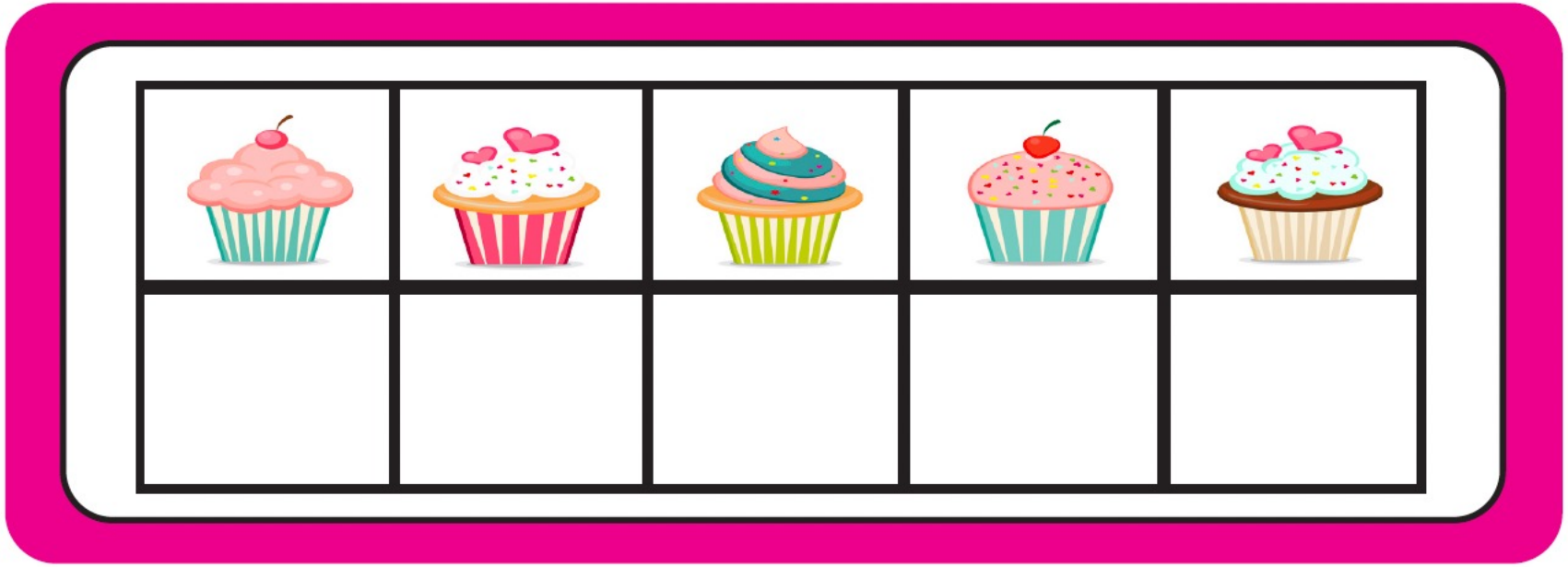

0

HÖW MANY

Möre tö

5?

How many more to 5?

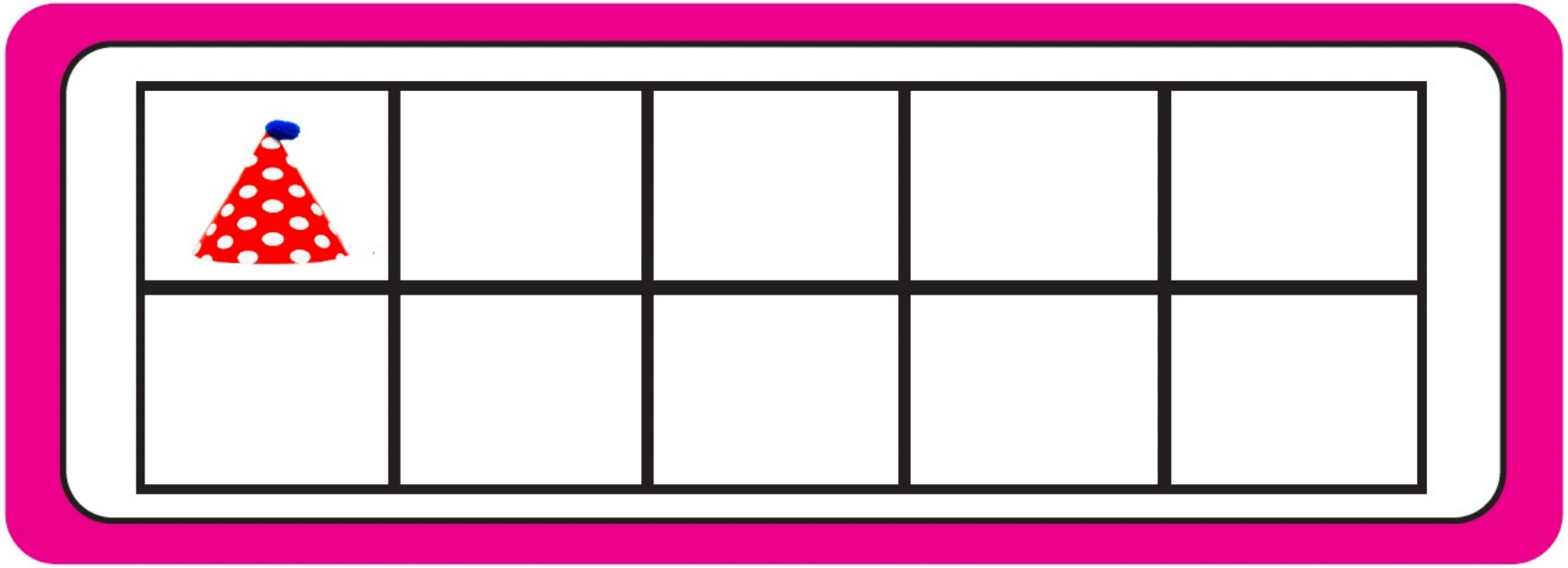

4

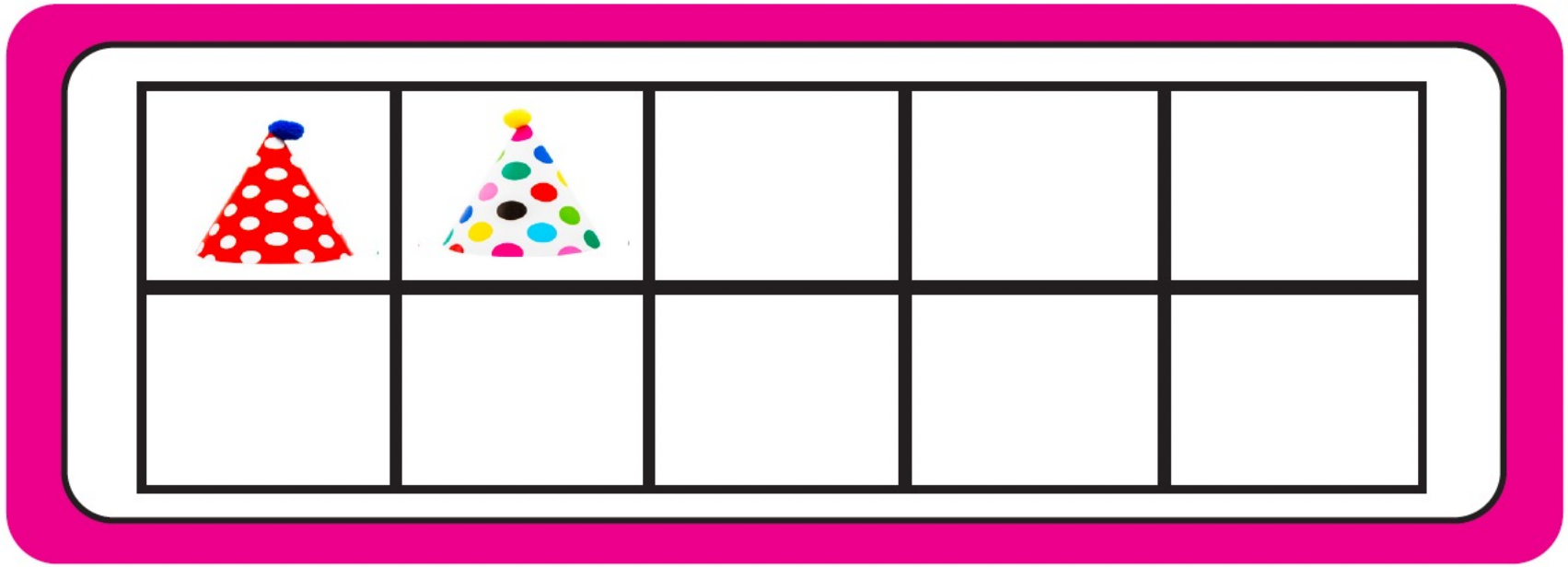

How many more to 5?

3

How many more to 5?

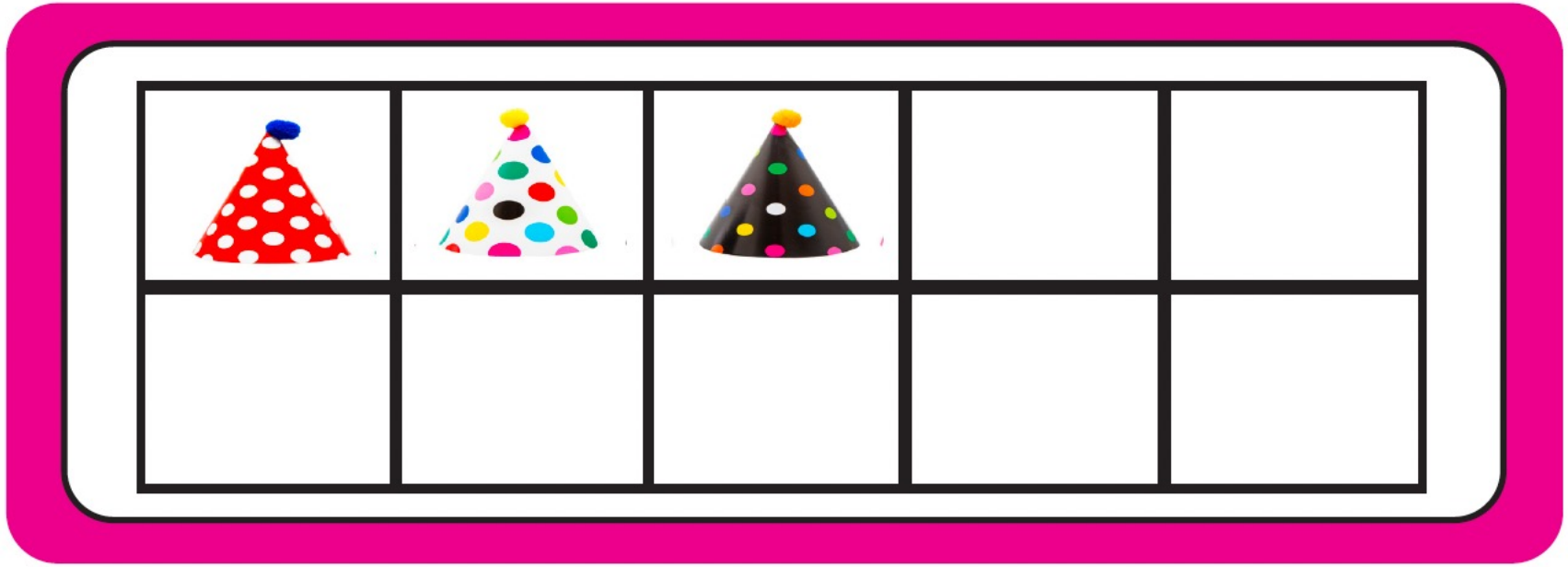

2

How many more to 5?

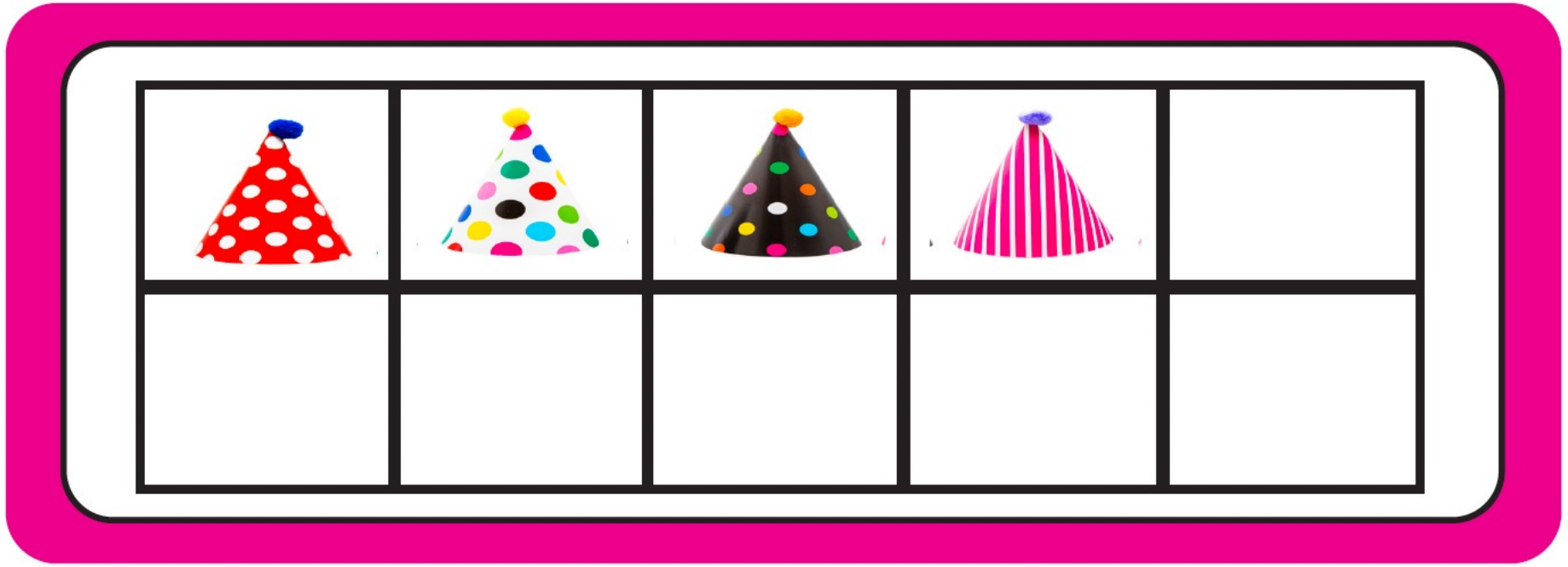

1

How many more to 5?

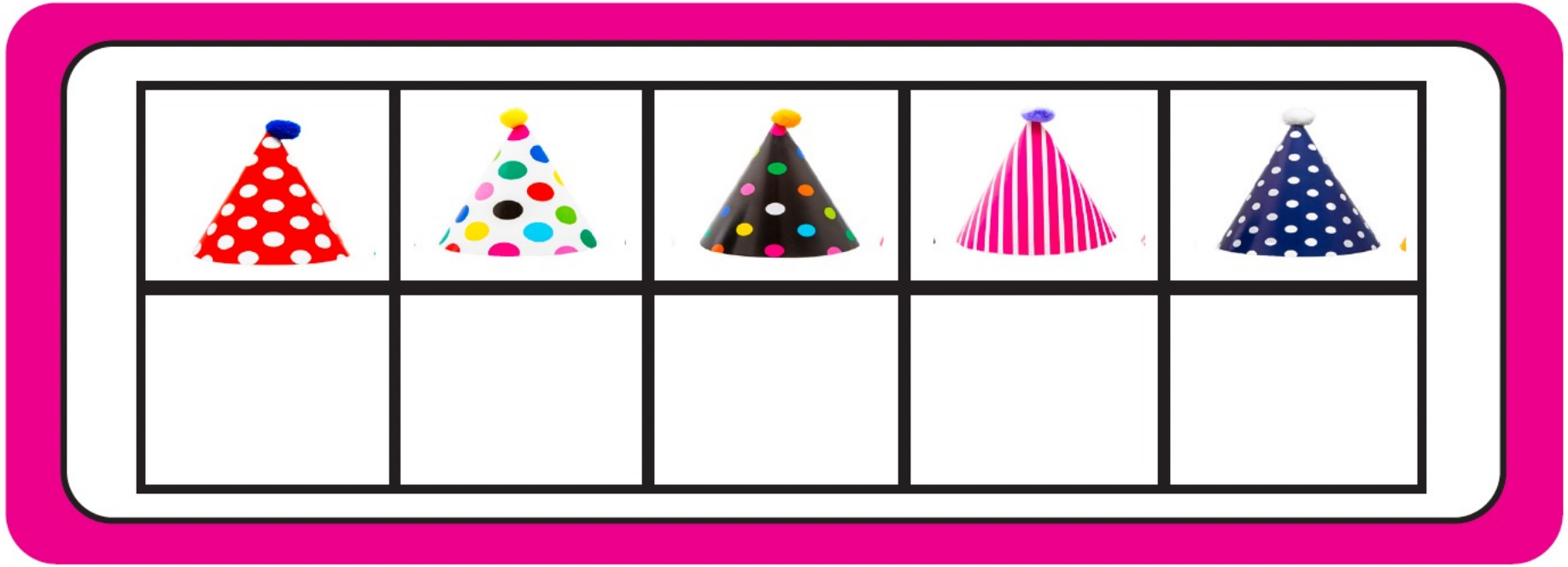

0

HÖW MANY

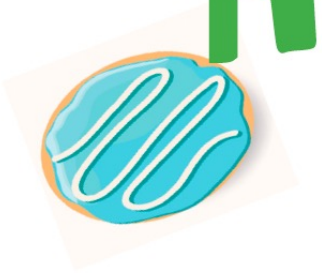

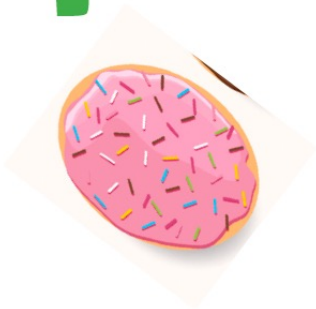

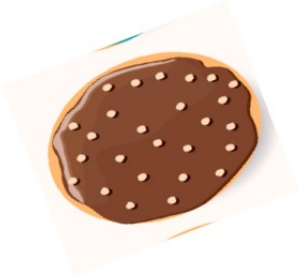

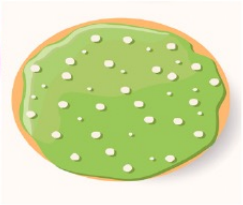

Möre tö

5?

How many more to 5?

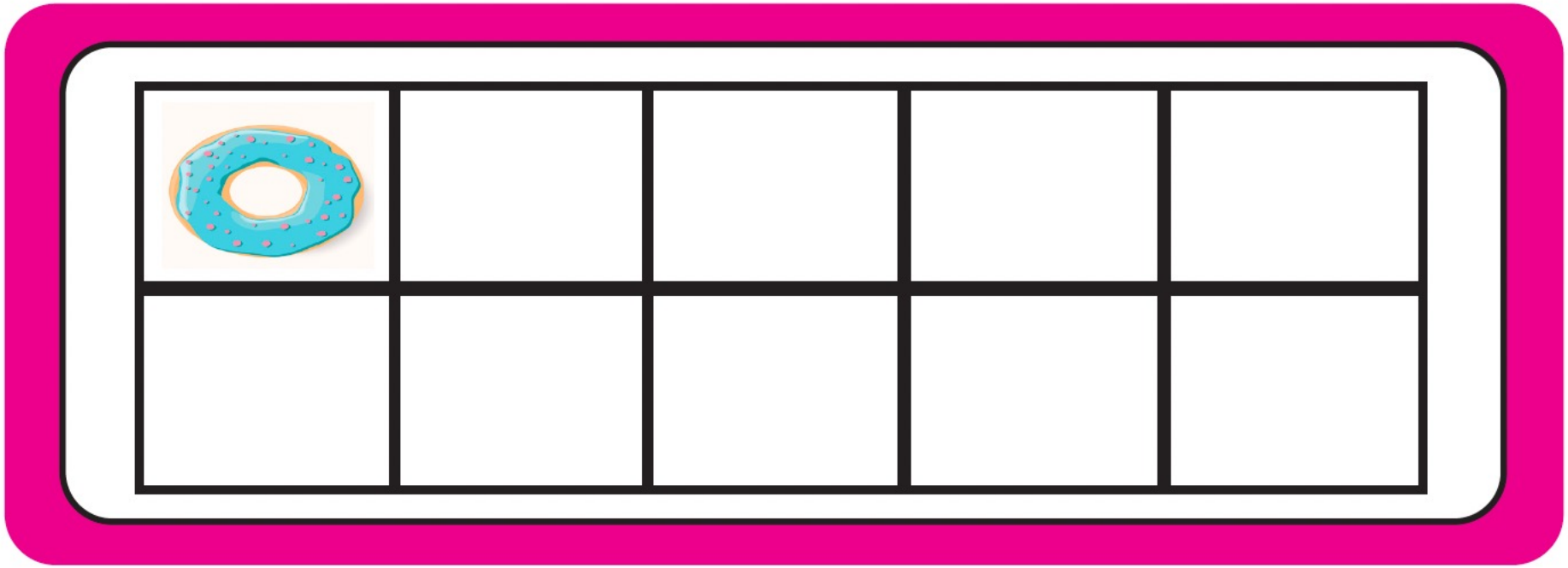

4

How many more to 5?

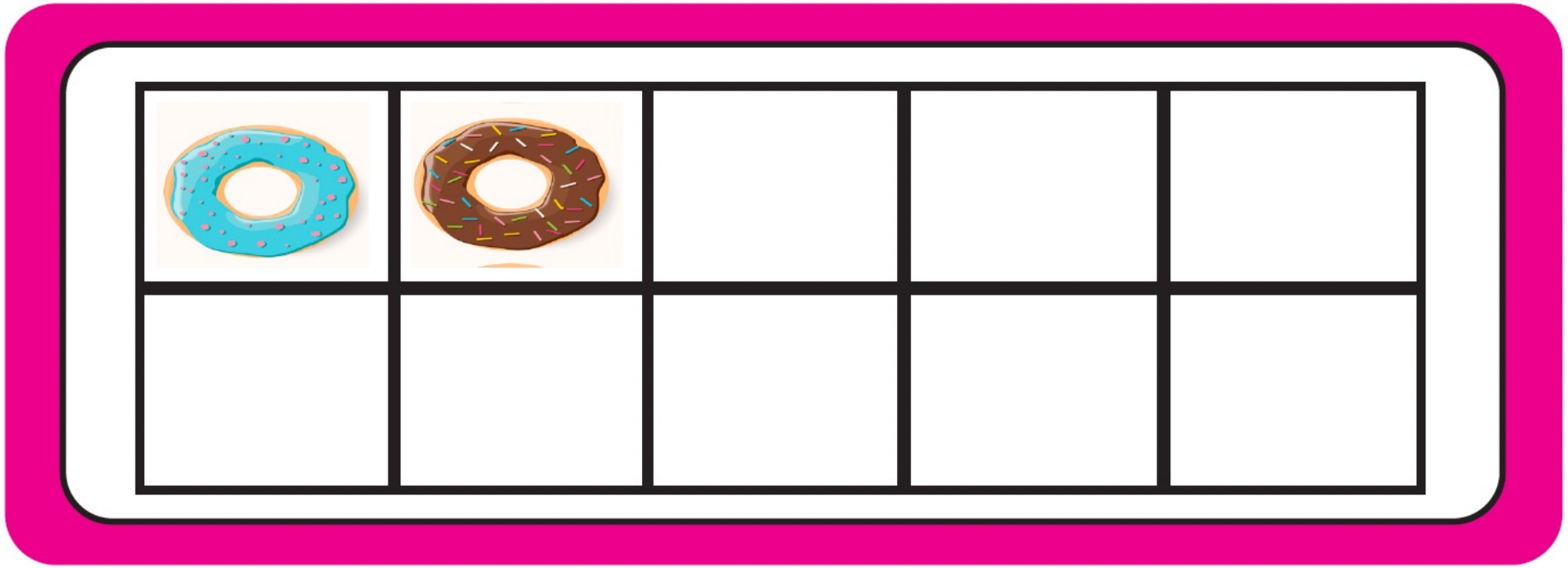

3

How many more to 5?

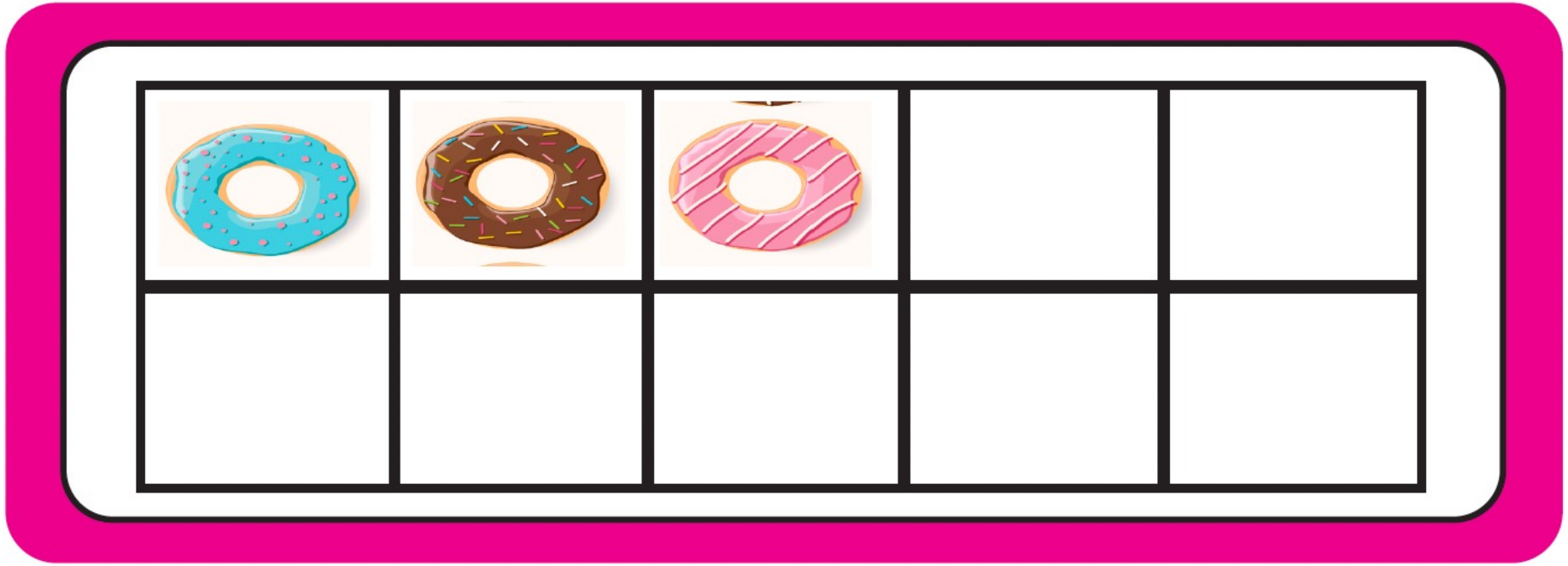

2

How many more to 5?

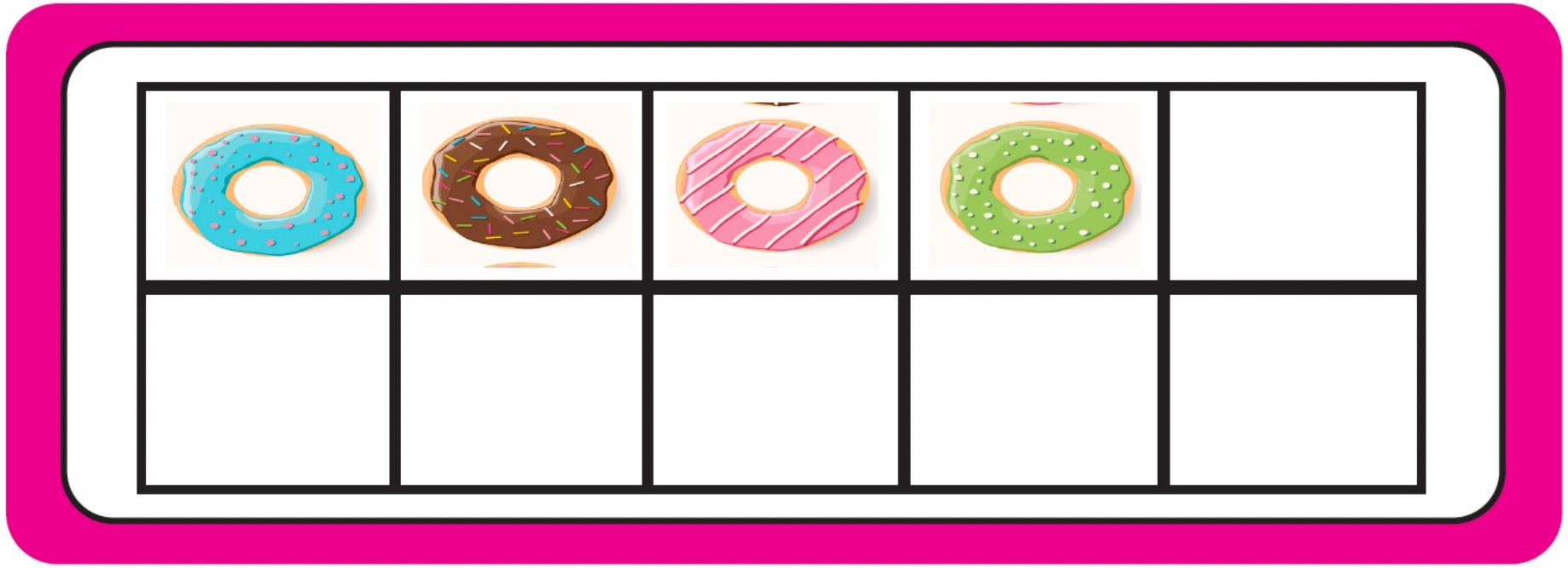

1

How many more to 5?

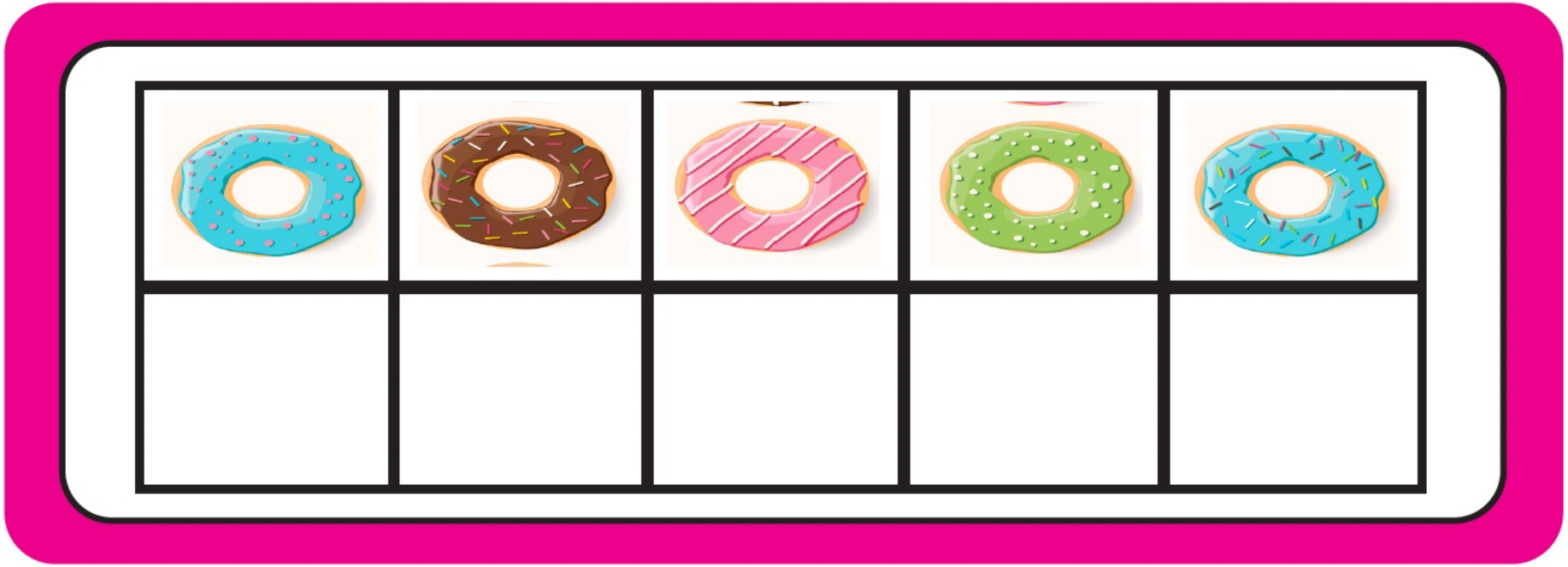

0

HÖW MANY

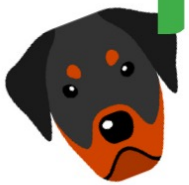

Möre tö

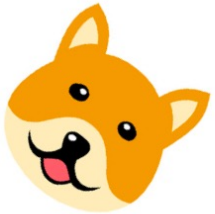

5

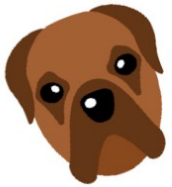

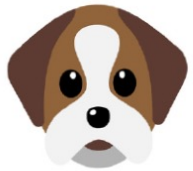

How many more to 5?

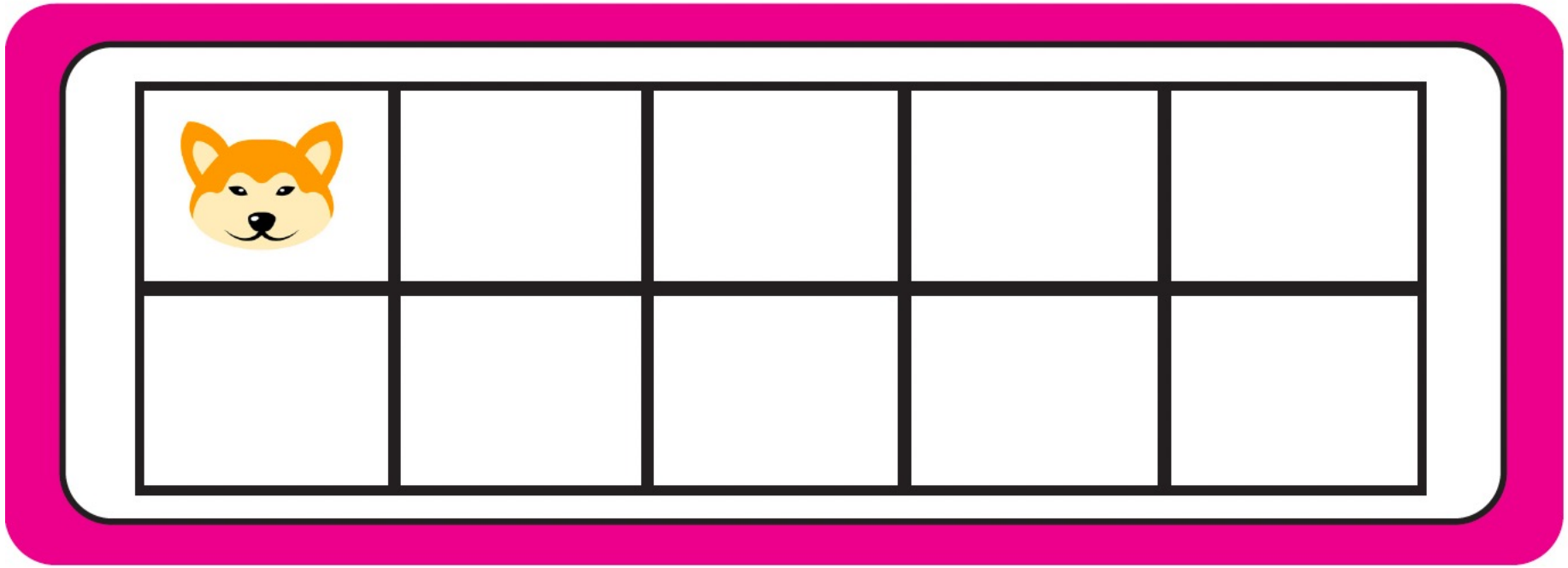

4

How many more to 5?

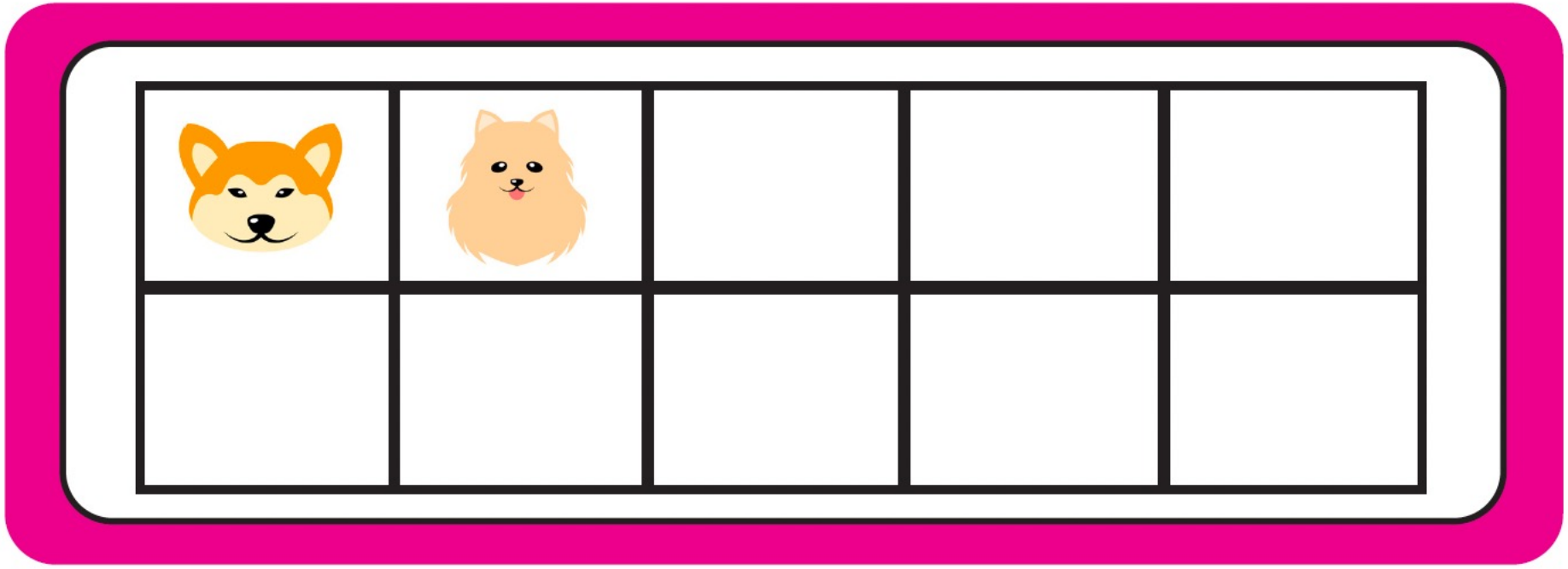

3

How many more to 5?

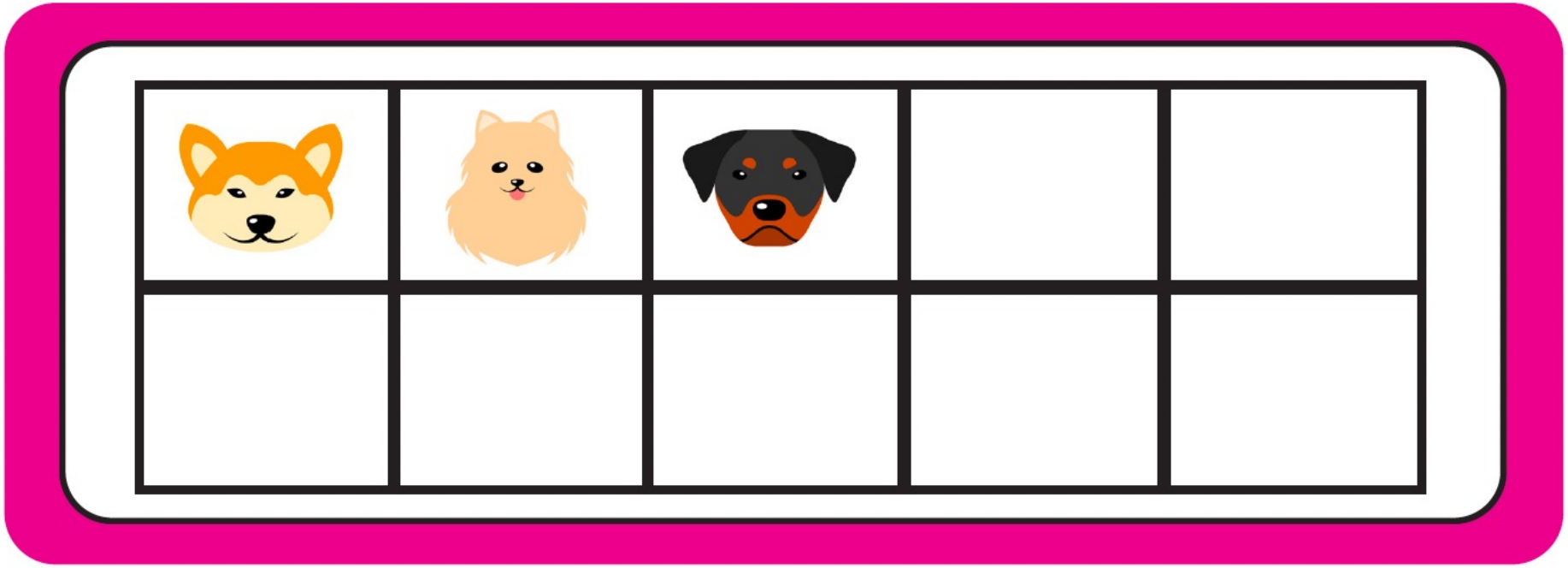

2

How many more to 5?

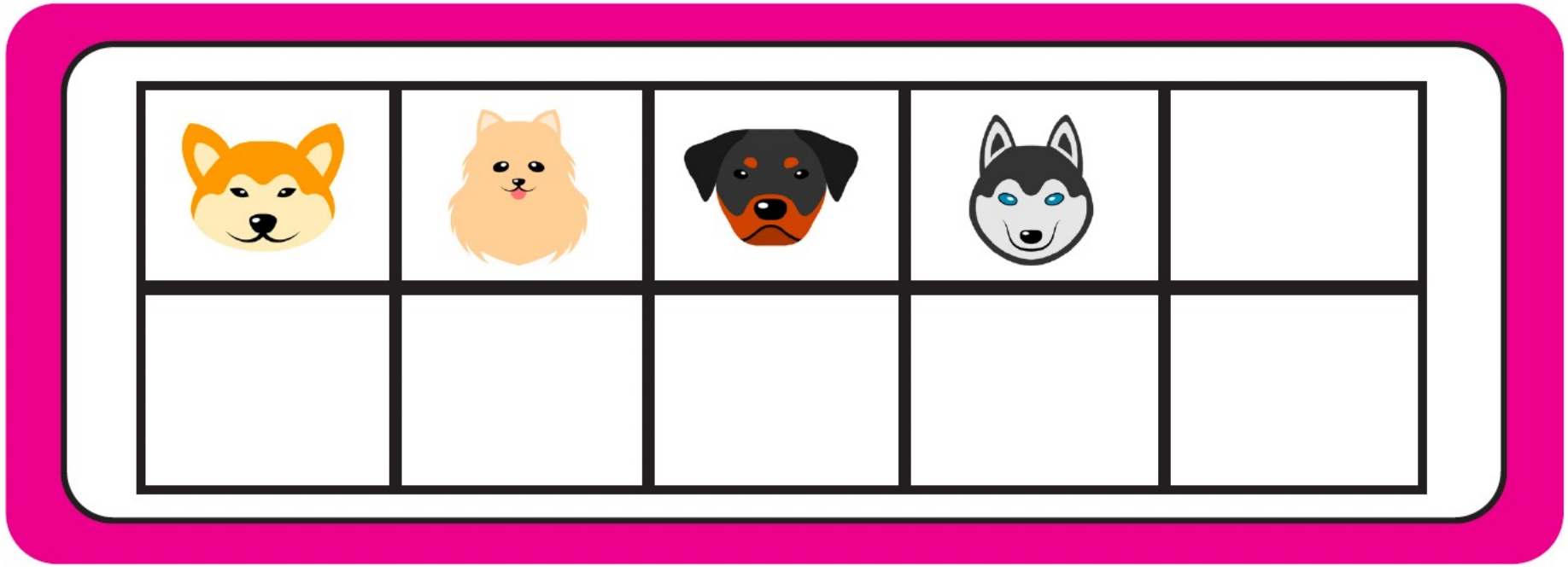

1

How many more to 5?

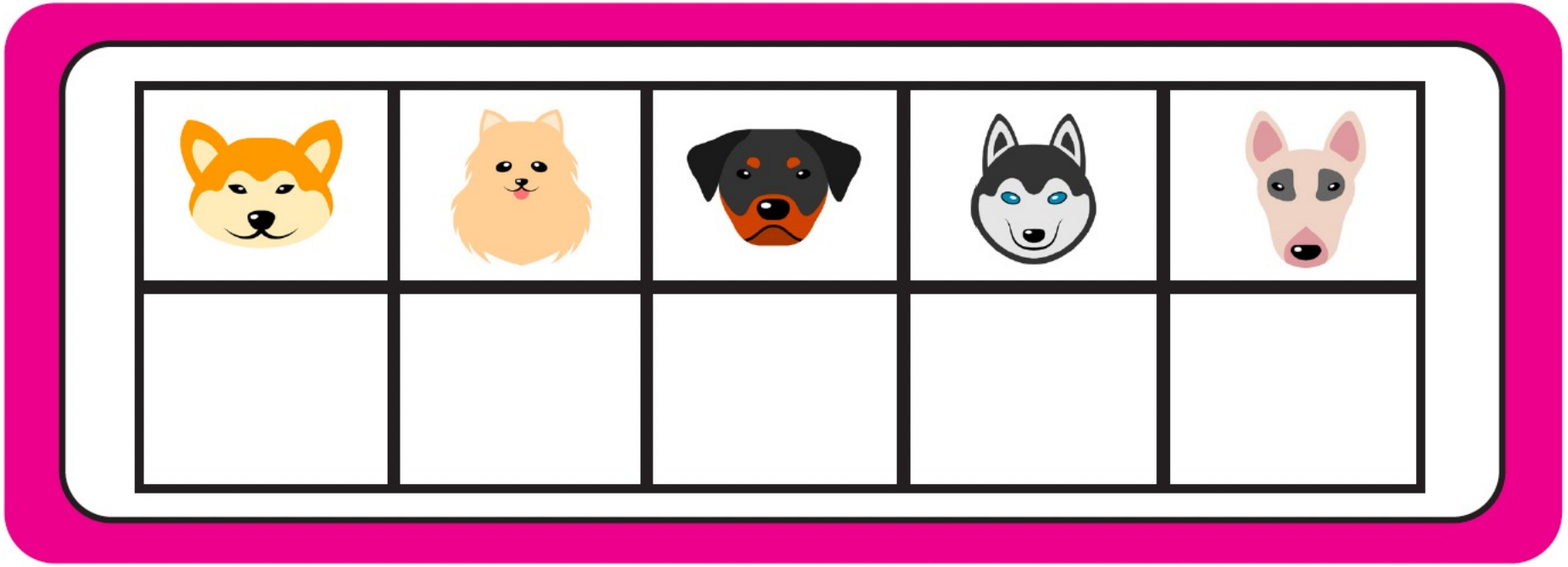

0

HÖW MANY

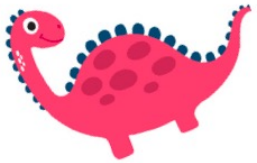

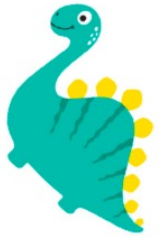

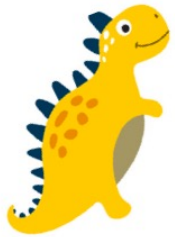

Möre tö

5?

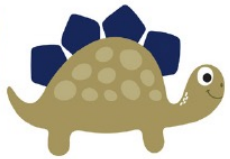

How many more to 5?

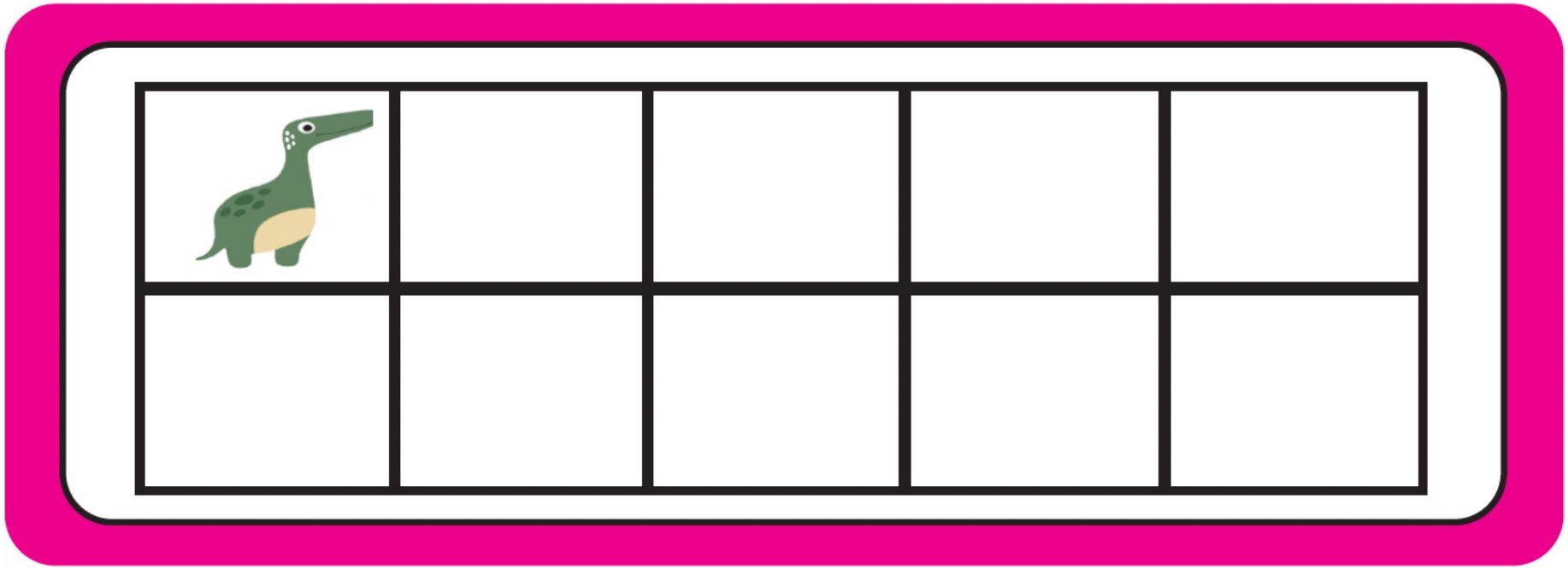

4

How many more to 5?

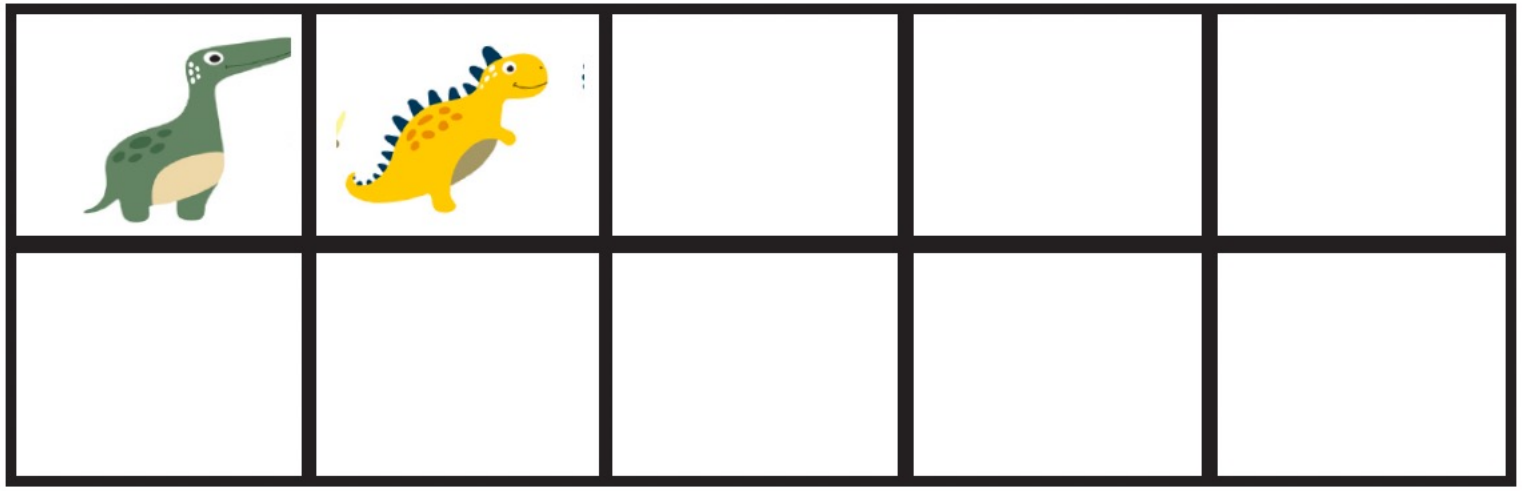

3

How many more to 5?

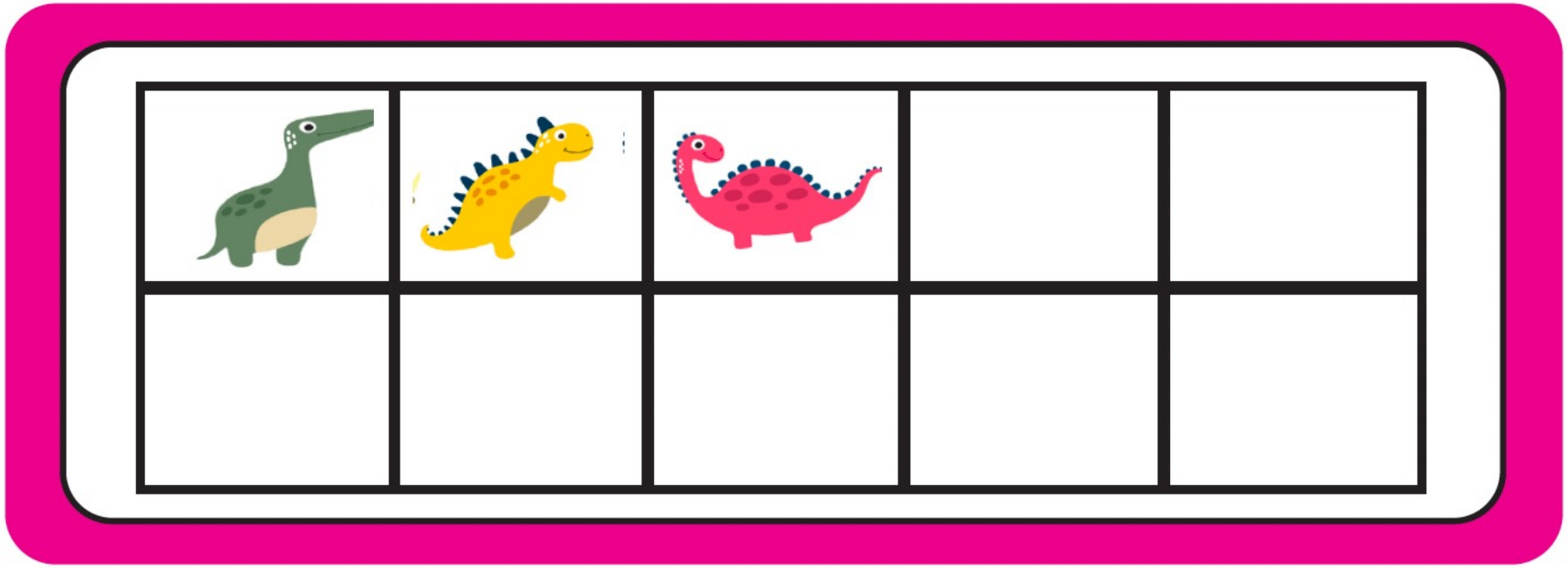

2

How many more to 5?

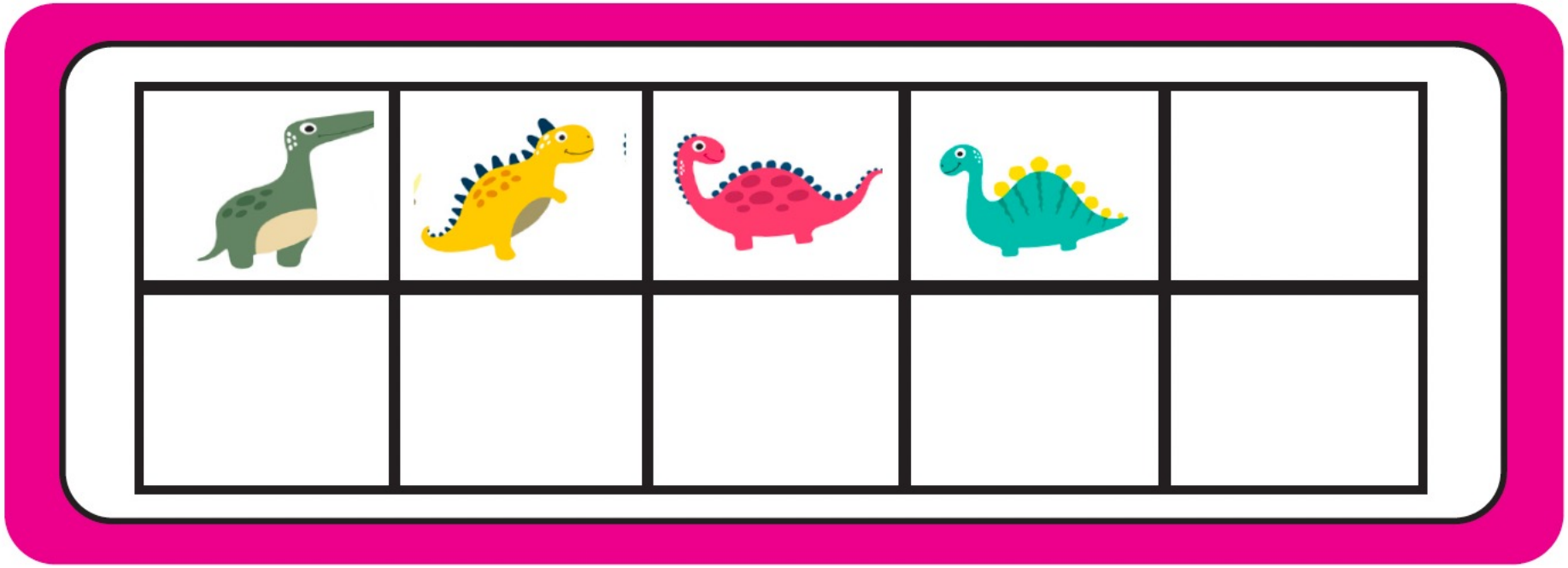

1

How many more to 5?

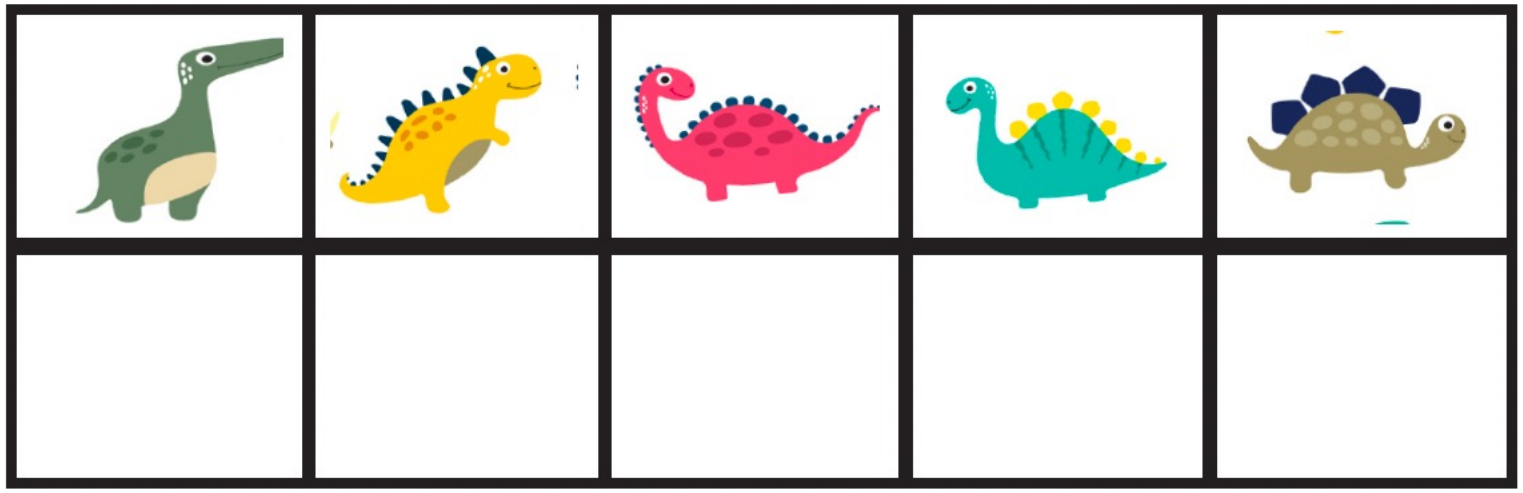

0

HÖW MANY

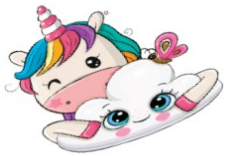

Möre tö

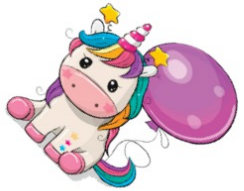

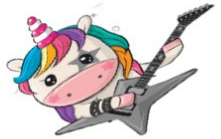

5

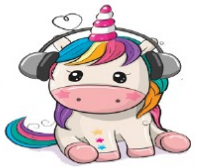

How many more to 5?

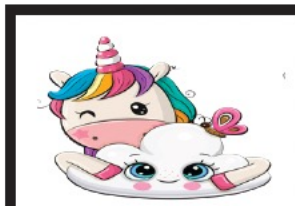

4

How many more to 5?

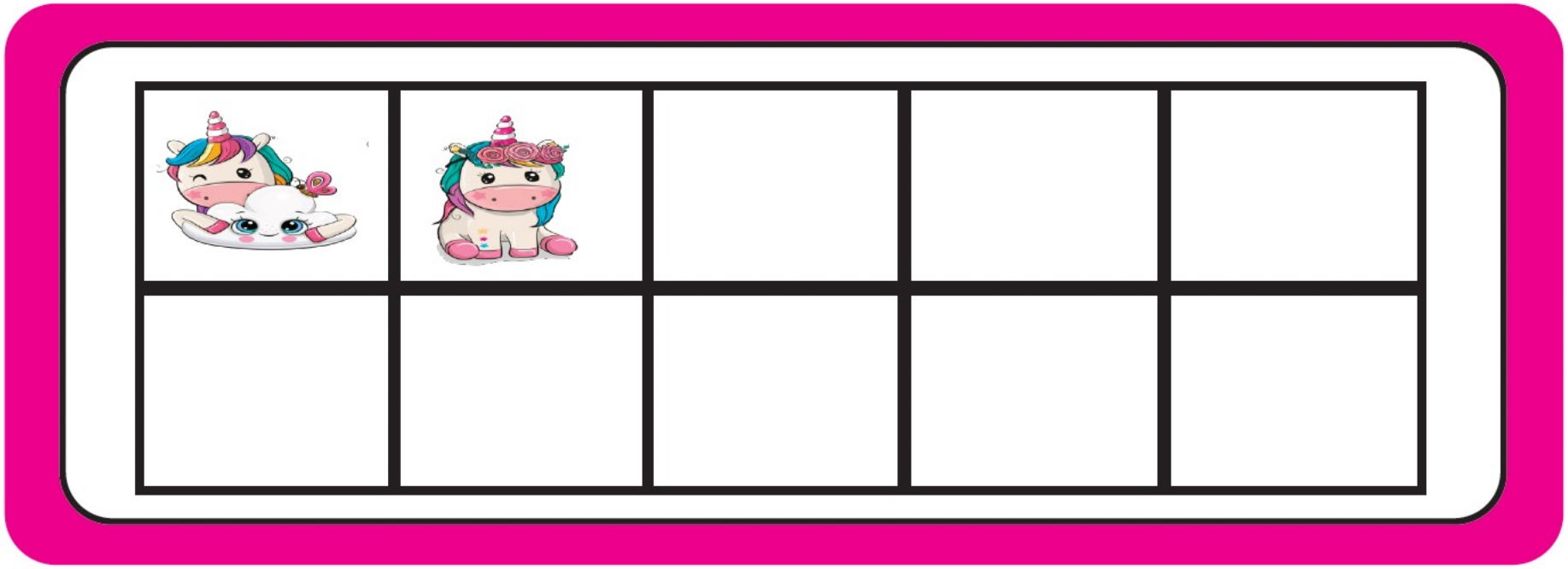

3

How many more to 5?

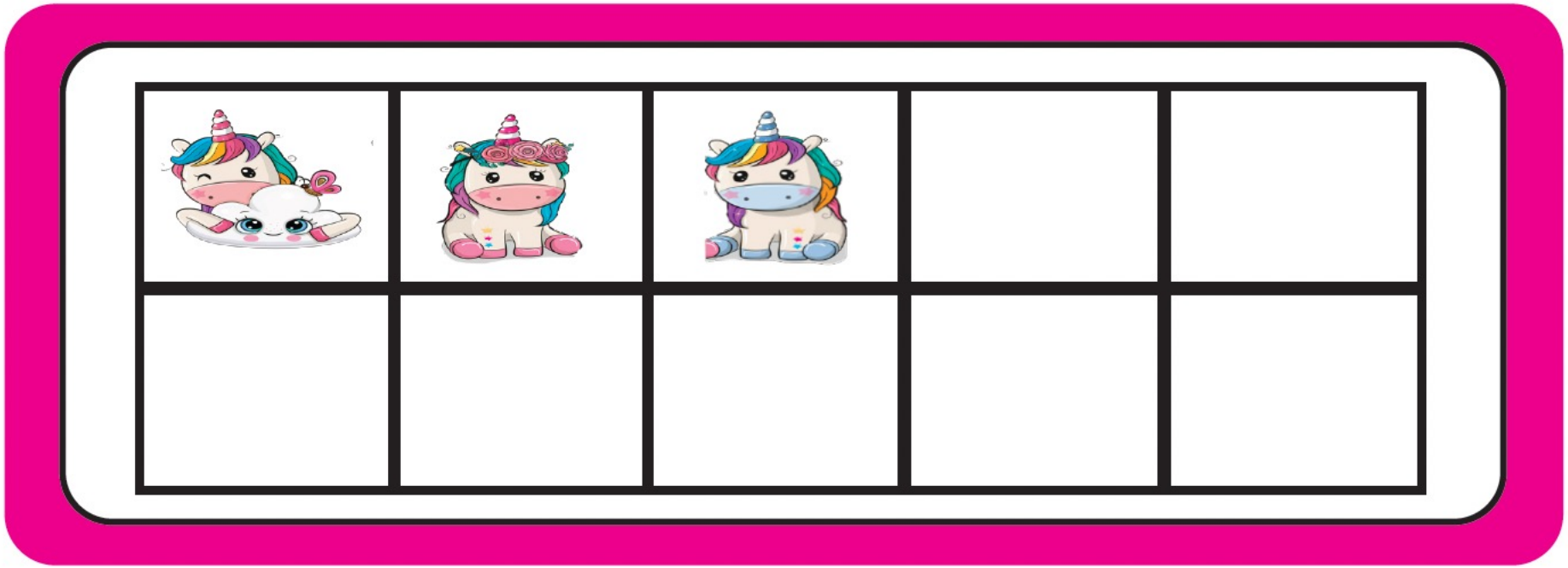

2

How many more to 5?

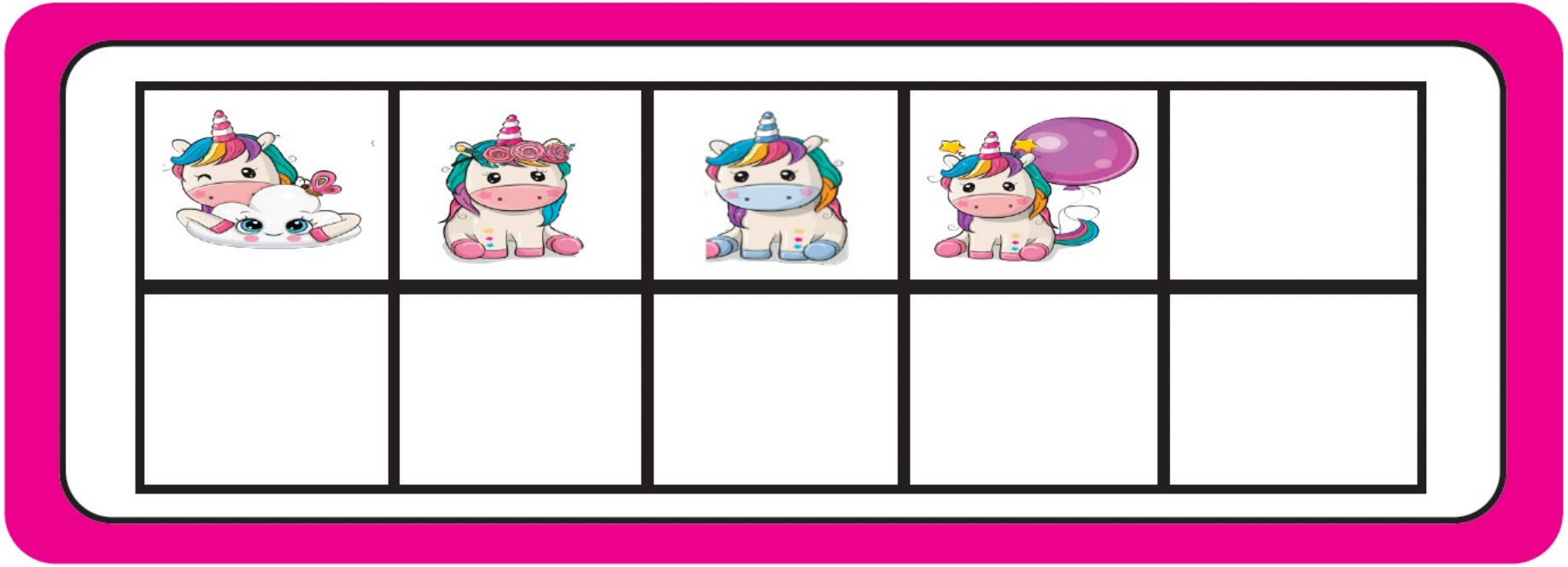

1

How many more to 5?

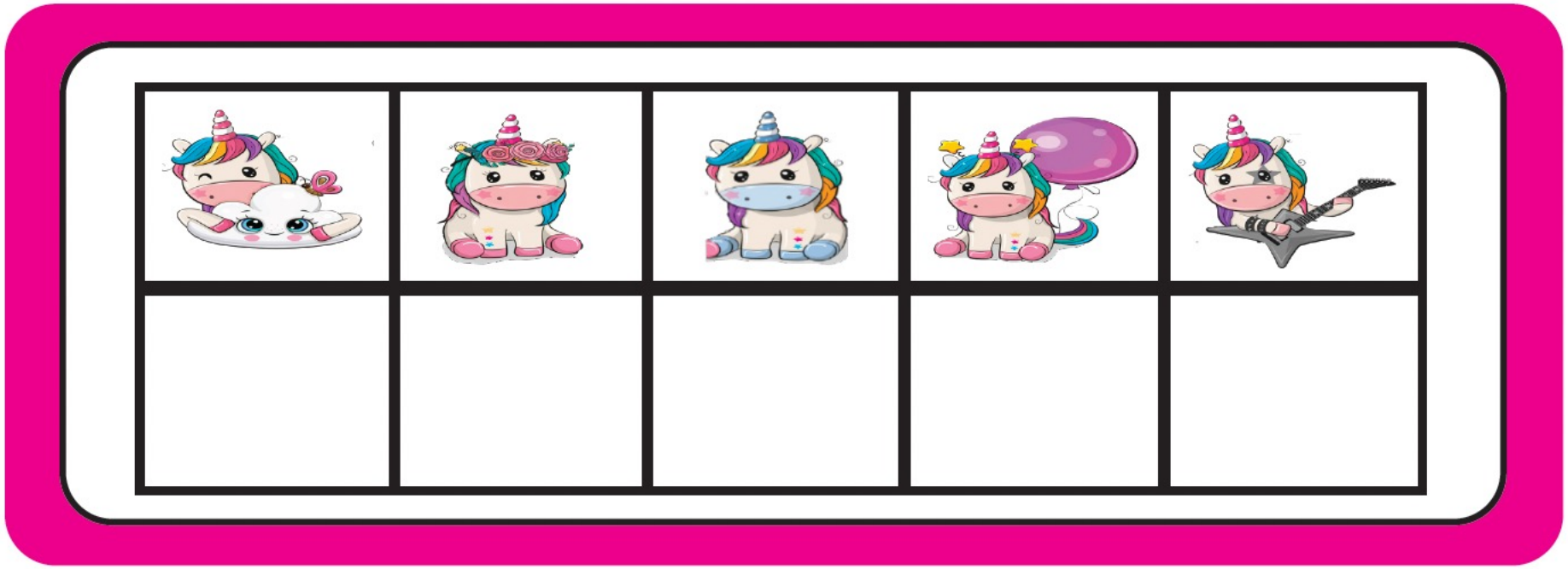

0

HÖW MANY

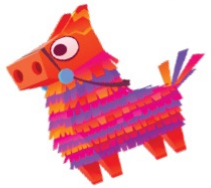

Möre tö

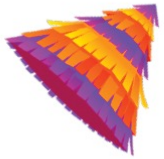

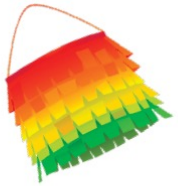

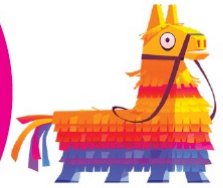

5?

How many more to 5?

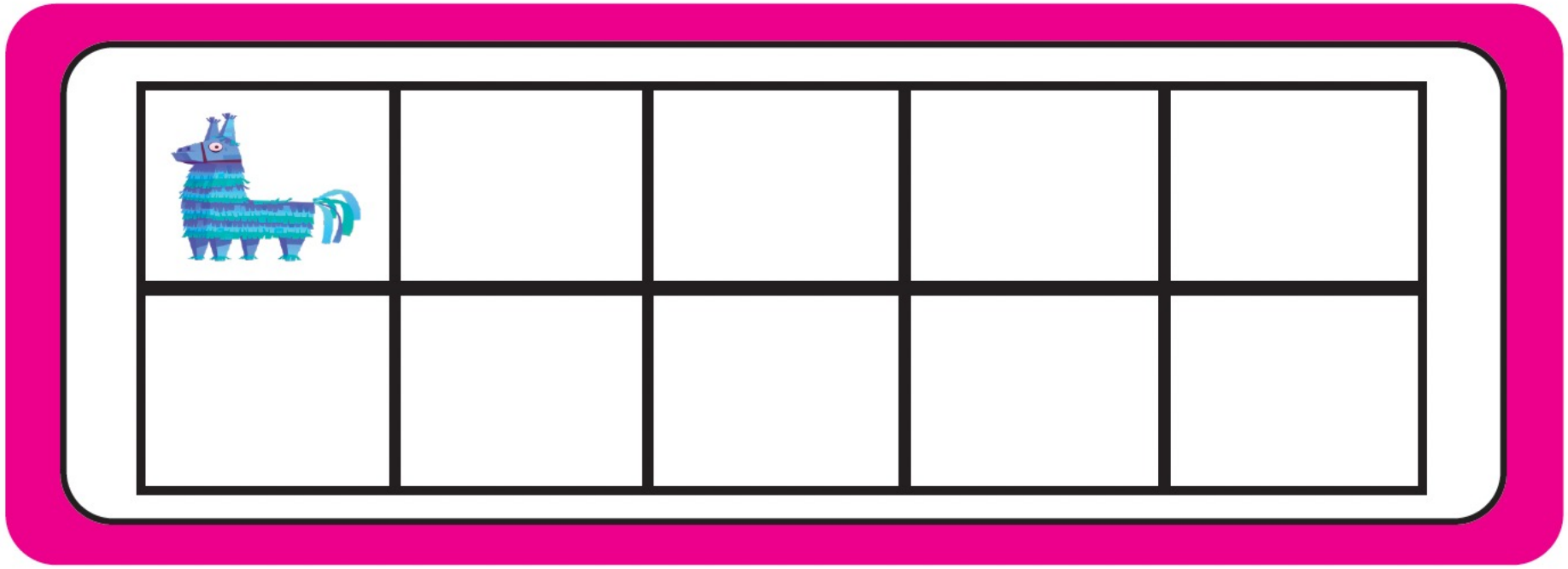

4

How many more to 5?

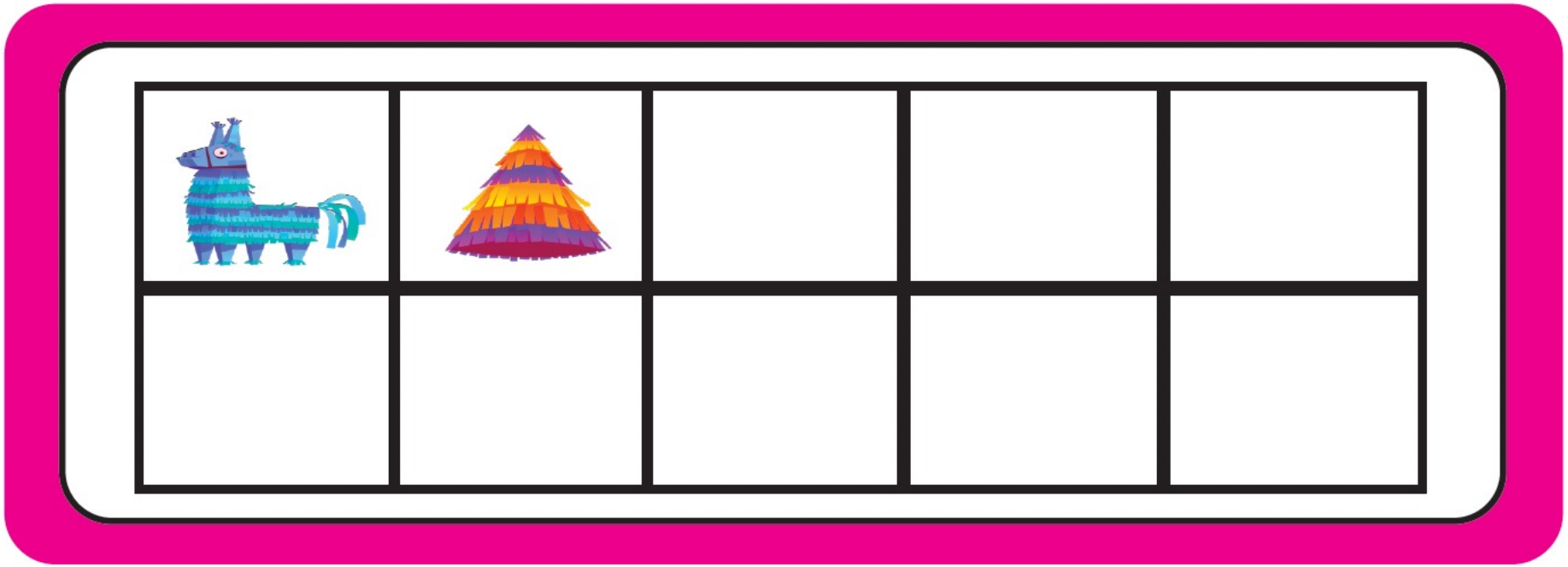

3

How many more to 5?

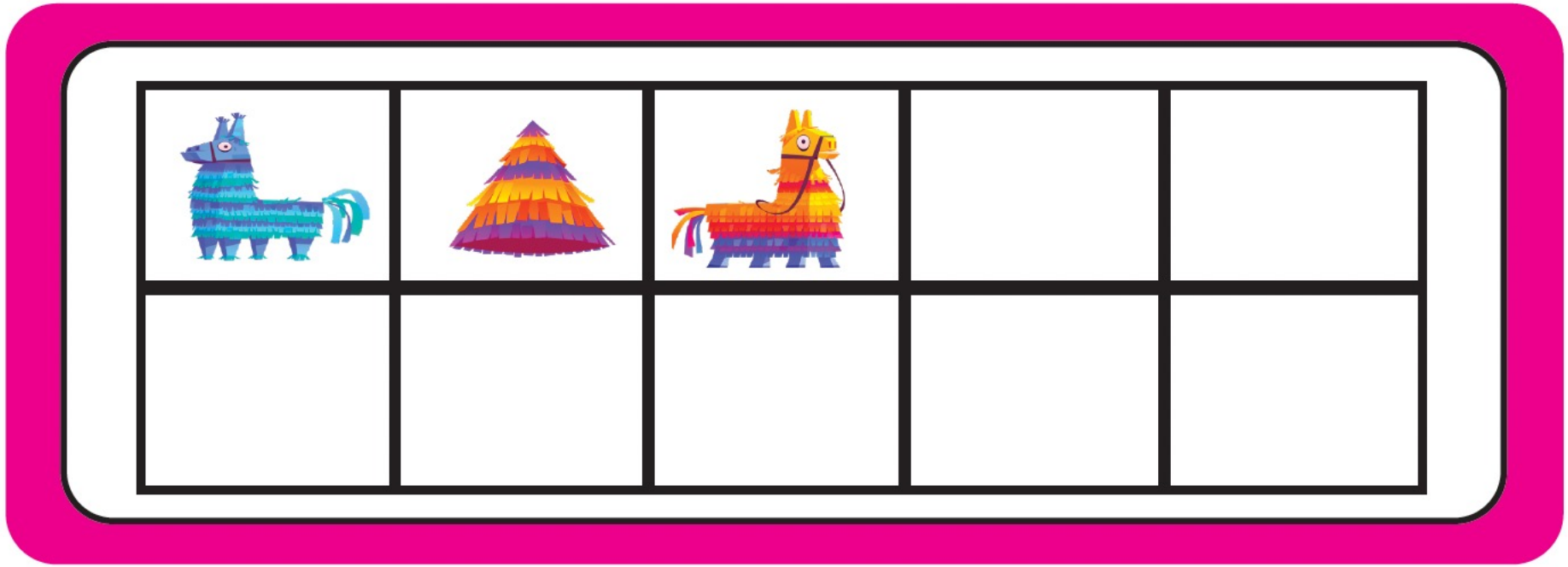

2

How many more to 5?

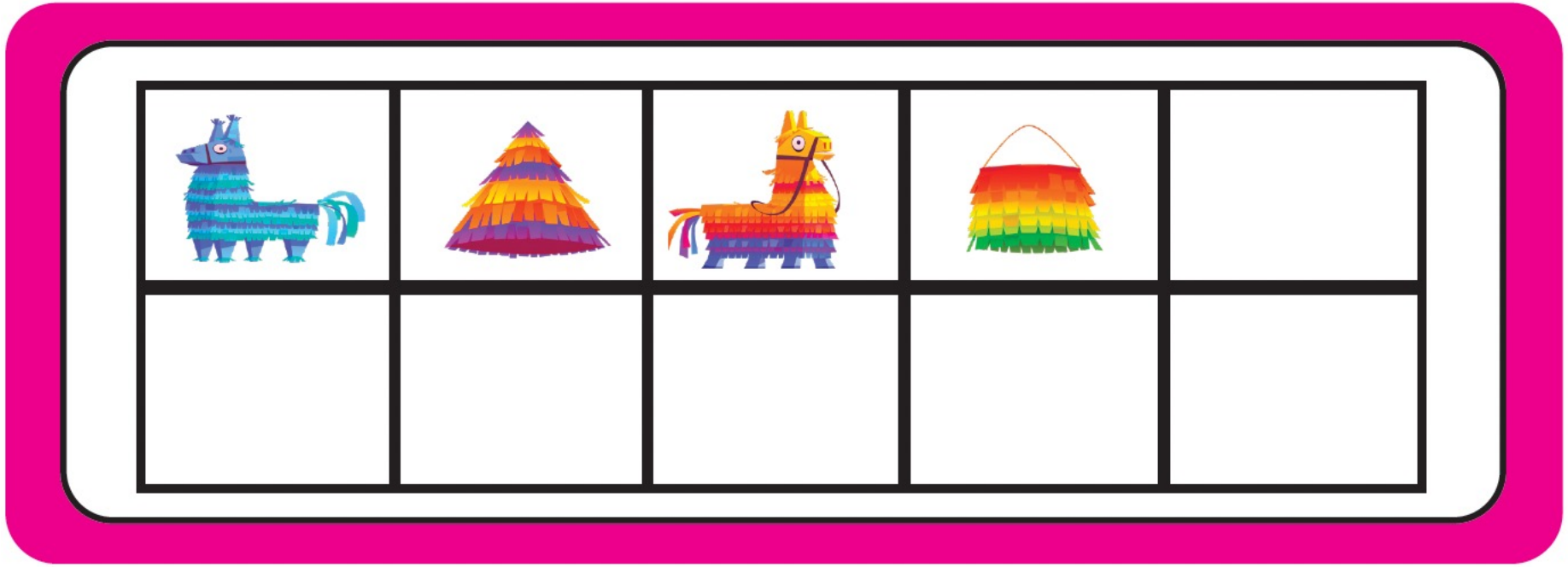

1

How many more to 5?

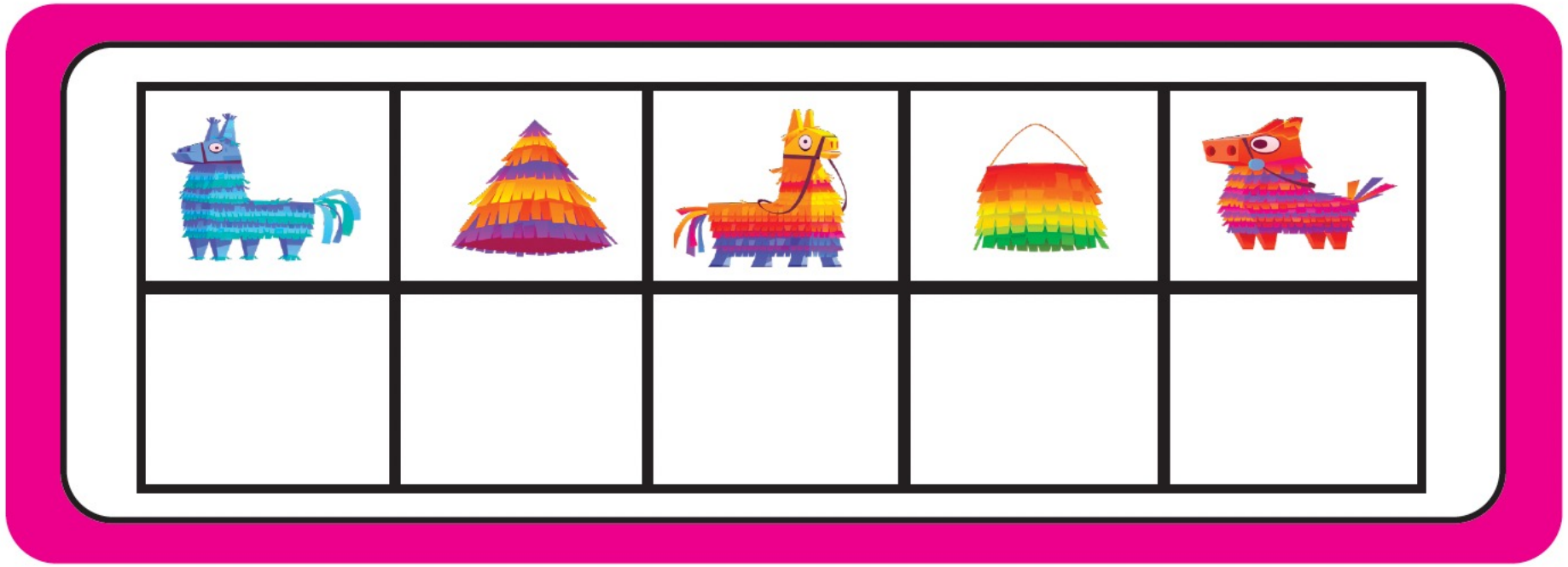

0