HÖW MANY

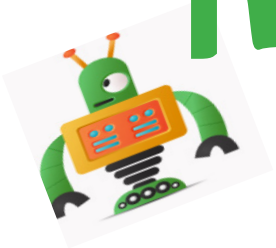

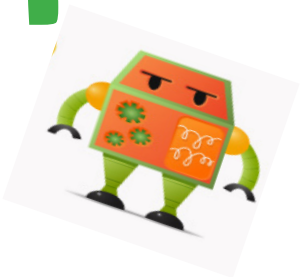

Möre tö

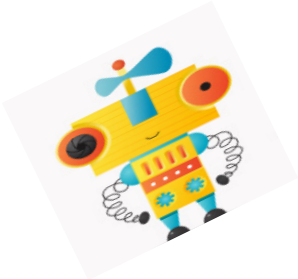

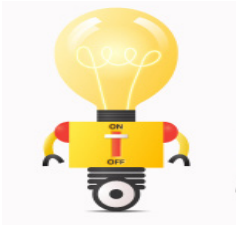

7?

How many more to 7?

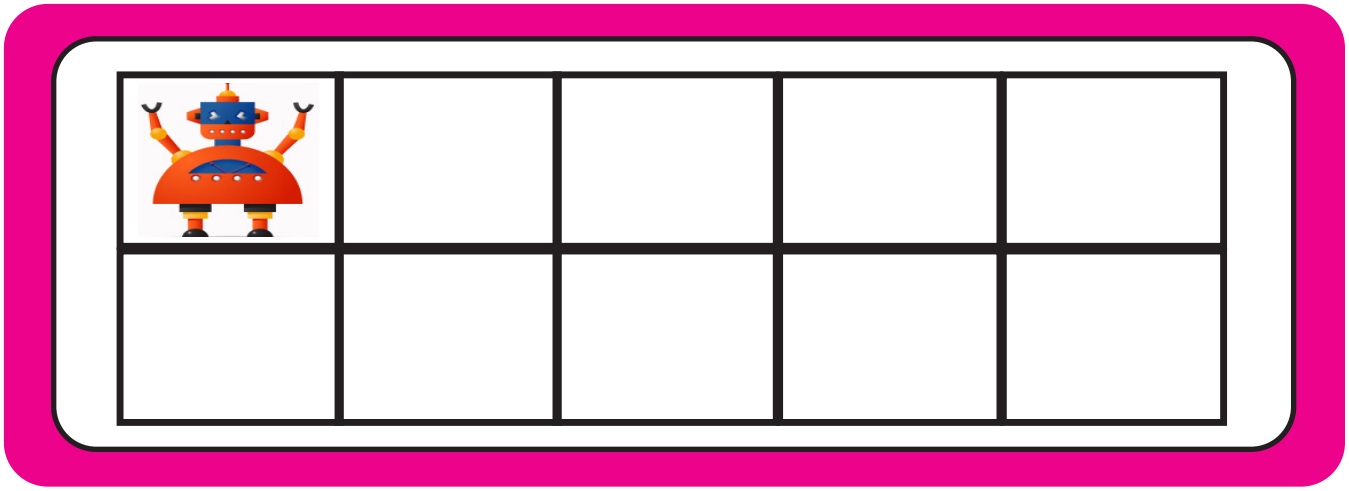

4	2	6

How many more to 7?

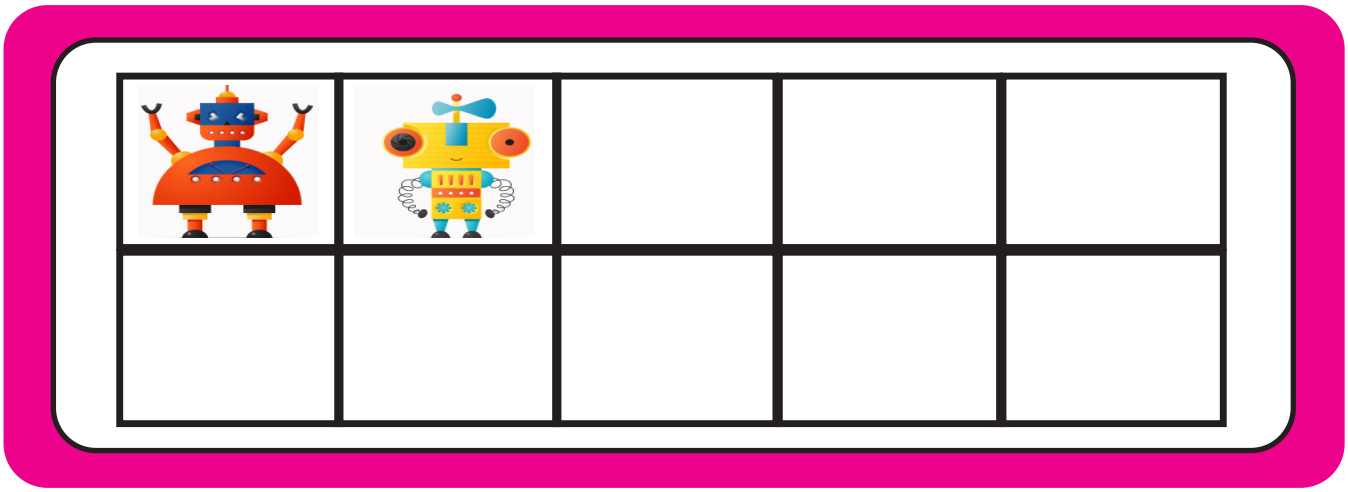

1	3	5

How many more to 7?

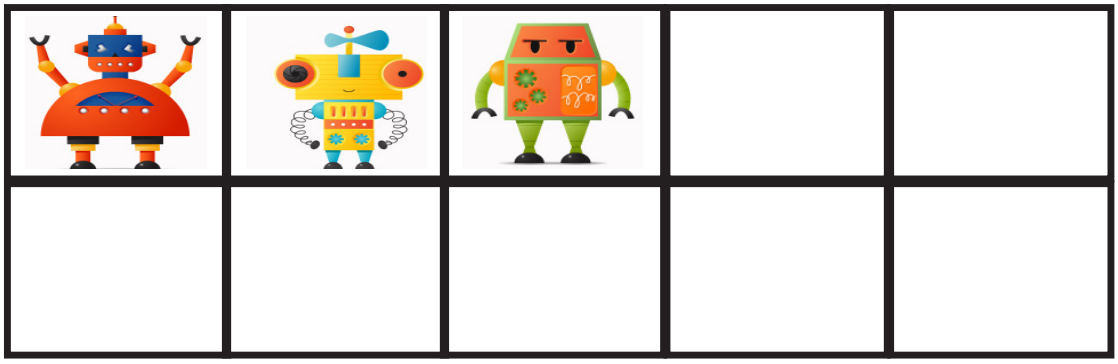

5	4	3

How many more to 7?

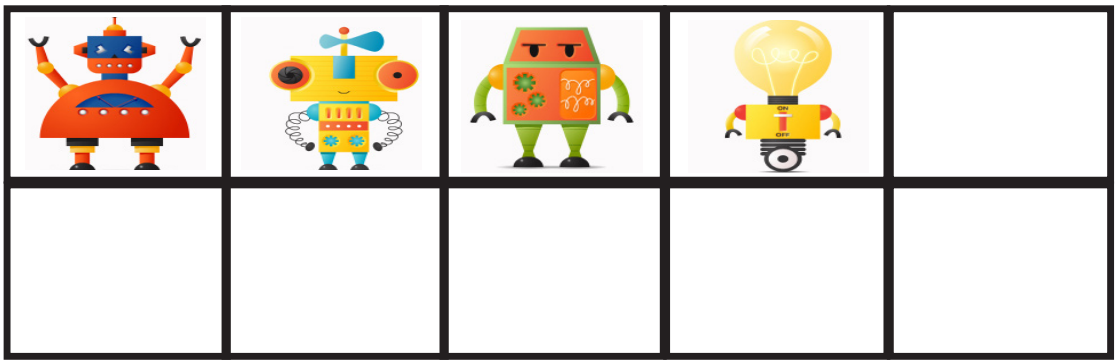

1	3	6

How many more to 7?

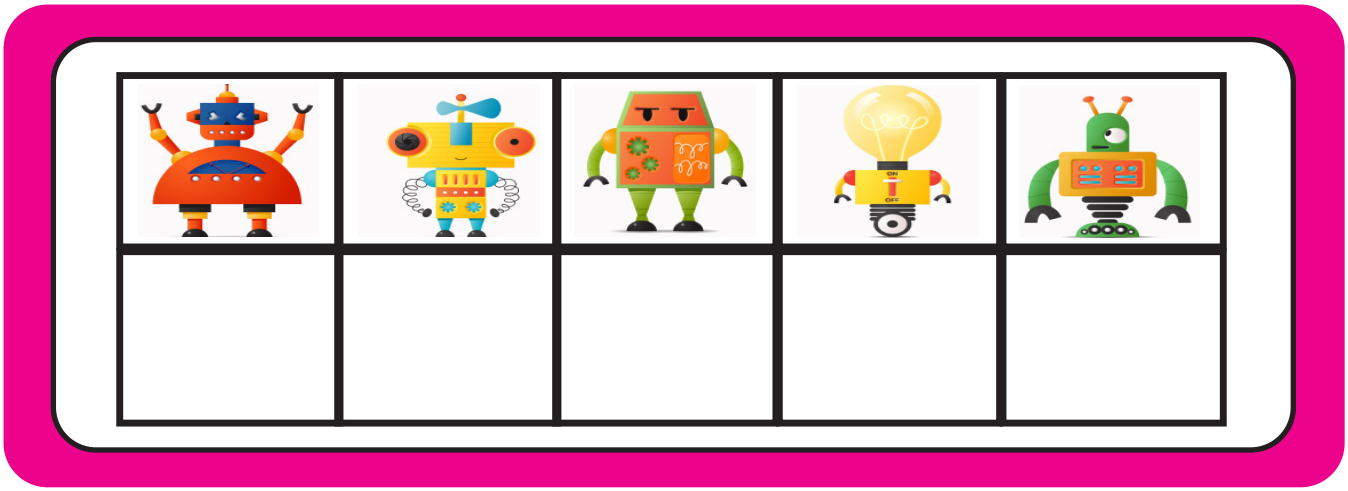

7	5	2

How many more to 7?

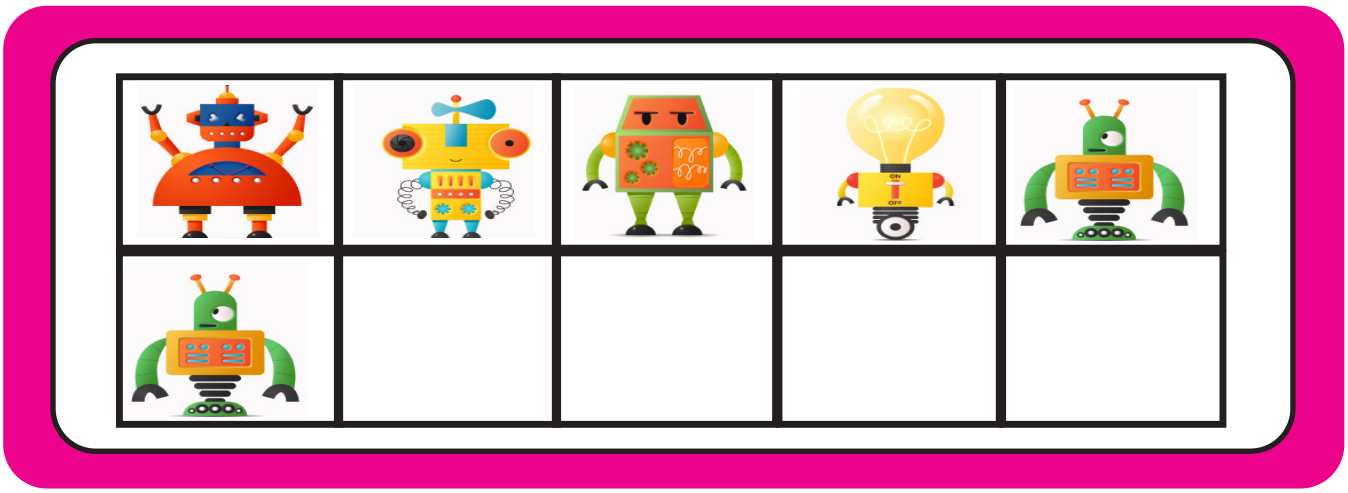

0	1	6

How many more to 7?

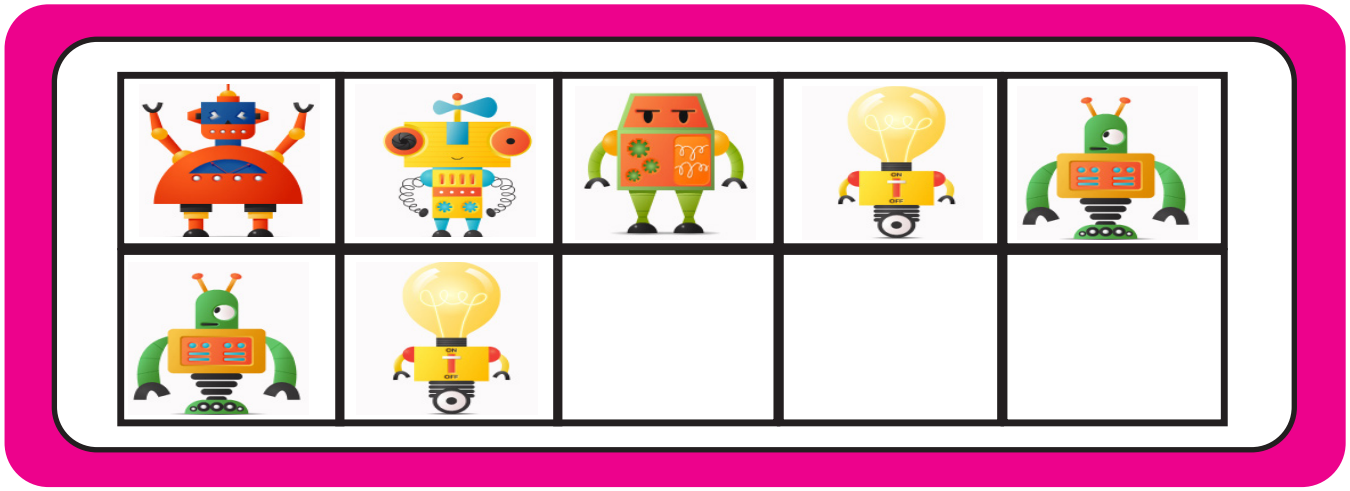

0	7	1

HOW MANY

More to

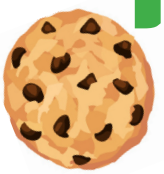

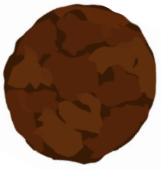

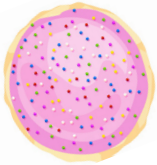

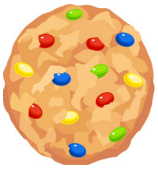

7?

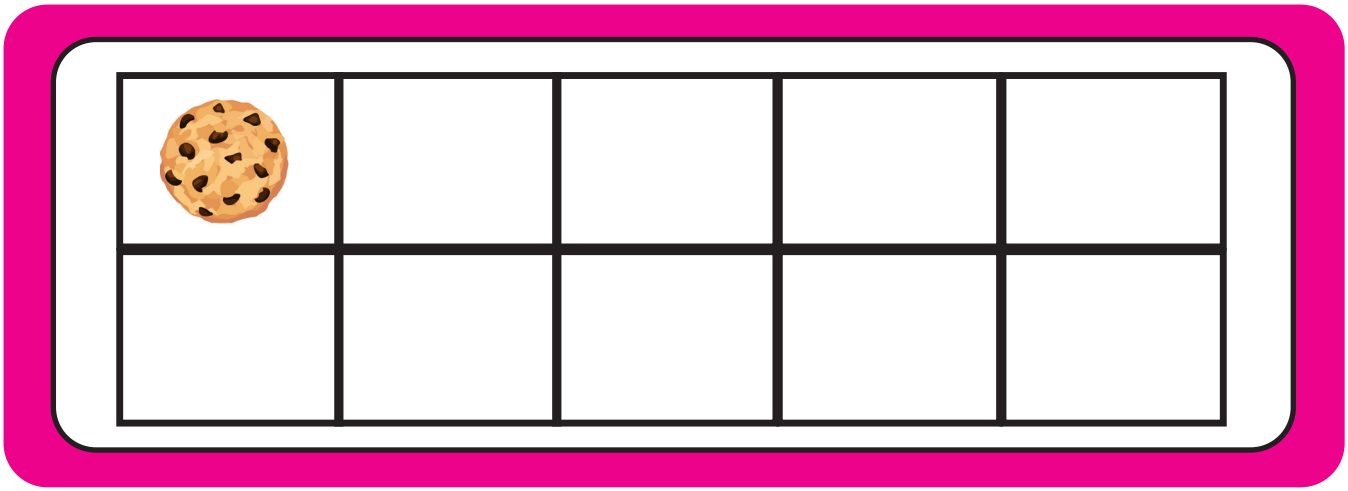

How many more to 7?

6	3	2

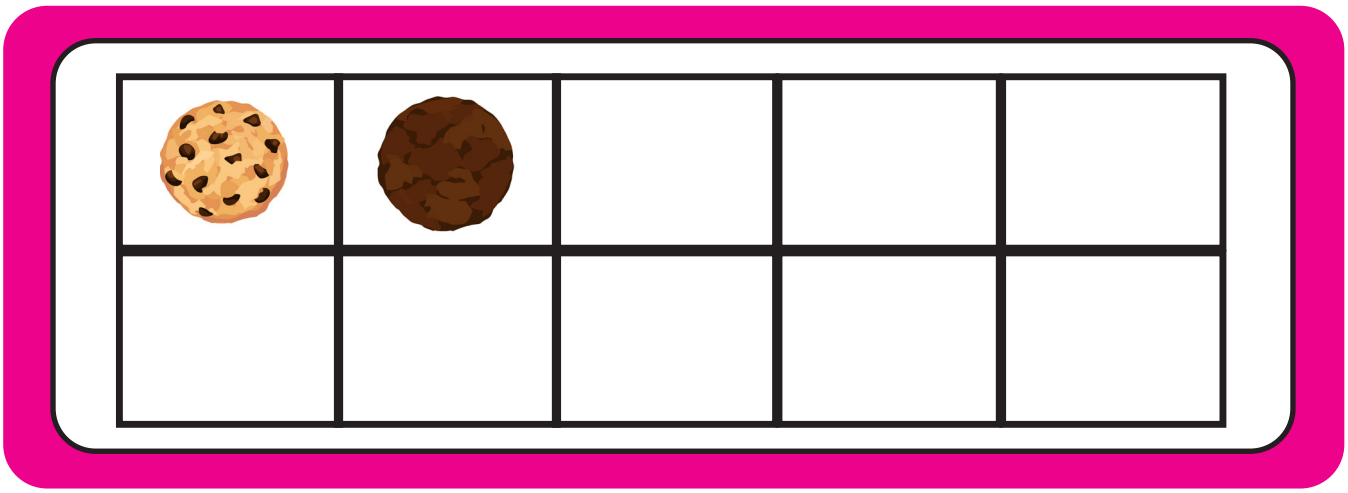

How many more to 7?

2	5	4

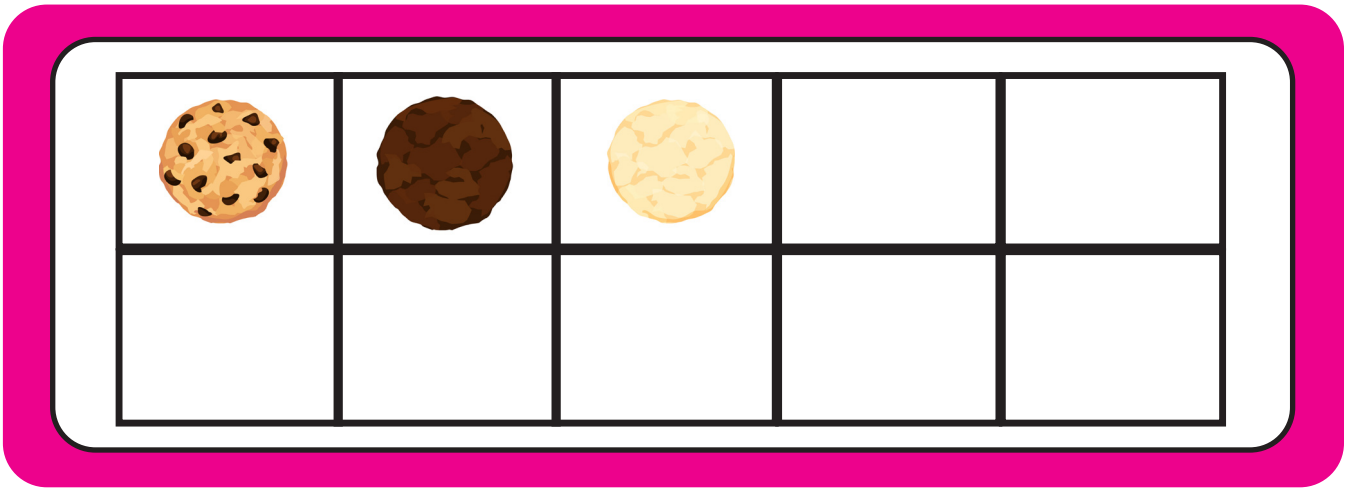

How many more to 7?

5	4	1

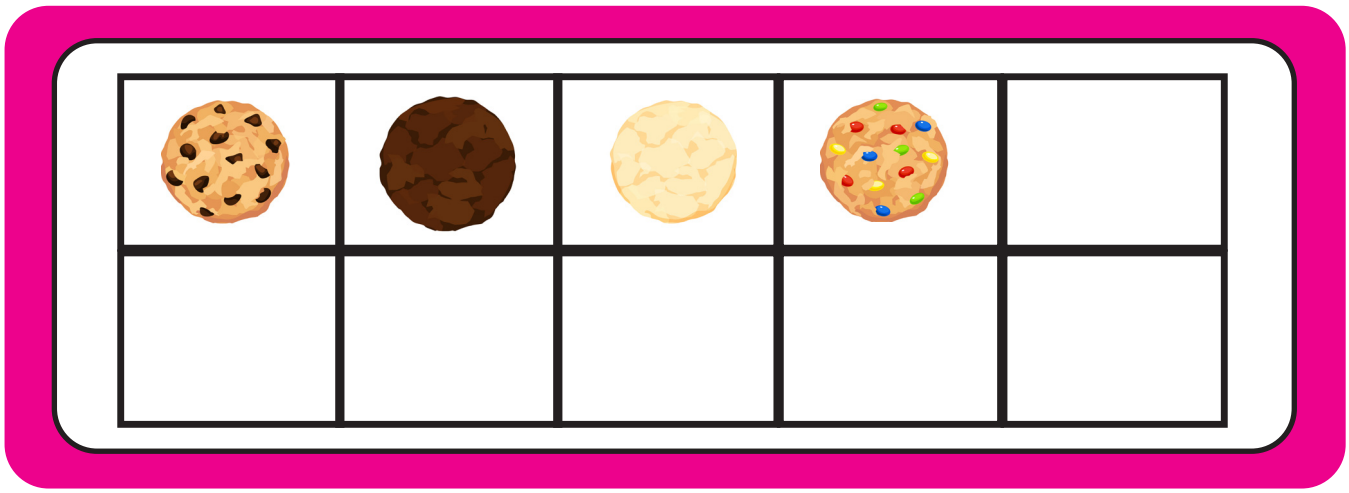

How many more to 7?

3	7	0

How many more to 7?

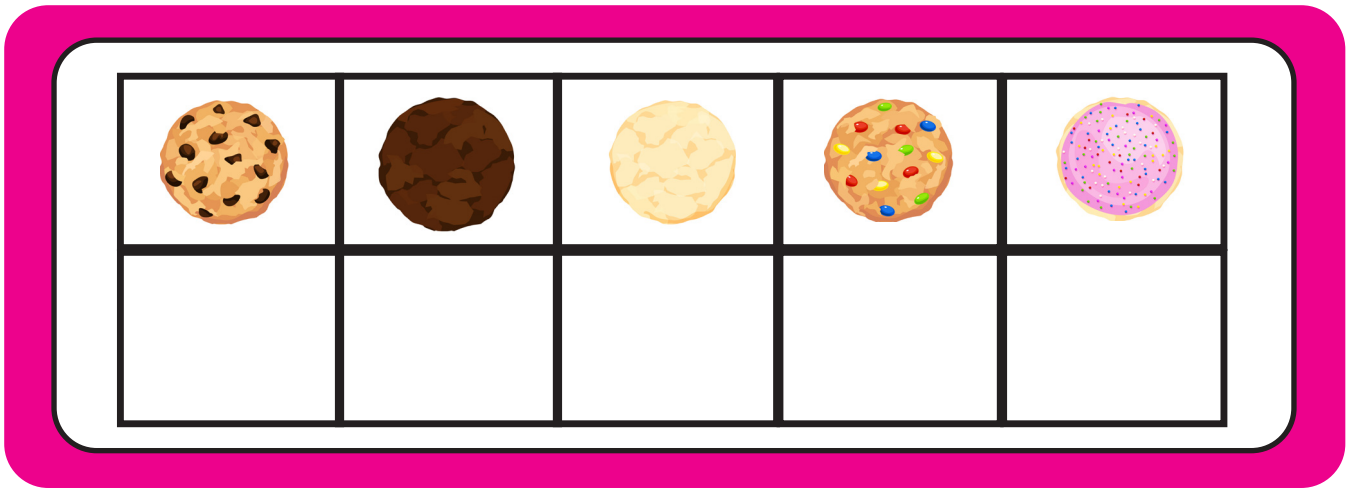

4	2	1

How many more to 7?

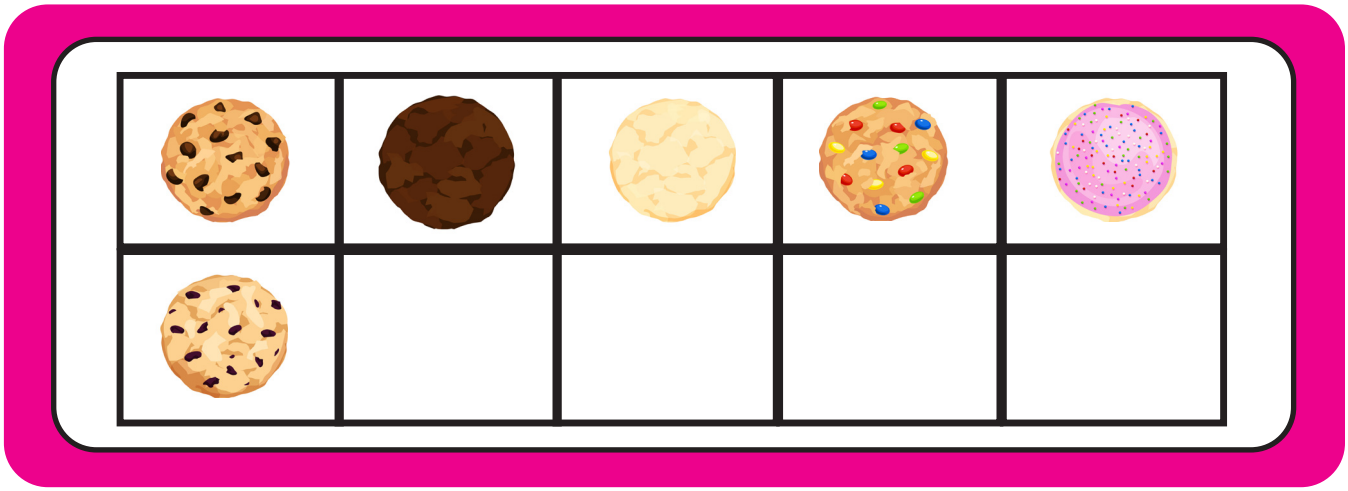

6	1	0

How many more to 7?

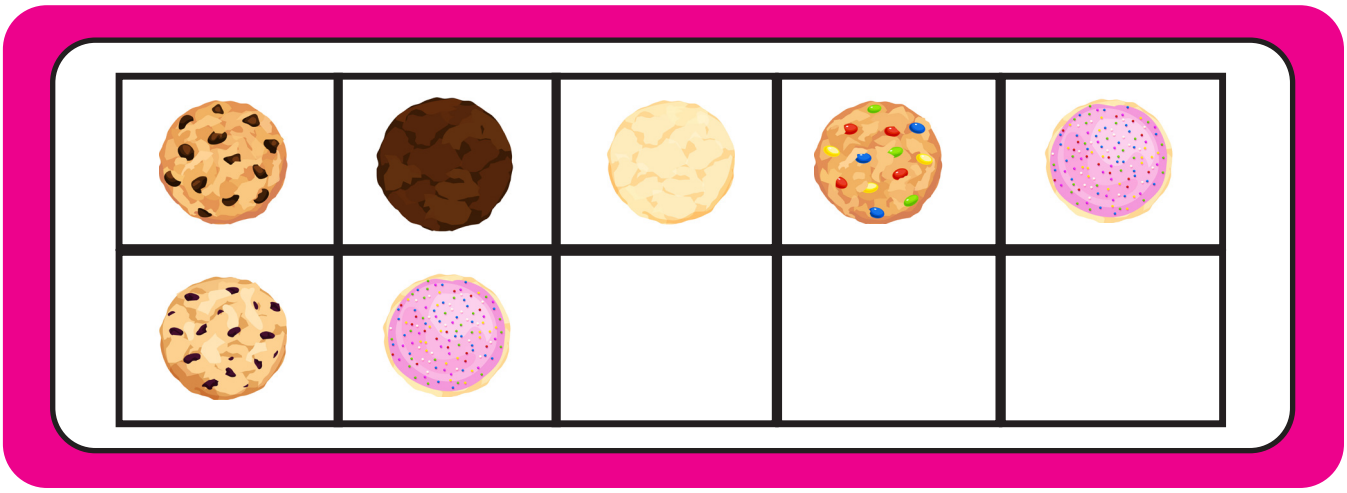

7	0	1

HÖW MANY

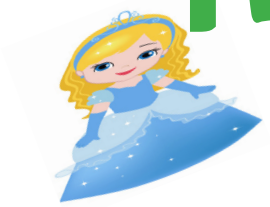

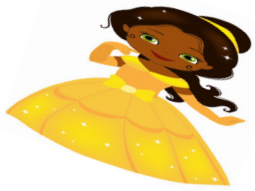

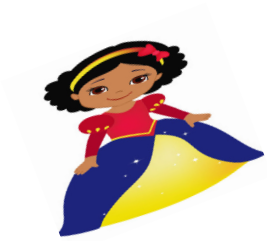

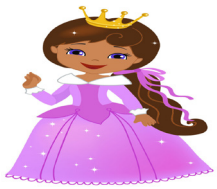

Möre tö

7?

How many more to 7?

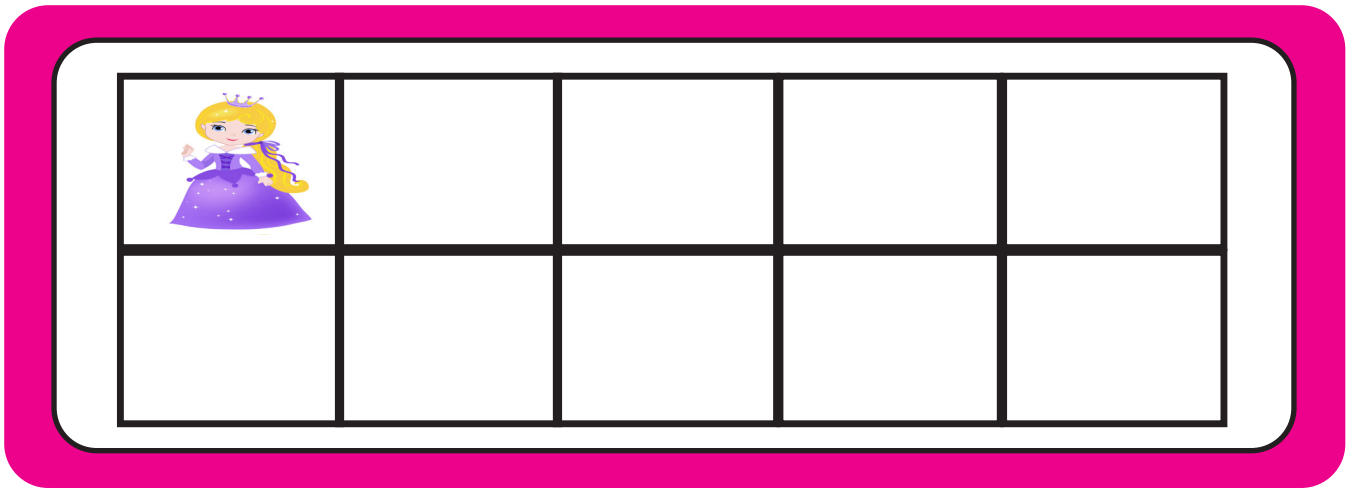

7	6	2

How many more to 7?

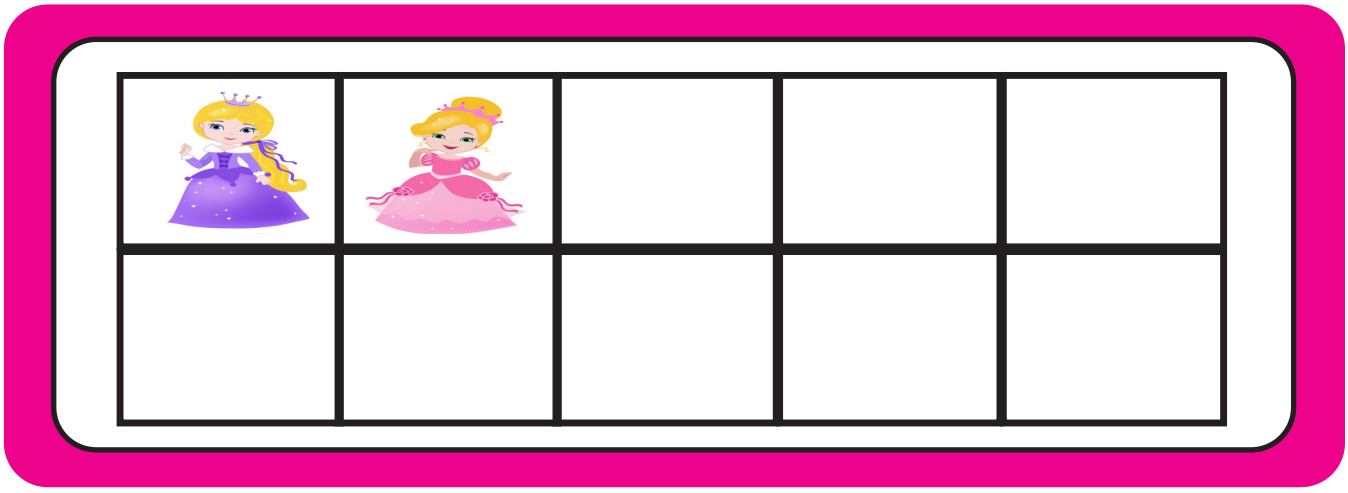

3	5	6

How many more to 7?

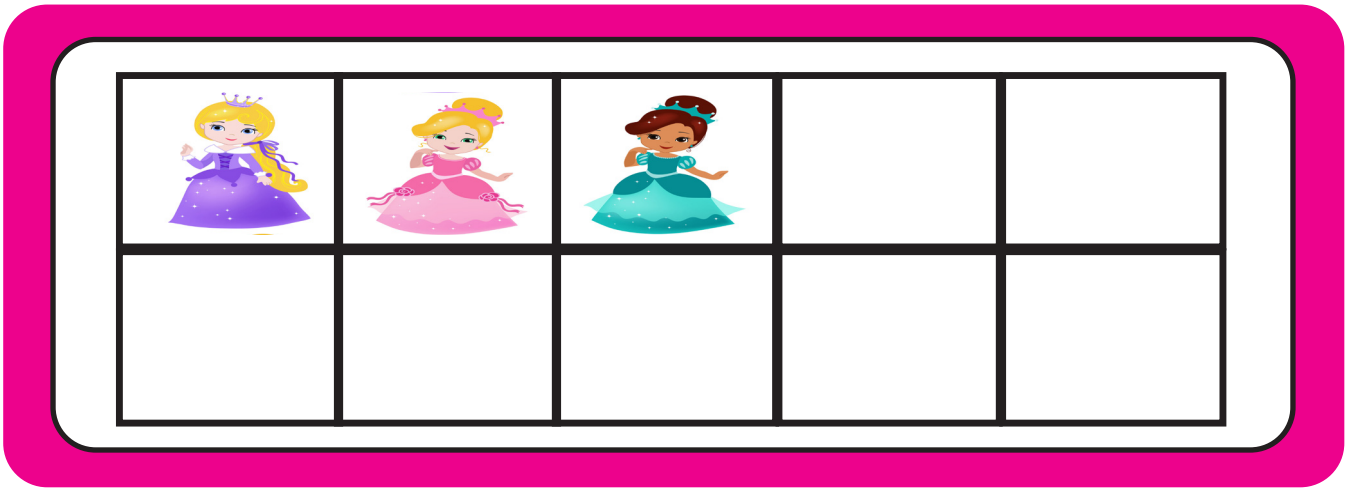

1	4	2

How many more to 7?

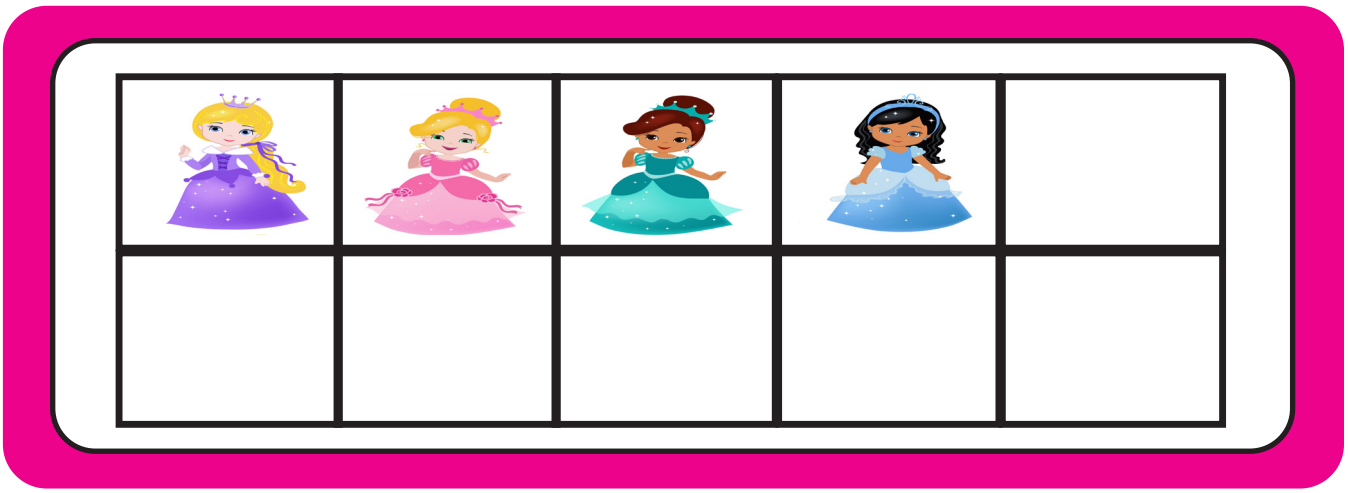

0	3	4

How many more to 7?

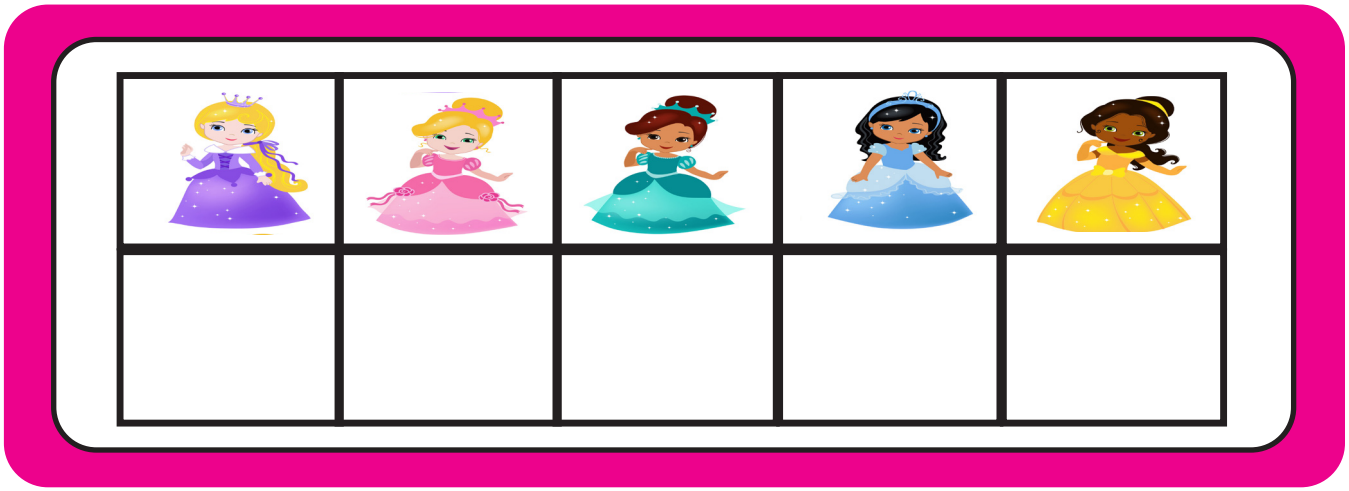

6	2	4

How many more to 7?

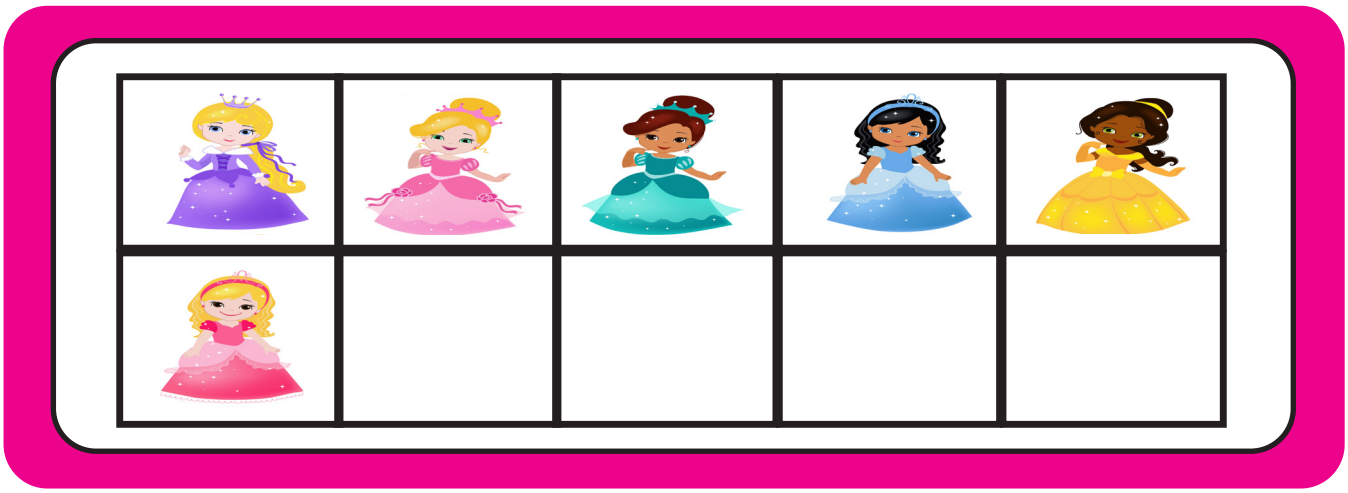

0	1	6

How many more to 7?

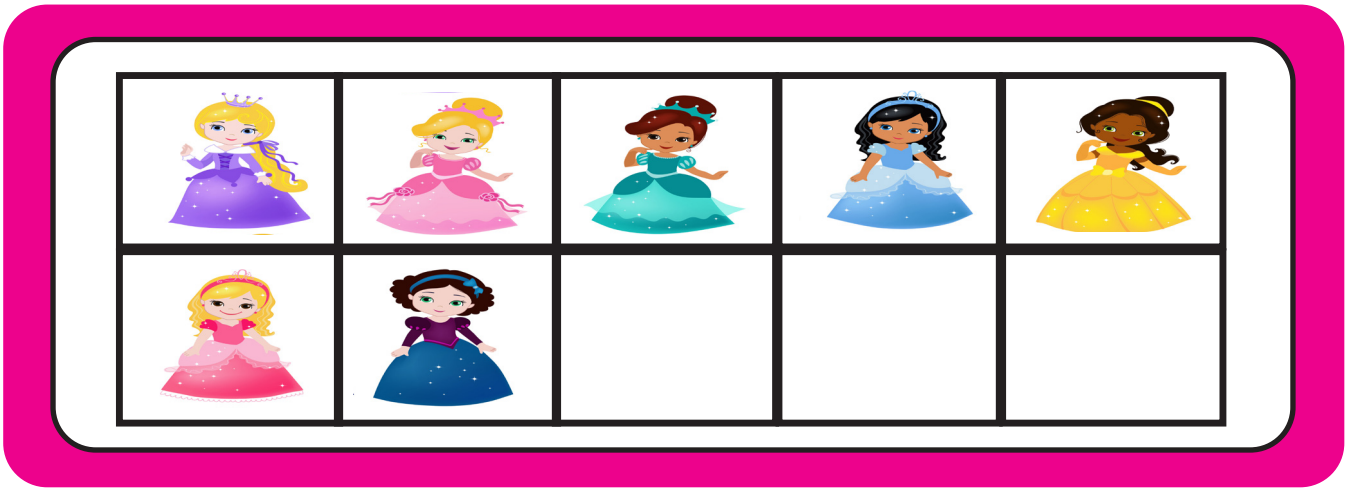

7	2	0

HÖW MANY

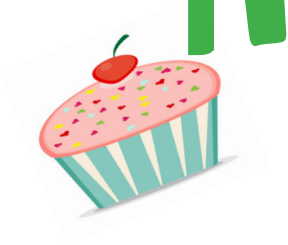

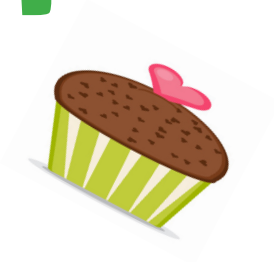

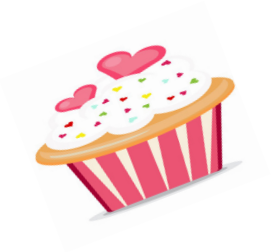

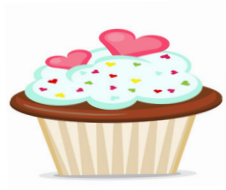

Möre tö

7?

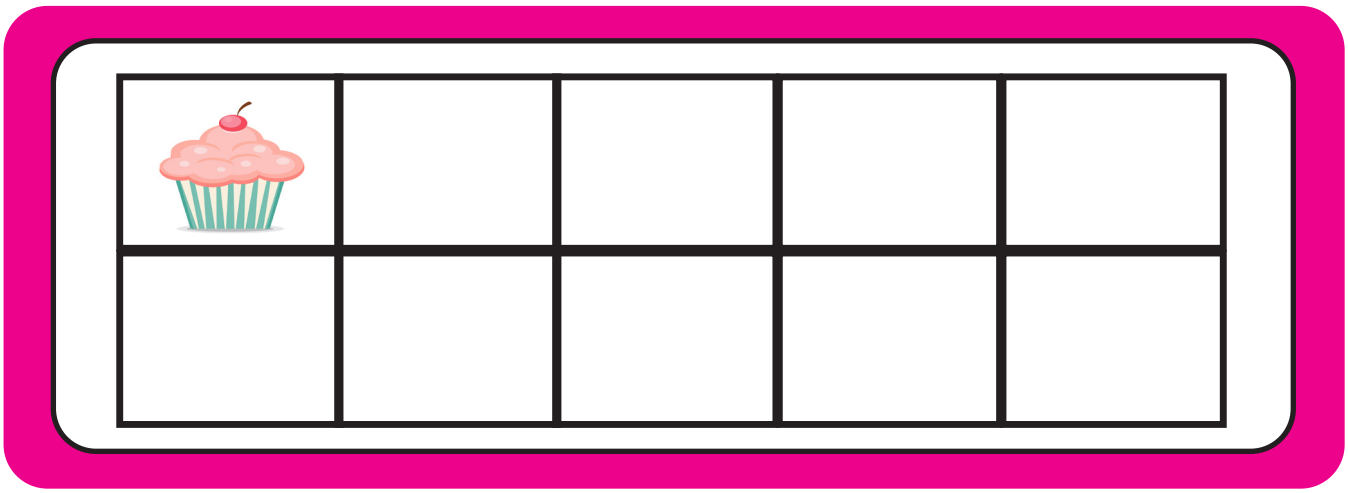

How many more to 7?

2	6	0

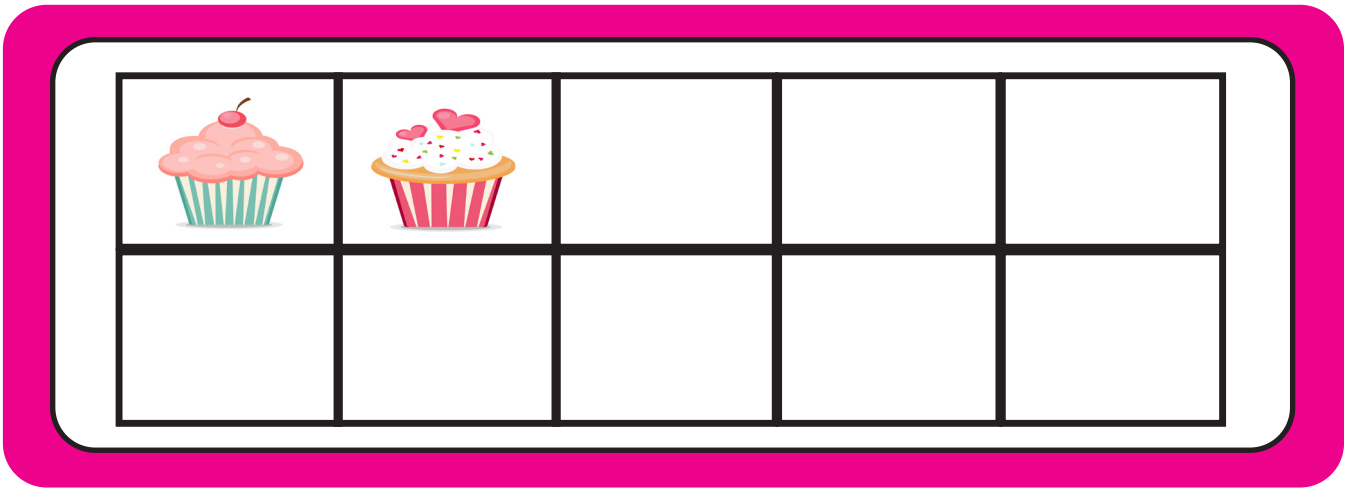

How many more to 7?

7	5	2

How many more to 7?

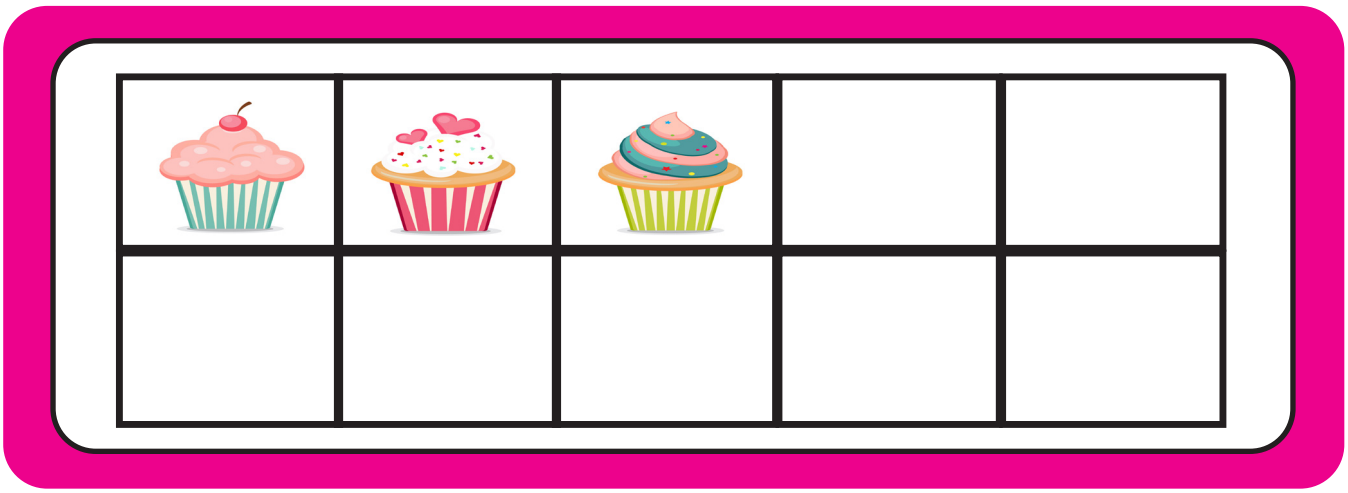

1	4	3

How many more to 7?

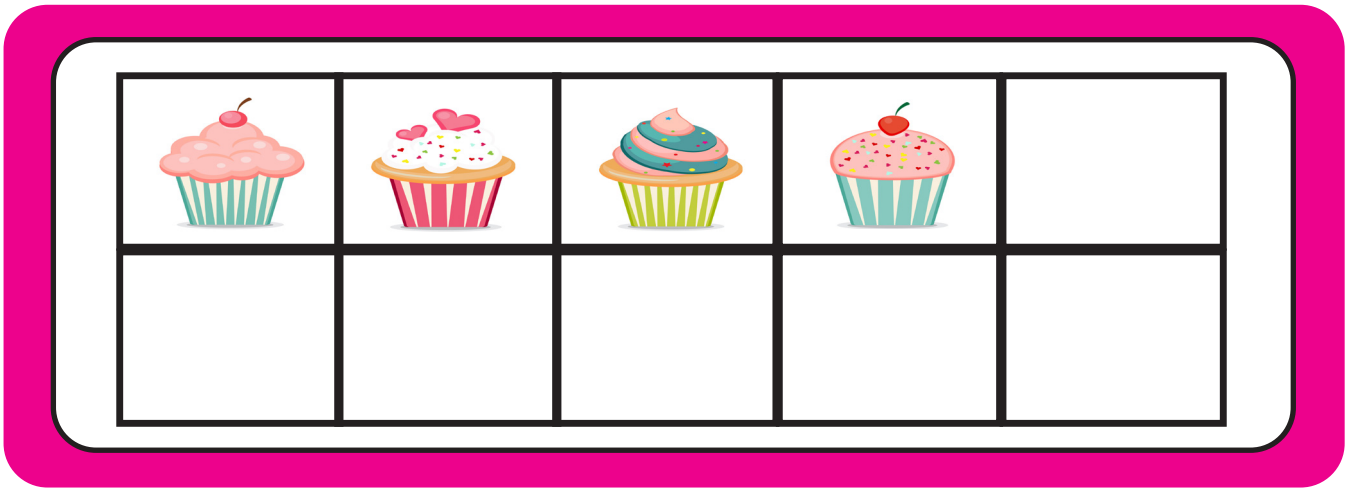

3	4	0

How many more to 7?

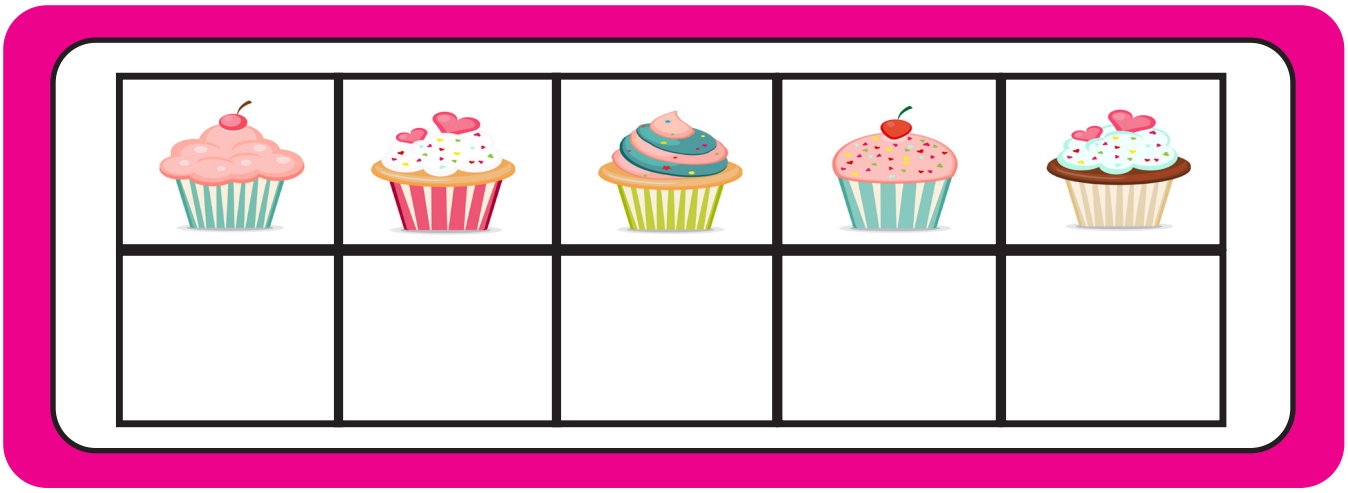

5	2	0

How many more to 7?

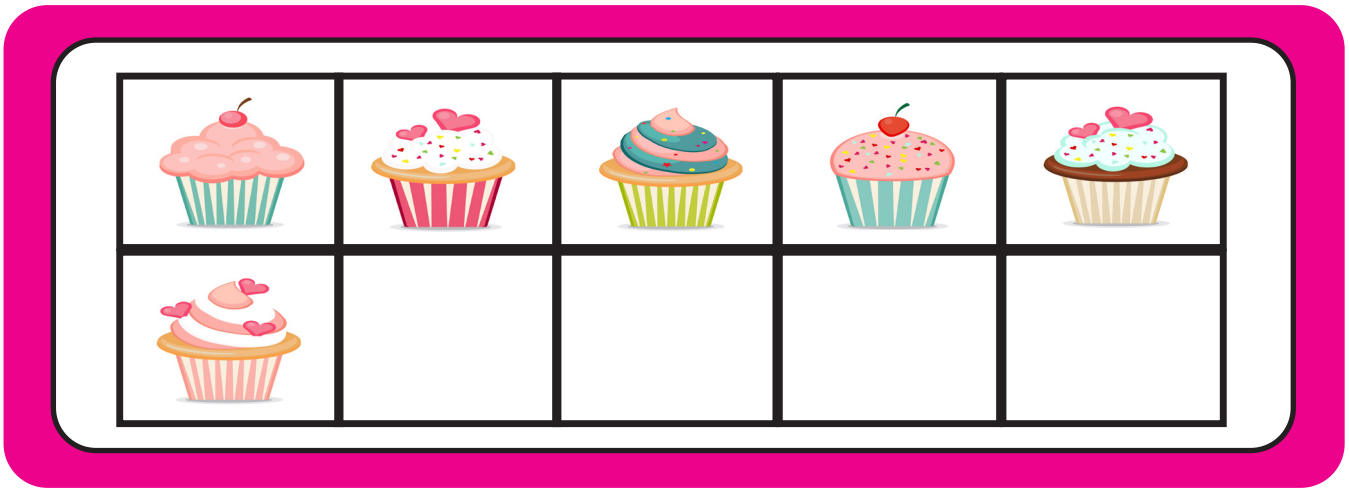

0	1	3

How many more to 7?

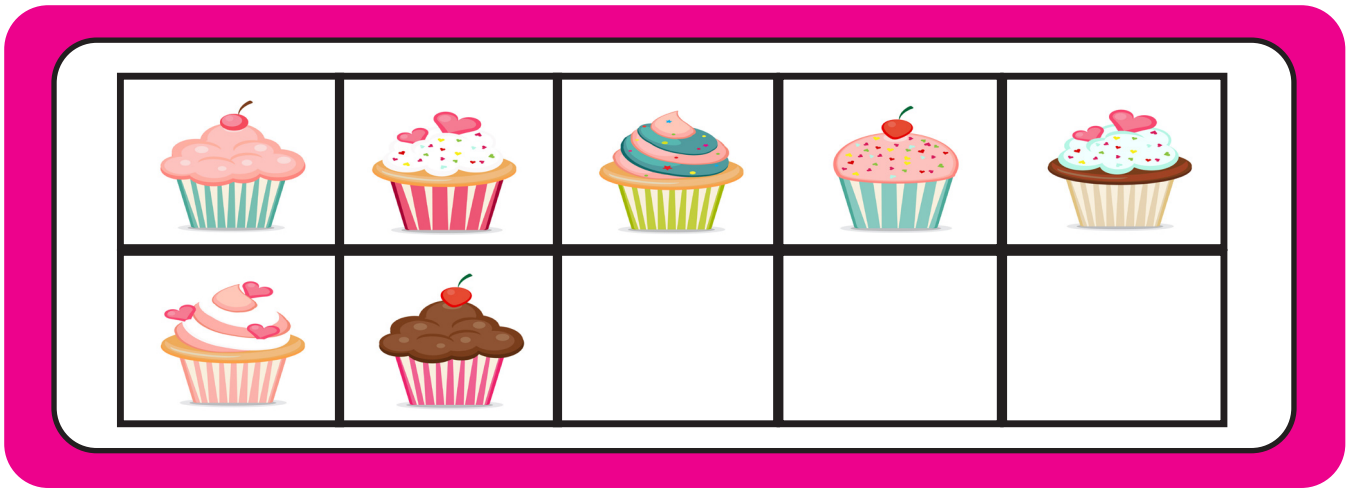

4	2	0

HÖW MANY

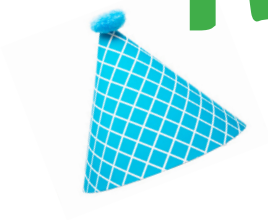

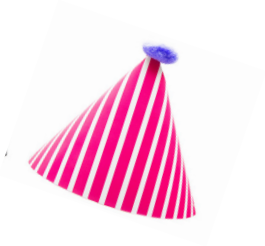

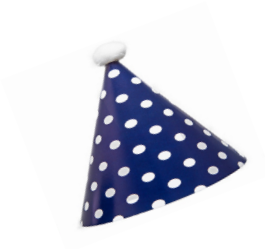

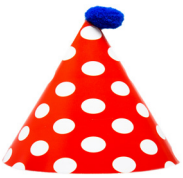

Möre tö

7?

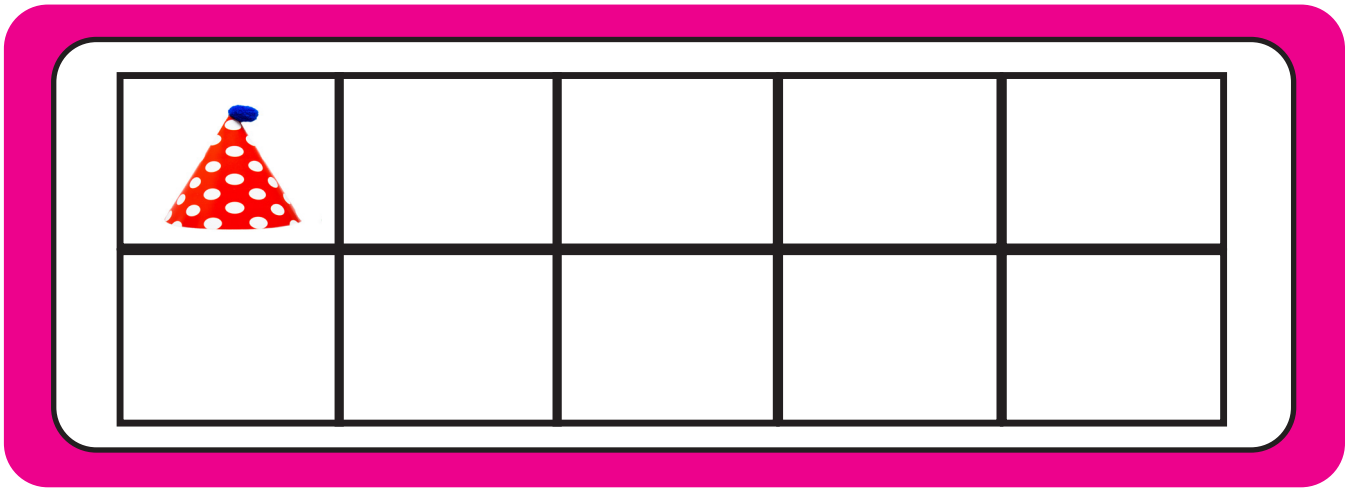

How many more to 7?

1	5	6

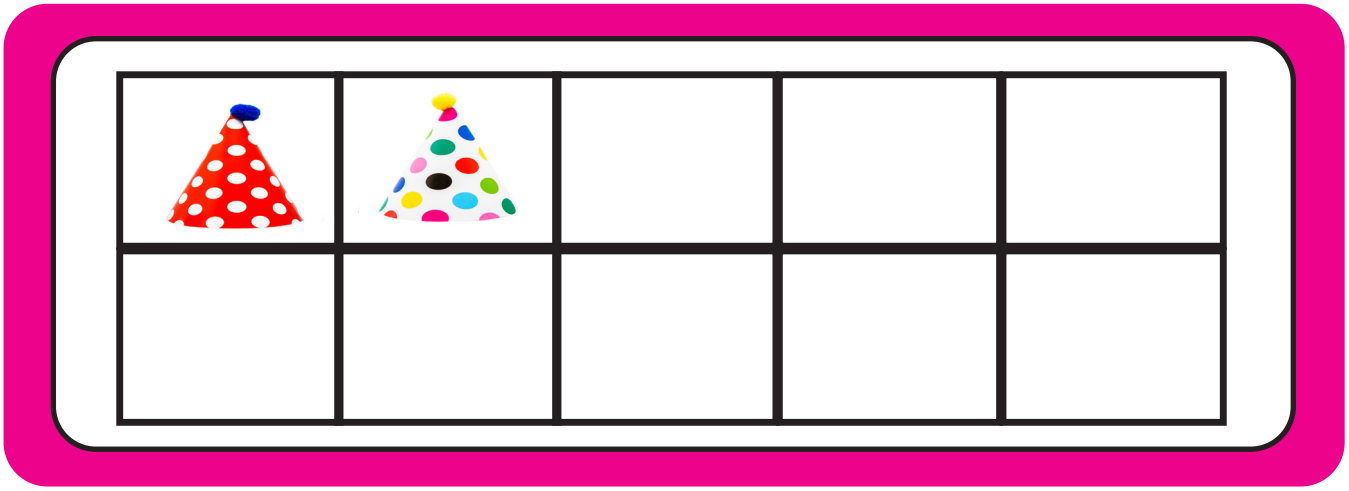

How many more to 7?

3	5	2

How many more to 7?

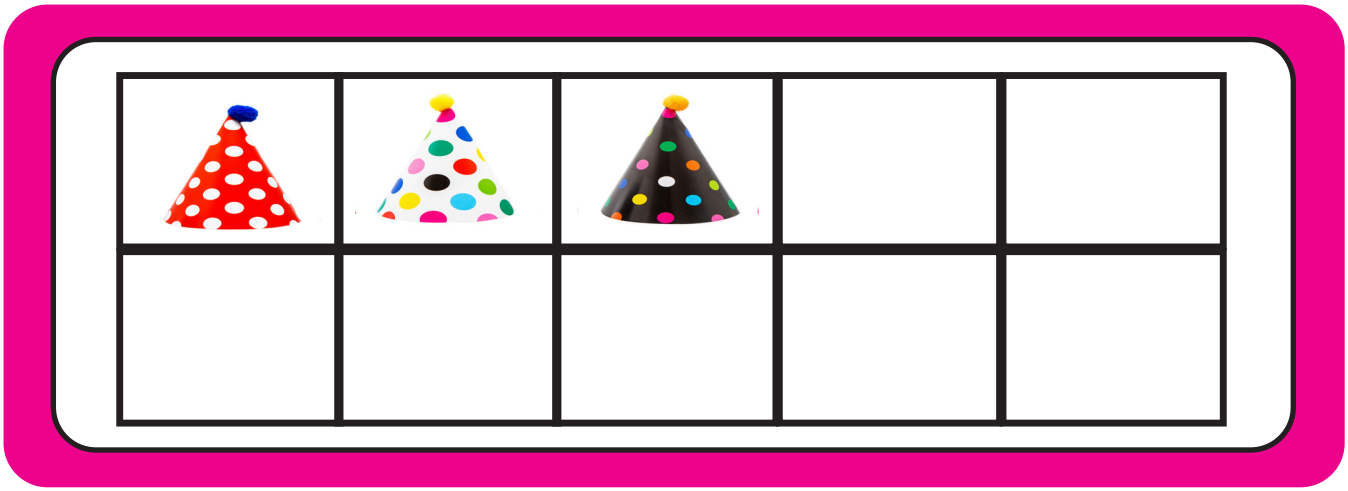

3	4	2

How many more to 7?

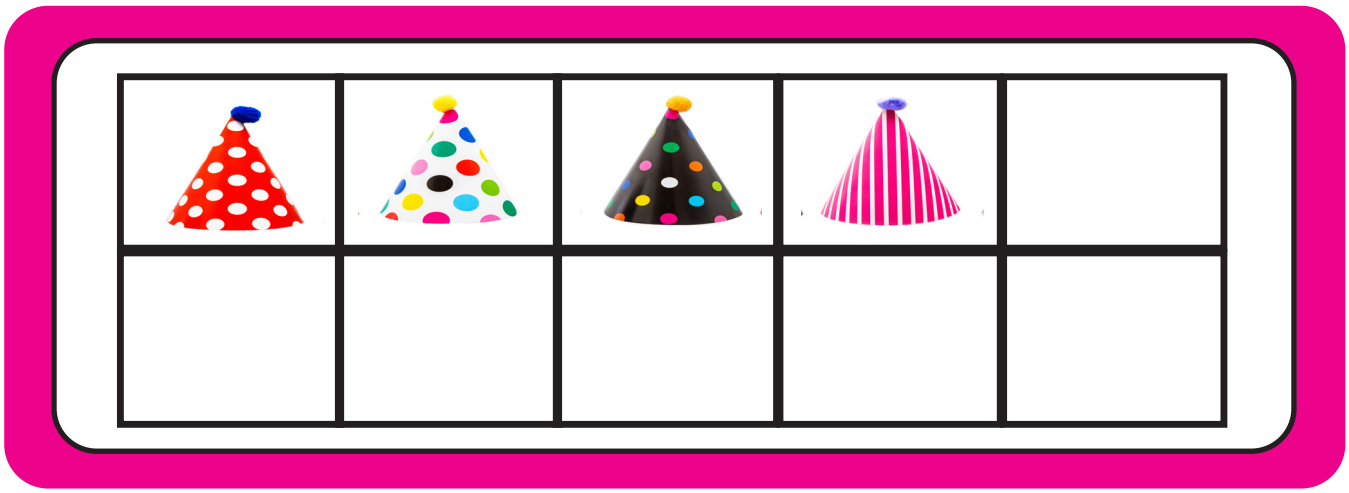

4	3	2

How many more to 7?

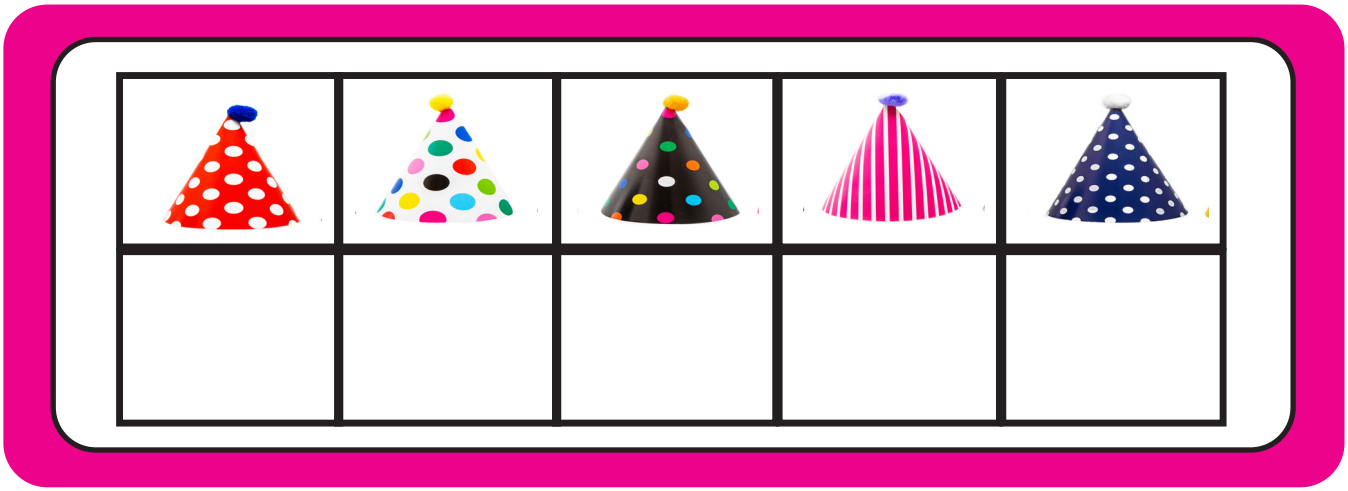

2	1	0

How many more to 7?

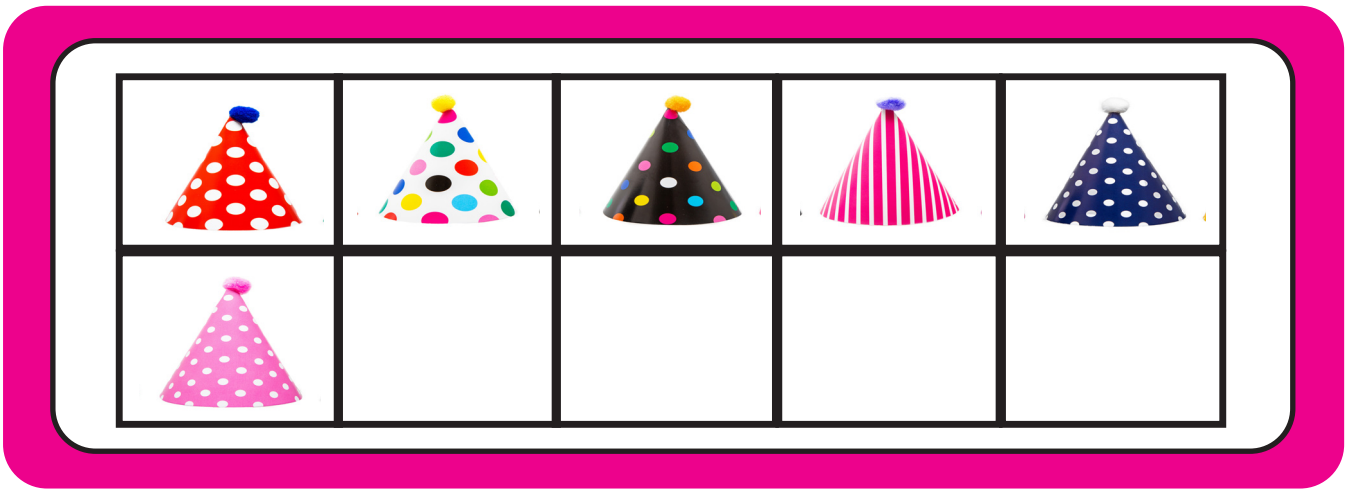

1	3	5

How many more to 7?

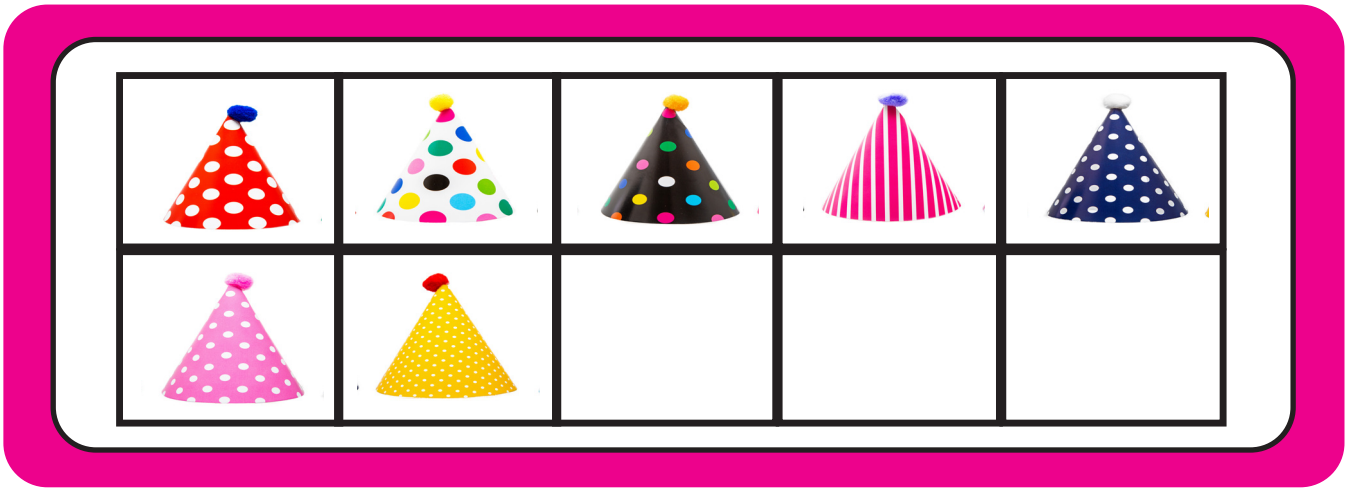

1	0	2

HÖW MANY

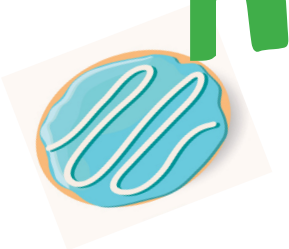

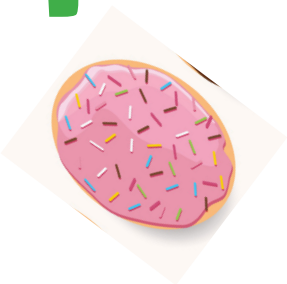

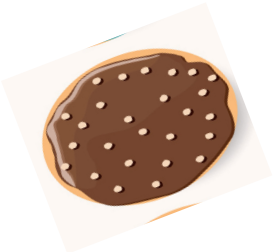

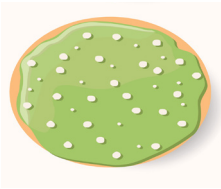

Möre tö

7?

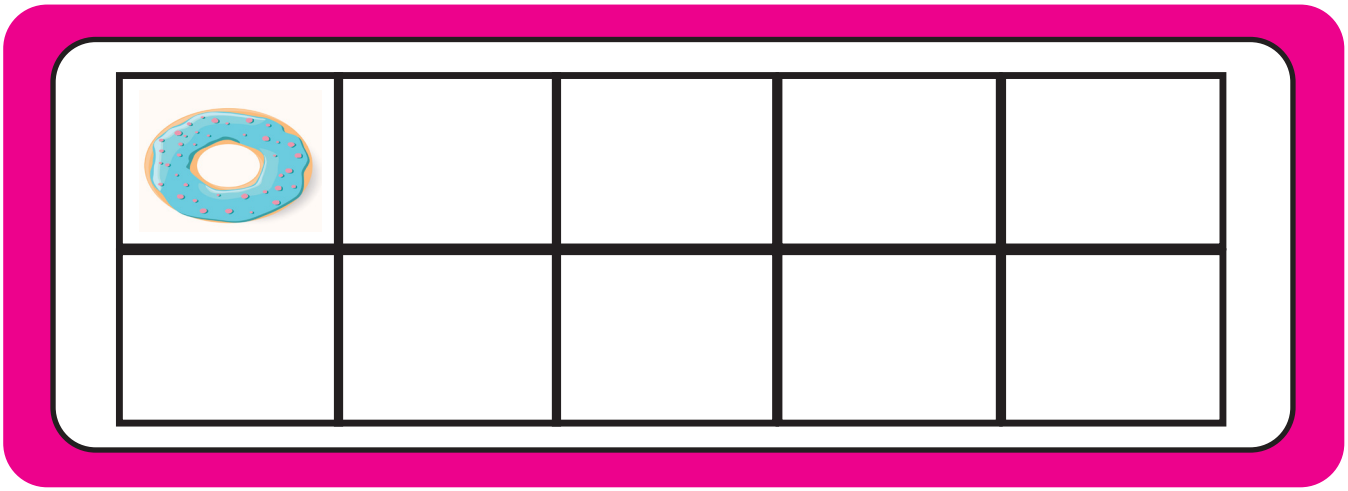

How many more to 7?

7	6	1

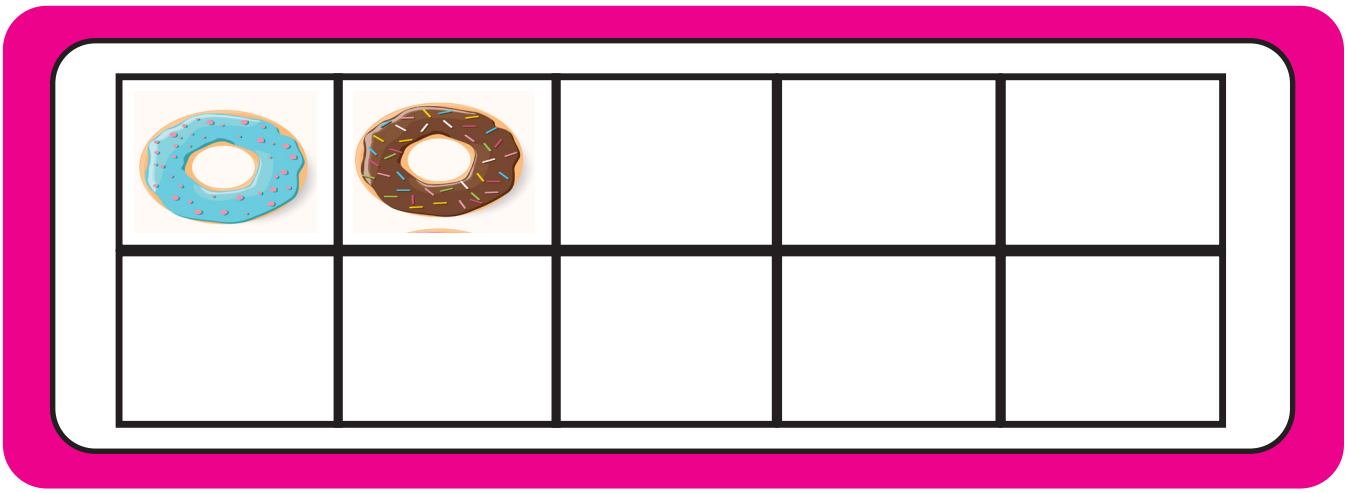

How many more to 7?

5	3	2

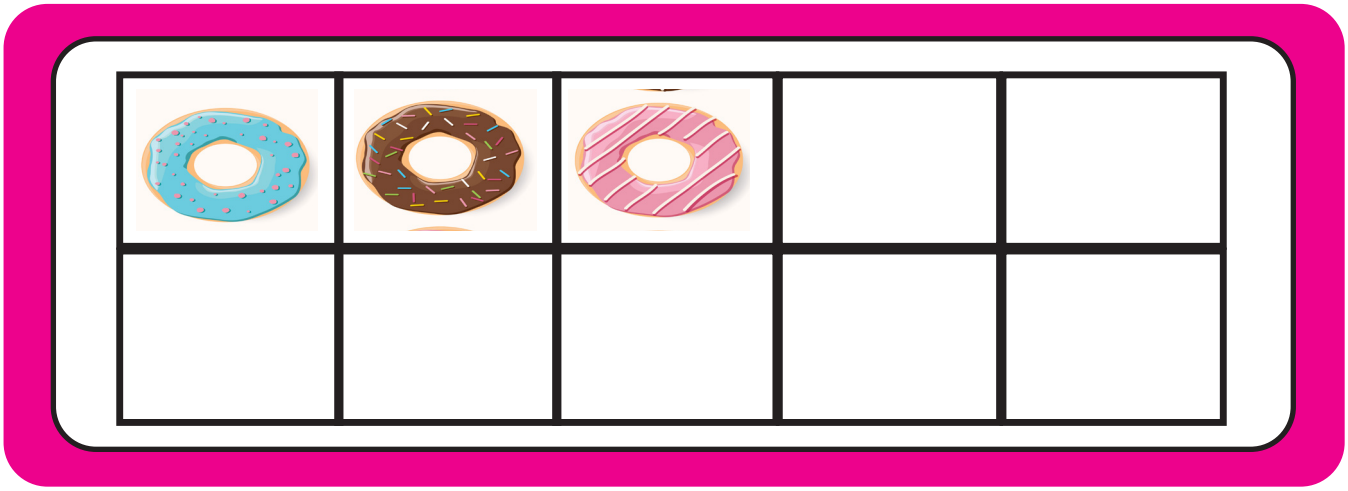

How many more to 7?

3	0	4

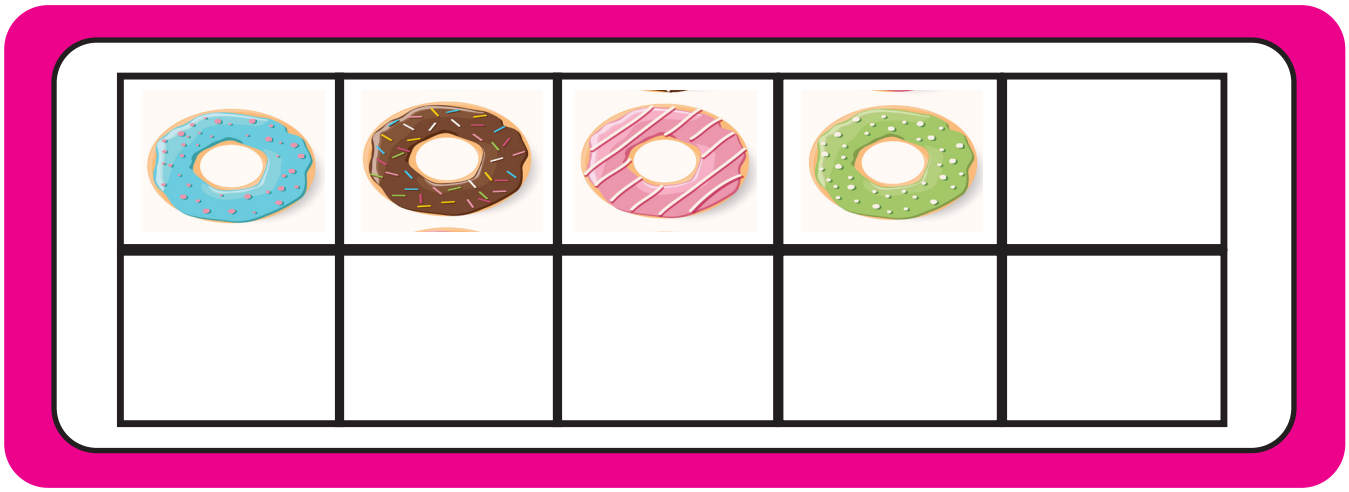

How many more to 7?

3	4	1

How many more to 7?

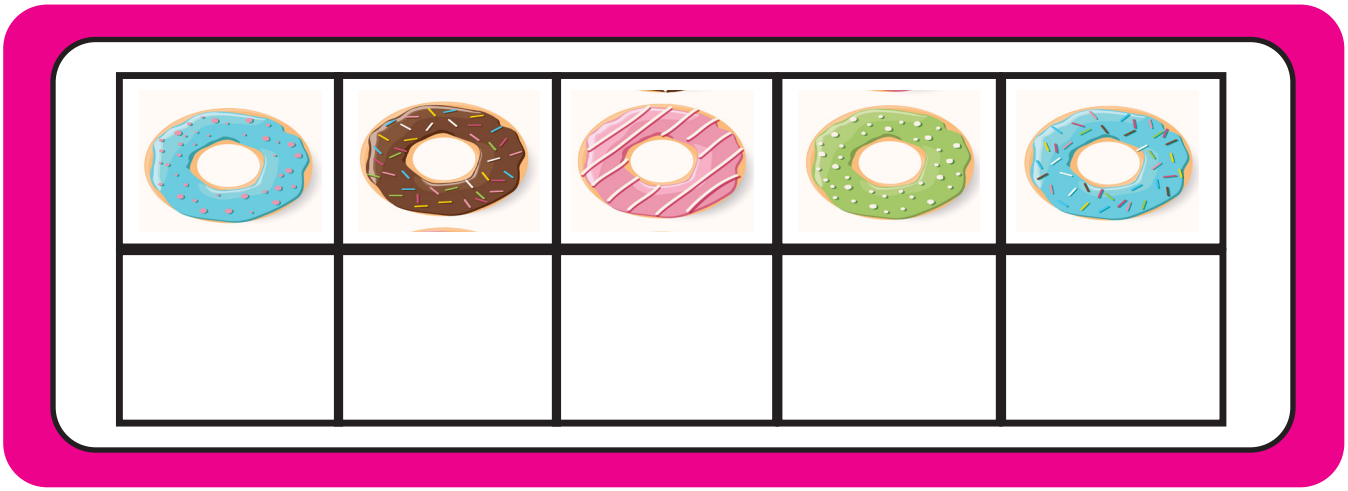

1	2	4

How many more to 7?

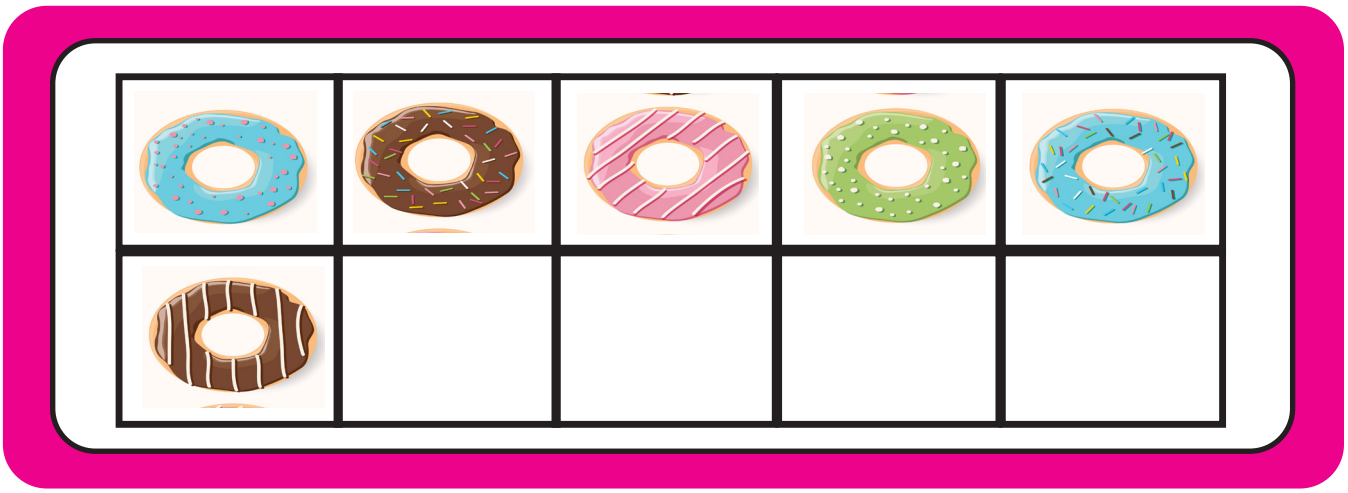

1	2	0

How many more to 7?

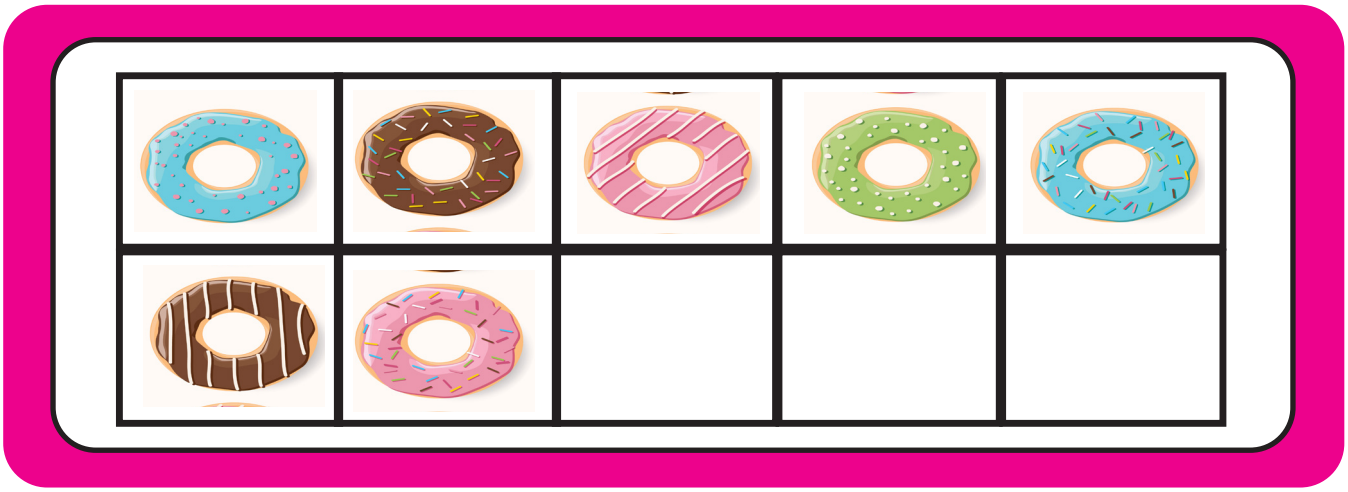

7	2	0

HÖW MANY

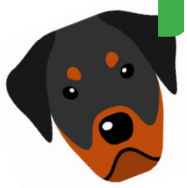

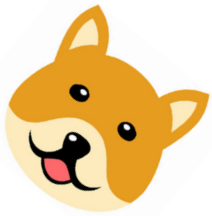

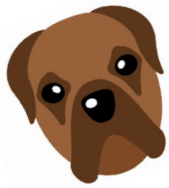

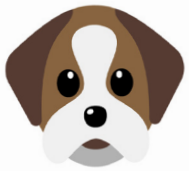

Möre tö

7?

How many more to 7?

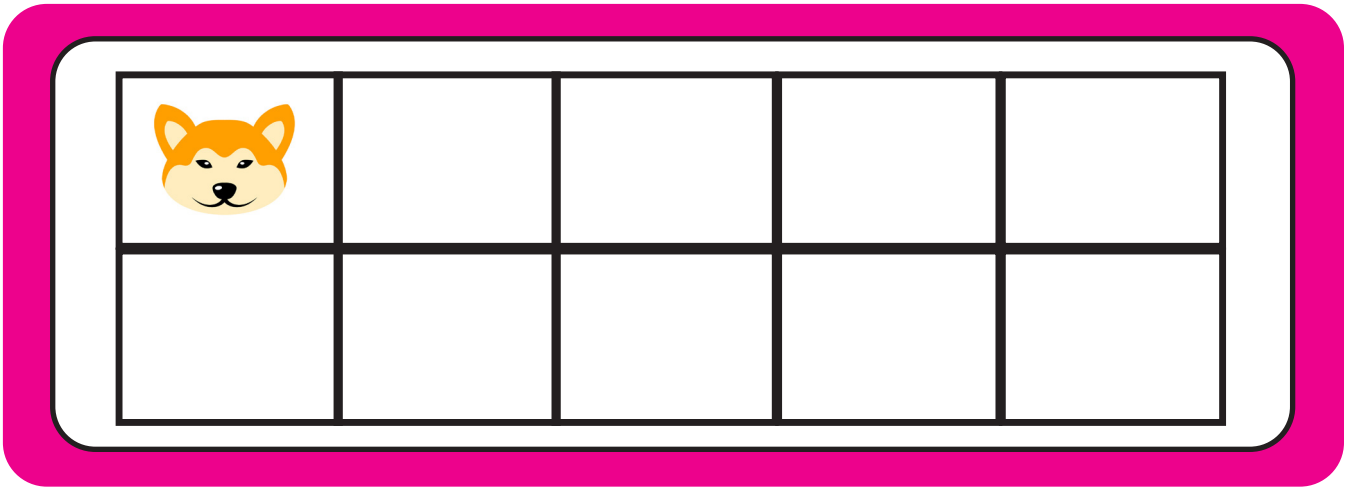

7	6	1

How many more to 7?

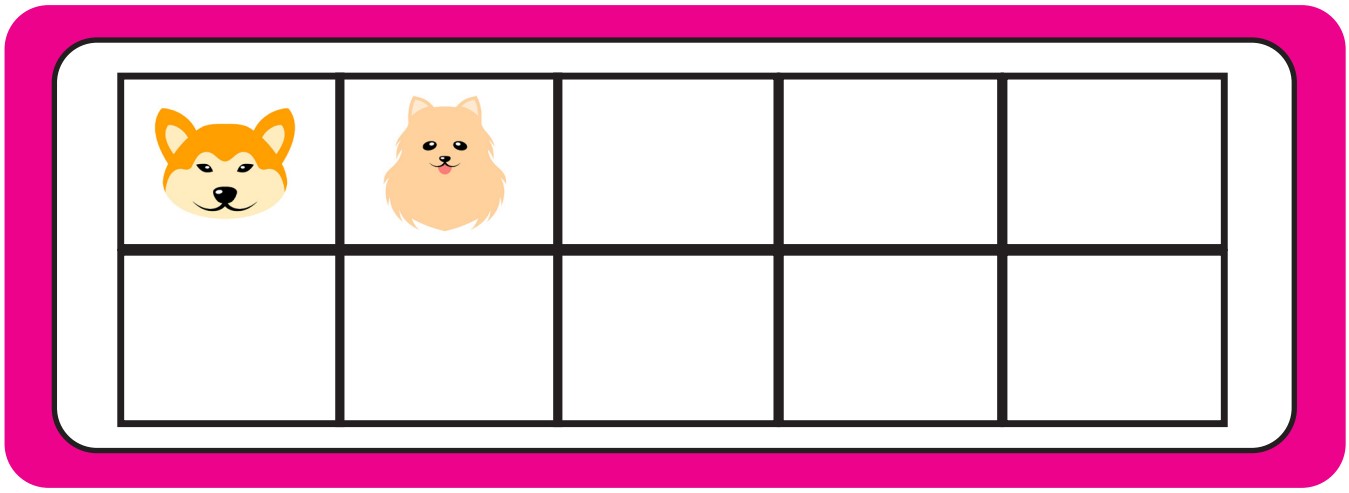

6	5	2

How many more to 7?

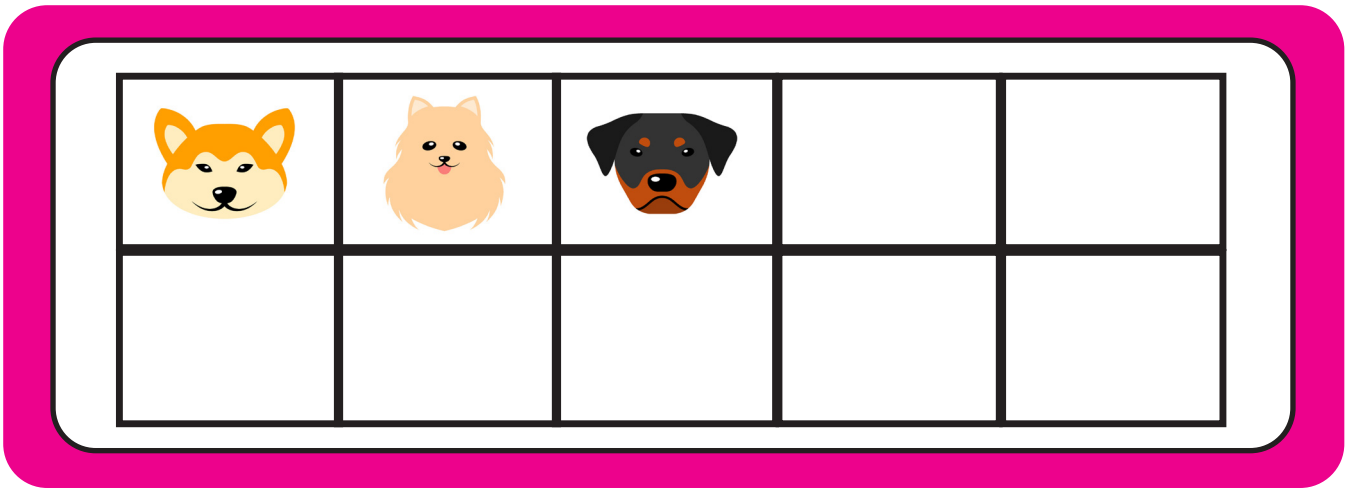

3	6	4

How many more to 7?

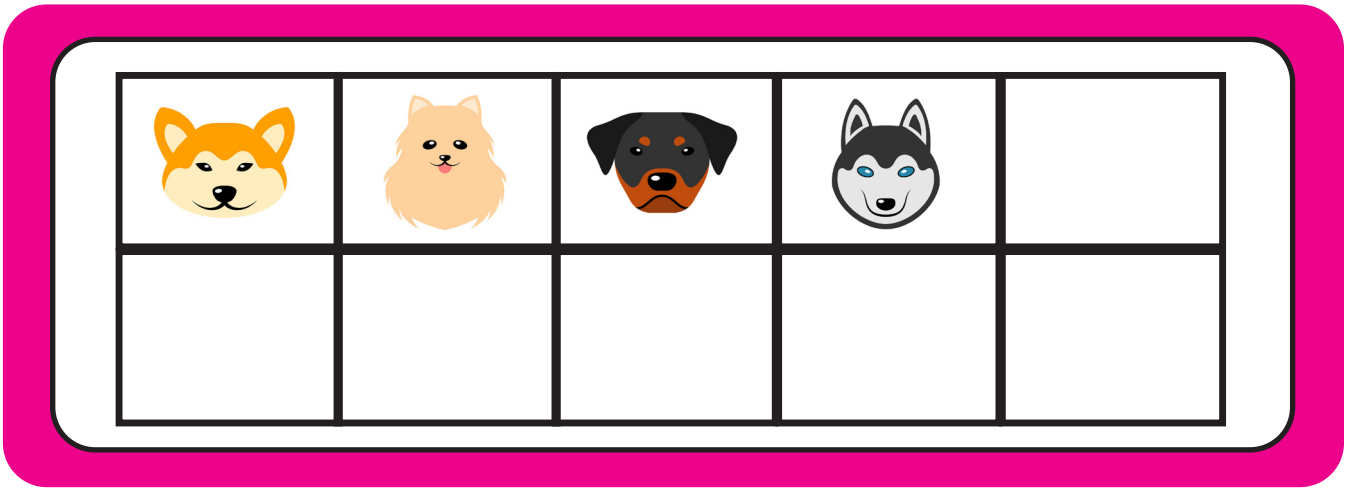

4	3	2

How many more to 7?

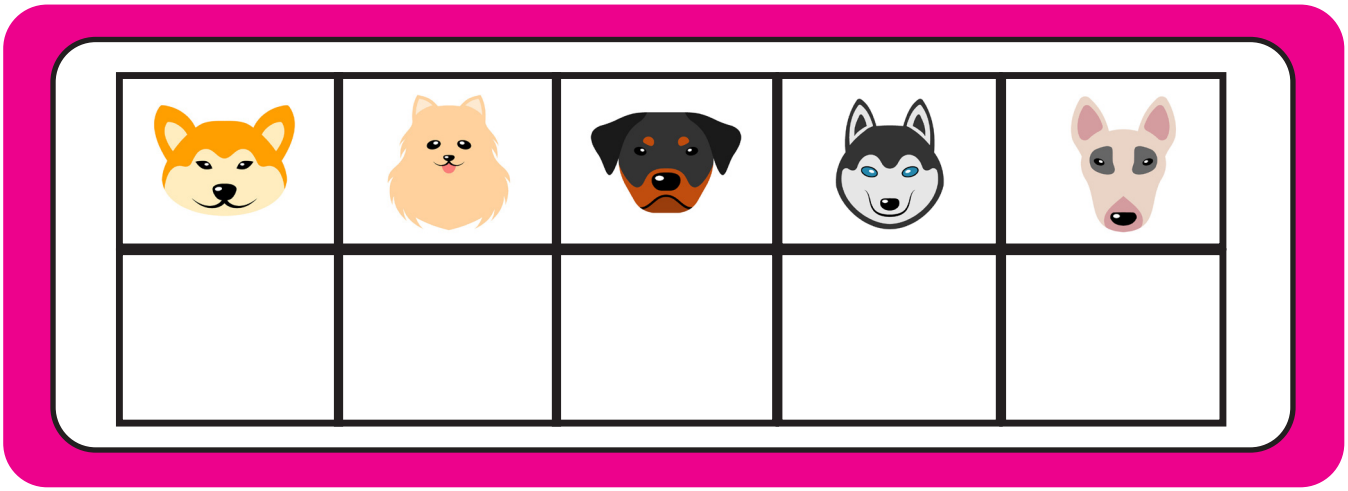

0	5	2

How many more to 7?

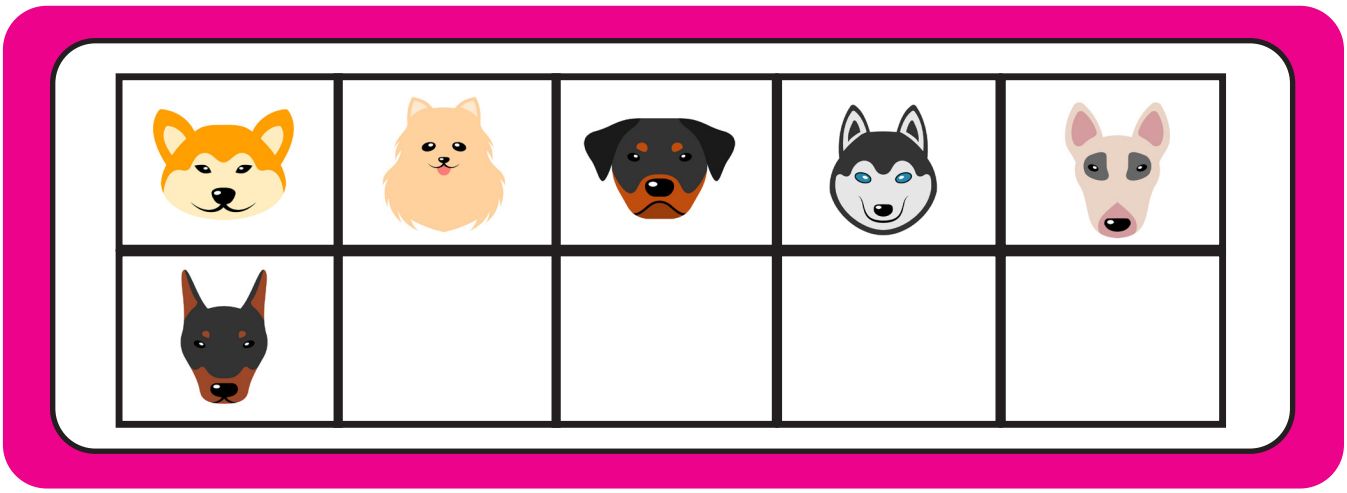

1	0	2

How many more to 7?

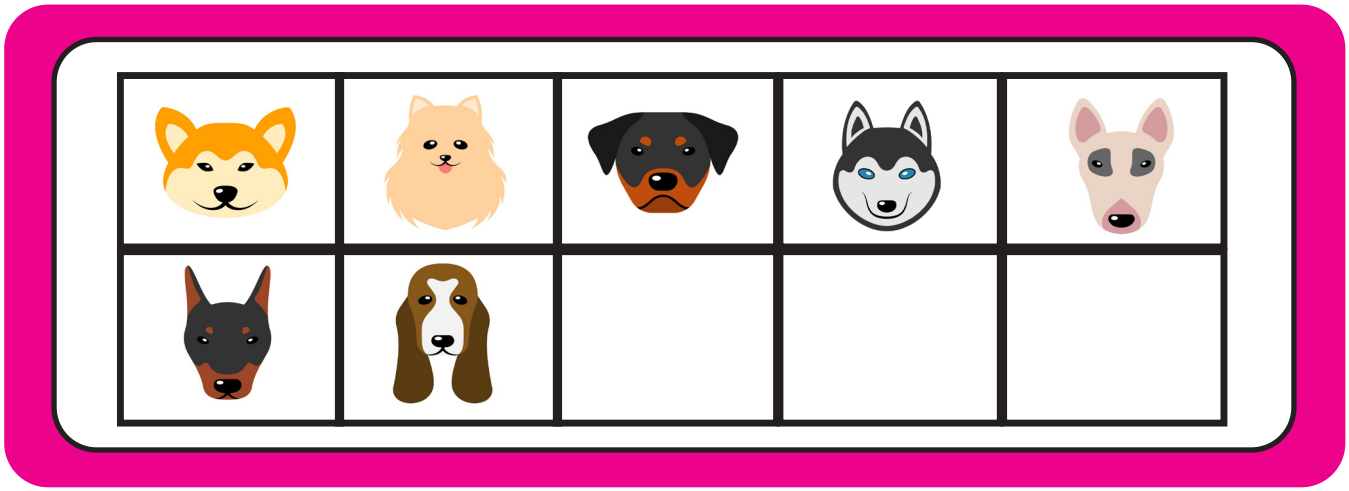

7	0	1

HÖW MANY

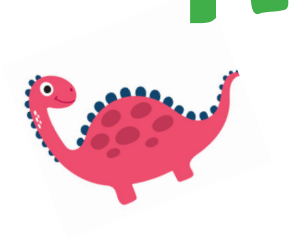

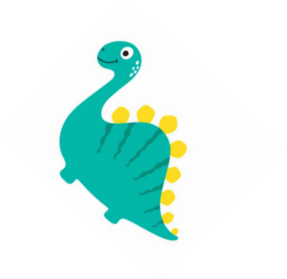

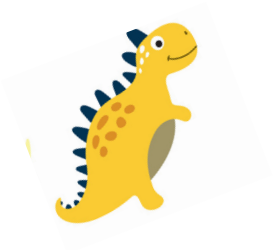

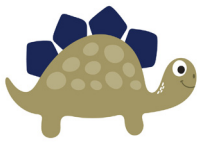

Möre tö

7?

How many more to 7?

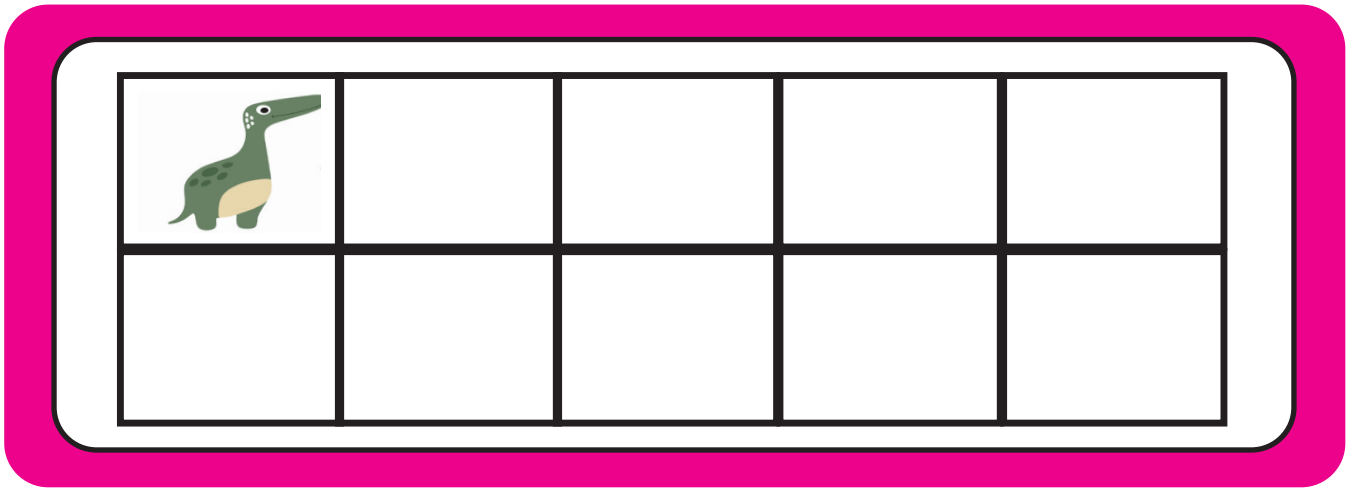

1	6	5

How many more to 7?

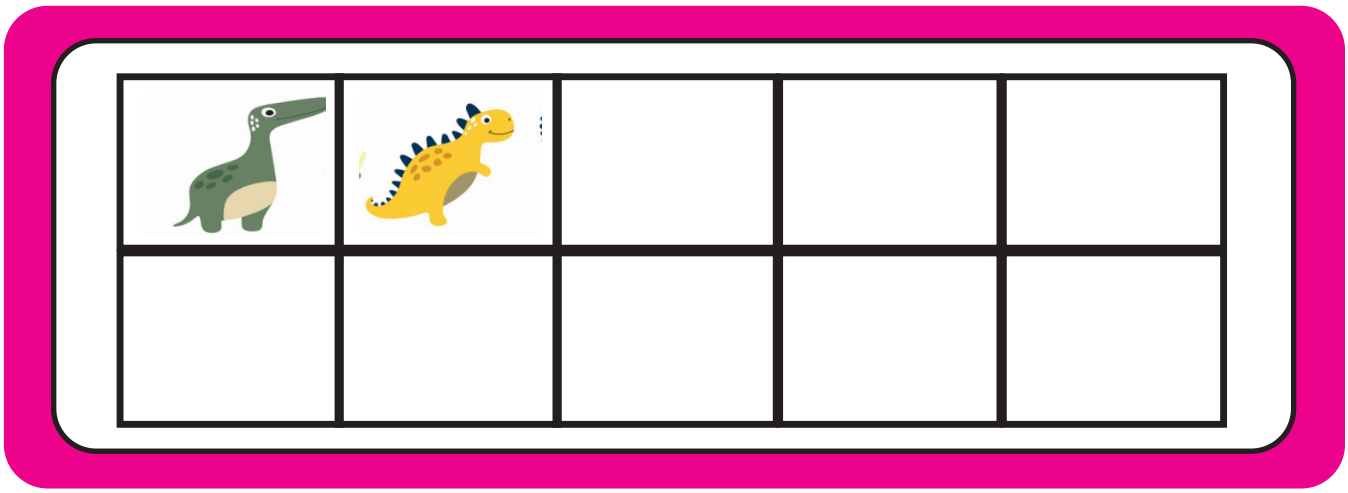

5	1	2

How many more to 7?

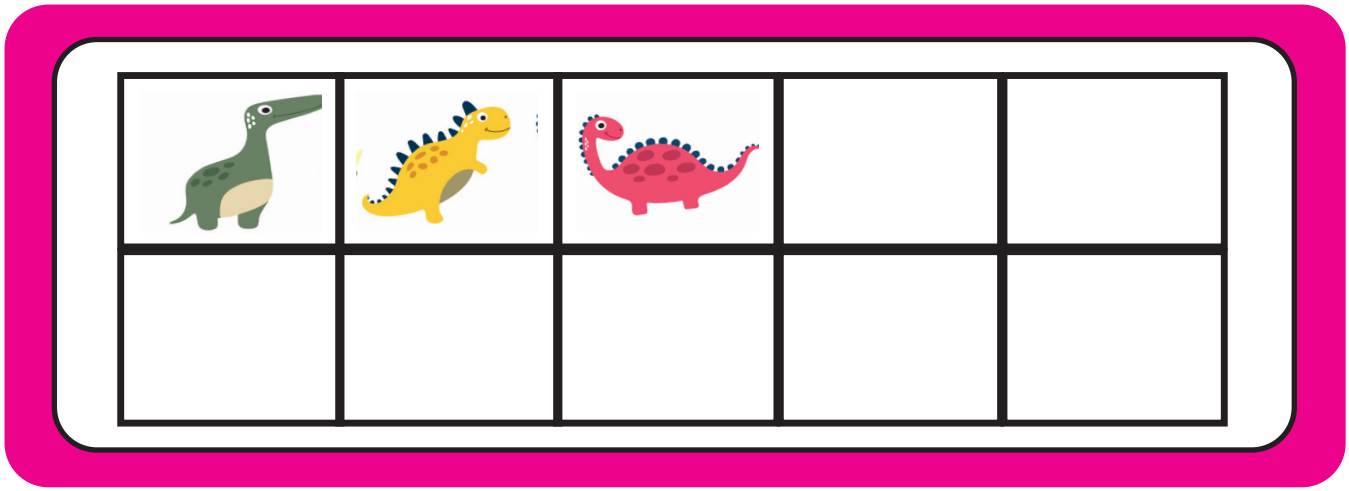

6	4	3

How many more to 7?

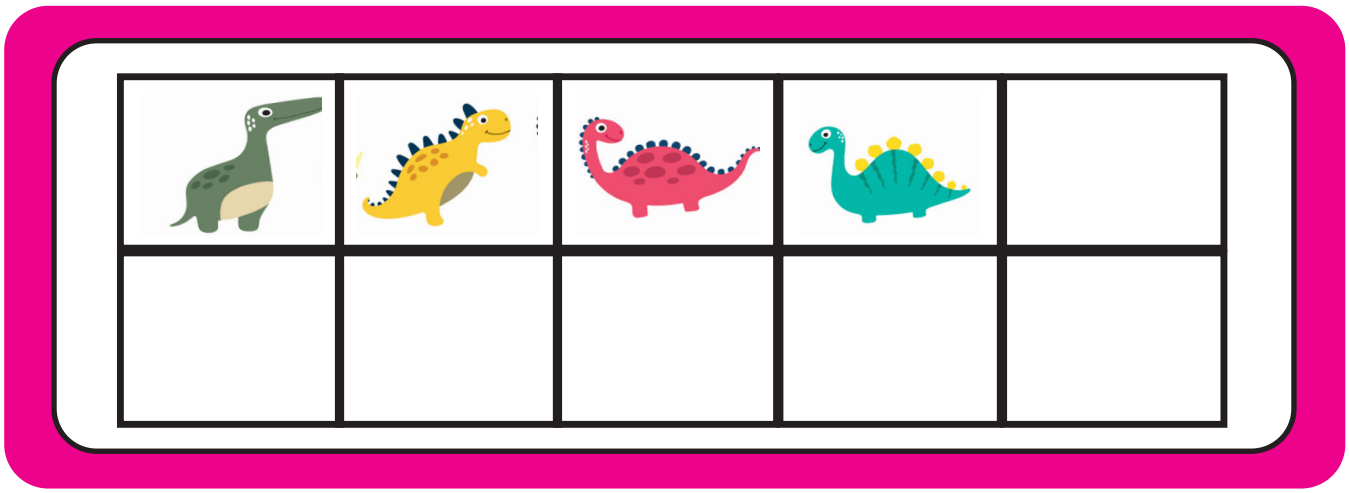

4	6	3

How many more to 7?

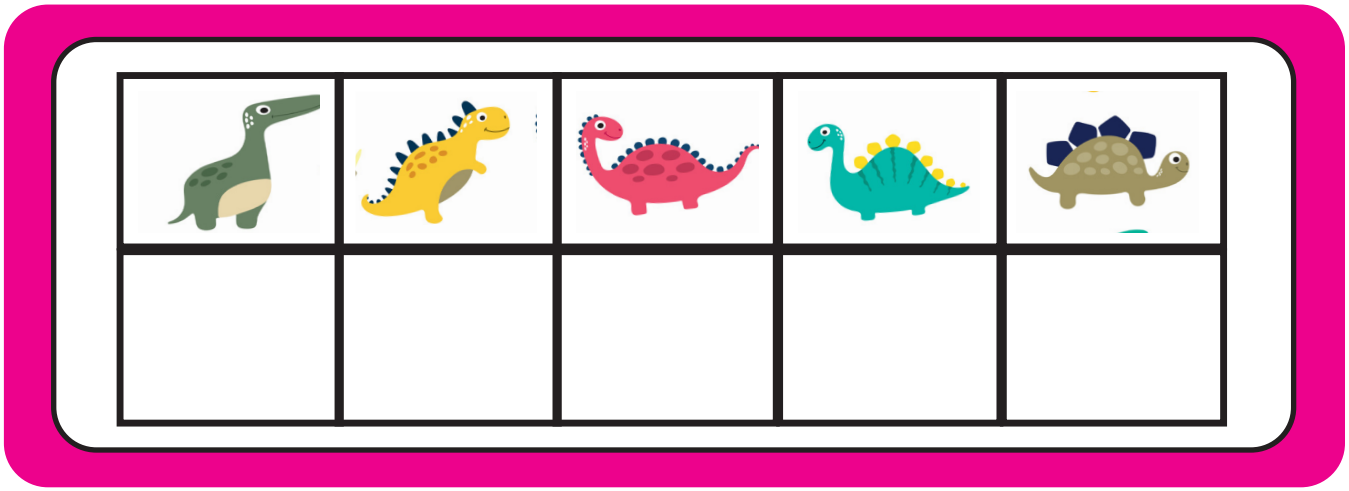

1	5	2

How many more to 7?

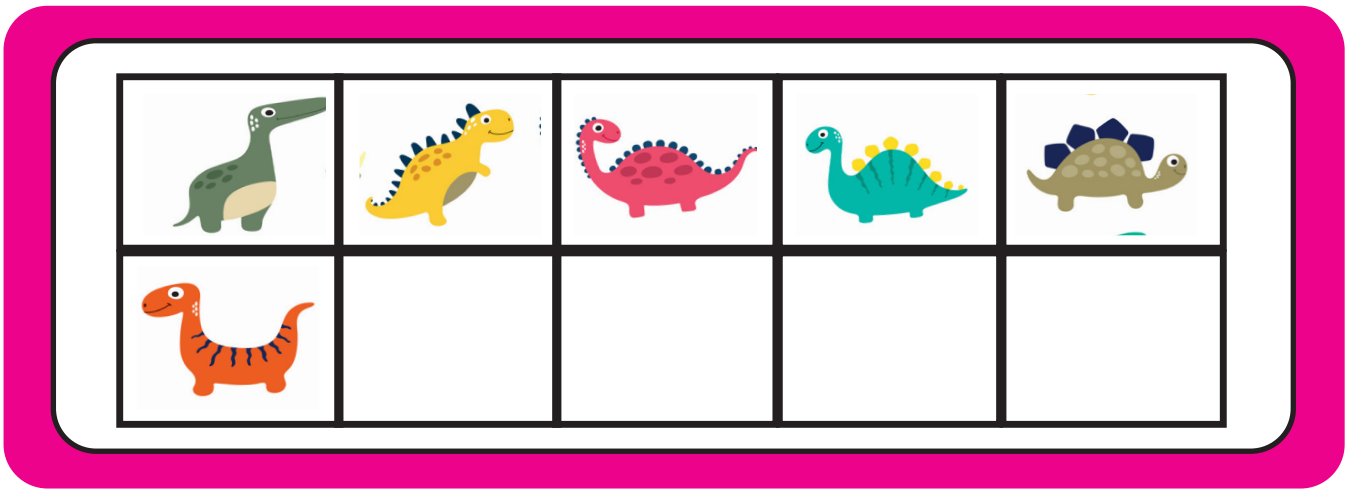

0	1	2

How many more to 7?

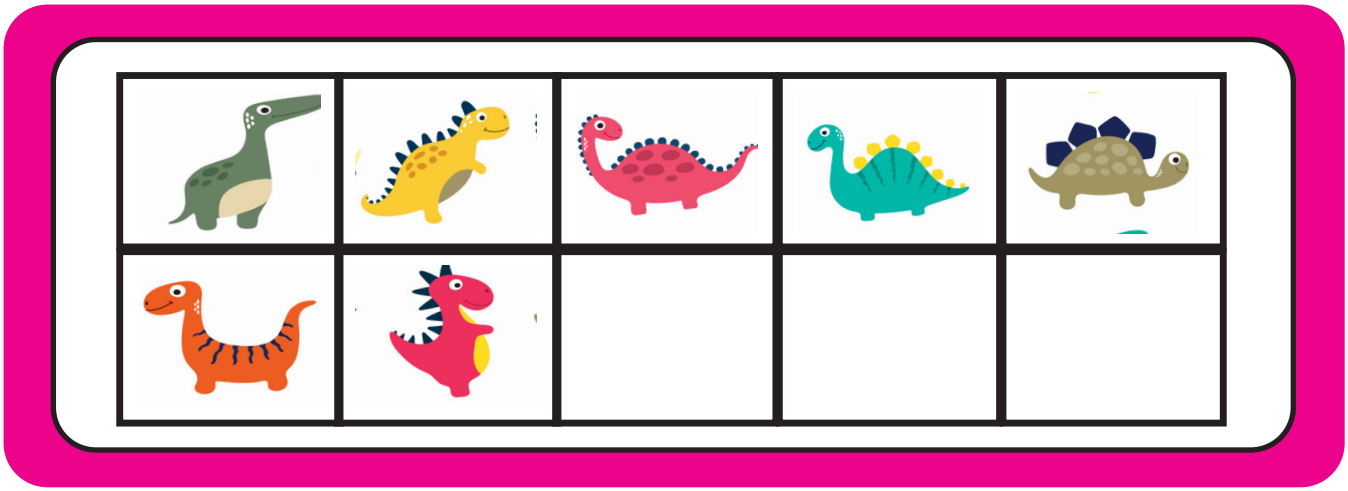

0	1	3

HÖW MANY

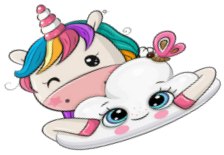

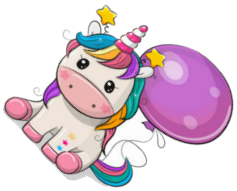

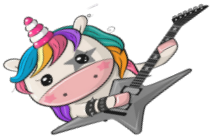

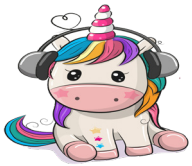

Möre tö

7?

How many more to 7?

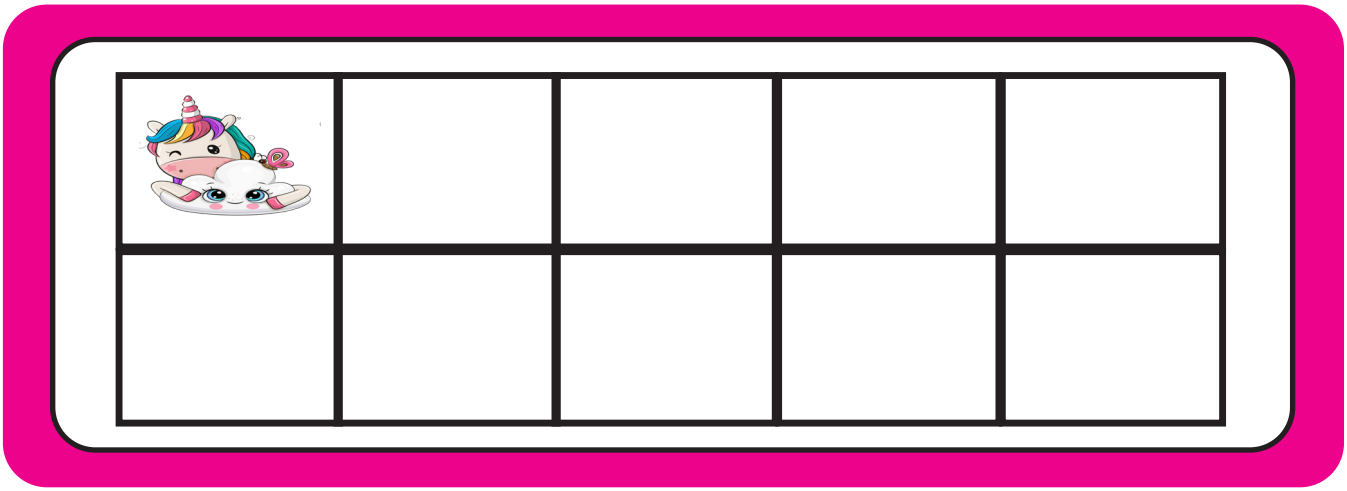

1	6	5

How many more to 7?

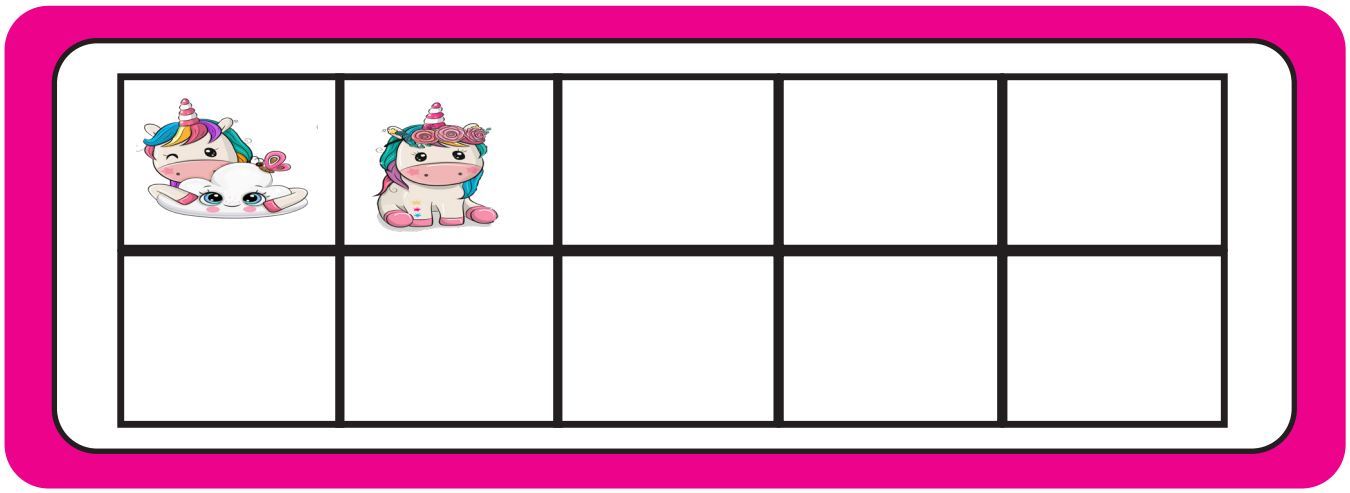

0	5	2

How many more to 7?

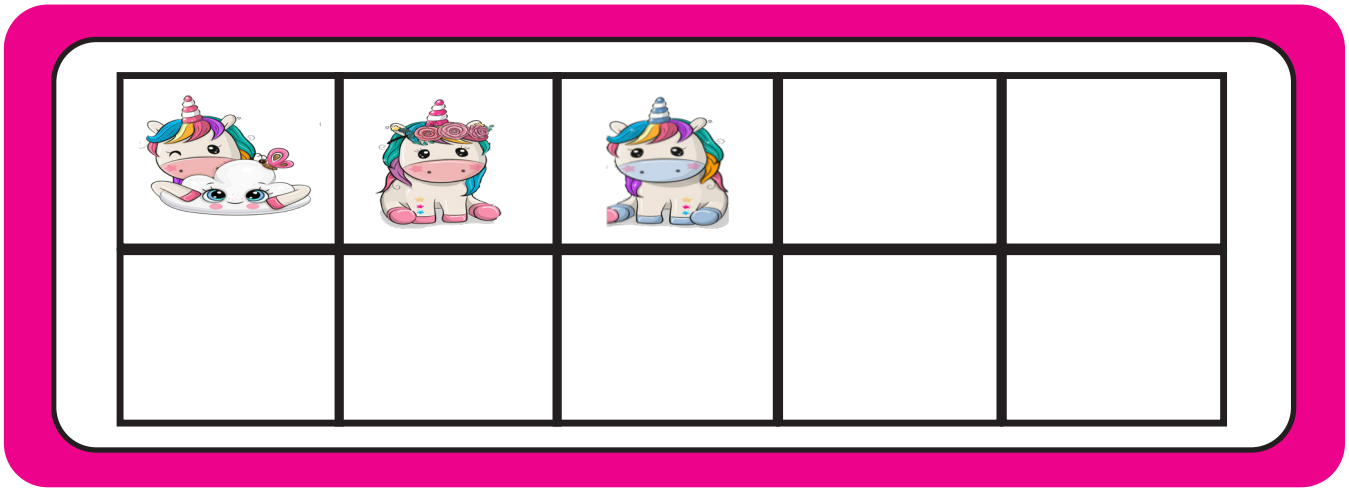

6	4	3

How many more to 7?

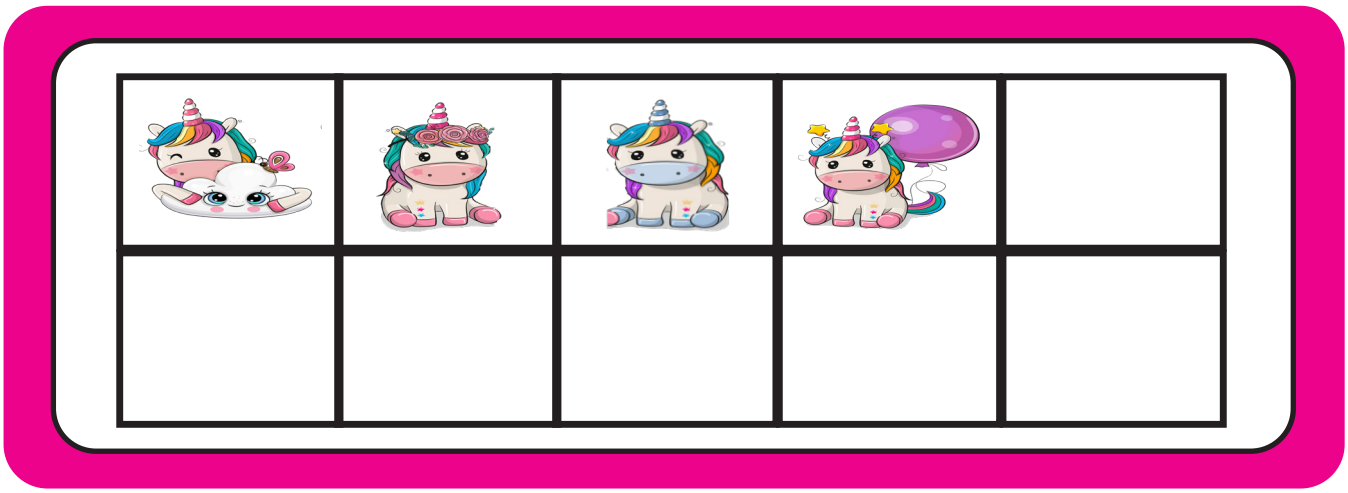

4	3	0

How many more to 7?

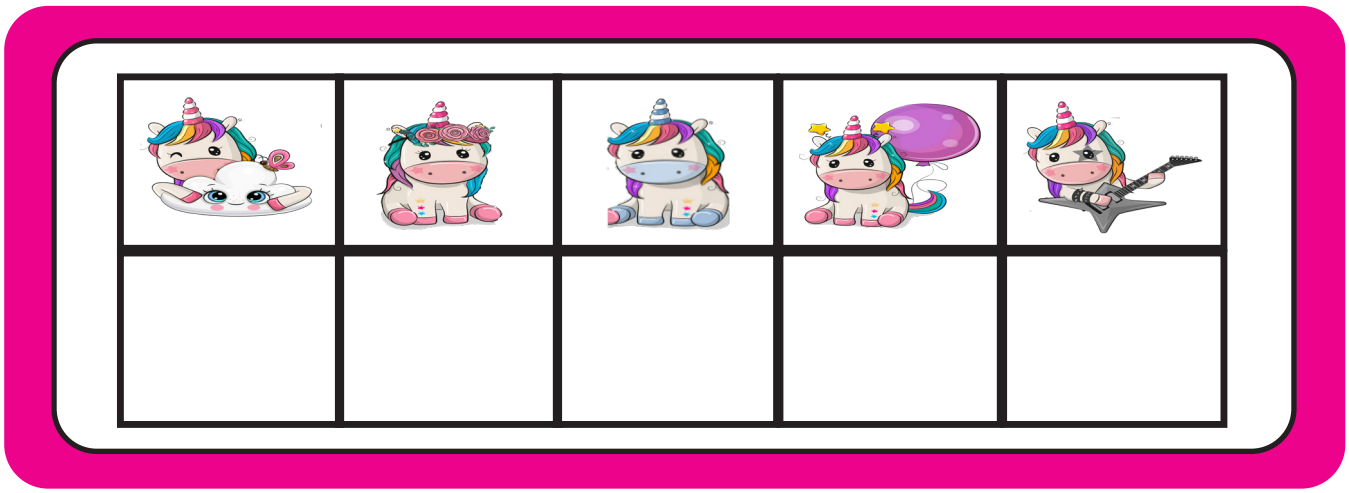

1	2	5

How many more to 7?

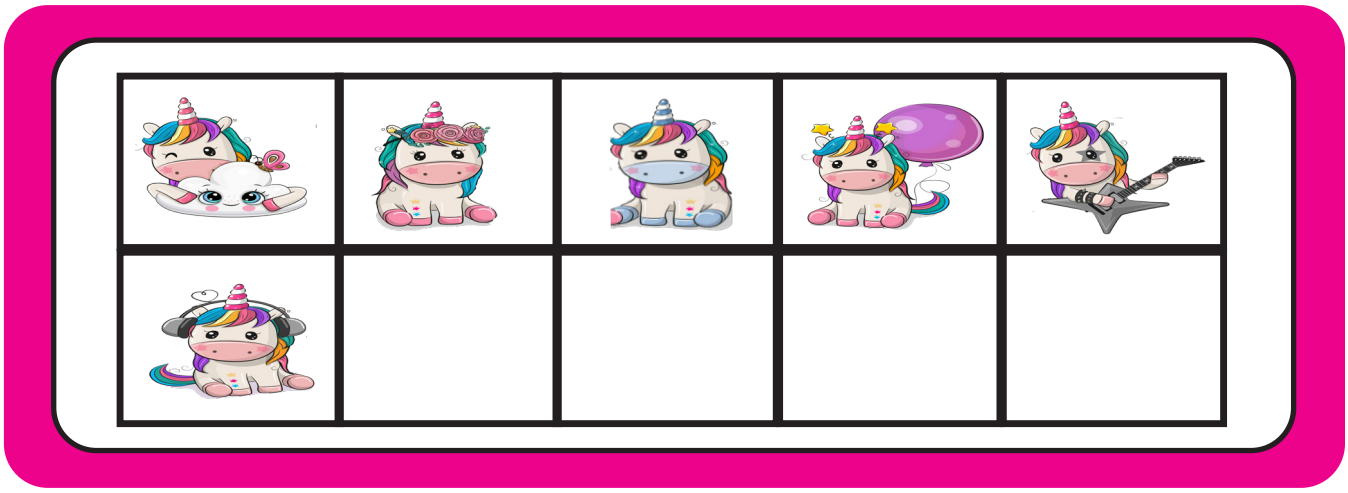

5	1	2

How many more to 7?

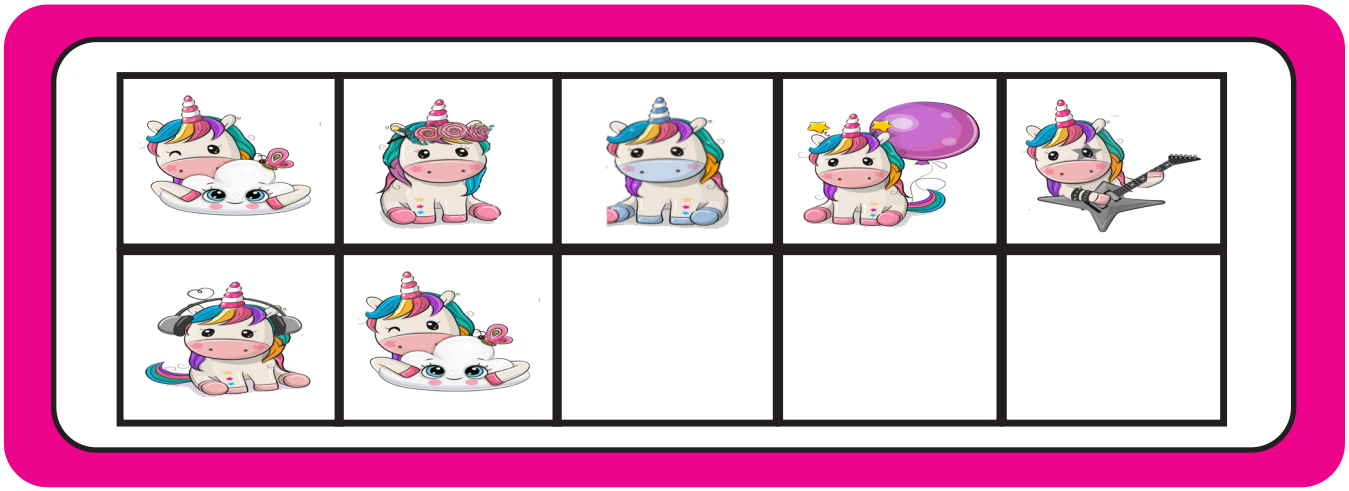

5	7	0

HÖW MANY

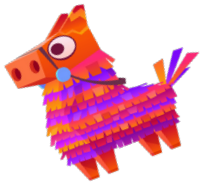

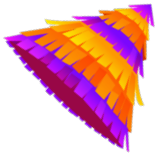

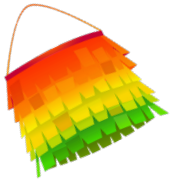

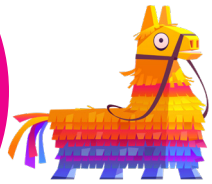

Möre tö

7?

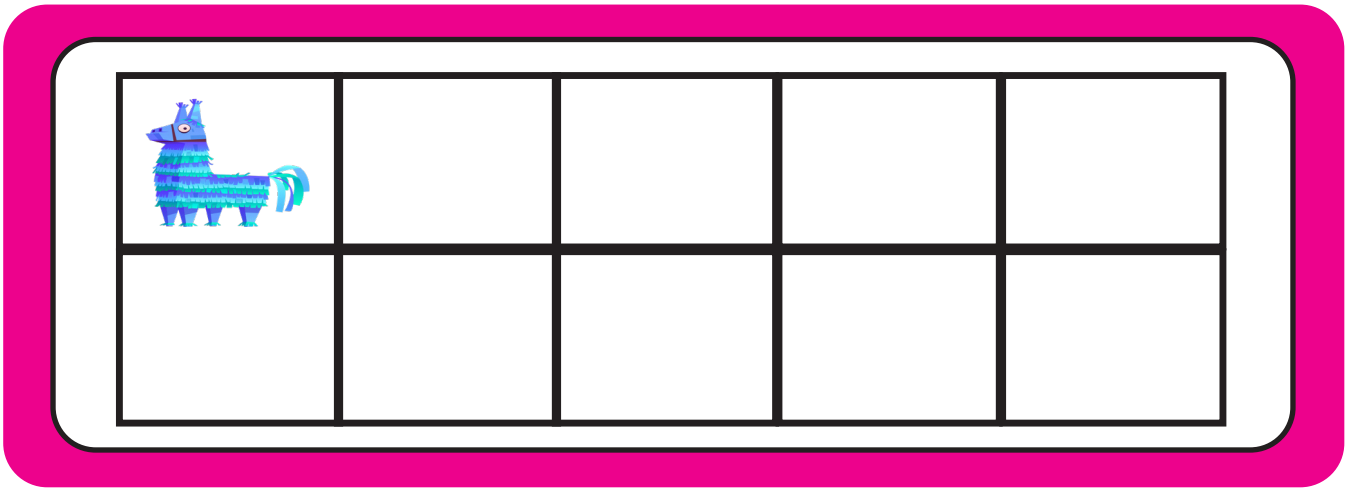

How many more to 7?

2	1	6

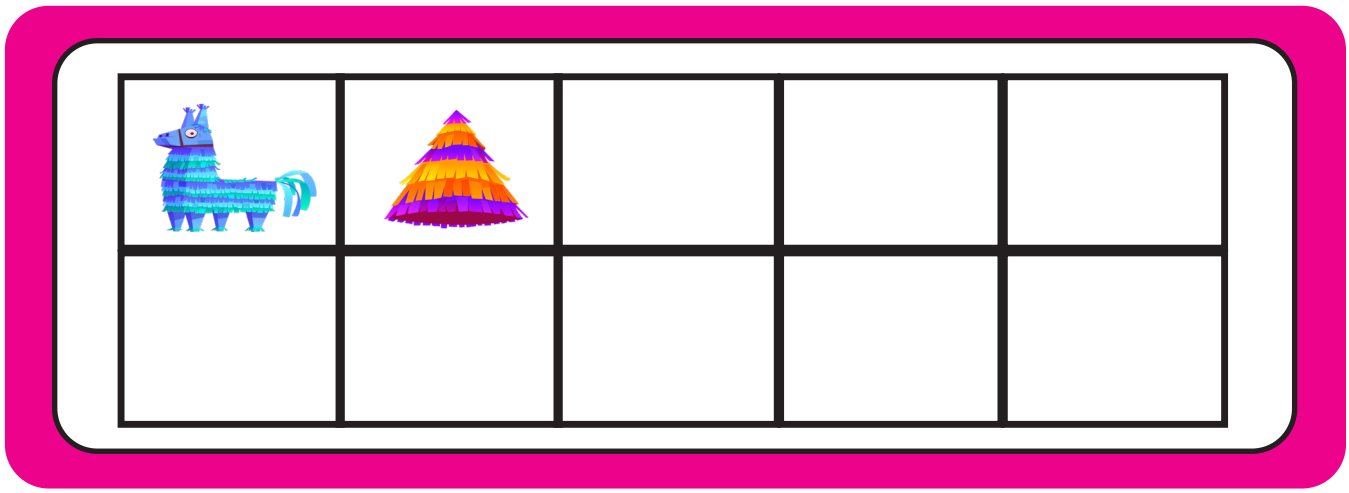

How many more to 7?

5	1	4

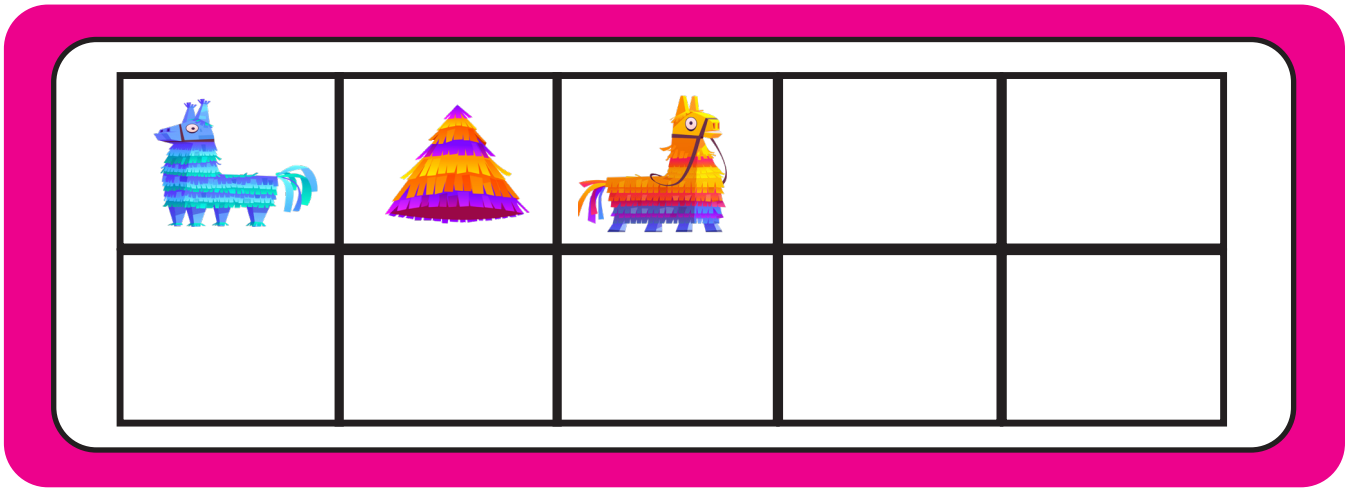

How many more to 7?

6	4	3

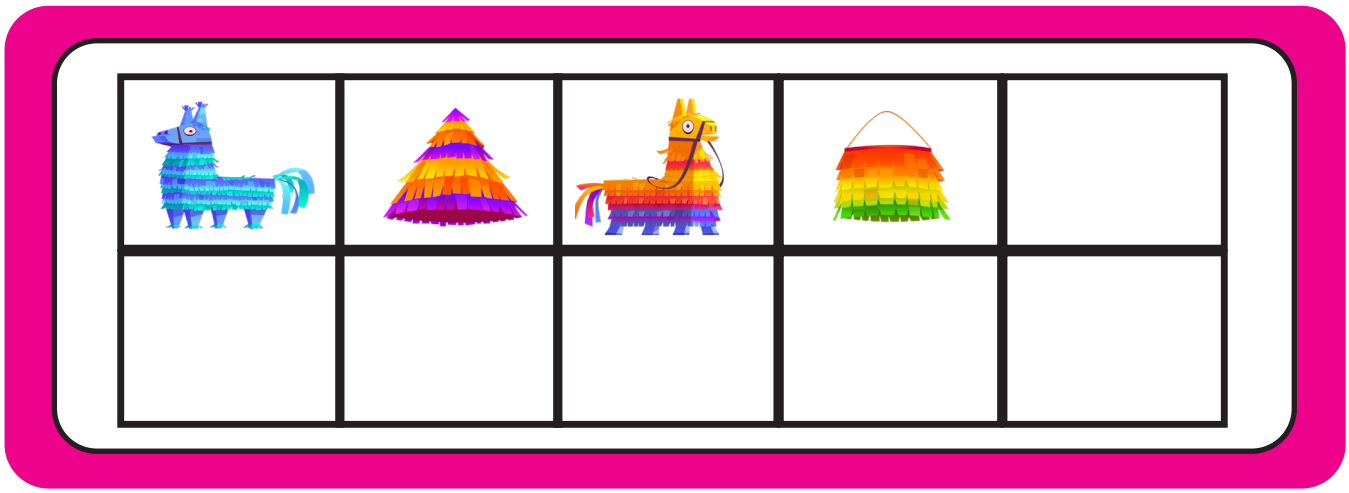

How many more to 7?

4	6	3

How many more to 7?

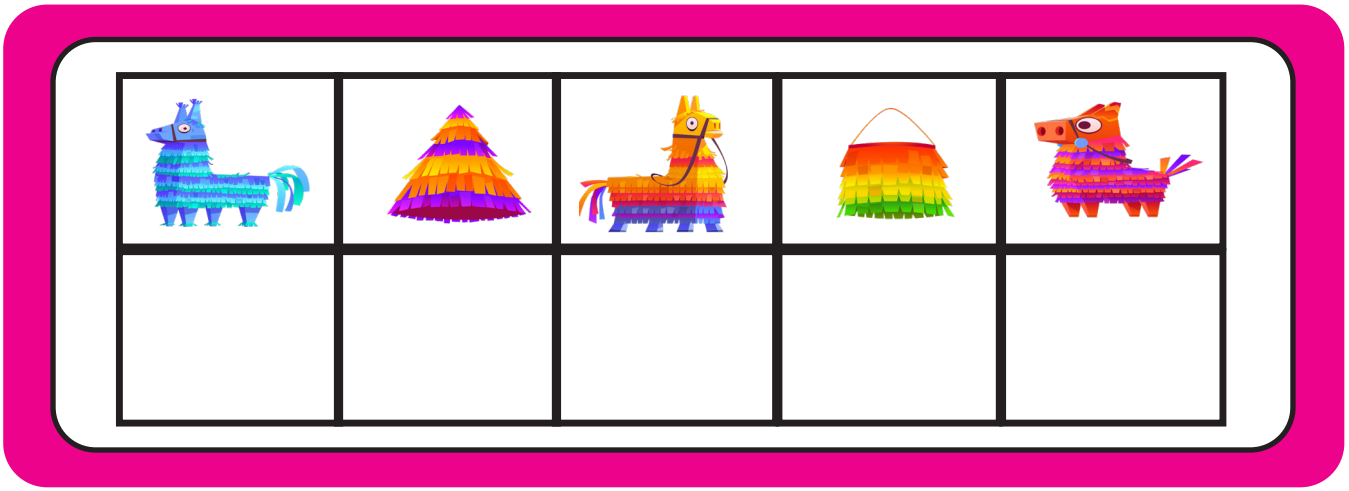

7	2	0

How many more to 7?

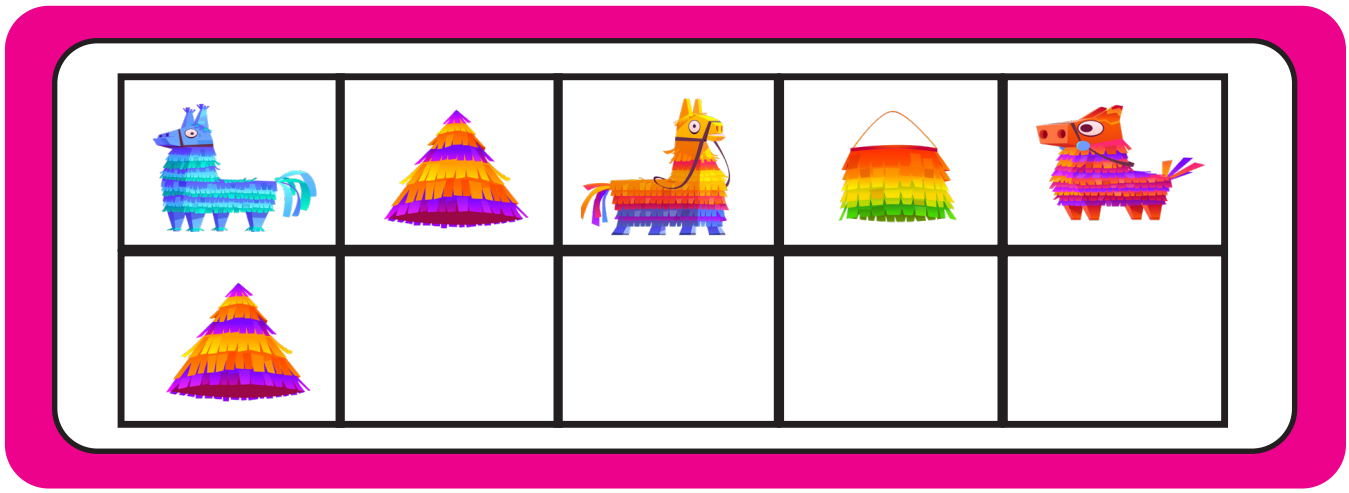

1	2	6

How many more to 7?

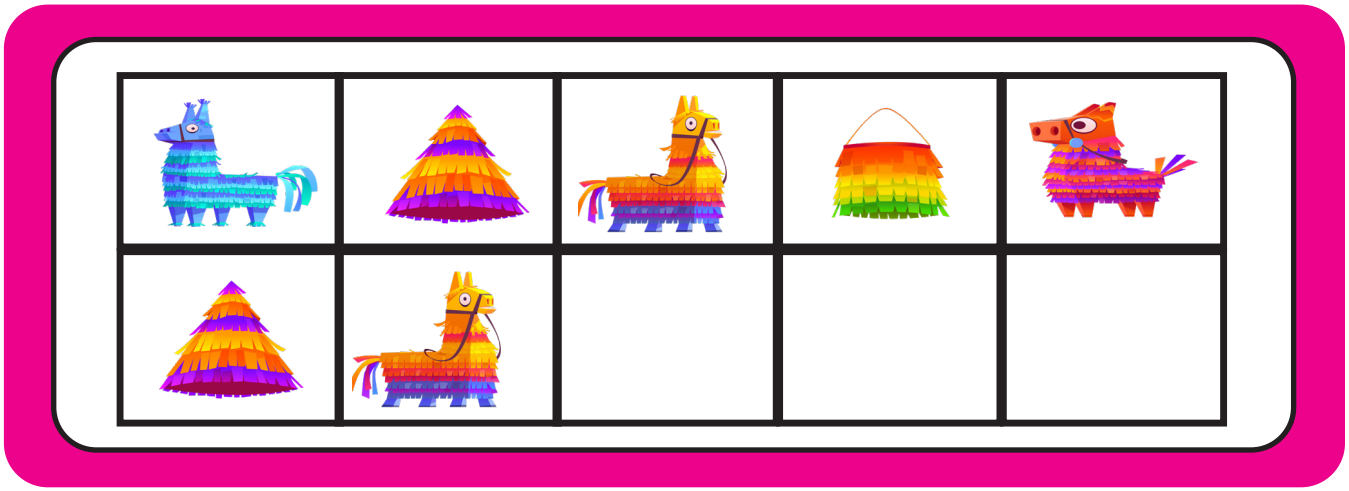

7	1	0