HÖW MANY

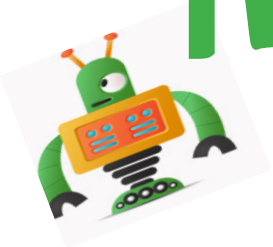

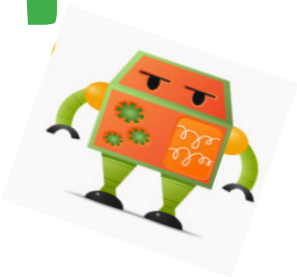

Möre tö

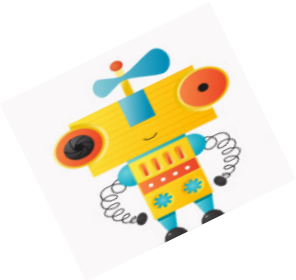

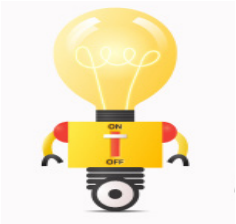

8?

How many more to 8?

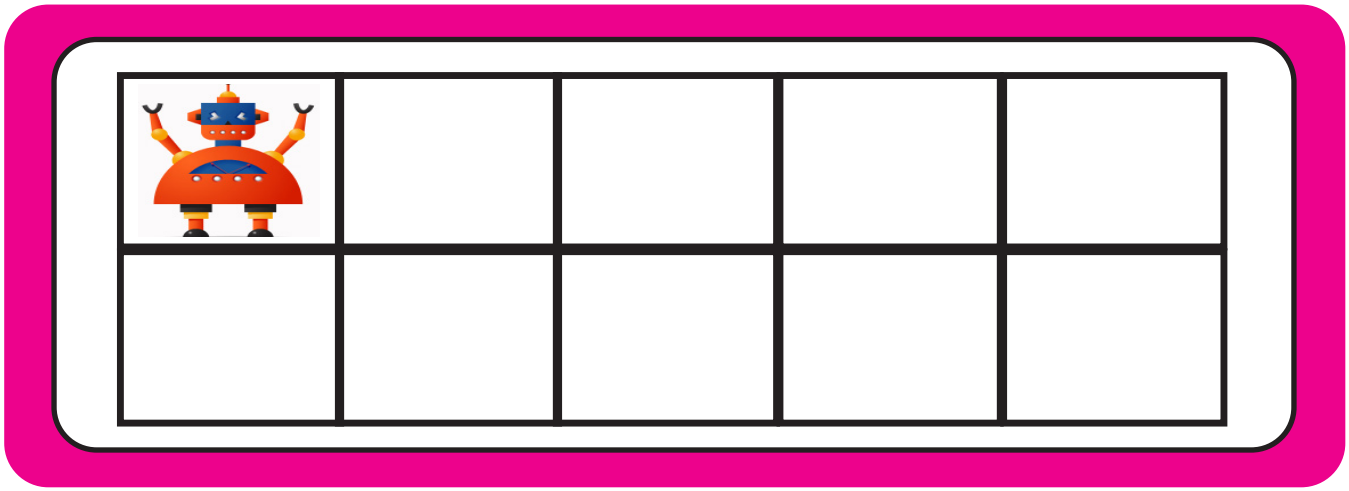

1	6	7

How many more to 8?

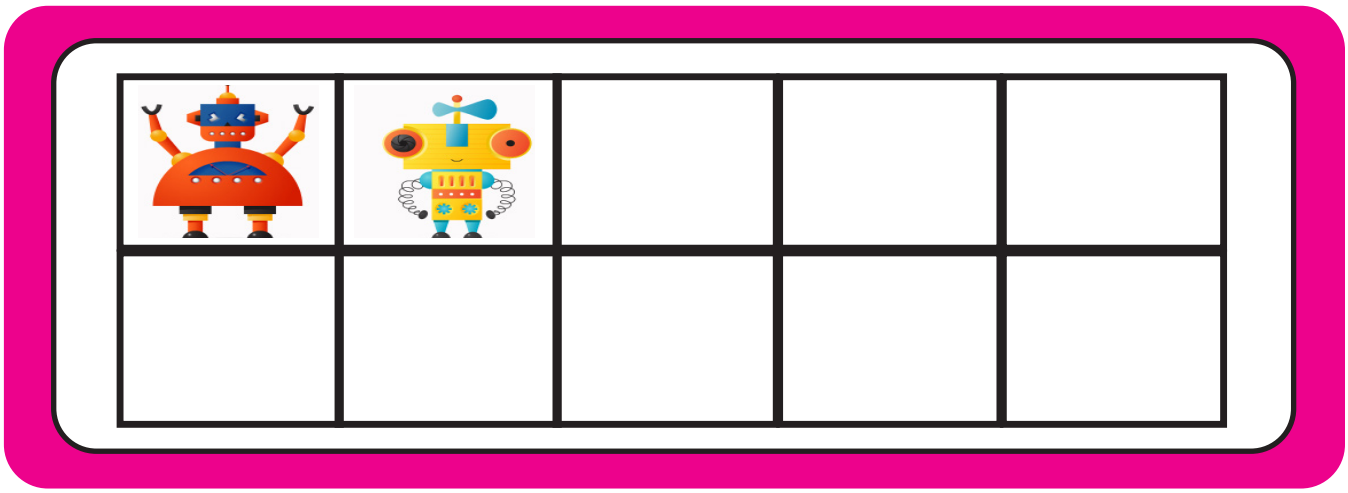

3	5	6

How many more to 8?

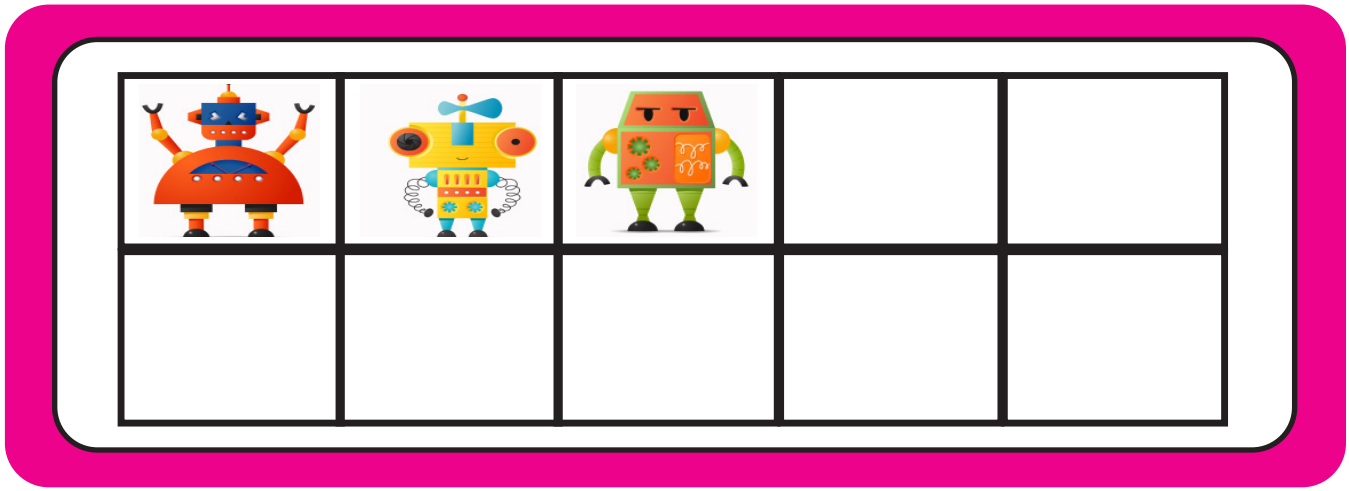

5	8	4

How many more to 8?

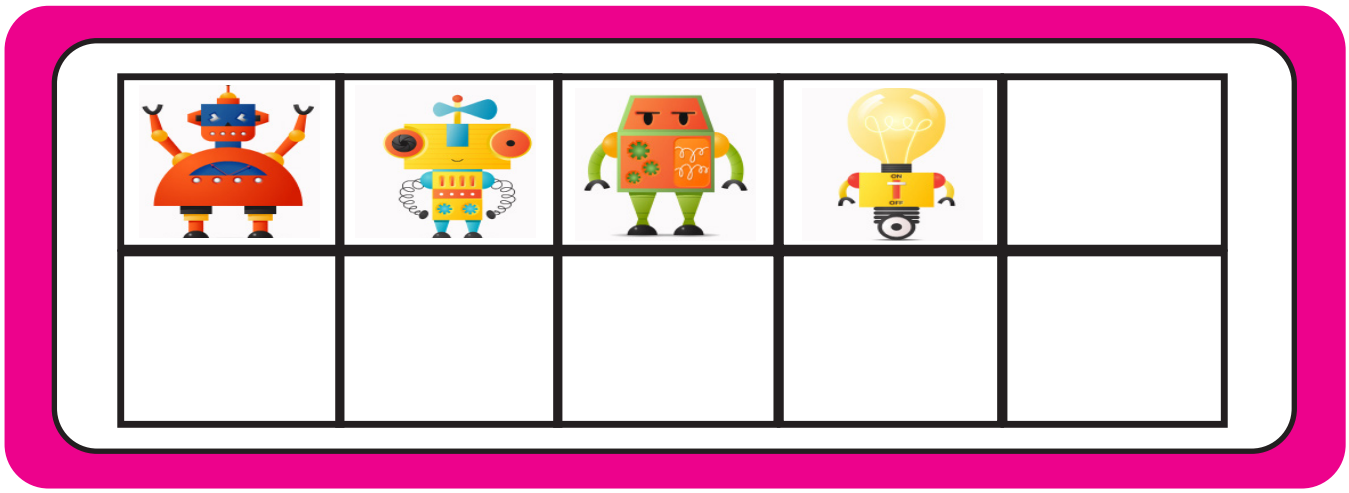

4	6	2

How many more to 8?

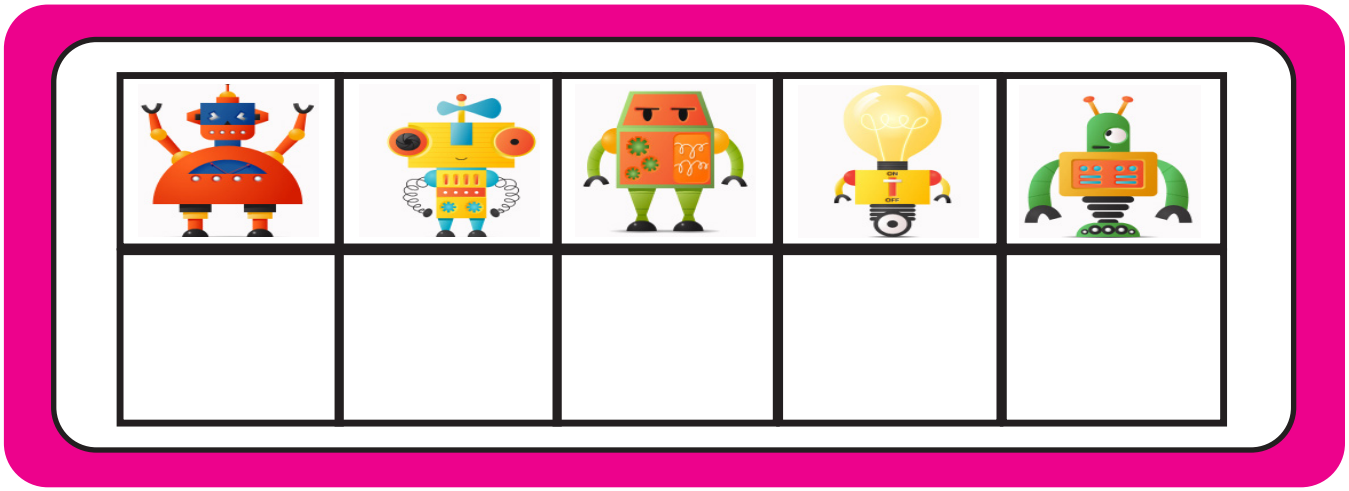

3	8	1

How many more to 8?

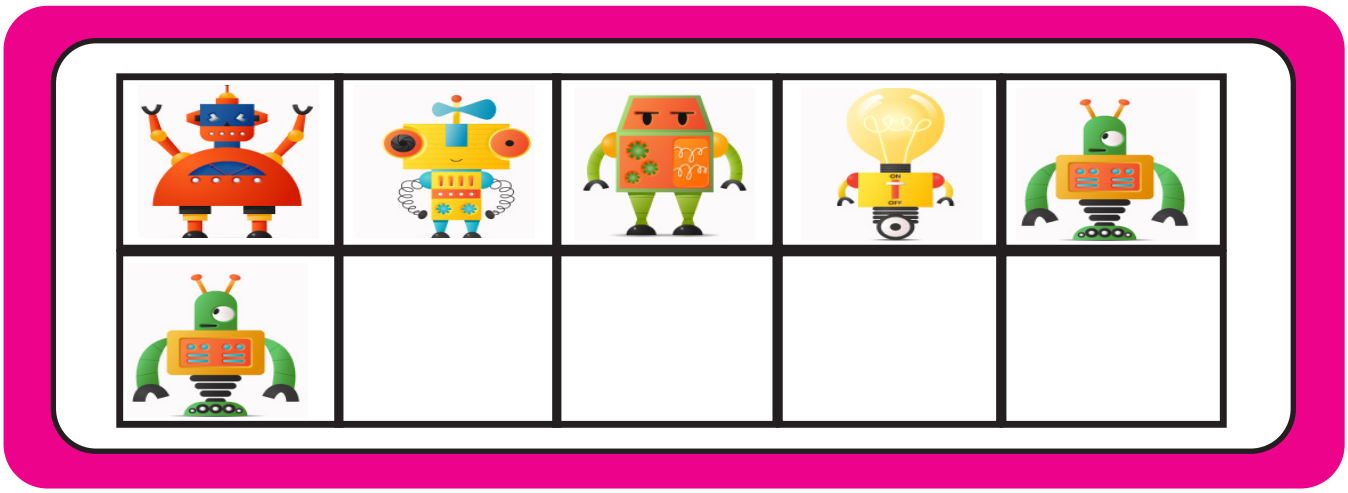

4	6	2

How many more to 8?

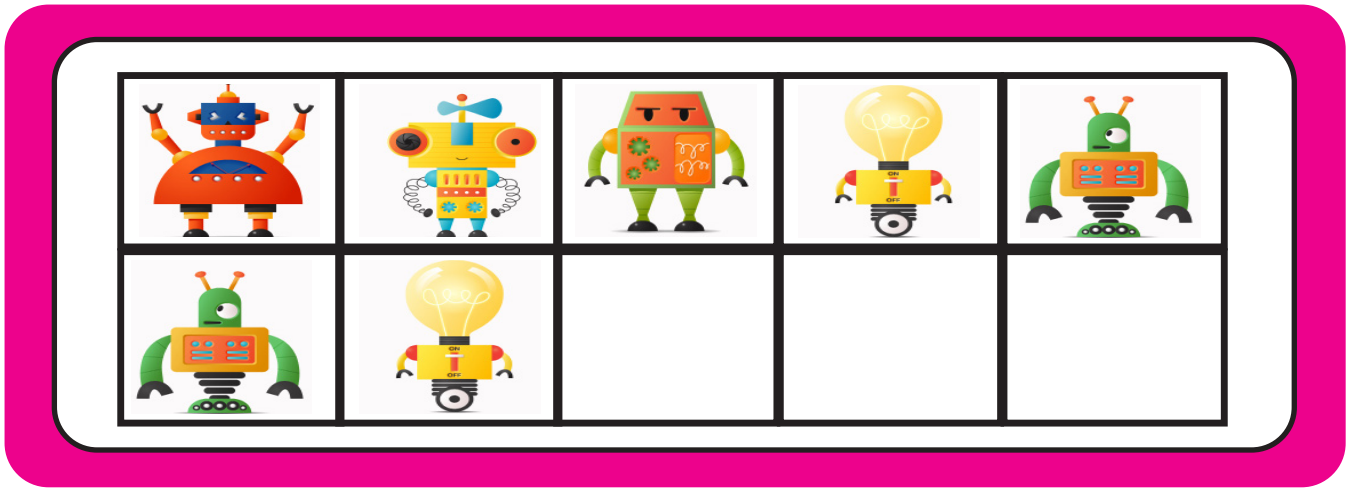

1	7	2

How many more to 8?

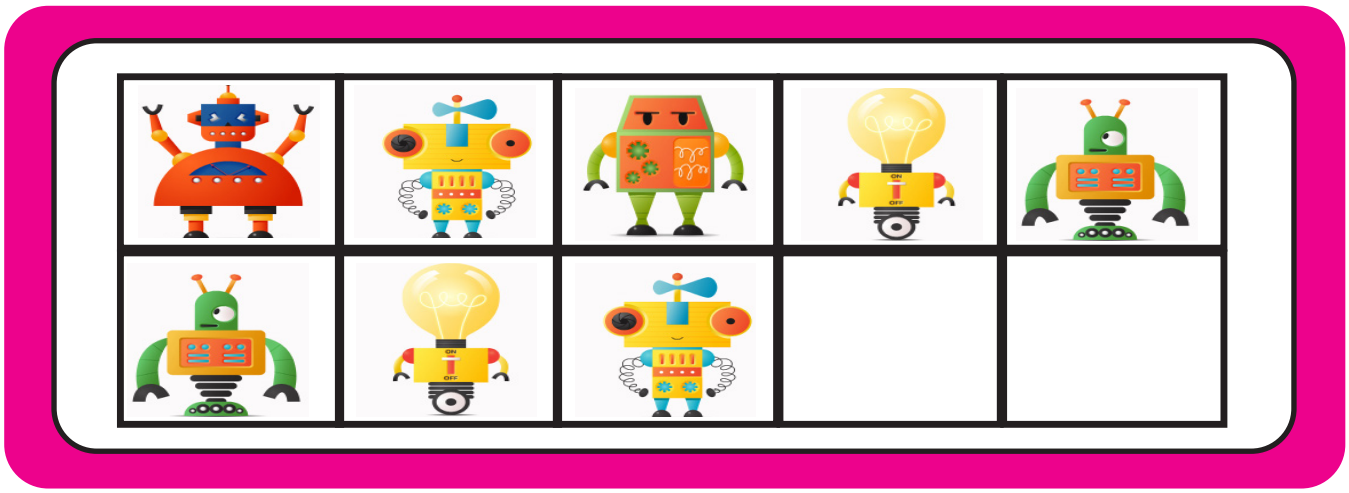

8	2	0

HÖW MANY

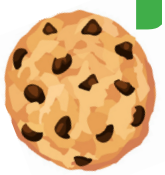

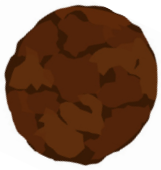

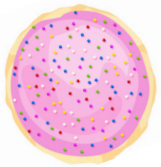

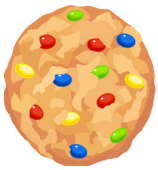

Möre tö

8?

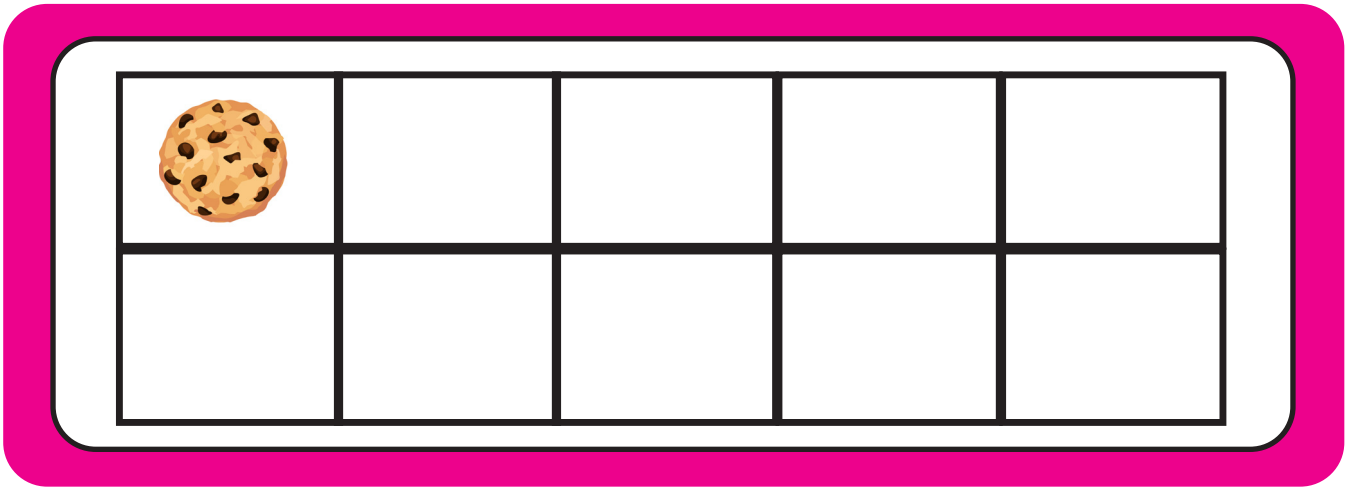

How many more to 8?

0	7	8

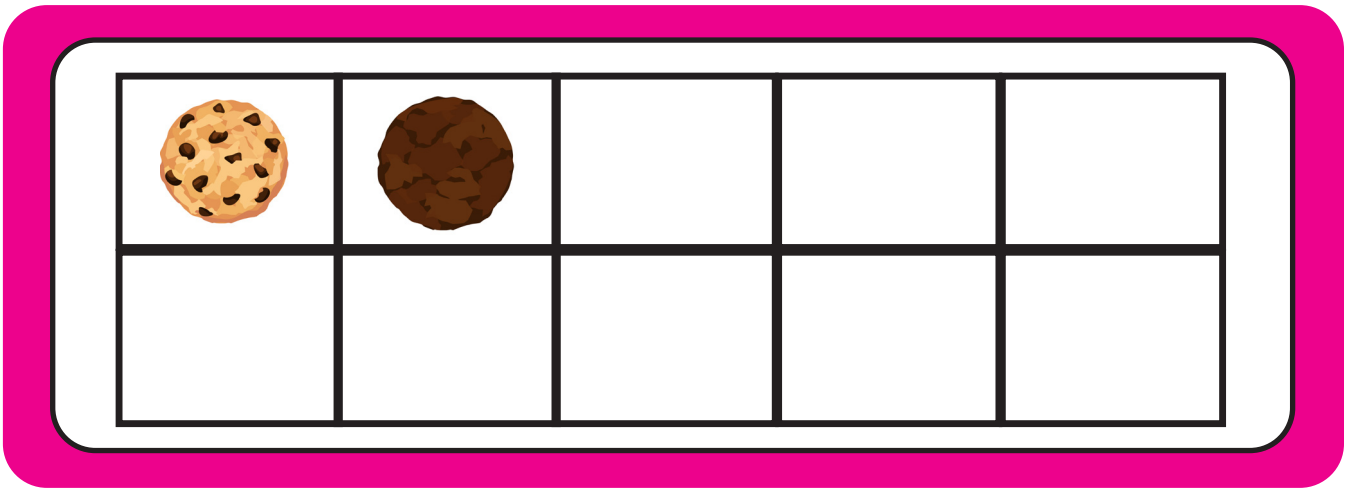

How many more to 8?

6	1	7

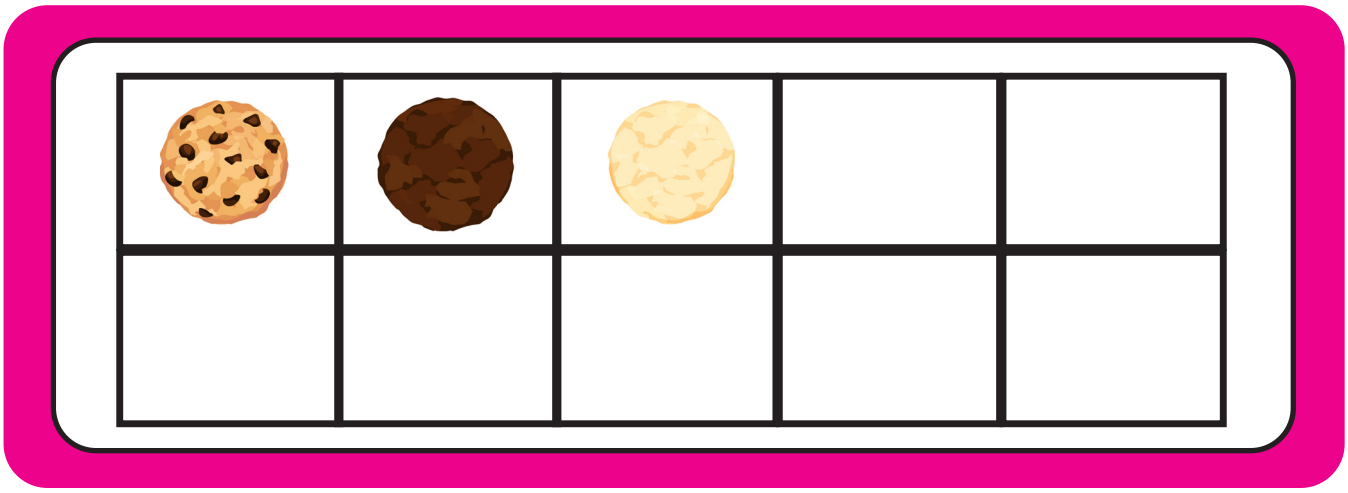

How many more to 8?

5	6	3

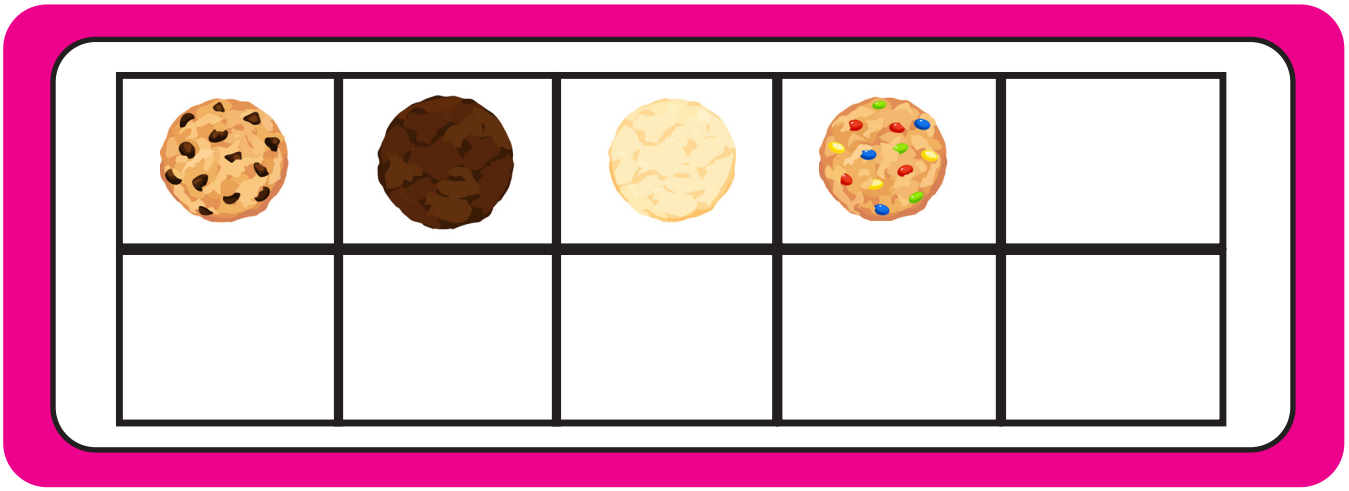

How many more to 8?

4	3	2

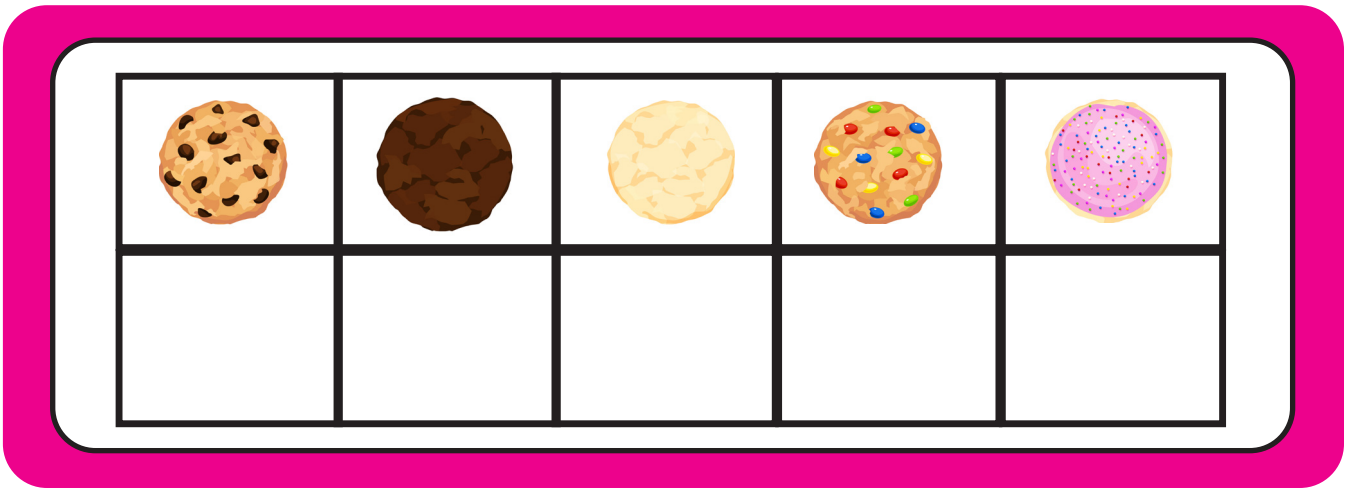

How many more to 8?

1	4	3

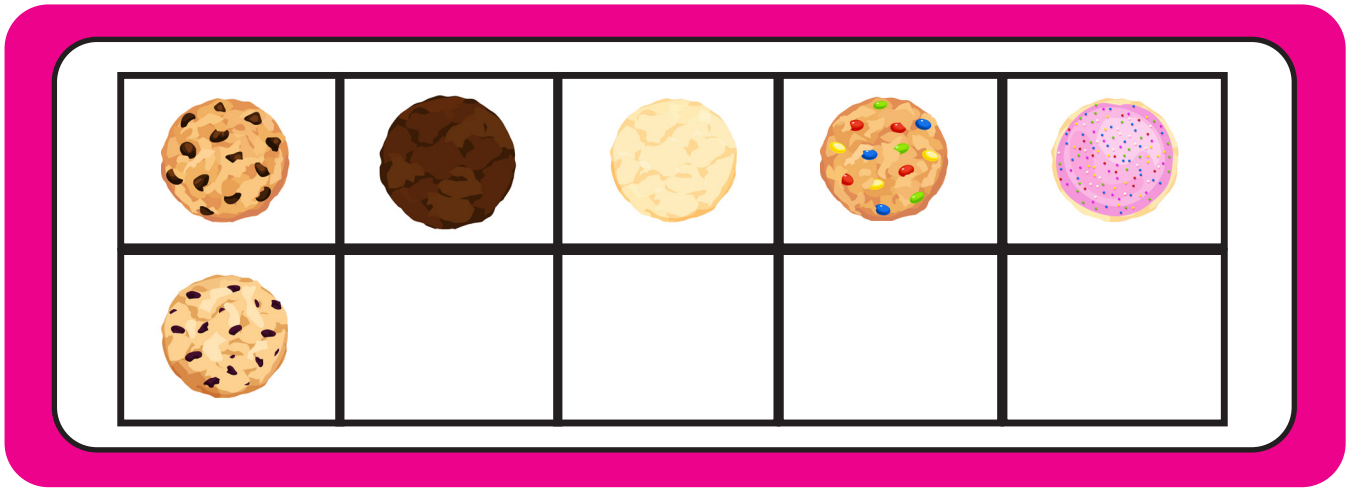

How many more to 8?

5	2	0

How many more to 8?

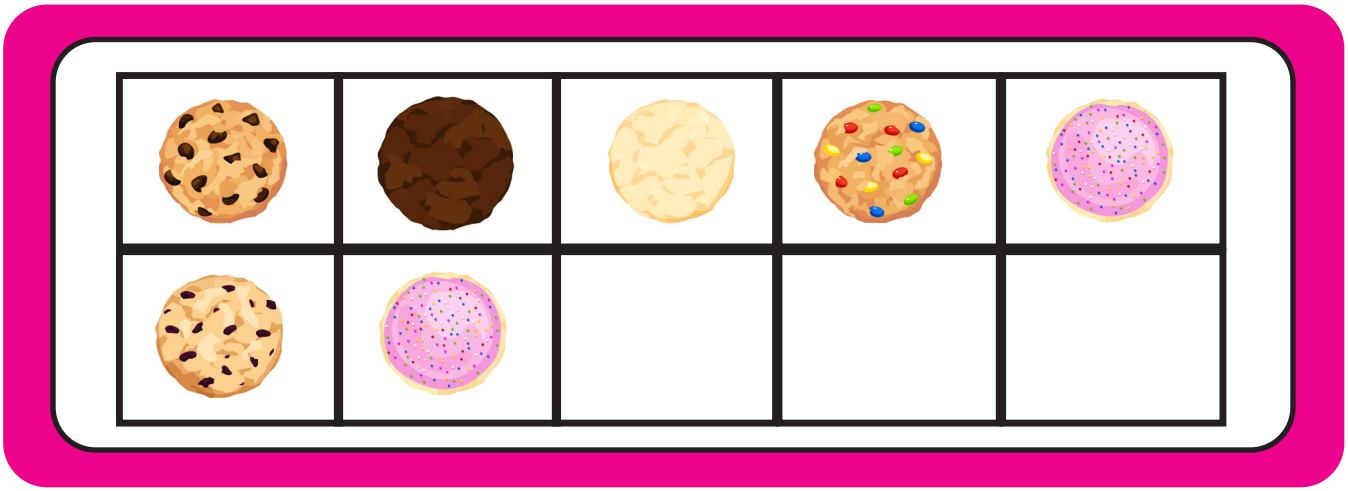

1	0	7

How many more to 8?

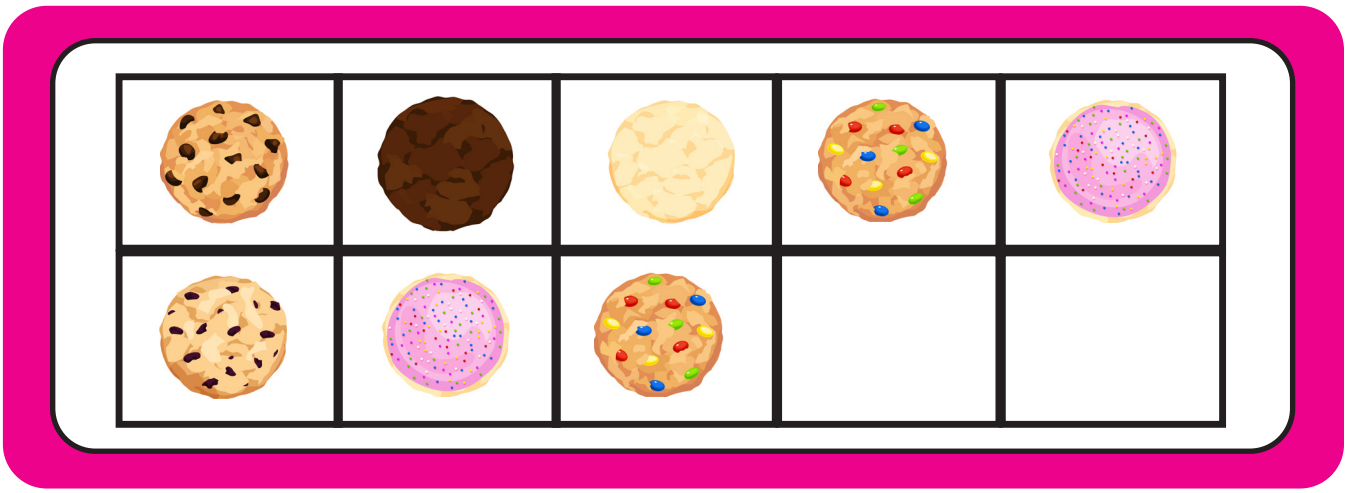

2	6	0

HÖW MANY

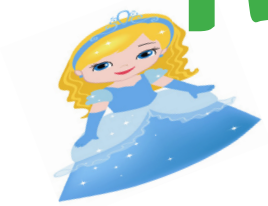

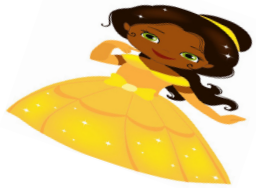

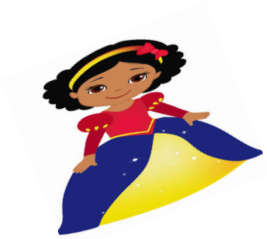

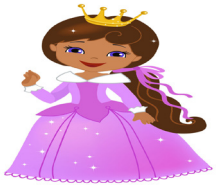

Möre tö

8?

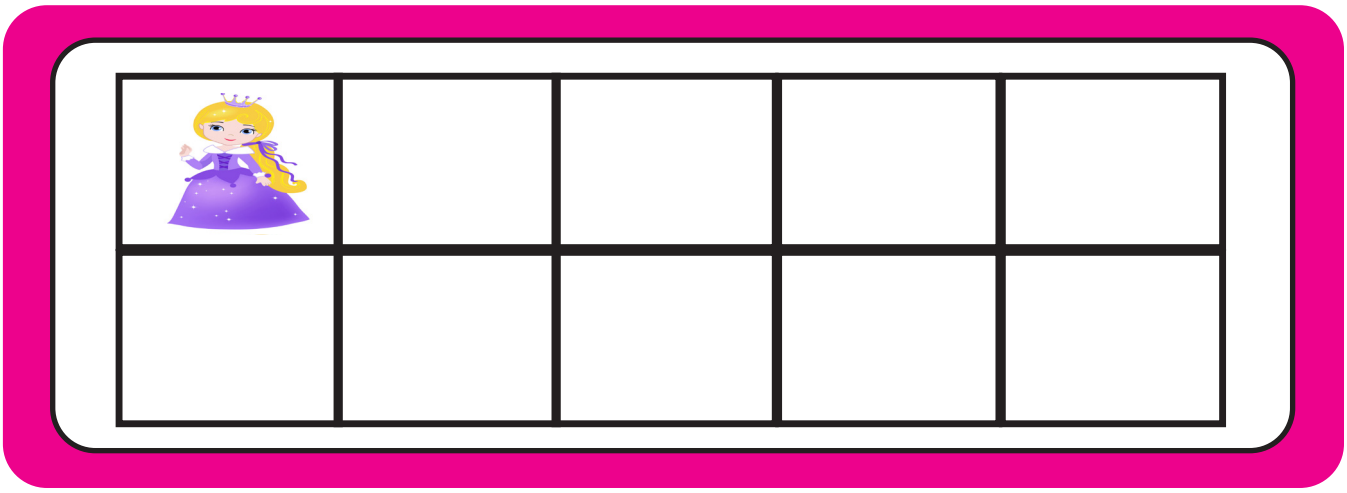

How many more to 8?

5	7	8

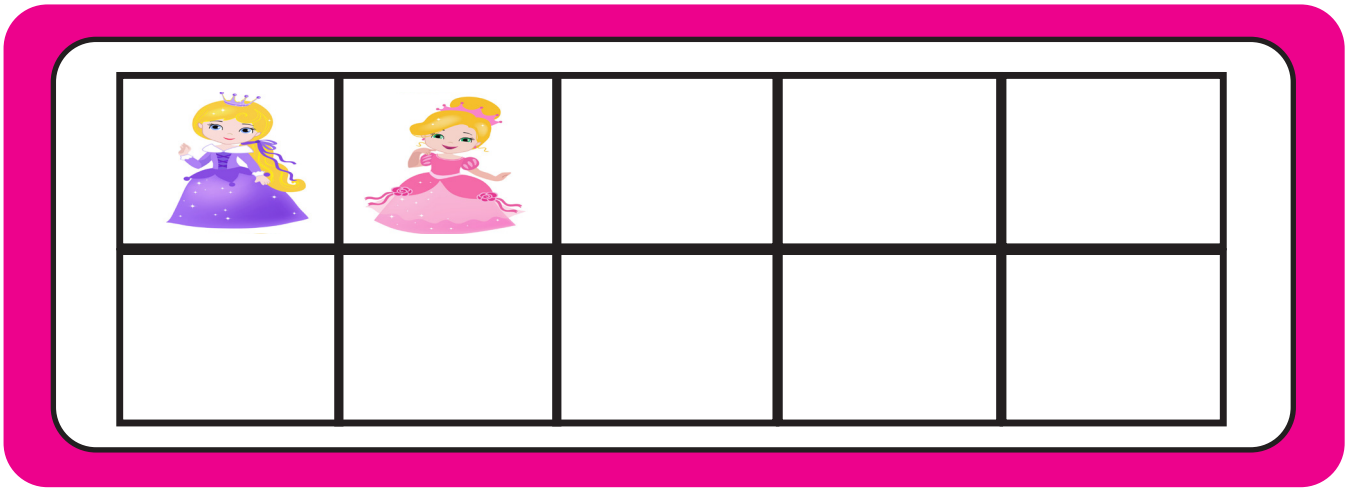

How many more to 8?

6	0	1

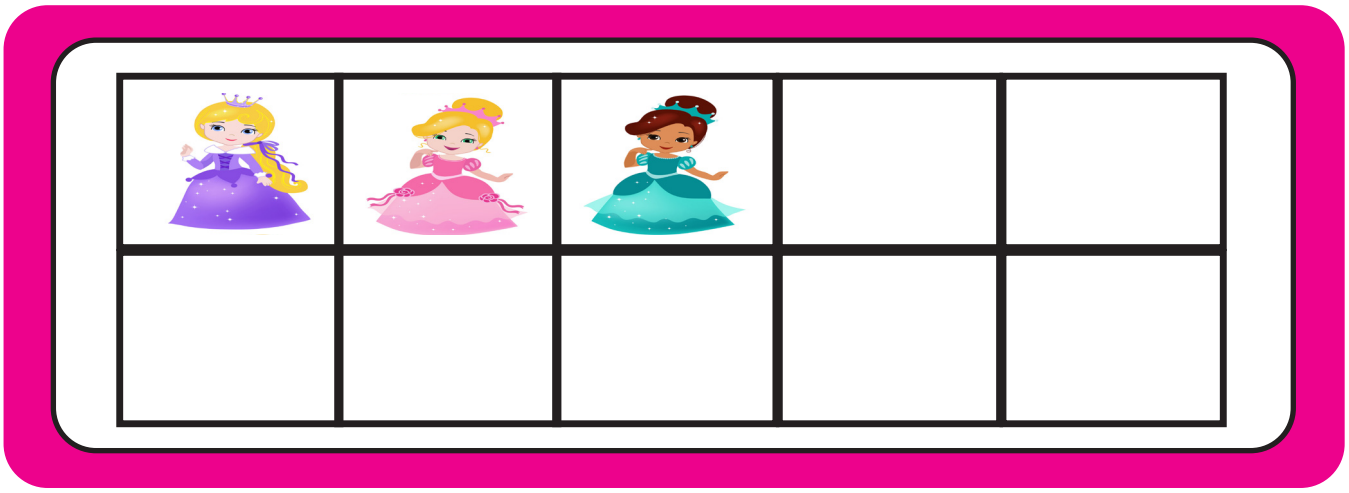

How many more to 8?

1	5	6

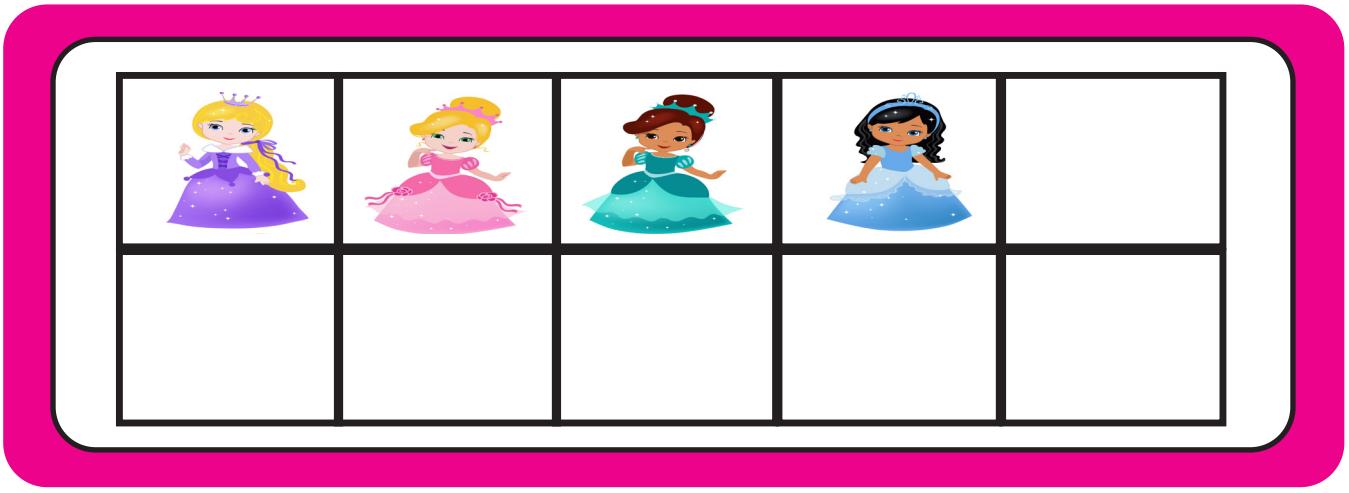

How many more to 8?

0	4	2

How many more to 8?

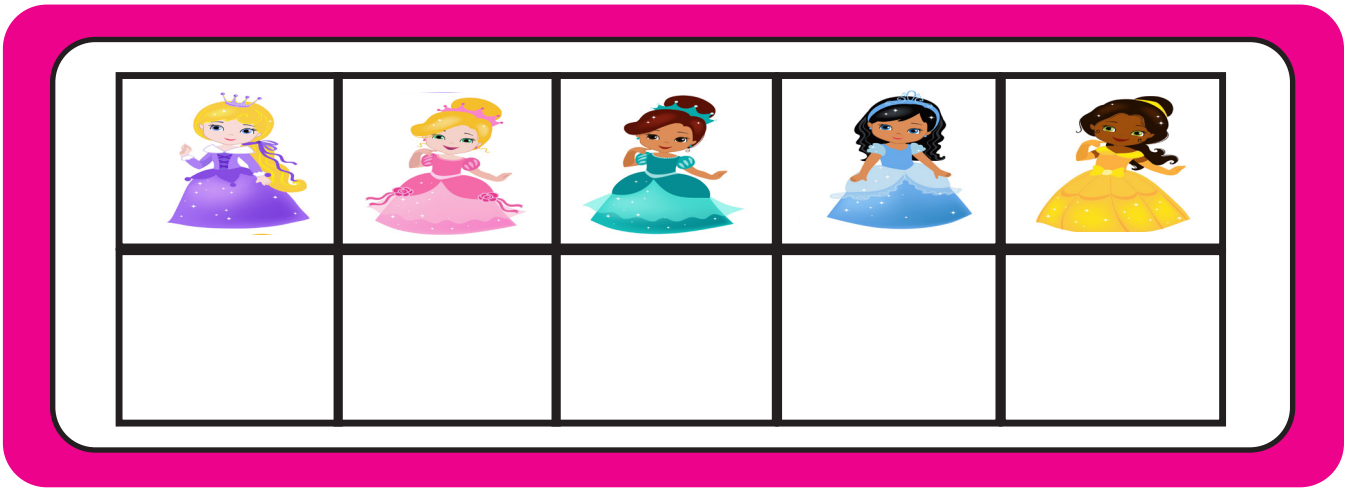

5	3	2

How many more to 8?

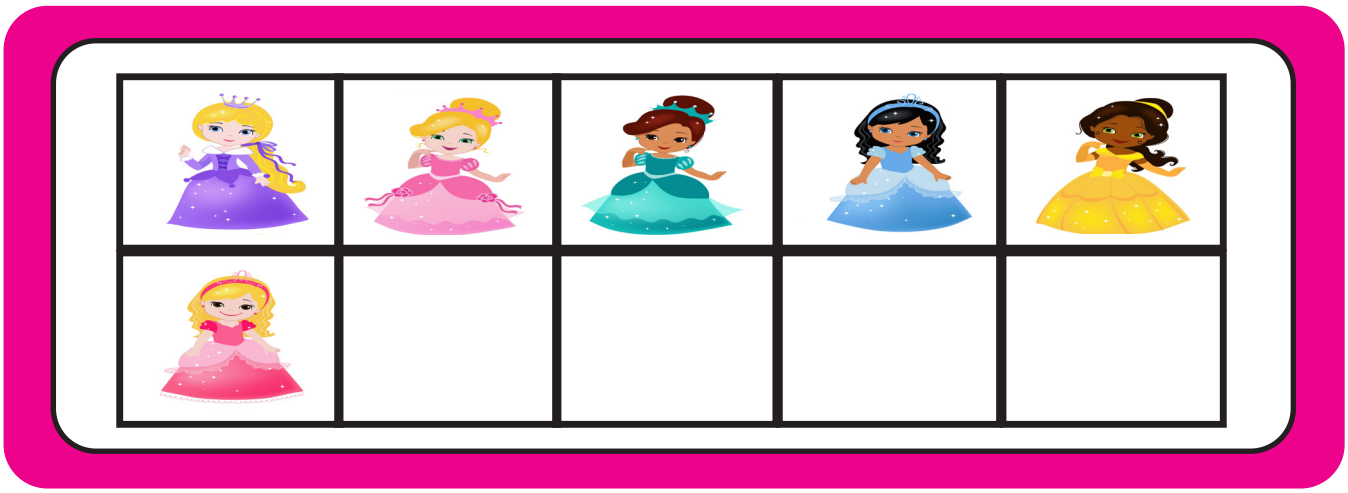

2	0	7

How many more to 8?

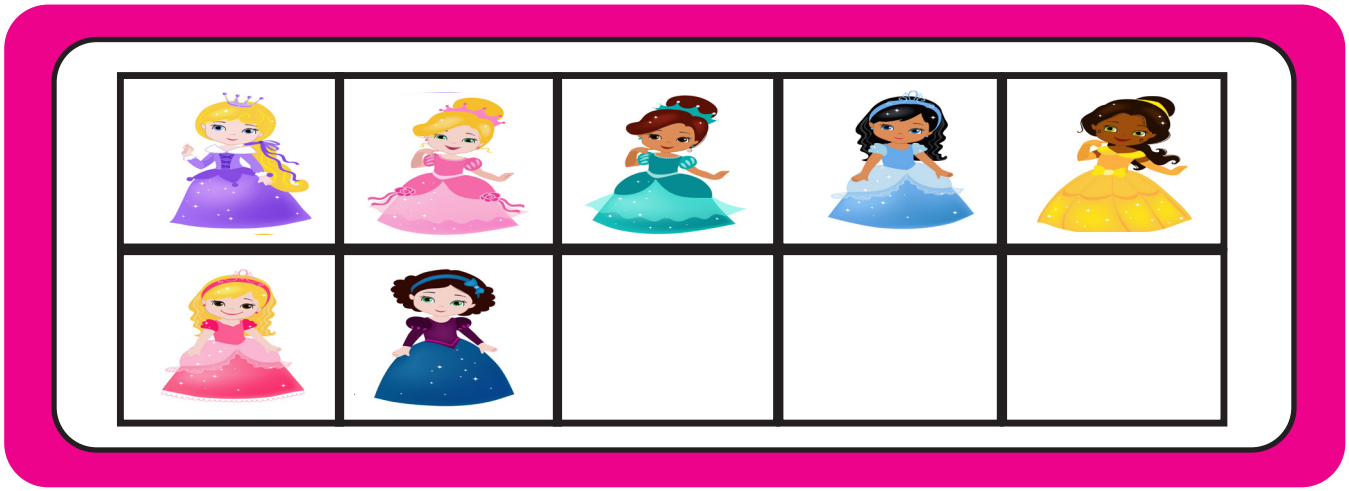

1	2	3

How many more to 8?

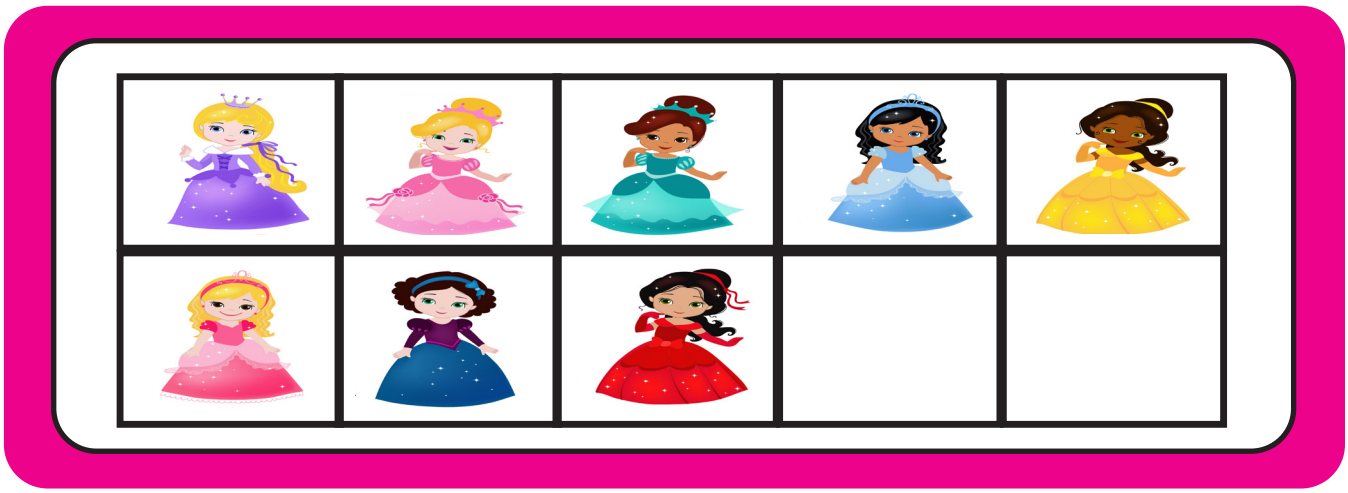

6	0	8

HÖW MANY

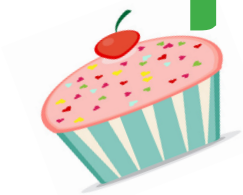

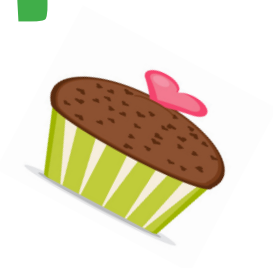

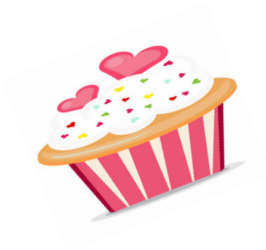

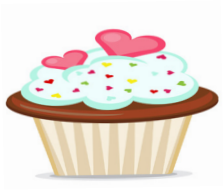

Möre tö

8?

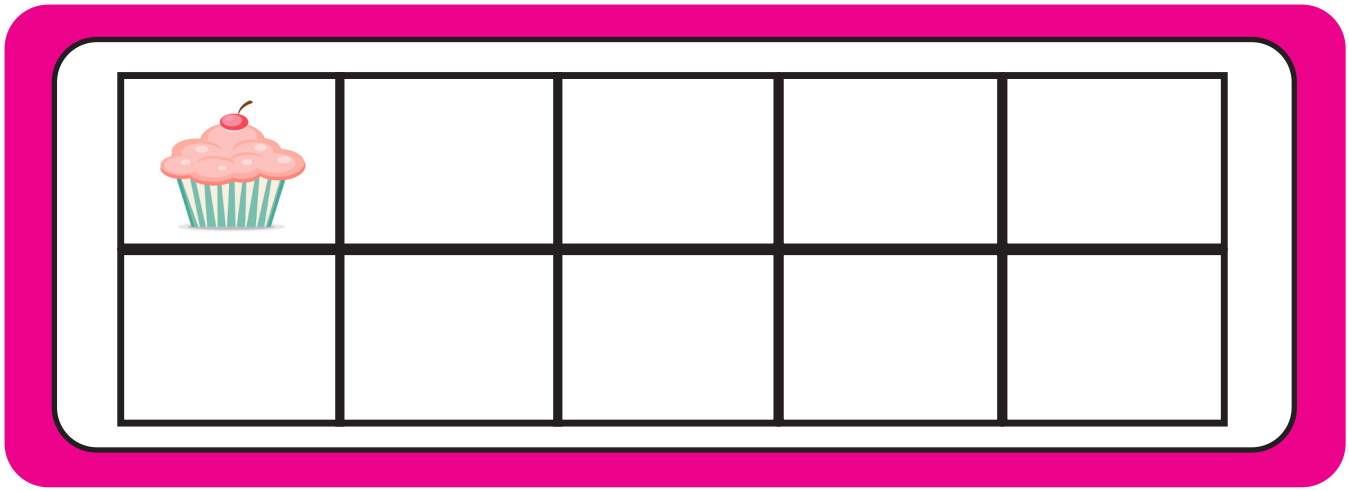

How many more to 8?

3	7	6

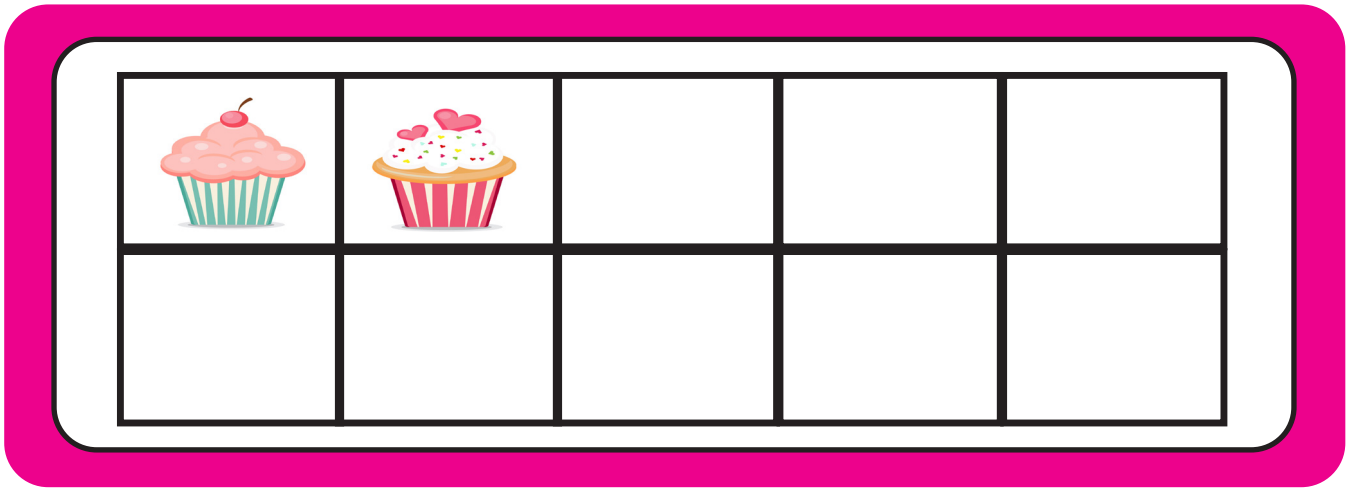

How many more to 8?

6	5	4

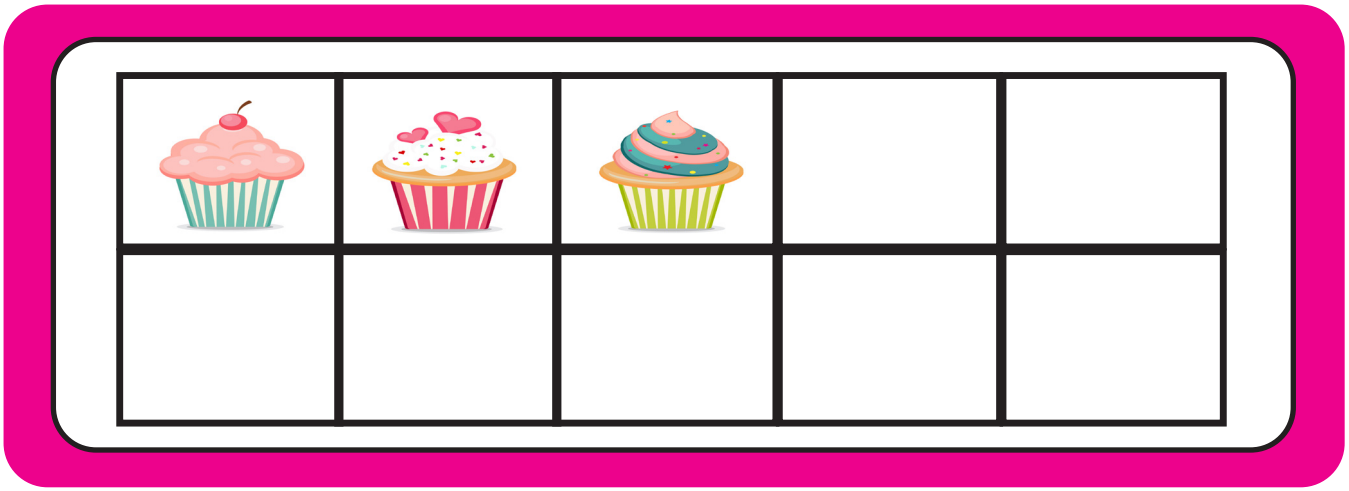

How many more to 8?

4	5	0

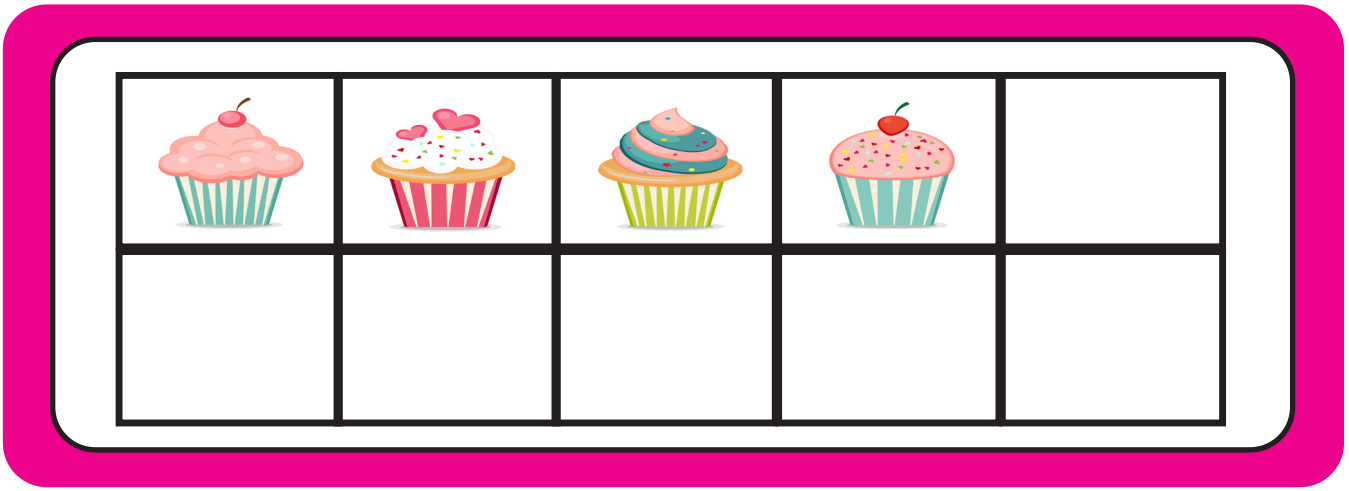

How many more to 8?

0	5	4

How many more to 8?

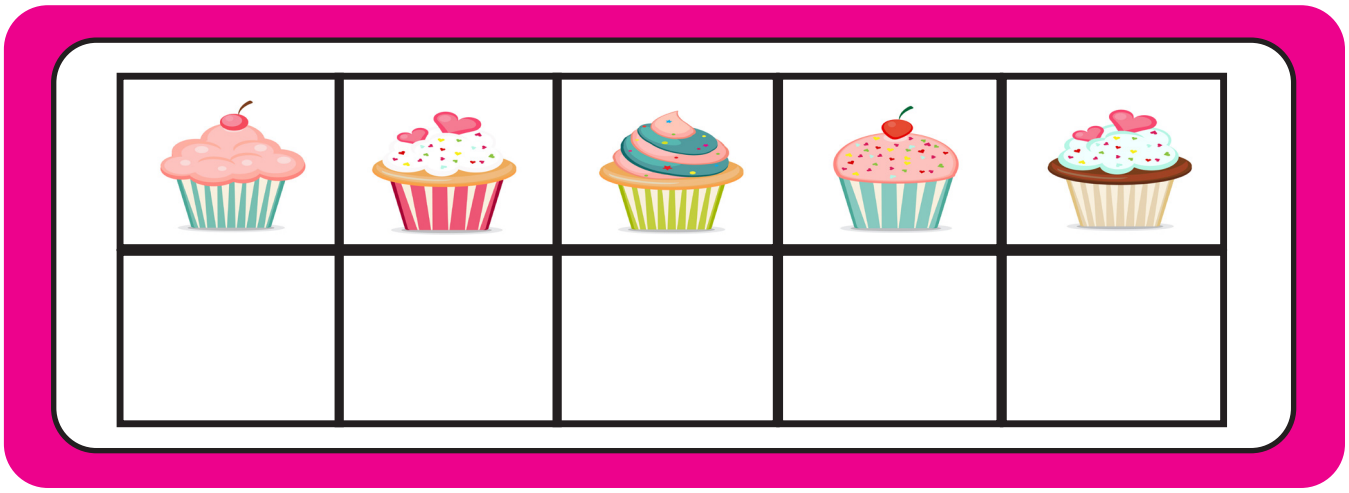

1	3	0

How many more to 8?

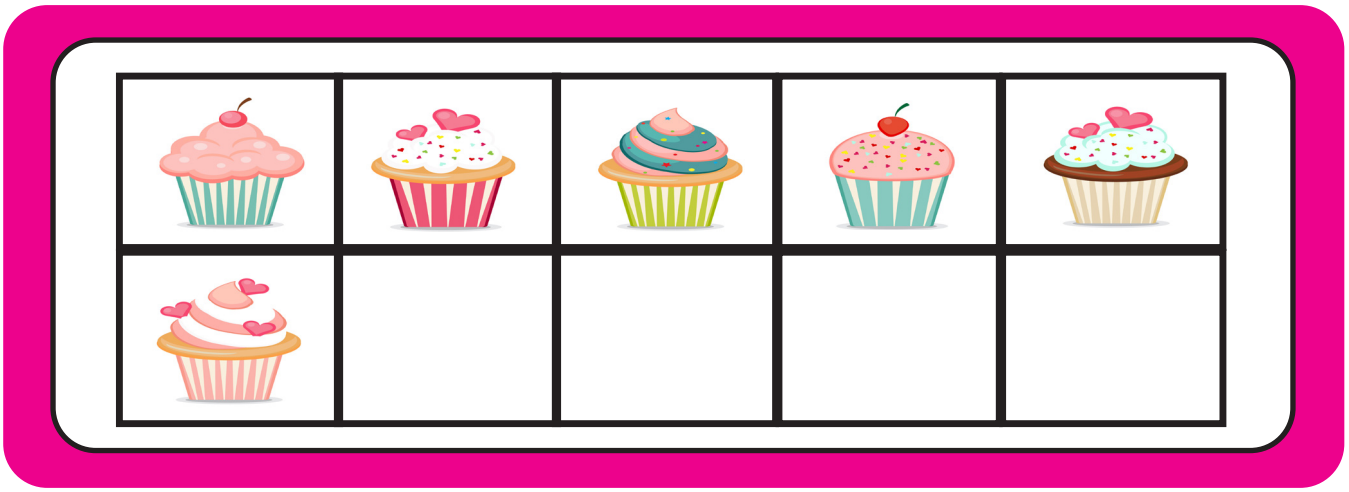

0	2	3

How many more to 8?

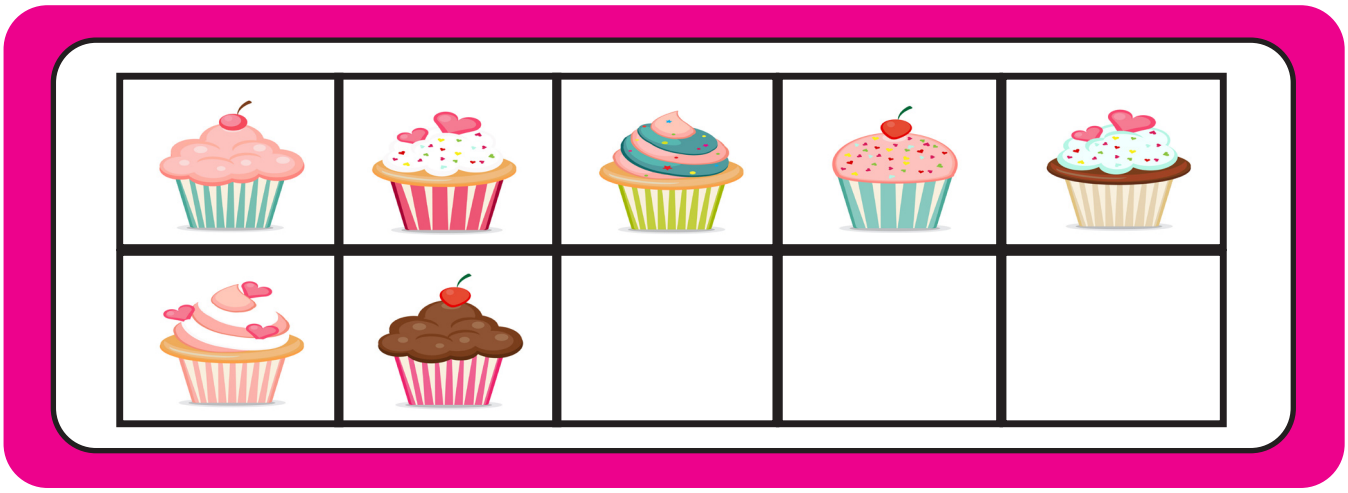

1	0	7

How many more to 8?

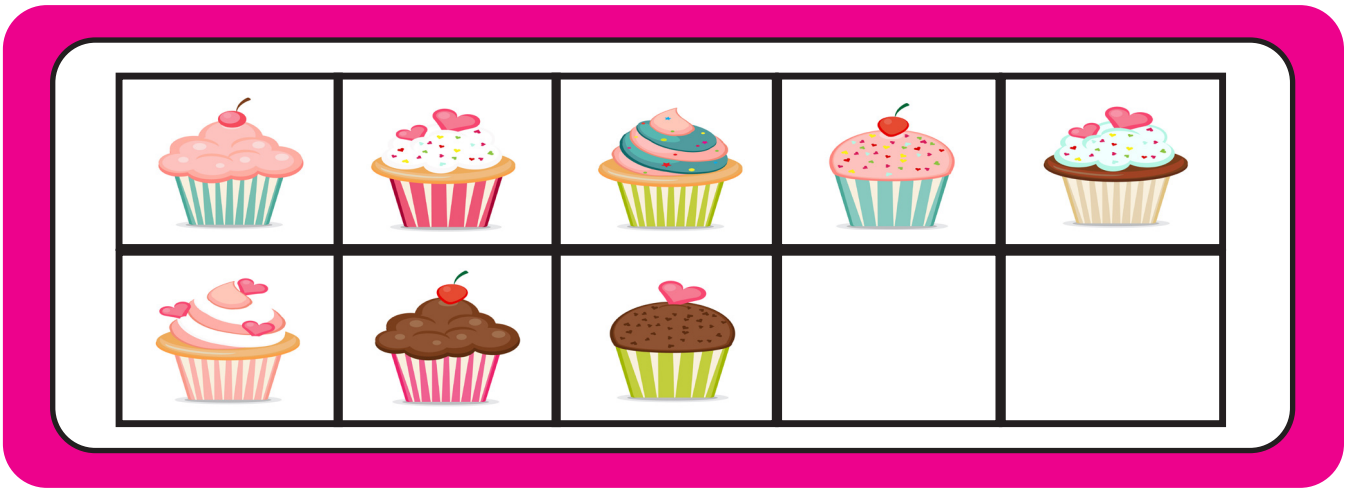

8	1	0

HÖW MANY

Möre tö

8?

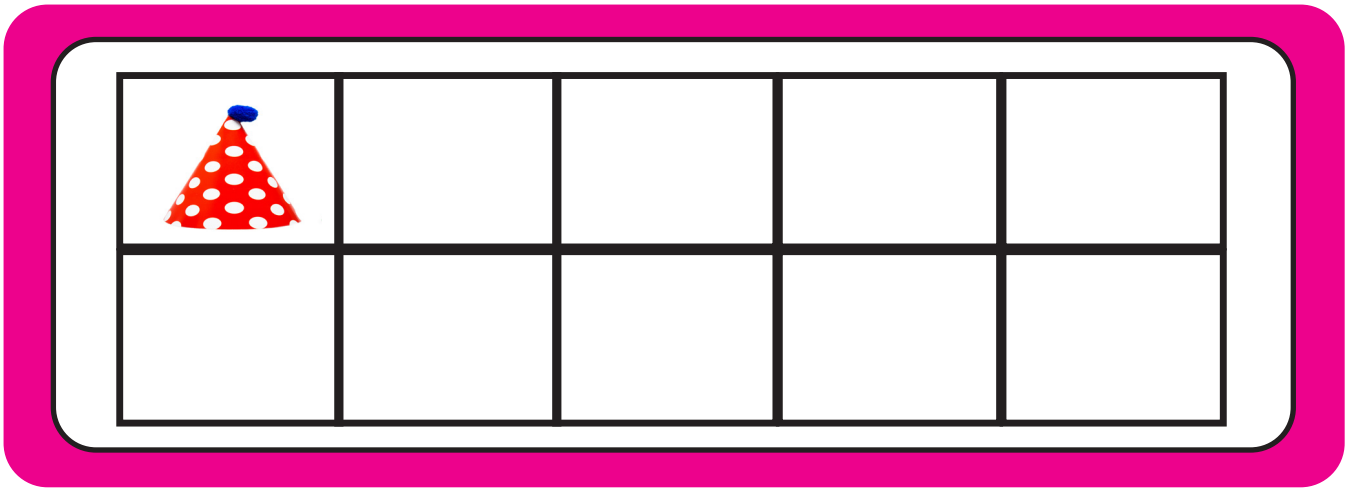

How many more to 8?

1	7	2

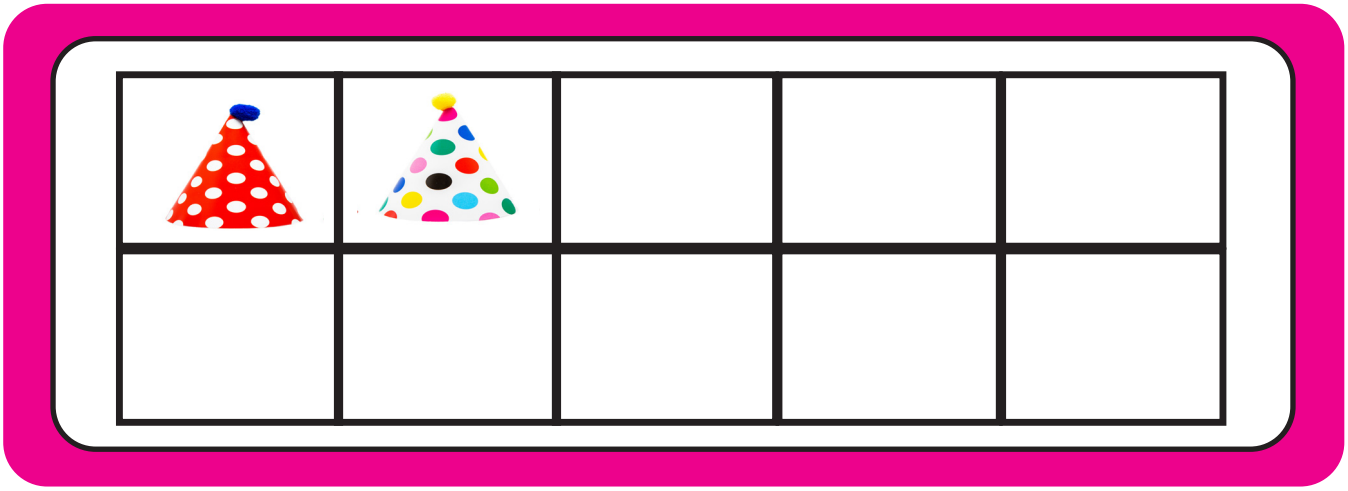

How many more to 8?

3	0	6

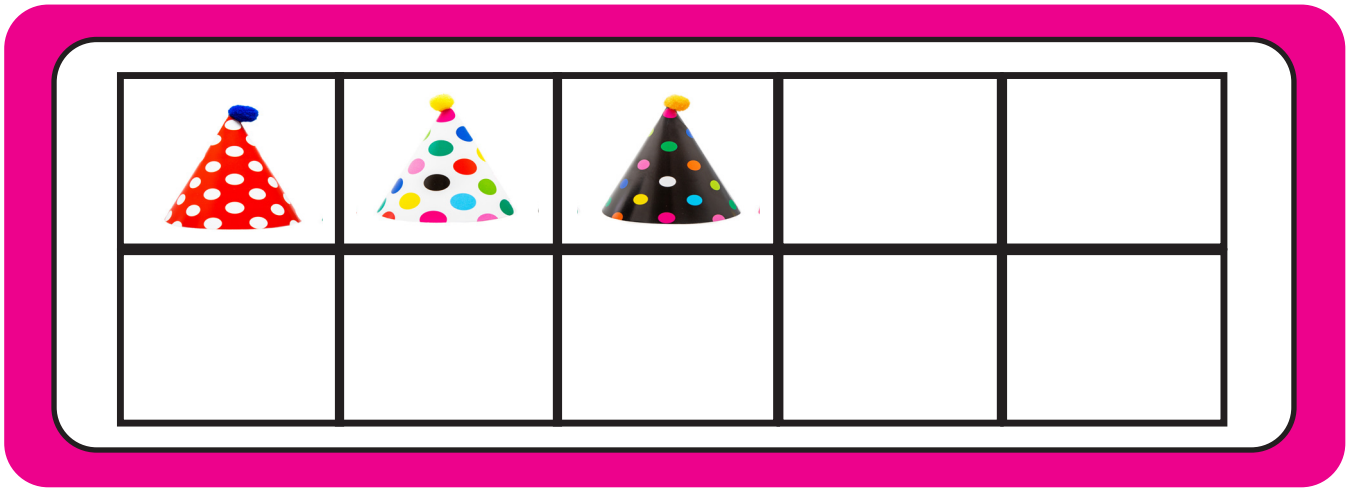

How many more to 8?

3	5	2

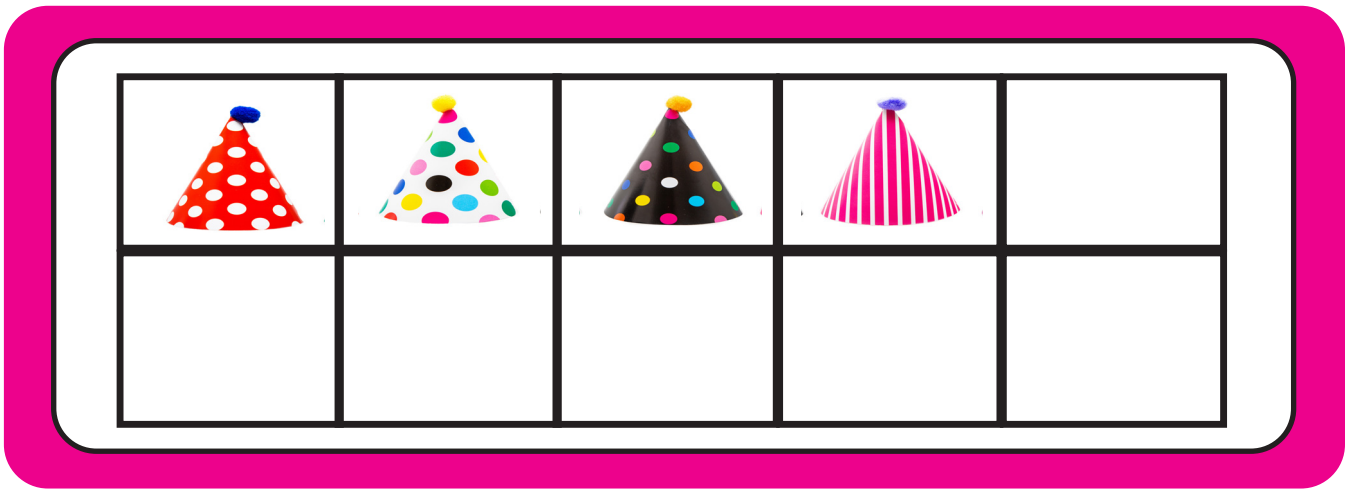

How many more to 8?

4	5	2

How many more to 8?

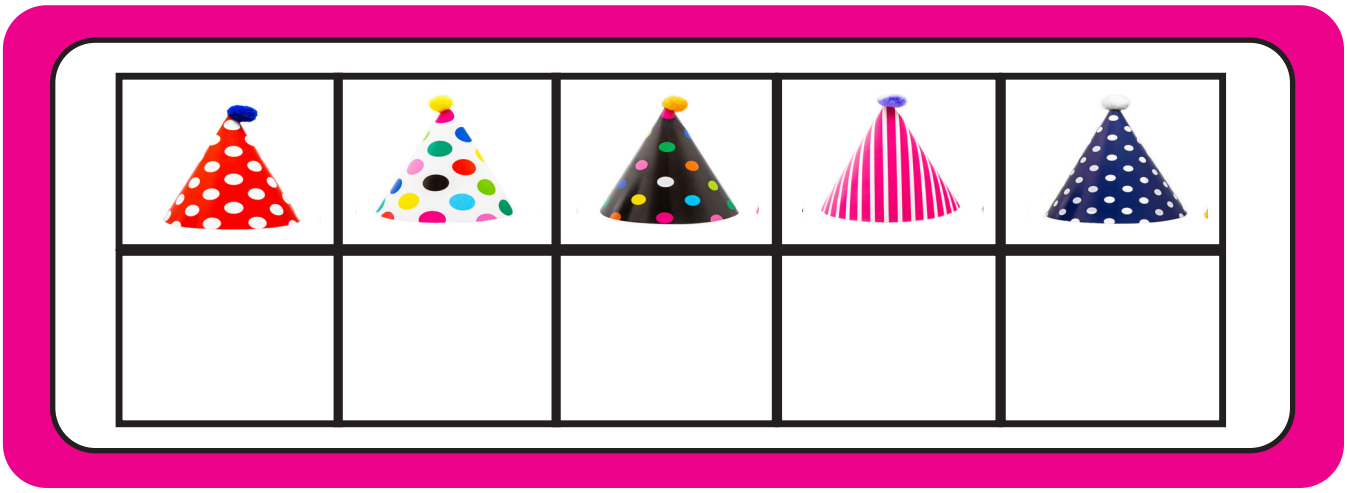

2	3	0

How many more to 8?

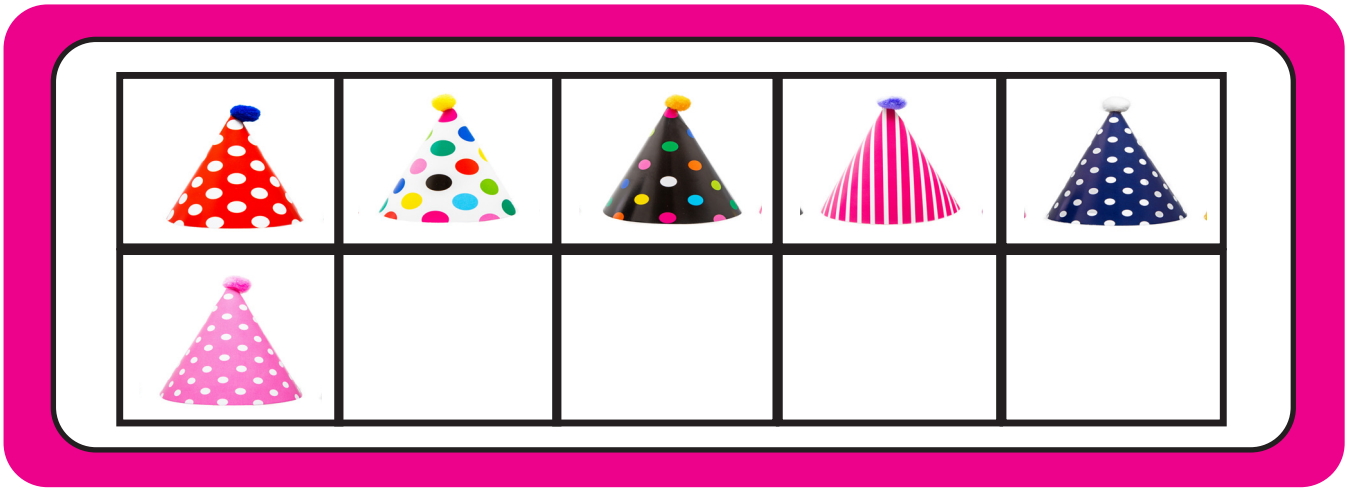

1	3	2

How many more to 8?

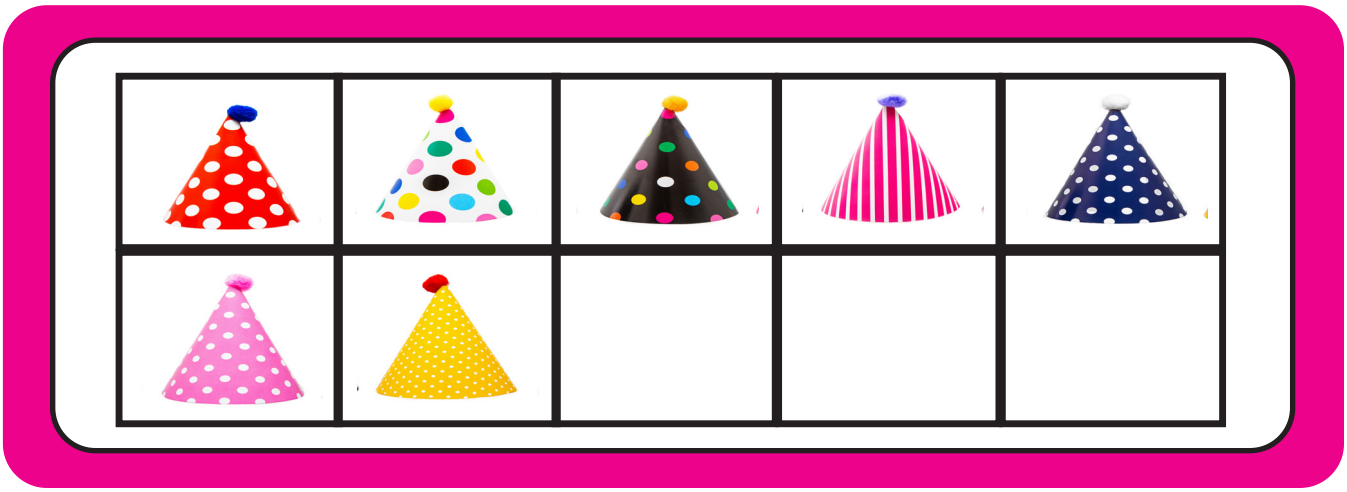

1	0	2

How many more to 8?

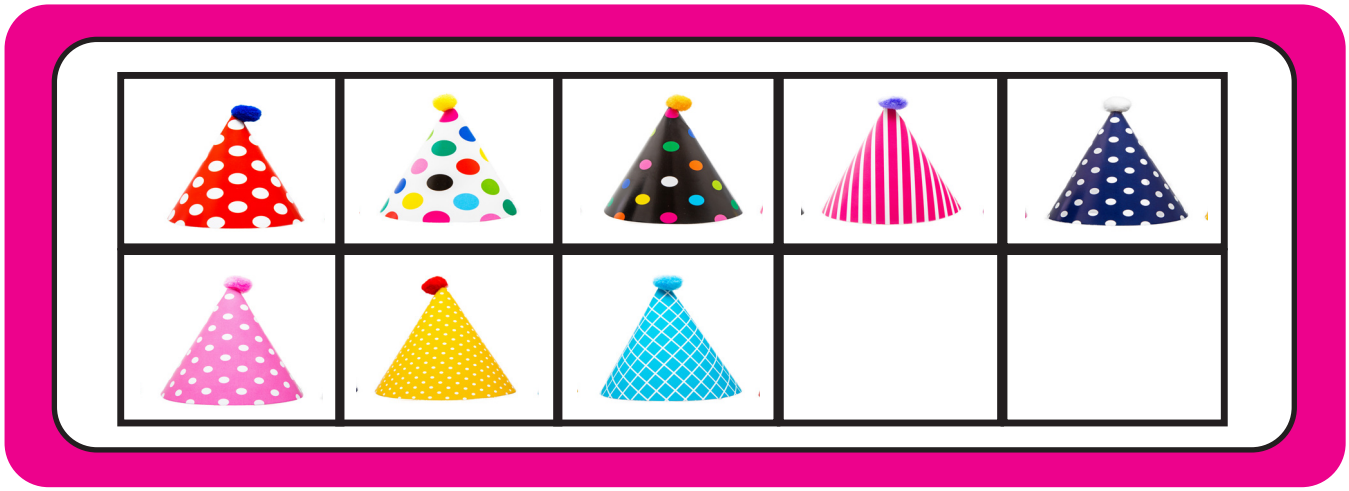

0	1	2

HÖW MANY

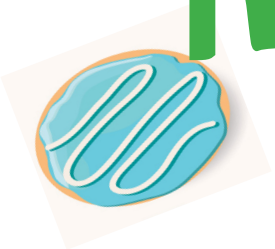

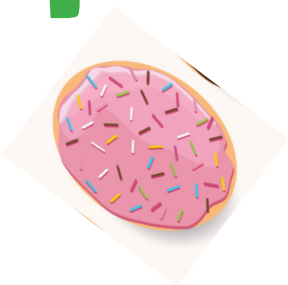

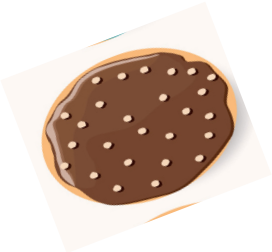

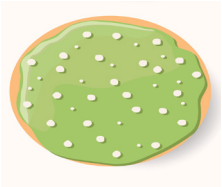

Möre tö

8?

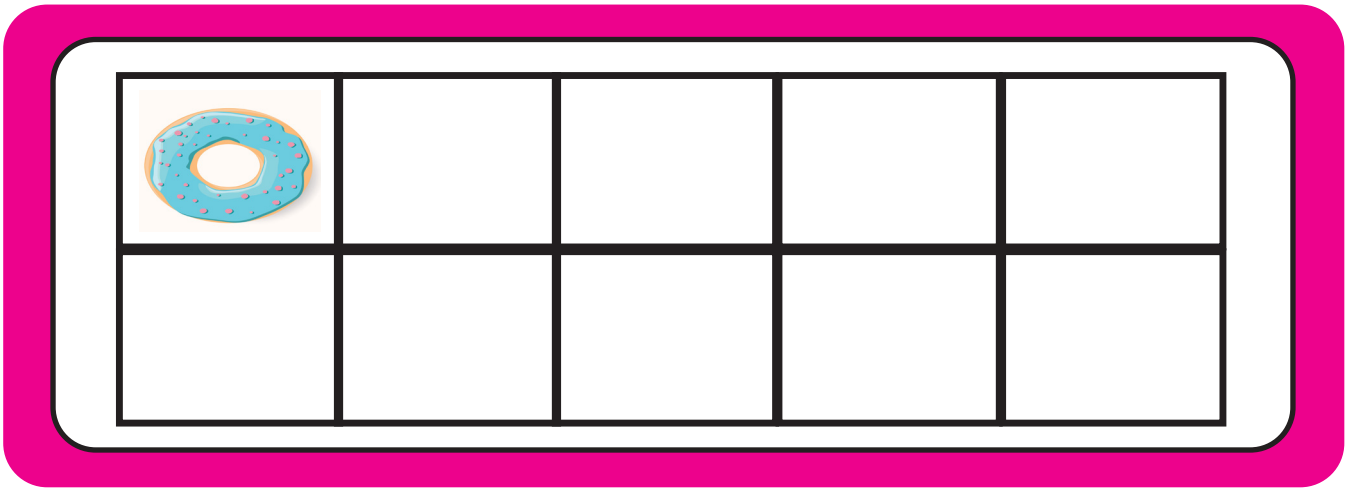

How many more to 8?

7	8	0

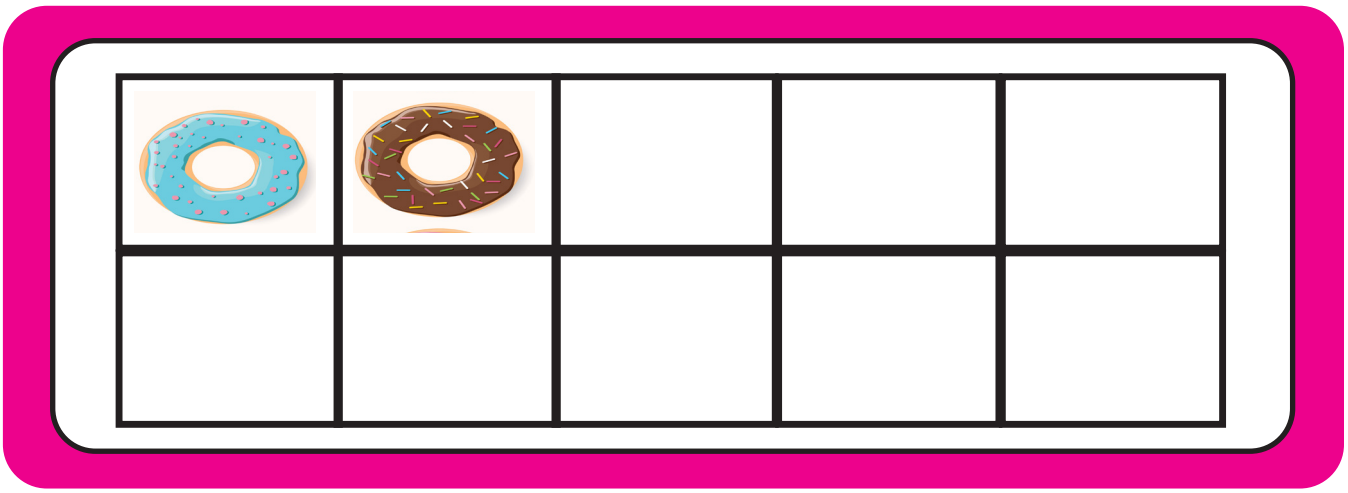

How many more to 8?

5	6	2

How many more to 8?

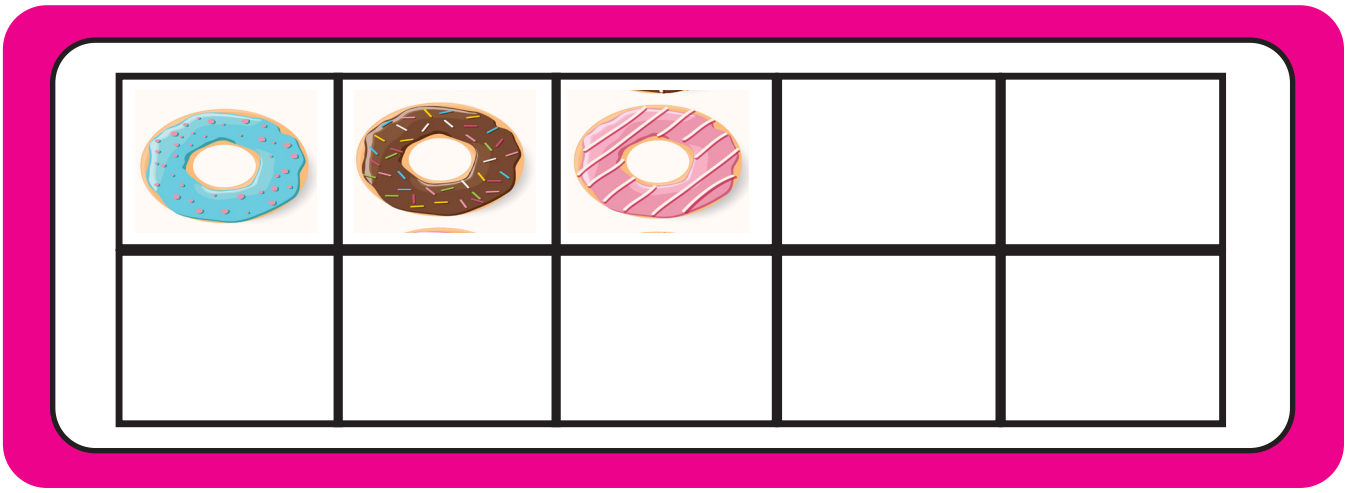

3	5	4

How many more to 8?

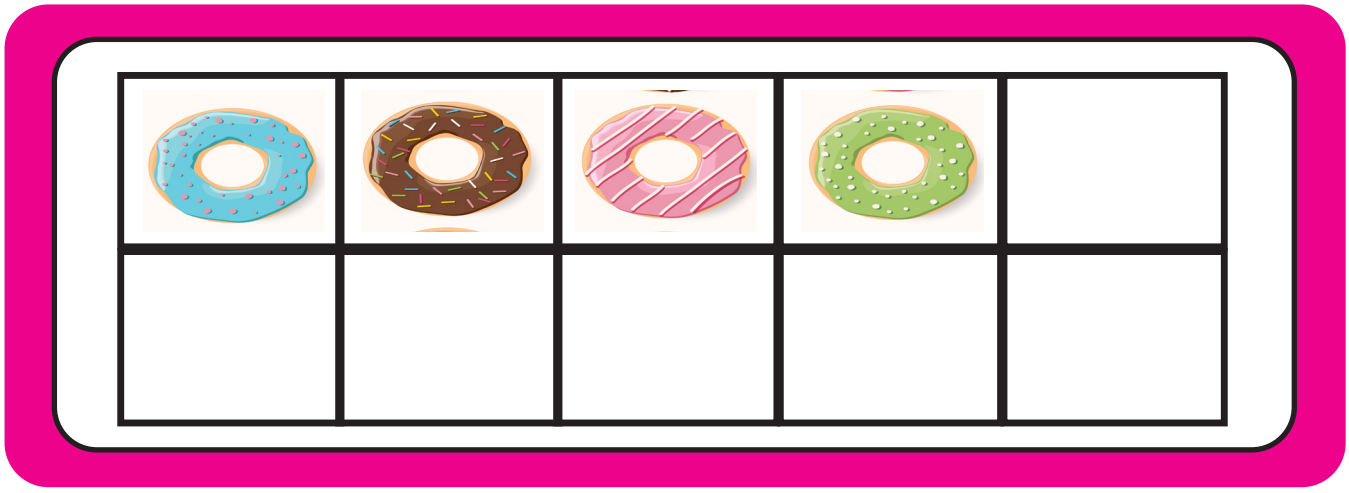

1	4	0

How many more to 8?

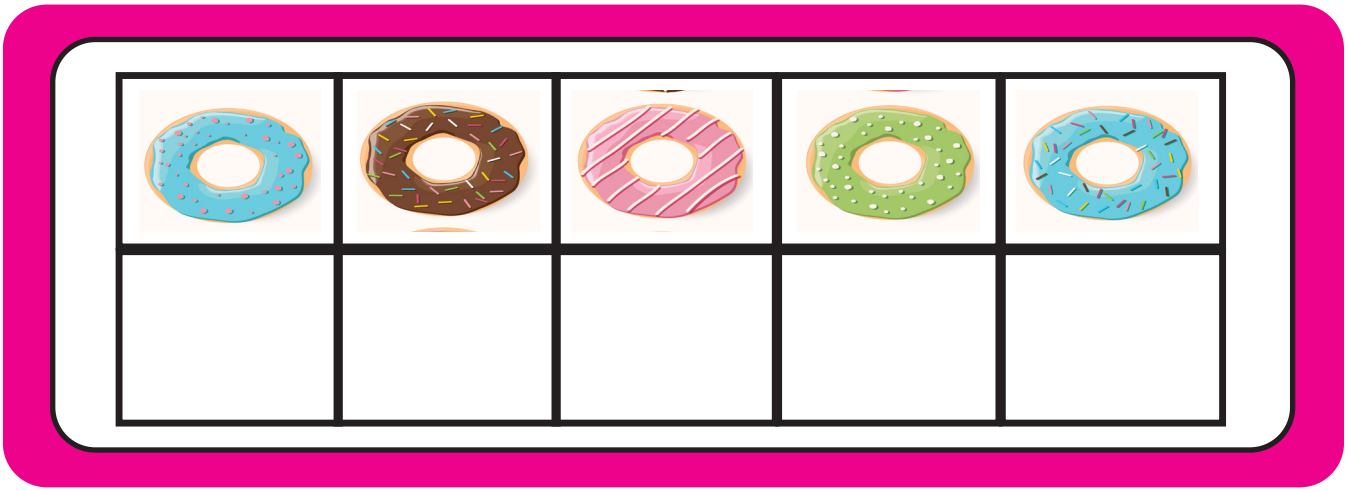

1	3	5

How many more to 8?

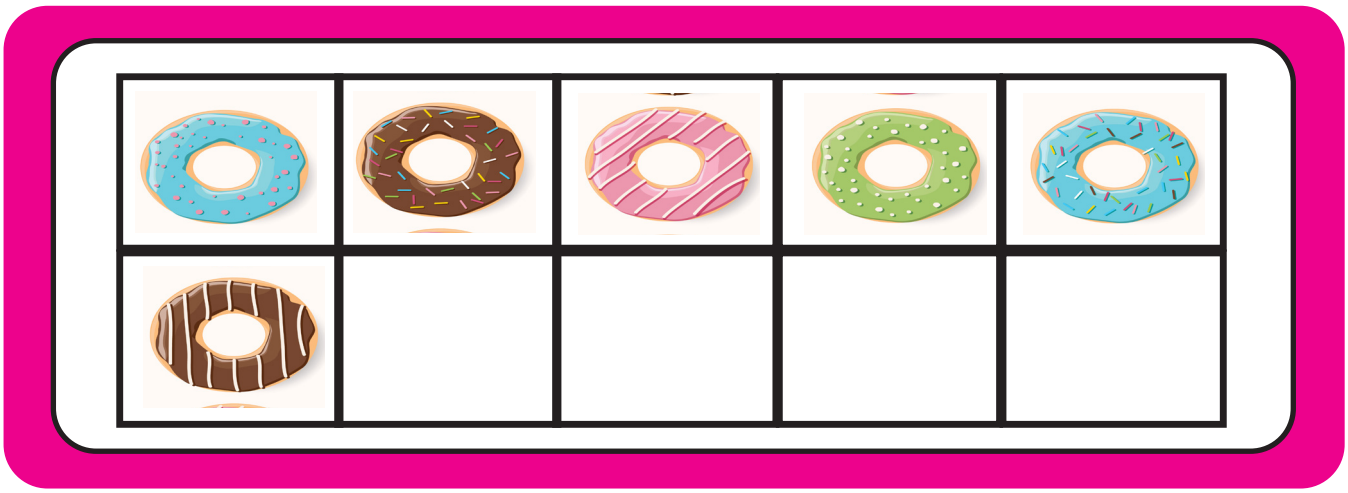

3	2	0

How many more to 8?

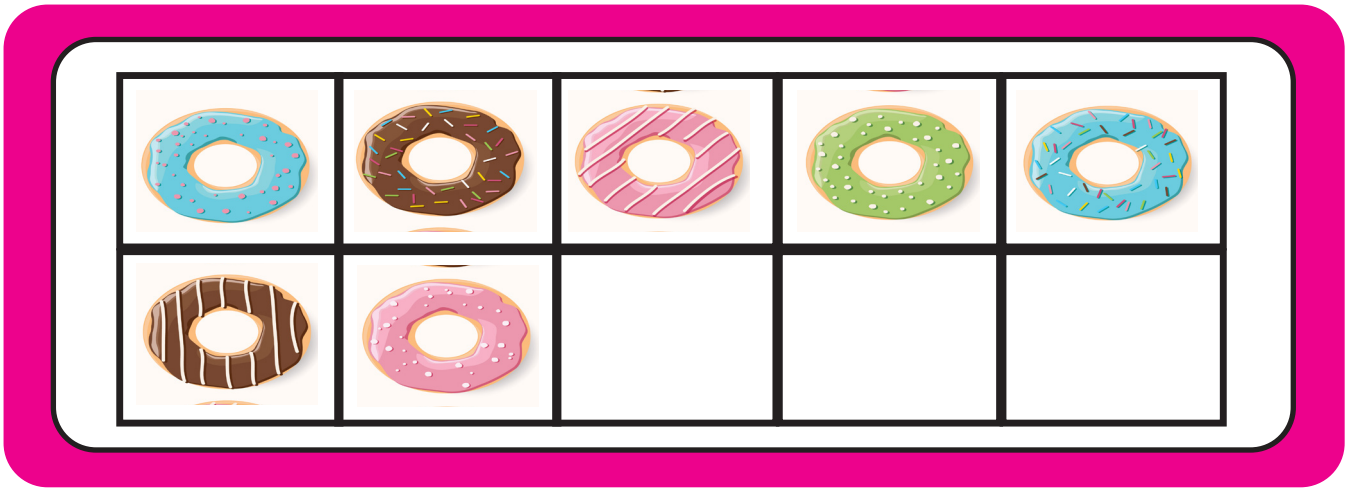

5	1	0

How many more to 8?

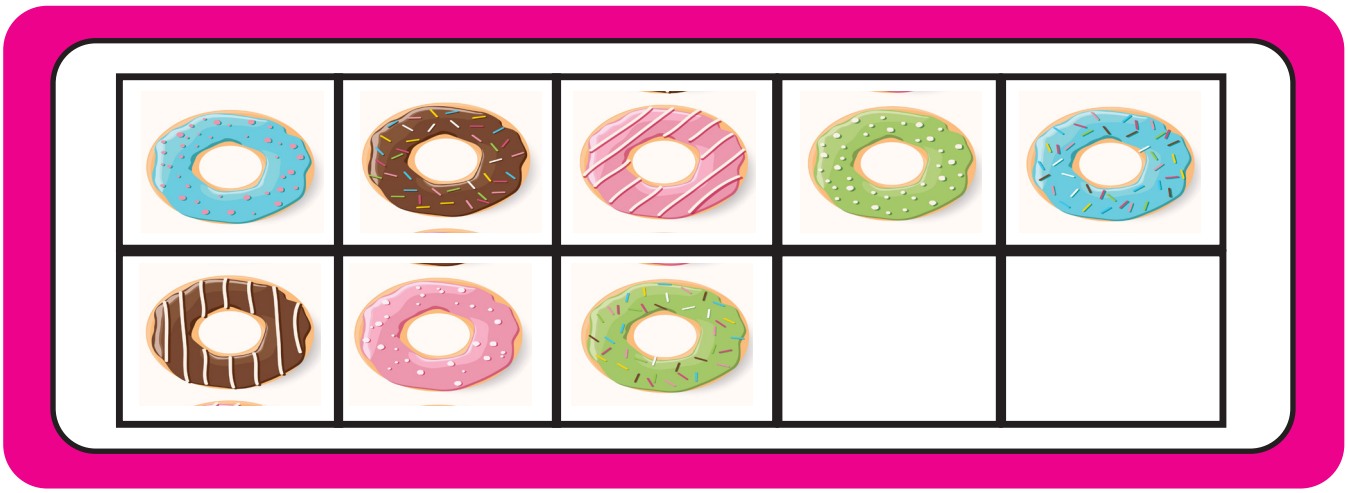

7	0	8

HÖW MANY

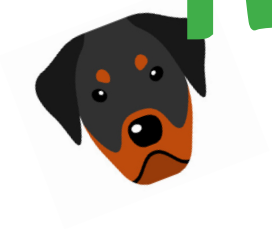

Möre tö

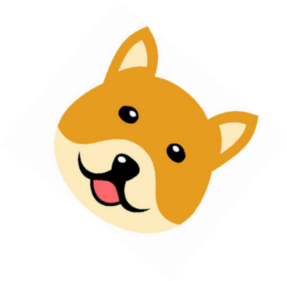

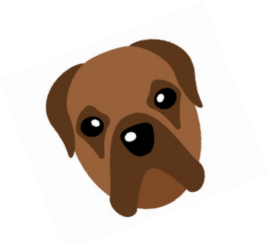

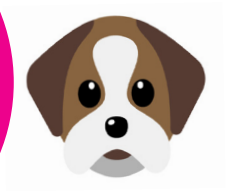

8?

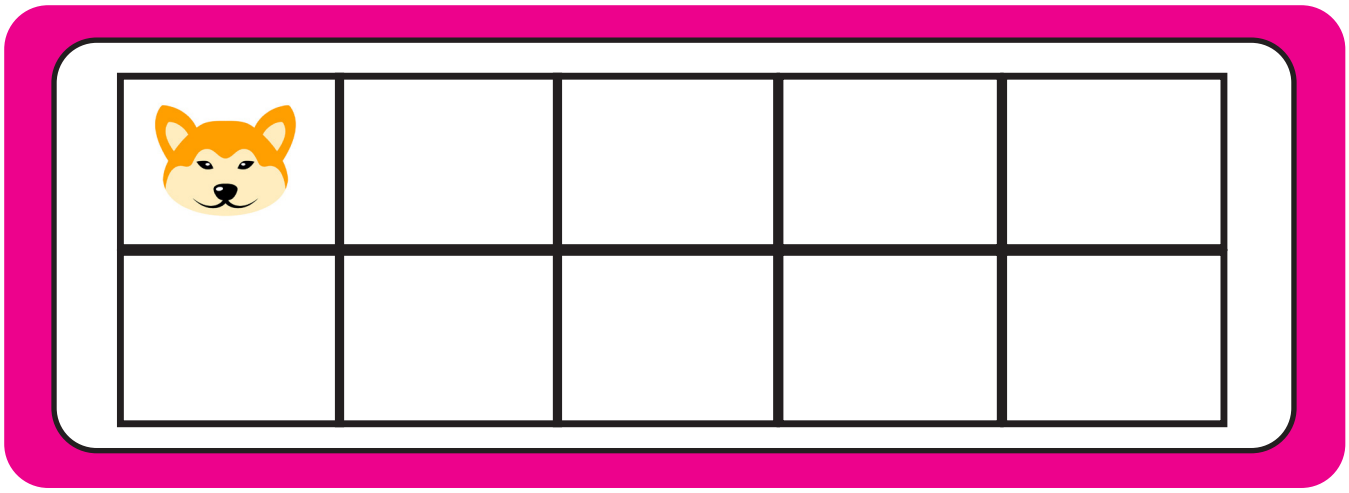

How many more to 8?

7	8	1

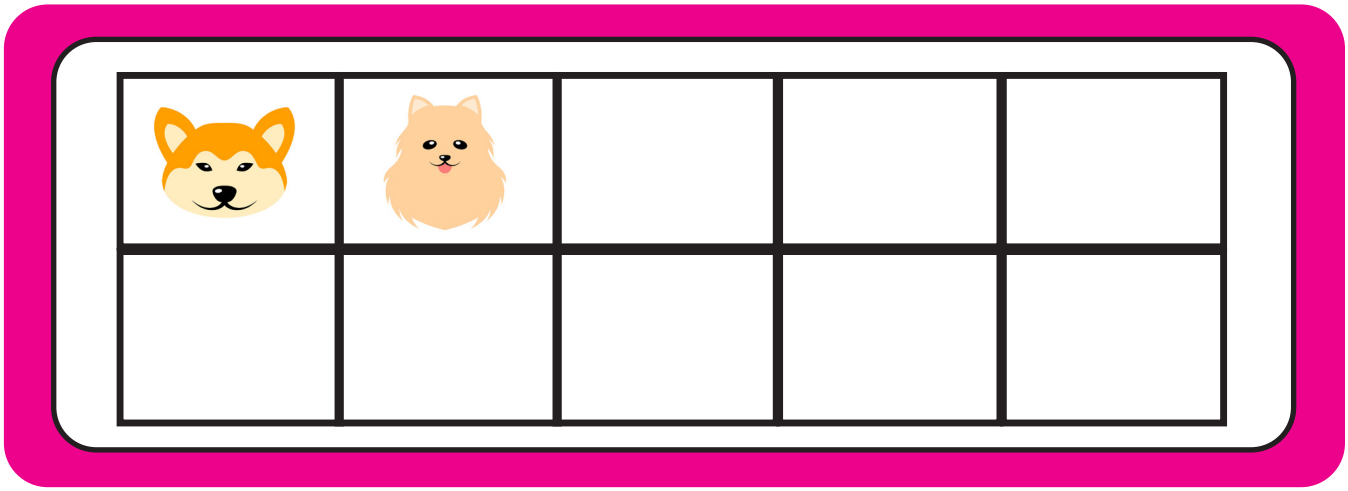

How many more to 8?

6	7	2

How many more to 8?

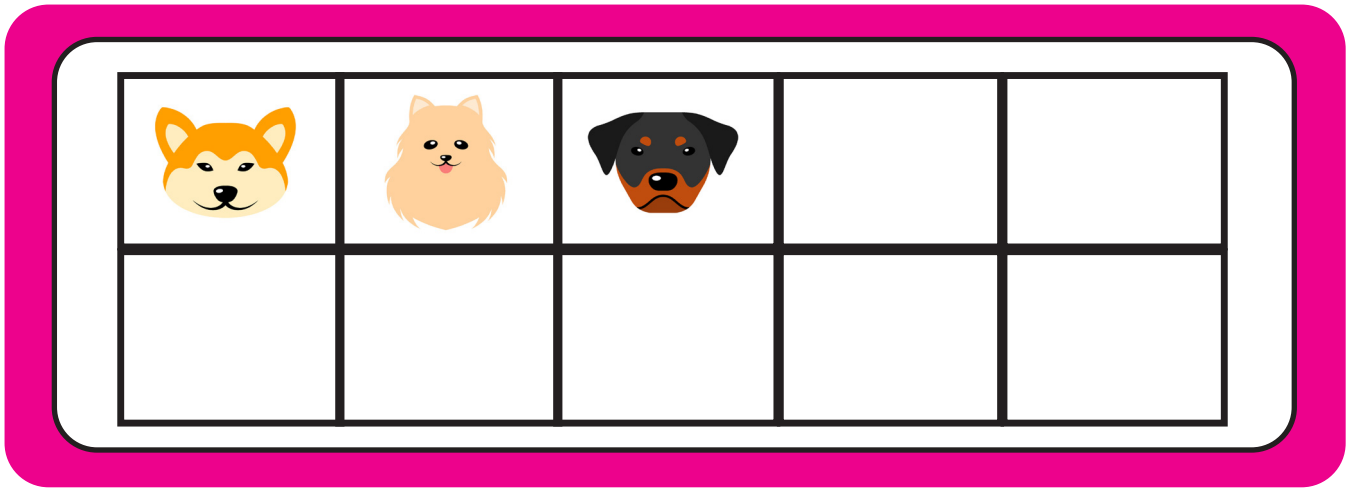

3	6	5

How many more to 8?

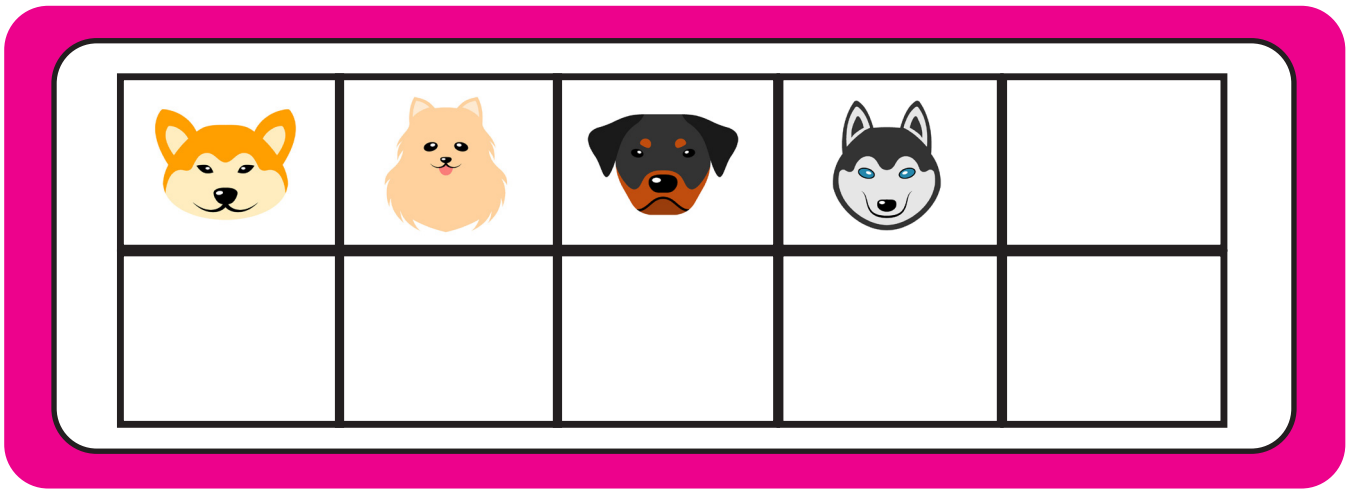

4	6	2

How many more to 8?

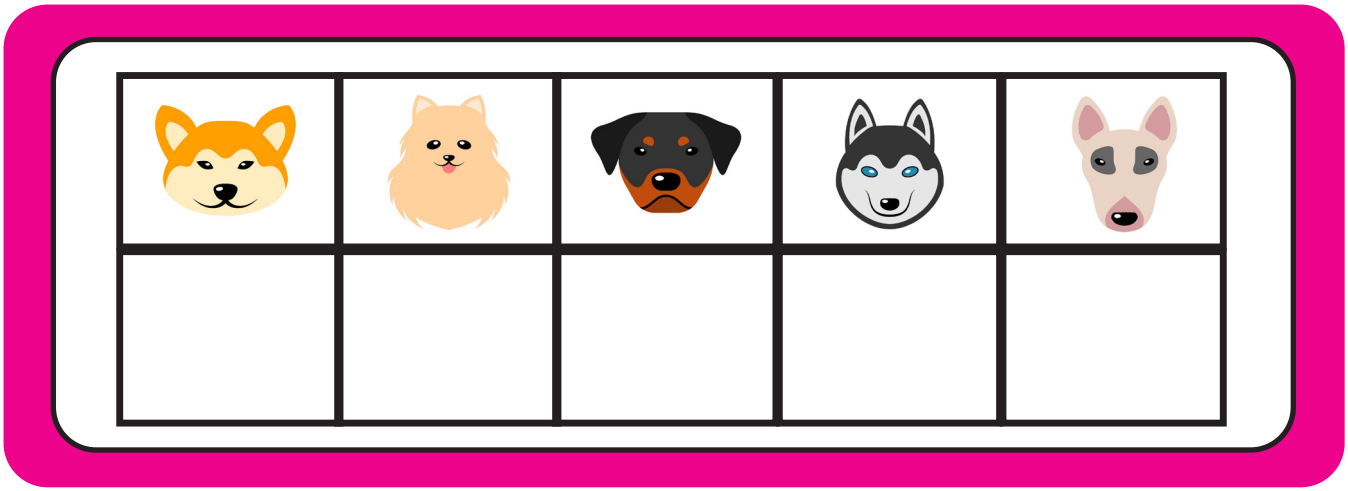

0	4	3

How many more to 8?

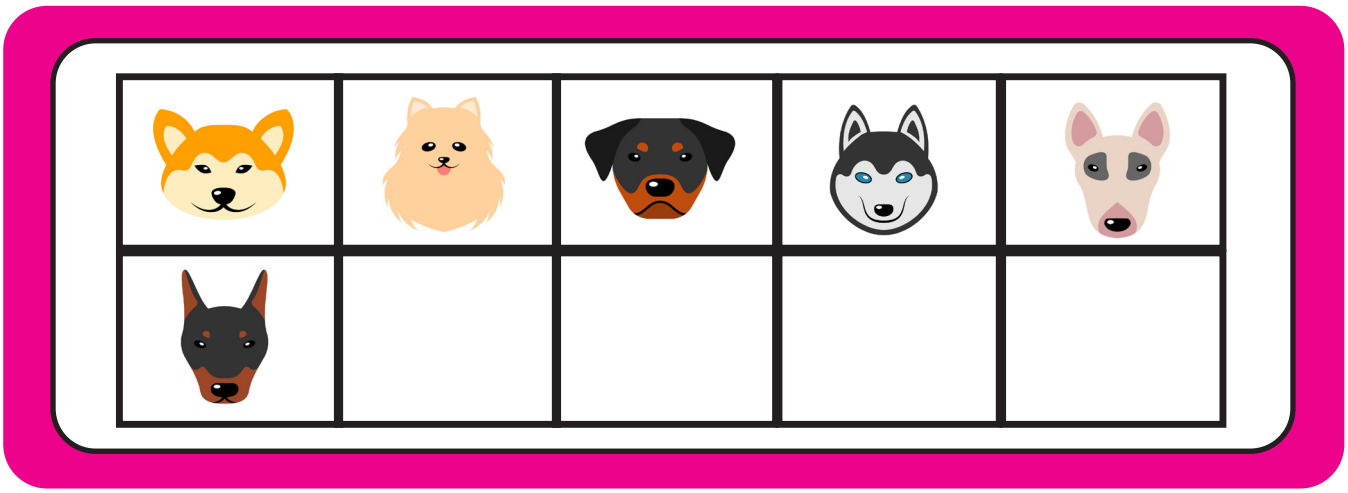

3	0	2

How many more to 8?

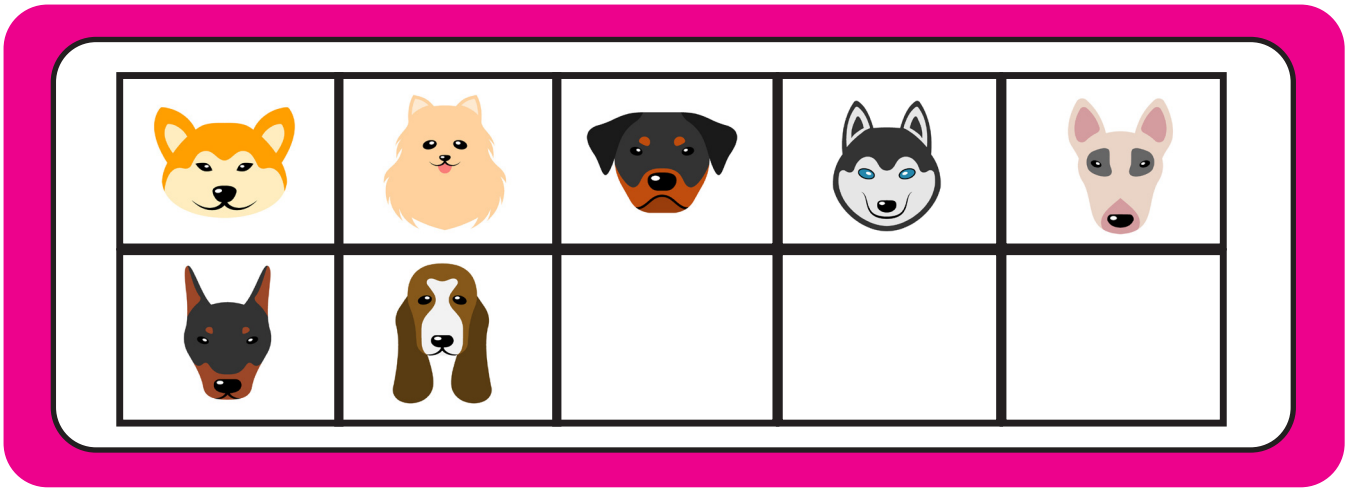

3	2	1

How many more to 8?

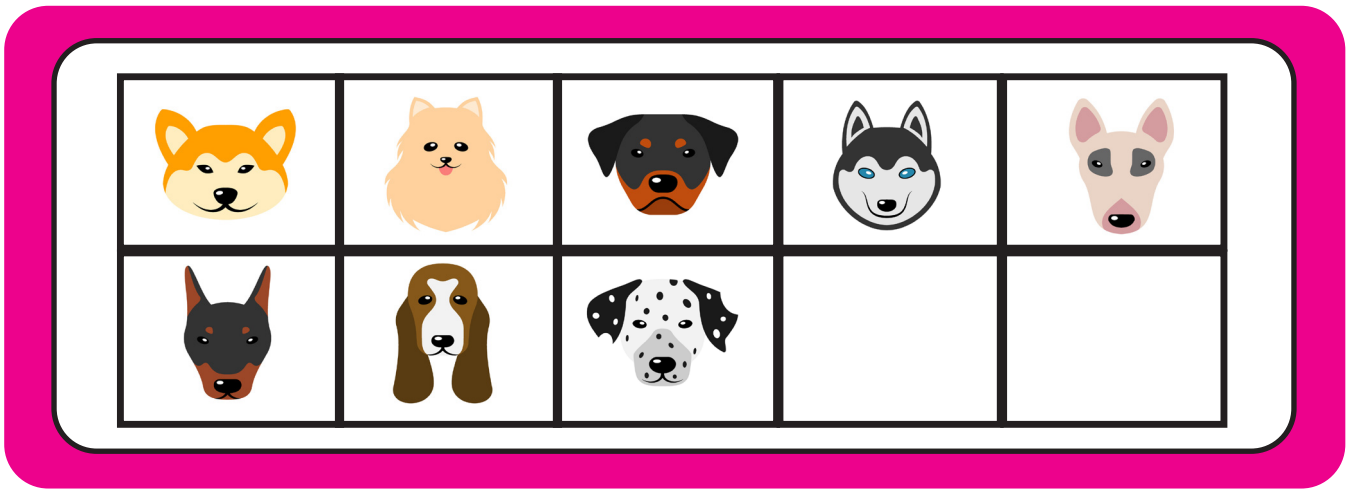

1	0	3

HÖW MANY

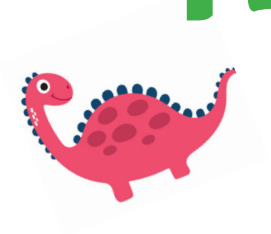

Möre tö

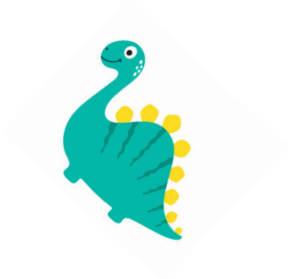

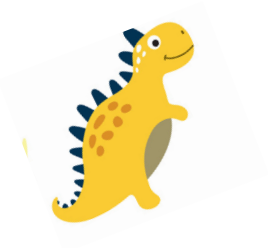

8?

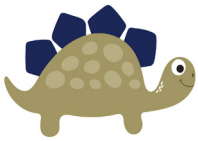

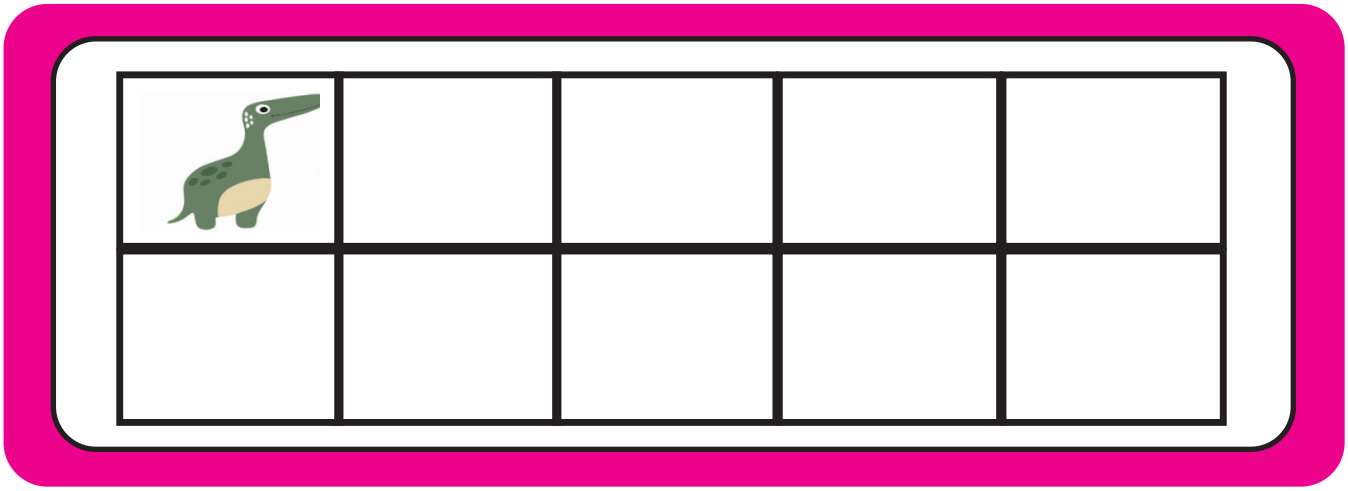

How many more to 8?

1	0	7

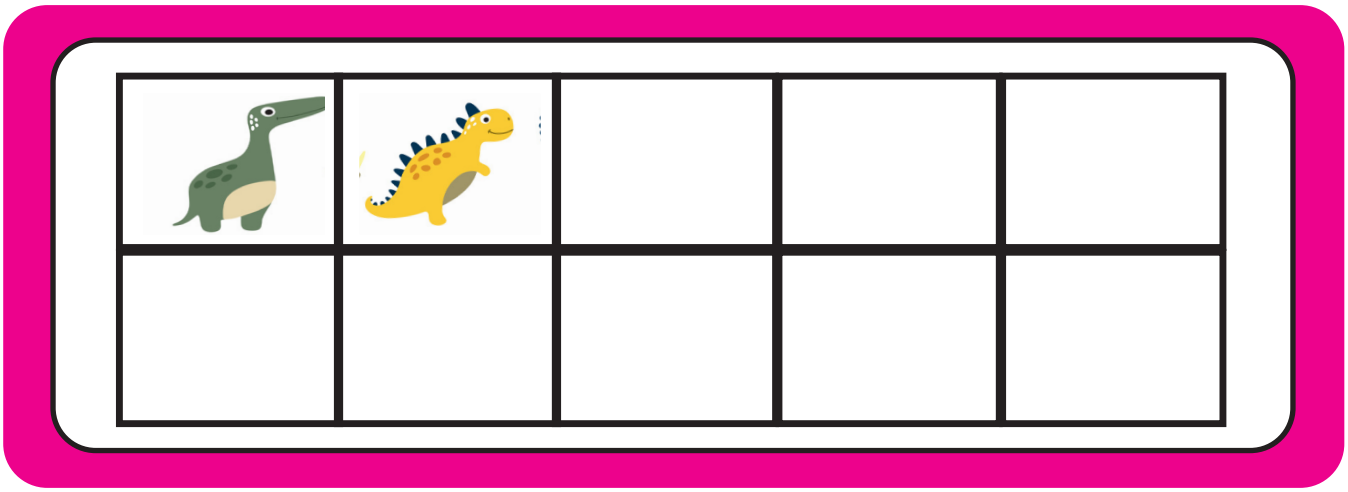

How many more to 8?

6	1	2

How many more to 8?

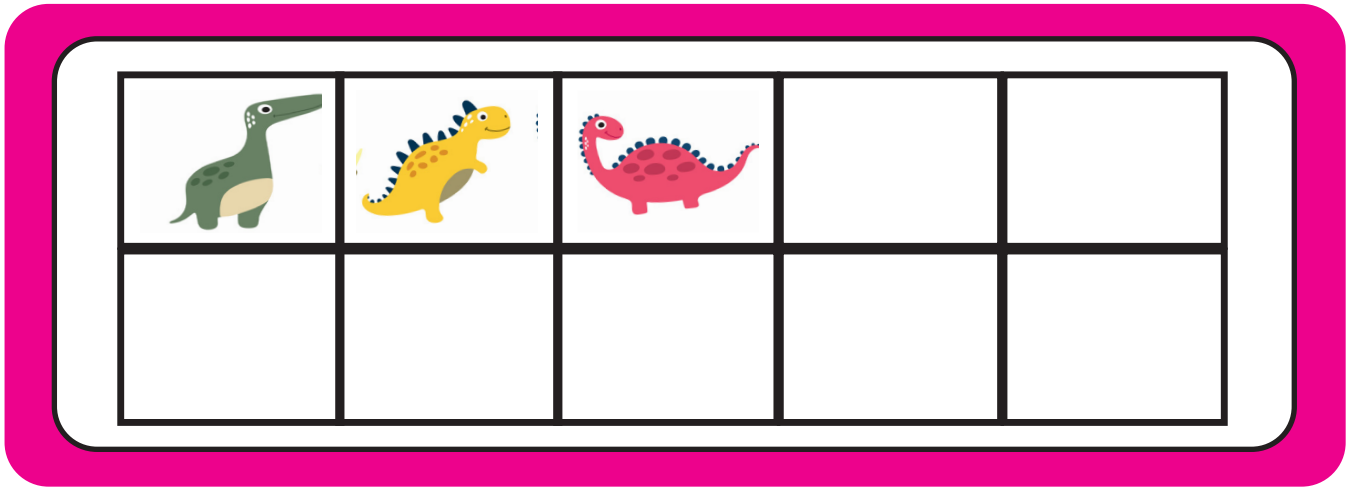

6	5	3

How many more to 8?

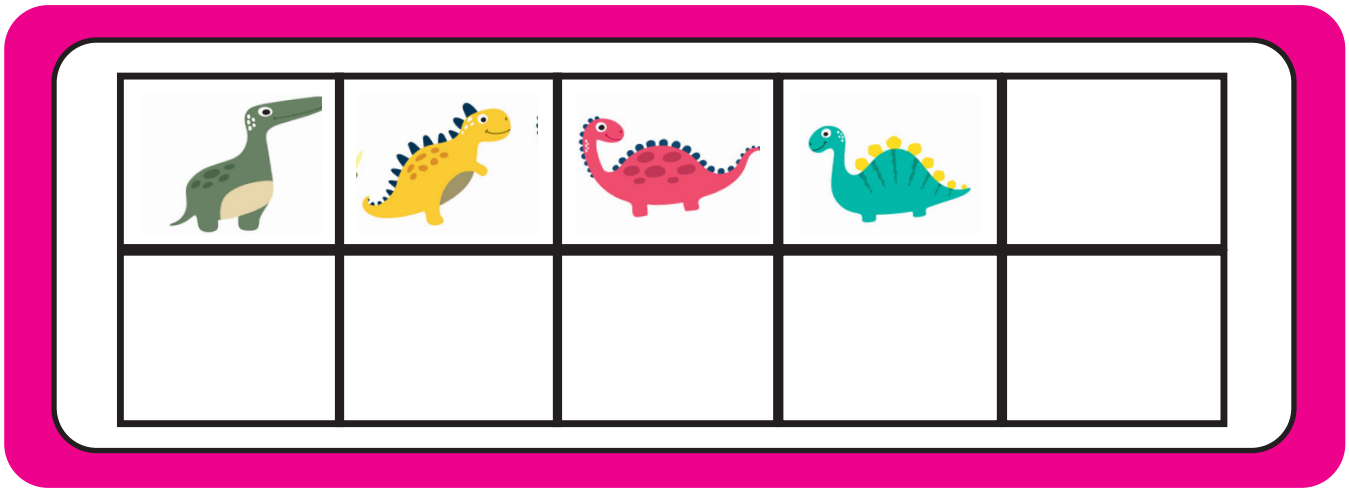

4	6	2

How many more to 8?

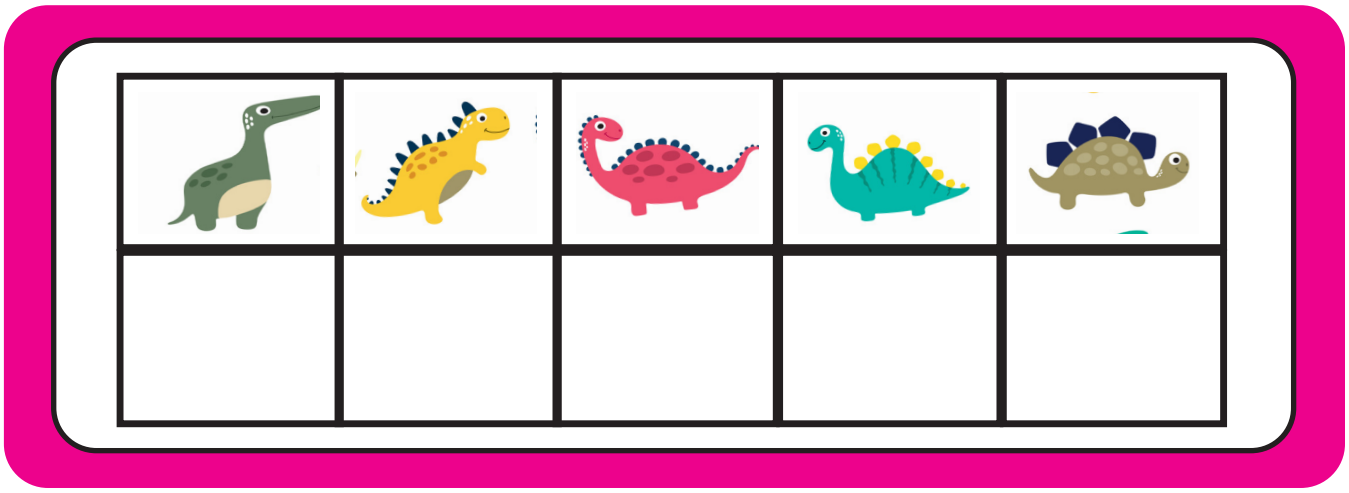

1	5	3

How many more to 8?

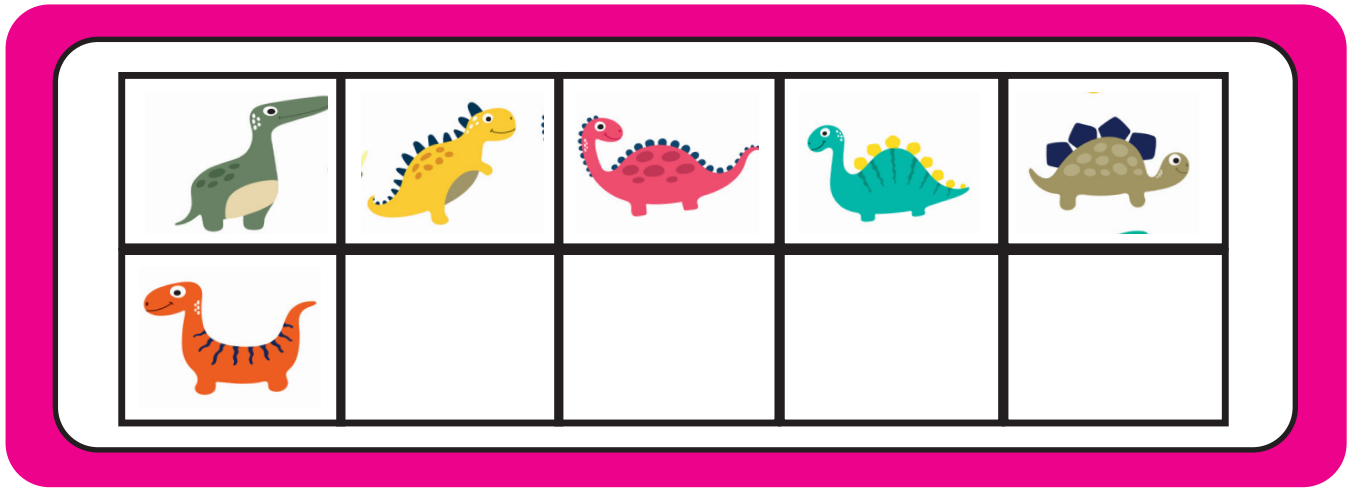

4	6	2

How many more to 8?

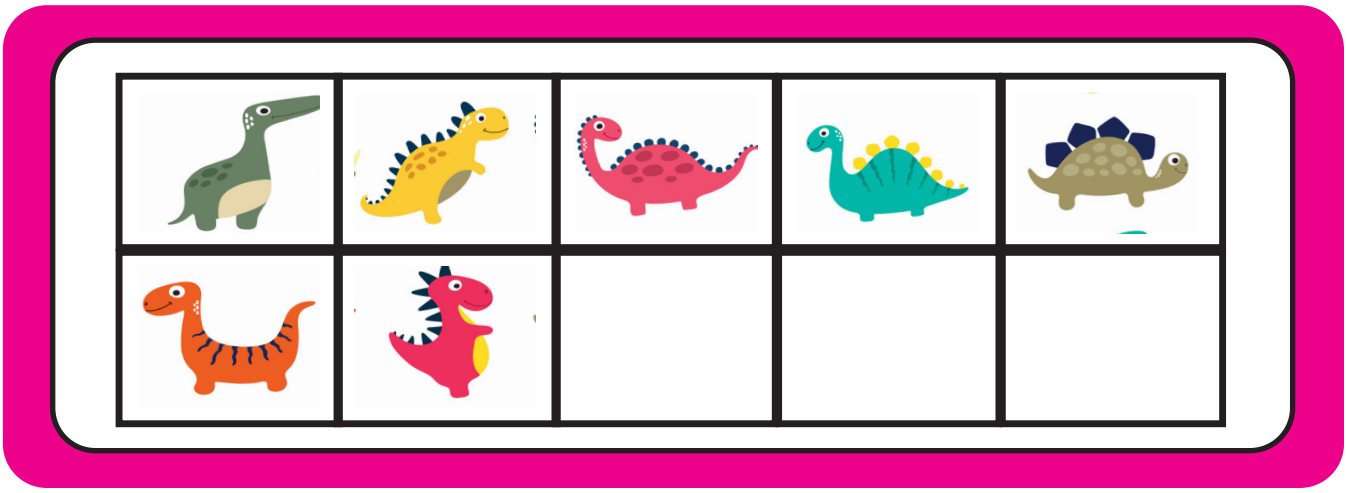

0	1	2

How many more to 8?

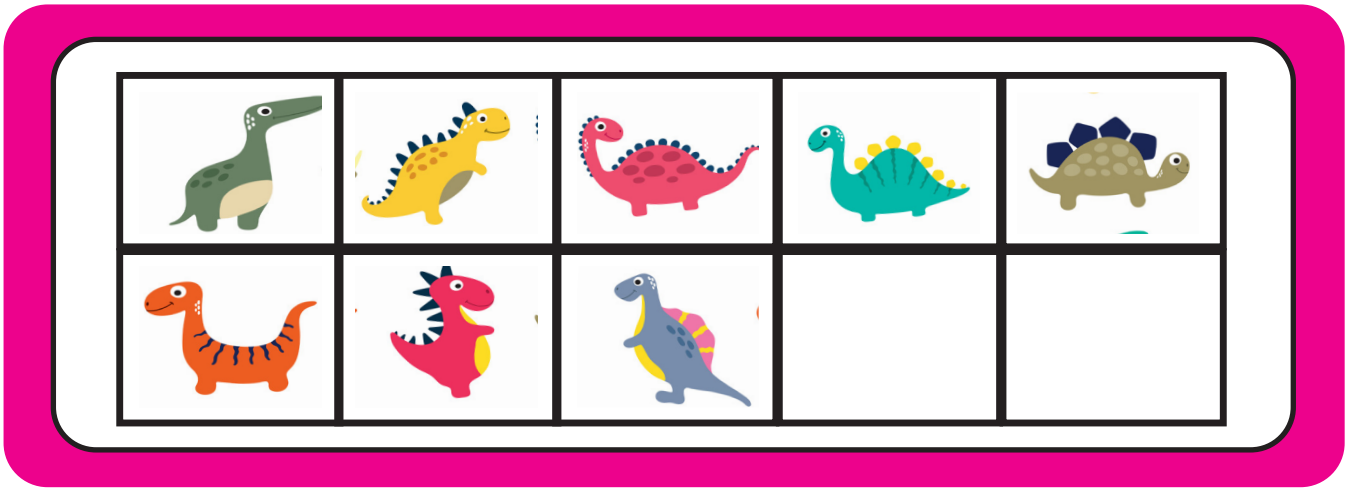

8	2	0

HÖW MANY

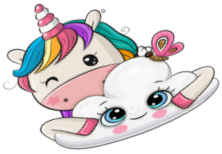

Möre tö

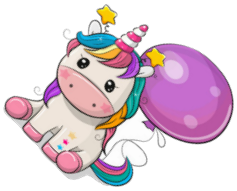

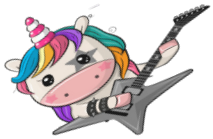

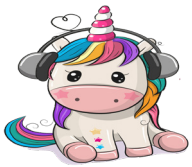

8?

How many more to 8?

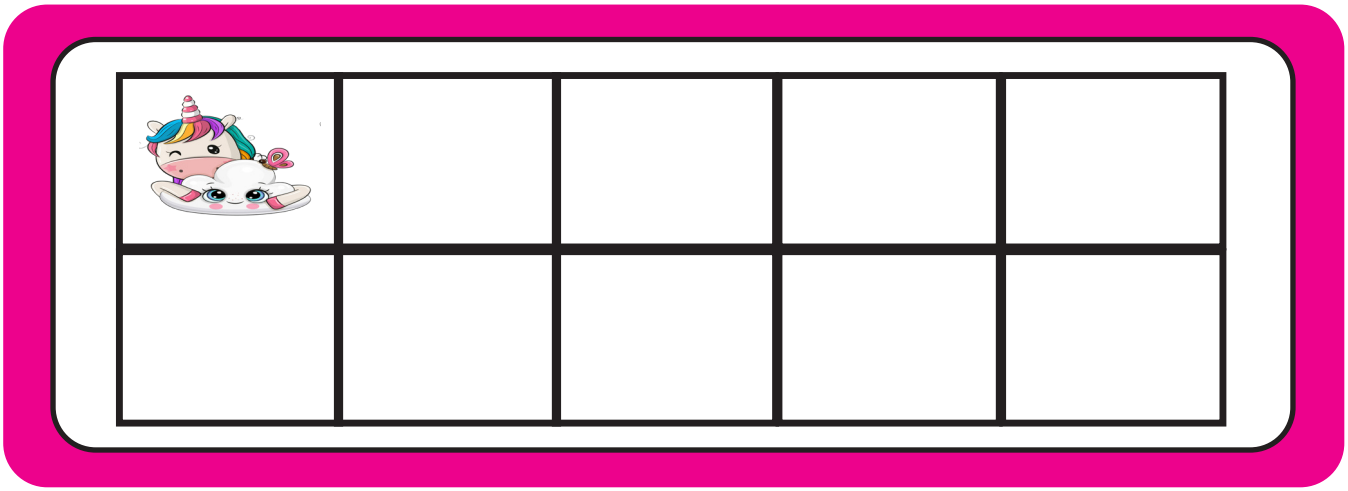

1	8	7

How many more to 8?

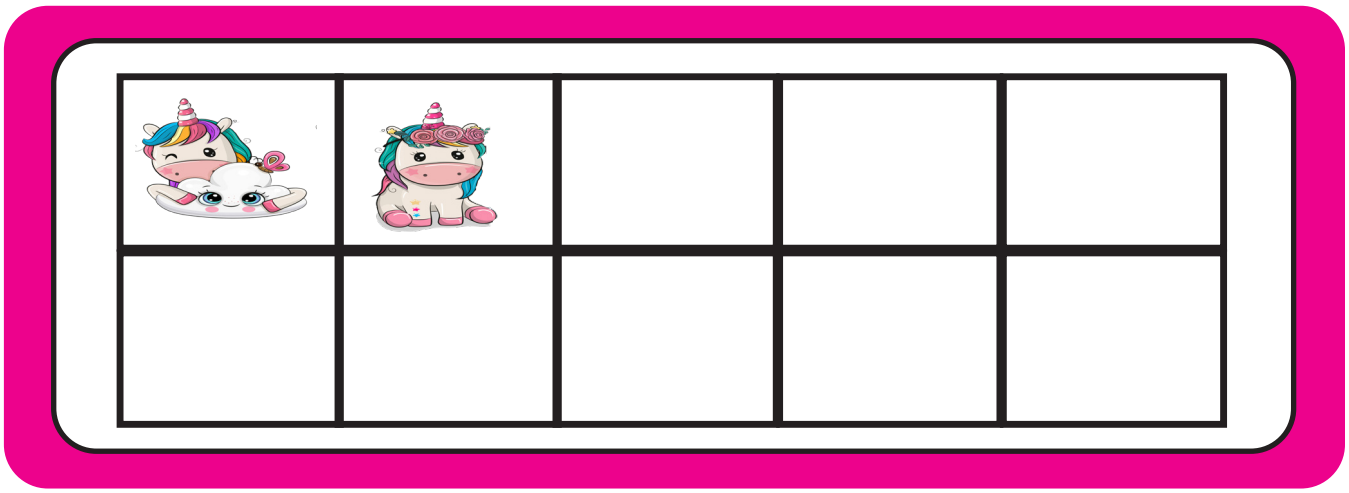

6	3	2

How many more to 8?

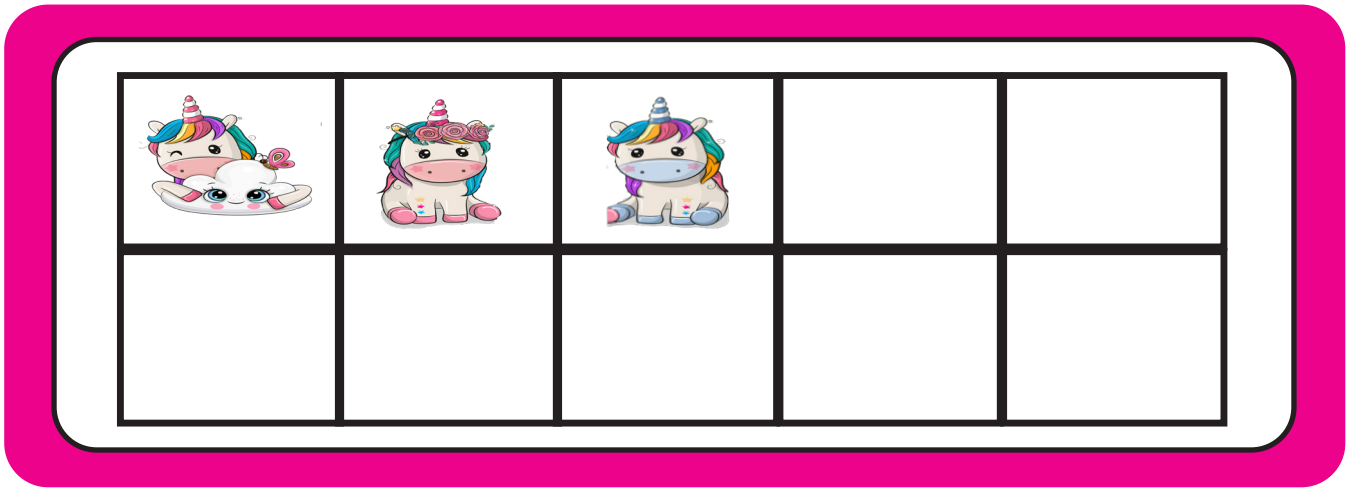

1	5	3

How many more to 8?

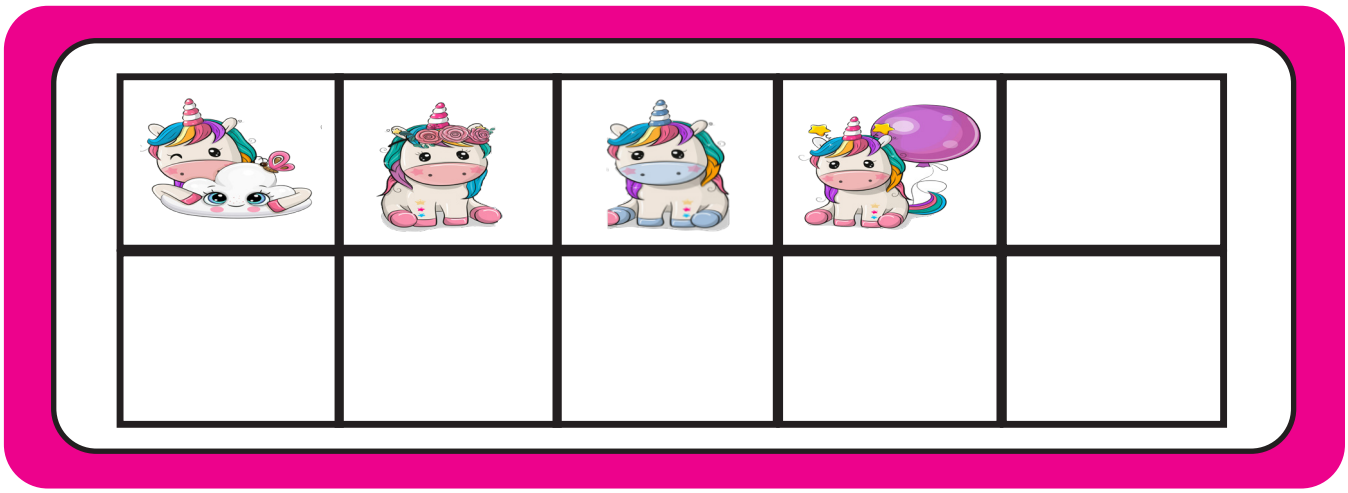

4	8	2

How many more to 8?

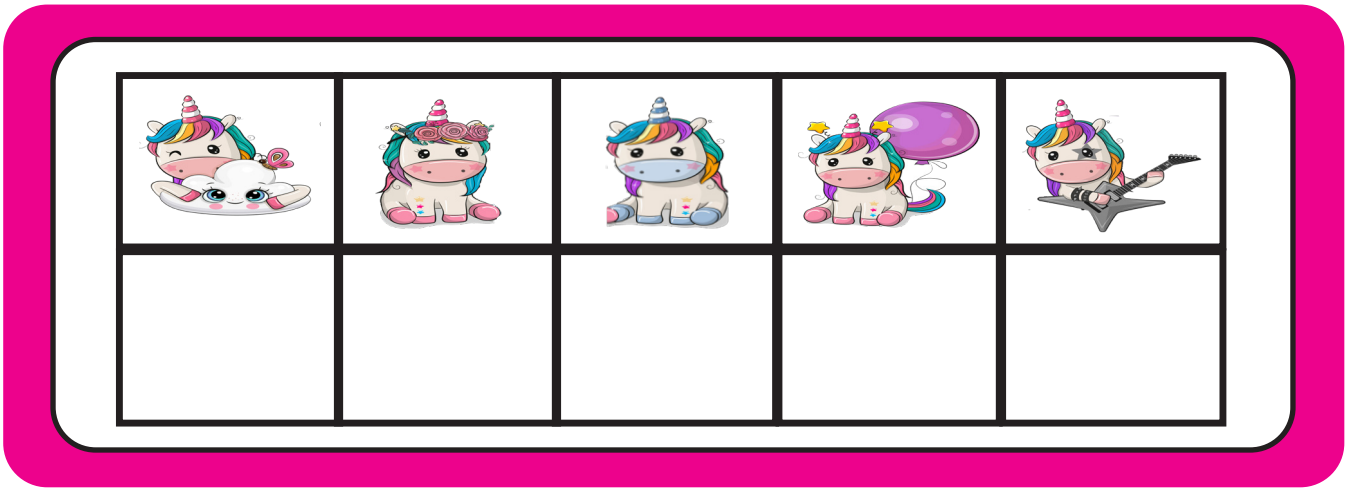

0	3	1

How many more to 8?

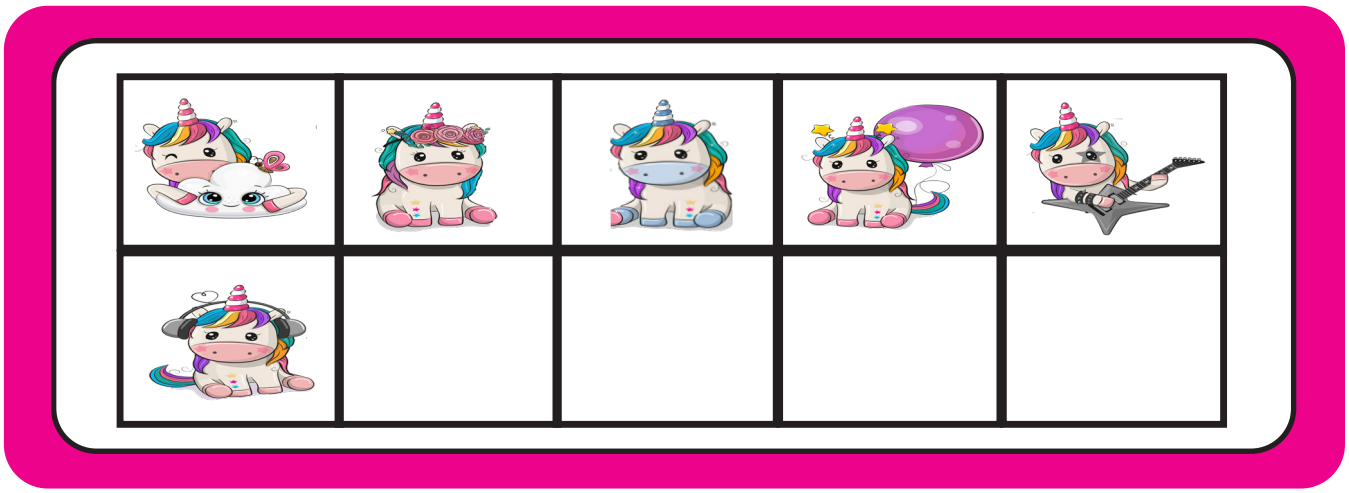

4	0	2

How many more to 8 ?

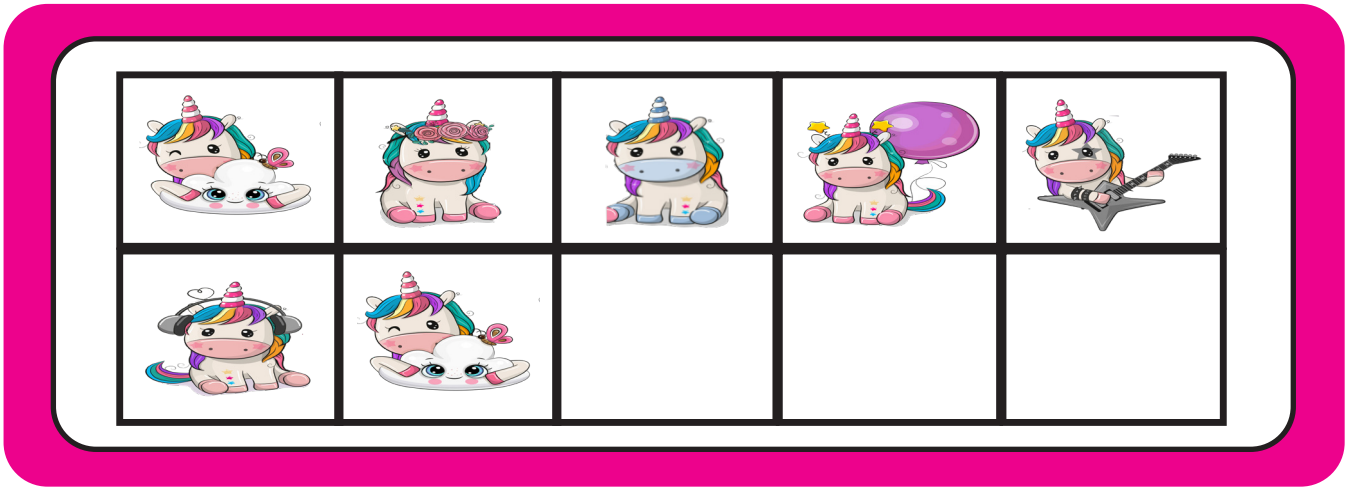

1	7	0

How many more to 8?

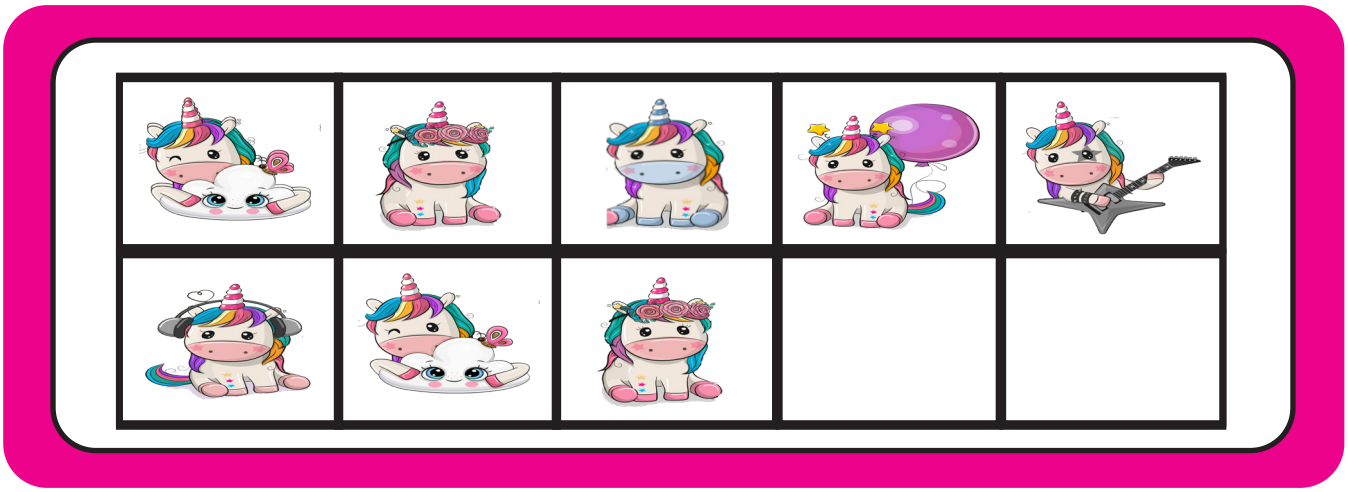

1	0	8

HÖW MANY

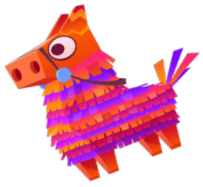

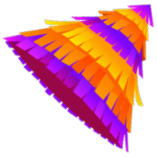

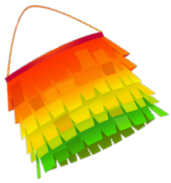

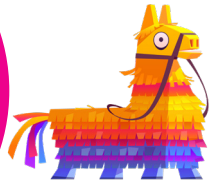

Möre tö

8?

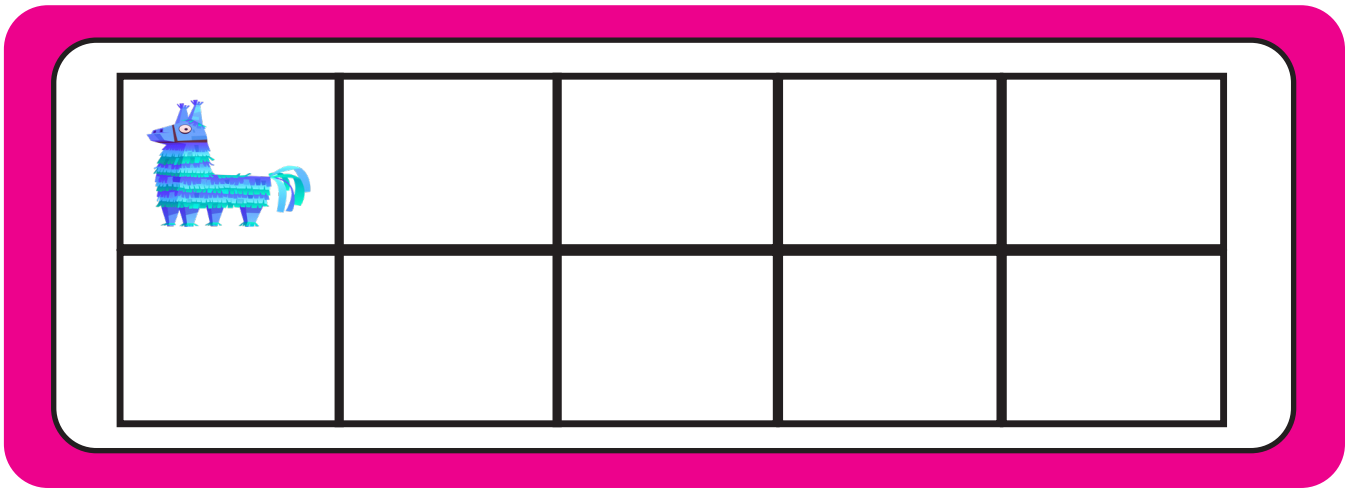

How many more to 8?

2	0	7

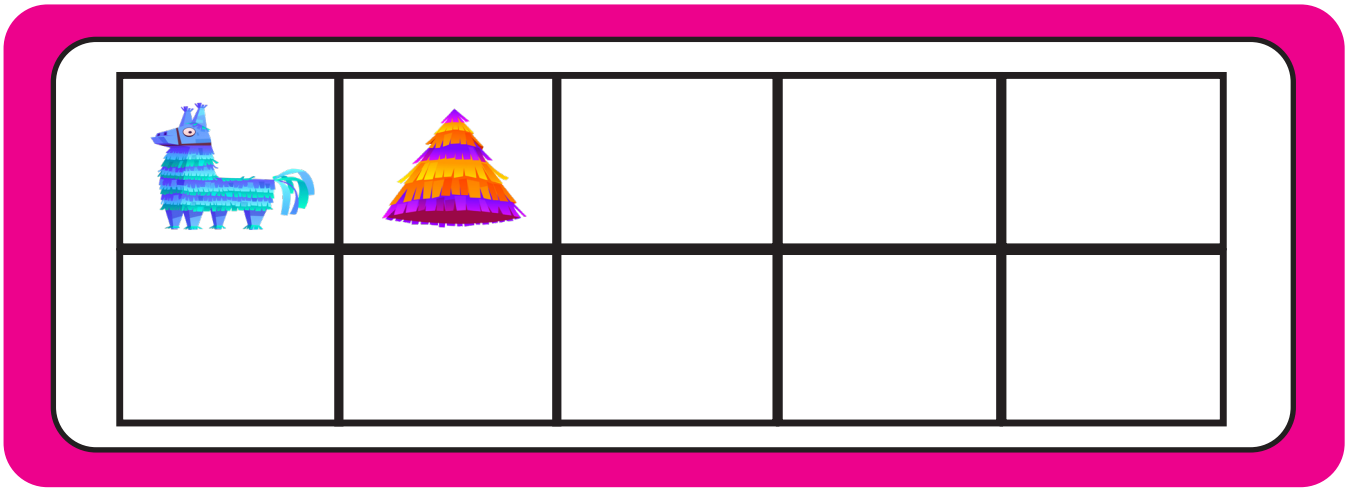

How many more to 8?

6	1	2

How many more to 8?

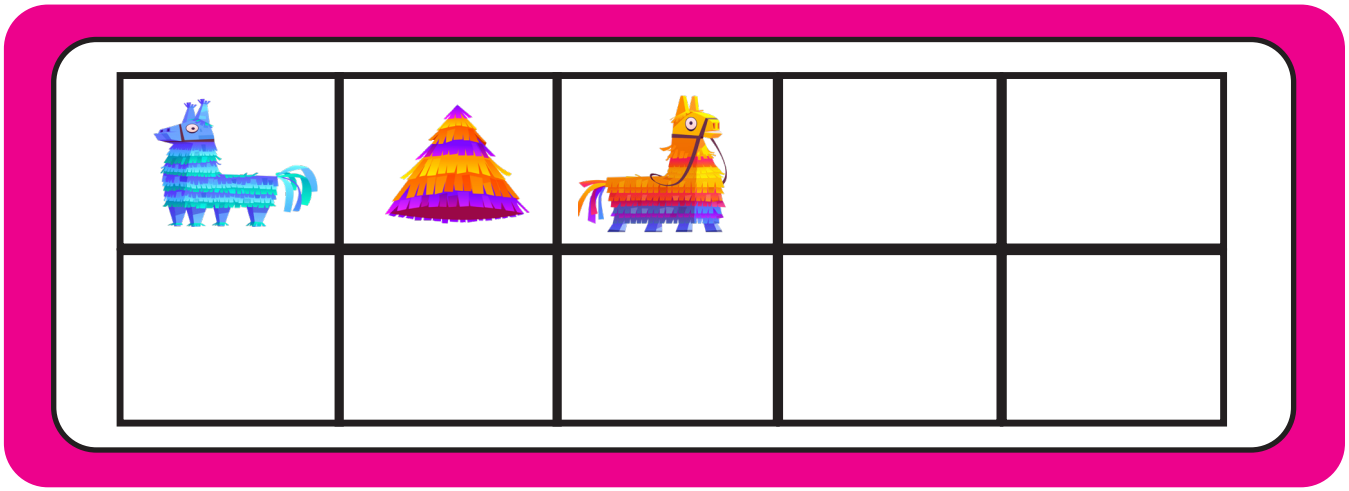

6	5	3

How many more to 8?

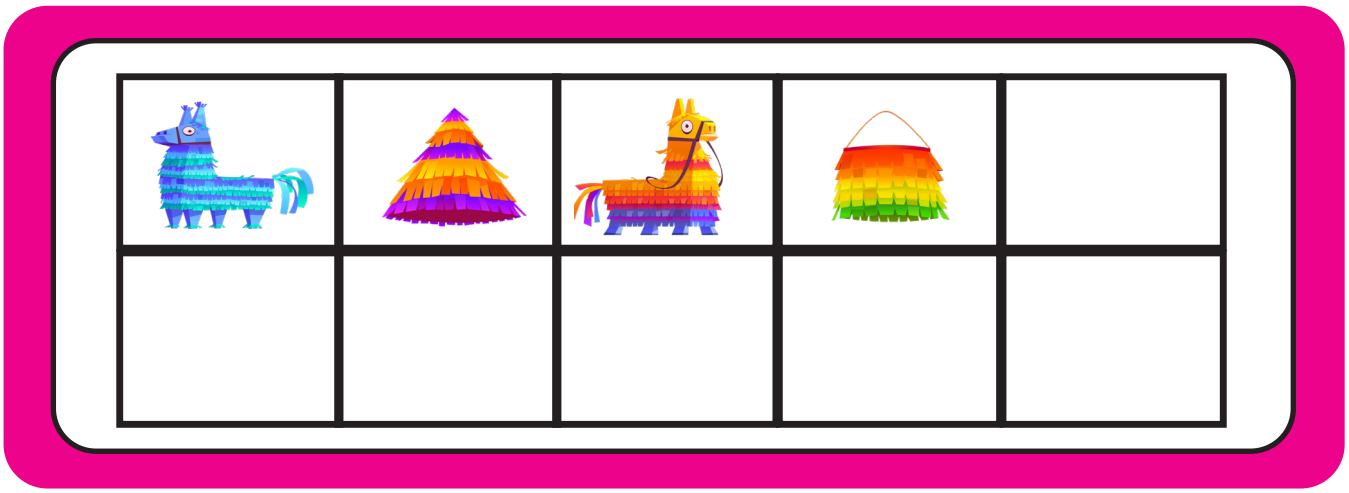

4	6	5

How many more to 8?

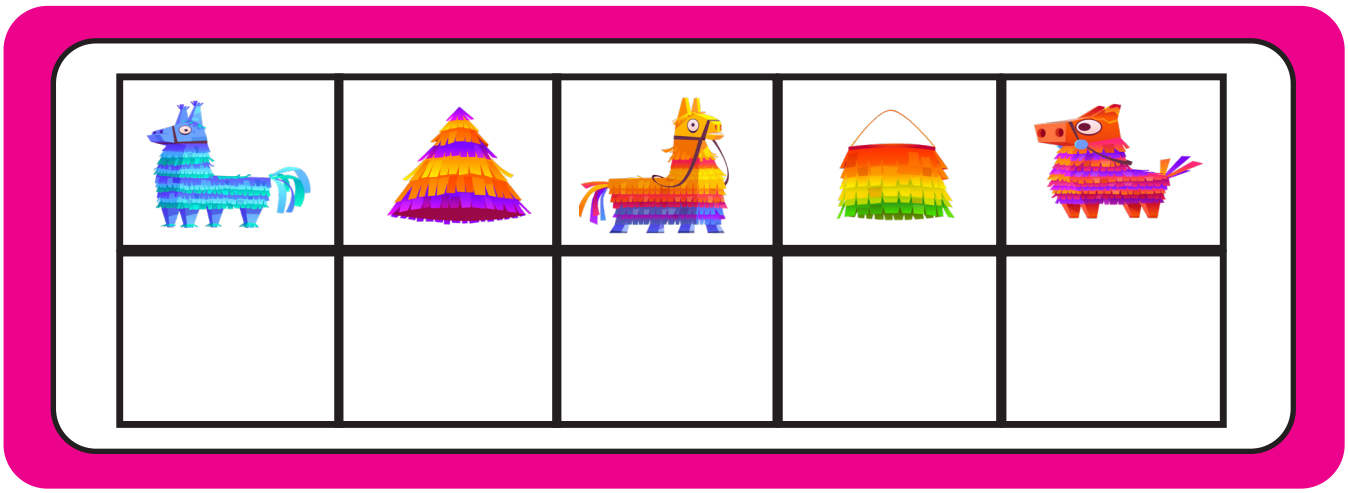

5	0	3

How many more to 8?

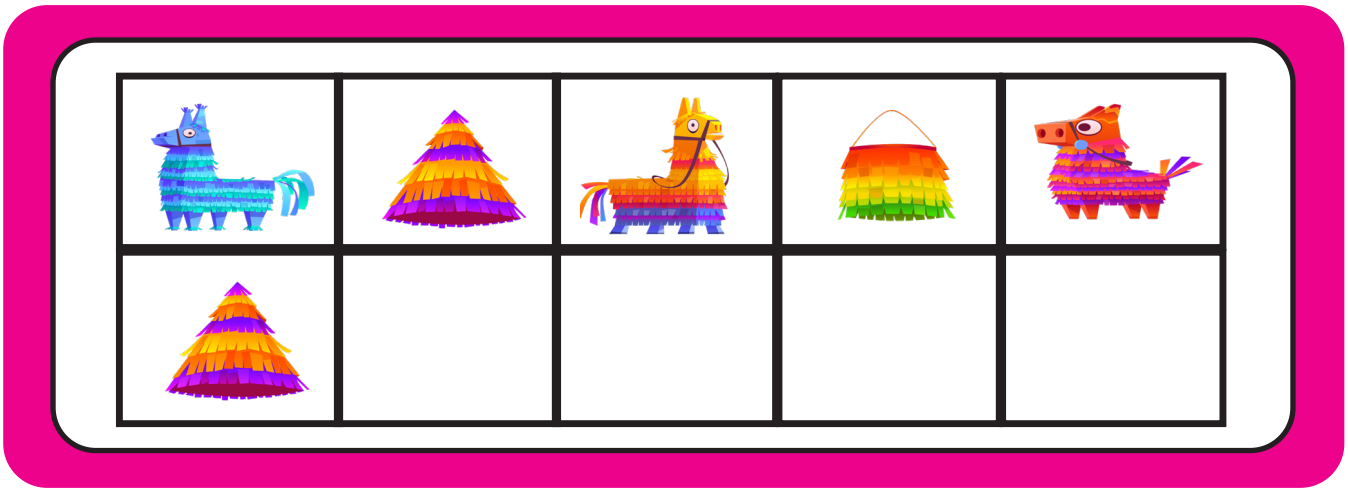

4	2	6

How many more to 8?

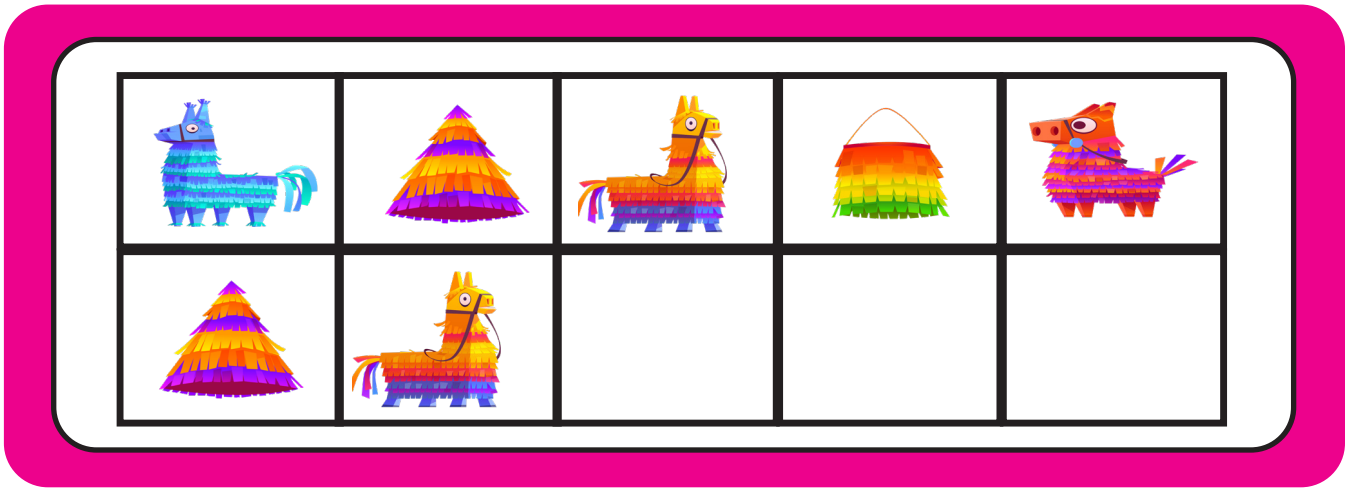

2	1	3

How many more to 8?

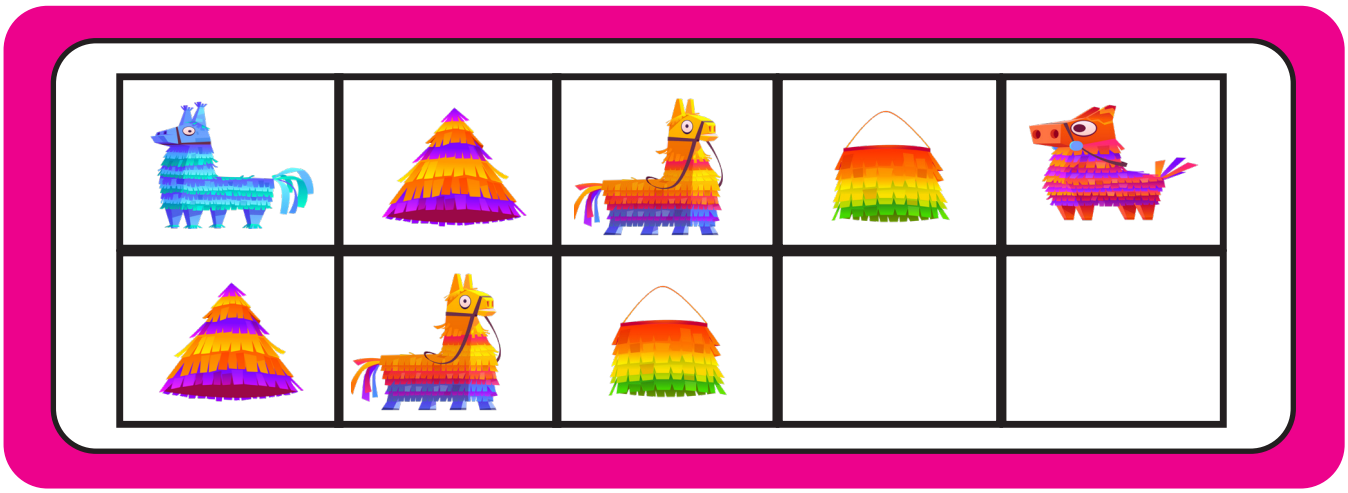

4	8	0