HÖW MANY

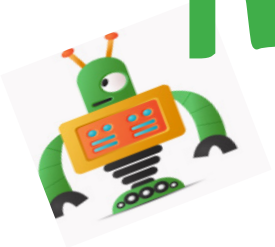

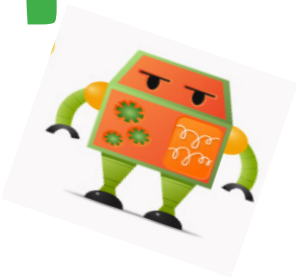

Möre tö

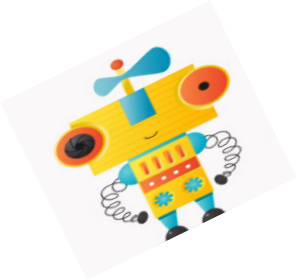

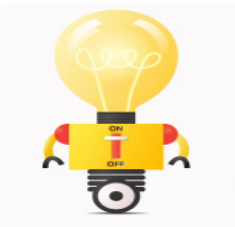

9?

How many more to 9?

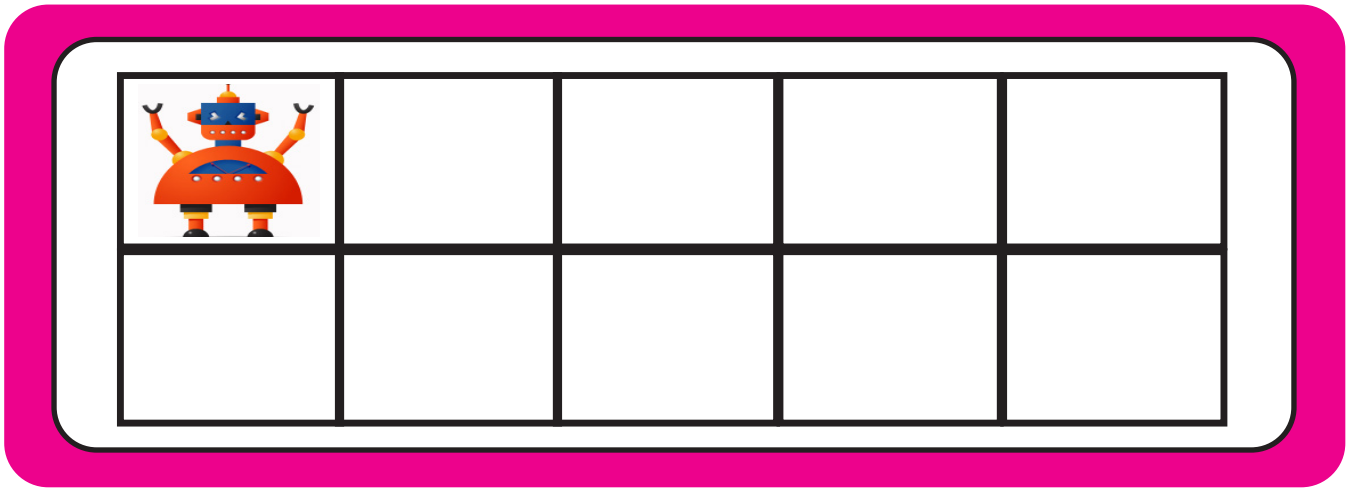

8	5	9

How many more to 9?

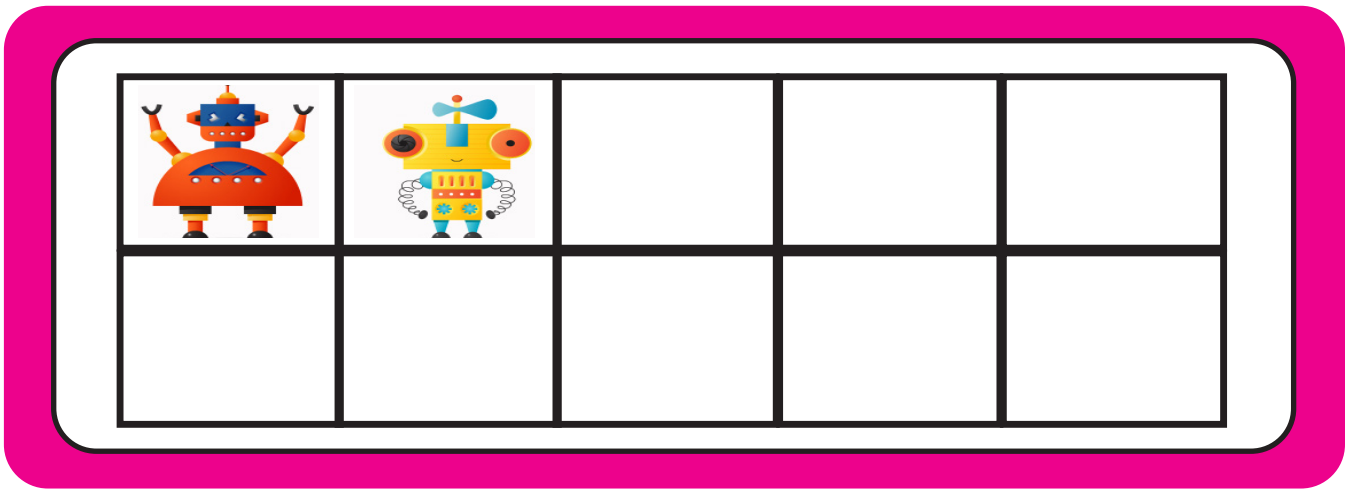

7	2	4

How many more to 9?

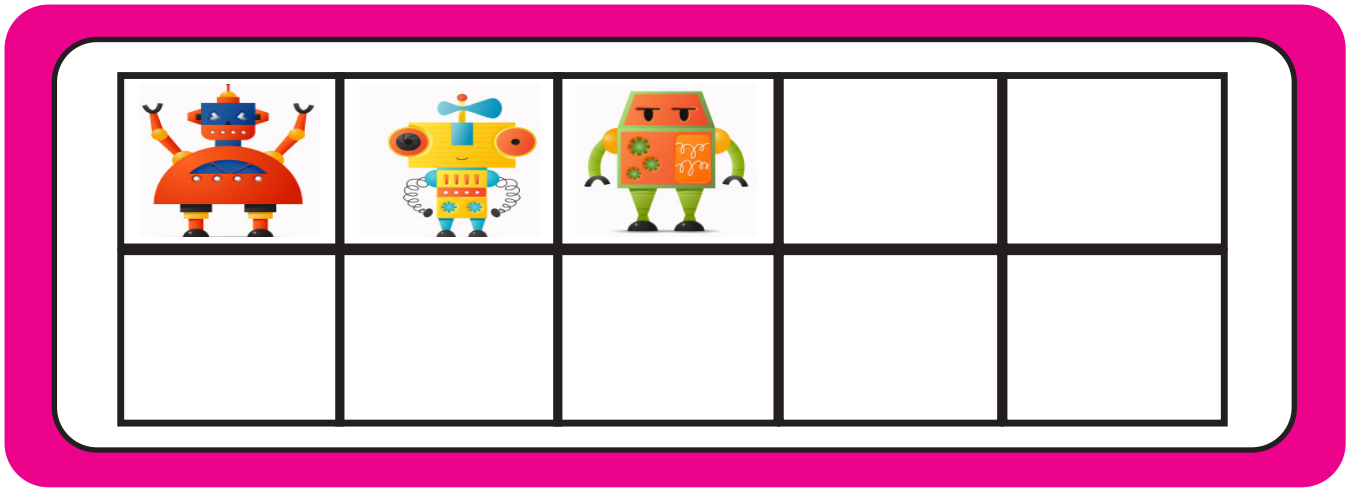

4	1	6

How many more to 9?

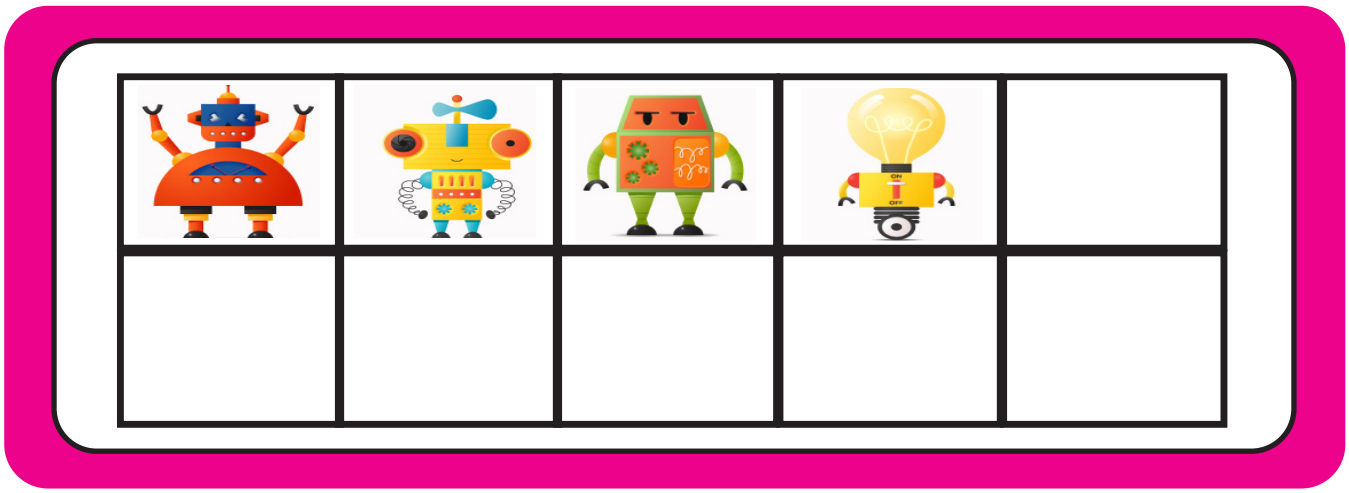

4	5	8

How many more to 9?

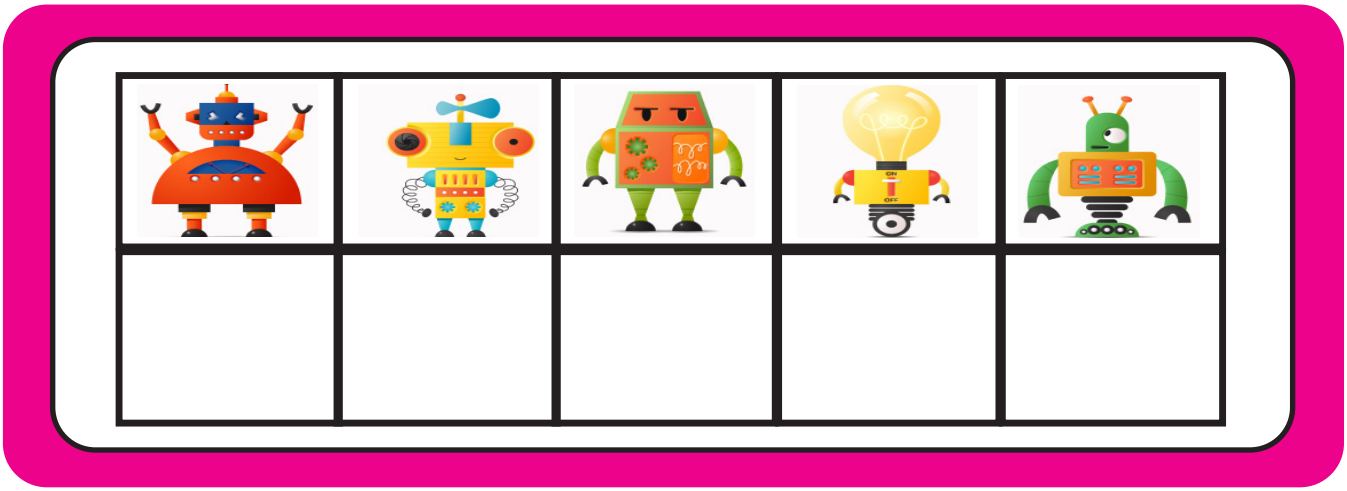

0	4	7

How many more to 9?

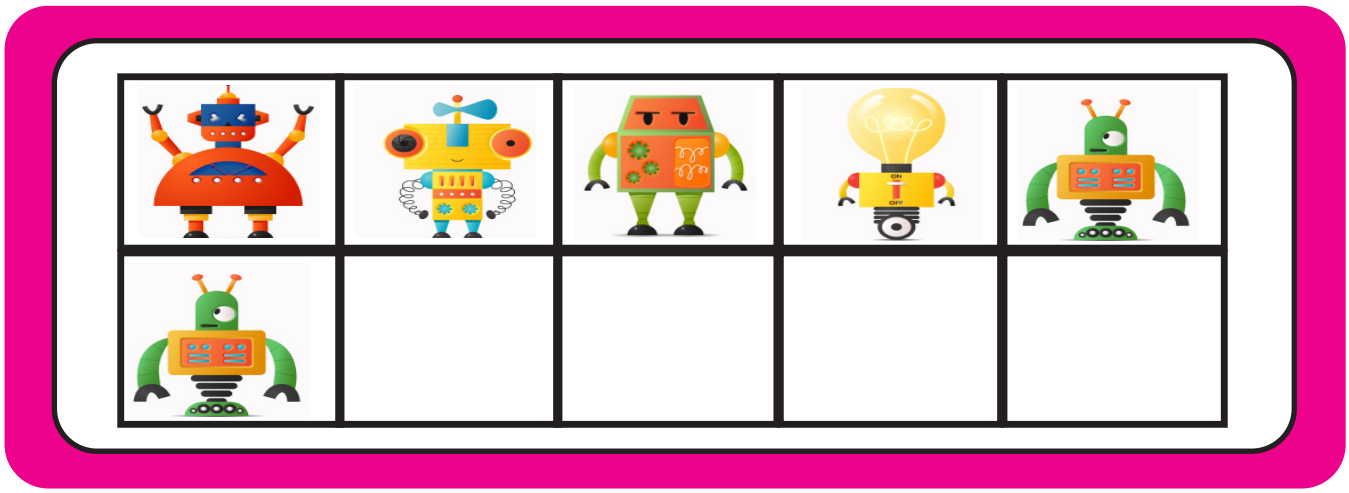

6	3	4

How many more to 9?

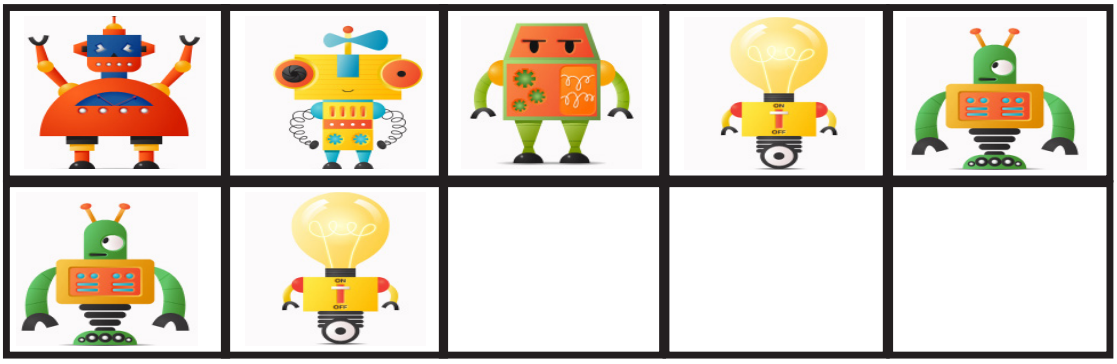

2	9	0

How many more to 9?

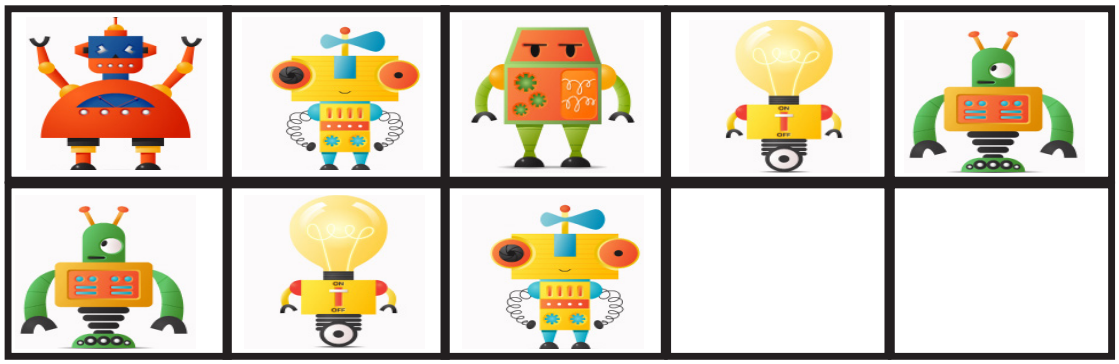

5	1	3

How many more to 9?

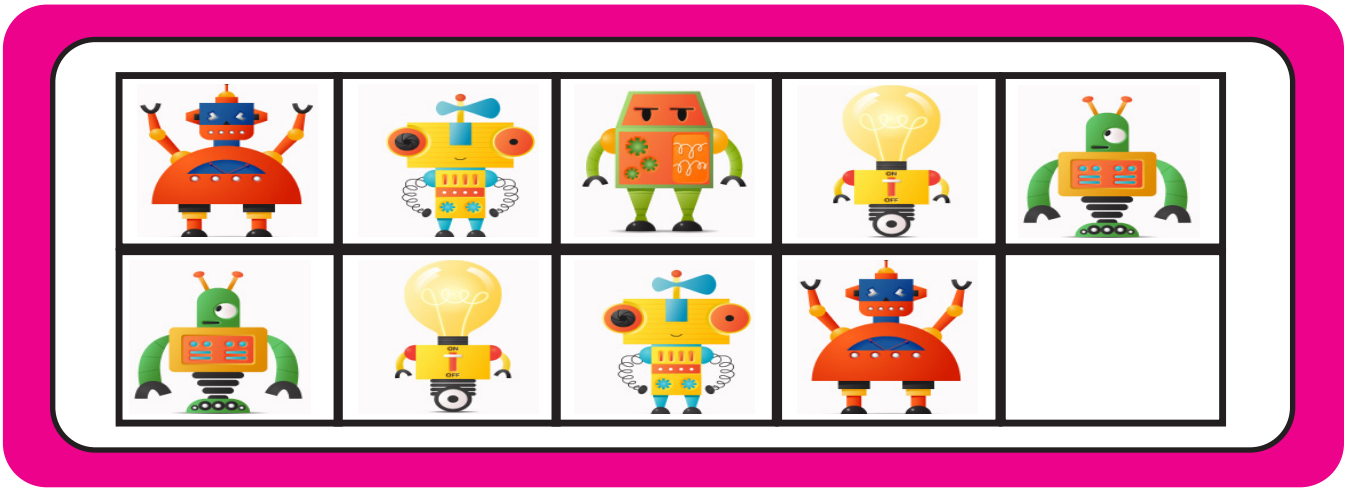

9	0	1

HÖW MANY

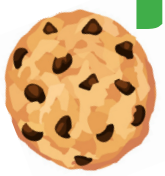

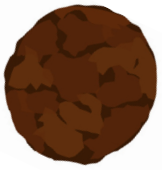

Möre tö

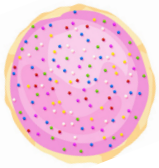

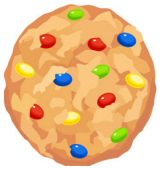

9?

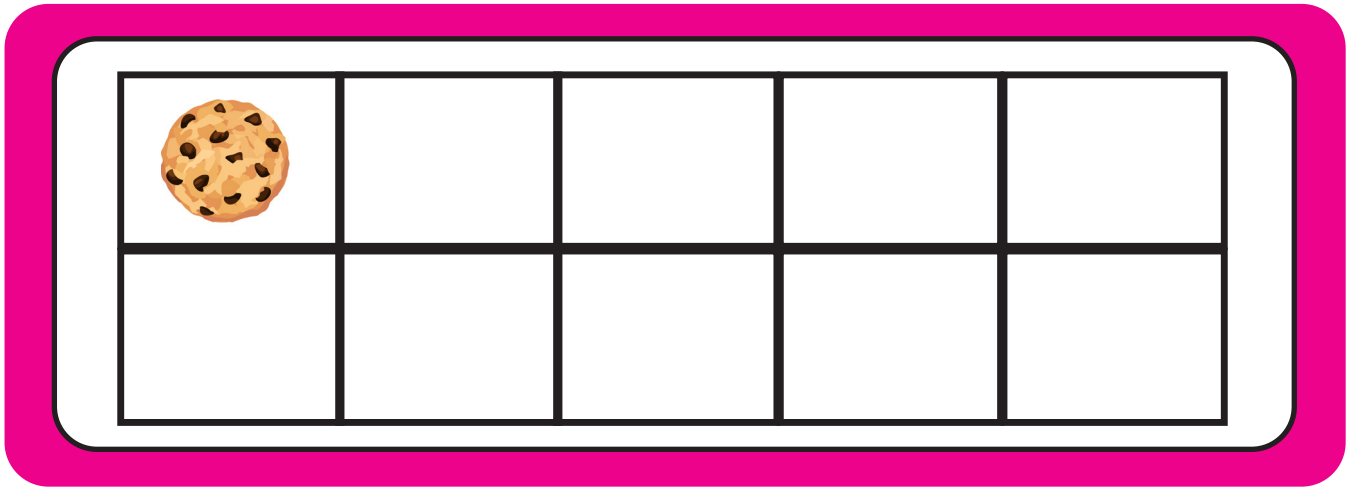

How many more to 9?

1	8	6

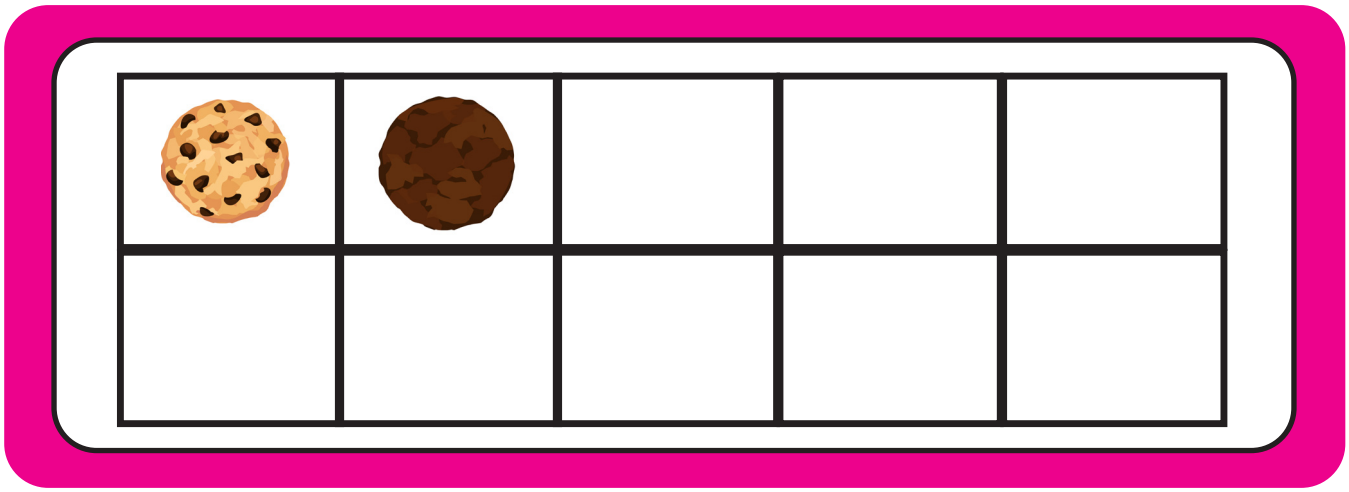

How many more to 9?

7	6	4

How many more to 9?

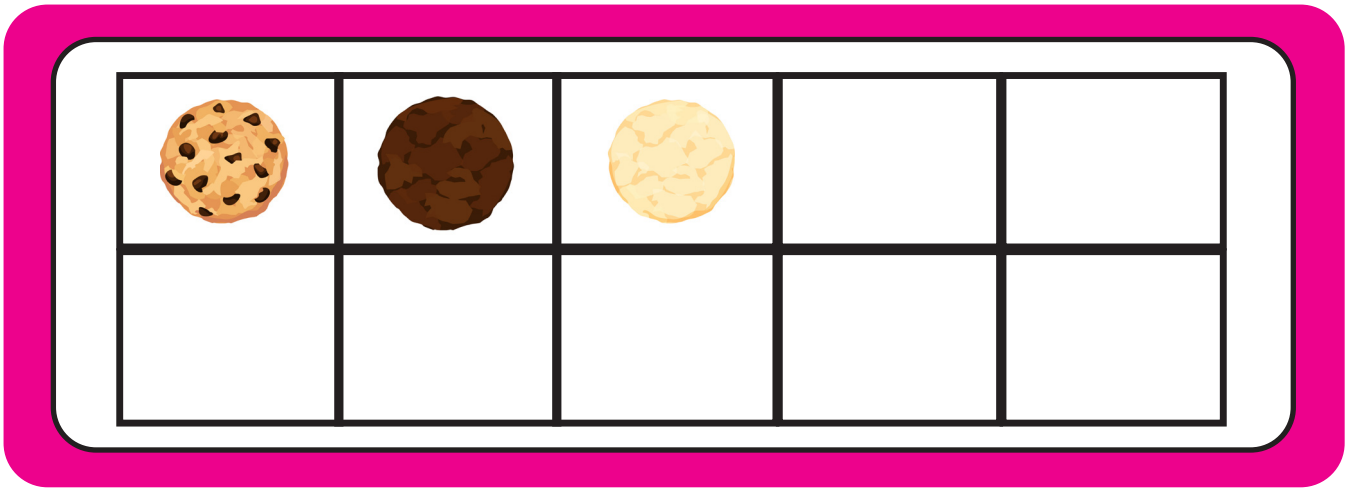

3	6	9

How many more to 9?

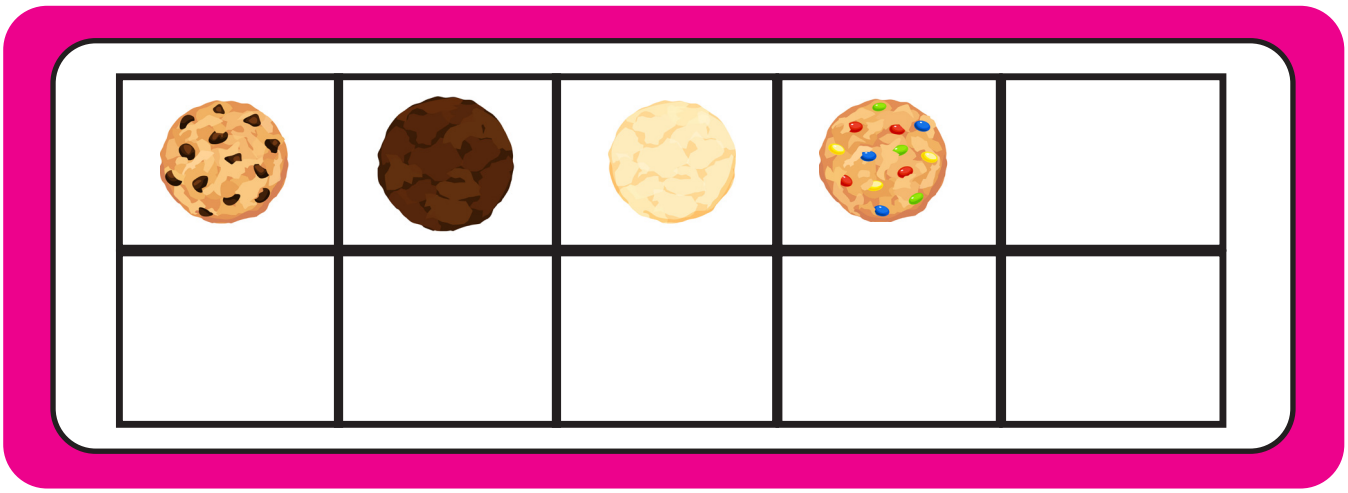

5	3	4

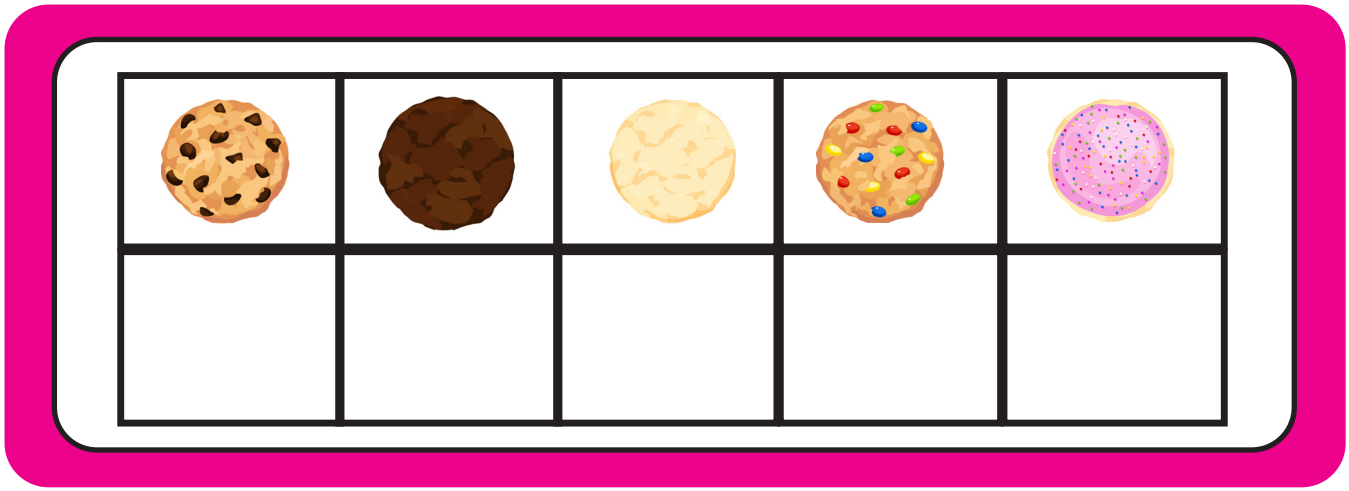

How many more to 9?

5	4	6

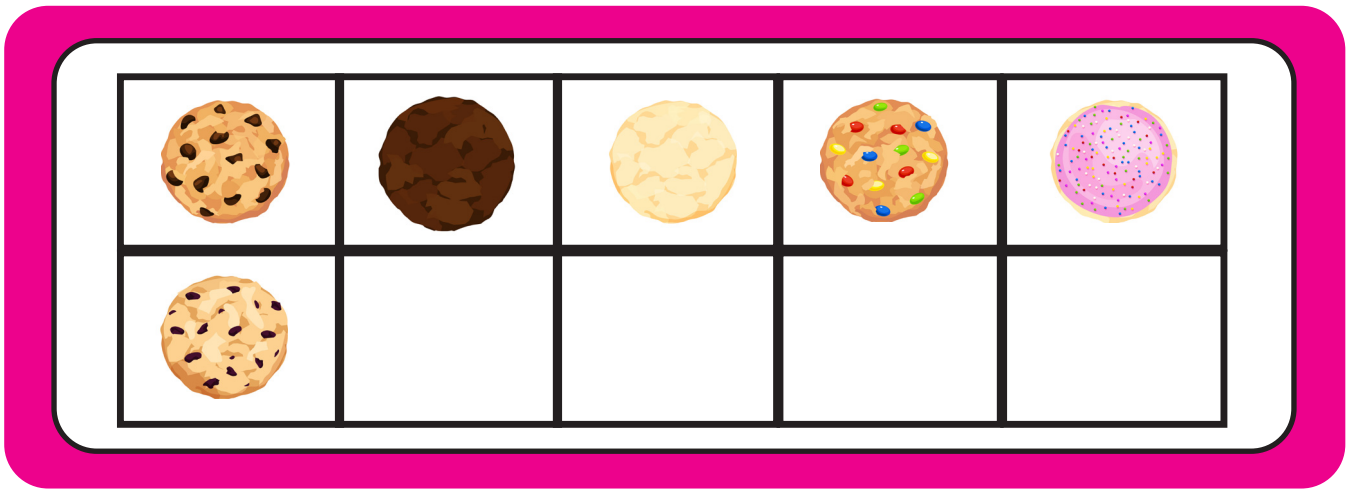

How many more to 9?

2	3	1

How many more to 9?

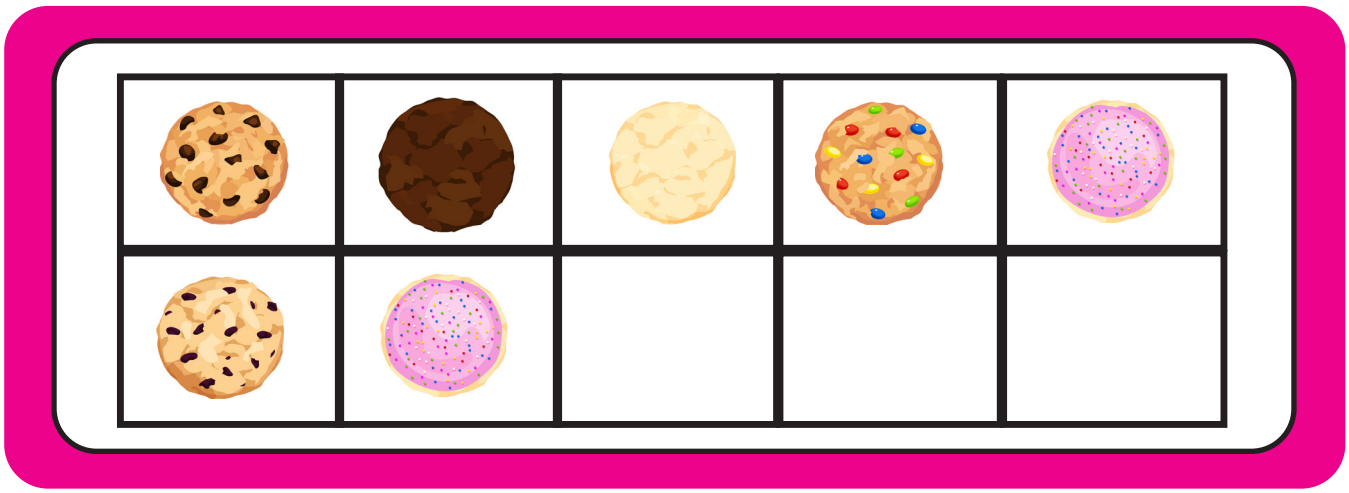

1	2	0

How many more to 9?

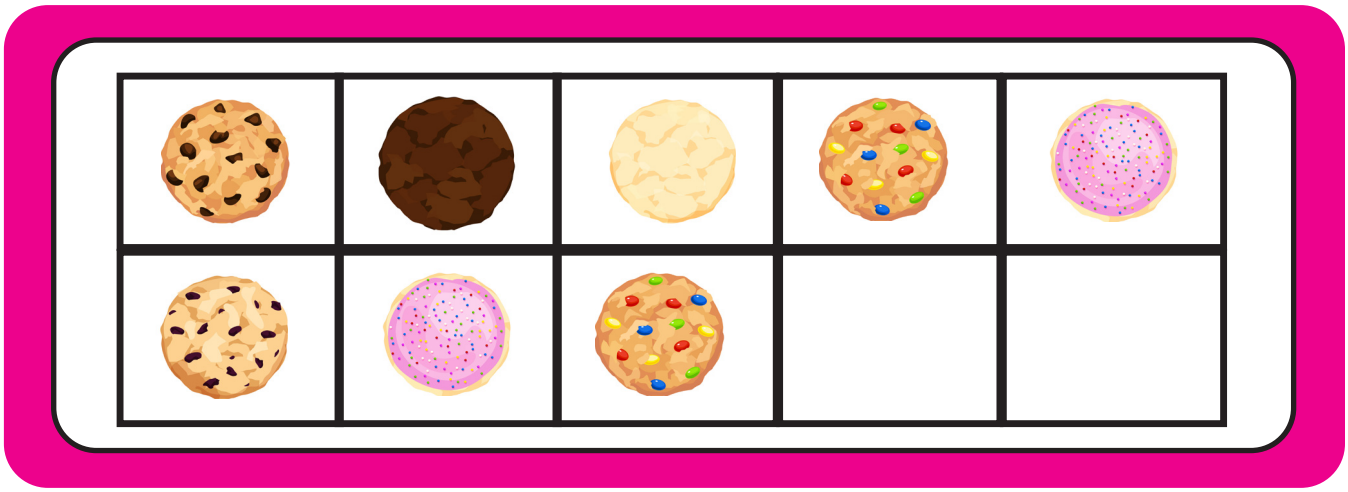

3	2	1

How many more to 9?

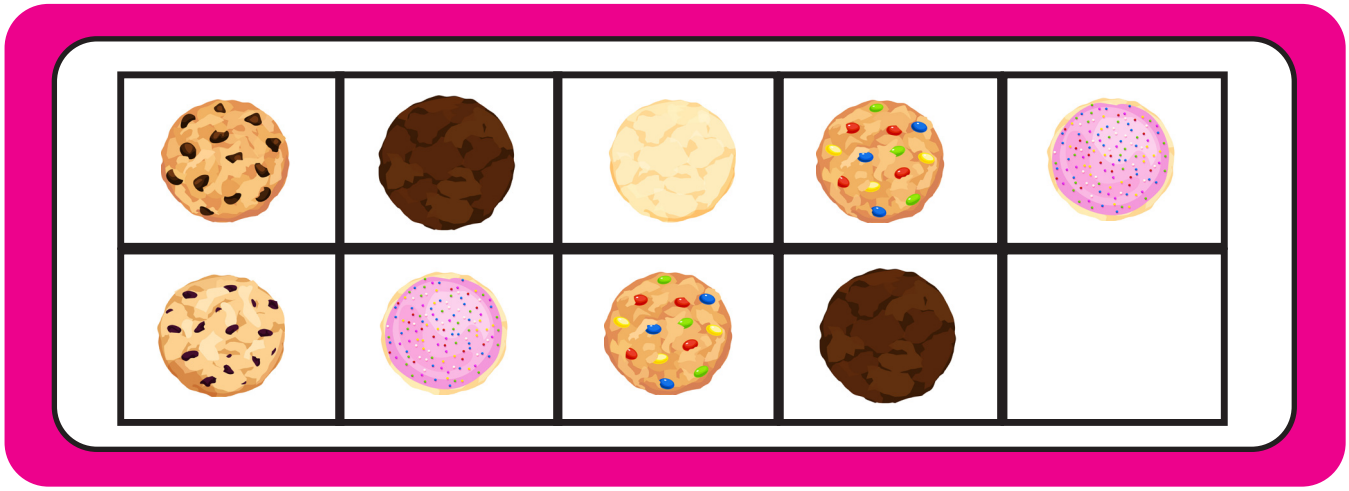

9	0	1

HÖW MANY

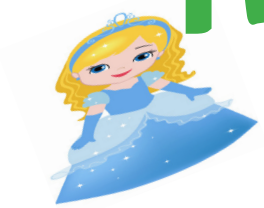

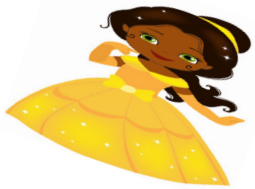

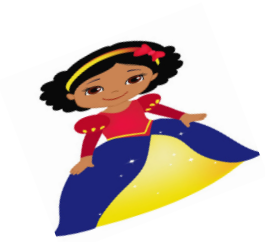

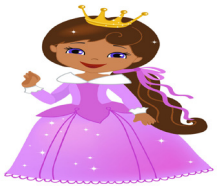

Möre tö

9?

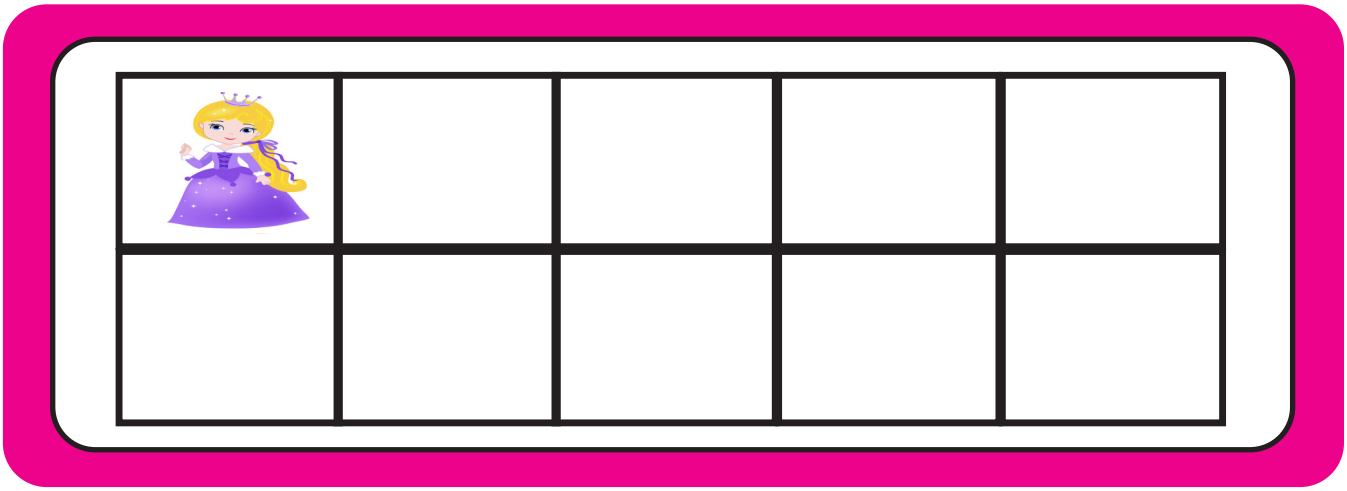

How many more to 9?

8	2	7

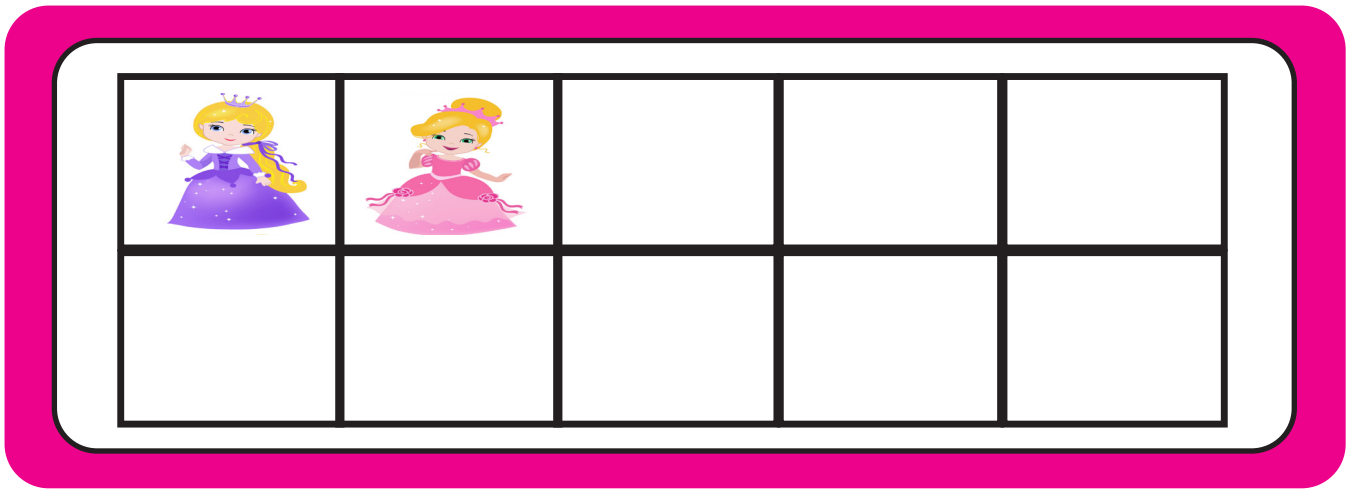

How many more to 9?

7	1	6

How many more to 9?

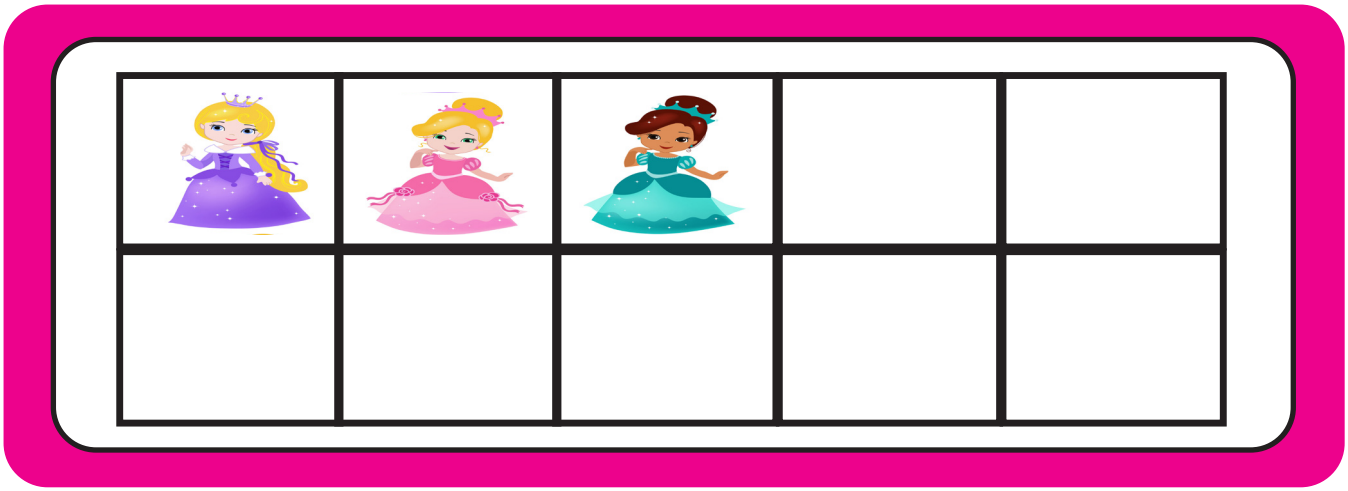

6	4	3

How many more to 9?

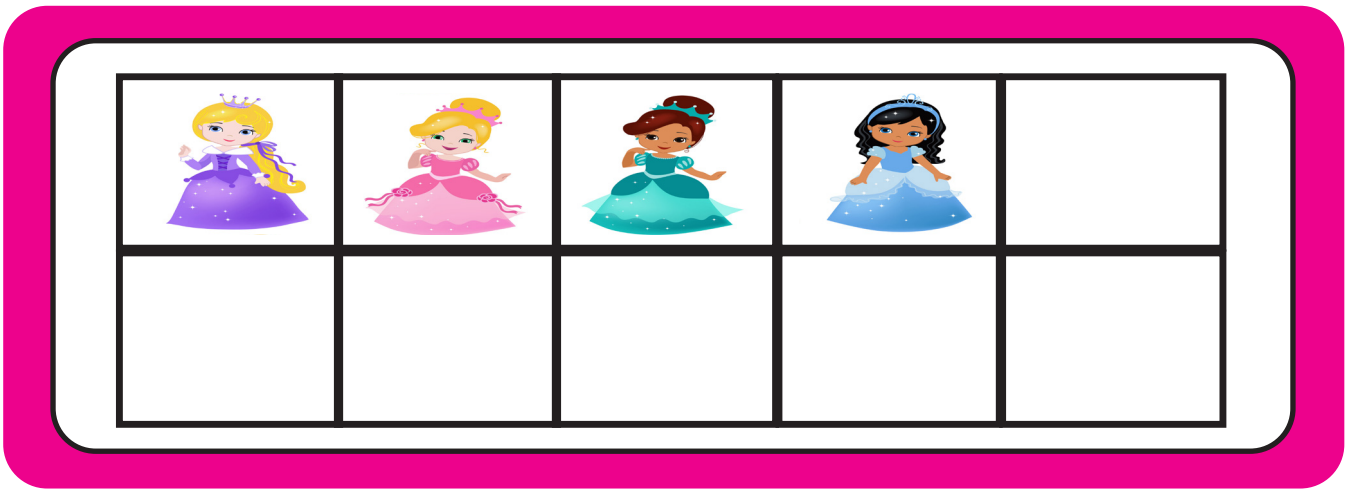

4	5	7

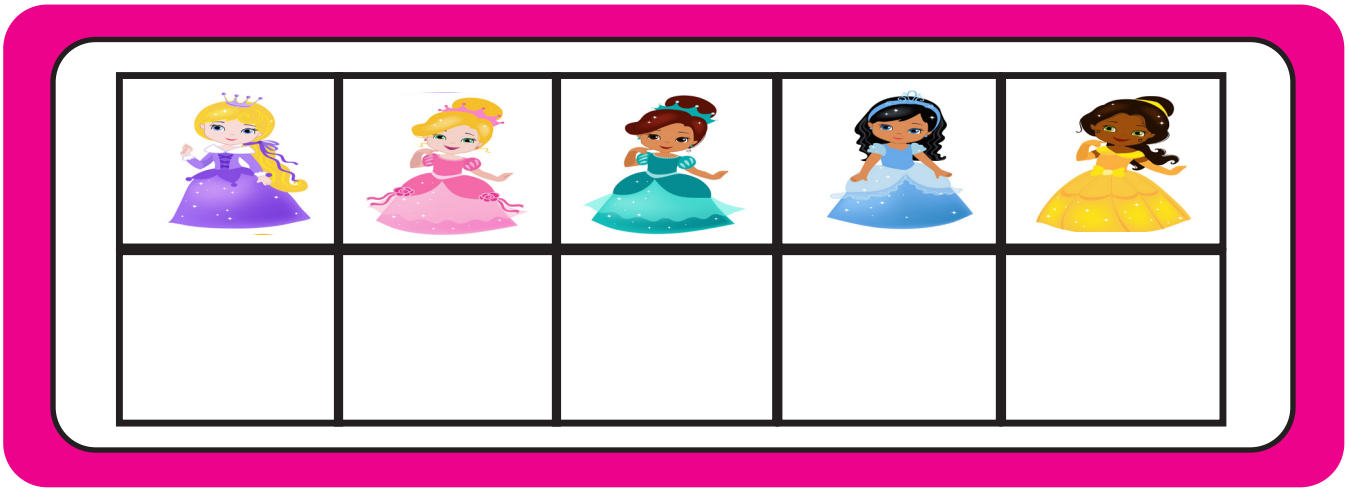

How many more to 9?

4	5	6

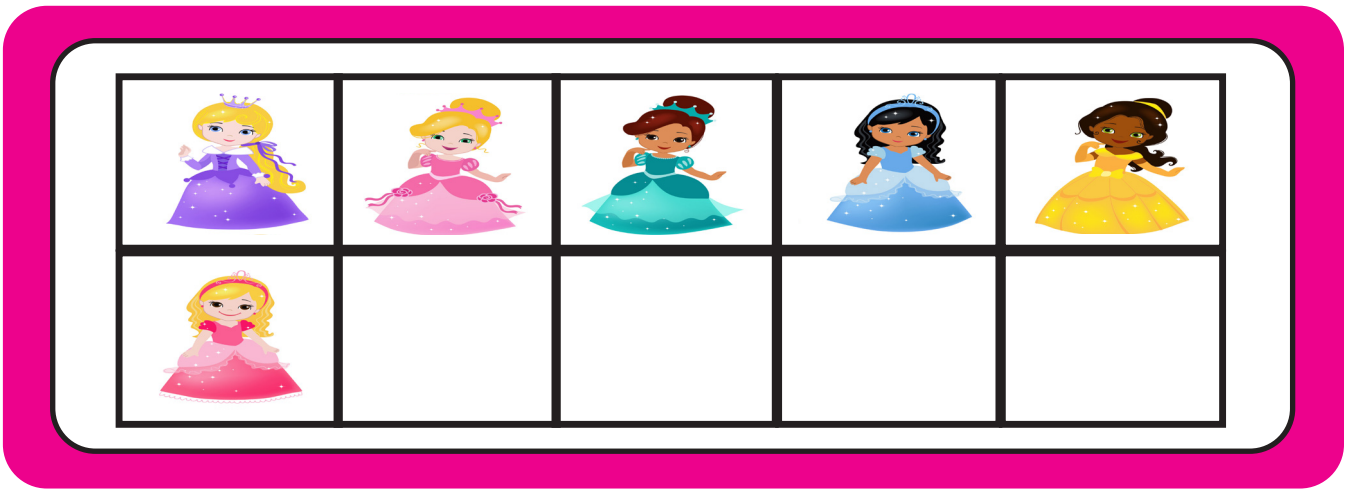

How many more to 9?

6	3	5

How many more to 9?

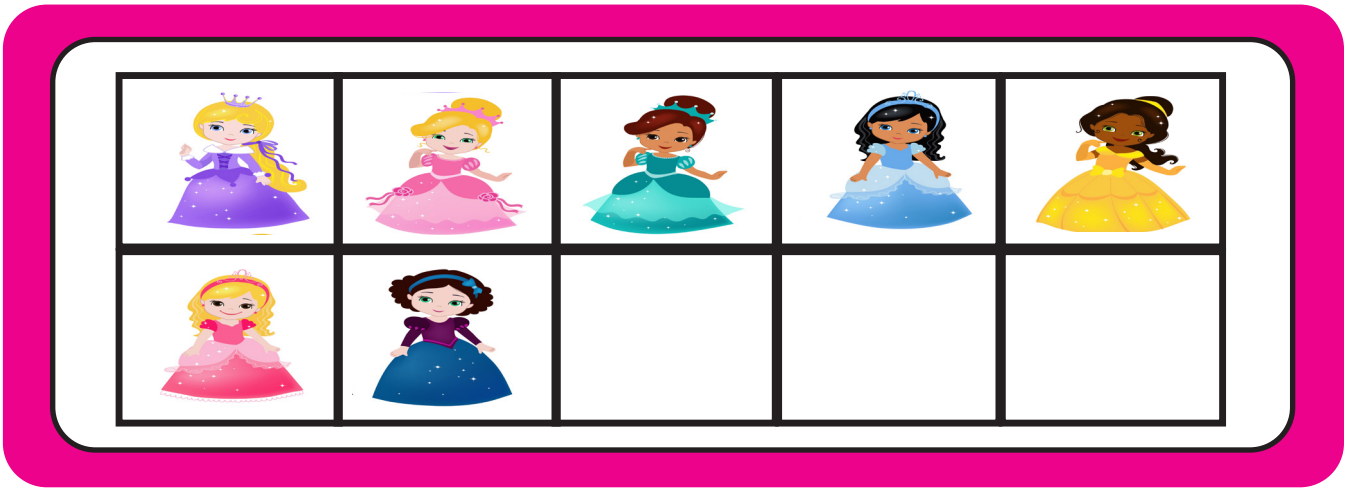

7	2	3

How many more to 9?

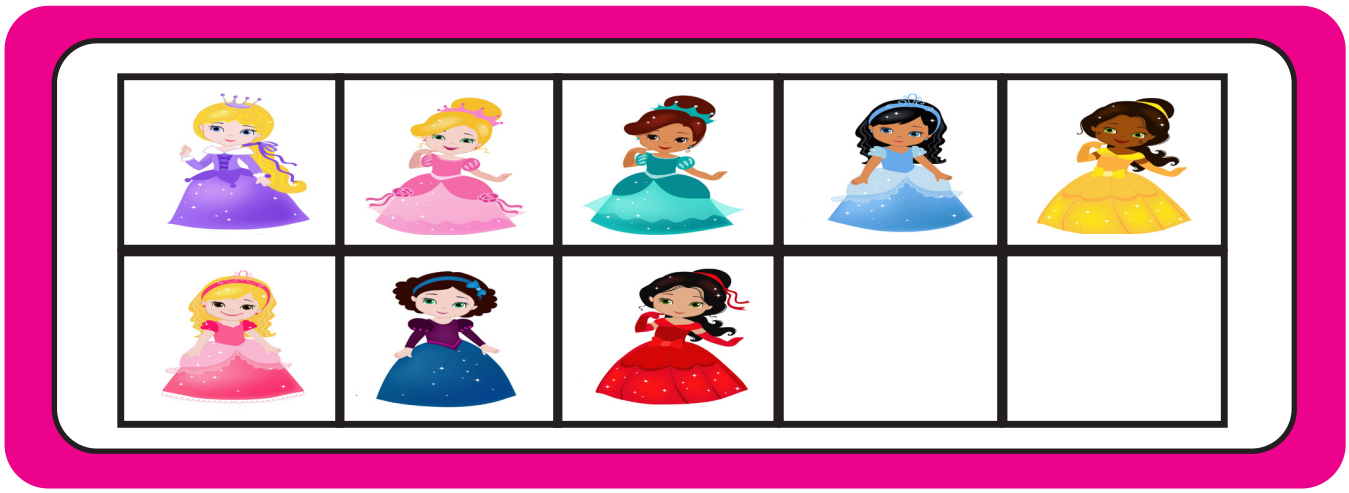

4	0	1

How many more to 9?

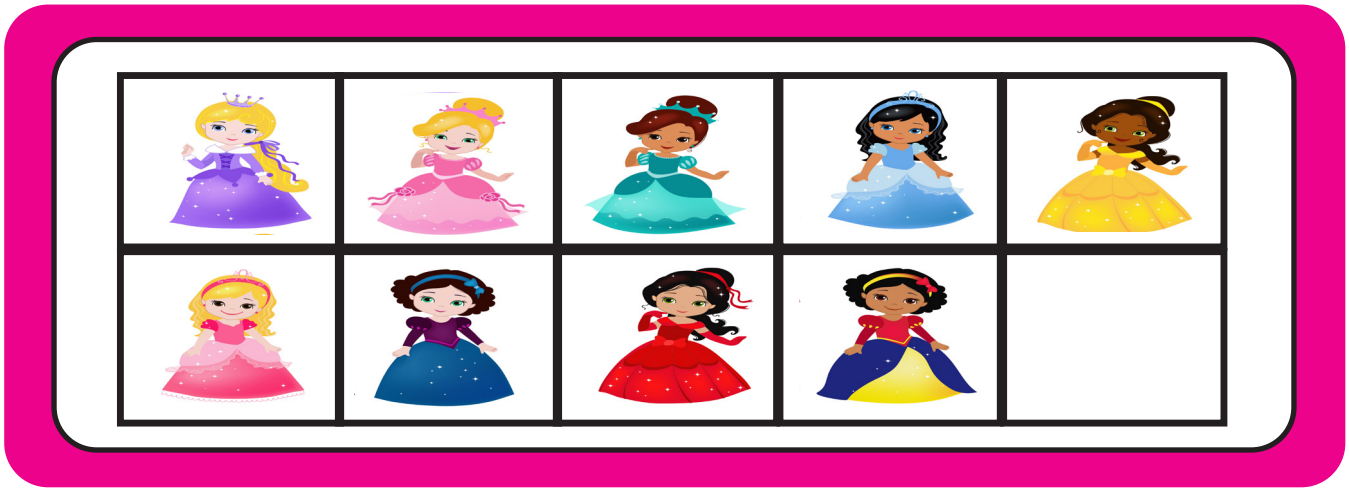

1	0	9

HÖW MANY

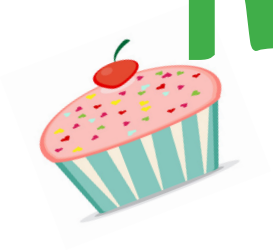

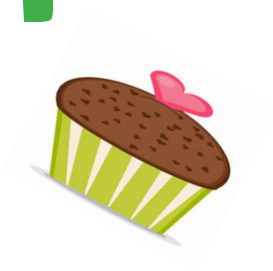

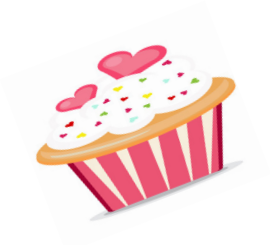

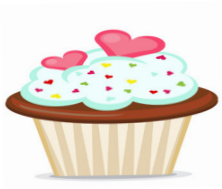

Möre tö

9?

How many more to 9?

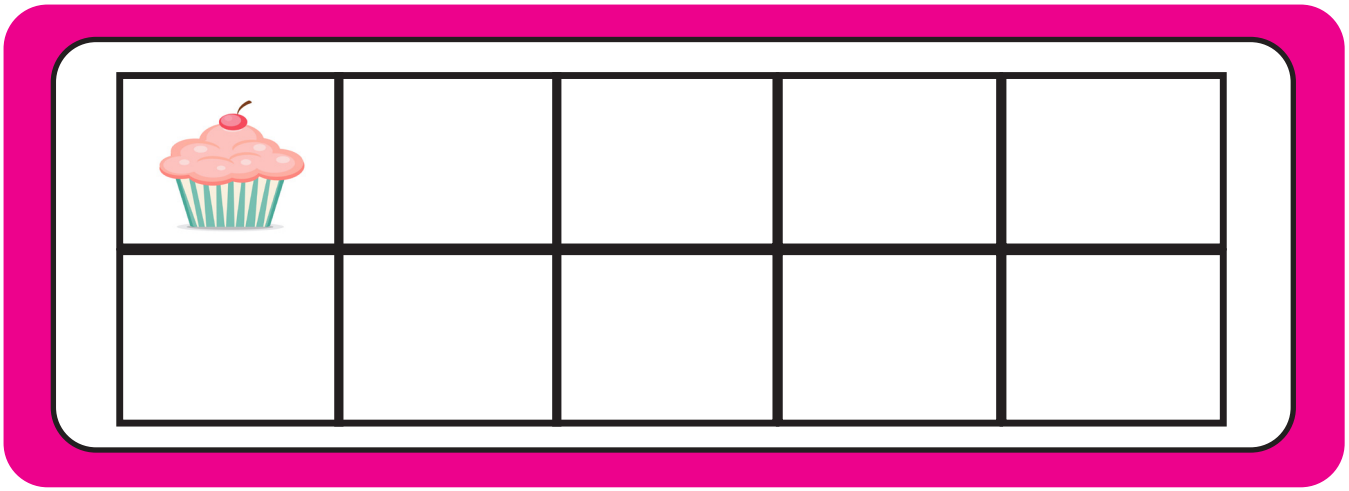

8	1	0

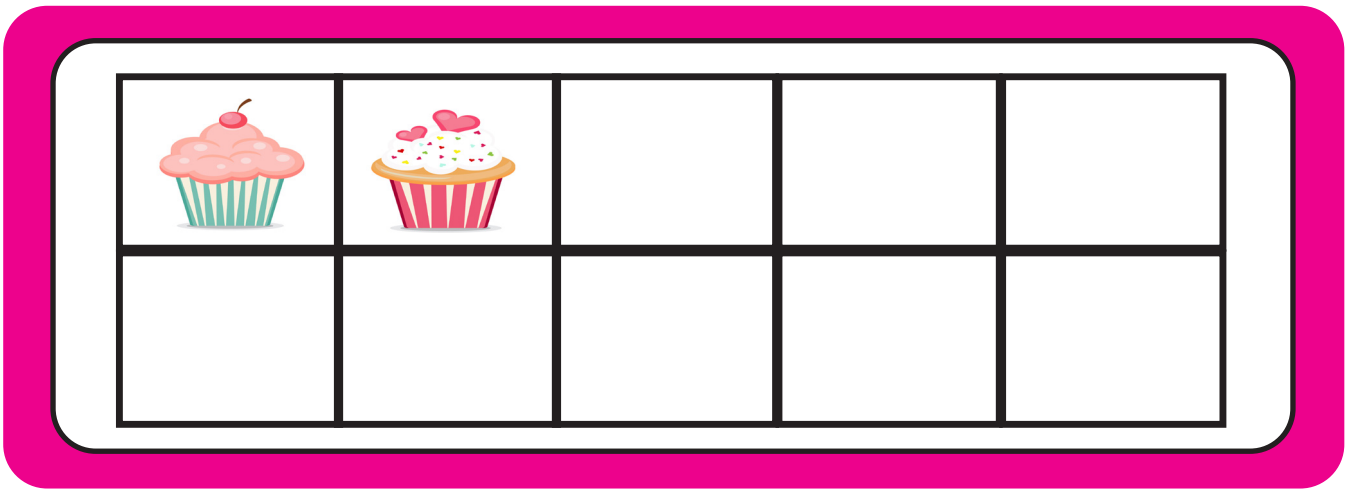

How many more to 9?

8	7	2

How many more to 9?

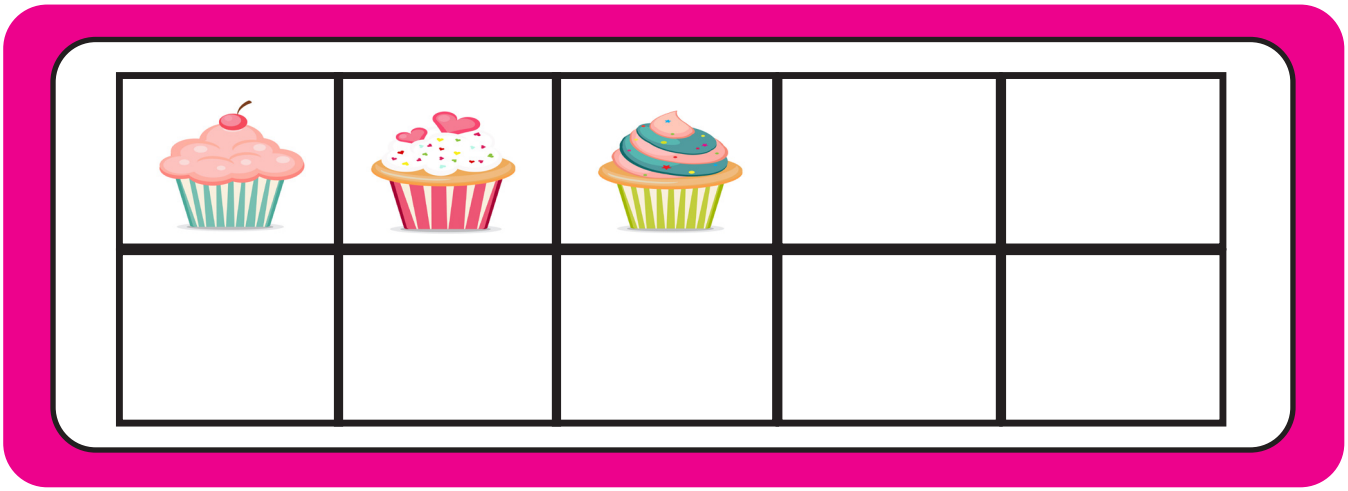

1	6	9

How many more to 9?

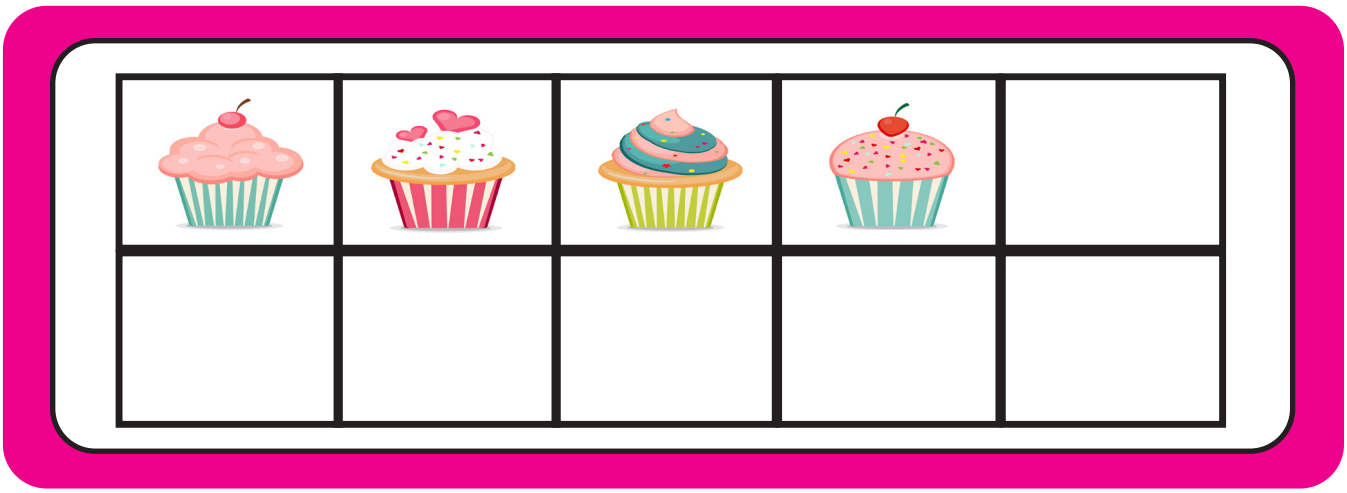

4	3	5

How many more to 9?

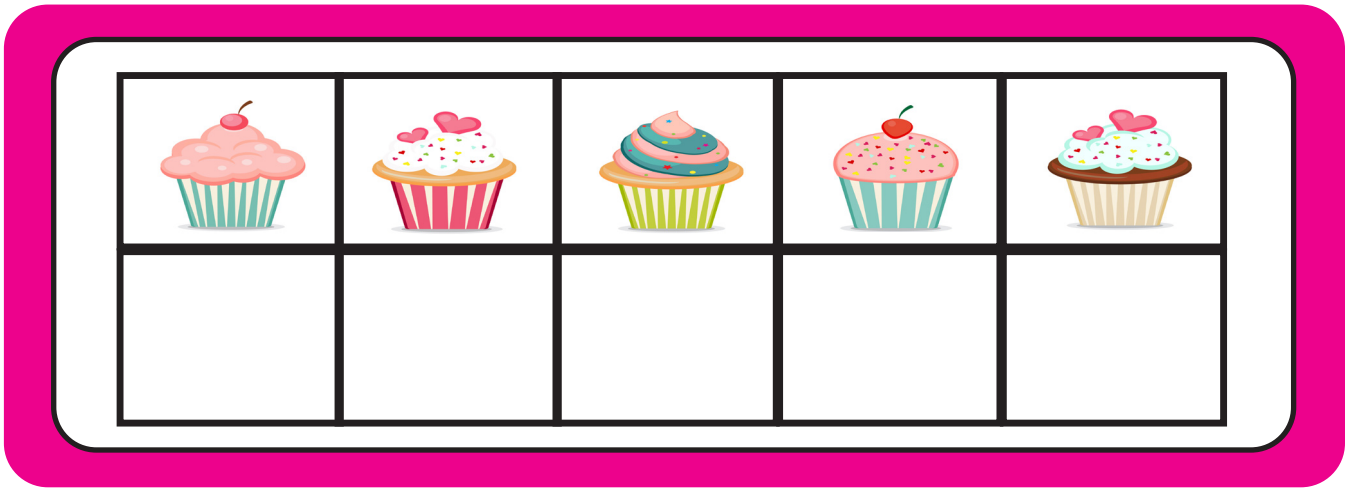

4	5	2

How many more to 9?

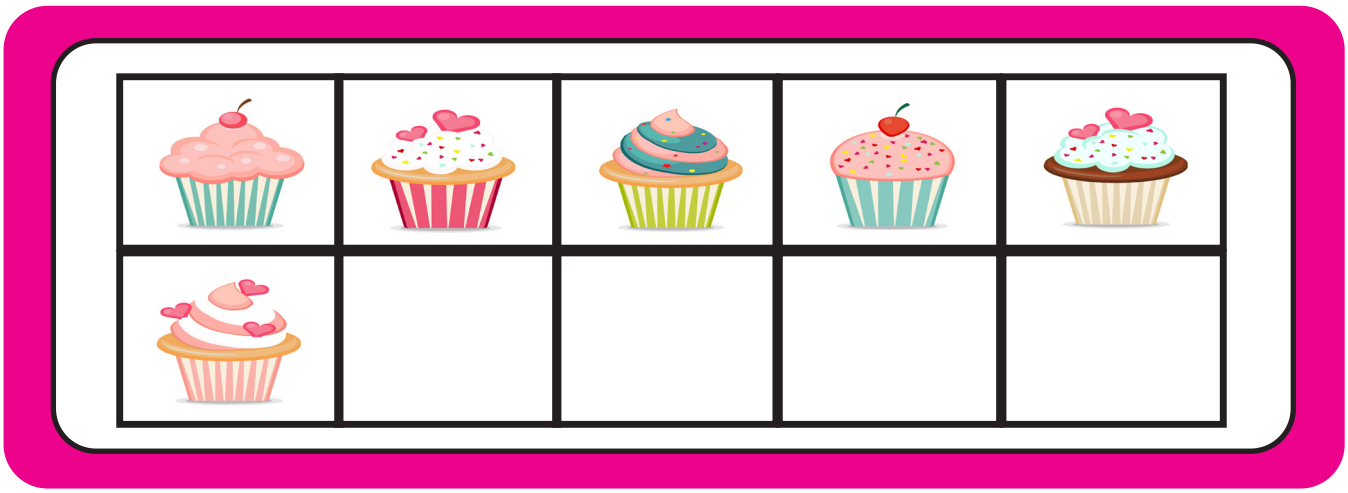

6	3	9

How many more to 9?

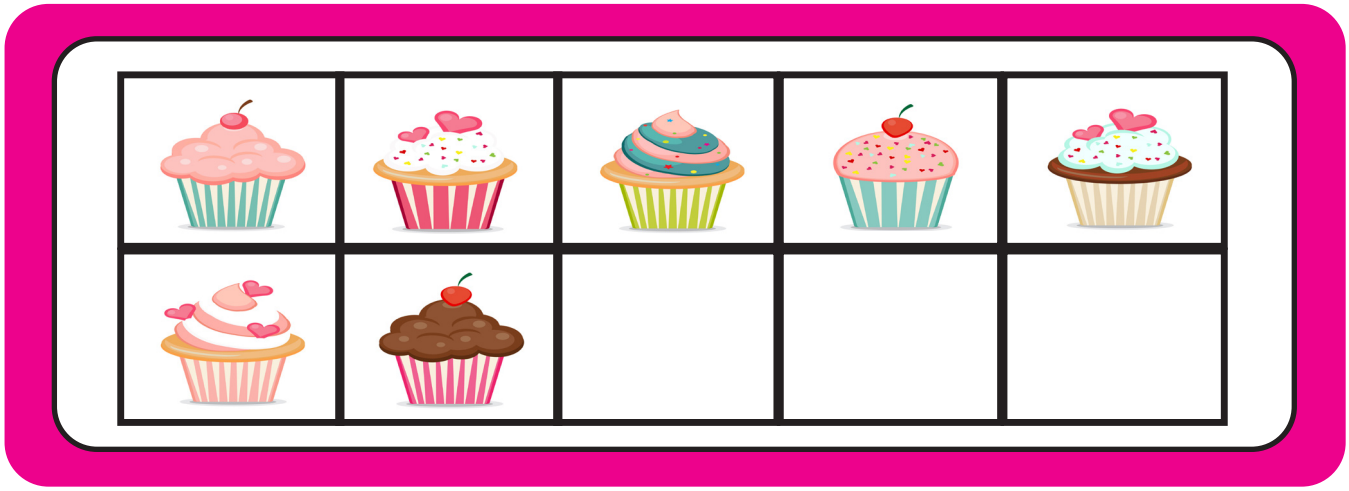

2	7	0

How many more to 9?

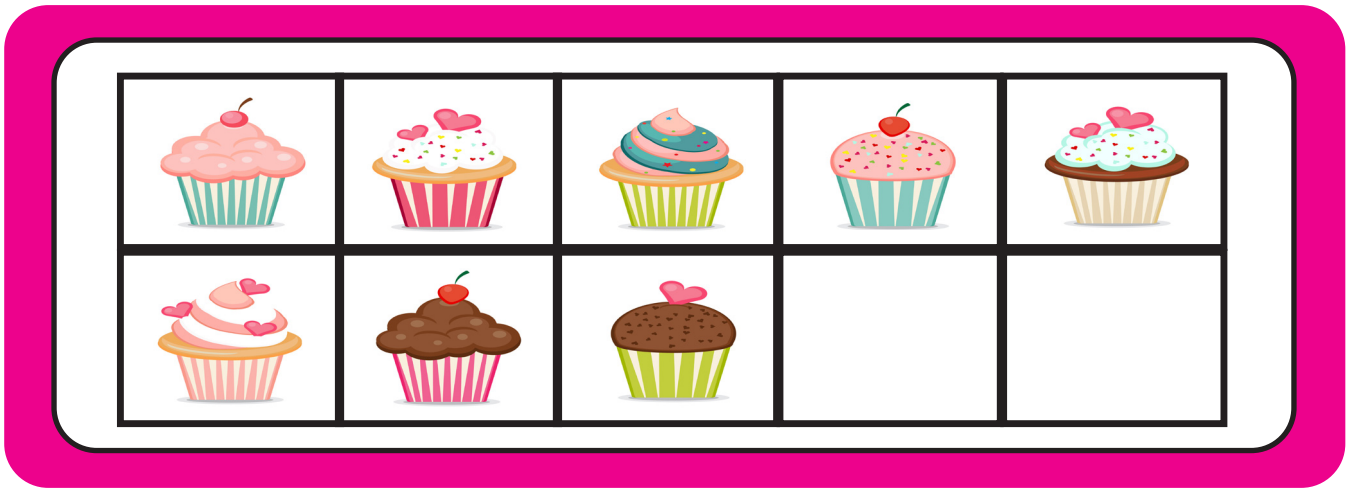

8	1	2

How many more to 9?

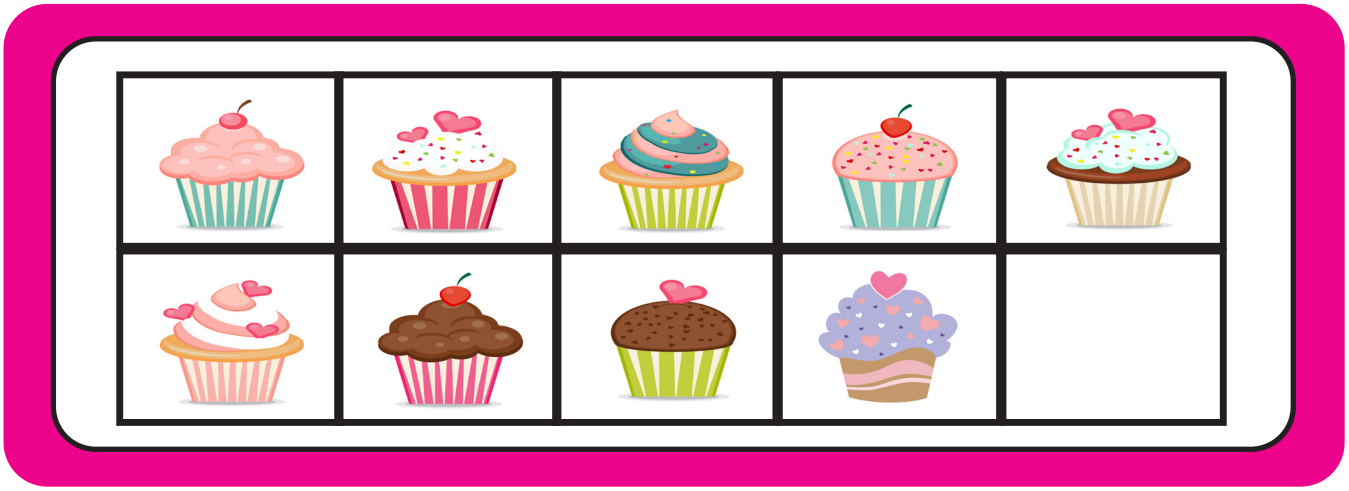

1	0	9

HÖW MANY

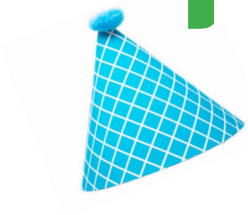

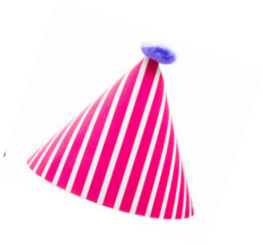

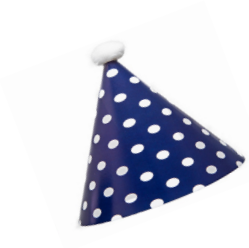

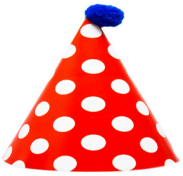

Möre tö

9?

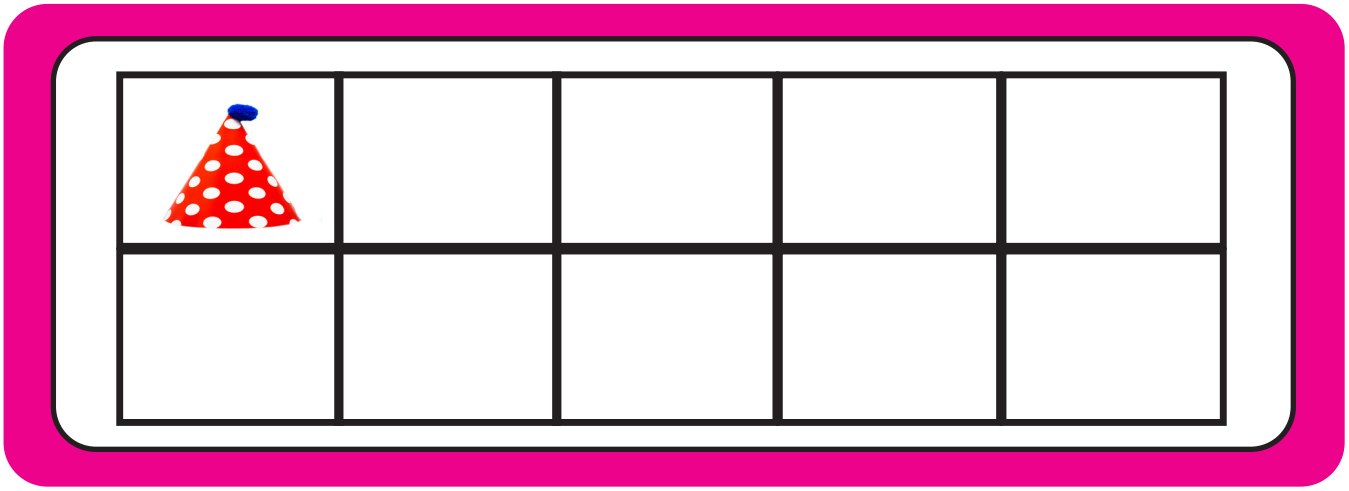

How many more to 9?

1	8	2

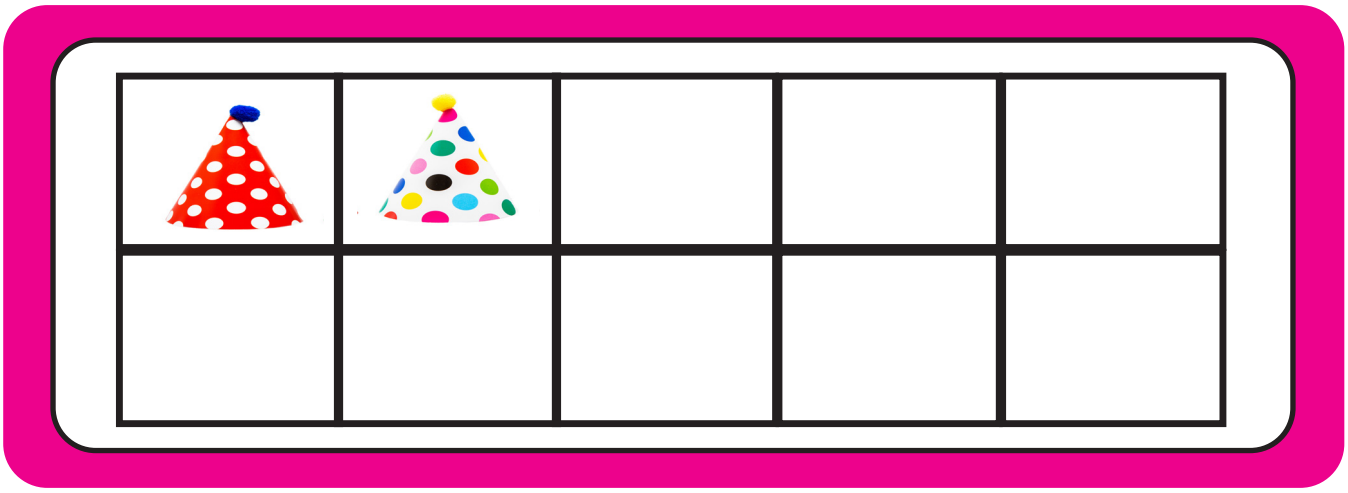

How many more to 9?

3	0	7

How many more to 9?

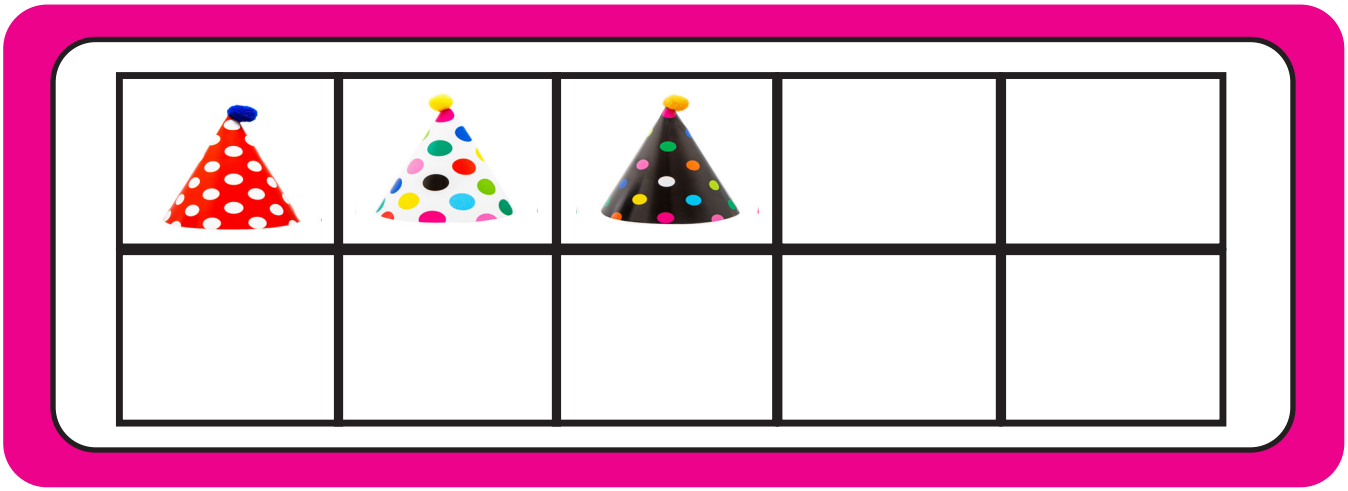

3	6	2

How many more to 9?

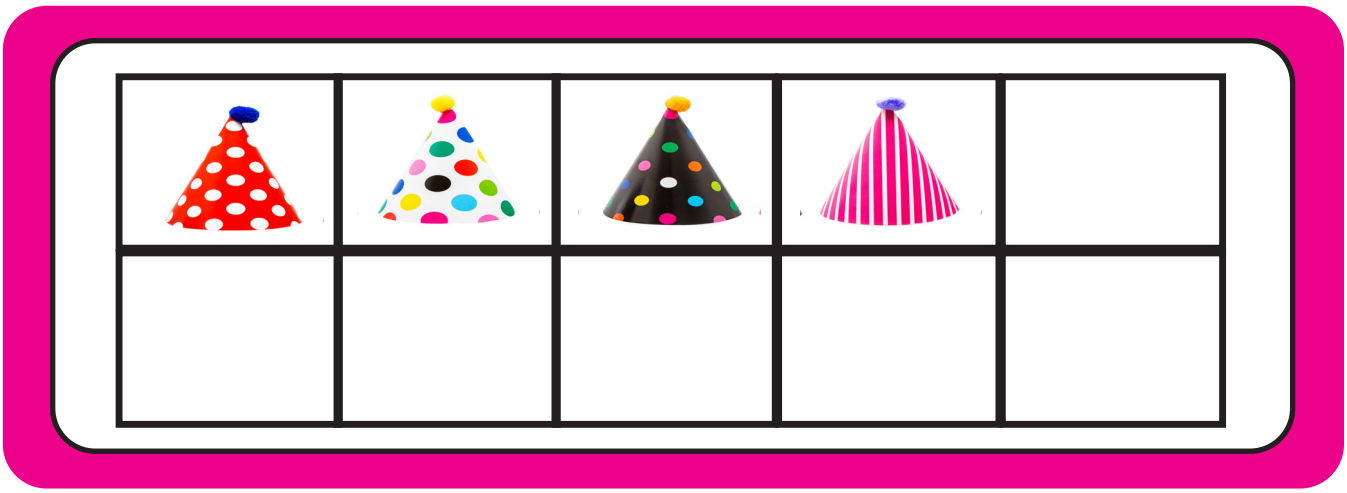

4	5	2

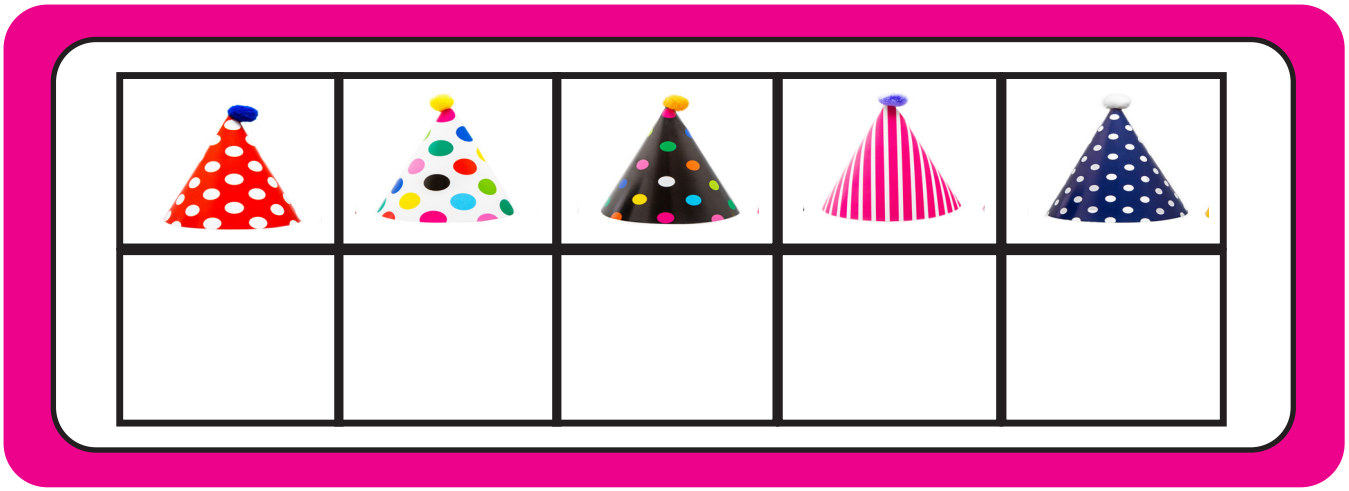

How many more to 9?

2	4	0

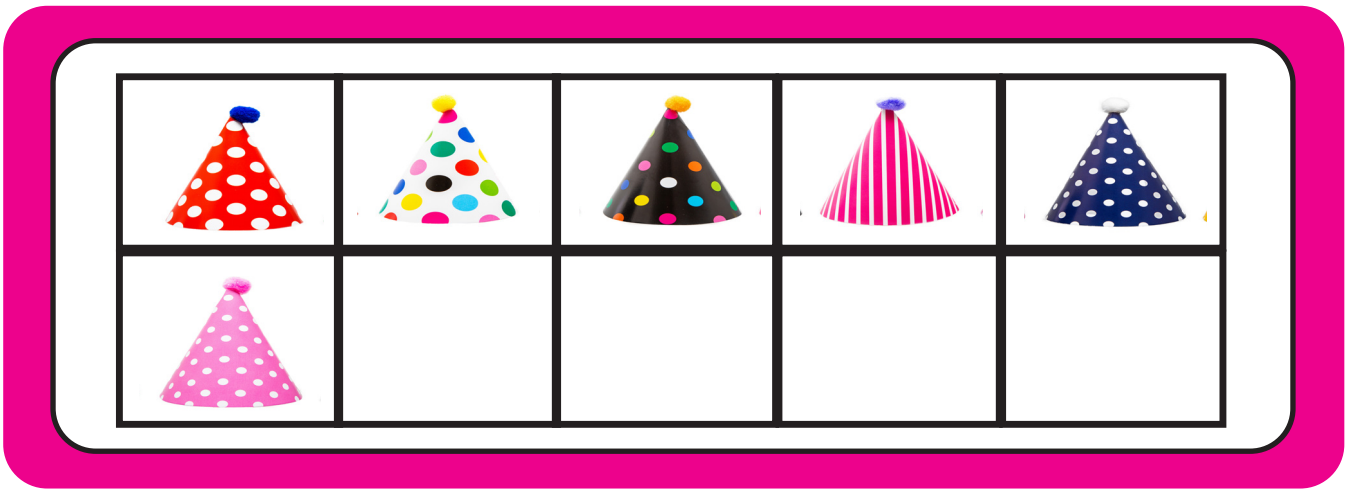

How many more to 9?

1	3	4

How many more to 9?

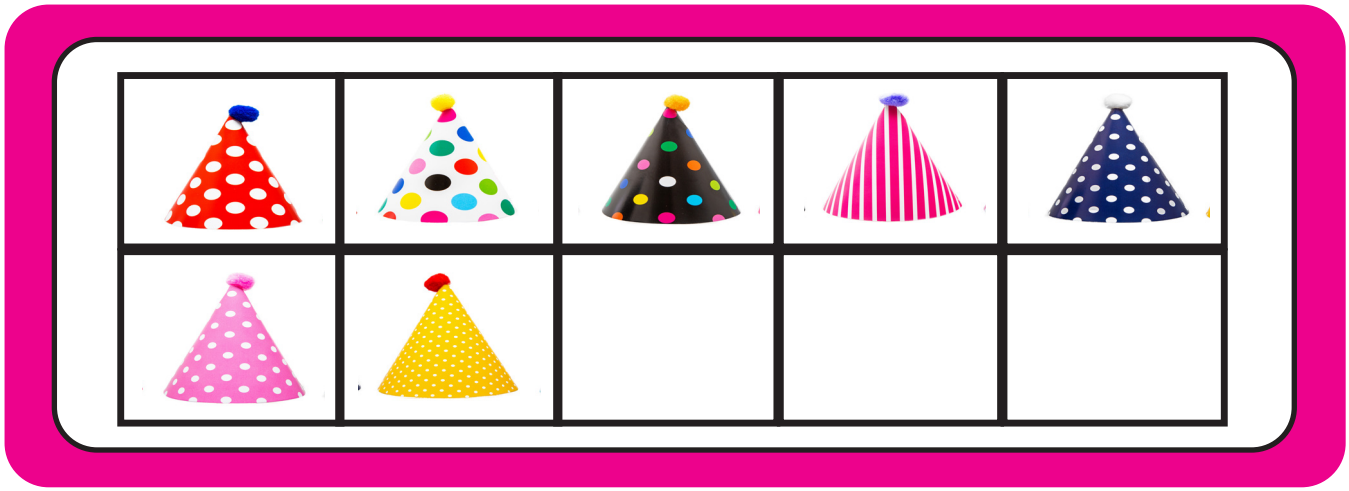

1	0	2

How many more to 9?

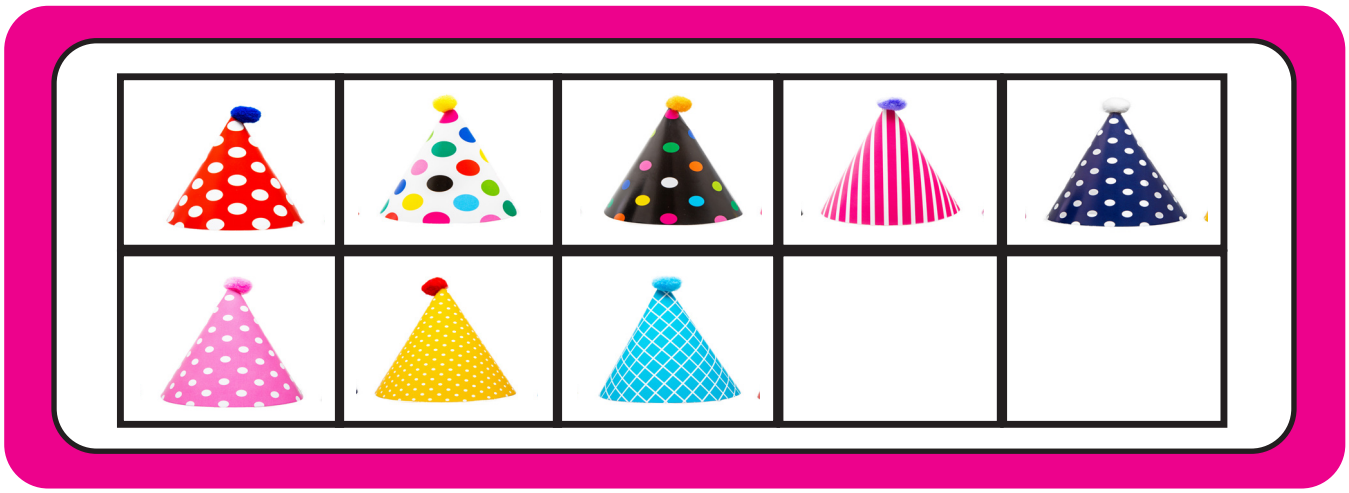

0	1	2

How many more to 9?

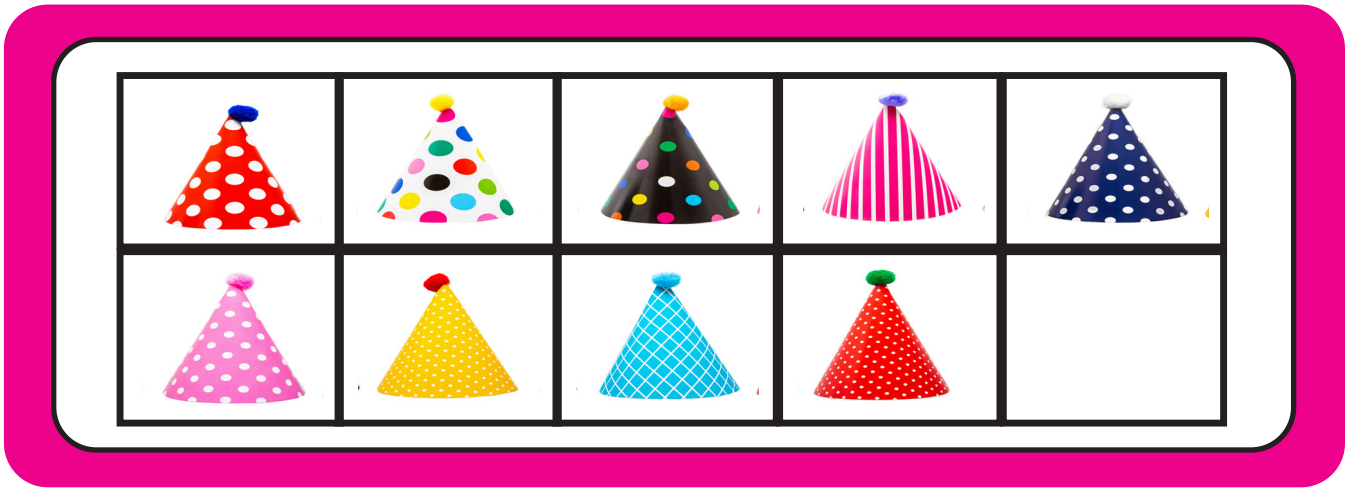

1	0	3

HÖW MANY

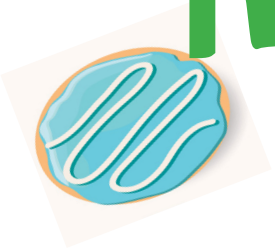

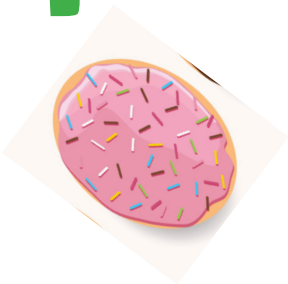

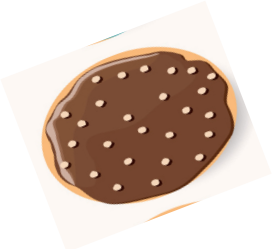

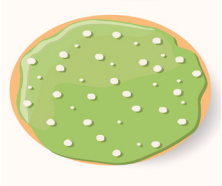

Möre tö

9?

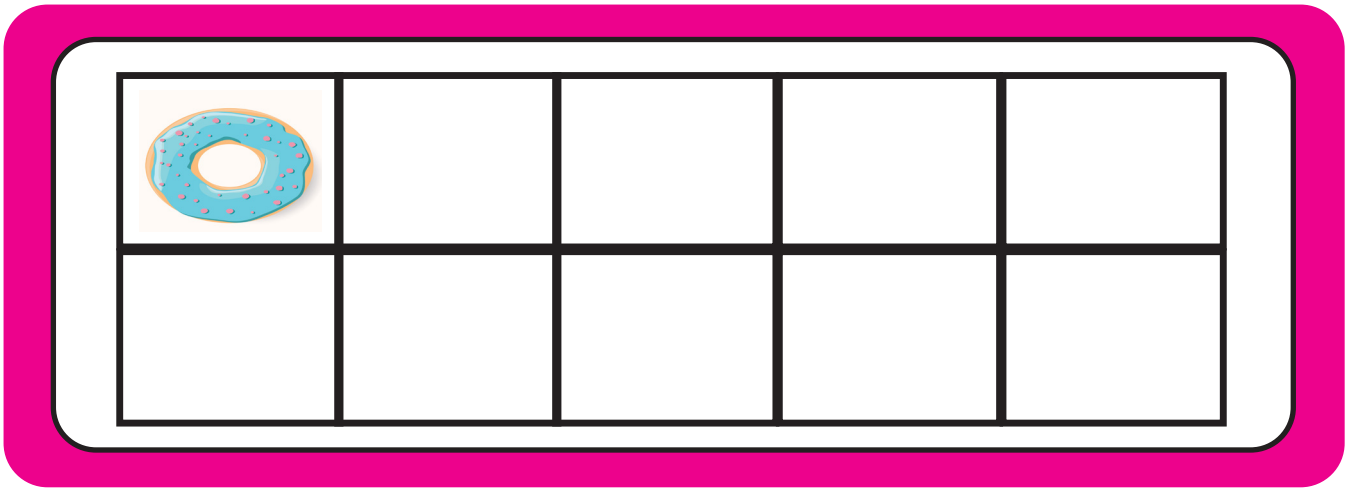

How many more to 9?

9	8	4

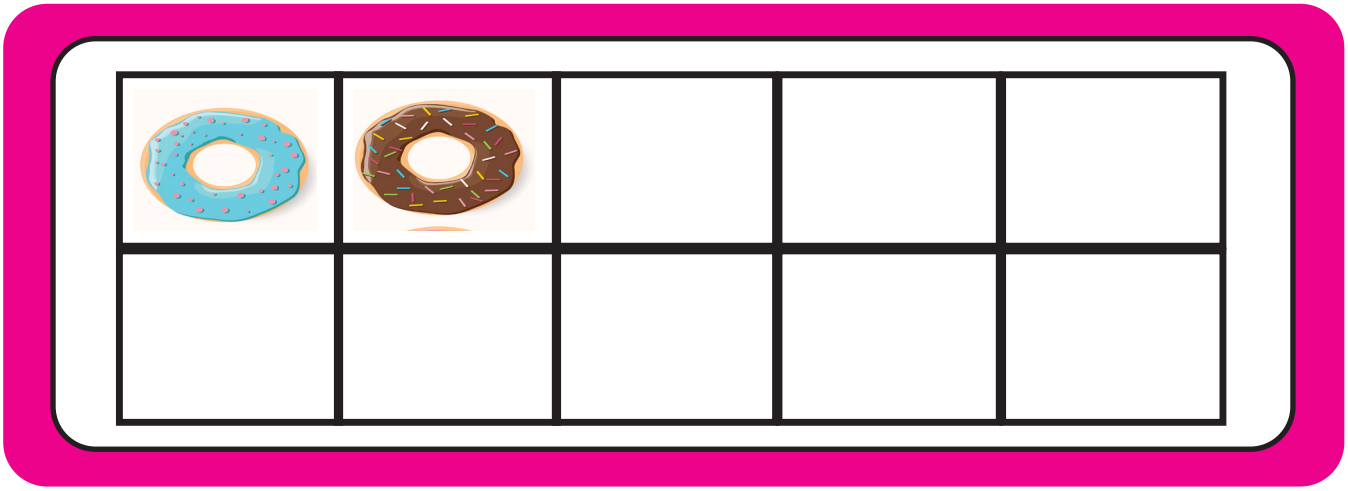

How many more to 9?

1	7	2

How many more to 9?

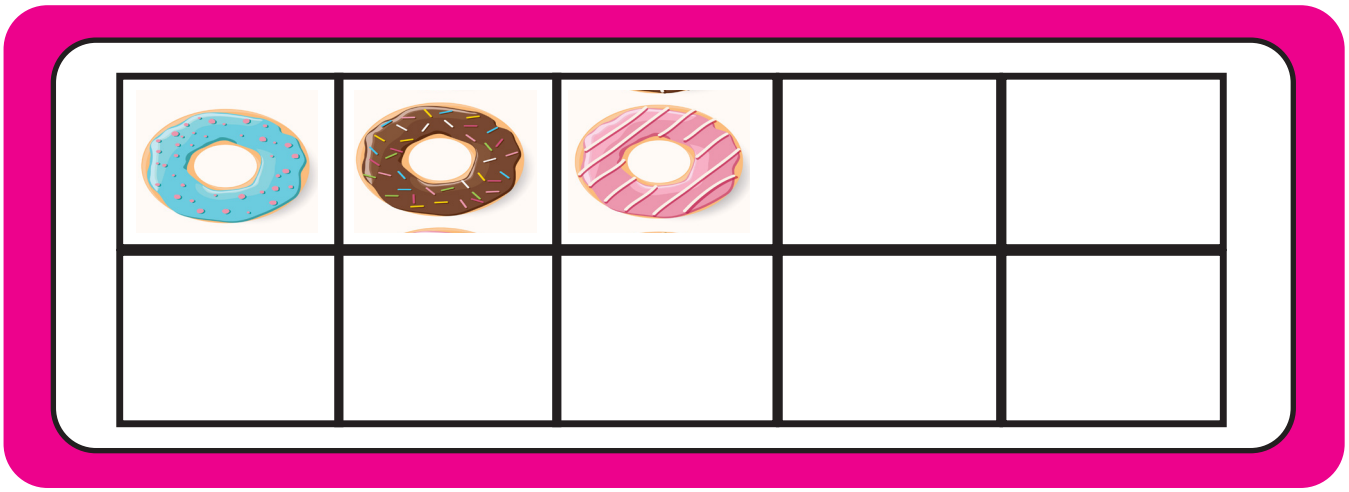

3	0	6

How many more to 9?

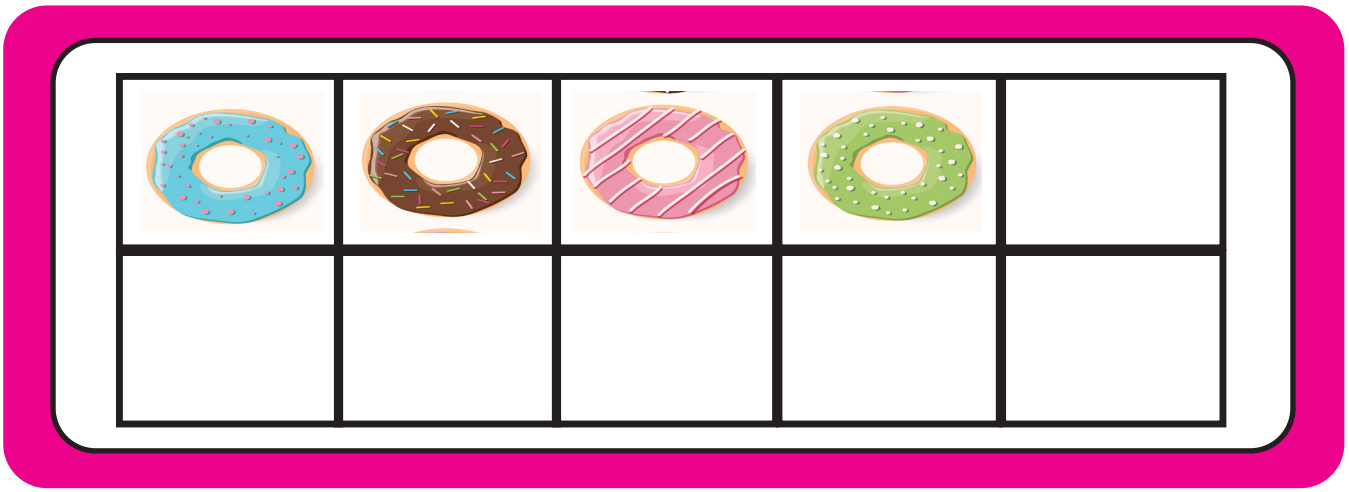

1	4	5

How many more to 9?

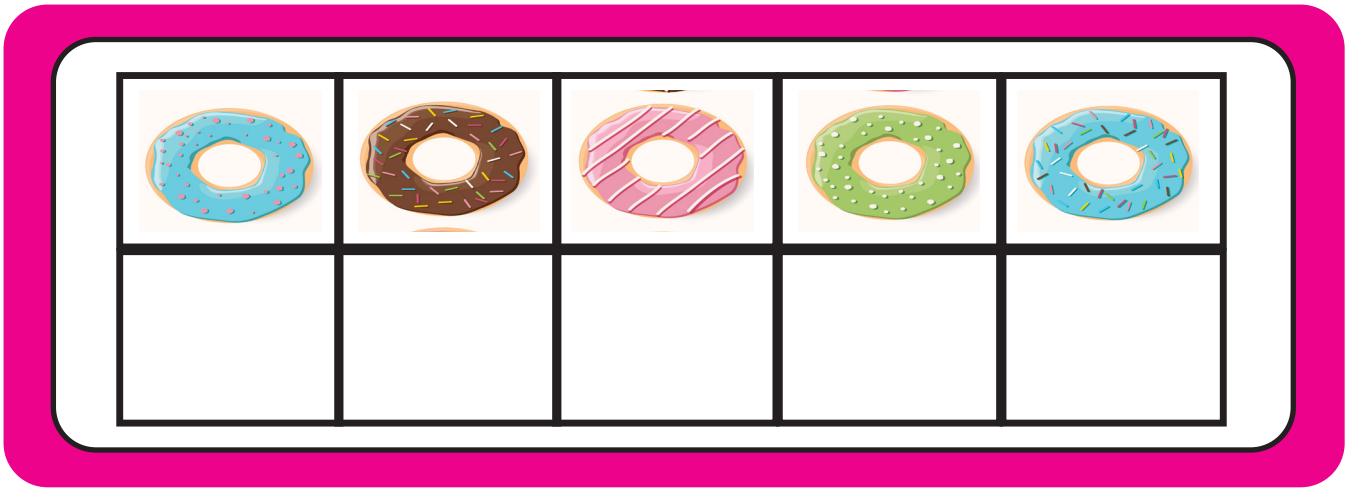

4	1	5

How many more to 9?

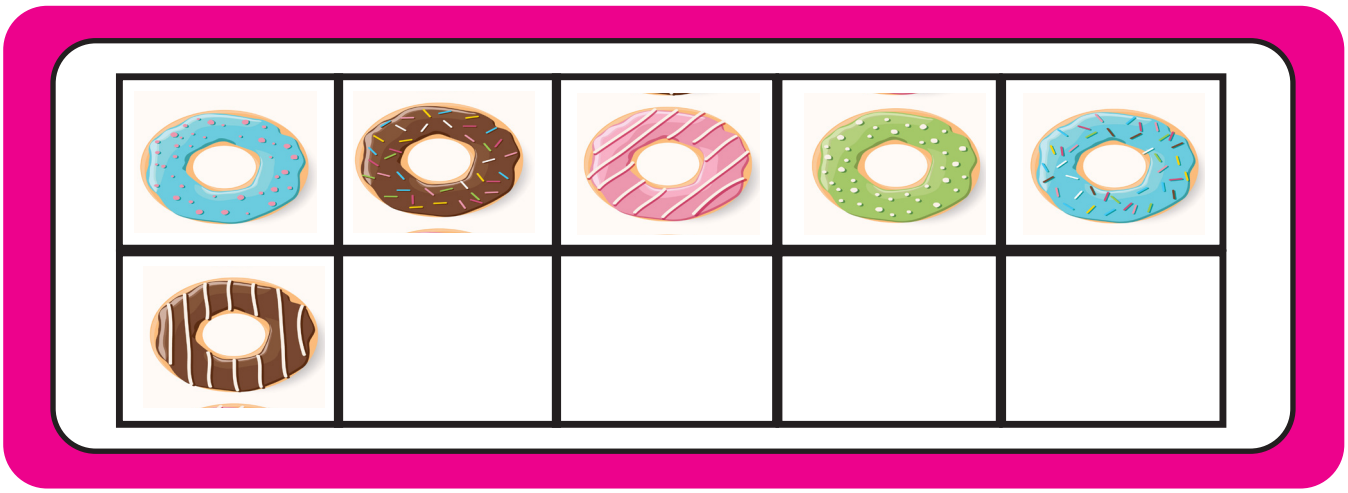

3	4	1

How many more to 9?

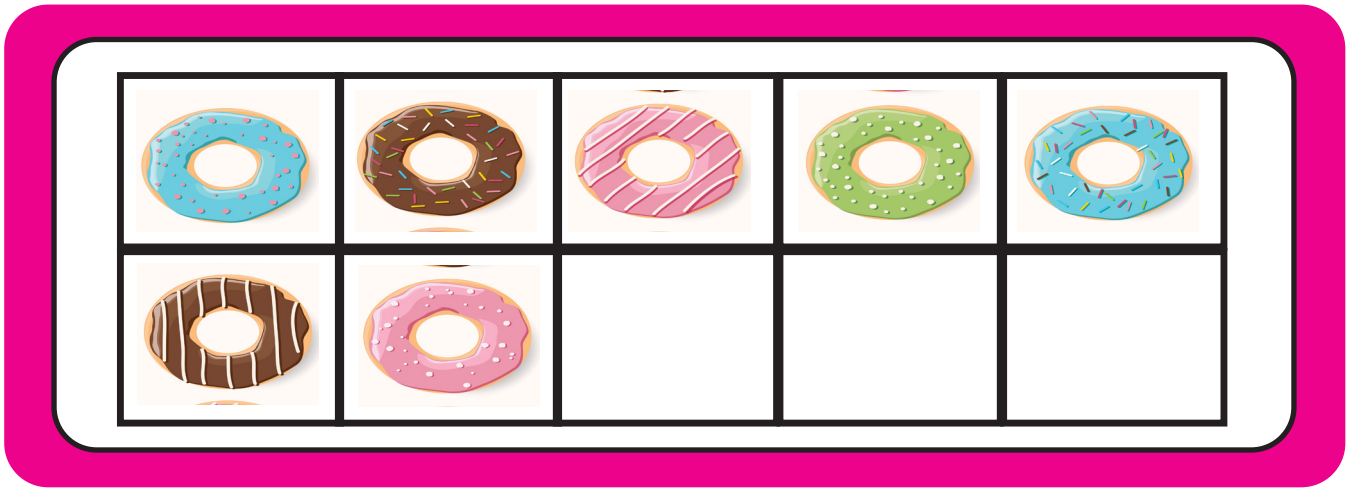

5	2	0

How many more to 9?

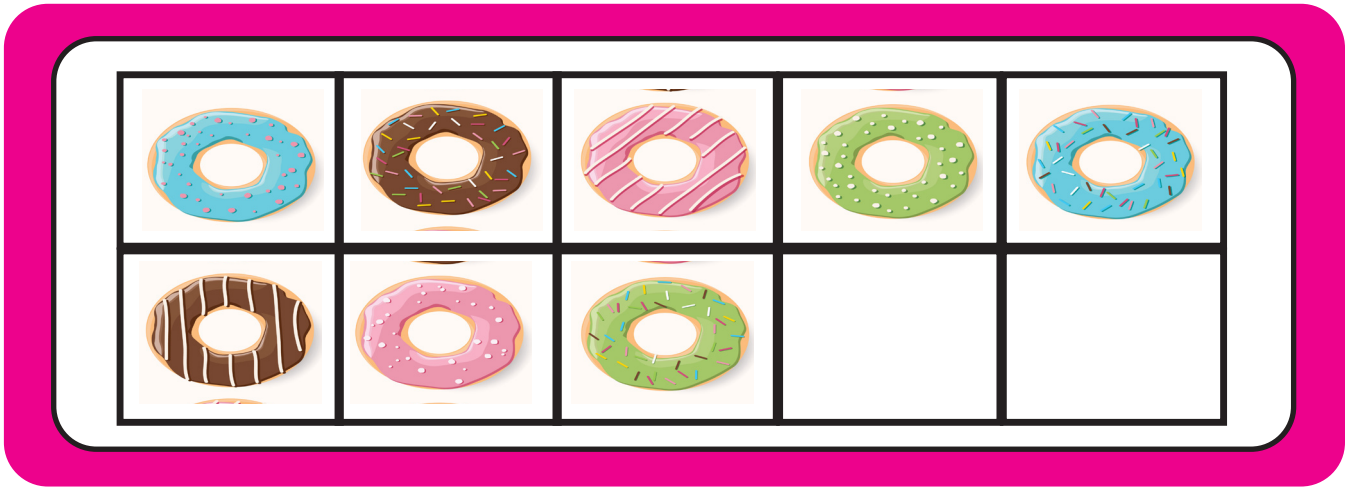

7	0	1

How many more to 9?

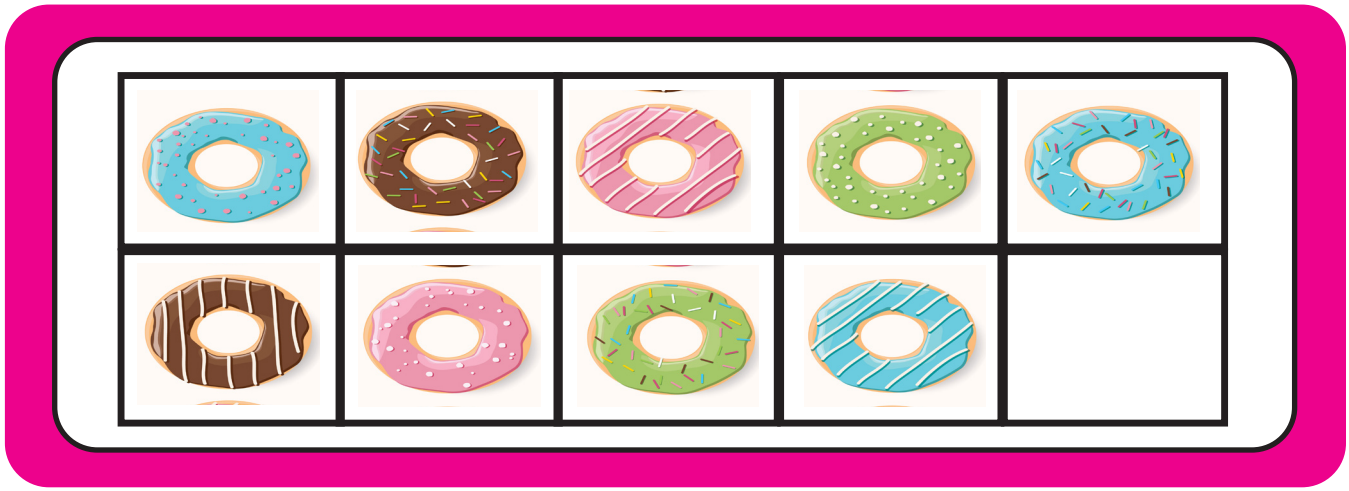

2	9	0

HÖW MANY

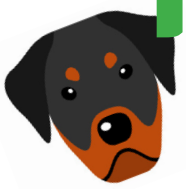

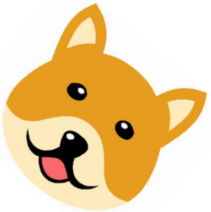

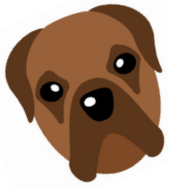

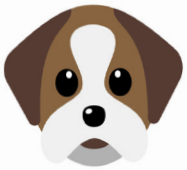

Möre tö

9?

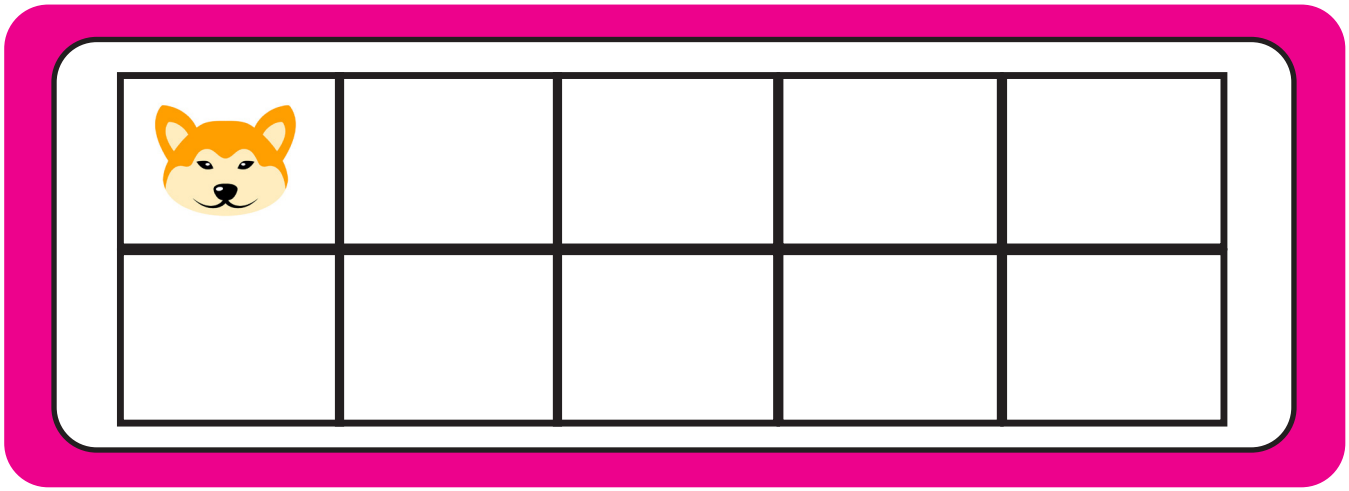

How many more to 9?

1	8	3

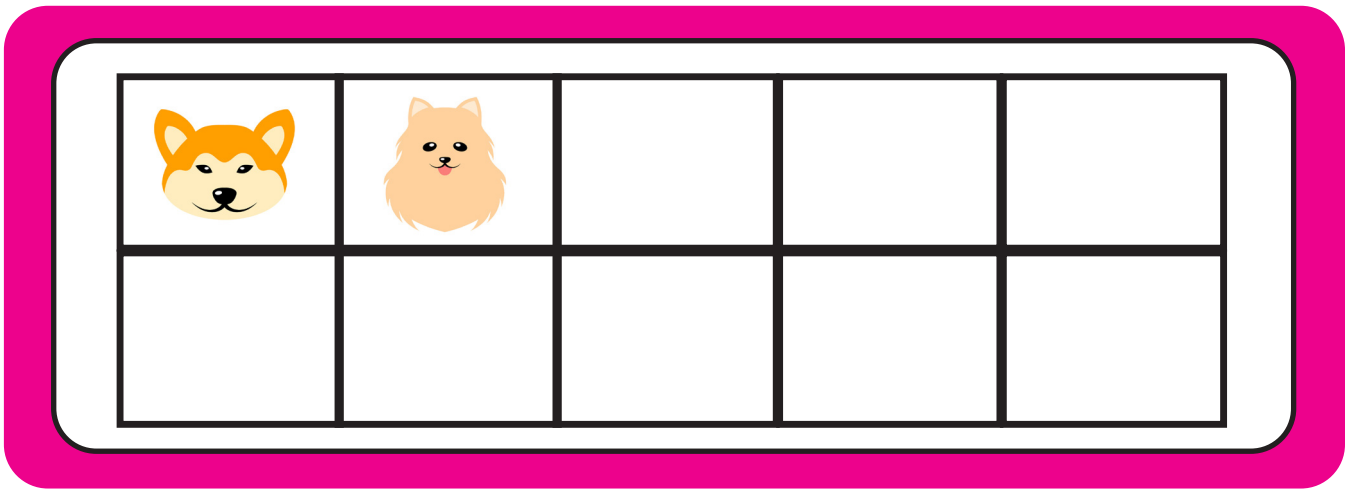

How many more to 9?

8	7	1

How many more to 9?

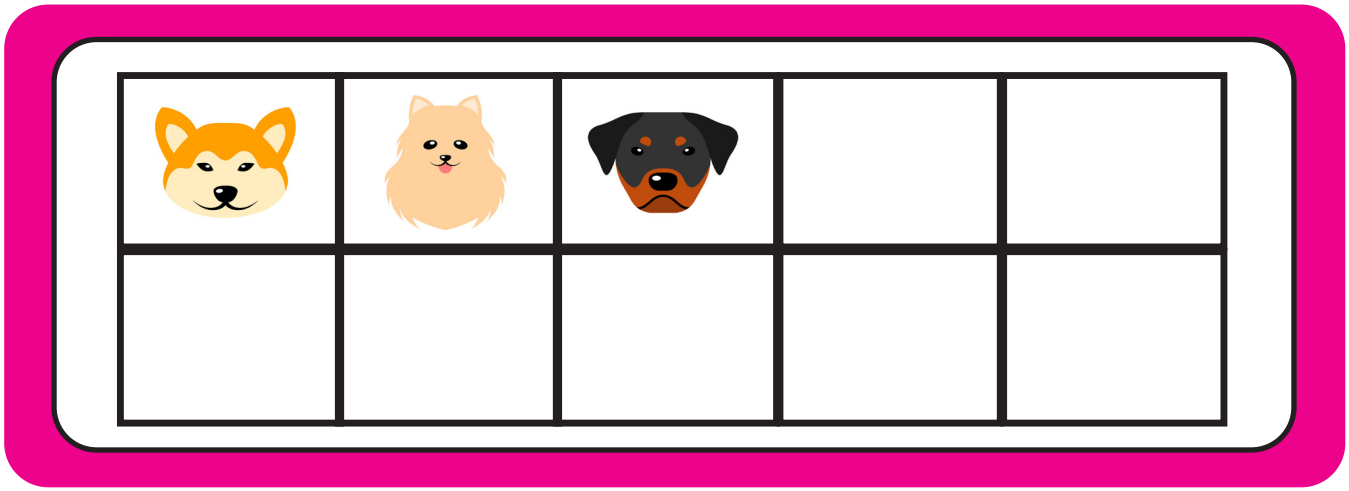

3	6	7

How many more to 9?

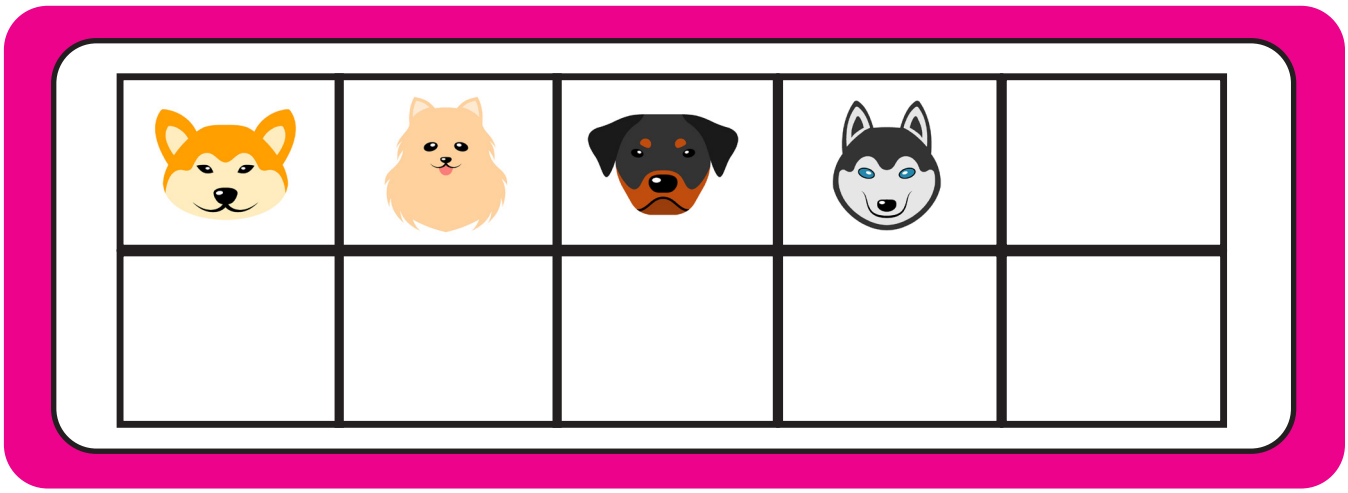

4	6	5

How many more to 9?

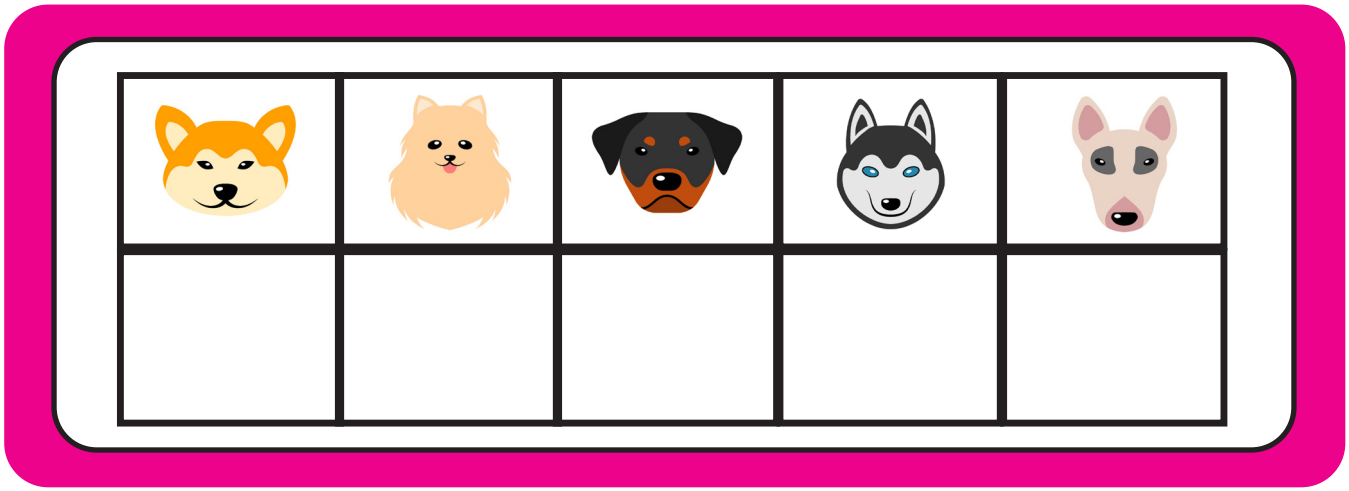

0	4	2

How many more to 9?

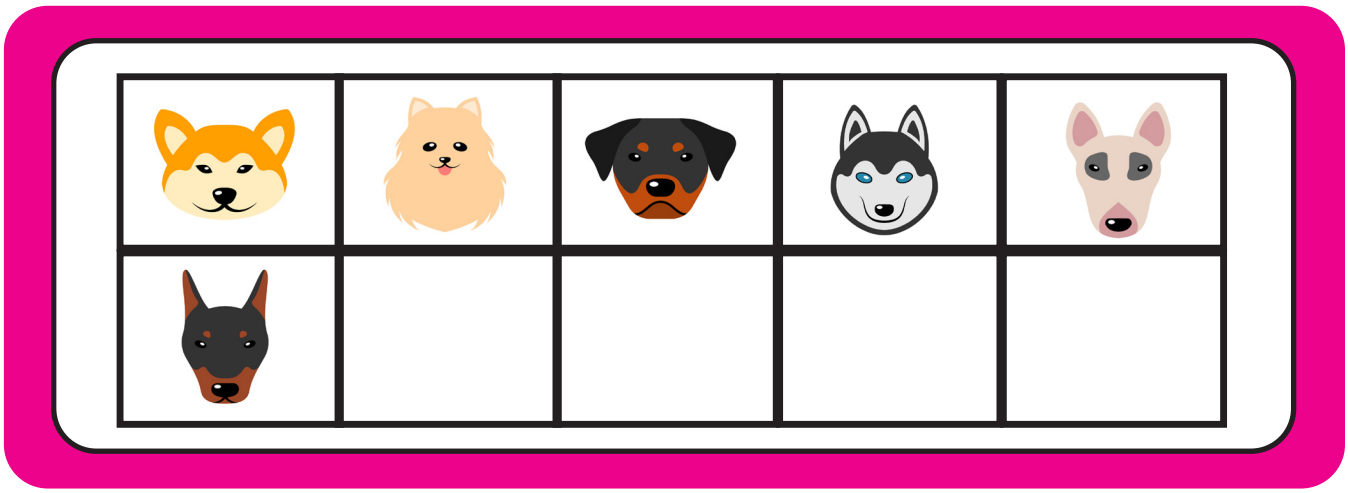

3	4	2

How many more to 9?

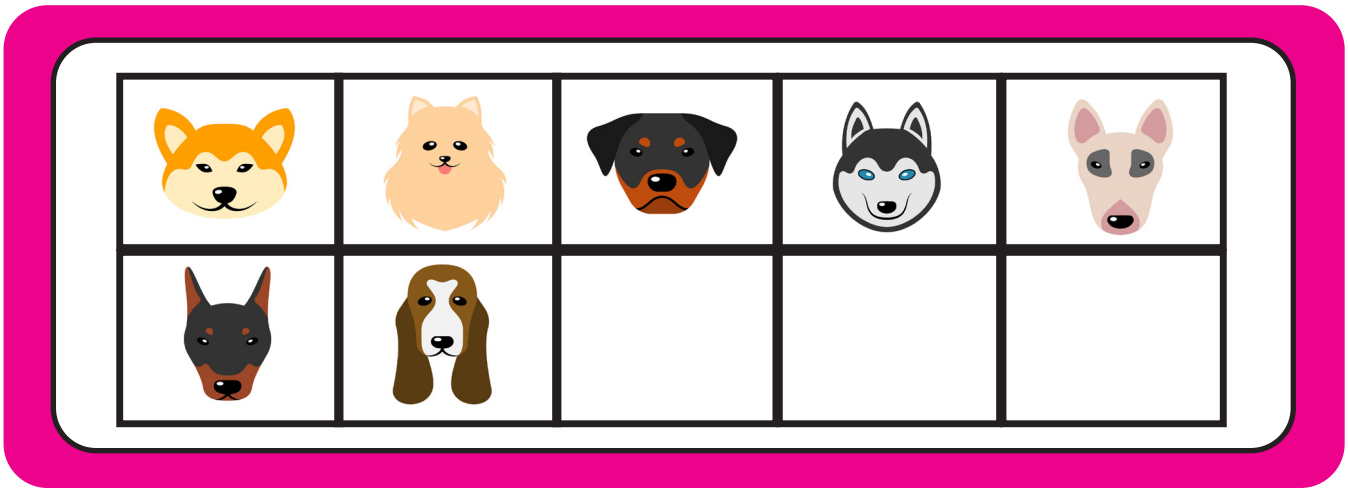

3	2	7

How many more to 9?

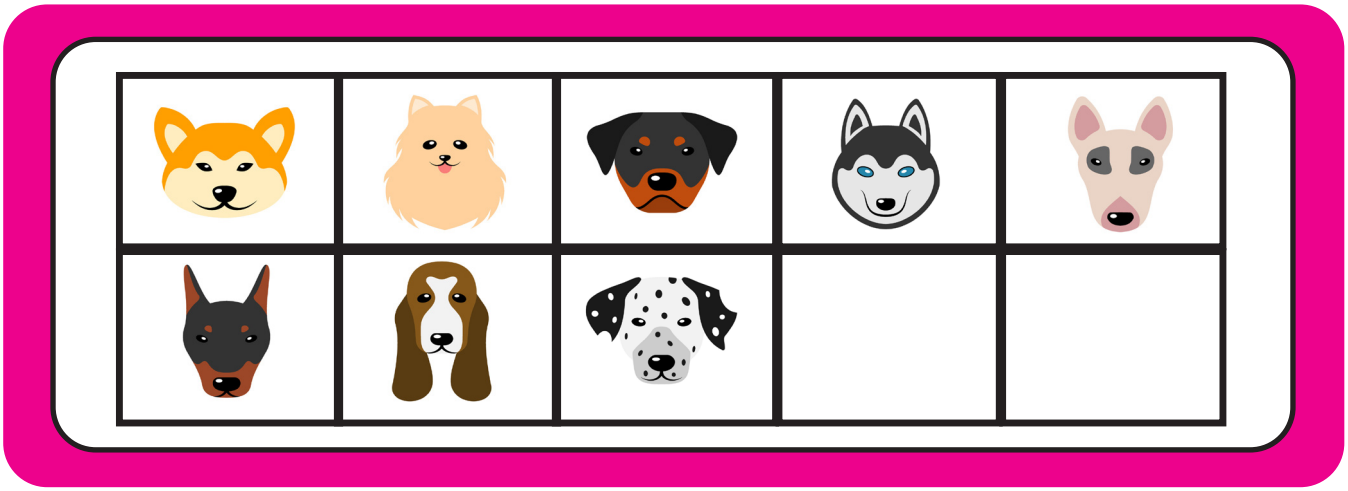

1	0	7

How many more to 9?

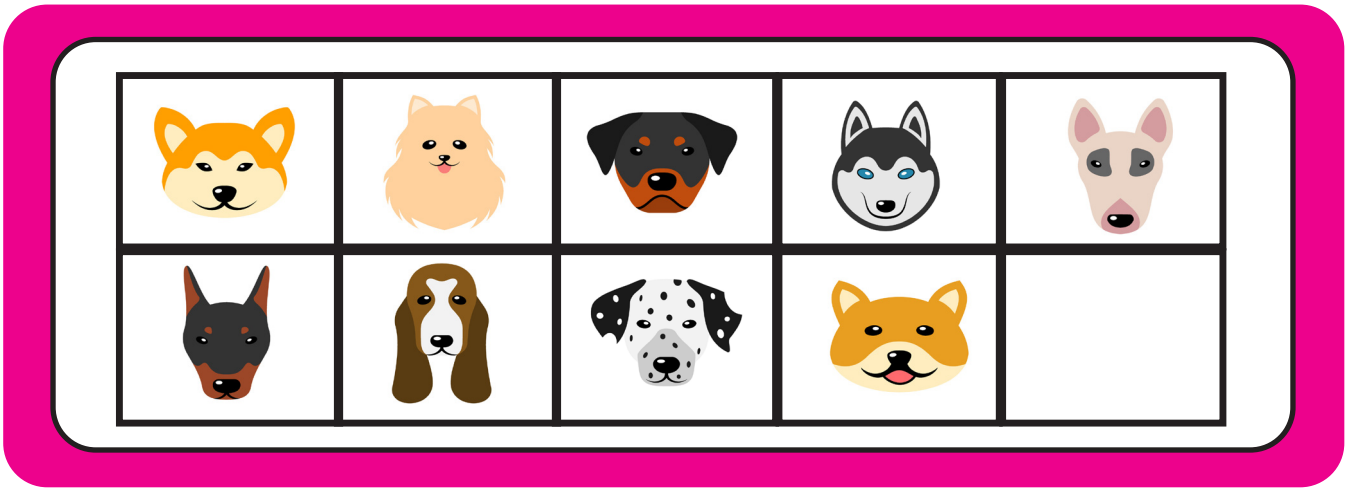

1	8	0

HÖW MANY

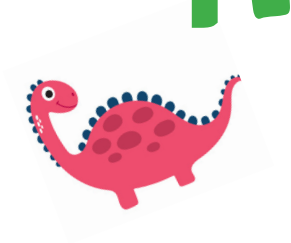

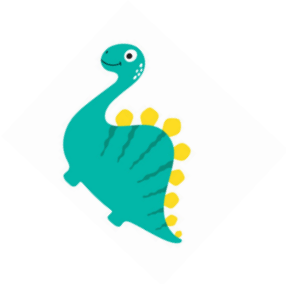

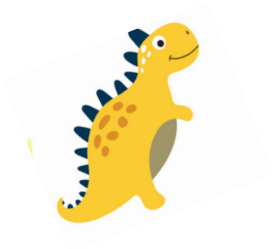

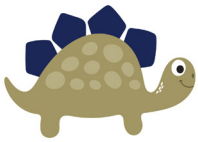

Möre tö

9?

How many more to 9?

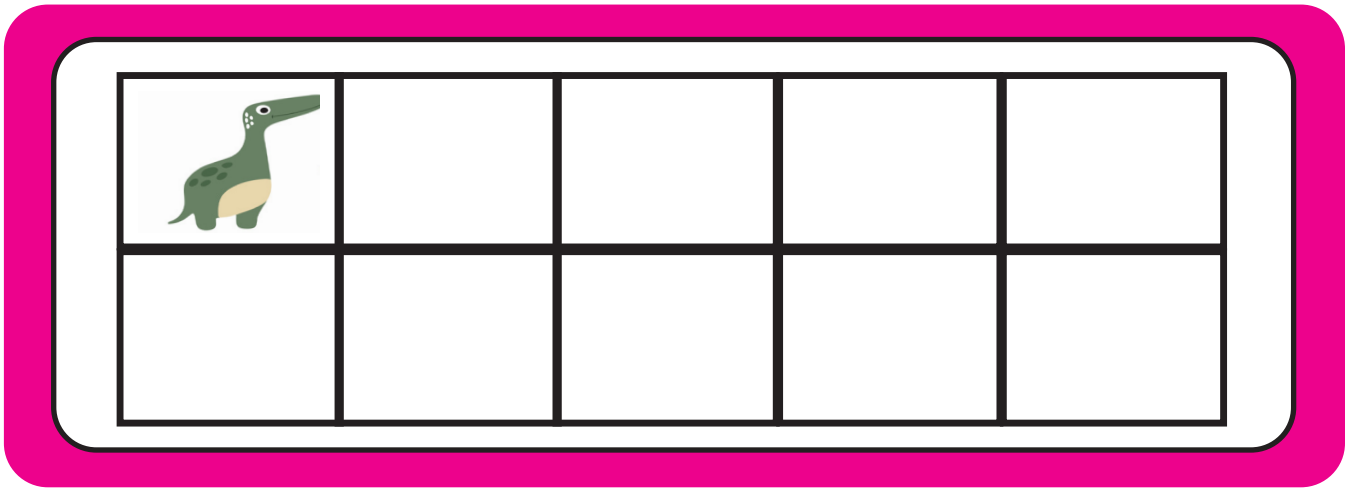

1	0	8

How many more to 9?

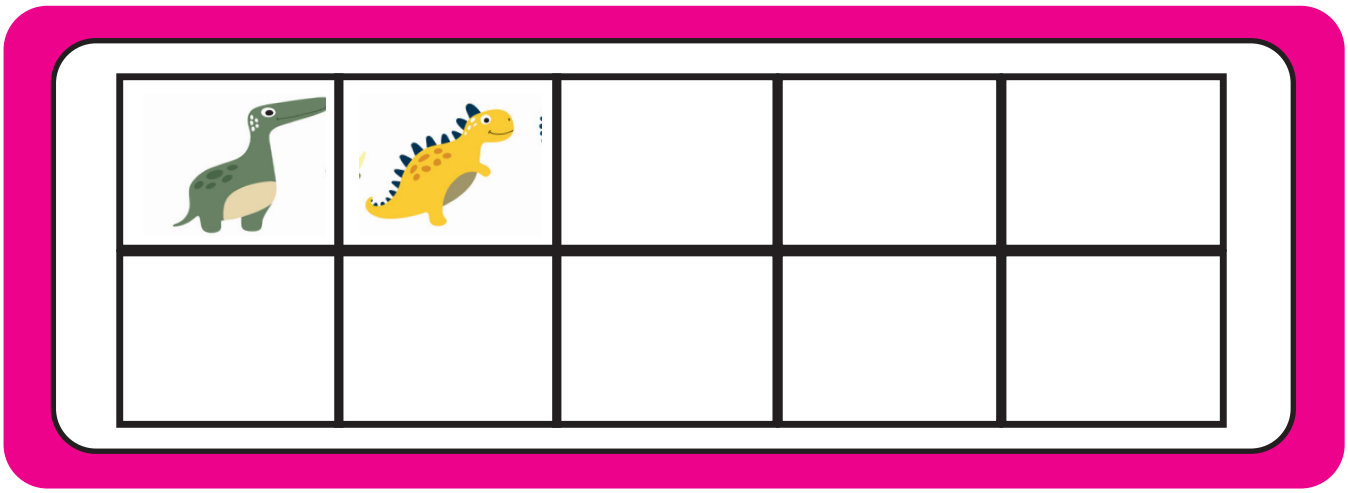

8	7	2

How many more to 9?

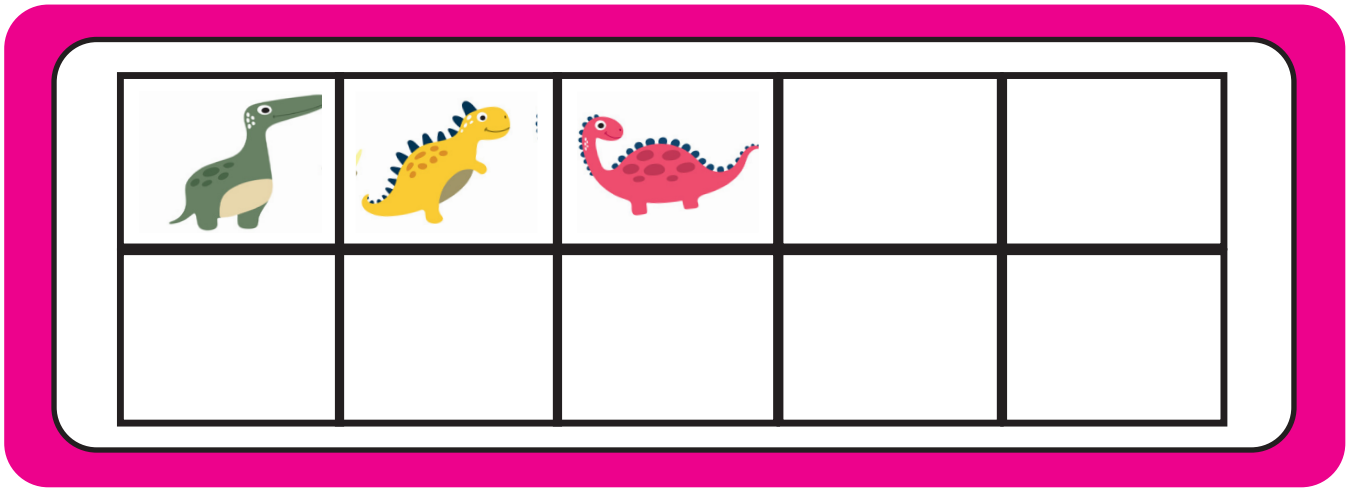

6	2	3

How many more to 9?

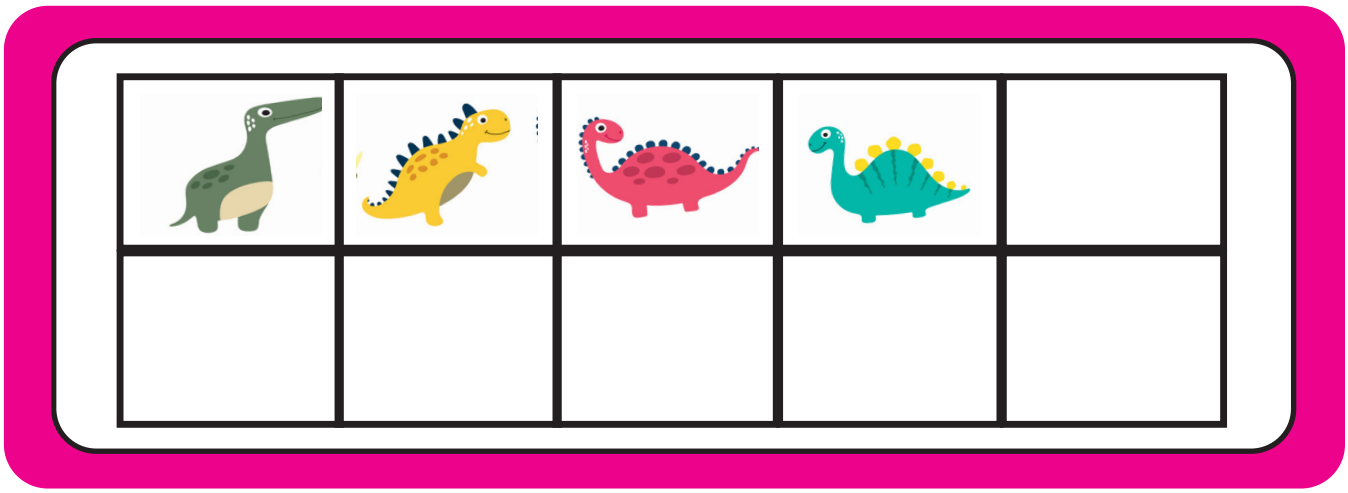

4	1	5

How many more to 9?

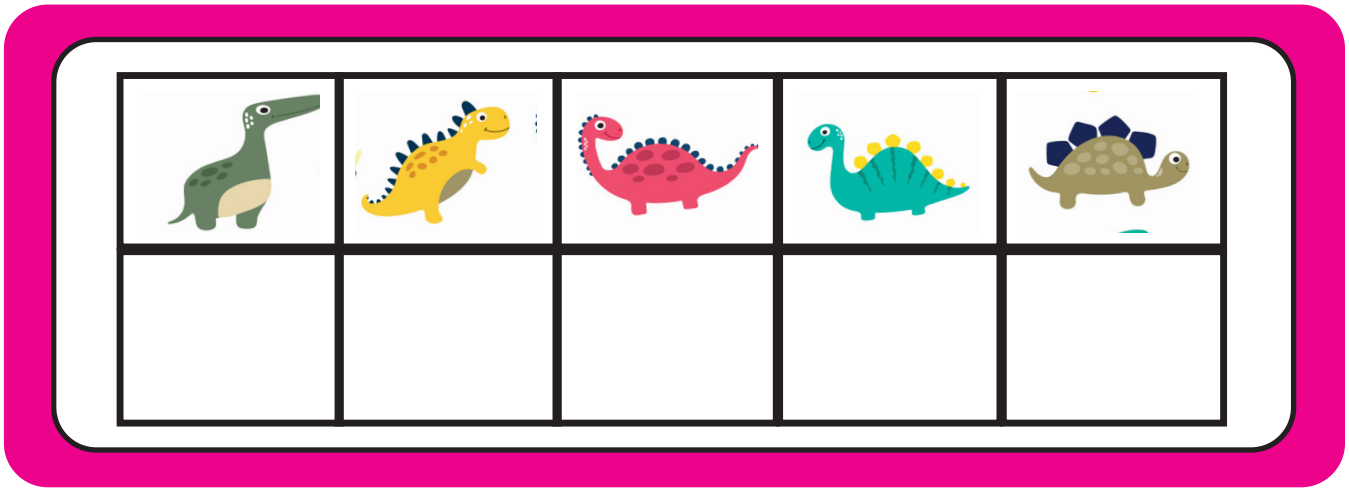

1	4	9

How many more to 9?

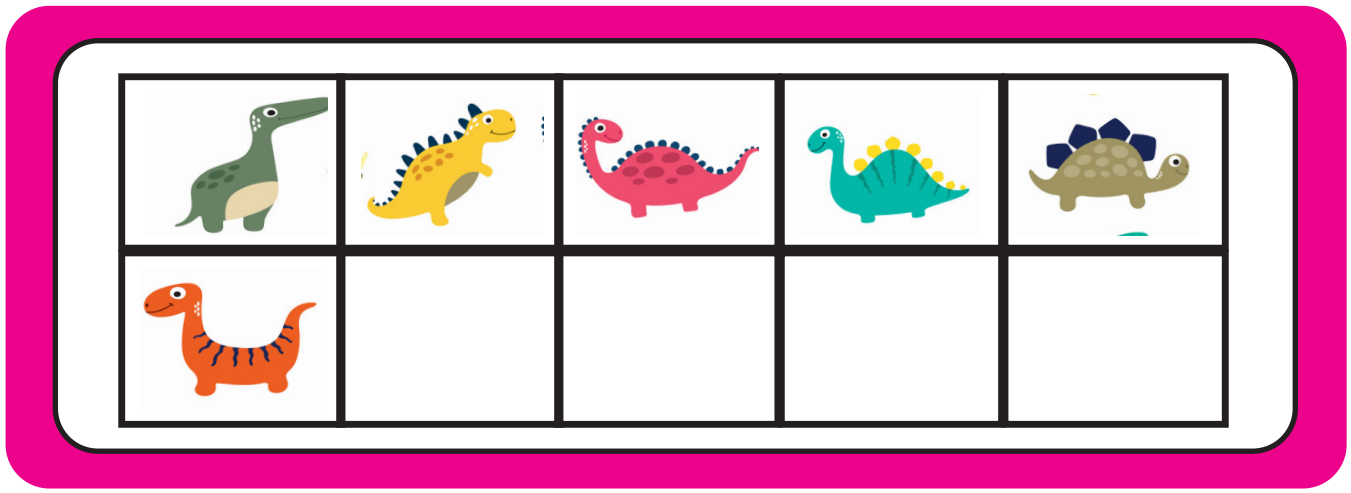

4	1	3

How many more to 9?

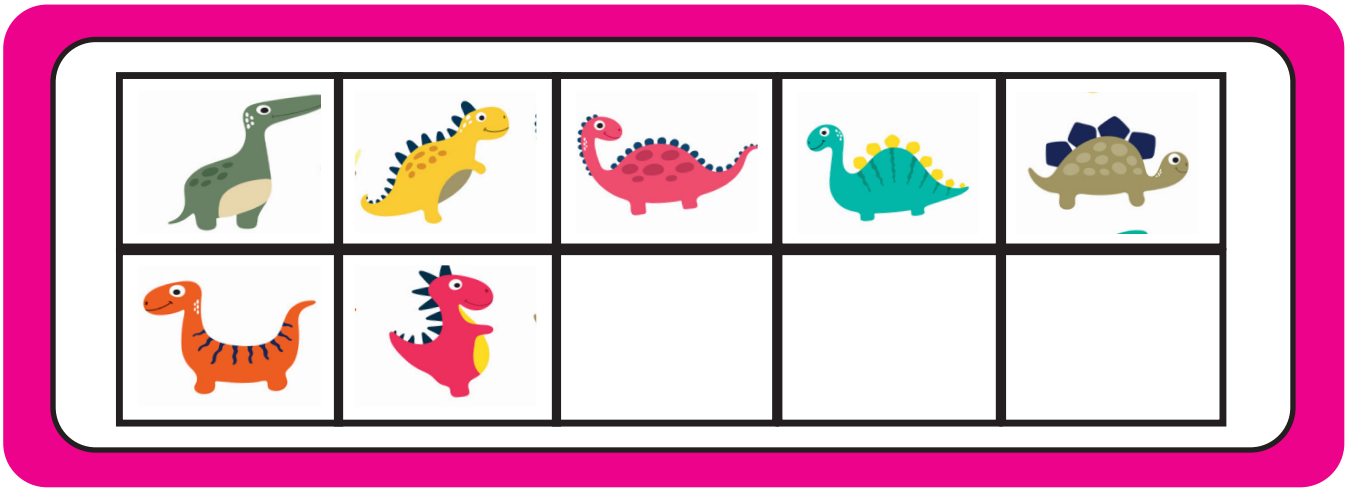

6	0	2

How many more to 9?

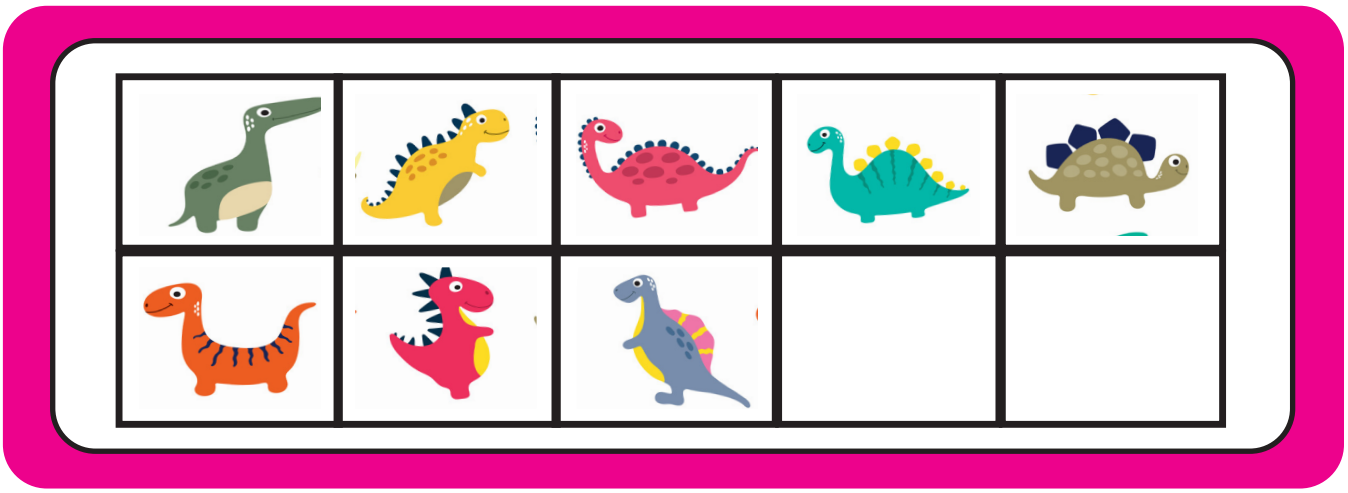

8	2	1

How many more to 9?

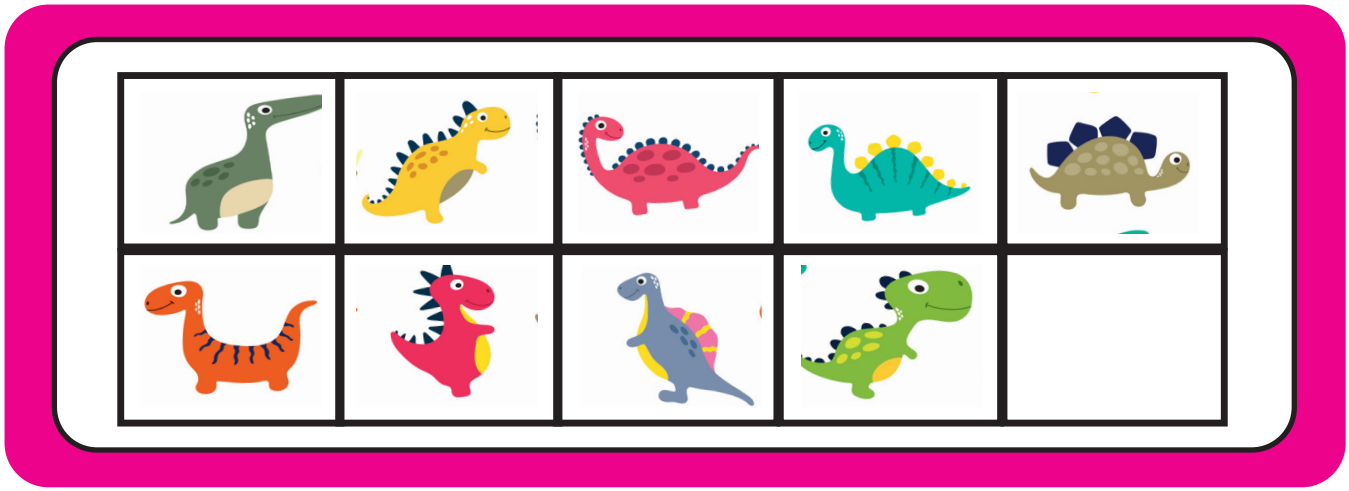

1	0	9

HÖW MANY

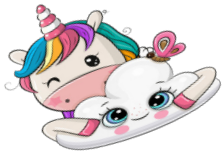

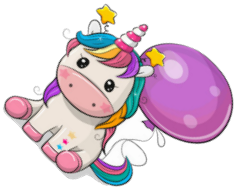

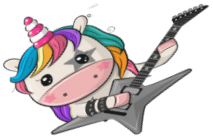

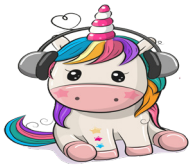

Möre tö

9?

How many more to 9?

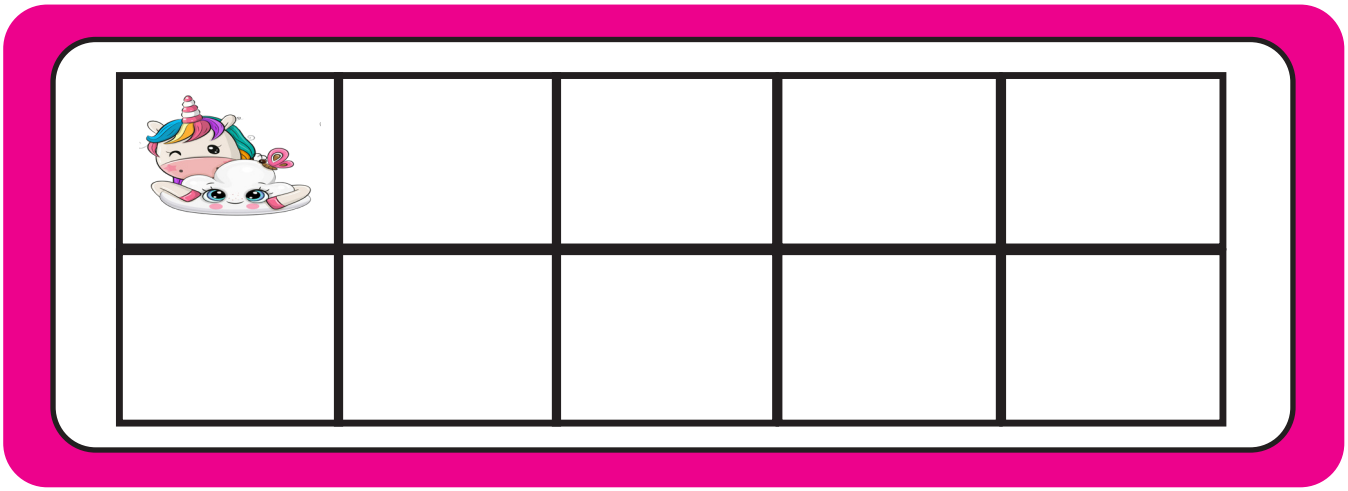

1	8	7

How many more to 9?

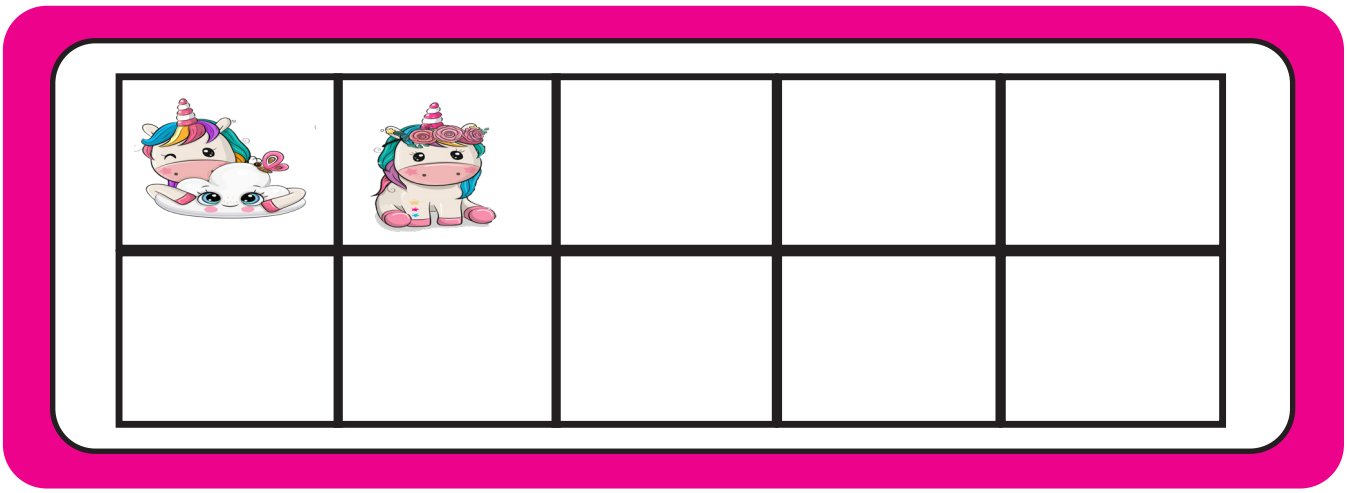

7	6	2

How many more to 9?

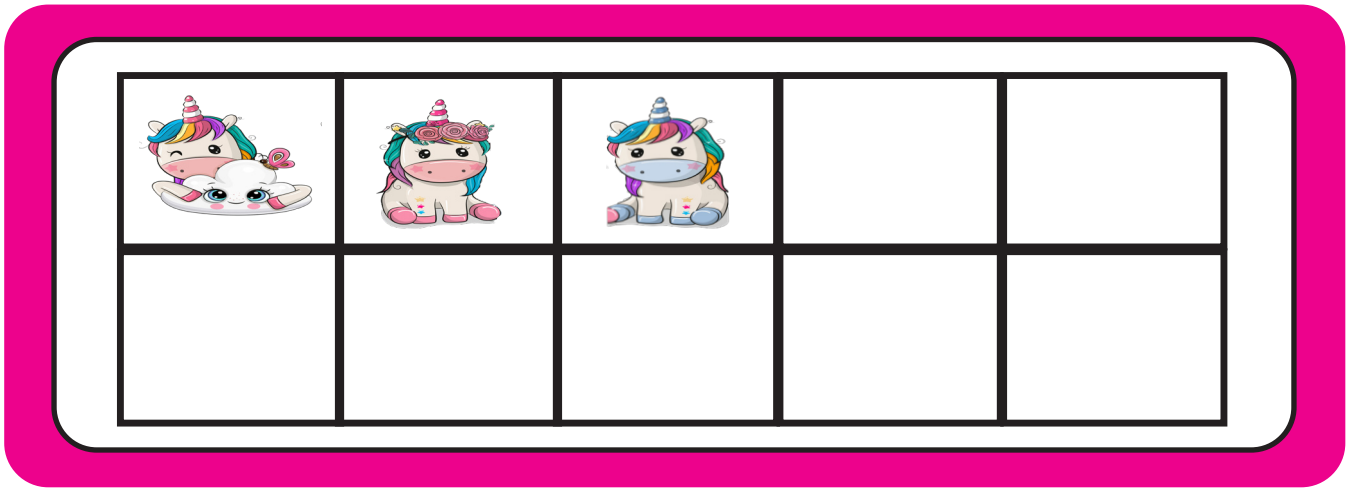

6	5	0

How many more to 9?

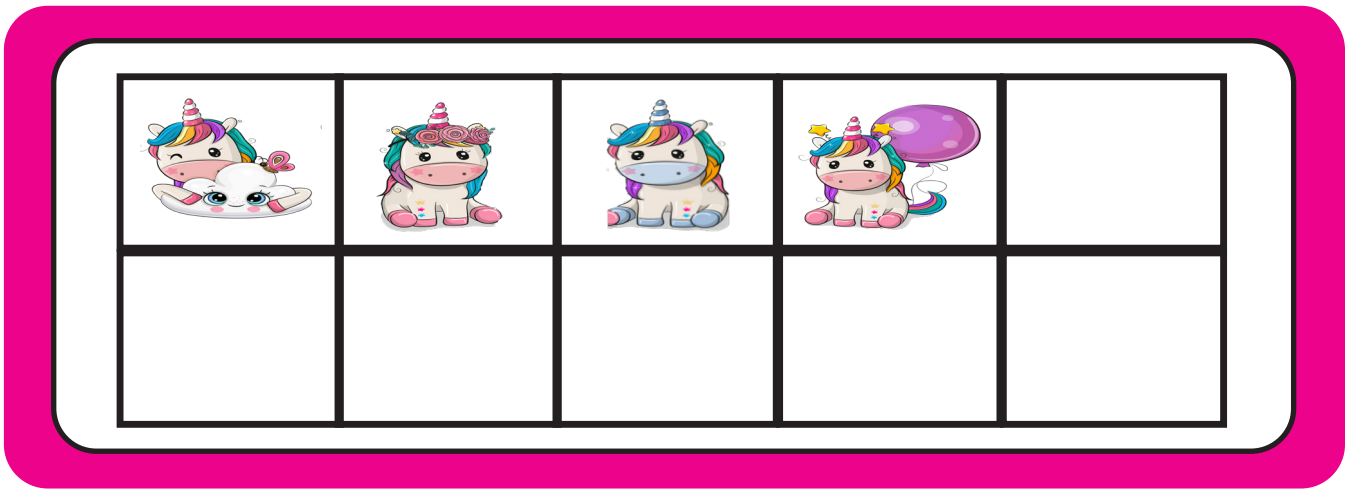

4	1	5

How many more to 9?

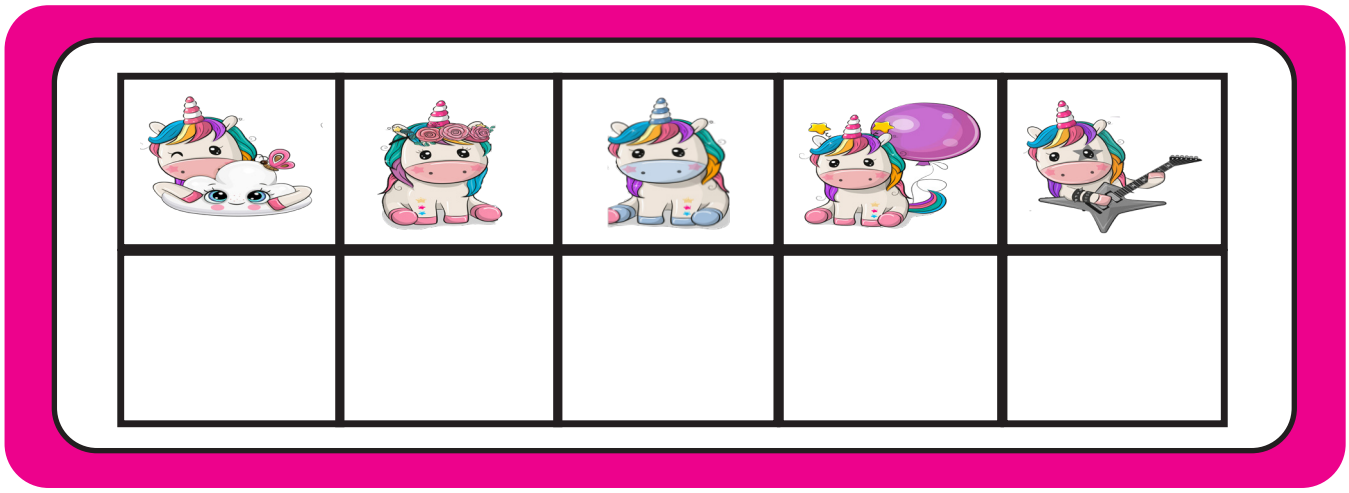

0	4	8

How many more to 9?

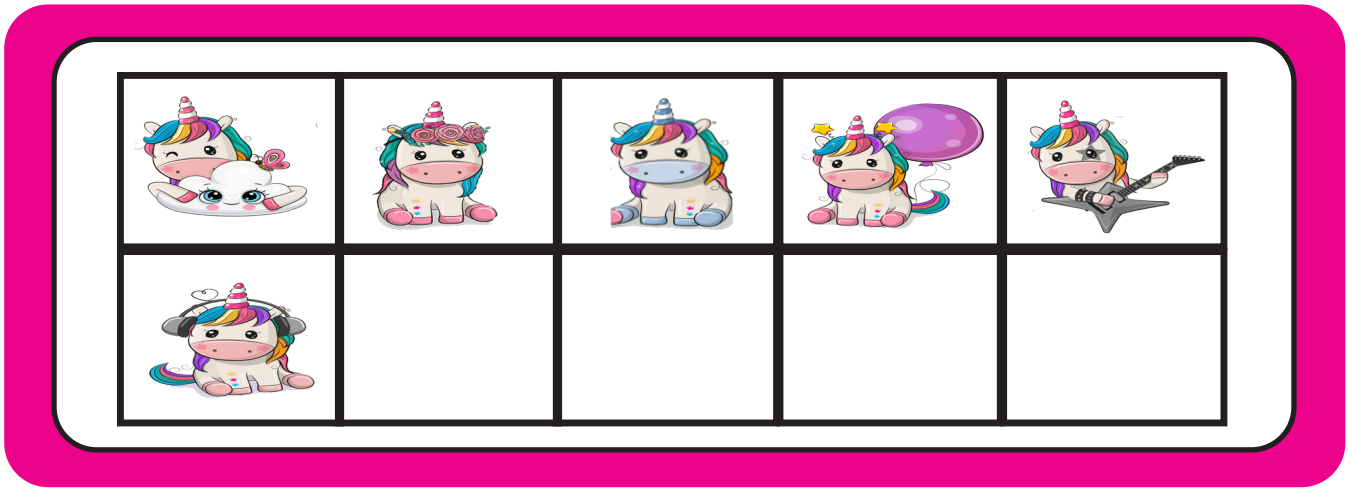

7	3	4

How many more to 9?

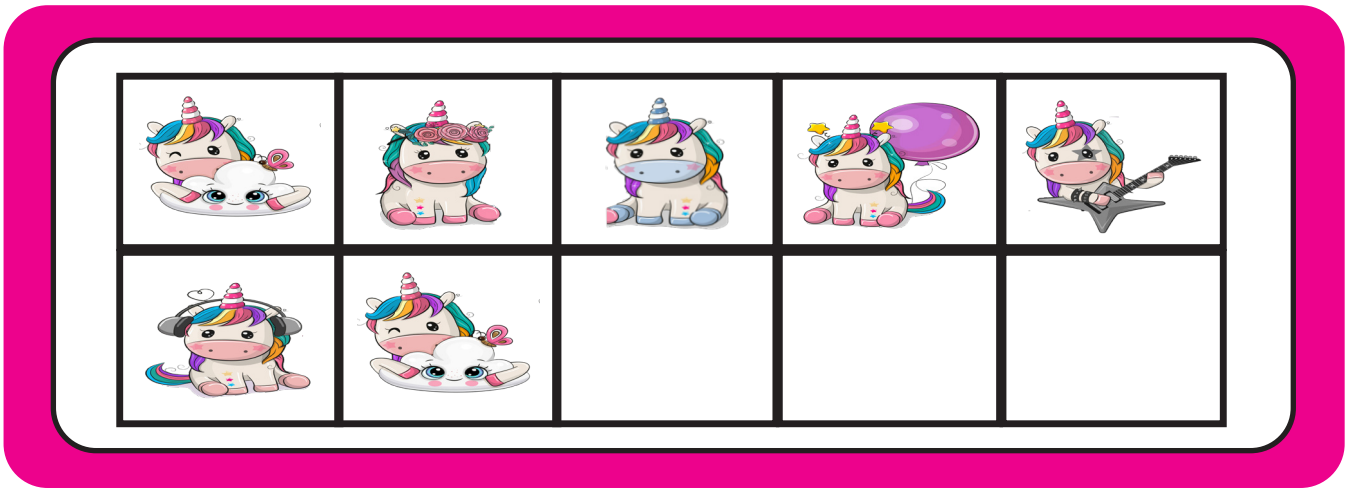

6	2	3

How many more to 9?

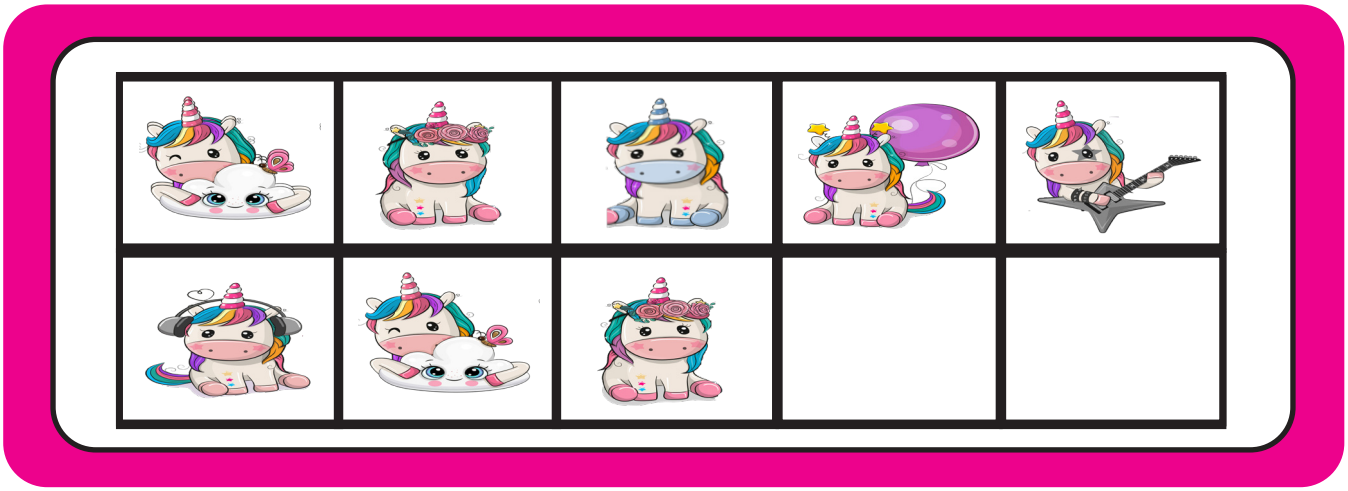

1	0	2

How many more to 9?

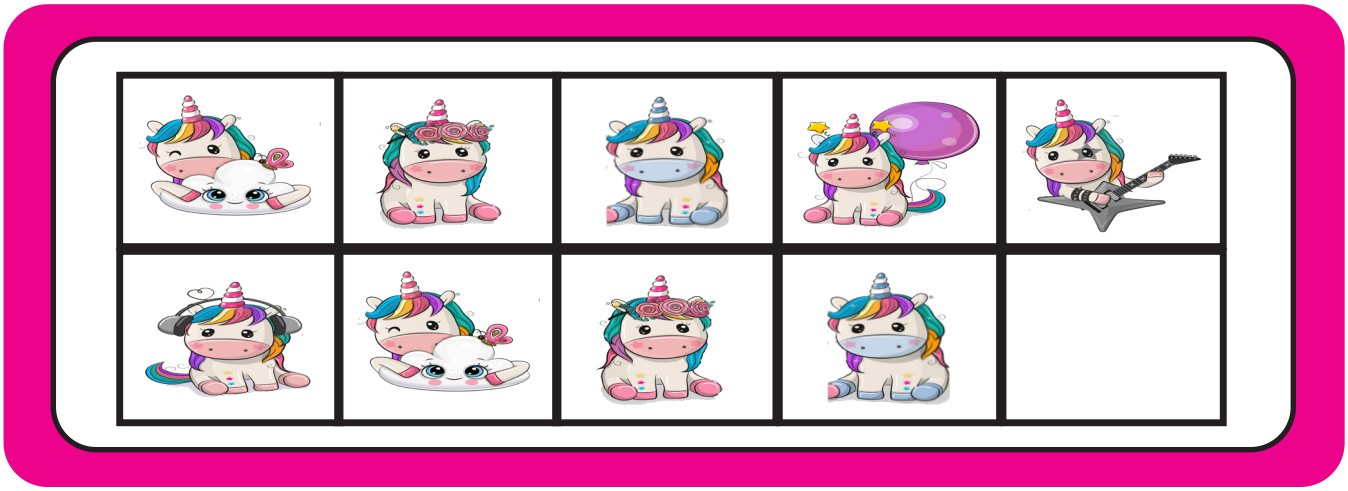

1	9	0

HÖW MANY

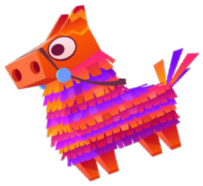

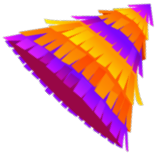

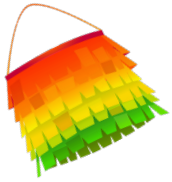

Möre tö

9?

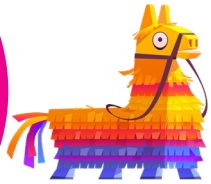

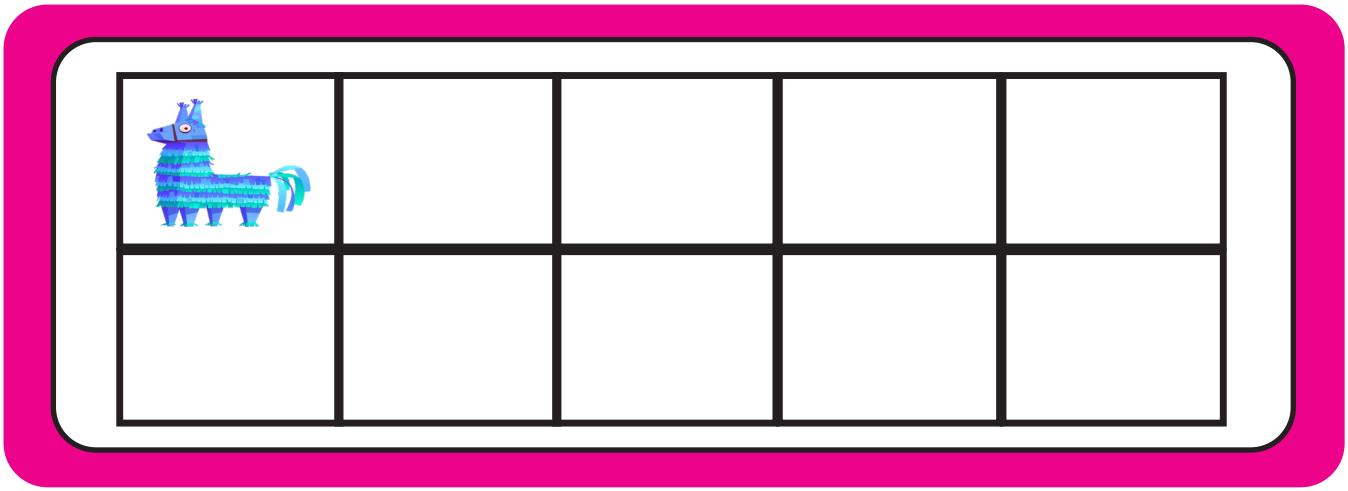

How many more to 9?

2	9	8

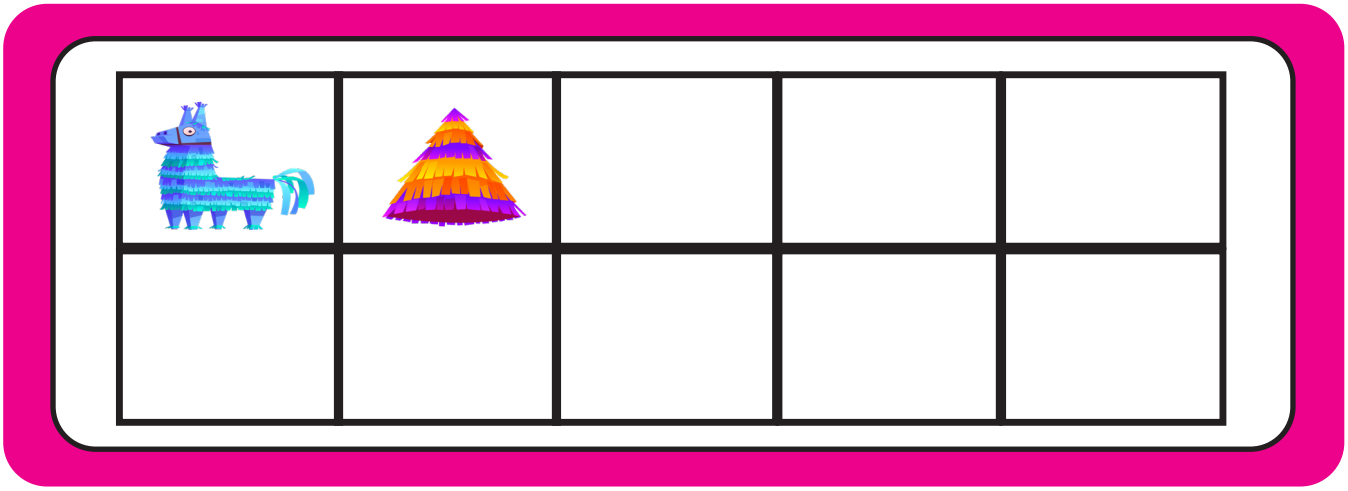

How many more to 9?

7	1	0

How many more to 9?

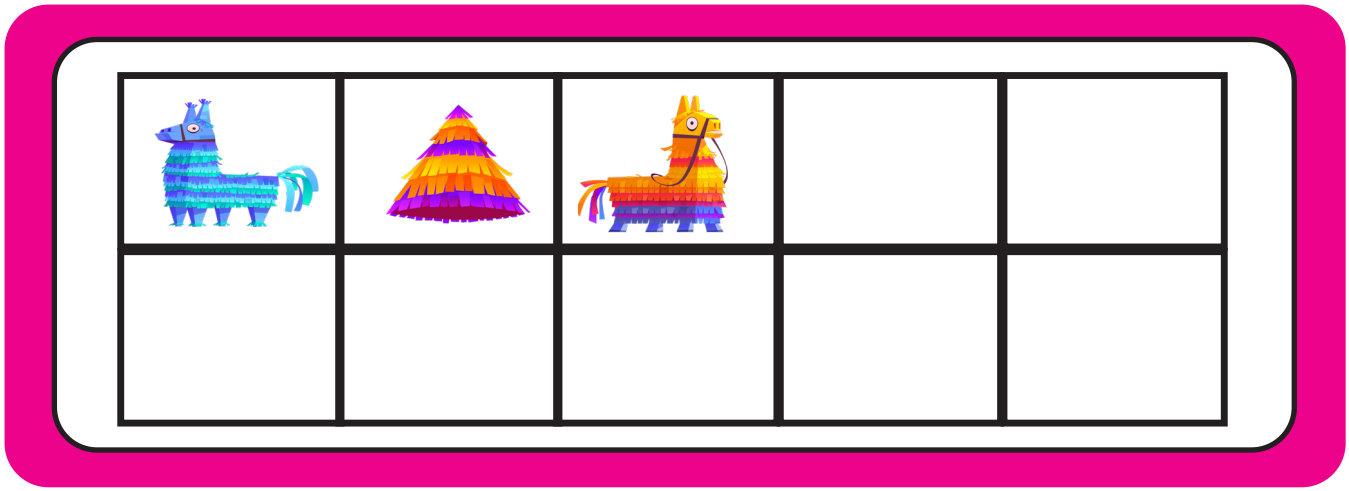

6	0	3

How many more to 9?

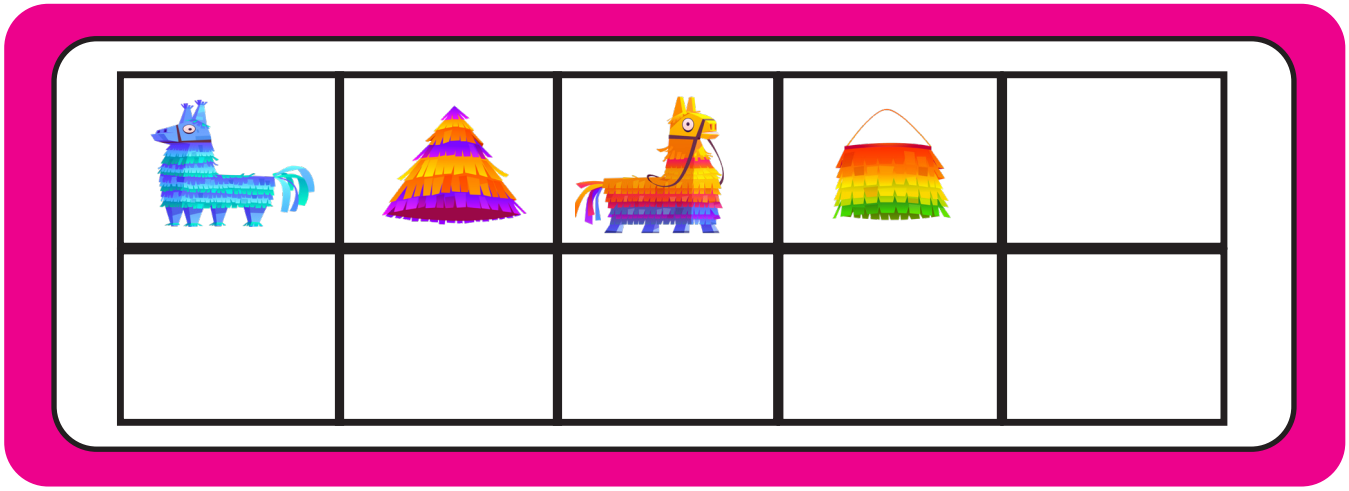

4	5	2

How many more to 9?

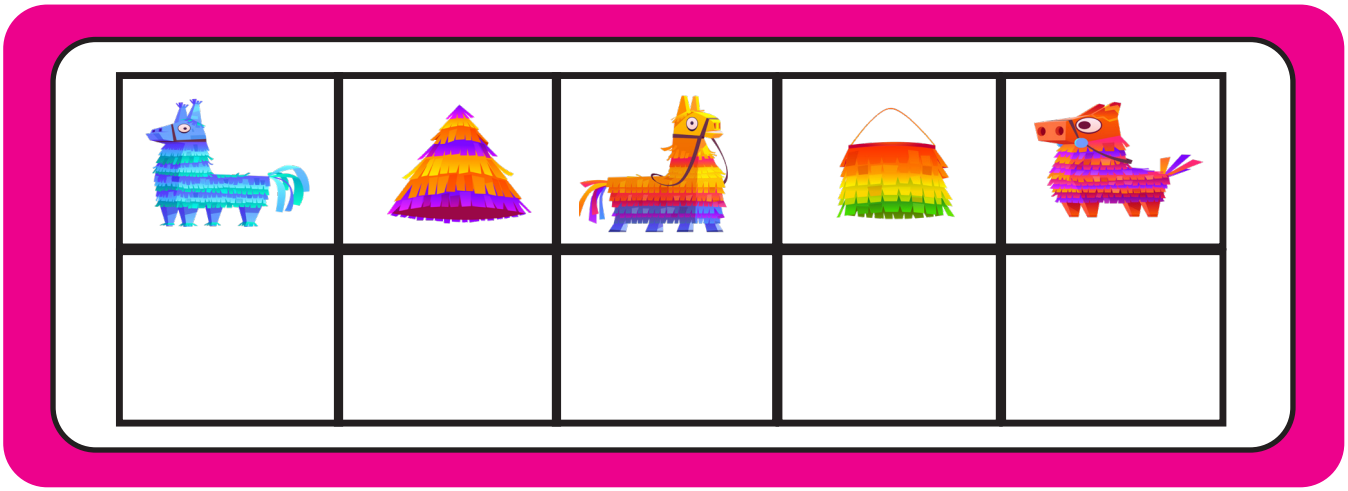

5	7	4

How many more to 9?

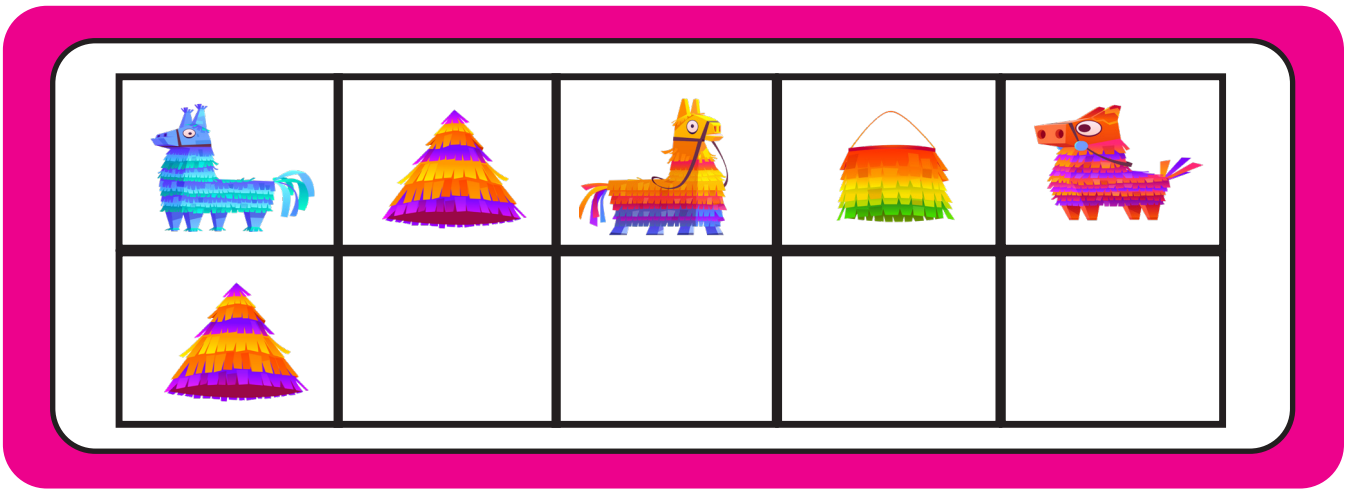

4	3	6

How many more to 9?

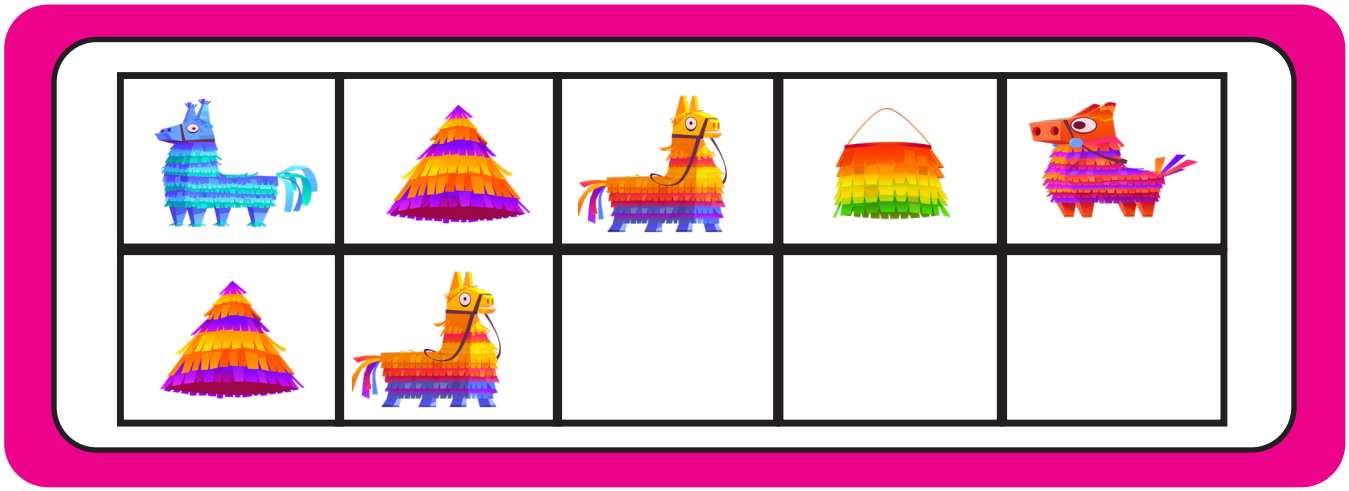

2	0	3

How many more to 9?

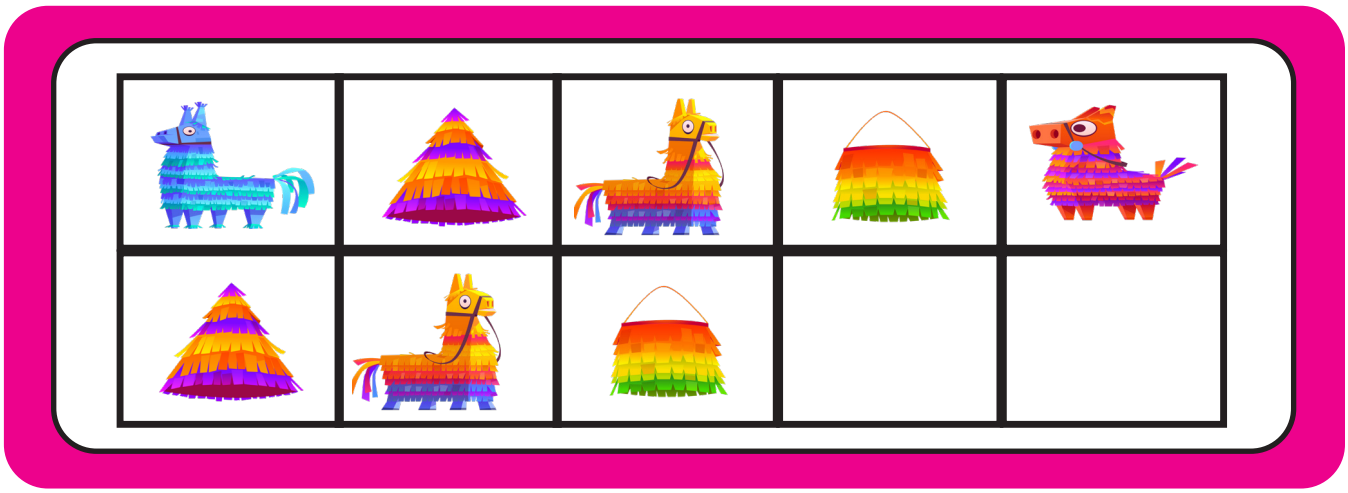

1	2	0

How many more to 9?

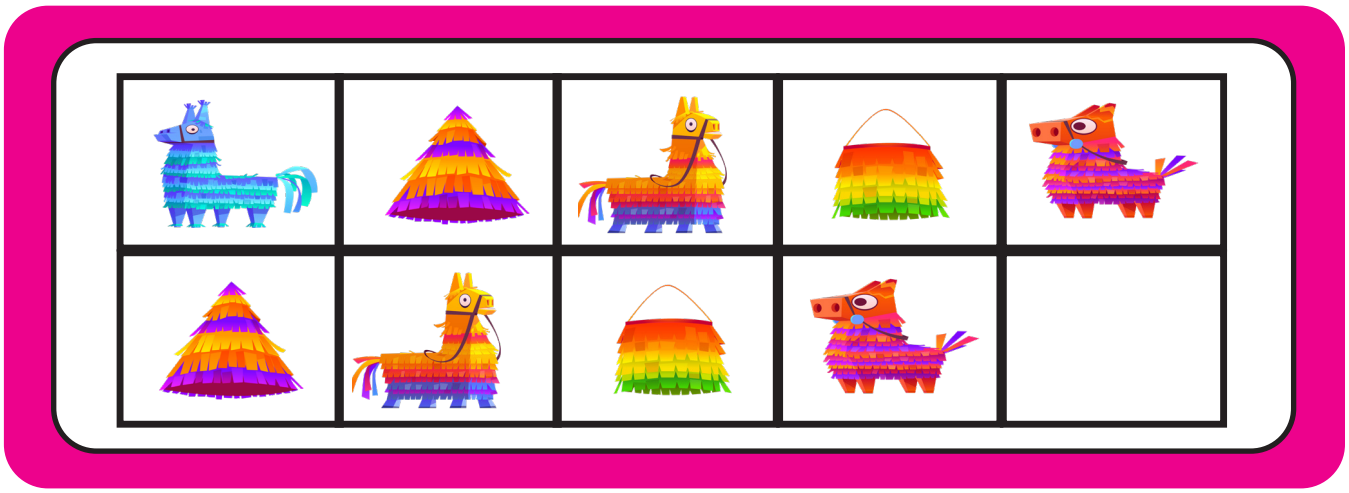

9	1	0